Add 1-100

No. 1

12 Questions

Operations: Addition

Range: 1-100

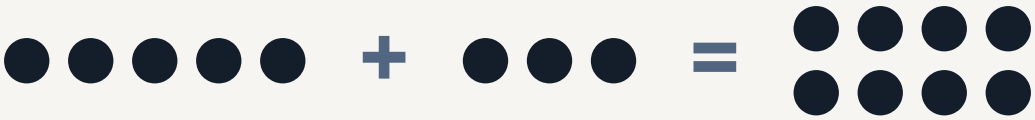

Supporting Differentiated Learning in Numeracy

Structured practice that supports skill development, growth, and confidence.

[1] *Based on research into differentiated instruction and numeracy progression.*

Add 1-100 — No. 1

Name: _____

1 **22 + 67 = ?**

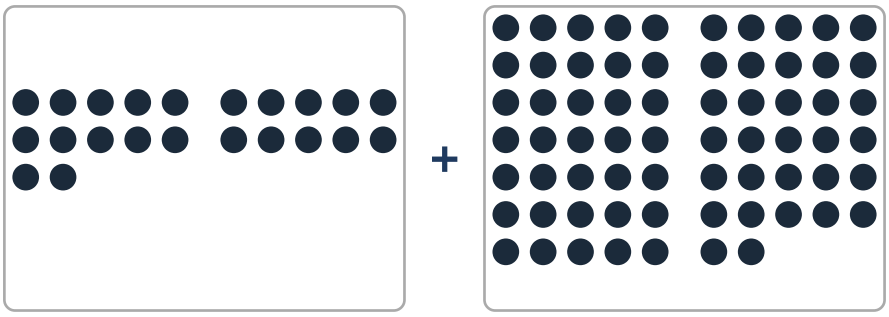

A) 89

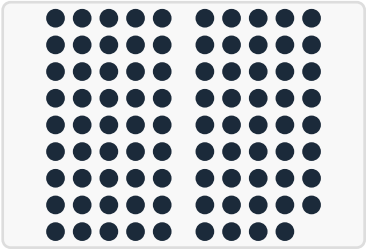

B) 86

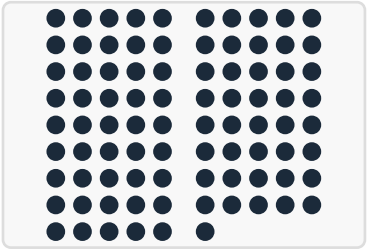

C) 90

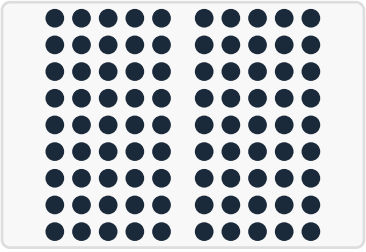

Add 1-100 — No. 1

Name: _____

2 **47 + 28 = ?**

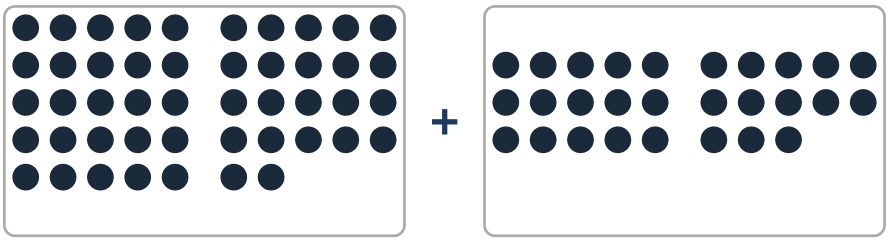

A) 78

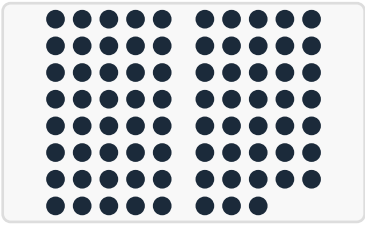

B) 77

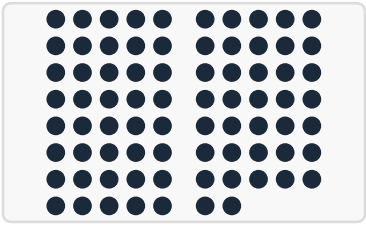

C) 75

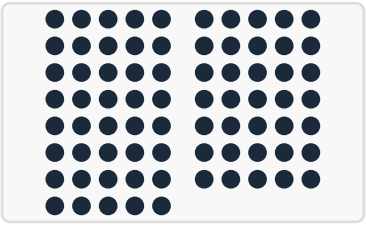

Add 1-100 — No. 1

Name: _____

3 **52 + 45 = ?**

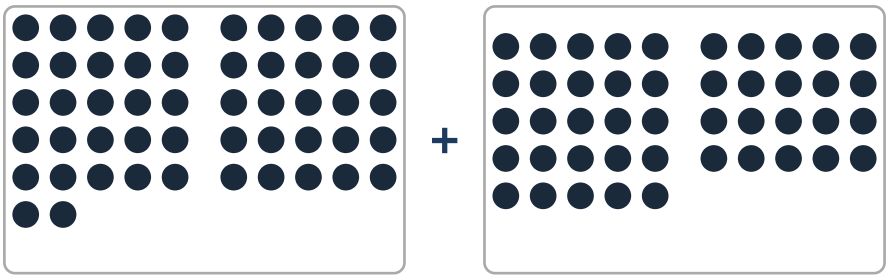

A) 97

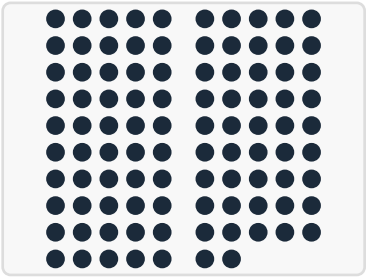

B) 100

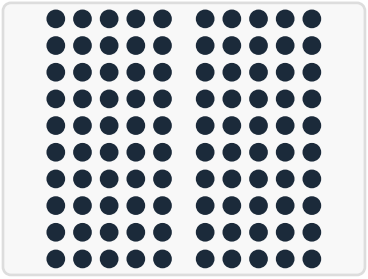

C) 99

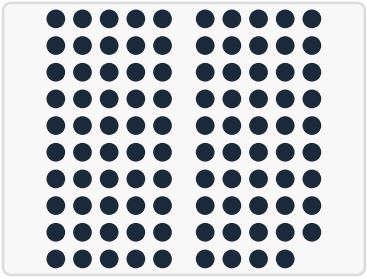

Add 1-100 — No. 1

Name: _____

4

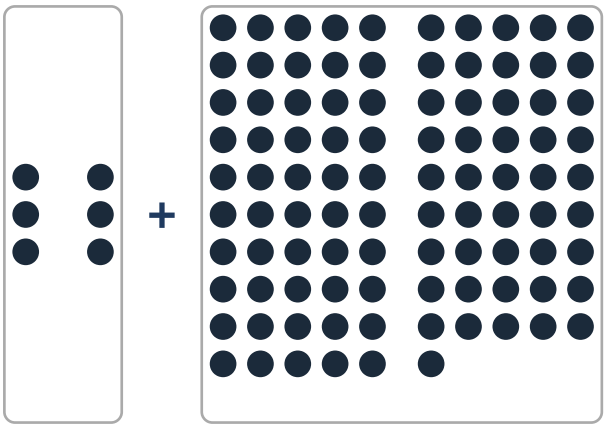

6 + 96 = ?

= ?

A) 102

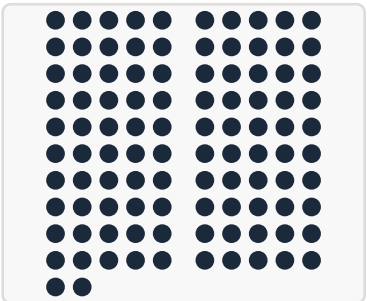

B) 104

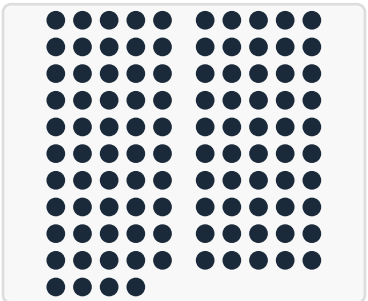

C) 100

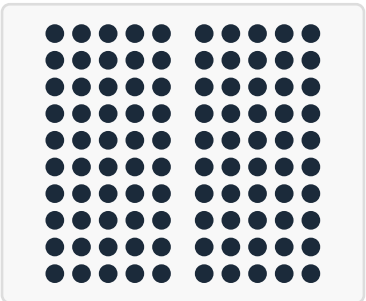

Add 1-100 — No. 1

Name: _____

5 **30 + 33 = ?**

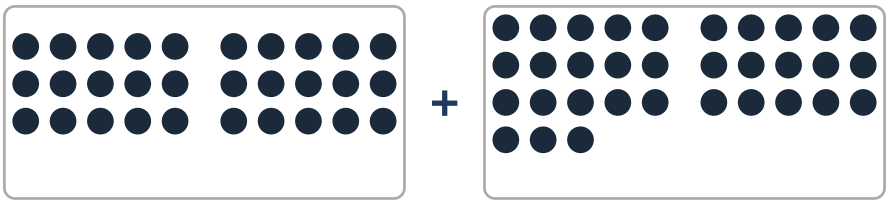

A) 63

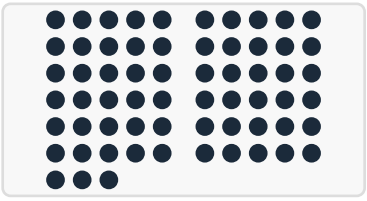

B) 64

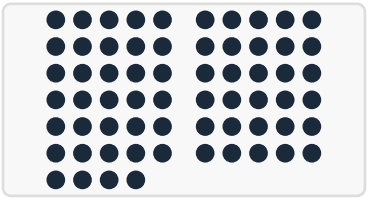

C) 66

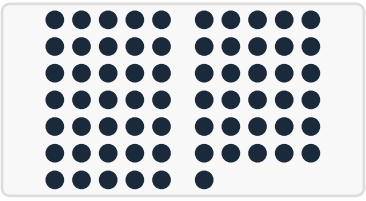

Add 1-100 — No. 1

Name: _____

6 **36 + 58 = ?**

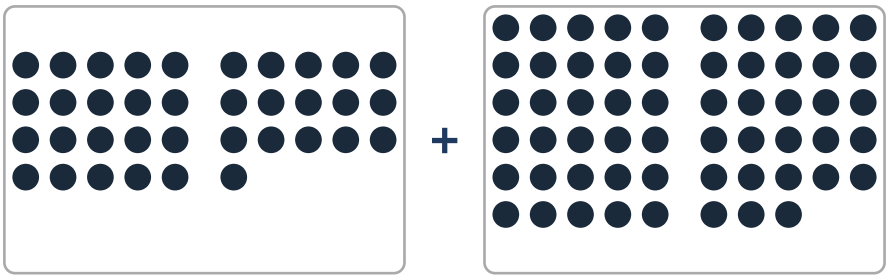

A) 94

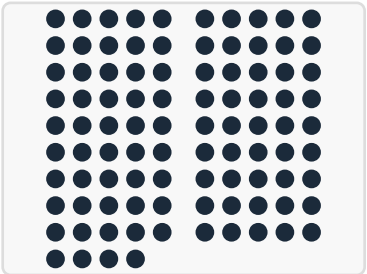

B) 91

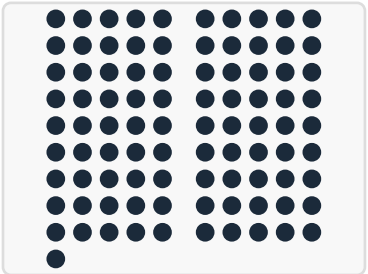

C) 93

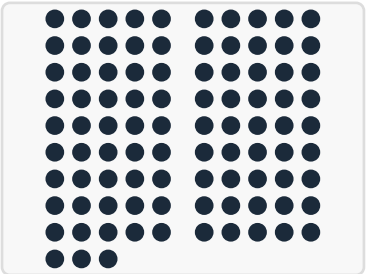

Add 1-100 — No. 1

Name: _____

7 **79 + 12 = ?**

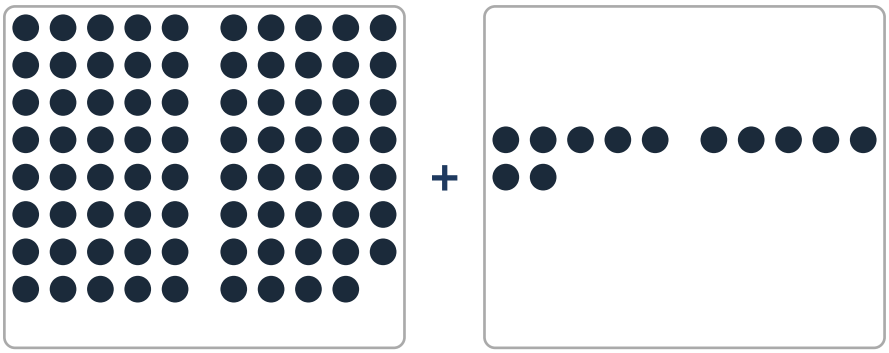

A) 94

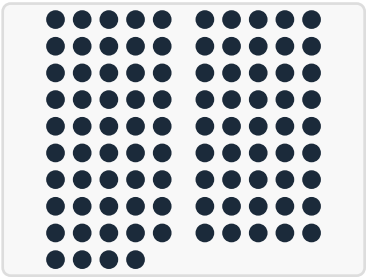

B) 91

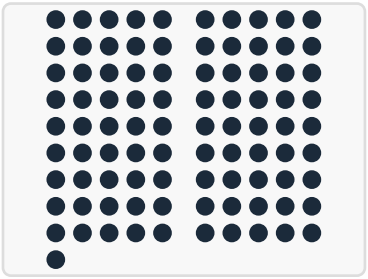

C) 89

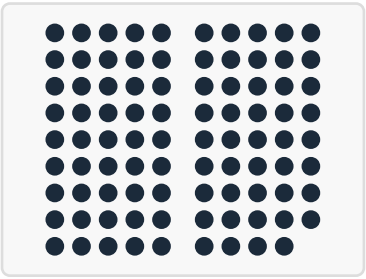

Add 1-100 — No. 1

Name: _____

8 **43 + 20 = ?**

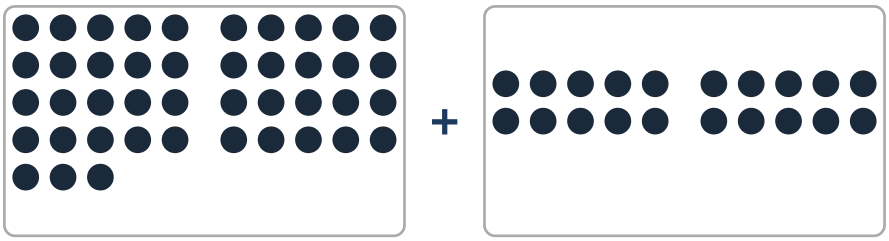

A) 61

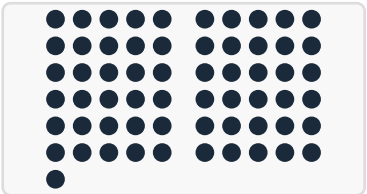

B) 63

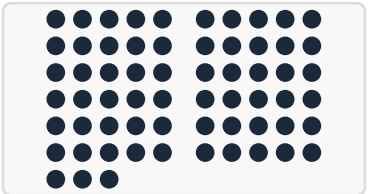

C) 62

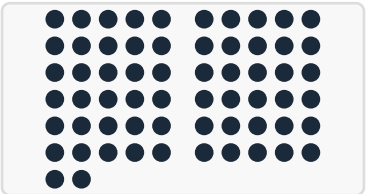

Add 1-100 — No. 1

Name: _____

9 **71 + 3 = ?**

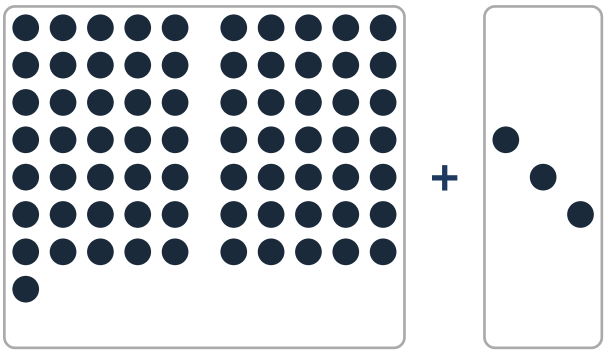

A) 74

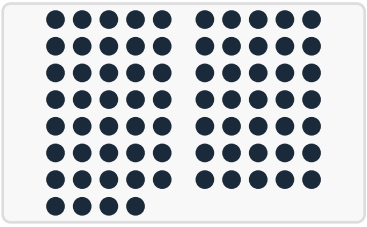

B) 76

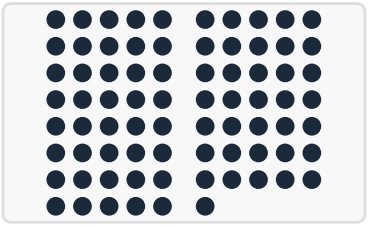

C) 75

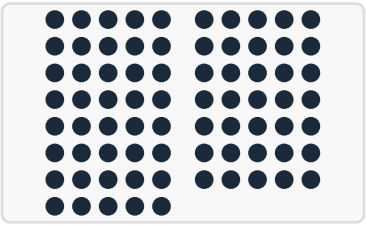

Add 1-100 — No. 1

Name: _____

10 **18 + 90 = ?**

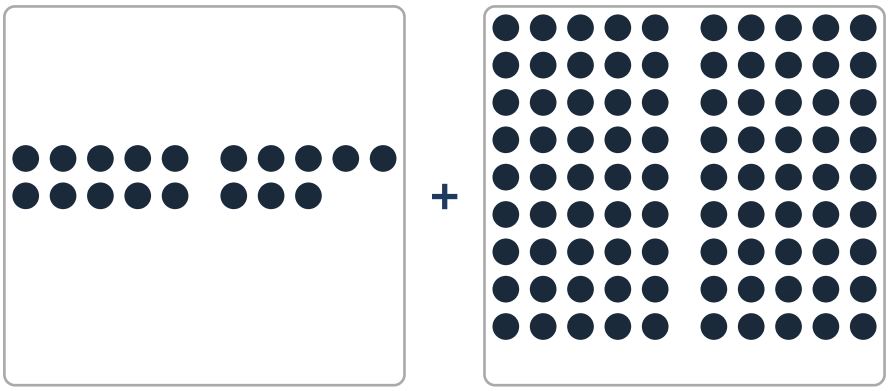

A) 108

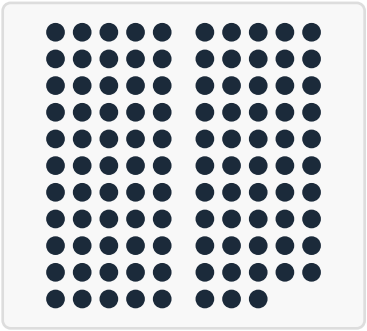

B) 111

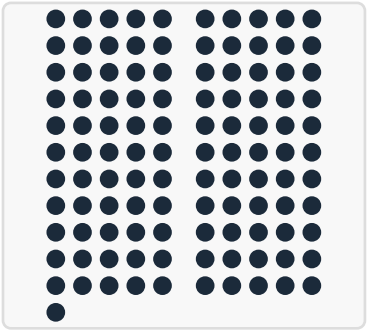

C) 105

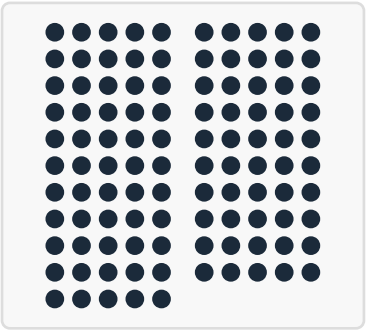

Add 1-100 — No. 1

Name: _____

11 **85 + 37 = ?**

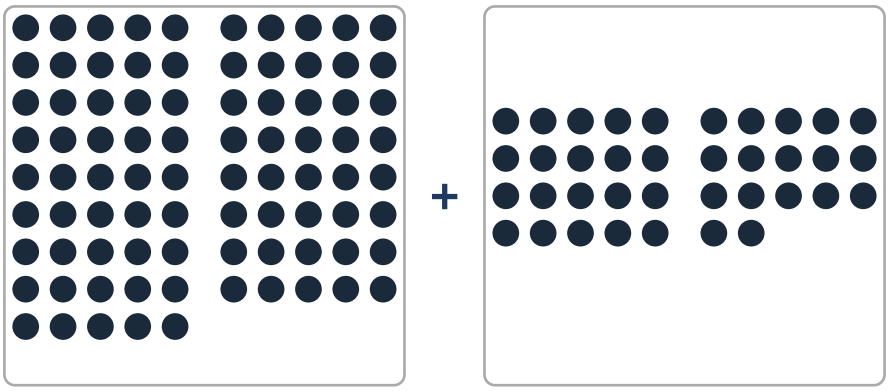

A) 122

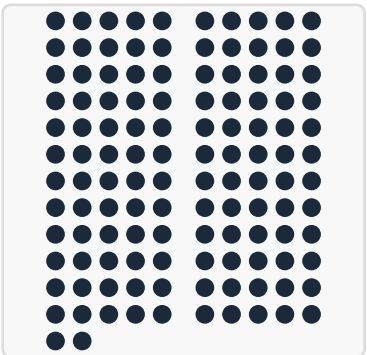

B) 121

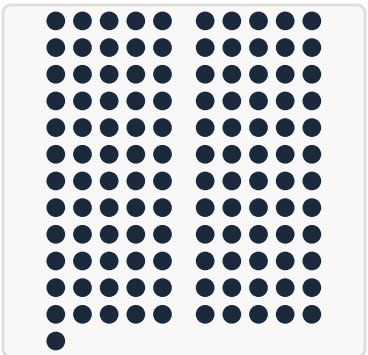

C) 119

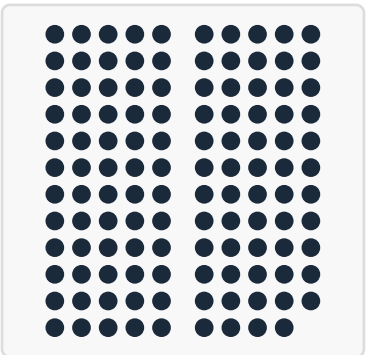

Add 1-100 — No. 1

Name: _____

12 **1 + 97 = ?**

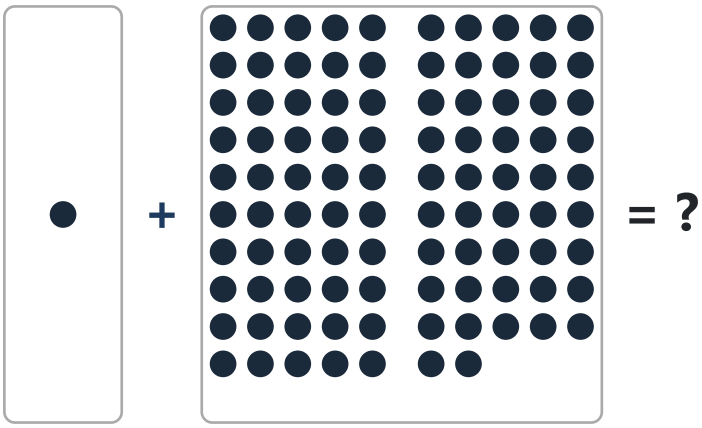

A) 97

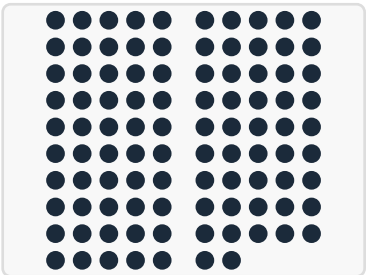

B) 98

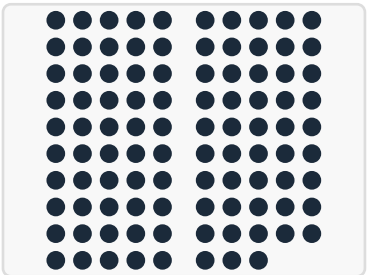

C) 100

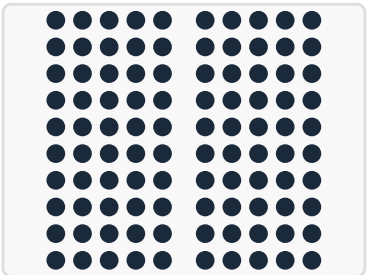

End of Add 1-100 — No. 1

Add 1-100 — No. 1 - Answer Key

1. A) 89	2. C) 75	3. A) 97	4. A) 102
5. A) 63	6. A) 94	7. B) 91	8. B) 63
9. A) 74	10. A) 108	11. A) 122	12. B) 98

Add 1-100

No. 2

12 Questions

Operations: Addition

Range: 1-100

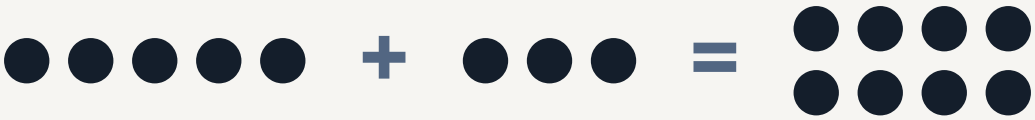

Supporting Differentiated Learning in Numeracy

Structured practice that supports skill development, growth, and confidence.

[1] *Based on research into differentiated instruction and numeracy progression.*

Add 1-100 — No. 2

Name: _____

1 **18 + 52 = ?**

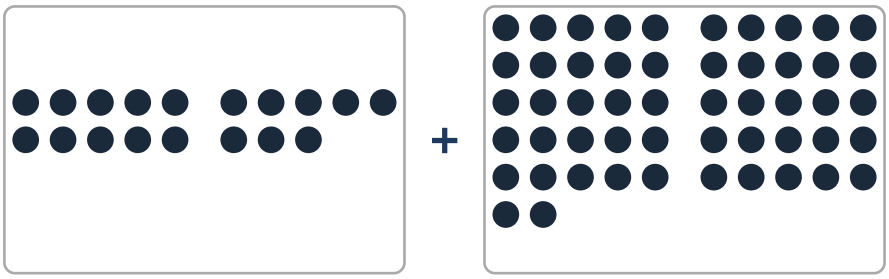

A) 67

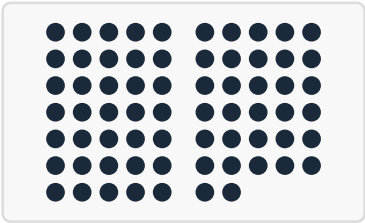

B) 70

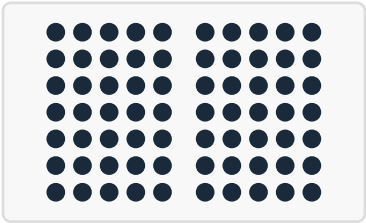

C) 72

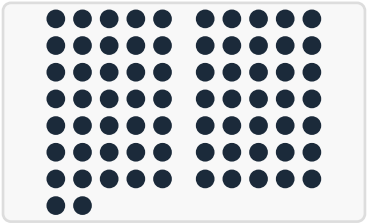

Add 1-100 — No. 2

Name: _____

2 **46 + 50 = ?**

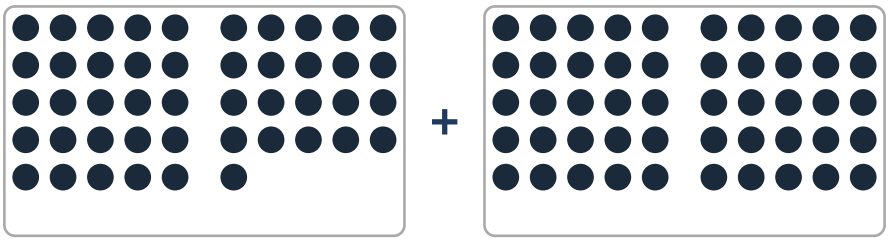

A) 99

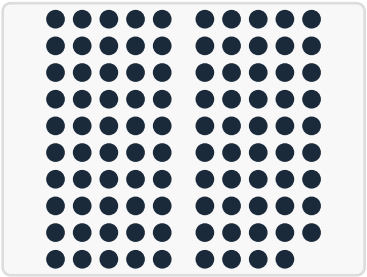

B) 98

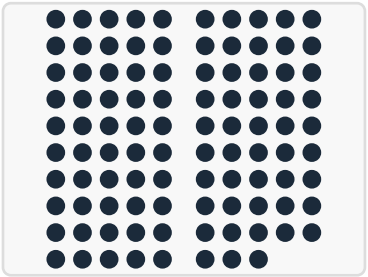

C) 96

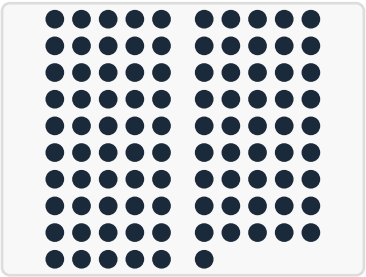

Add 1-100 — No. 2

Name: _____

3 **33 + 35 = ?**

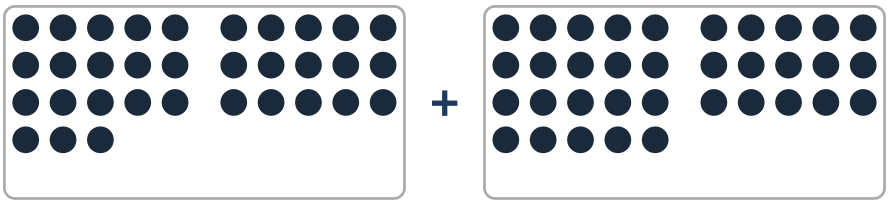

A) 66

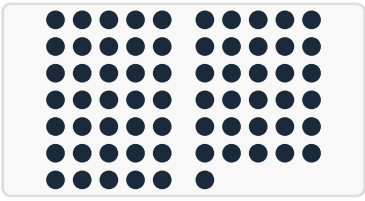

B) 68

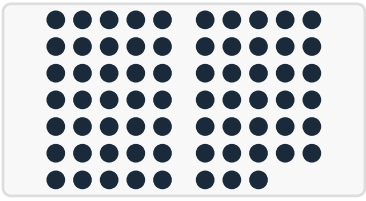

C) 70

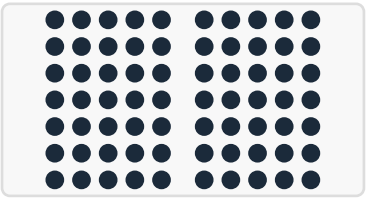

Add 1-100 — No. 2

Name: _____

4 **26 + 39 = ?**

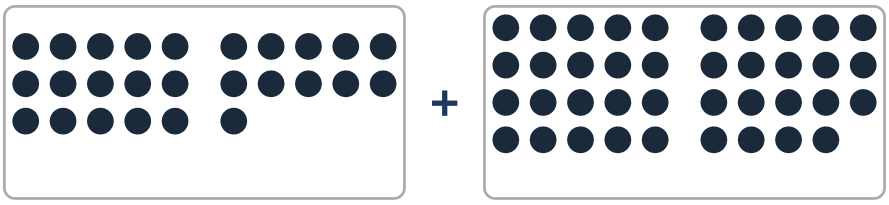

A) 66

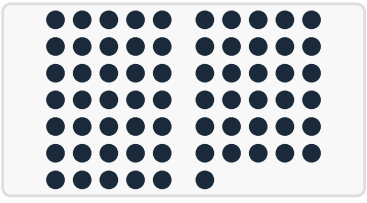

B) 65

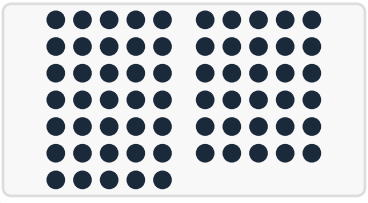

C) 63

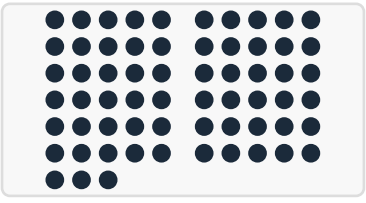

Add 1-100 — No. 2

Name: _____

5

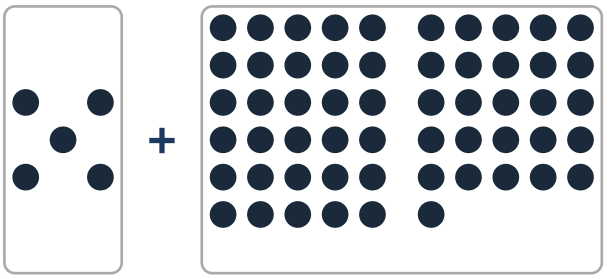

5 + 56 = ?

= ?

A) 61

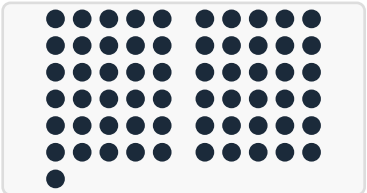

B) 63

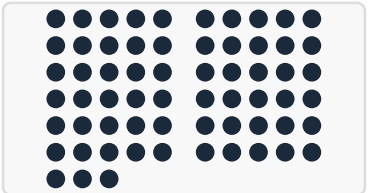

C) 64

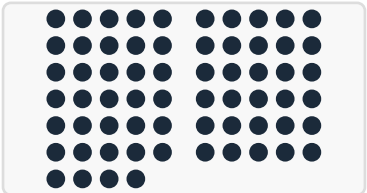

Add 1-100 — No. 2

Name: _____

6 **3 + 98 = ?**

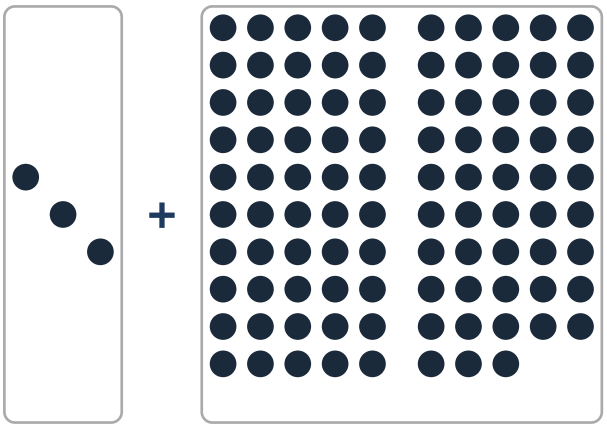

A) 100

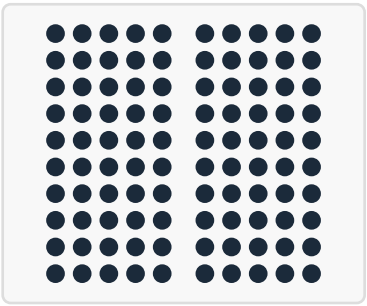

B) 98

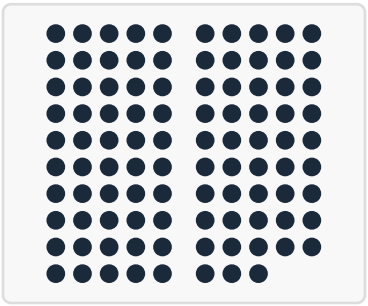

C) 101

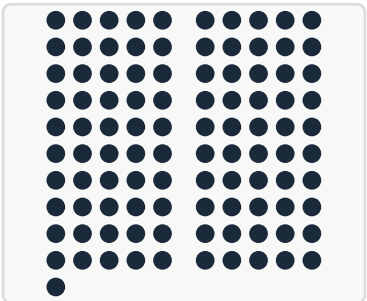

Add 1-100 — No. 2

Name: _____

7 **10 + 4 = ?**

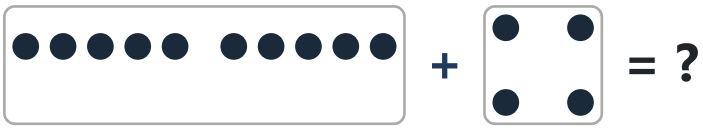

A) 14

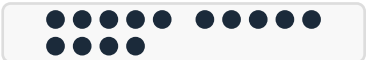

B) 11

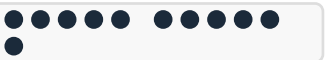

C) 12

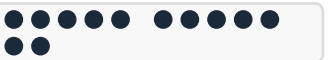

Add 1-100 — No. 2

Name: _____

8 **41 + 55 = ?**

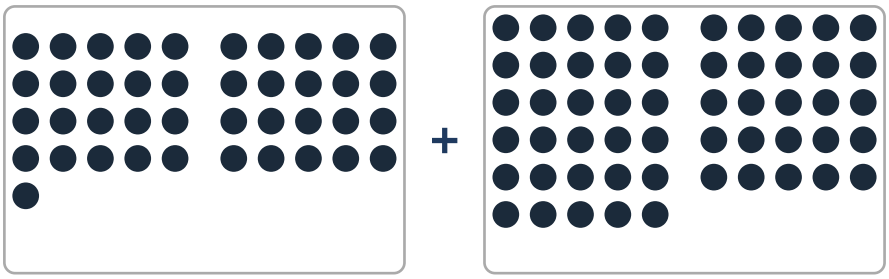

A) 98

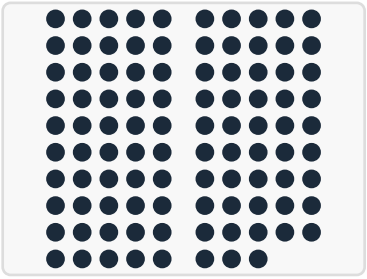

B) 99

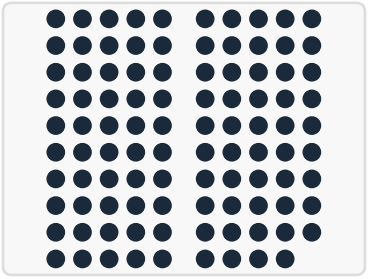

C) 96

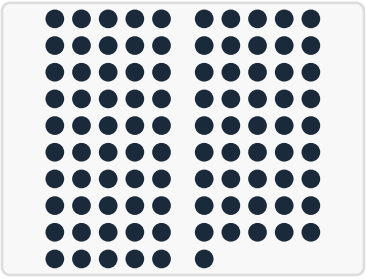

Add 1-100 — No. 2

Name: _____

9 **93 + 2 = ?**

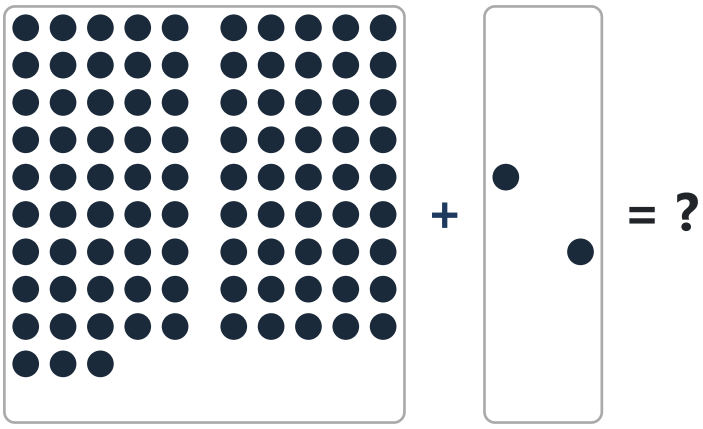

A) 97

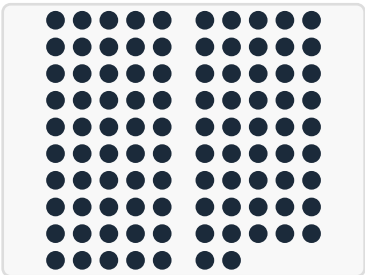

B) 93

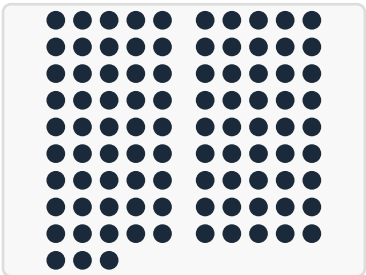

C) 95

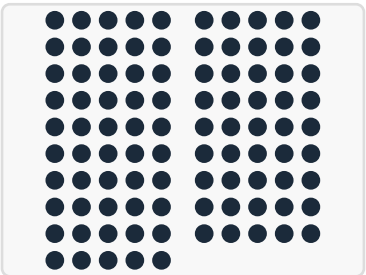

Add 1-100 — No. 2

Name: _____

10 **9 + 9 = ?**

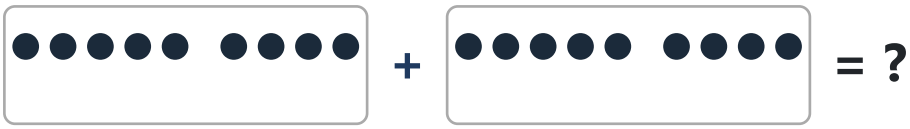

A) 21

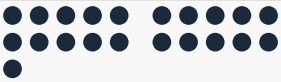

B) 18

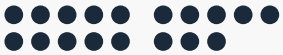

C) 20

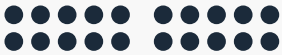

Add 1-100 — No. 2

Name: _____

11 **41 + 95 = ?**

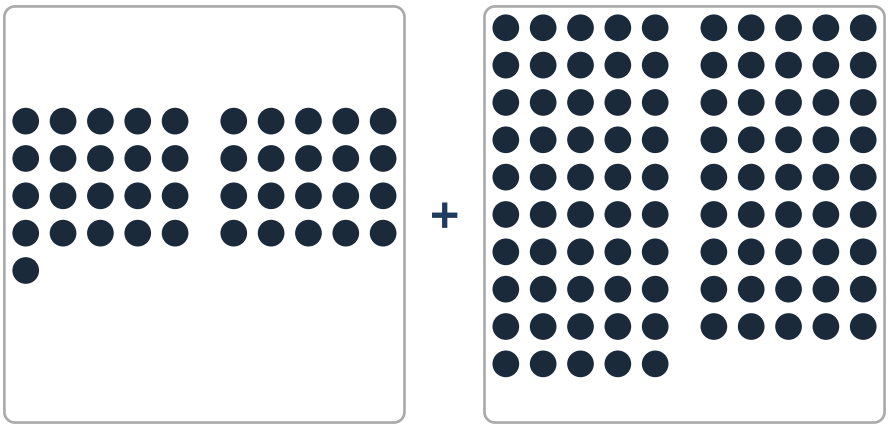

A) 136

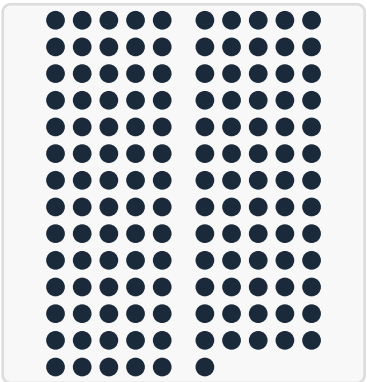

B) 138

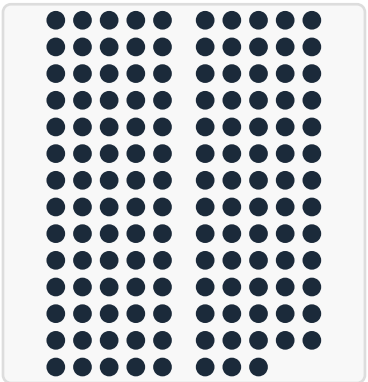

C) 135

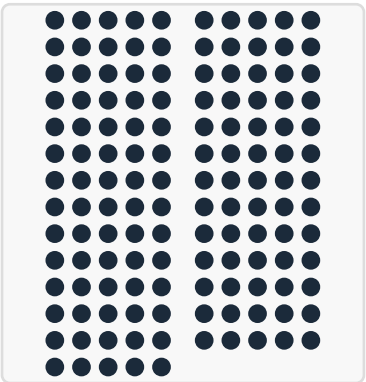

Add 1-100 — No. 2

Name: _____

12

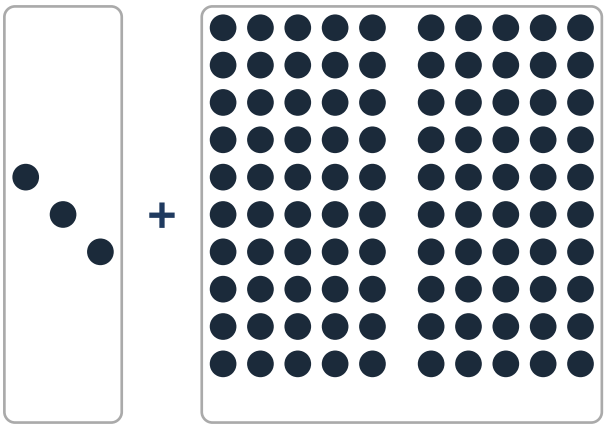

3 + 100 = ?

= ?

A) 105

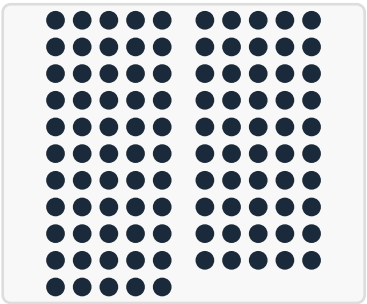

B) 103

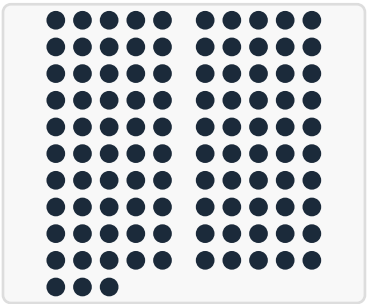

C) 100

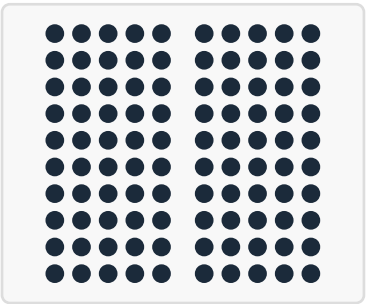

End of Add 1-100 — No. 2

Add 1-100 — No. 2 - Answer Key

1. B) 70	2. C) 96	3. B) 68	4. B) 65
5. A) 61	6. C) 101	7. A) 14	8. C) 96
9. C) 95	10. B) 18	11. A) 136	12. B) 103

Add 1-100

No. 3

12 Questions

Operations: Addition

Range: 1-100

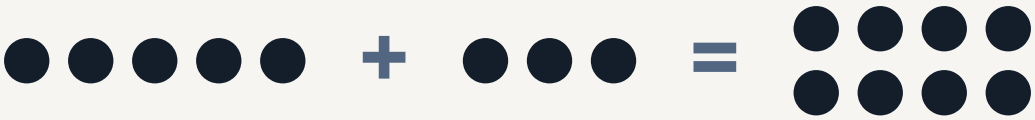

Supporting Differentiated Learning in Numeracy

Structured practice that supports skill development, growth, and confidence.

[1] *Based on research into differentiated instruction and numeracy progression.*

Add 1-100 — No. 3

Name: _____

1 69 + 93 = ?

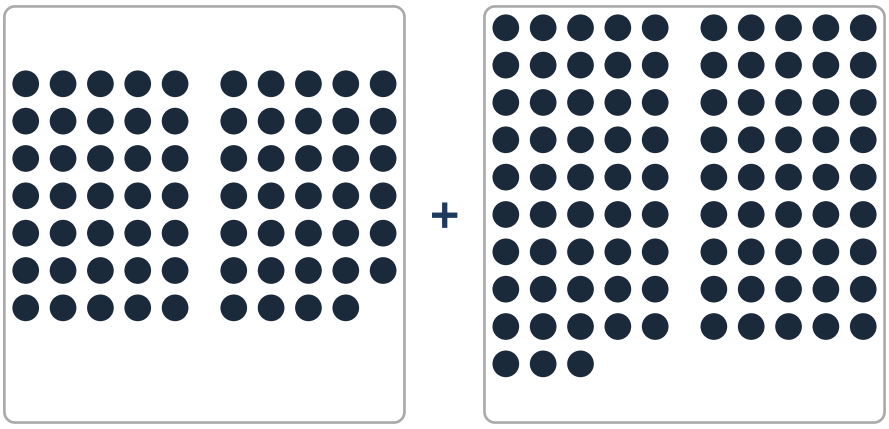

A) 161

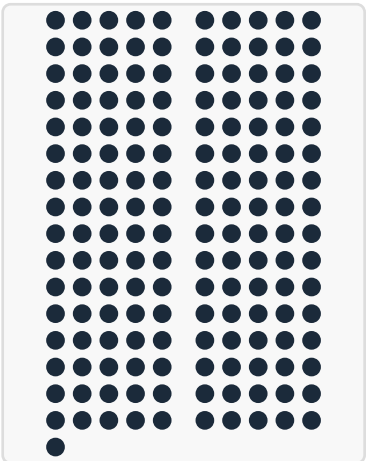

B) 162

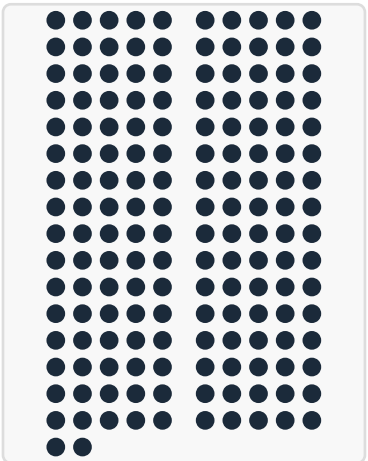

C) 164

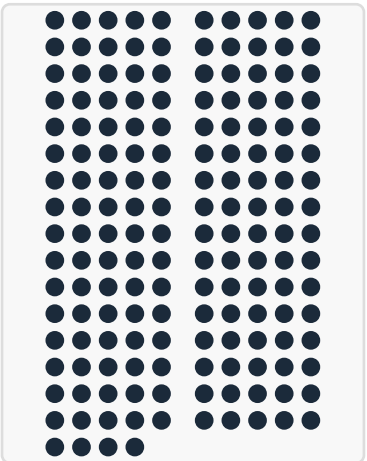

Add 1-100 — No. 3

Name: _____

2 **31 + 49 = ?**

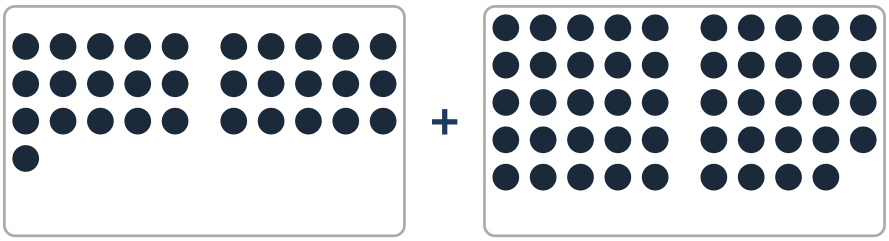

A) 77

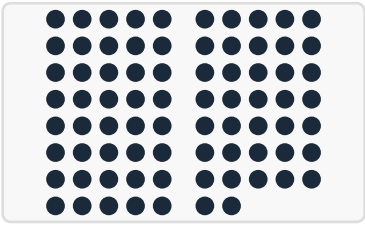

B) 80

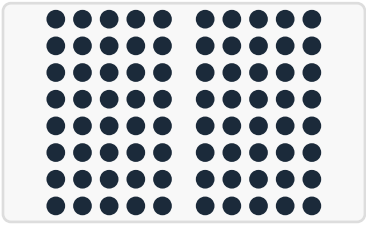

C) 79

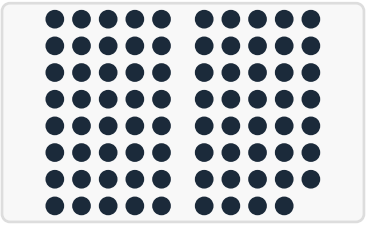

Add 1-100 — No. 3

Name: _____

3 **50 + 42 = ?**

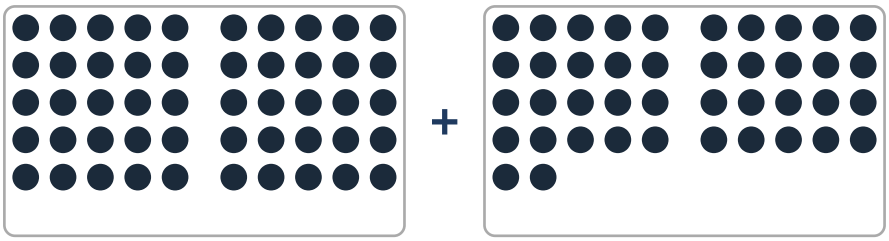

A) 91

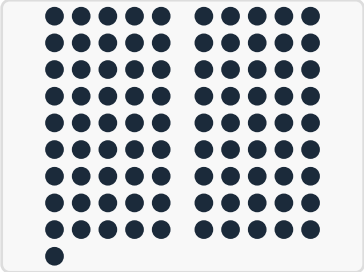

B) 92

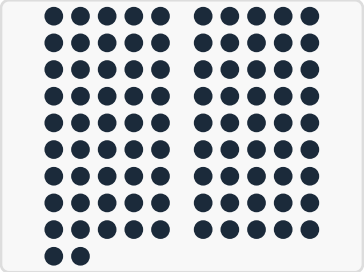

C) 95

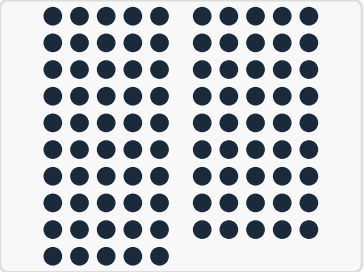

Add 1-100 — No. 3

Name: _____

4 **9 + 15 = ?**

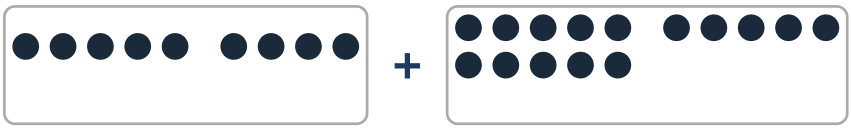

A) 26

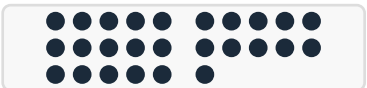

B) 27

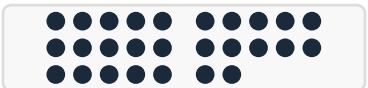

C) 24

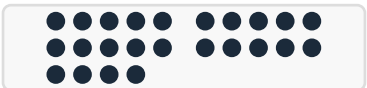

Add 1-100 — No. 3

Name: _____

5 **52 + 67 = ?**

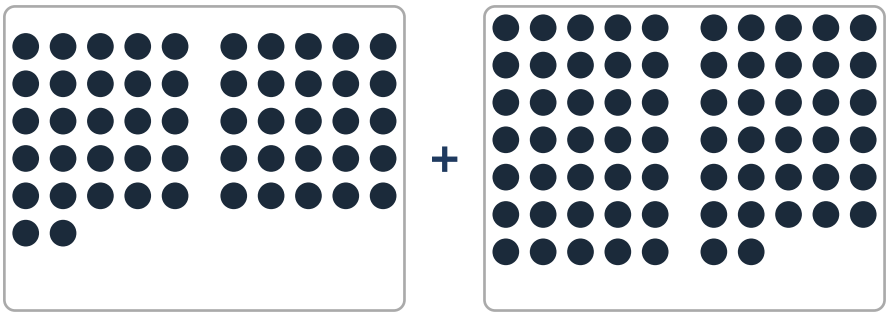

A) 122

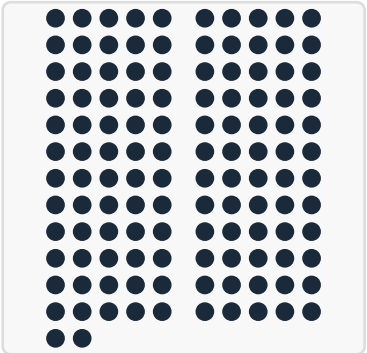

B) 119

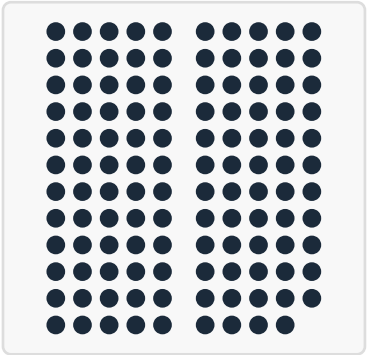

C) 118

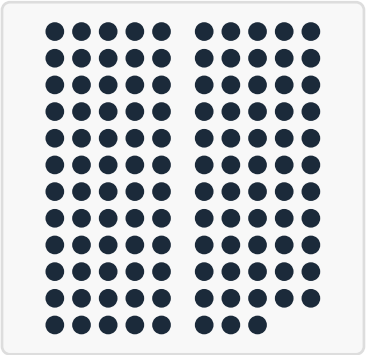

Add 1-100 — No. 3

Name: _____

6 **66 + 74 = ?**

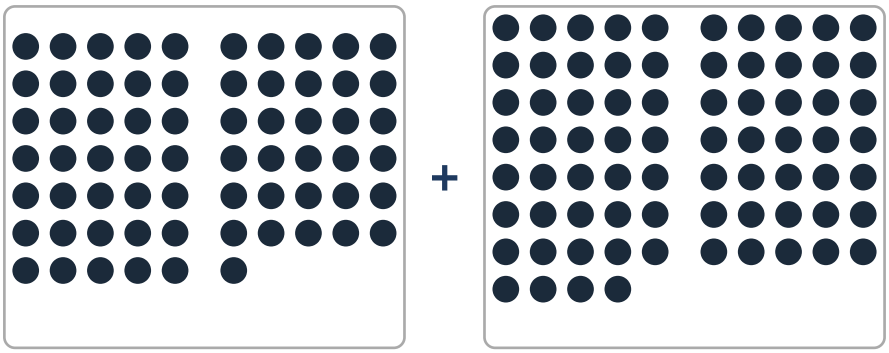

A) 139

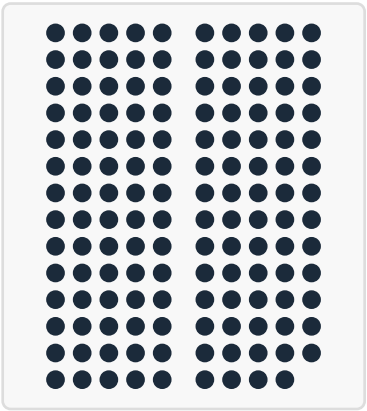

B) 143

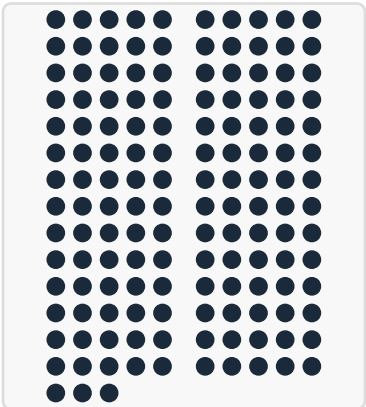

C) 140

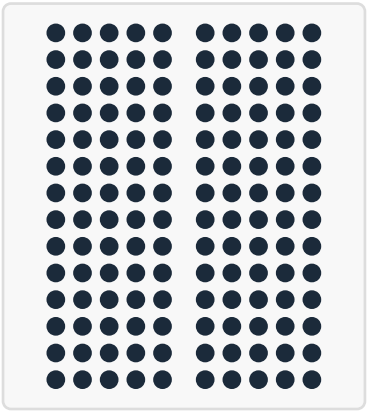

Add 1-100 — No. 3

Name: _____

7 **23 + 36 = ?**

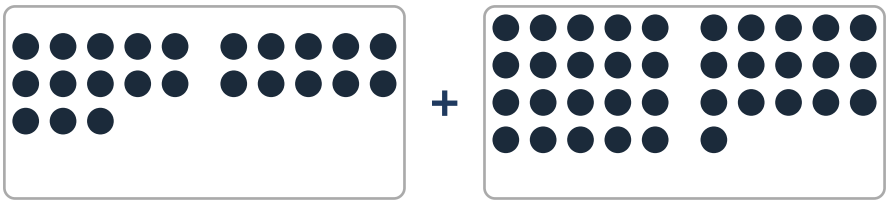

A) 58

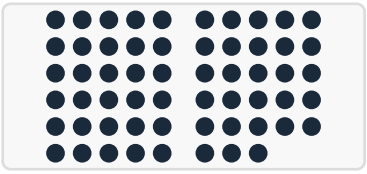

B) 59

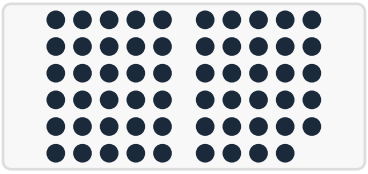

C) 56

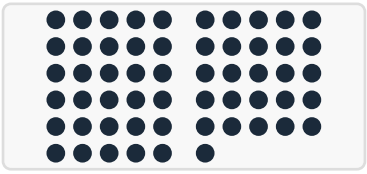

Add 1-100 — No. 3

Name: _____

8 **49 + 30 = ?**

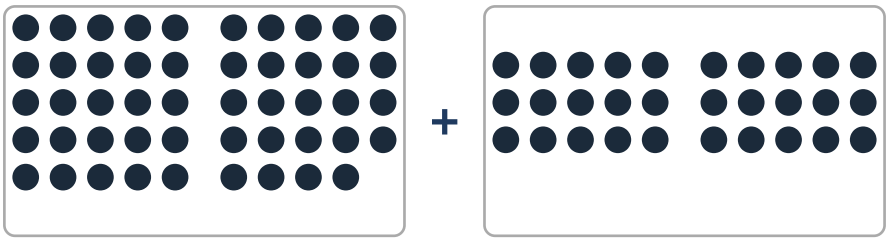

A) 79

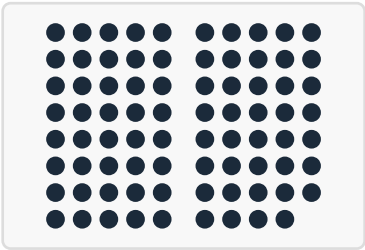

B) 82

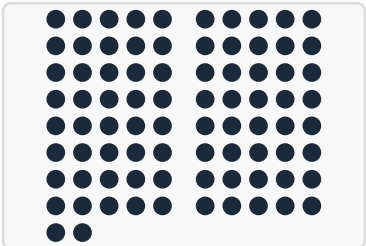

C) 81

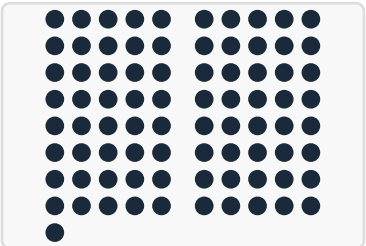

Add 1-100 — No. 3

Name: _____

9 **53 + 9 = ?**

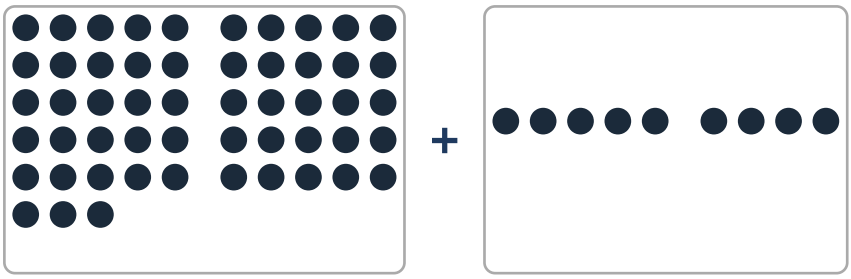

A) 62

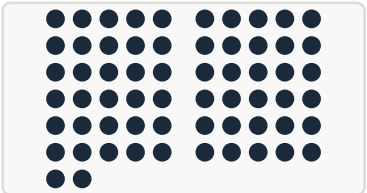

B) 65

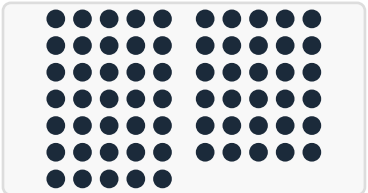

C) 60

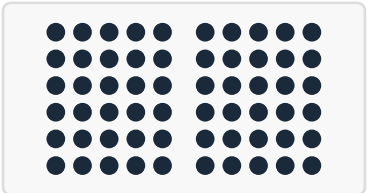

Add 1-100 — No. 3

Name: _____

10 **58 + 19 = ?**

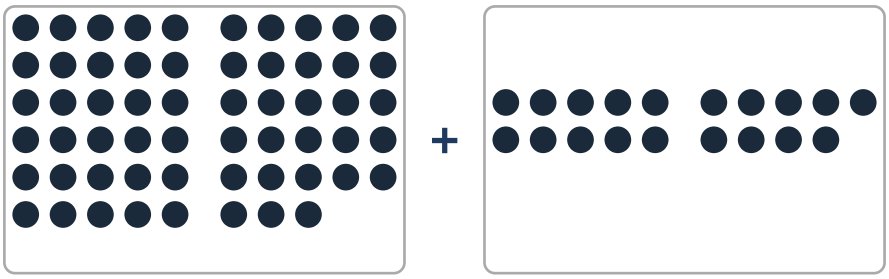

A) 77

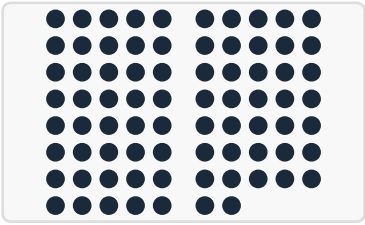

B) 74

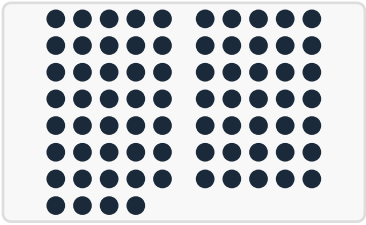

C) 76

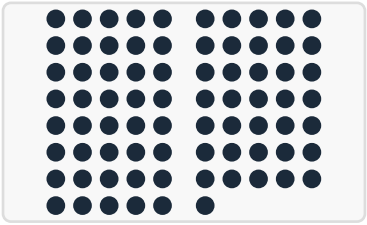

Add 1-100 — No. 3

Name: _____

11

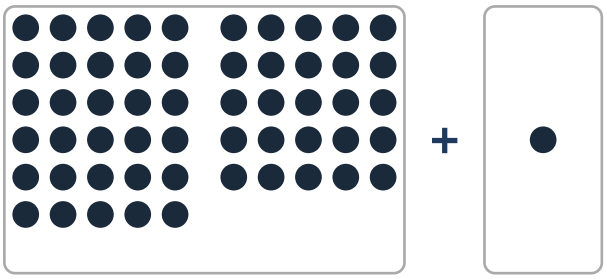

55 + 1 = ?

+

= ?

A) 56

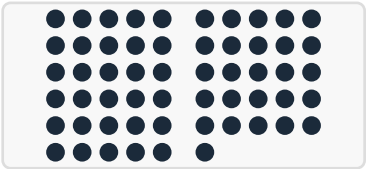

B) 55

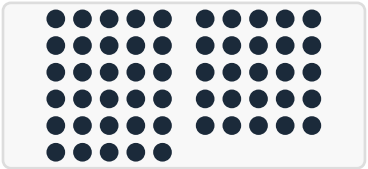

C) 57

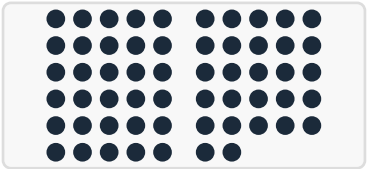

Add 1-100 — No. 3

Name: _____

12 **43 + 19 = ?**

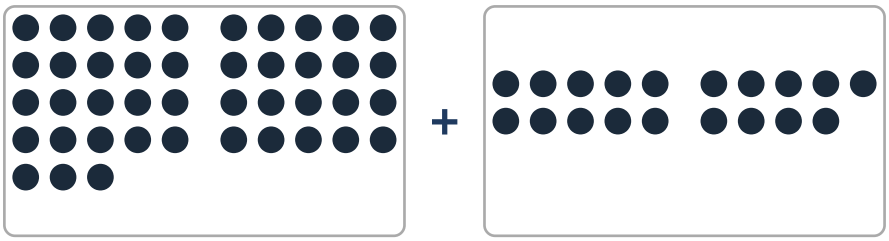

A) 60

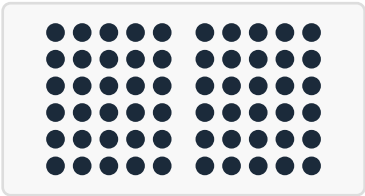

B) 63

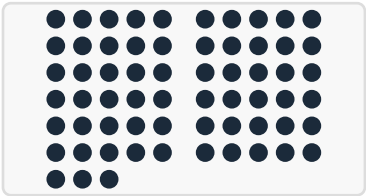

C) 62

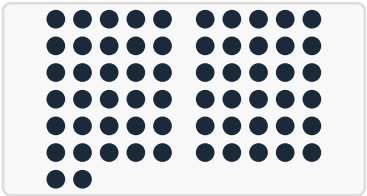

End of Add 1-100 — No. 3

Add 1-100 — No. 3 - Answer Key

1. B) 162	2. B) 80	3. B) 92	4. C) 24
5. B) 119	6. C) 140	7. B) 59	8. A) 79
9. A) 62	10. A) 77	11. A) 56	12. C) 62

Add 1-100

No. 4

12 Questions

Operations: Addition

Range: 1-100

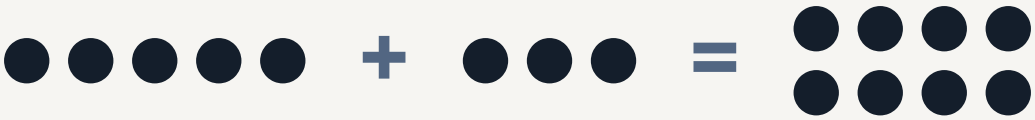

Supporting Differentiated Learning in Numeracy

Structured practice that supports skill development, growth, and confidence.

[1] *Based on research into differentiated instruction and numeracy progression.*

Add 1-100 — No. 4

Name: _____

1 **47 + 81 = ?**

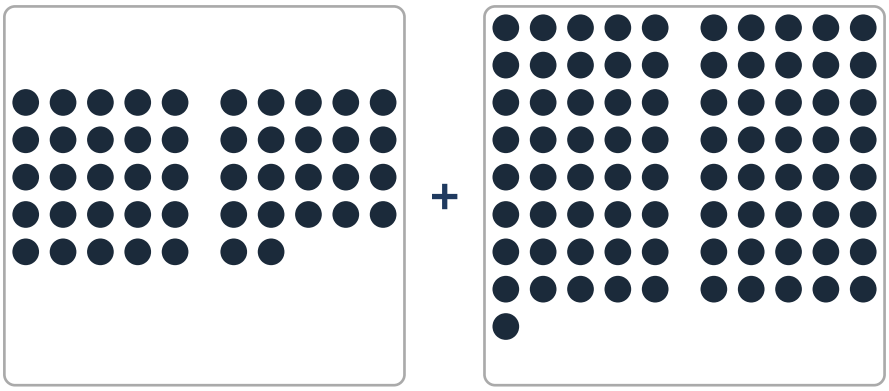

A) 130

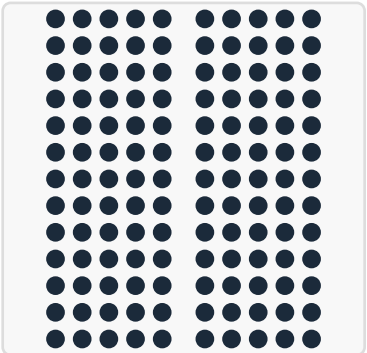

B) 129

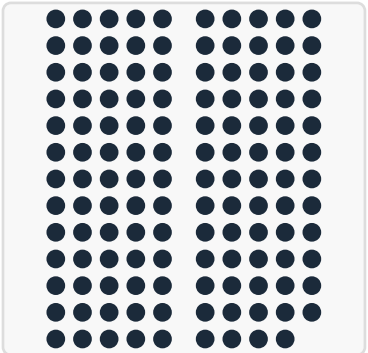

C) 128

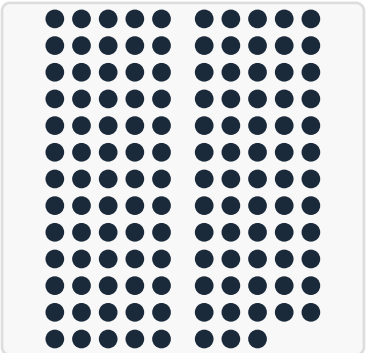

Add 1-100 — No. 4

Name: _____

2 **32 + 71 = ?**

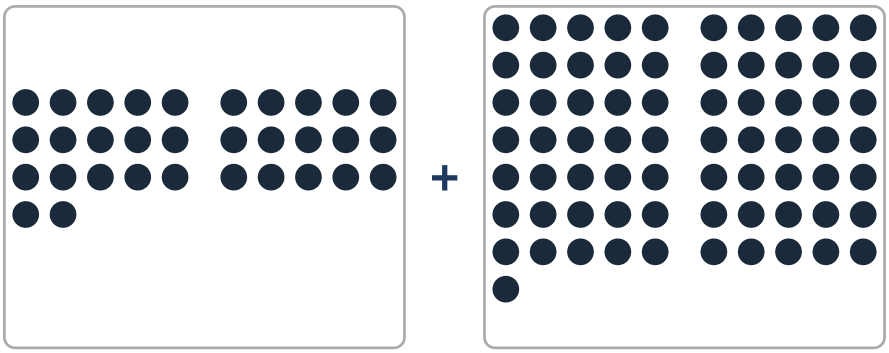

A) 102

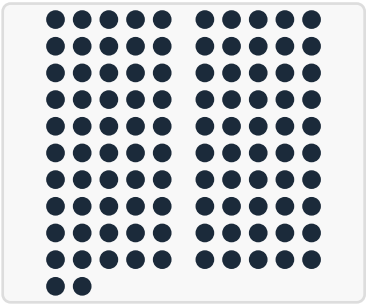

B) 103

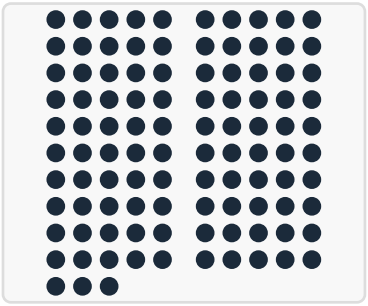

C) 104

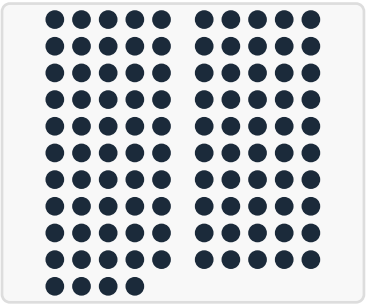

Add 1-100 — No. 4

Name: _____

3 **91 + 88 = ?**

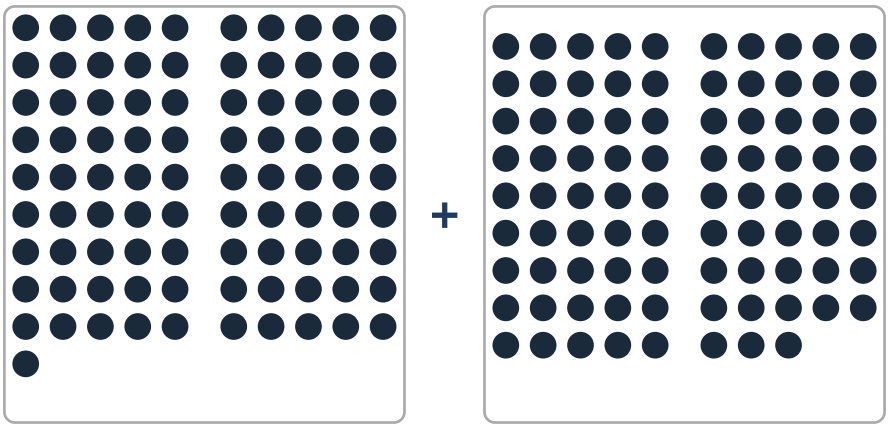

A) 180

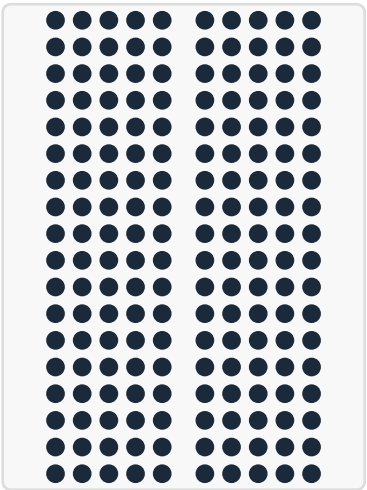

B) 179

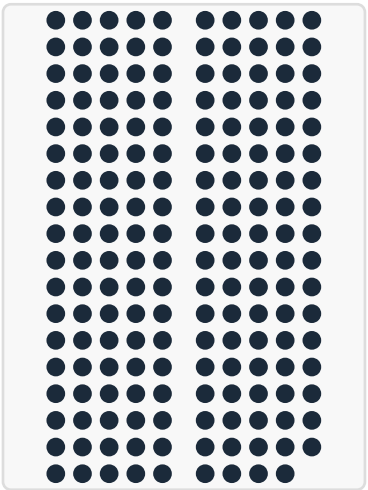

C) 178

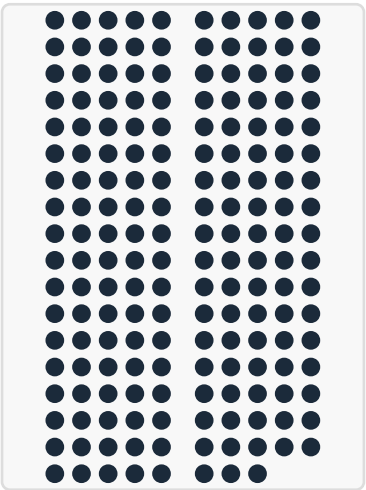

Add 1-100 — No. 4

Name: _____

4 **98 + 31 = ?**

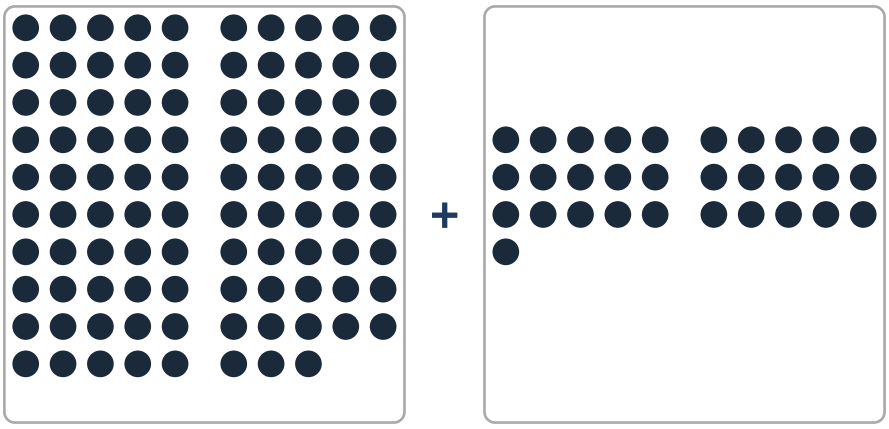

A) 132

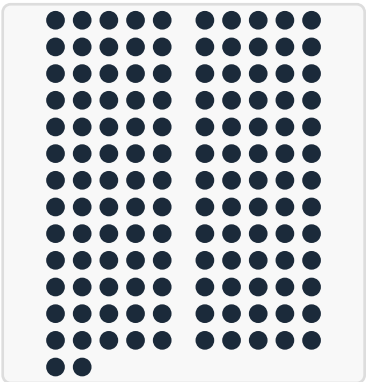

B) 127

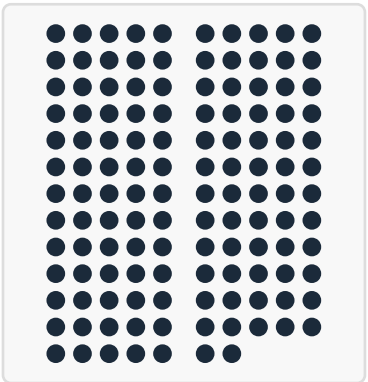

C) 129

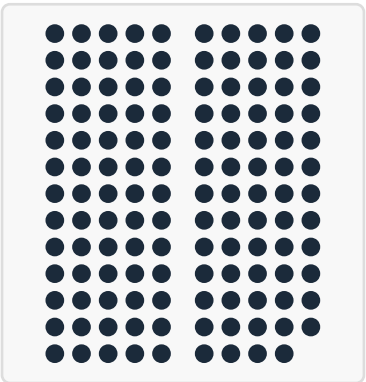

Add 1-100 — No. 4

Name: _____

5 **13 + 50 = ?**

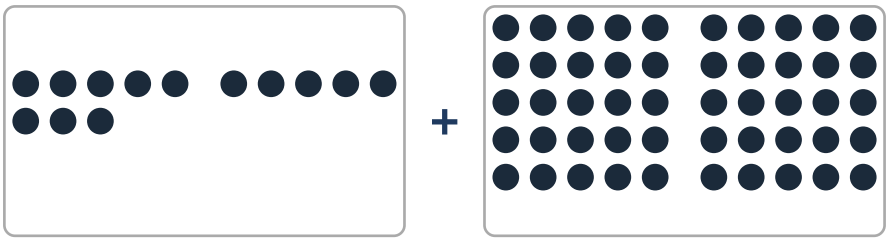

A) 66

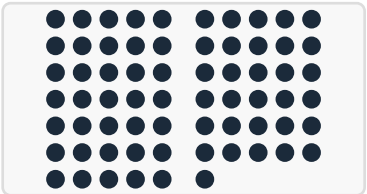

B) 63

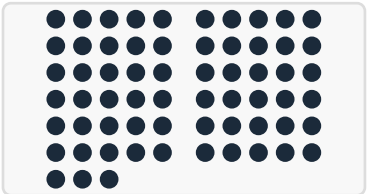

C) 61

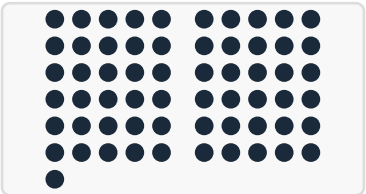

Add 1-100 — No. 4

Name: _____

6 **53 + 77 = ?**

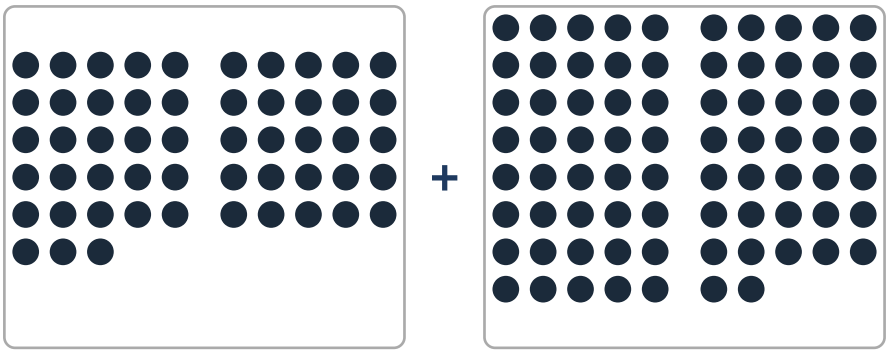

A) 130

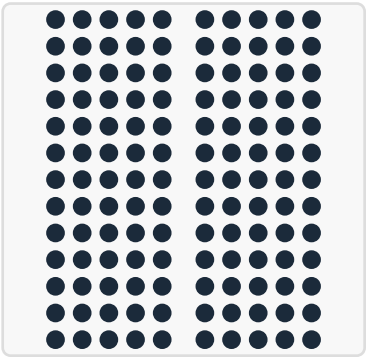

B) 129

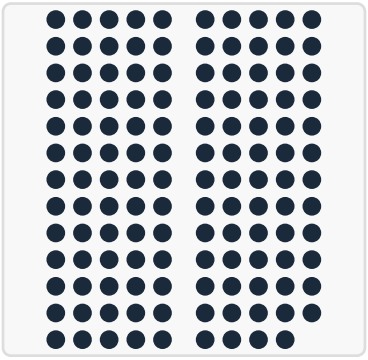

C) 127

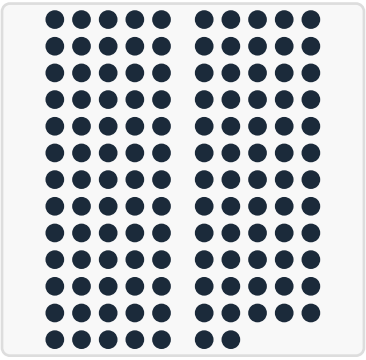

Add 1-100 — No. 4

Name: _____

7 22 + 82 = ?

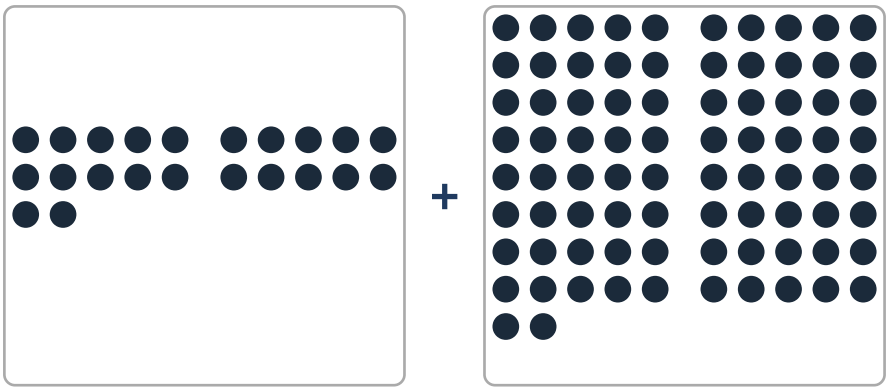

A) 101

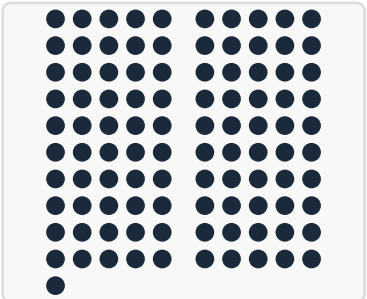

B) 106

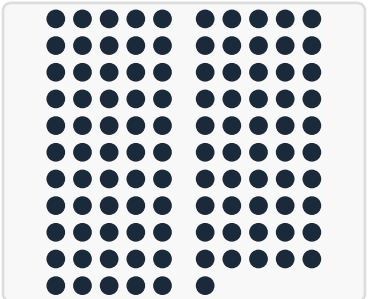

C) 104

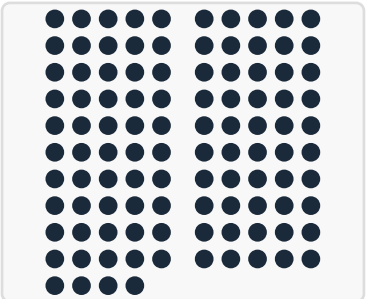

Add 1-100 — No. 4

Name: _____

8 **56 + 94 = ?**

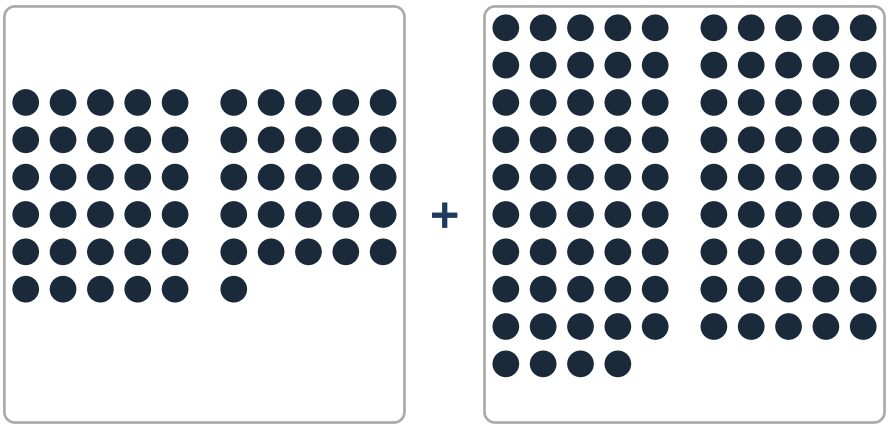

A) 150

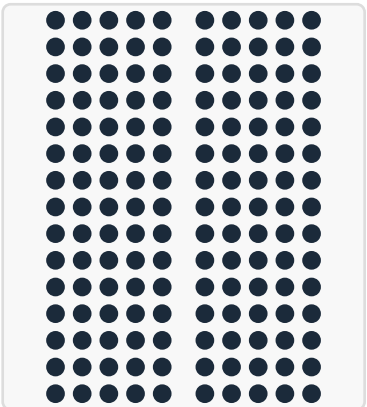

B) 149

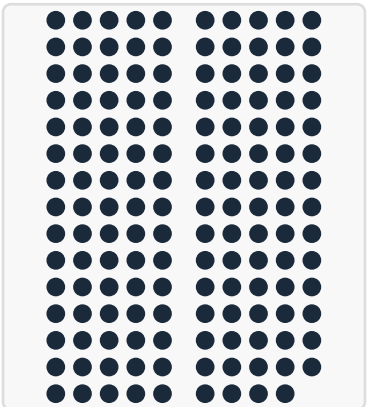

C) 147

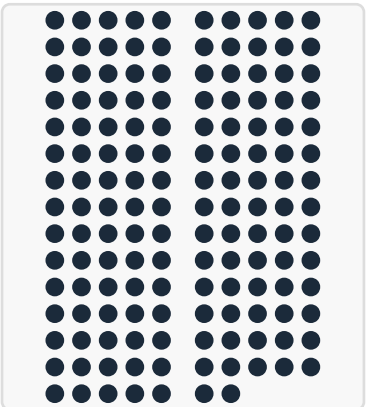

Add 1-100 — No. 4

Name: _____

9 **96 + 1 = ?**

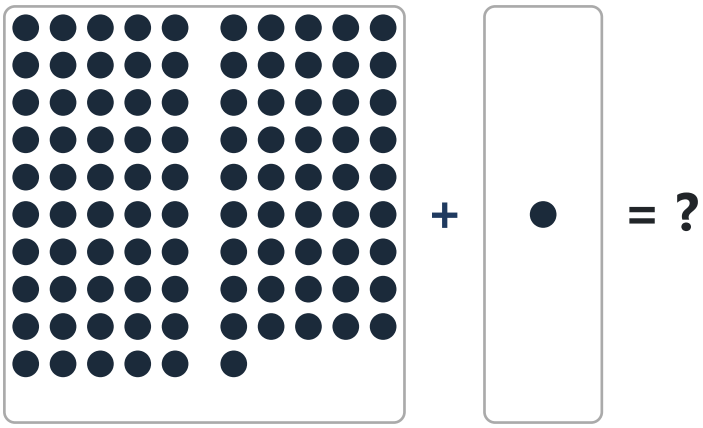

A) 97

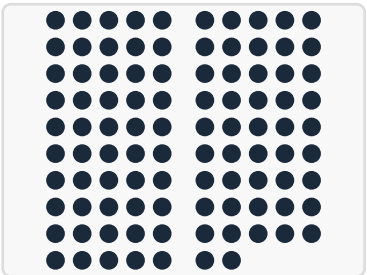

B) 94

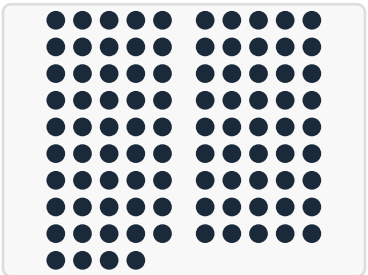

C) 96

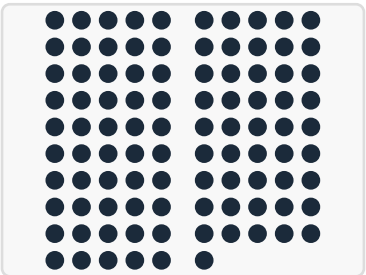

Add 1-100 — No. 4

Name: _____

10 **4 + 68 = ?**

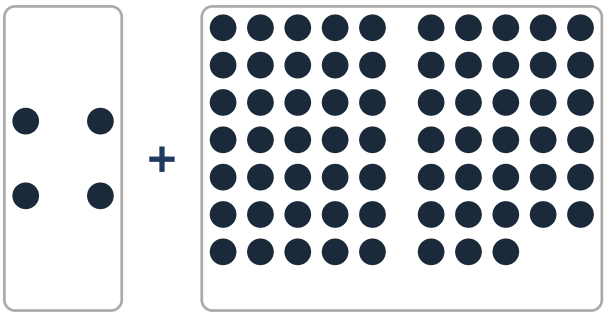

A) 69

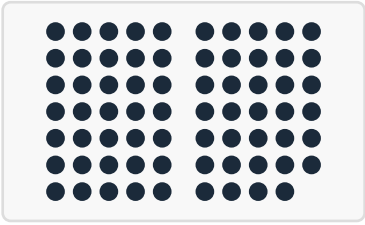

B) 72

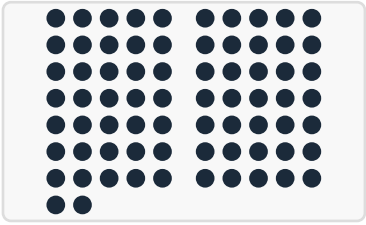

C) 71

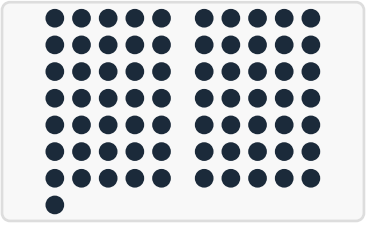

Add 1-100 — No. 4

Name: _____

11 **66 + 86 = ?**

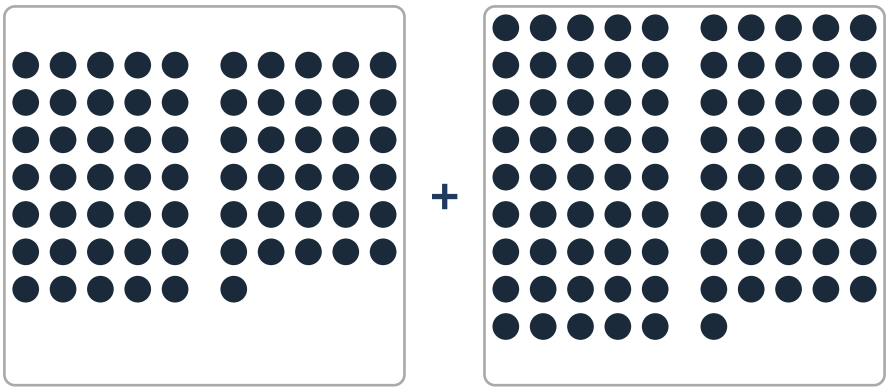

A) 152

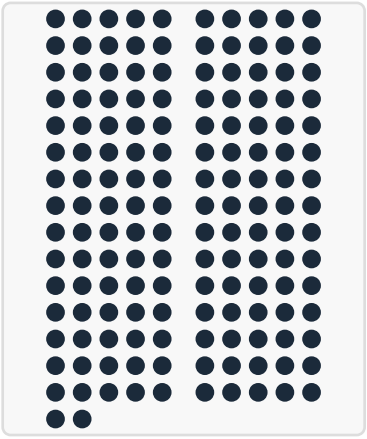

B) 149

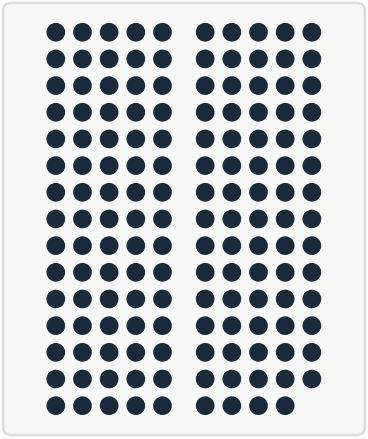

C) 154

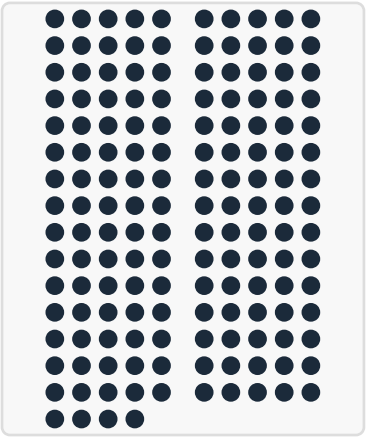

Add 1-100 — No. 4

Name: _____

12 **55 + 1 = ?**

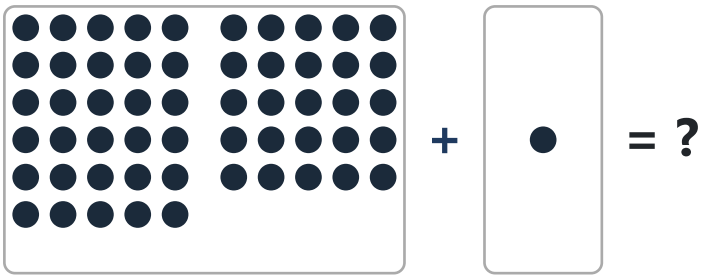

A) 55

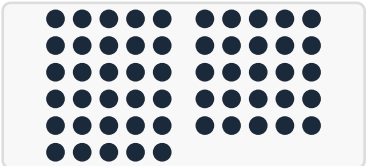

B) 56

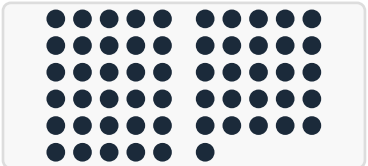

C) 54

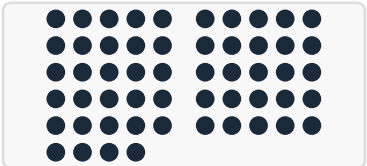

End of Add 1-100 — No. 4

Add 1-100 — No. 4 - Answer Key

1. C) 128	2. B) 103	3. B) 179	4. C) 129
5. B) 63	6. A) 130	7. C) 104	8. A) 150
9. A) 97	10. B) 72	11. A) 152	12. B) 56

Add 1-100

No. 5

12 Questions

Operations: Addition

Range: 1-100

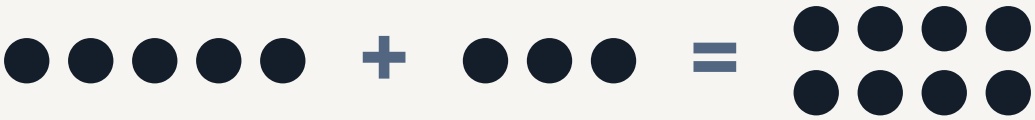

Supporting Differentiated Learning in Numeracy

Structured practice that supports skill development, growth, and confidence.

[1] *Based on research into differentiated instruction and numeracy progression.*

Add 1-100 — No. 5

Name: _____

1 **70 + 71 = ?**

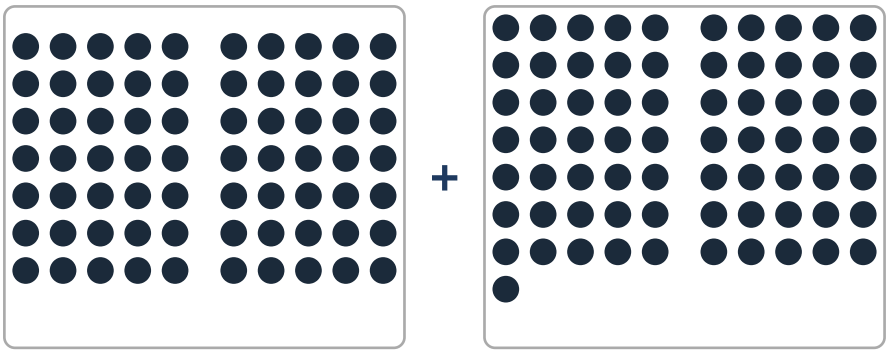

A) 142

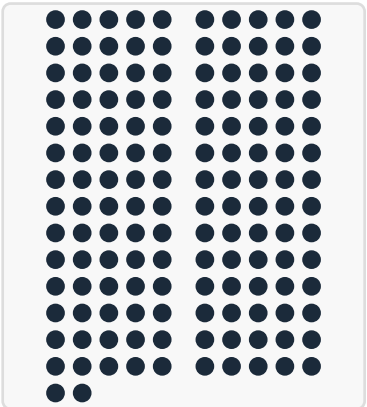

B) 139

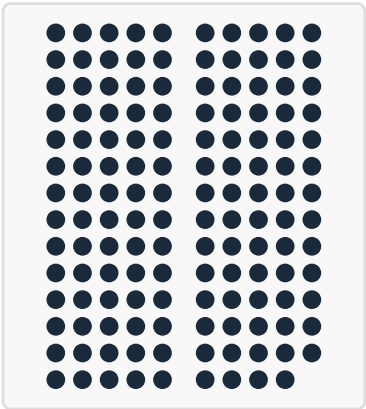

C) 141

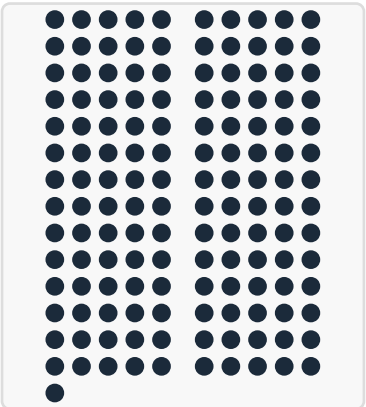

Add 1-100 — No. 5

Name: _____

2 **22 + 86 = ?**

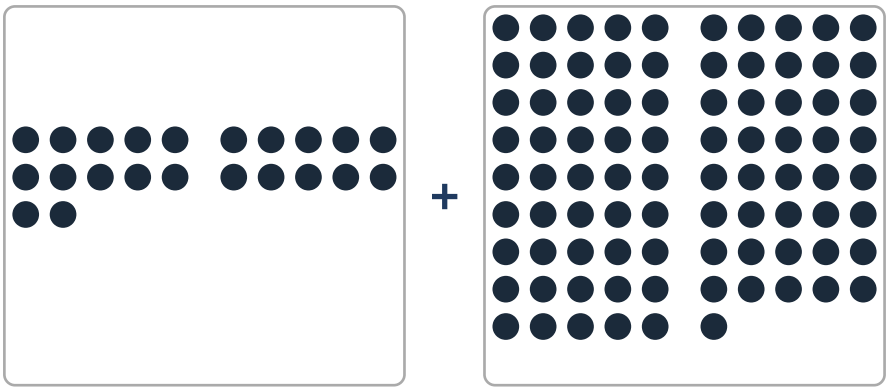

A) 108

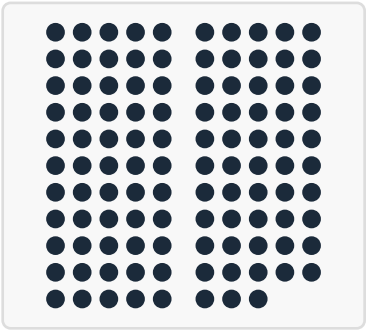

B) 111

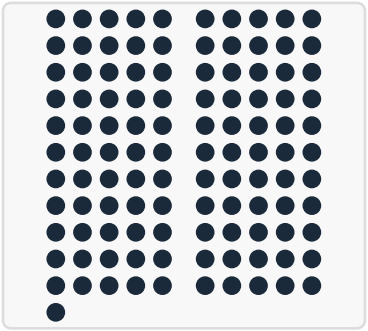

C) 105

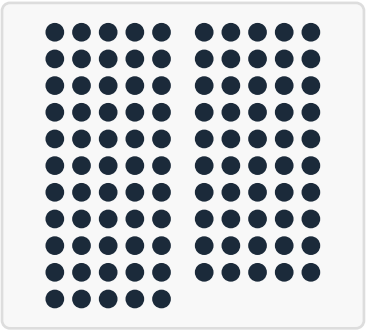

Add 1-100 — No. 5

Name: _____

3 **17 + 95 = ?**

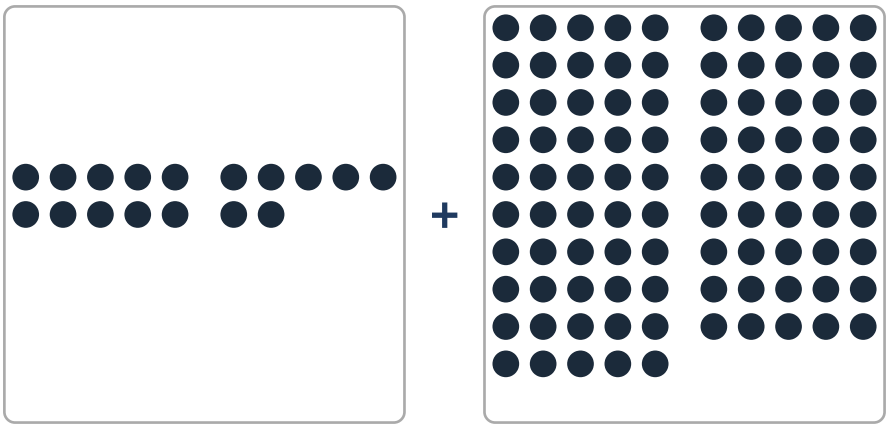

A) 112

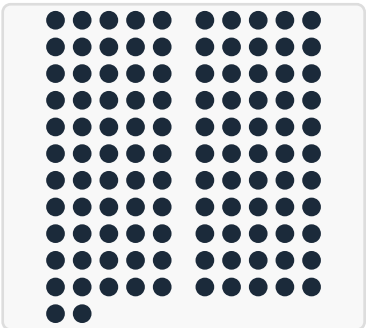

B) 115

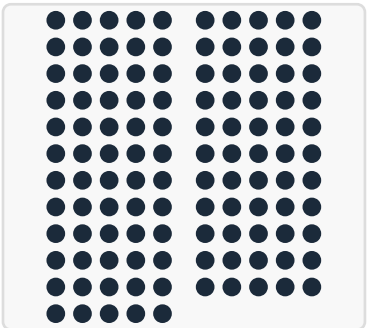

C) 113

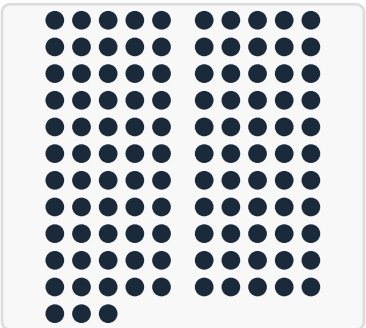

Add 1-100 — No. 5

Name: _____

4 **64 + 19 = ?**

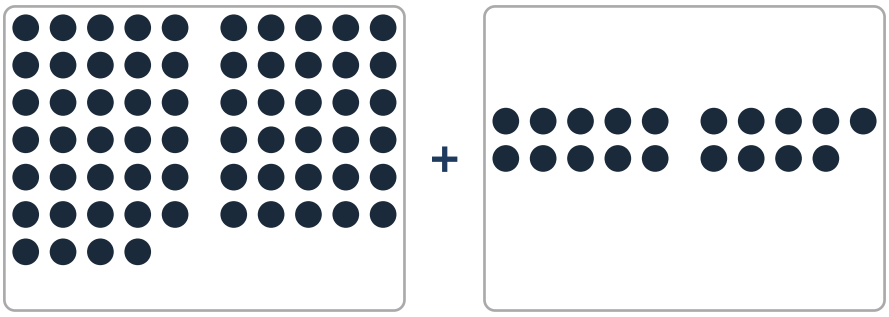

A) 84

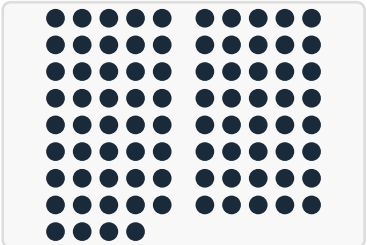

B) 81

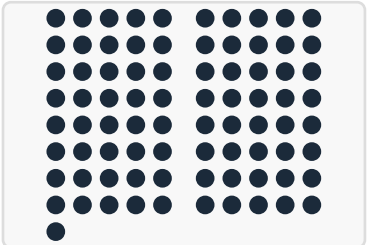

C) 83

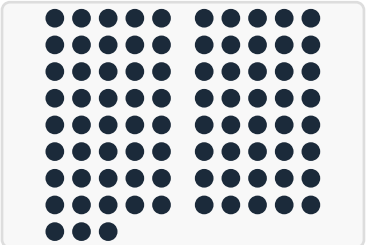

Add 1-100 — No. 5

Name: _____

5 **66 + 96 = ?**

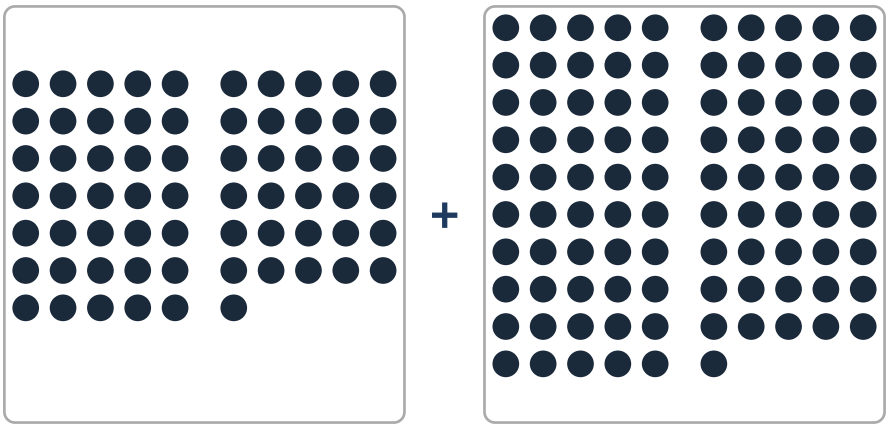

A) 165

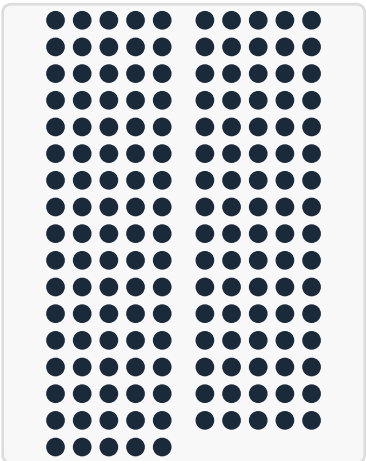

B) 162

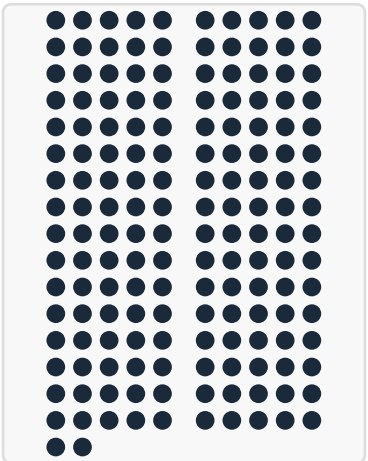

C) 159

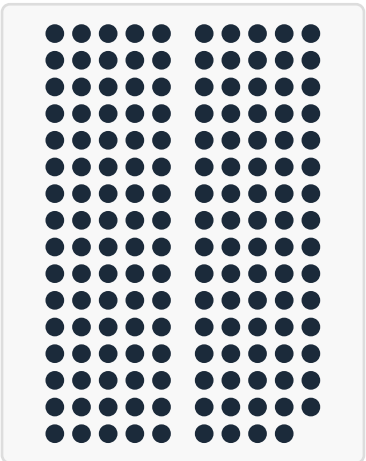

Add 1-100 — No. 5

Name: _____

6 **28 + 45 = ?**

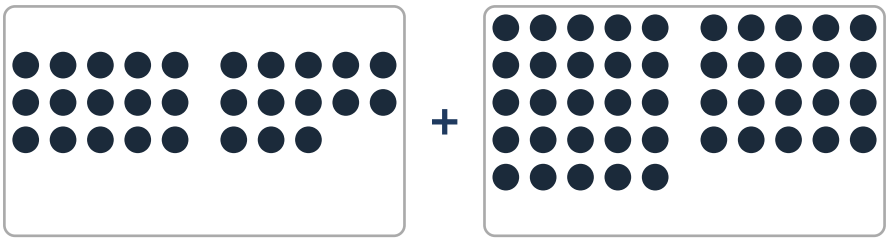

A) 70

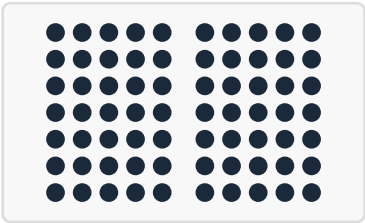

B) 73

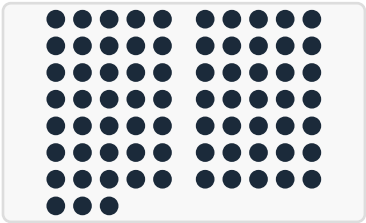

C) 72

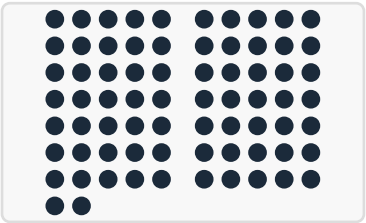

Add 1-100 — No. 5

Name: _____

7 **60 + 82 = ?**

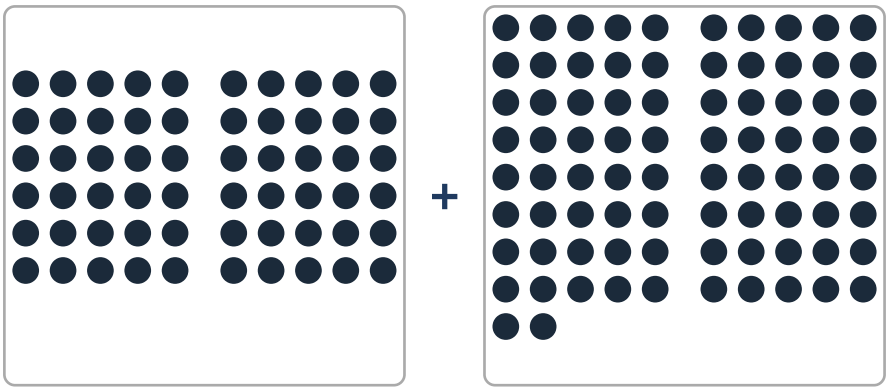

A) 140

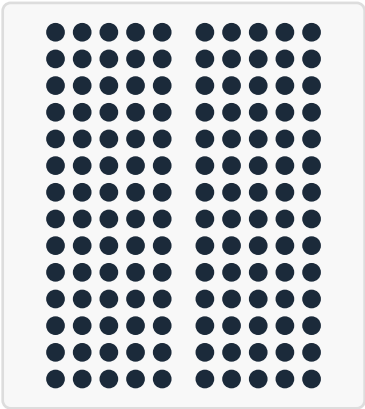

B) 143

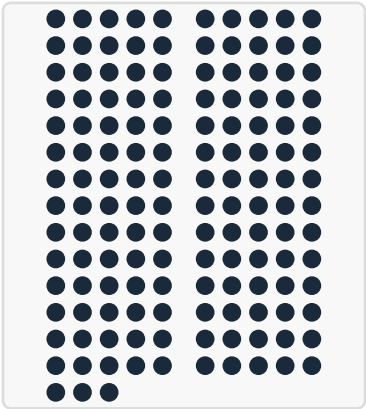

C) 142

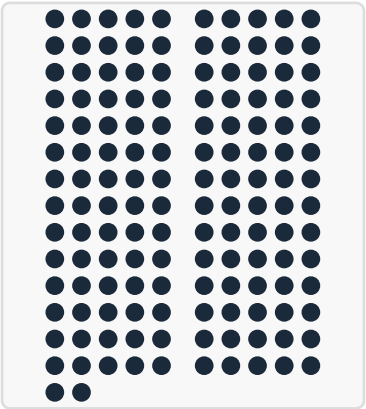

Add 1-100 — No. 5

Name: _____

8 **83 + 33 = ?**

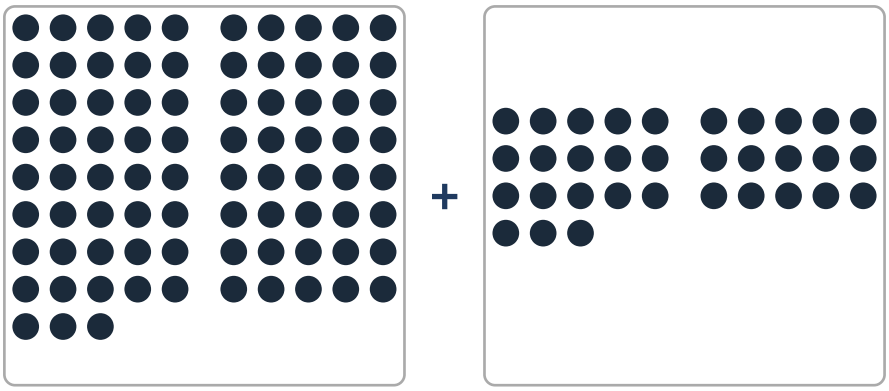

A) 116

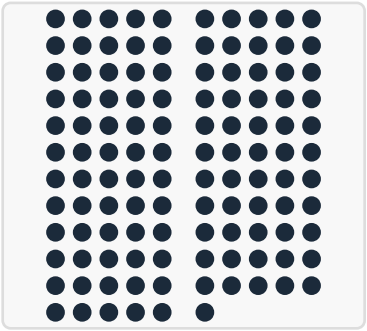

B) 114

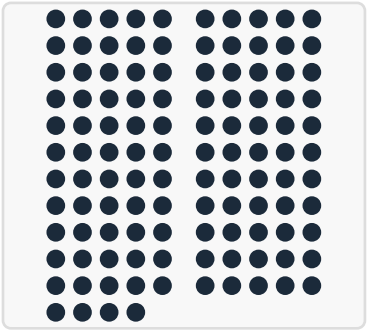

C) 117

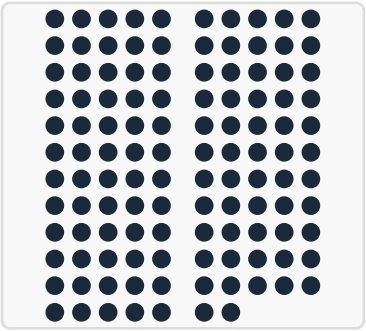

Add 1-100 — No. 5

Name: _____

9 **83 + 28 = ?**

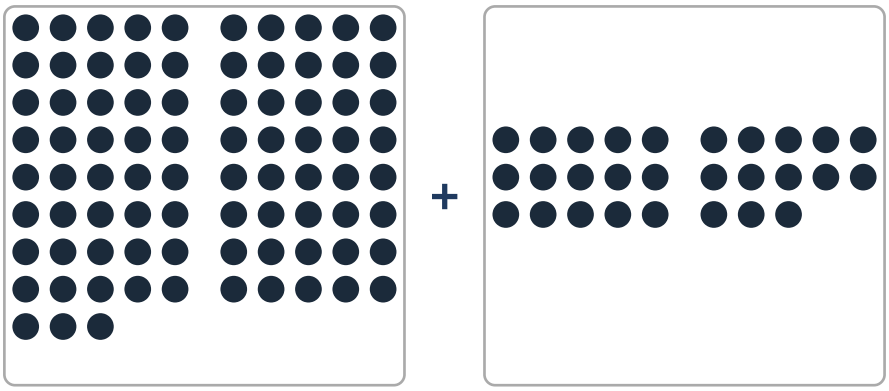

A) 114

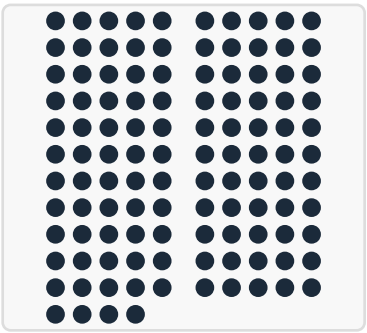

B) 112

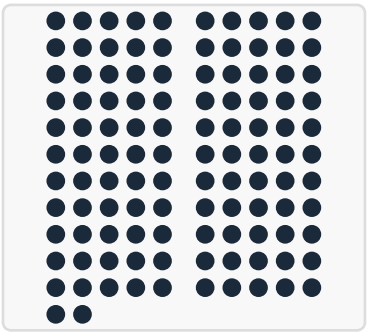

C) 111

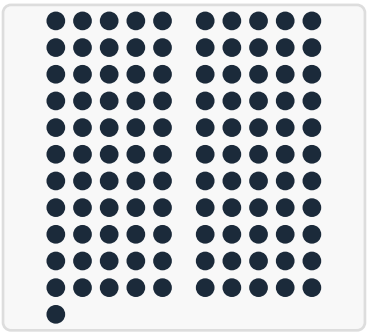

Add 1-100 — No. 5

Name: _____

10 **21 + 58 = ?**

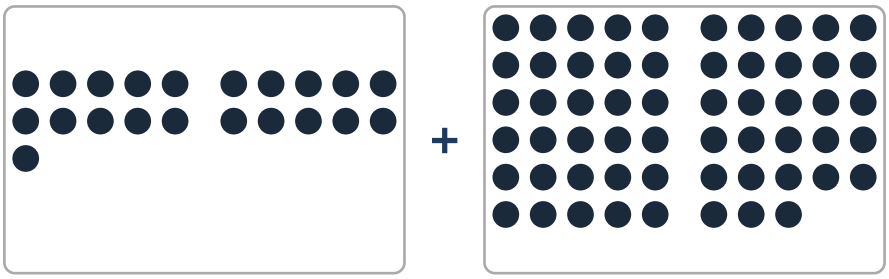

A) 82

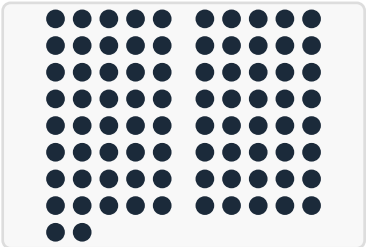

B) 80

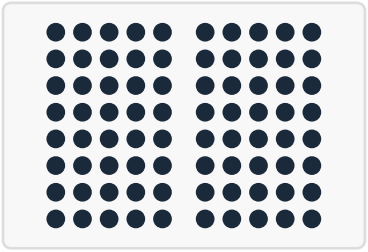

C) 79

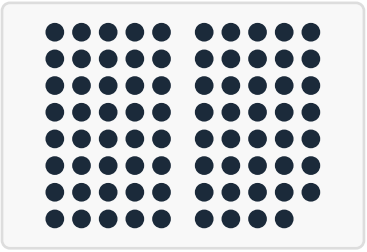

Add 1-100 — No. 5

Name: _____

11 **17 + 42 = ?**

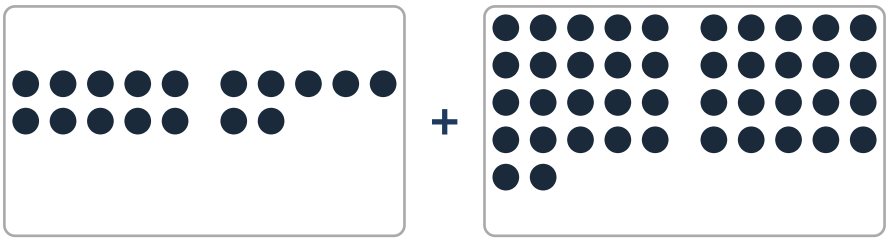

A) 59

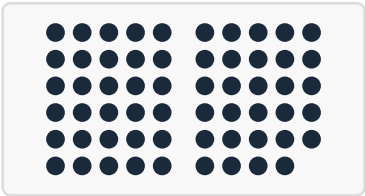

B) 62

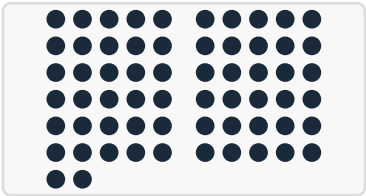

C) 58

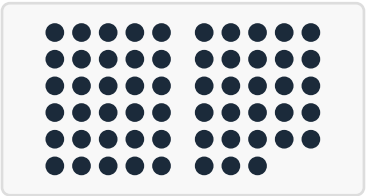

Add 1-100 — No. 5

Name: _____

12 **29 + 57 = ?**

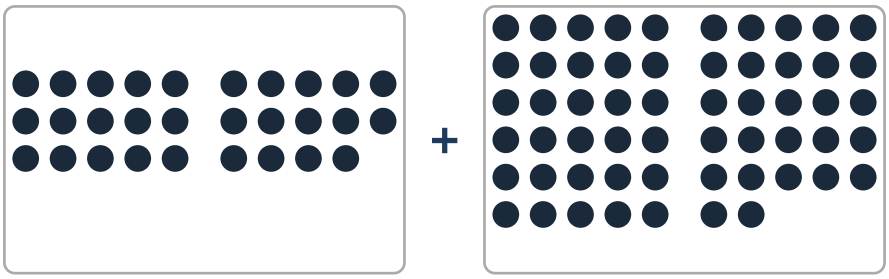

A) 86

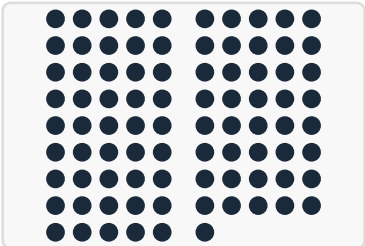

B) 84

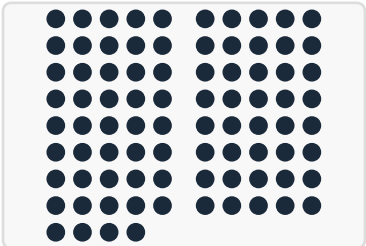

C) 83

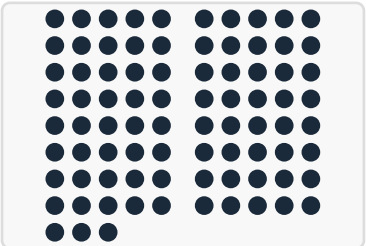

End of Add 1-100 — No. 5

Add 1-100 — No. 5 - Answer Key

1. C) 141	2. A) 108	3. A) 112	4. C) 83
5. B) 162	6. B) 73	7. C) 142	8. A) 116
9. C) 111	10. C) 79	11. A) 59	12. A) 86

Add 1-100

No. 6

12 Questions

Operations: Addition

Range: 1-100

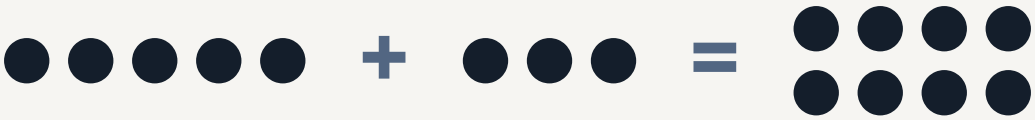

Supporting Differentiated Learning in Numeracy

Structured practice that supports skill development, growth, and confidence.

[1] *Based on research into differentiated instruction and numeracy progression.*

Add 1-100 — No. 6

Name: _____

1 **3 + 52 = ?**

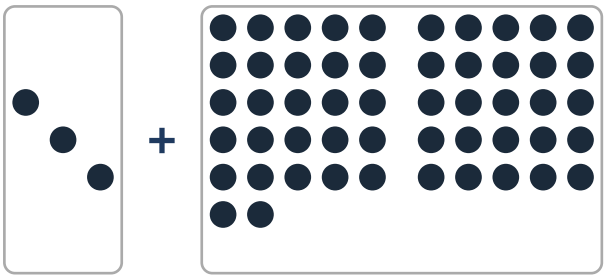

A) 52

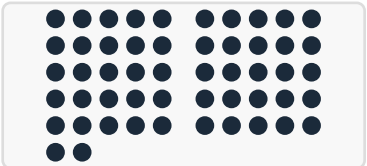

B) 53

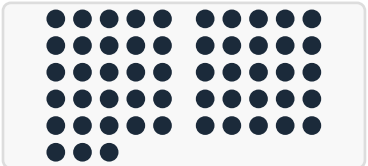

C) 55

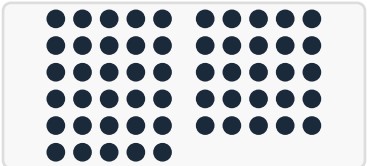

Add 1-100 — No. 6

Name: _____

2 **59 + 5 = ?**

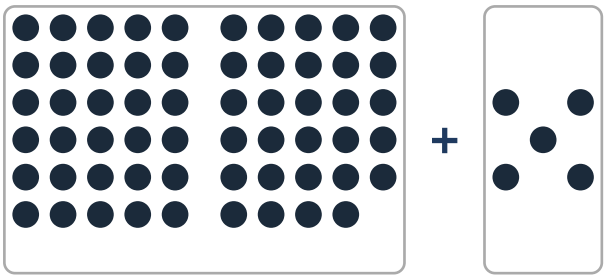

A) 64

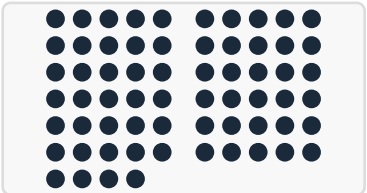

B) 66

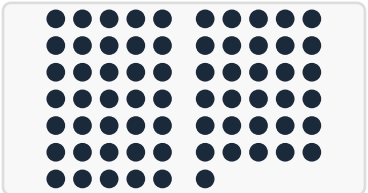

C) 63

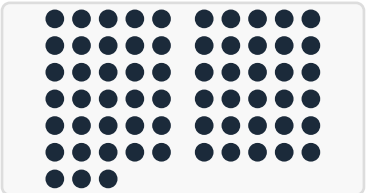

Add 1-100 — No. 6

Name: _____

3 **44 + 44 = ?**

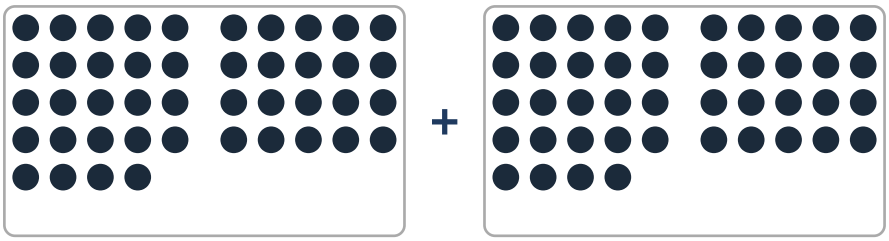

A) 86

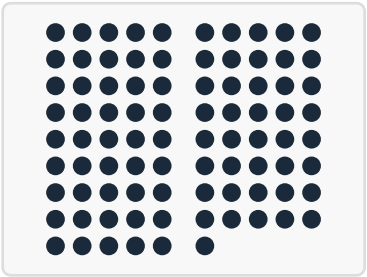

B) 88

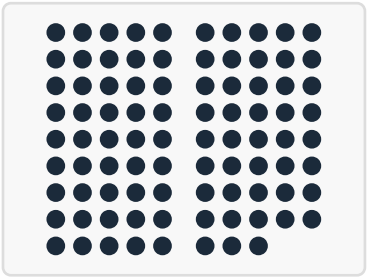

C) 91

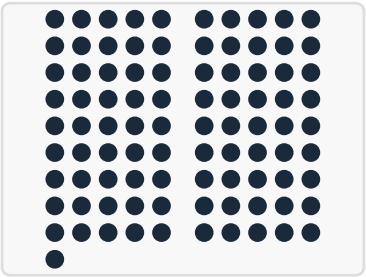

Add 1-100 — No. 6

Name: _____

4 **84 + 88 = ?**

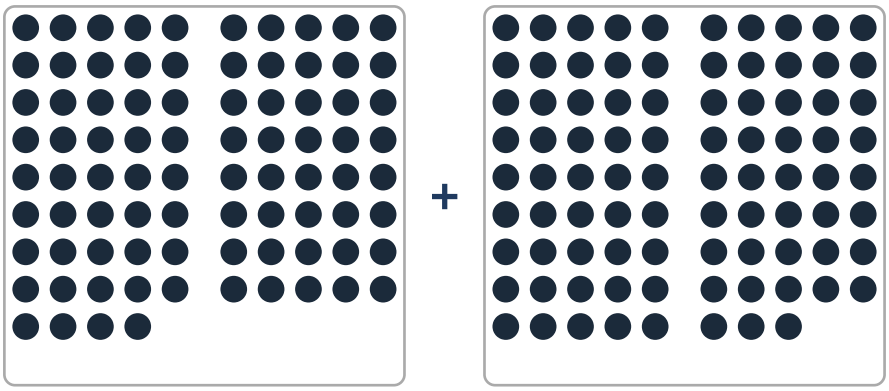

A) 172

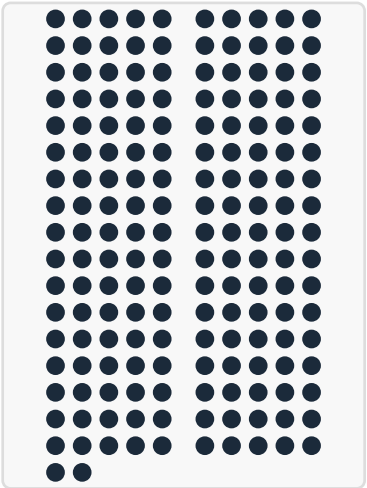

B) 169

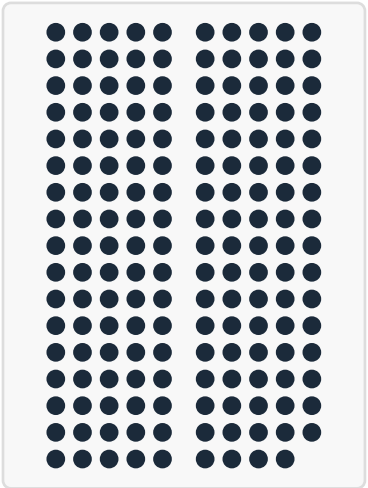

C) 174

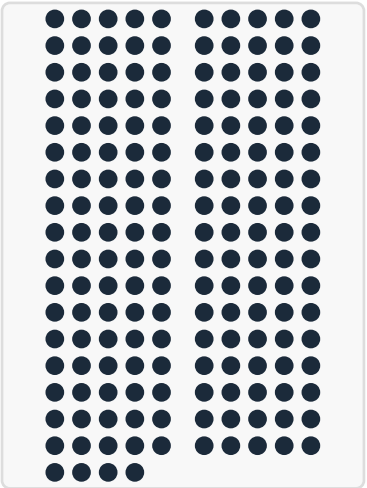

Add 1-100 — No. 6

Name: _____

5 **5 + 56 = ?**

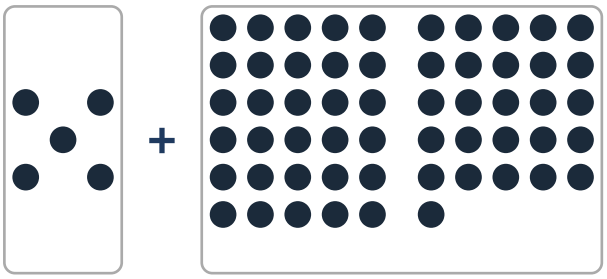

A) 60

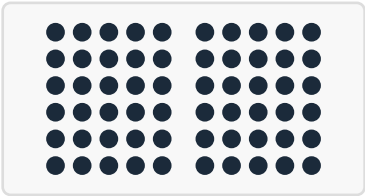

B) 62

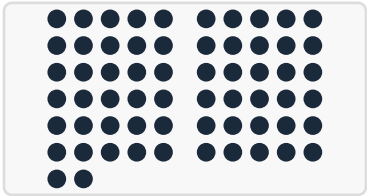

C) 61

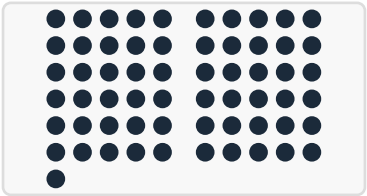

Add 1-100 — No. 6

Name: _____

6 **14 + 64 = ?**

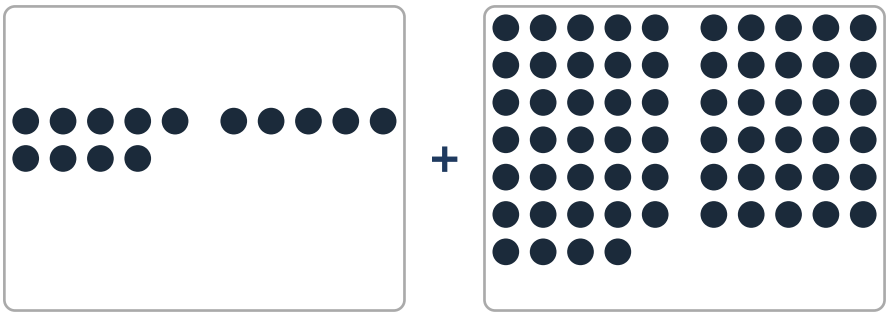

A) 78

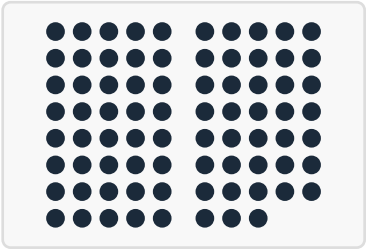

B) 81

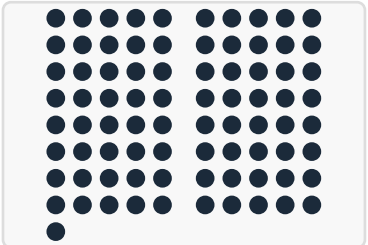

C) 80

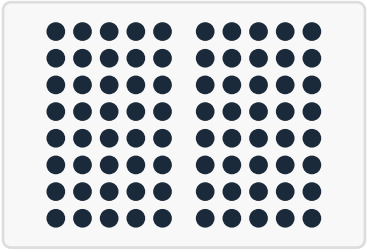

Add 1-100 — No. 6

Name: _____

7 **62 + 5 = ?**

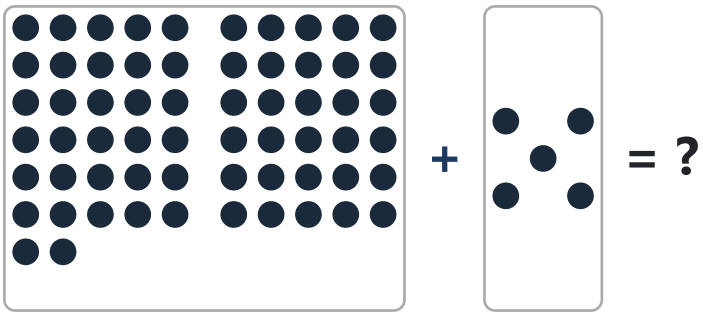

A) 69

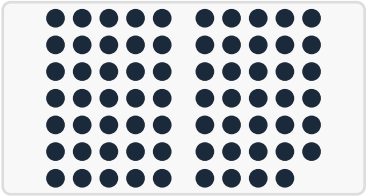

B) 67

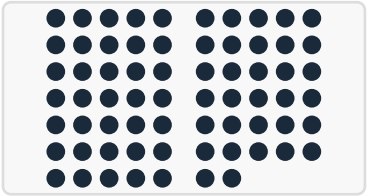

C) 66

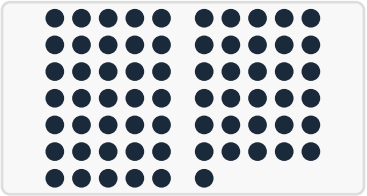

Add 1-100 — No. 6

Name: _____

8

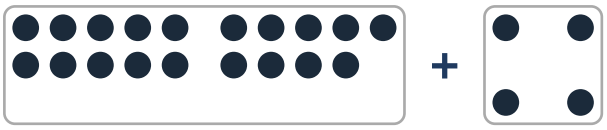

19 + 4 = ?

+

= ?

A) 20

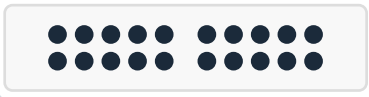

B) 22

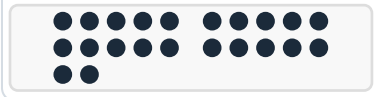

C) 23

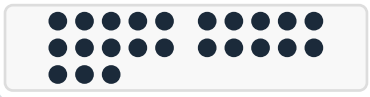

Add 1-100 — No. 6

Name: _____

9 **9 + 88 = ?**

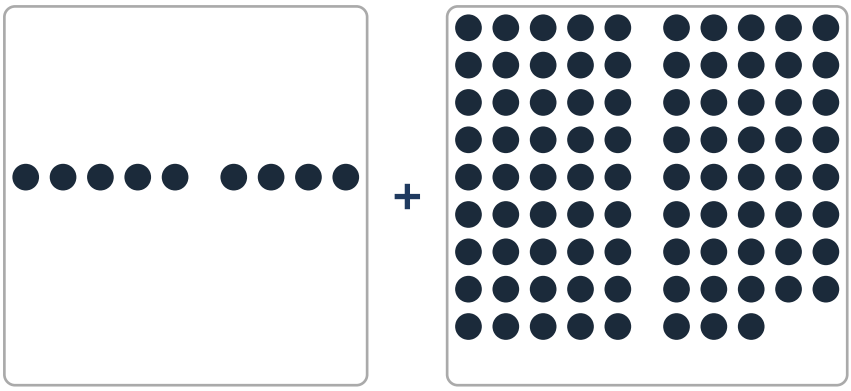

A) 95

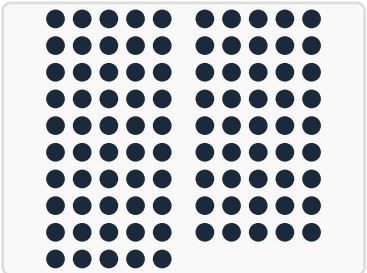

B) 97

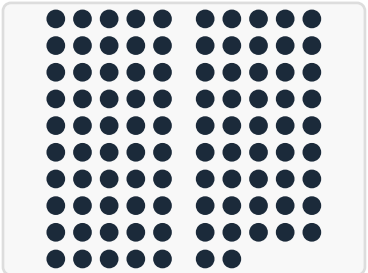

C) 96

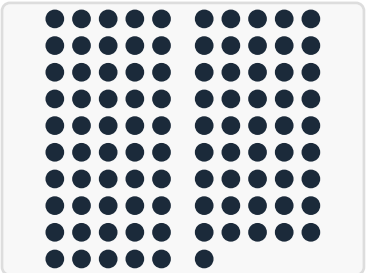

Add 1-100 — No. 6

Name: _____

10 **29 + 85 = ?**

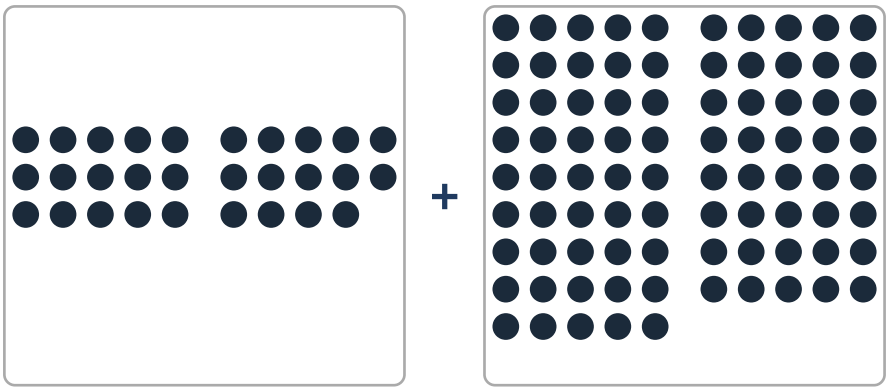

A) 116

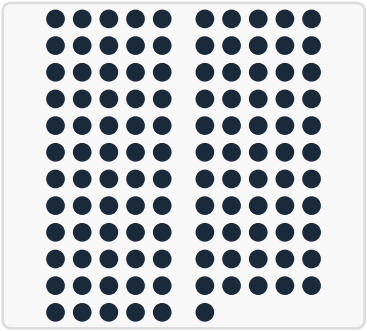

B) 117

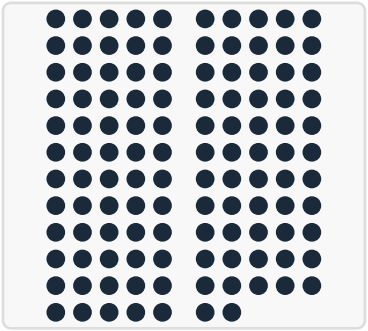

C) 114

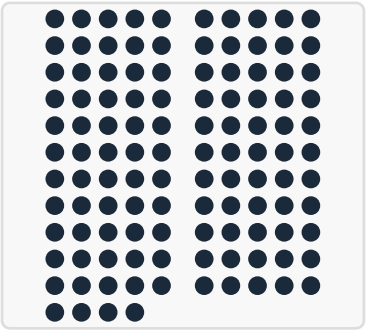

Add 1-100 — No. 6

Name: _____

11 **98 + 31 = ?**

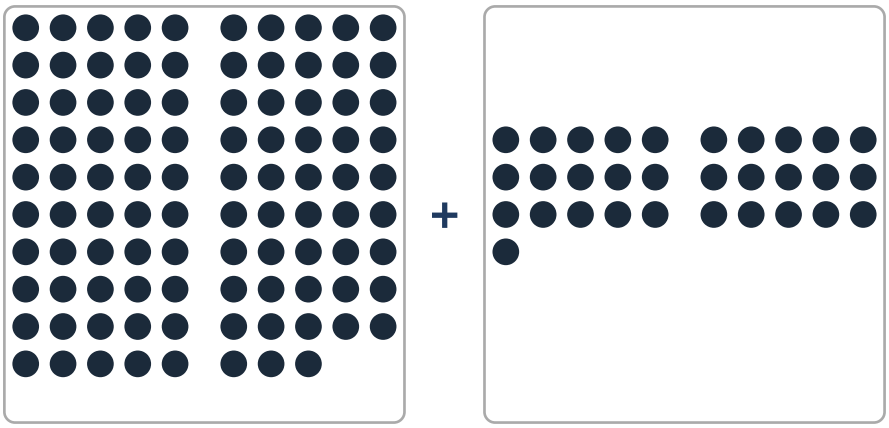

A) 131

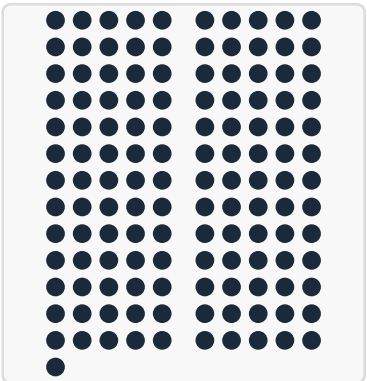

B) 129

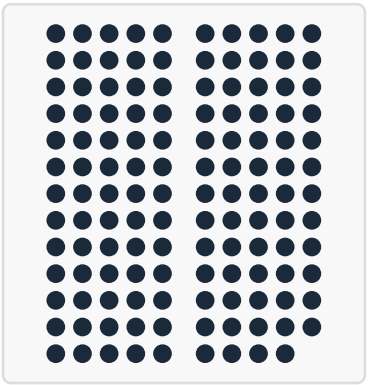

C) 132

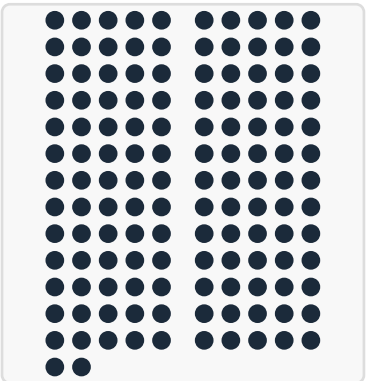

Add 1-100 — No. 6

Name: _____

12 **21 + 36 = ?**

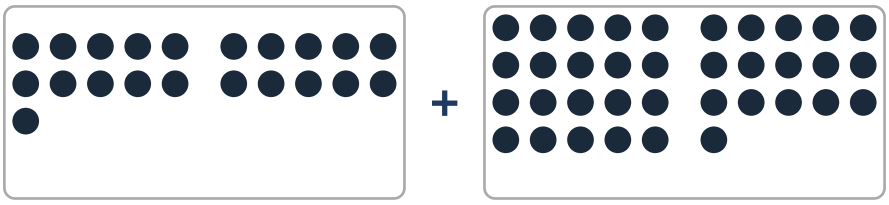

A) 57

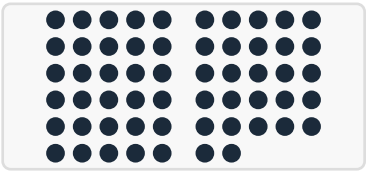

B) 58

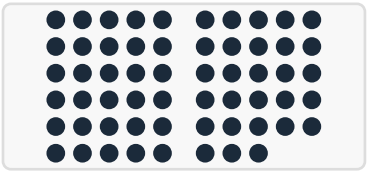

C) 59

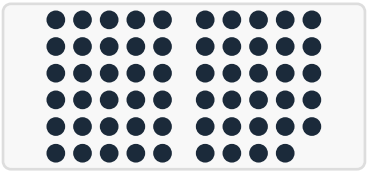

End of Add 1-100 — No. 6

Add 1-100 — No. 6 - Answer Key

1. C) 55	2. A) 64	3. B) 88	4. A) 172
5. C) 61	6. A) 78	7. B) 67	8. C) 23
9. B) 97	10. C) 114	11. B) 129	12. A) 57

Add 1-100

No. 7

12 Questions

Operations: Addition

Range: 1-100

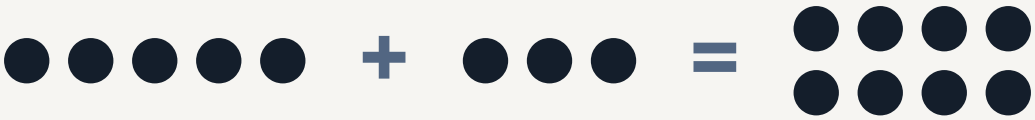

Supporting Differentiated Learning in Numeracy

Structured practice that supports skill development, growth, and confidence.

[1] *Based on research into differentiated instruction and numeracy progression.*

Add 1-100 — No. 7

Name: _____

1 **85 + 69 = ?**

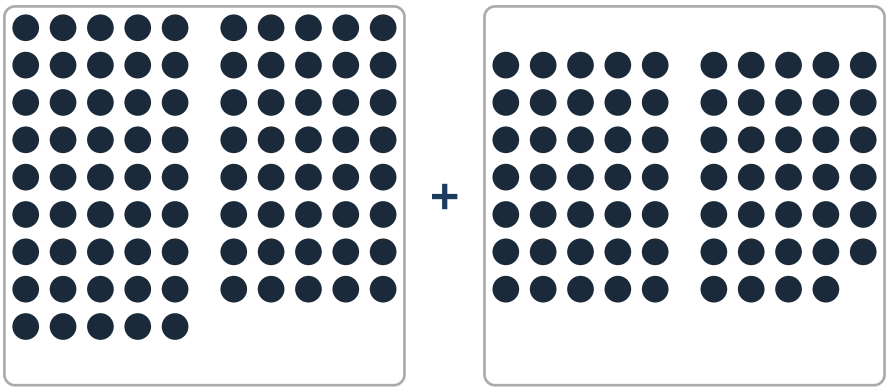

A) 154

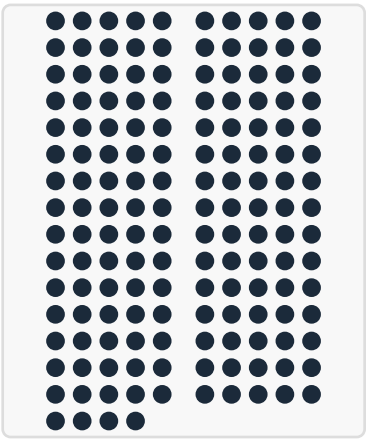

B) 152

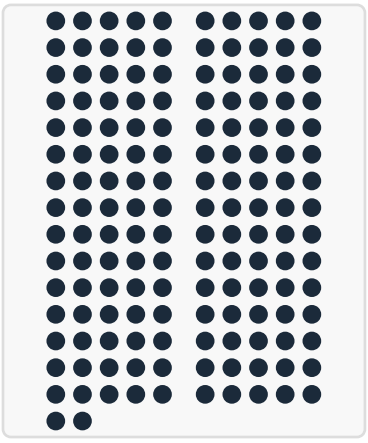

C) 155

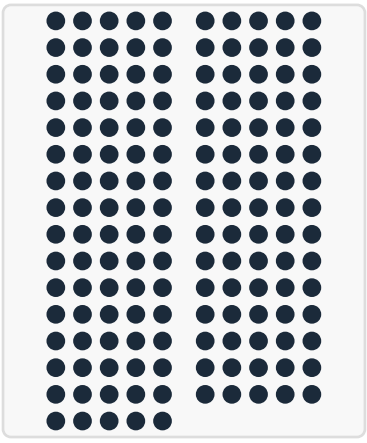

Add 1-100 — No. 7

Name: _____

2 **93 + 98 = ?**

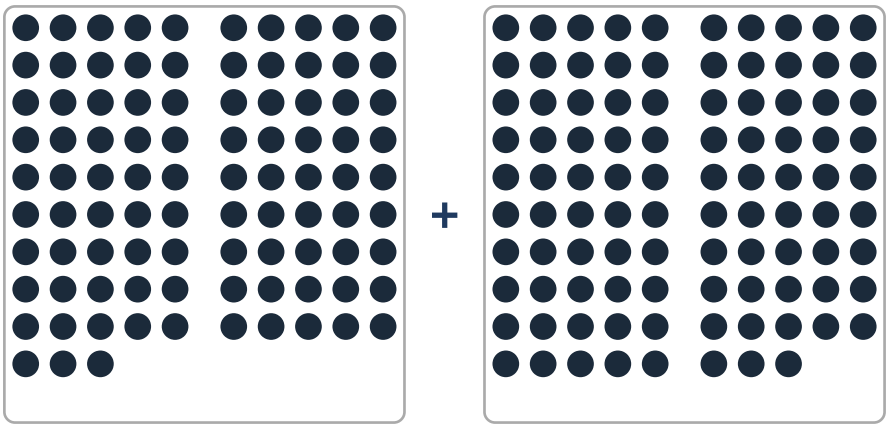

A) 194

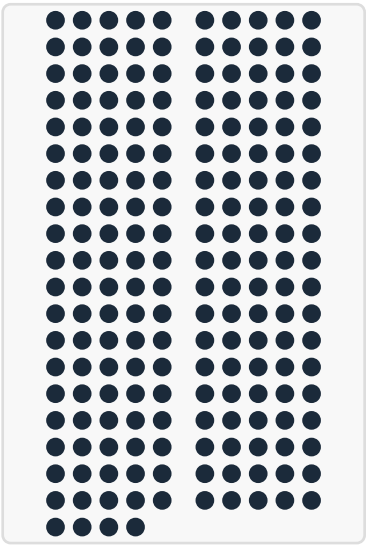

B) 193

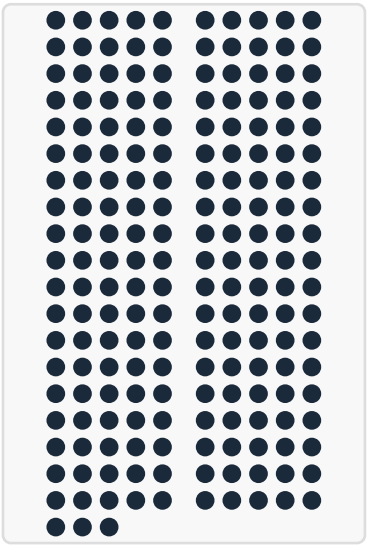

C) 191

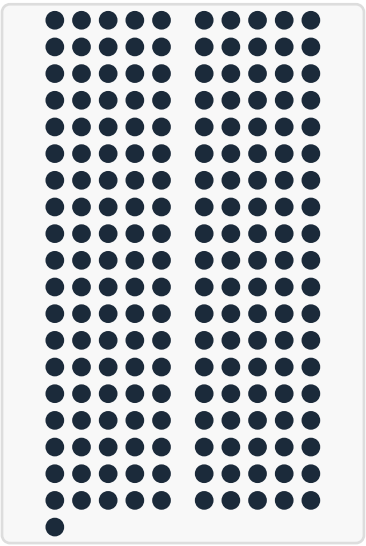

Add 1-100 — No. 7

Name: _____

3 **98 + 56 = ?**

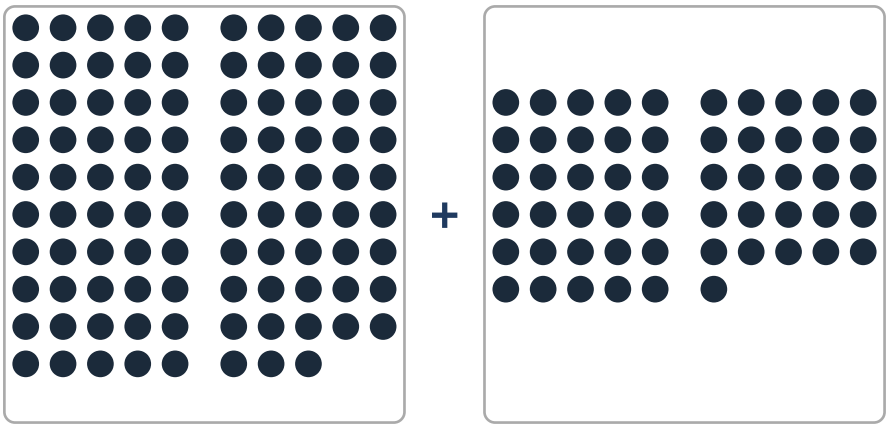

A) 154

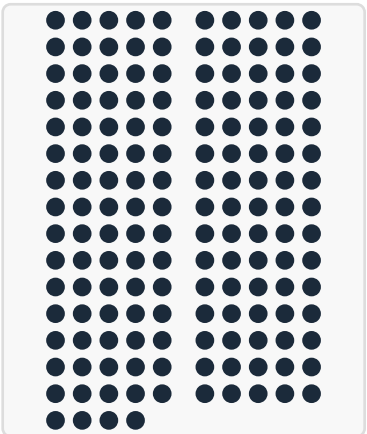

B) 156

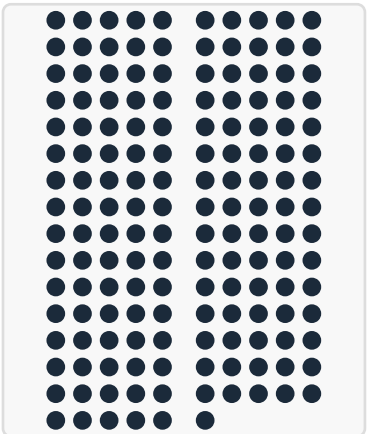

C) 153

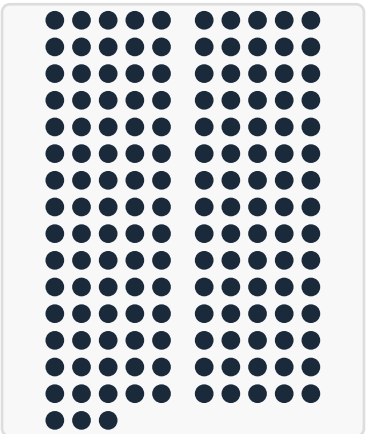

Add 1-100 — No. 7

Name: _____

4

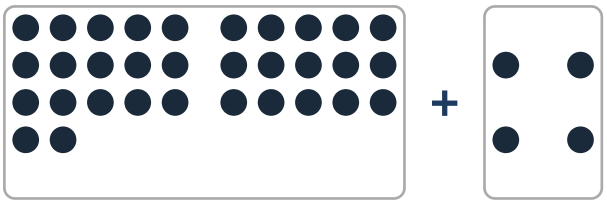

32 + 4 = ?

+

= ?

A) 35

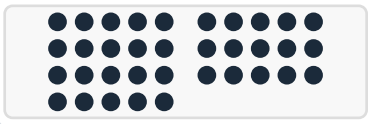

B) 33

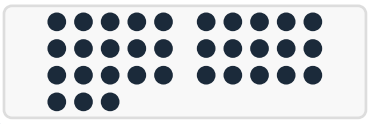

C) 36

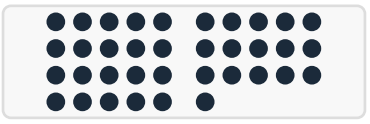

Add 1-100 — No. 7

Name: _____

5 **56 + 36 = ?**

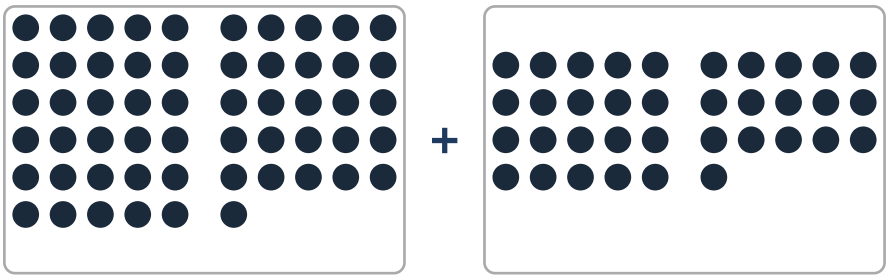

A) 90

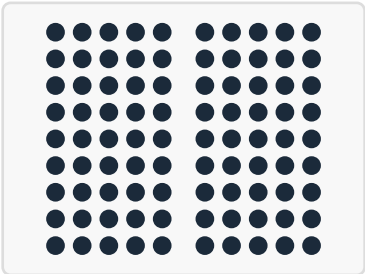

B) 92

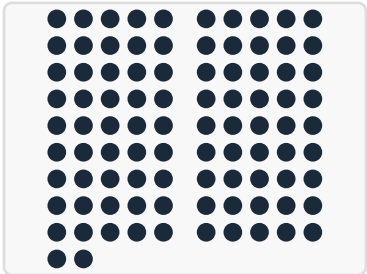

C) 94

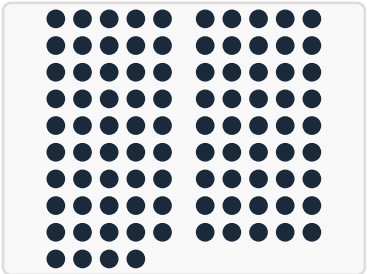

Add 1-100 — No. 7

Name: _____

6 **92 + 74 = ?**

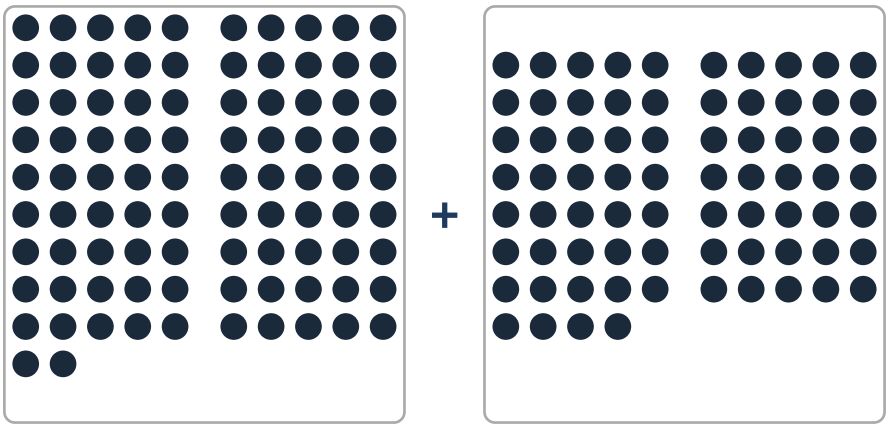

A) 164

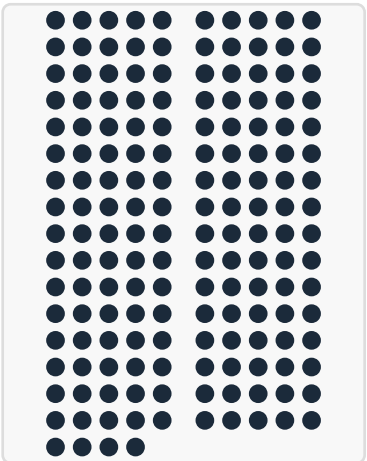

B) 167

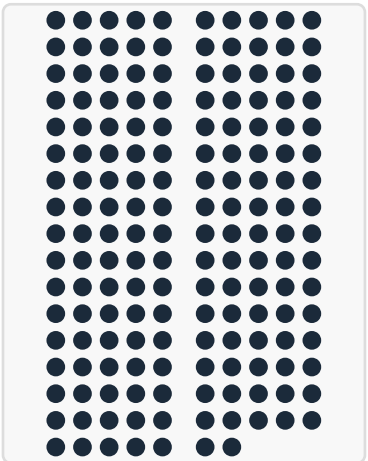

C) 166

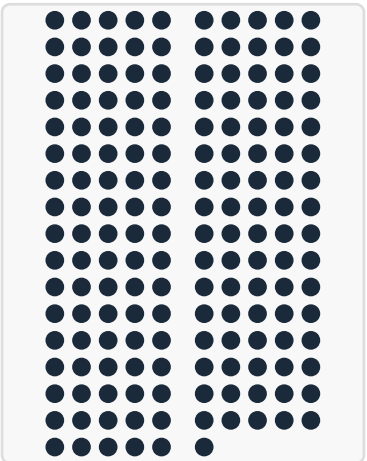

Add 1-100 — No. 7

Name: _____

7 **61 + 47 = ?**

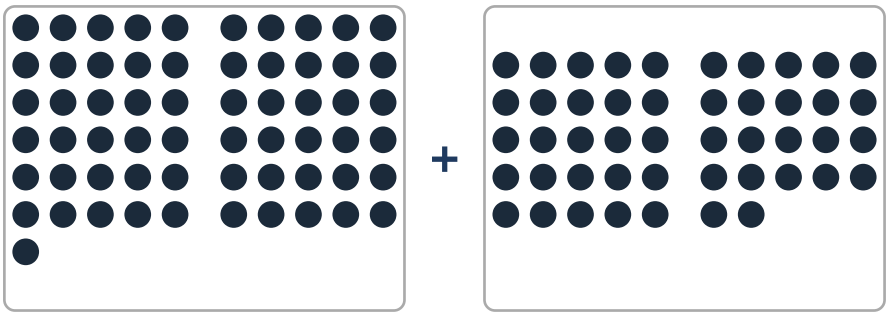

A) 111

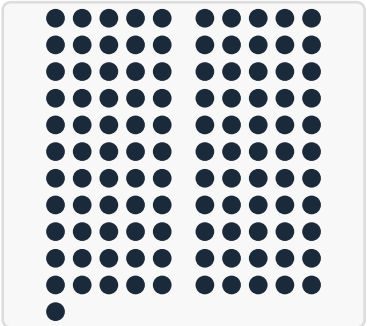

B) 106

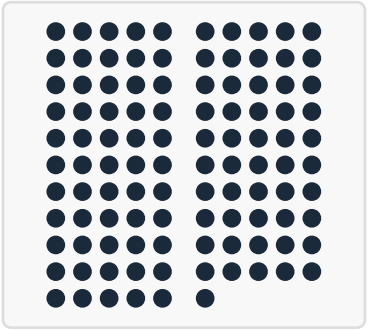

C) 108

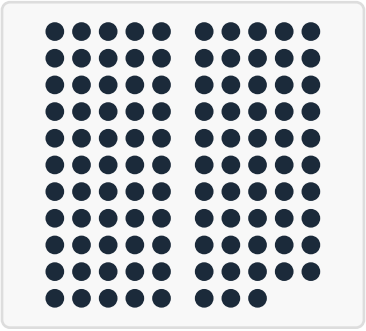

Add 1-100 — No. 7

Name: _____

8 **76 + 45 = ?**

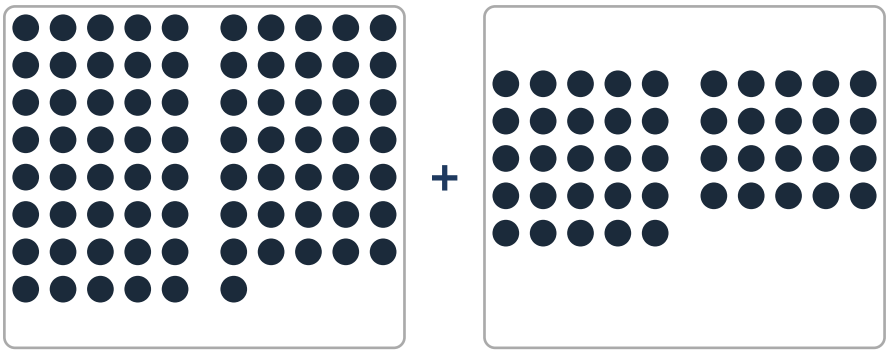

A) 118

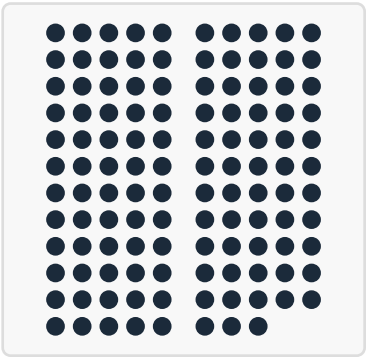

B) 121

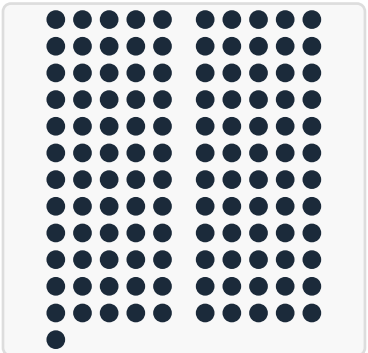

C) 120

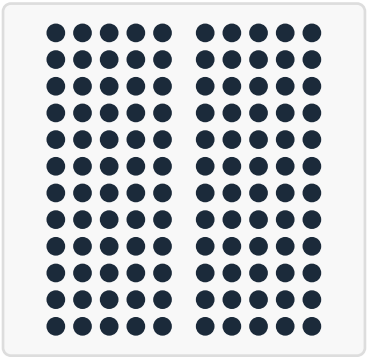

Add 1-100 — No. 7

Name: _____

9 **97 + 93 = ?**

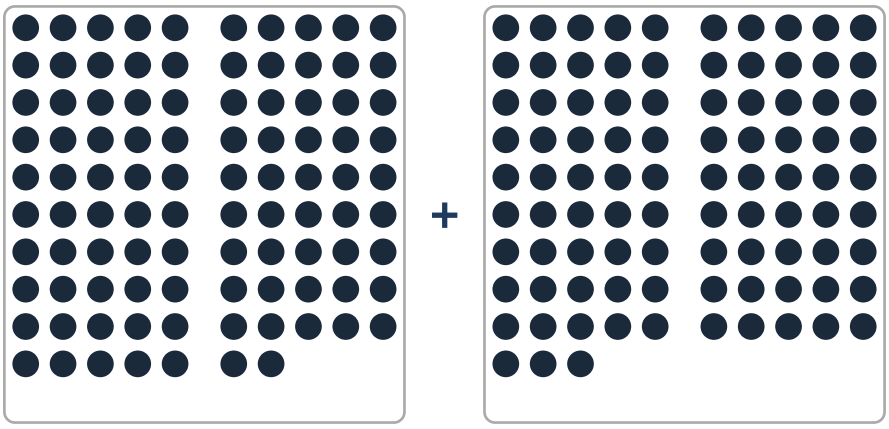

A) 188

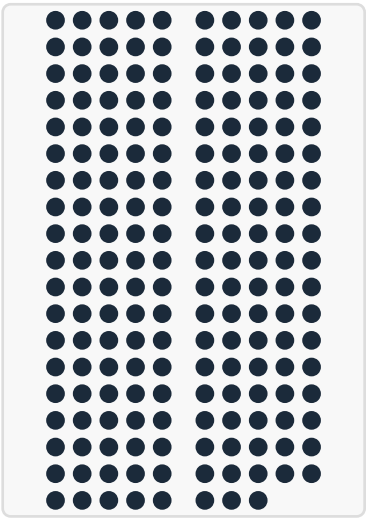

B) 189

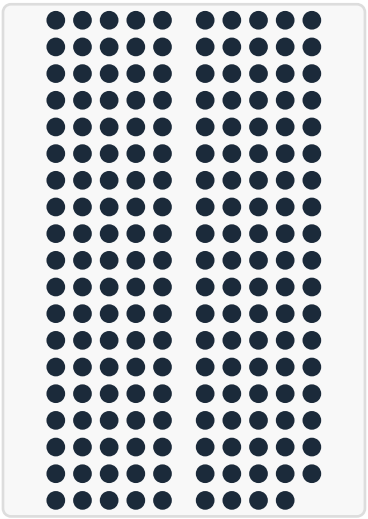

C) 190

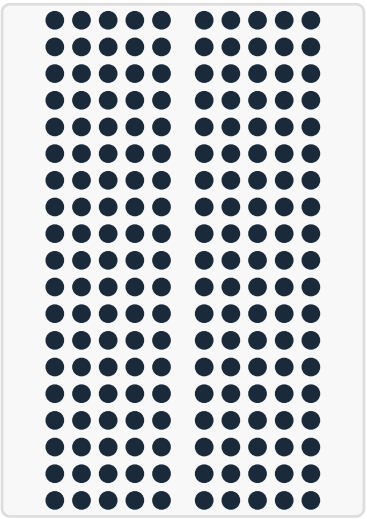

Add 1-100 — No. 7

Name: _____

10 **2 + 59 = ?**

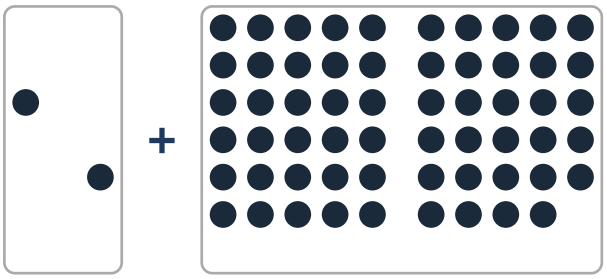

A) 60

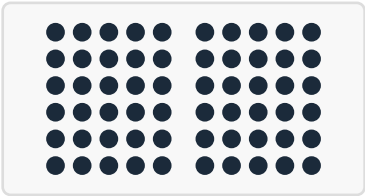

B) 62

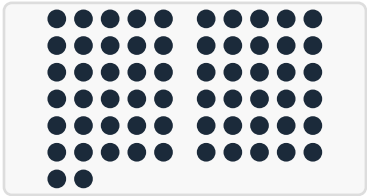

C) 61

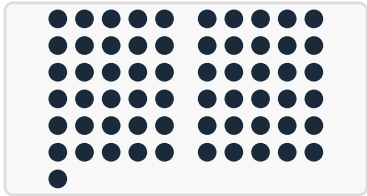

Add 1-100 — No. 7

Name: _____

11 **88 + 91 = ?**

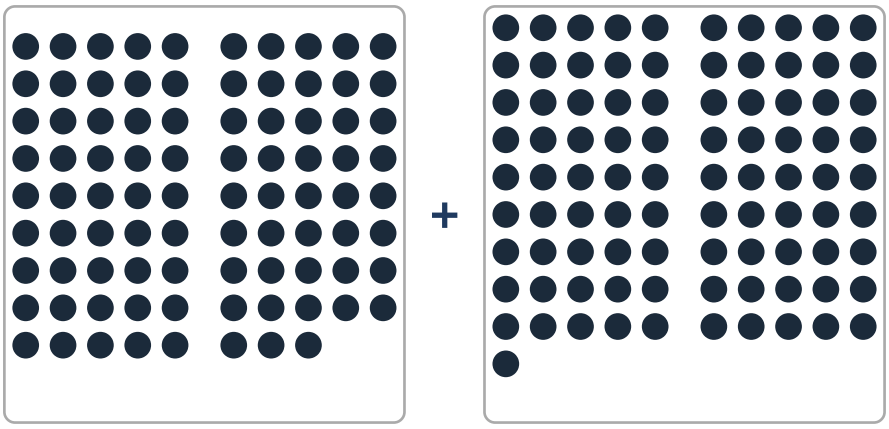

A) 179

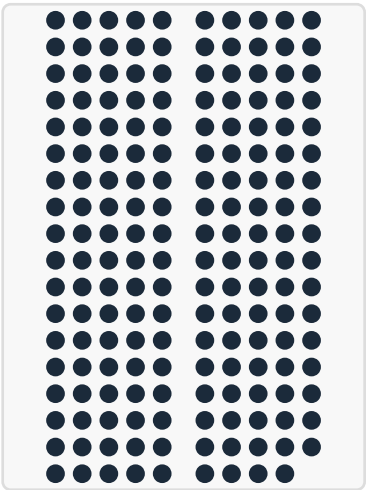

B) 176

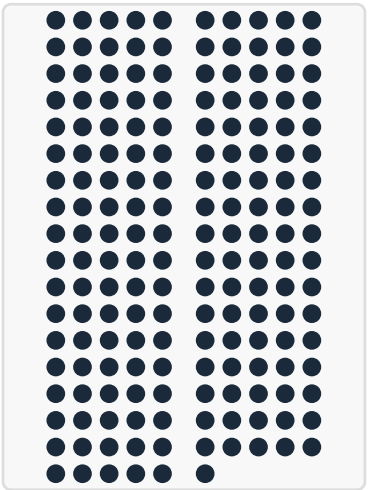

C) 177

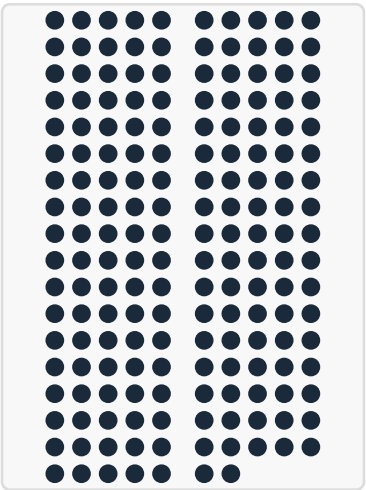

Add 1-100 — No. 7

Name: _____

12 **23 + 80 = ?**

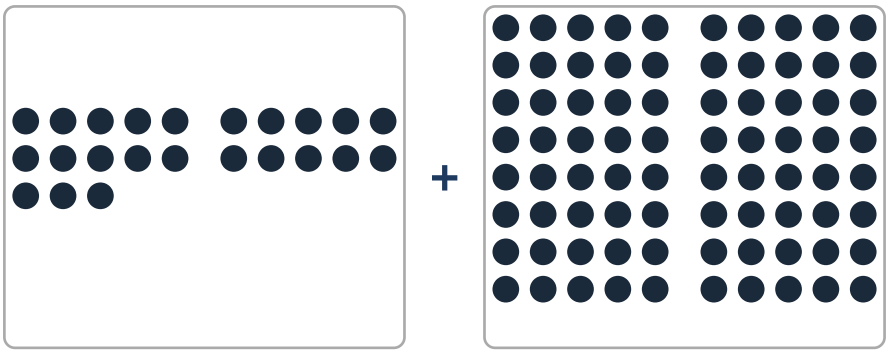

A) 106

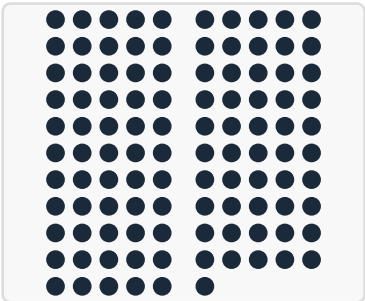

B) 105

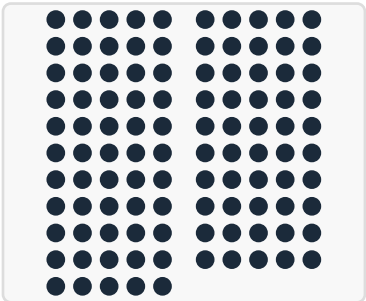

C) 103

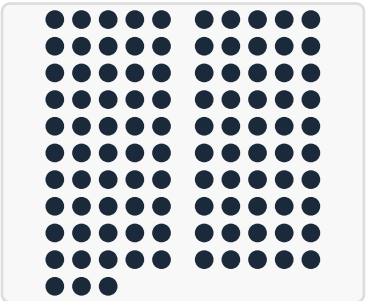

End of Add 1-100 — No. 7

Add 1-100 — No. 7 - Answer Key

1. A) 154	2. C) 191	3. A) 154	4. C) 36
5. B) 92	6. C) 166	7. C) 108	8. B) 121
9. C) 190	10. C) 61	11. A) 179	12. C) 103

Add 1-100

No. 8

12 Questions

Operations: Addition

Range: 1-100

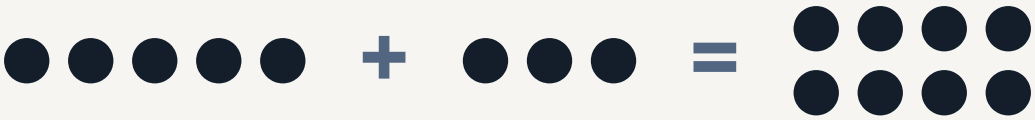

Supporting Differentiated Learning in Numeracy

Structured practice that supports skill development, growth, and confidence.

[1] *Based on research into differentiated instruction and numeracy progression.*

Add 1-100 — No. 8

Name: _____

1 **67 + 34 = ?**

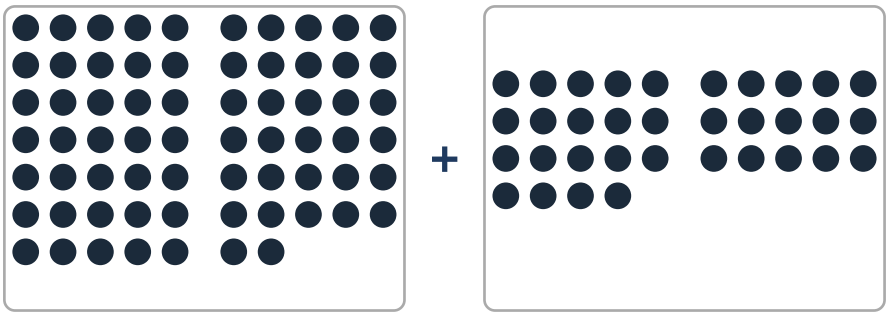

A) 101

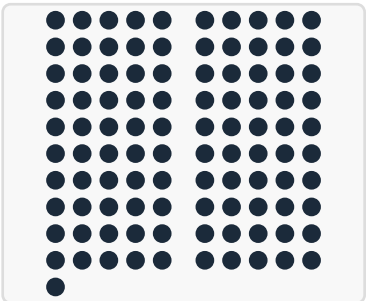

B) 98

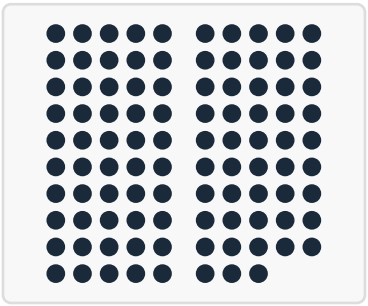

C) 99

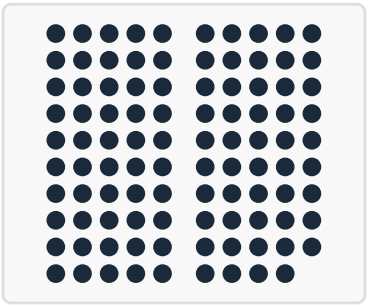

Add 1-100 — No. 8

Name: _____

2 **91 + 18 = ?**

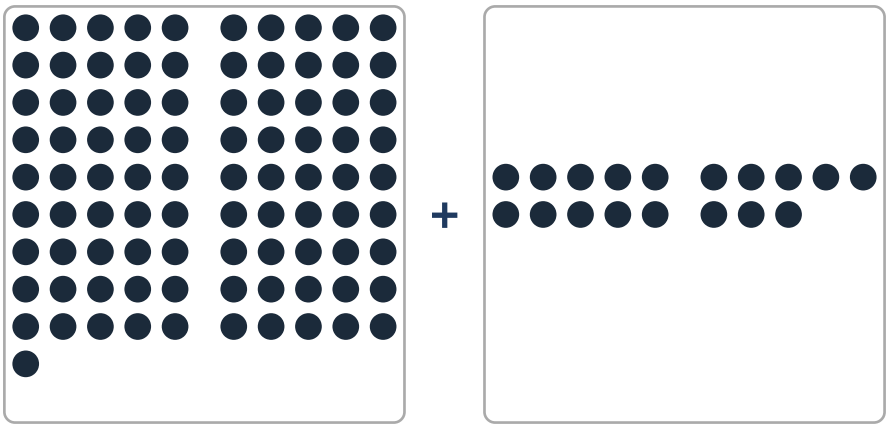

A) 106

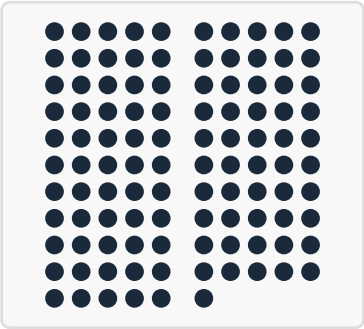

B) 111

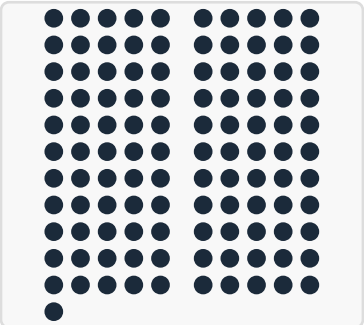

C) 109

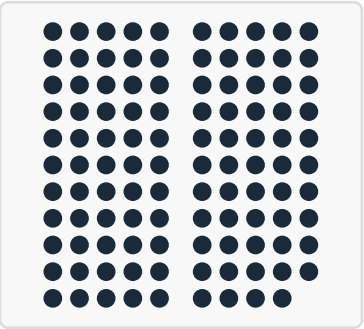

Add 1-100 — No. 8

Name: _____

3 **22 + 98 = ?**

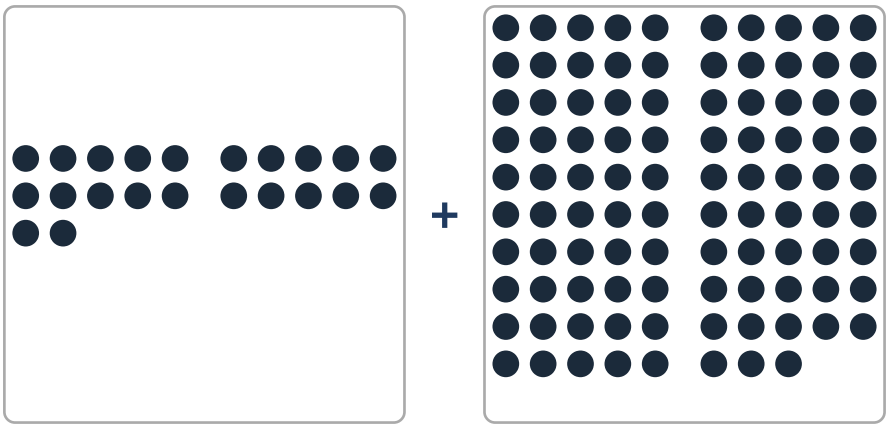

A) 119

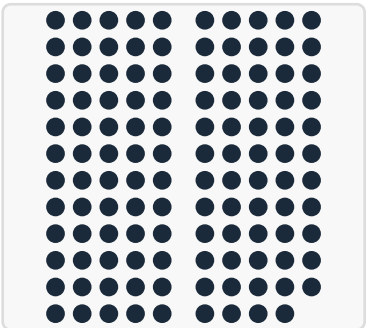

B) 118

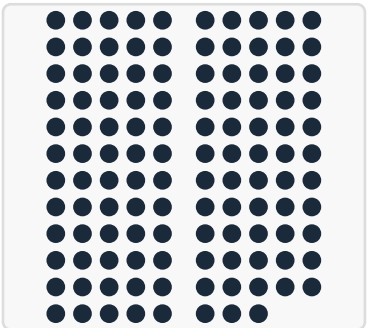

C) 120

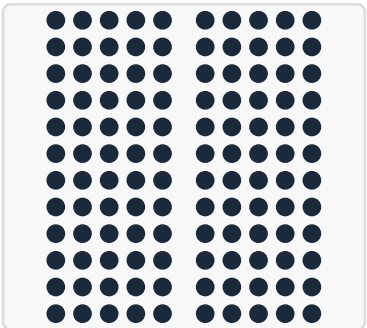

Add 1-100 — No. 8

Name: _____

4 **3 + 52 = ?**

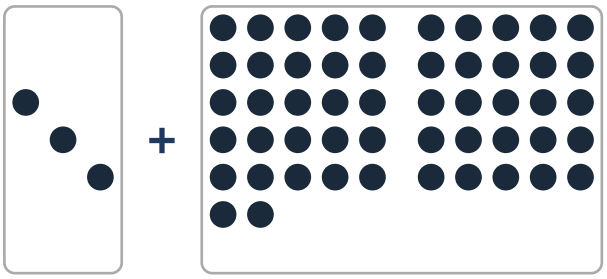

A) 57

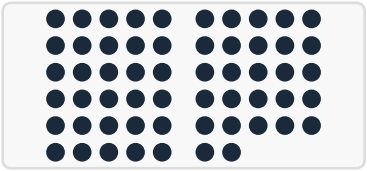

B) 55

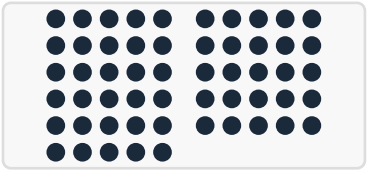

C) 58

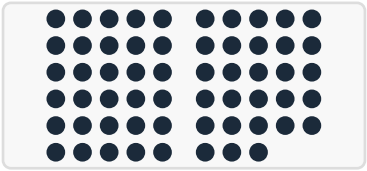

Add 1-100 — No. 8

Name: _____

5 **50 + 20 = ?**

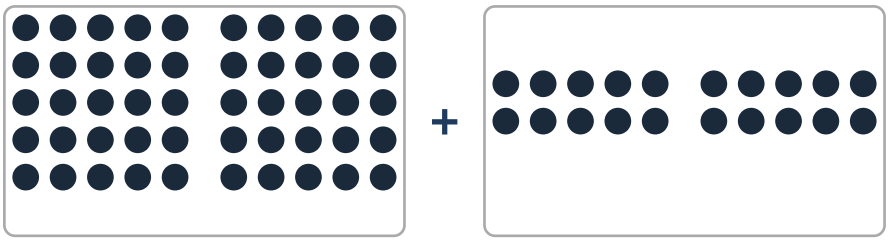

A) 73

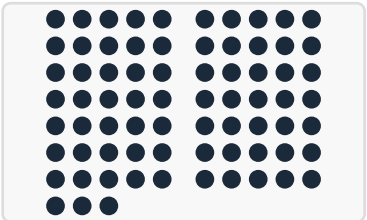

B) 70

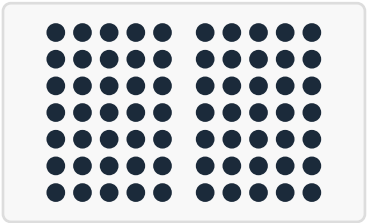

C) 72

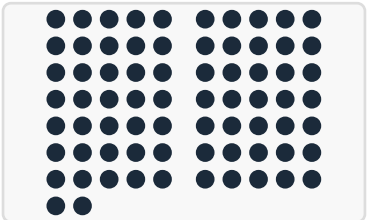

Add 1-100 — No. 8

Name: _____

6 **45 + 13 = ?**

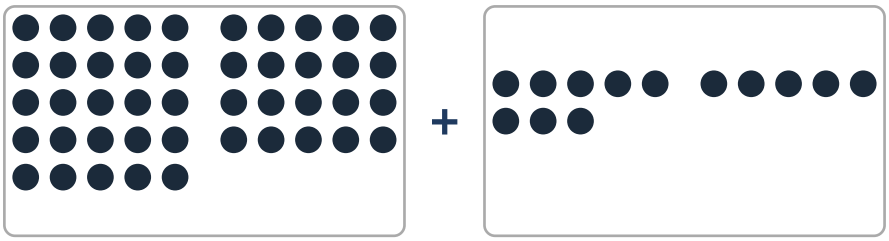

A) 58

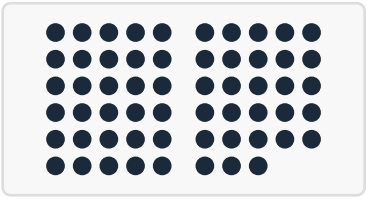

B) 61

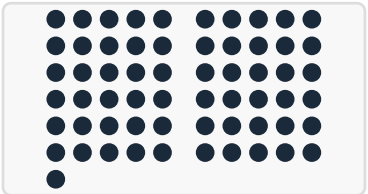

C) 59

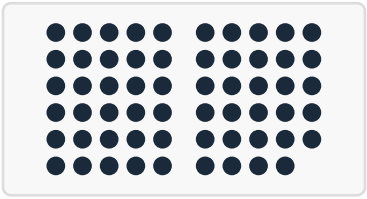

Add 1-100 — No. 8

Name: _____

7 **60 + 90 = ?**

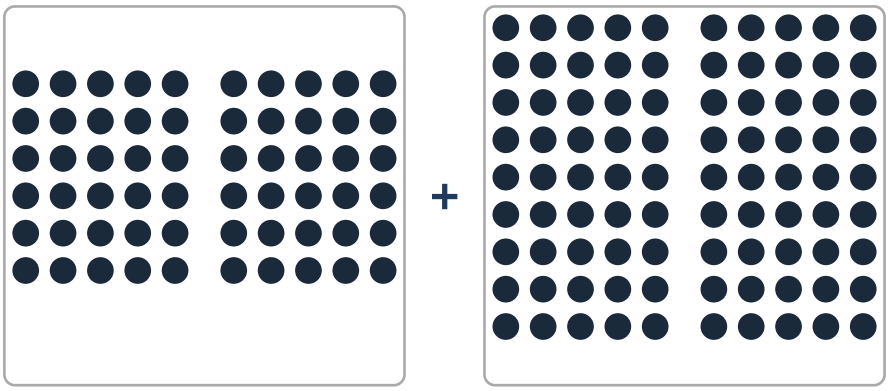

A) 149

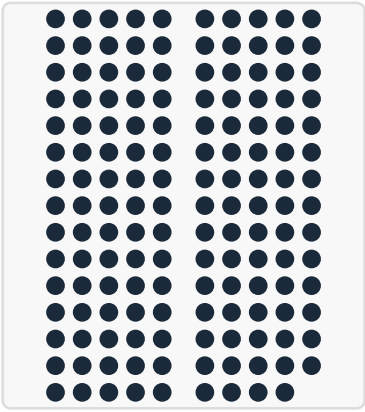

B) 150

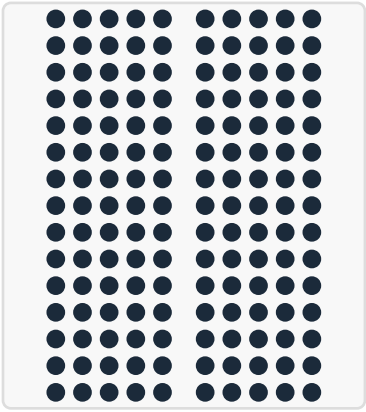

C) 148

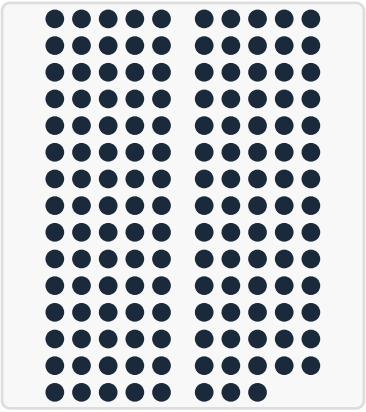

Add 1-100 — No. 8

Name: _____

8 **75 + 85 = ?**

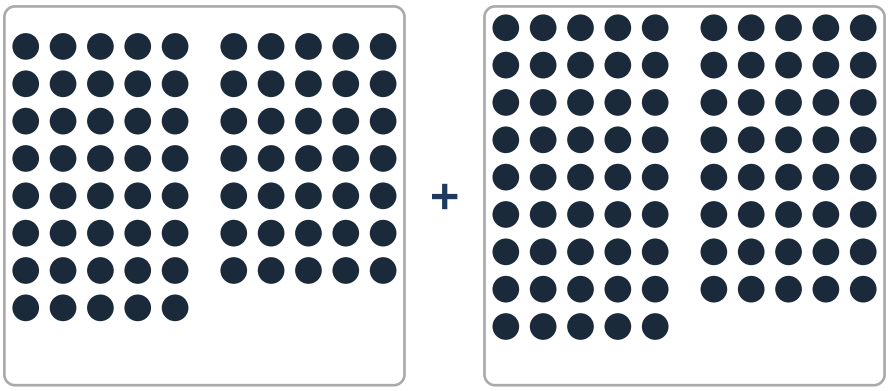

A) 158

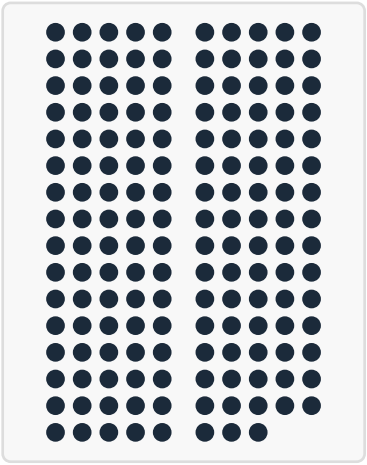

B) 160

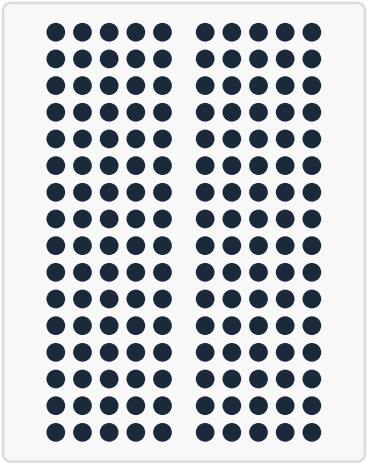

C) 161

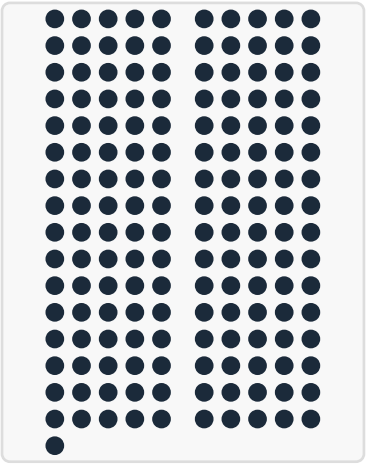

Add 1-100 — No. 8

Name: _____

9 **10 + 46 = ?**

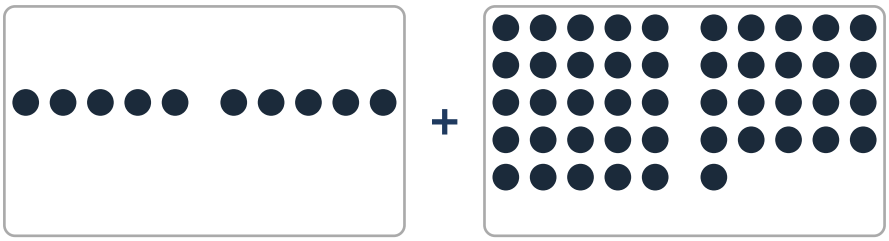

A) 55

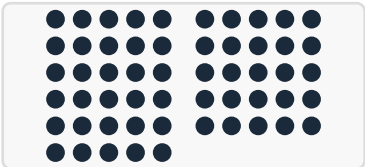

B) 57

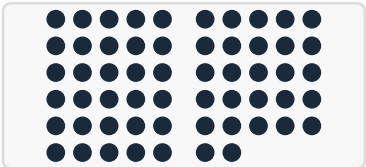

C) 56

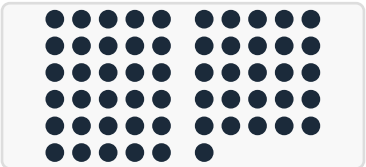

Add 1-100 — No. 8

Name: _____

10 **17 + 54 = ?**

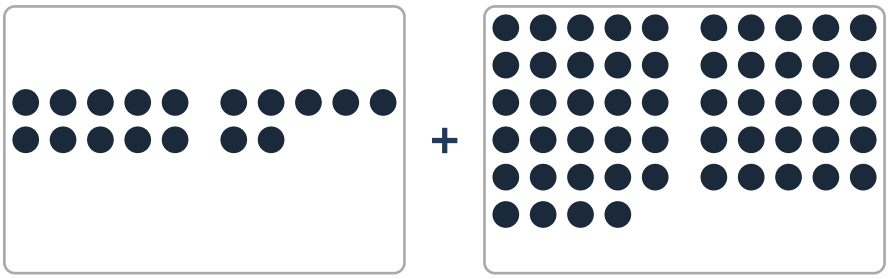

A) 69

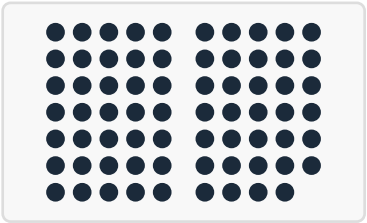

B) 71

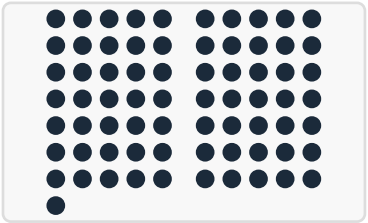

C) 72

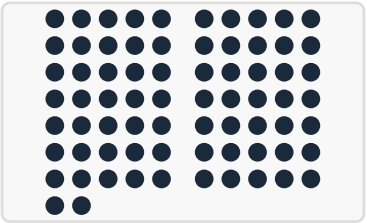

Add 1-100 — No. 8

Name: _____

11 **65 + 20 = ?**

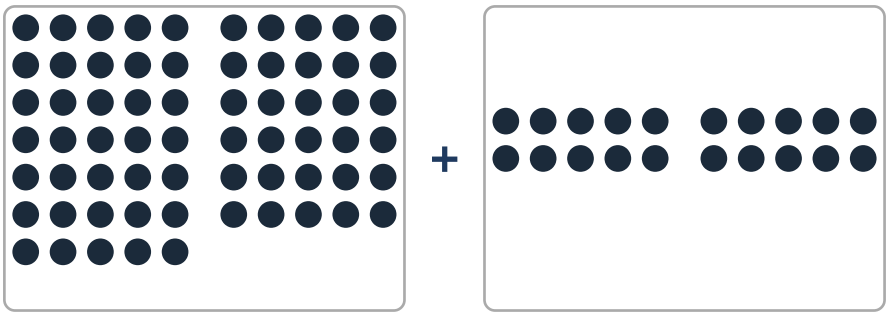

A) 85

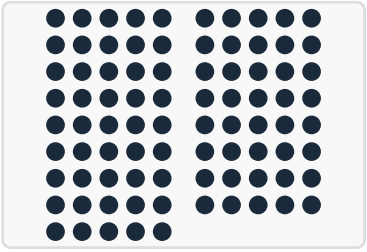

B) 87

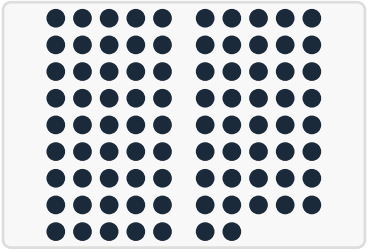

C) 83

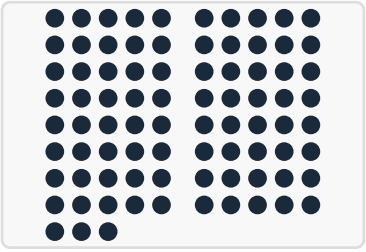

Add 1-100 — No. 8

Name: _____

12 **61 + 9 = ?**

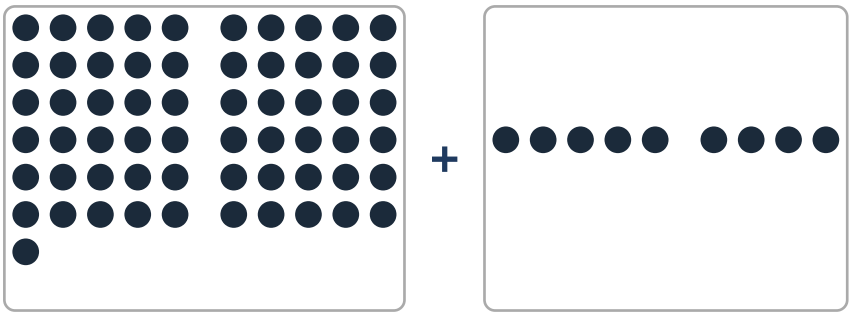

A) 72

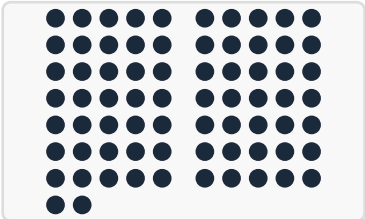

B) 70

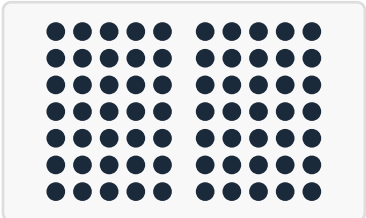

C) 68

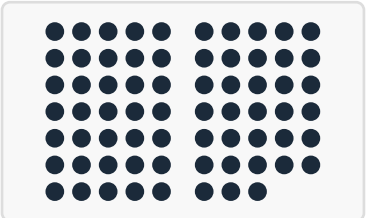

End of Add 1-100 — No. 8

Add 1-100 — No. 8 - Answer Key

1. A) 101	2. C) 109	3. C) 120	4. B) 55
5. B) 70	6. A) 58	7. B) 150	8. B) 160
9. C) 56	10. B) 71	11. A) 85	12. B) 70

Add 1-100

No. 9

12 Questions

Operations: Addition

Range: 1-100

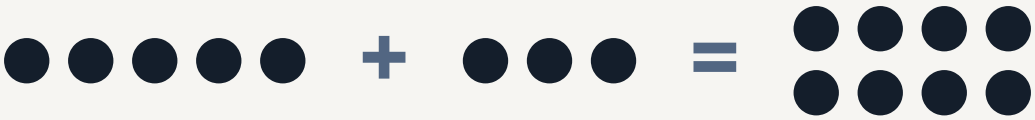

Supporting Differentiated Learning in Numeracy

Structured practice that supports skill development, growth, and confidence.

[1] *Based on research into differentiated instruction and numeracy progression.*

Add 1-100 — No. 9

Name: _____

1 23 + 89 = ?

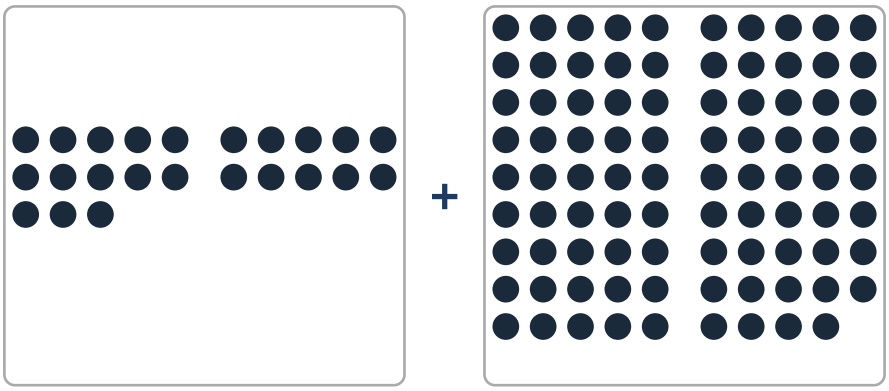

A) 112

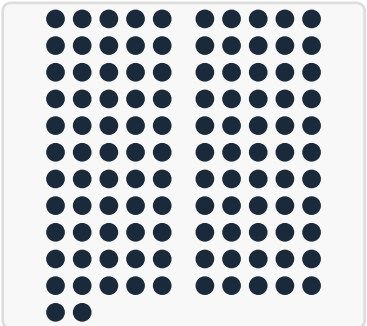

B) 111

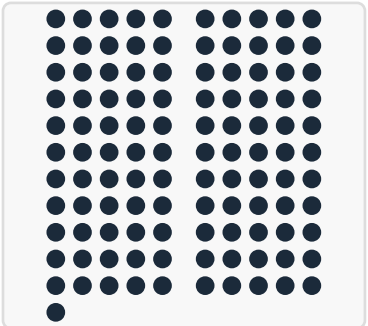

C) 110

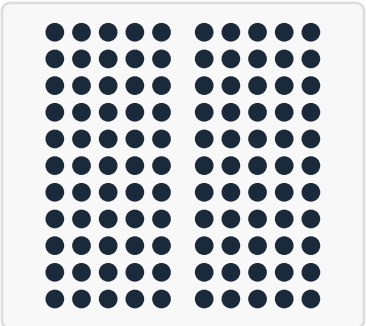

Add 1-100 — No. 9

Name: _____

2 **10 + 5 = ?**

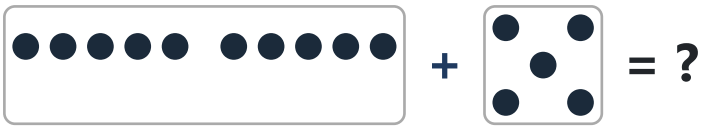

A) 15

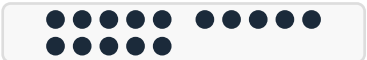

B) 12

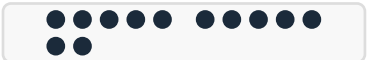

C) 17

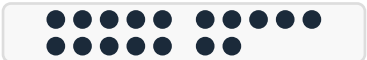

Add 1-100 — No. 9

Name: _____

3 **20 + 27 = ?**

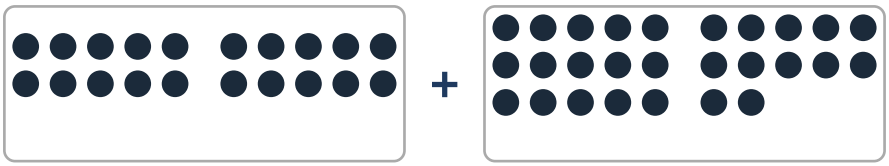

A) 47

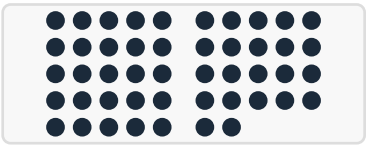

B) 48

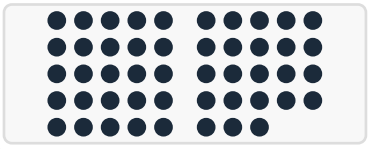

C) 49

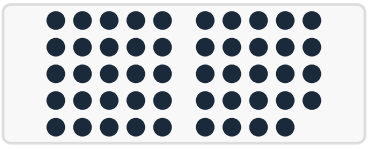

Add 1-100 — No. 9

Name: _____

4 **75 + 18 = ?**

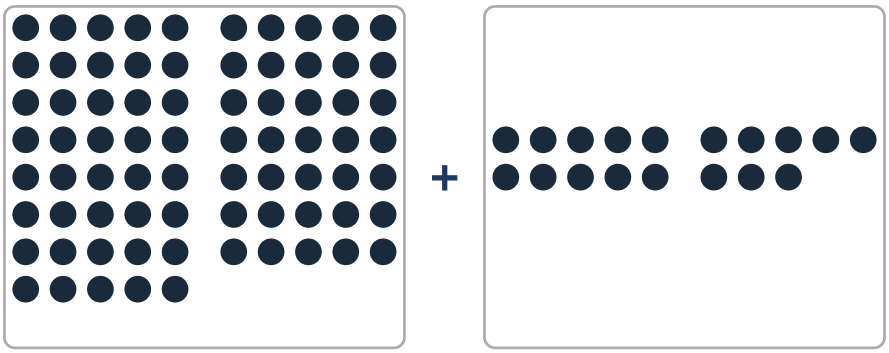

A) 95

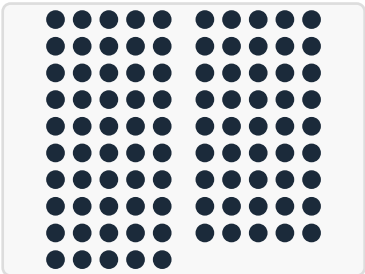

B) 90

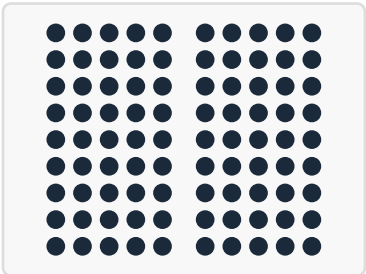

C) 93

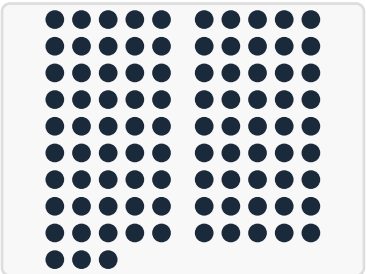

Add 1-100 — No. 9

Name: _____

5 **35 + 87 = ?**

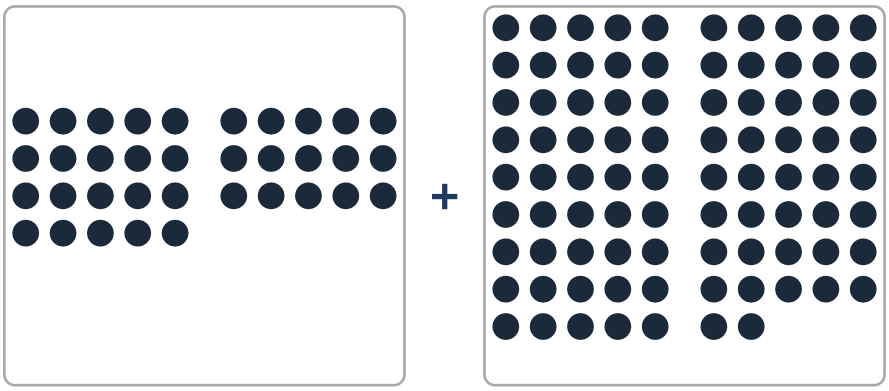

A) 119

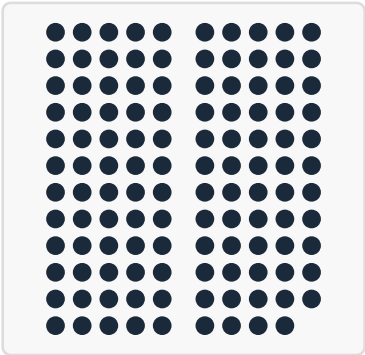

B) 122

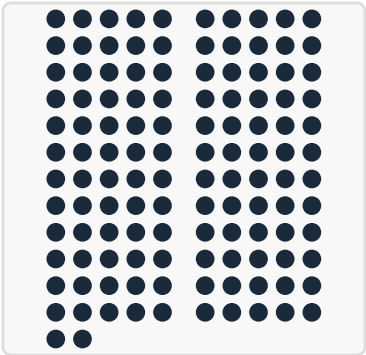

C) 125

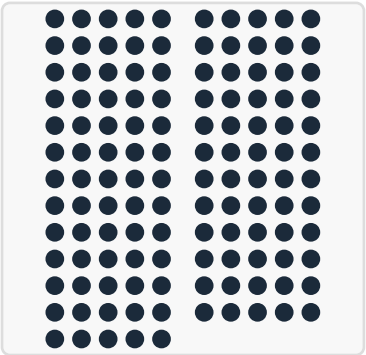

Add 1-100 — No. 9

Name: _____

6 **30 + 84 = ?**

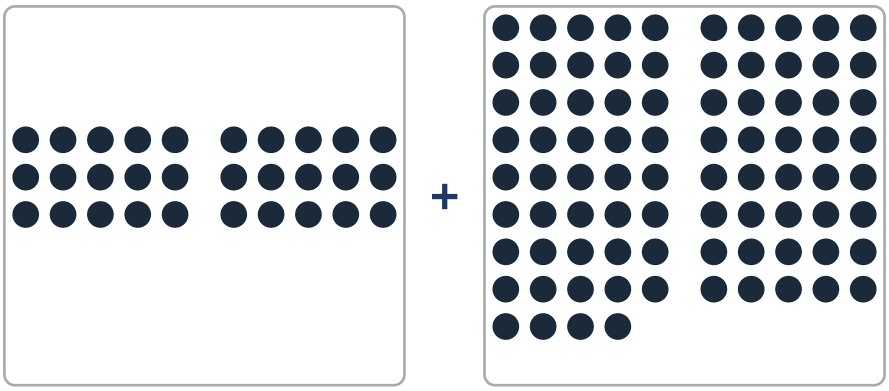

A) 115

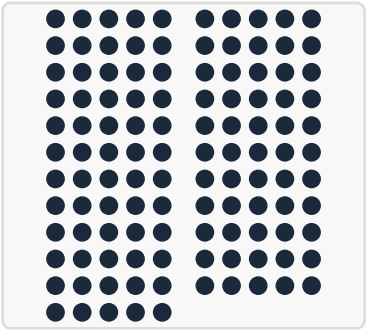

B) 112

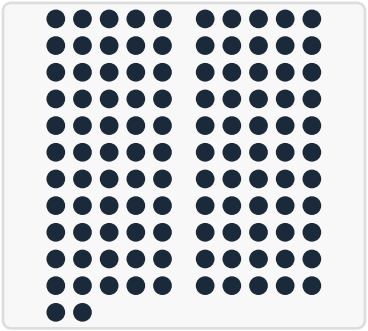

C) 114

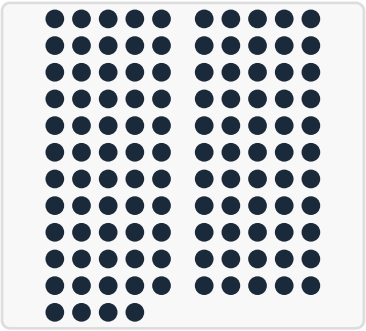

Add 1-100 — No. 9

Name: _____

7 **41 + 10 = ?**

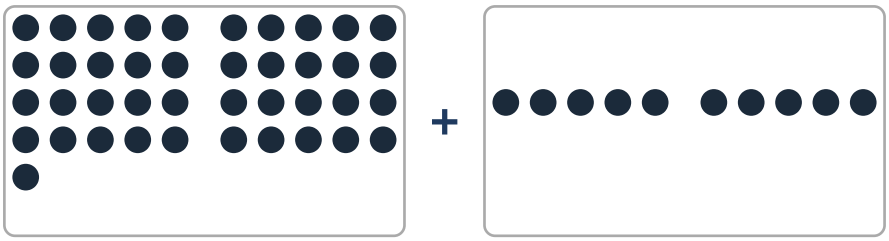

A) 51

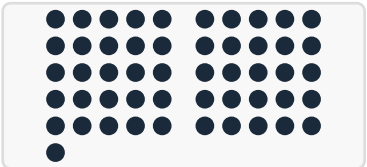

B) 49

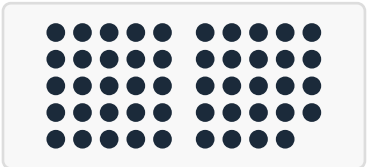

C) 48

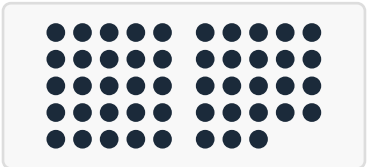

Add 1-100 — No. 9

Name: _____

8 **63 + 54 = ?**

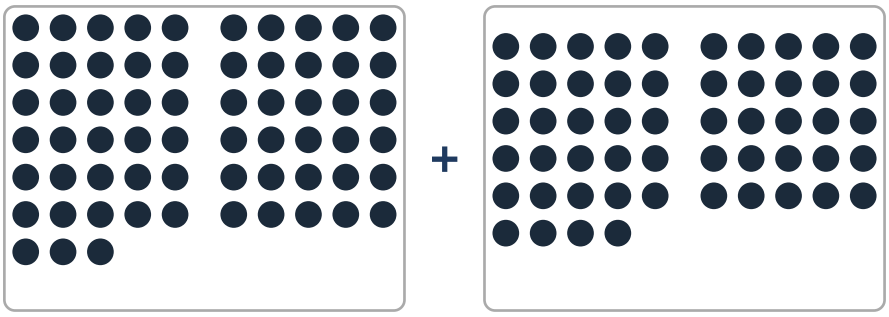

A) 117

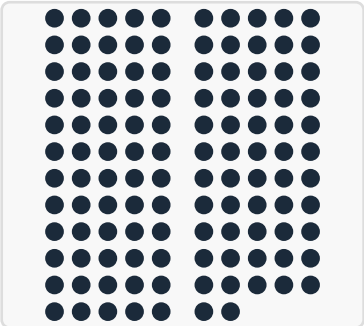

B) 115

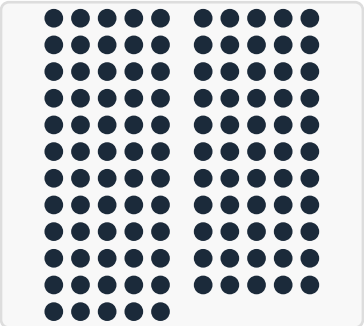

C) 119

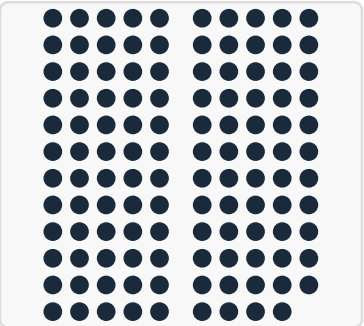

Add 1-100 — No. 9

Name: _____

9 **52 + 58 = ?**

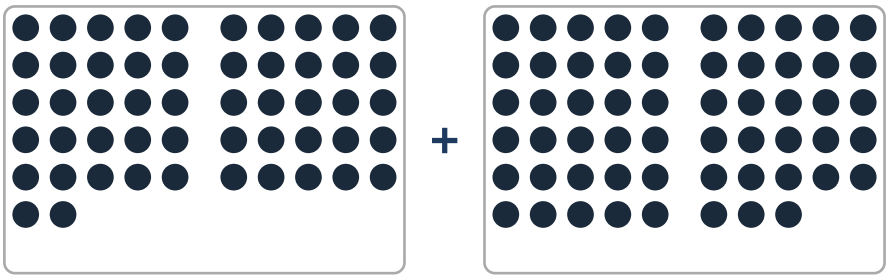

A) 112

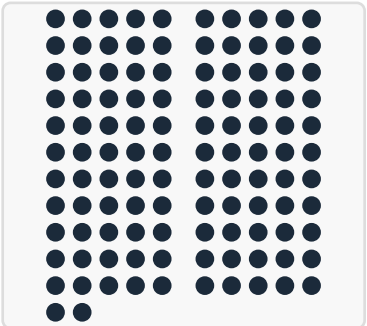

B) 110

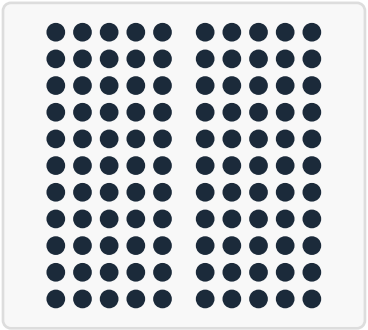

C) 113

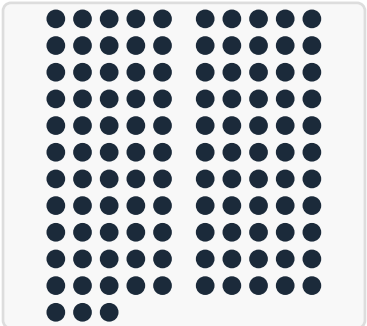

Add 1-100 — No. 9

Name: _____

10 **58 + 89 = ?**

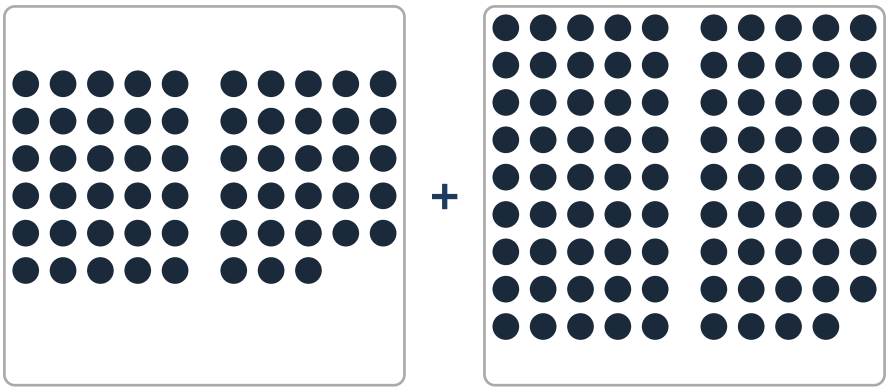

A) 147

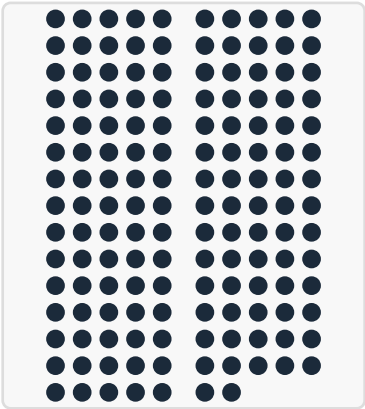

B) 148

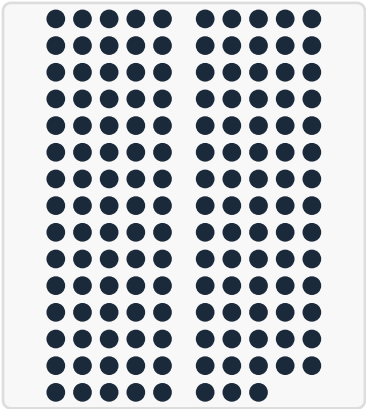

C) 144

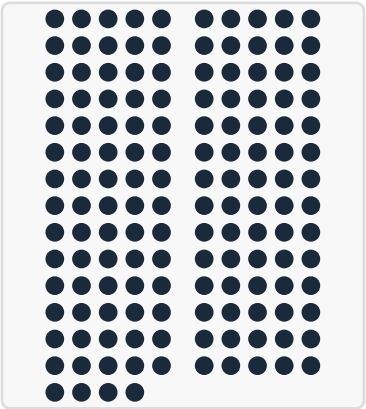

Add 1-100 — No. 9

Name: _____

11 **16 + 36 = ?**

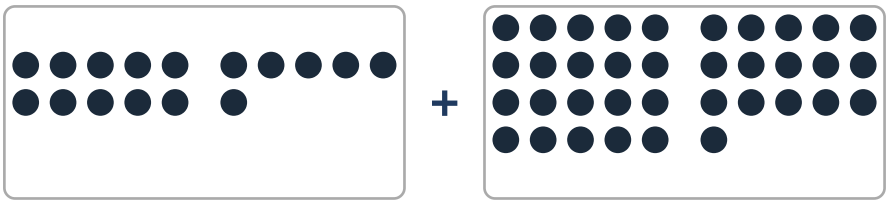

A) 50

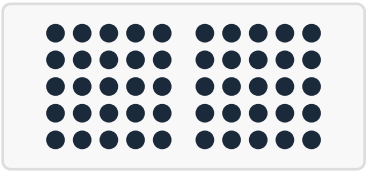

B) 52

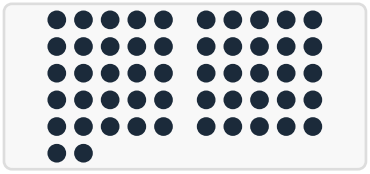

C) 51

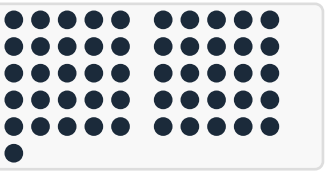

Add 1-100 — No. 9

Name: _____

12 **82 + 59 = ?**

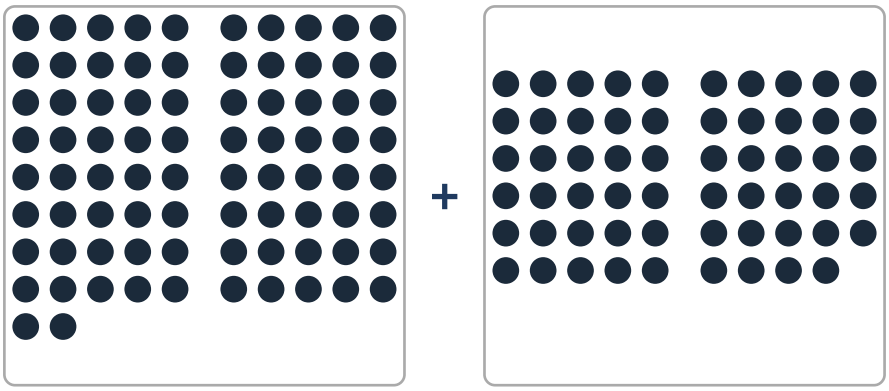

A) 141

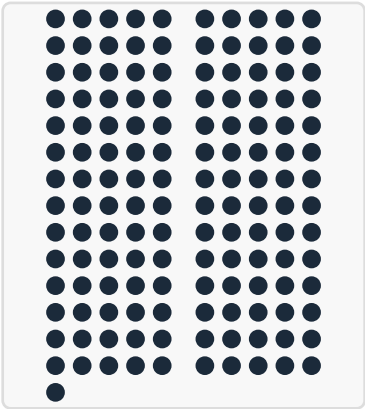

B) 142

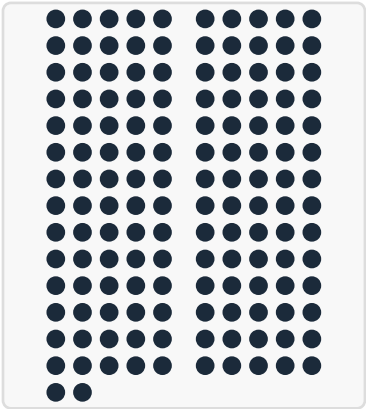

C) 139

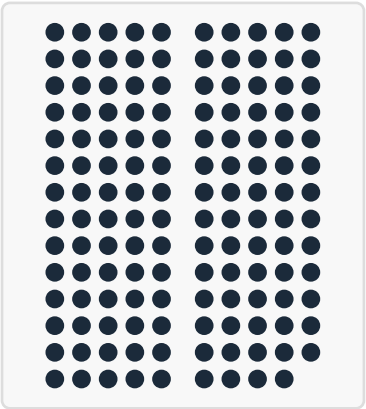

End of Add 1-100 — No. 9

Add 1-100 — No. 9 - Answer Key

1. A) 112	2. A) 15	3. A) 47	4. C) 93
5. B) 122	6. C) 114	7. A) 51	8. A) 117
9. B) 110	10. A) 147	11. B) 52	12. A) 141

Add 1-100

No. 10

12 Questions

Operations: Addition

Range: 1-100

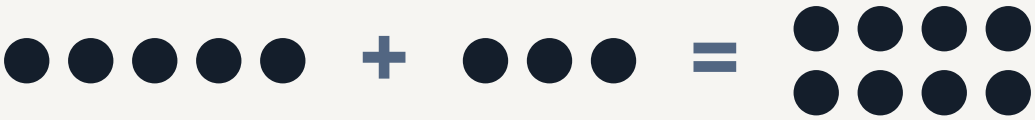

Supporting Differentiated Learning in Numeracy

Structured practice that supports skill development, growth, and confidence.

[1] *Based on research into differentiated instruction and numeracy progression.*

Add 1-100 — No. 10

Name: _____

1 **88 + 41 = ?**

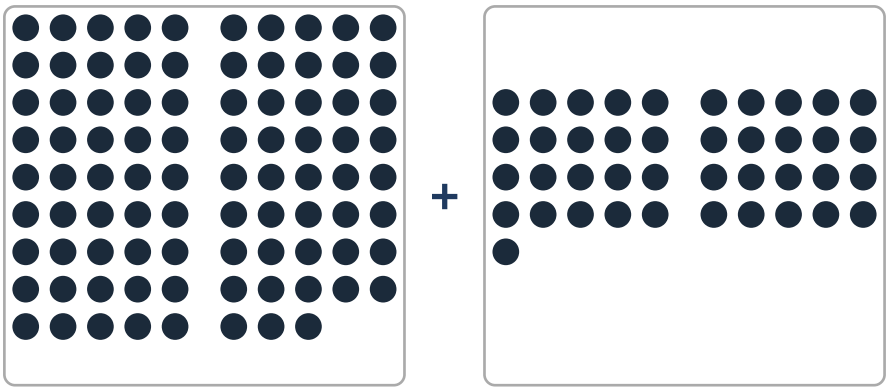

A) 131

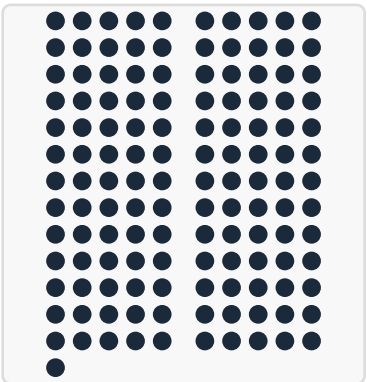

B) 129

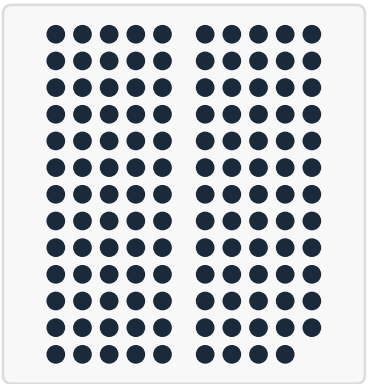

C) 126

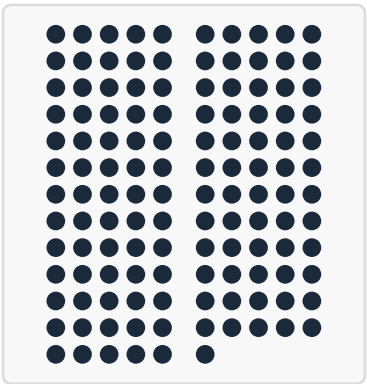

Add 1-100 — No. 10

Name: _____

2 **74 + 9 = ?**

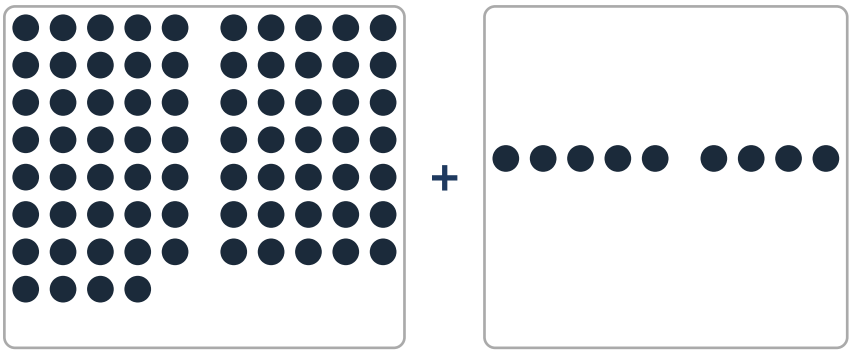

A) 82

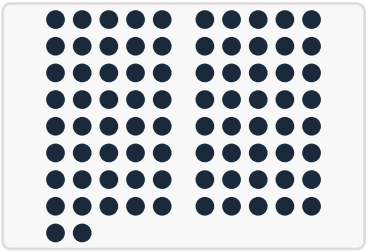

B) 83

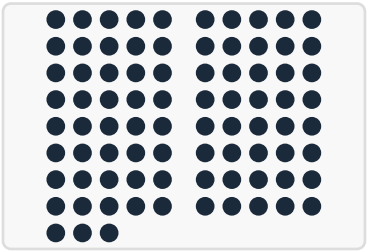

C) 86

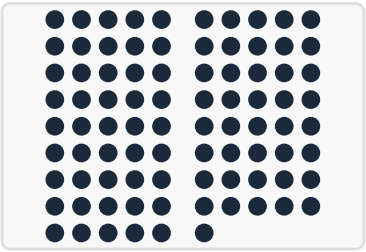

Add 1-100 — No. 10

Name: _____

3 **57 + 97 = ?**

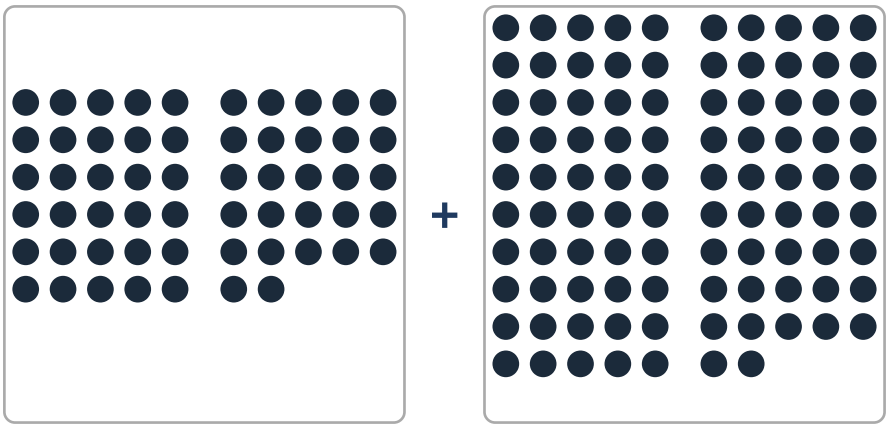

A) 154

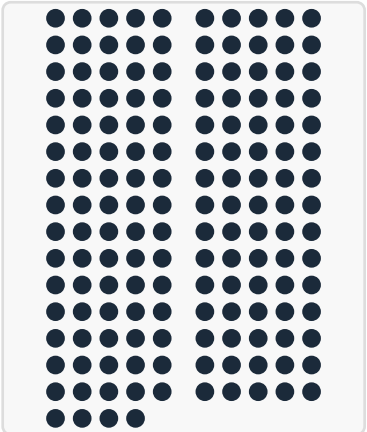

B) 152

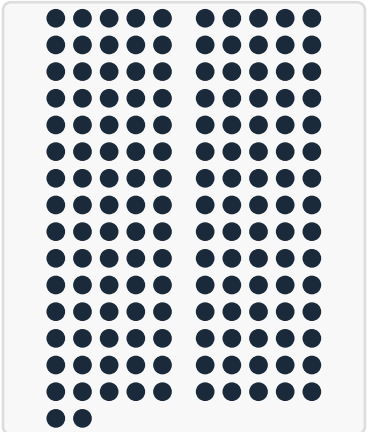

C) 151

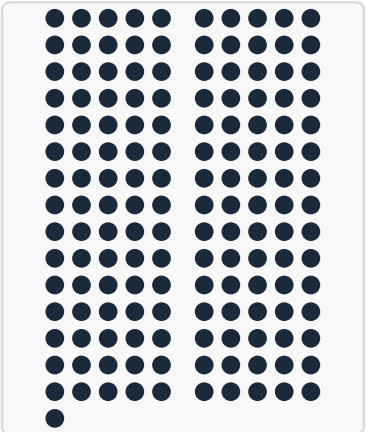

Add 1-100 — No. 10

Name: _____

4 **9 + 94 = ?**

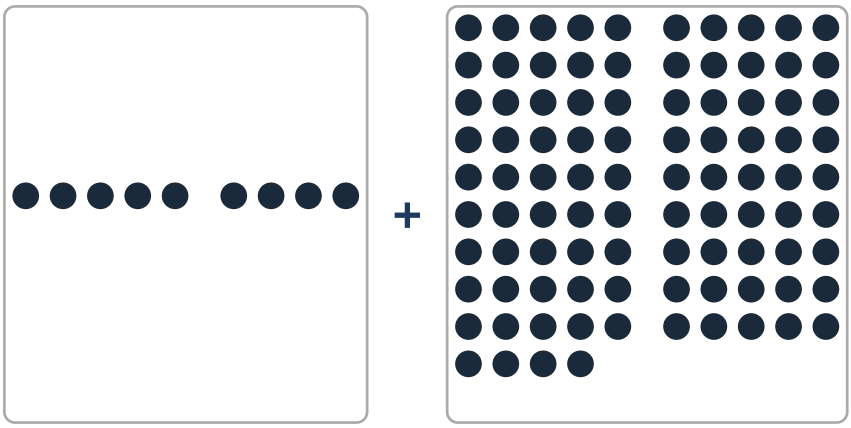

A) 105

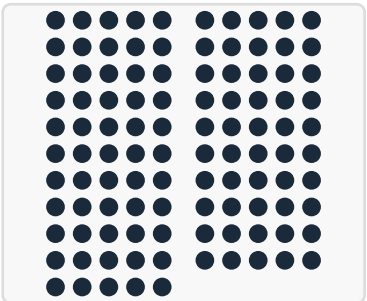

B) 103

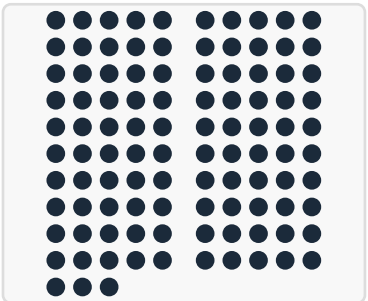

C) 102

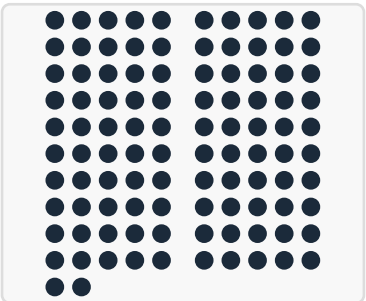

Add 1-100 — No. 10

Name: _____

5 **95 + 74 = ?**

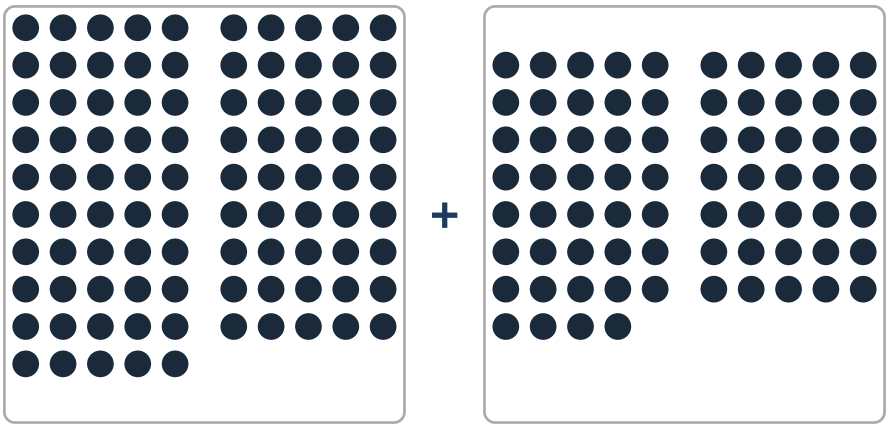

A) 169

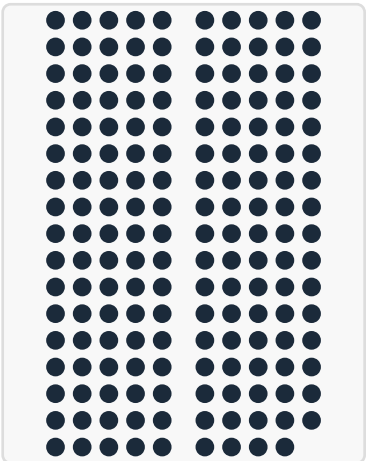

B) 170

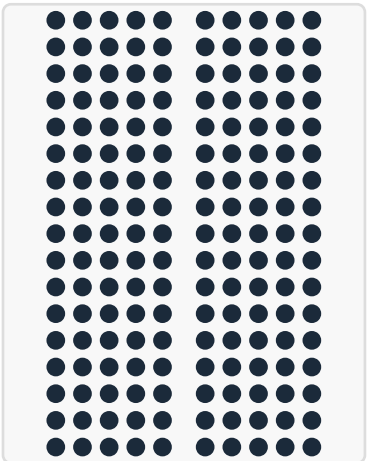

C) 166

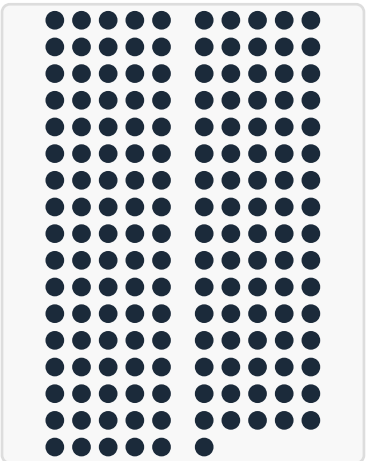

Add 1-100 — No. 10

Name: _____

6 **67 + 42 = ?**

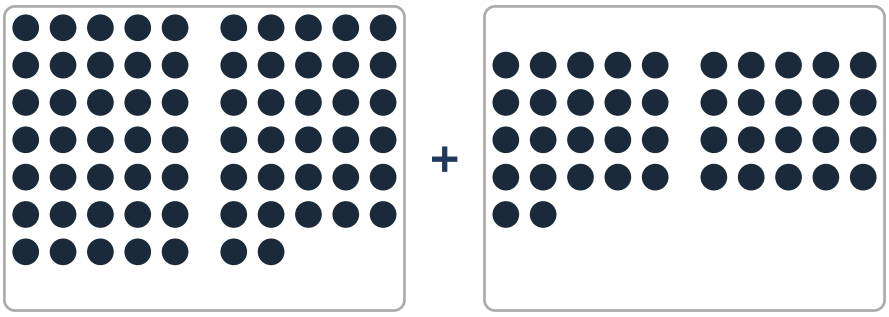

A) 112

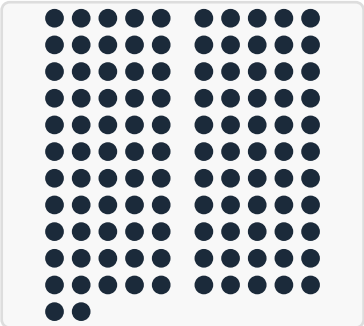

B) 109

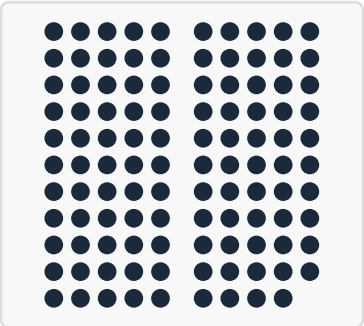

C) 111

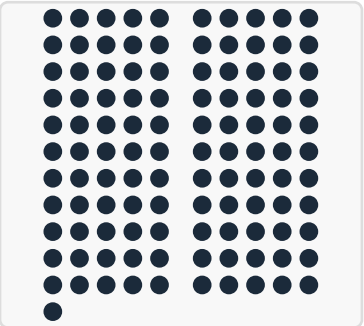

Add 1-100 — No. 10

Name: _____

7 **7 + 50 = ?**

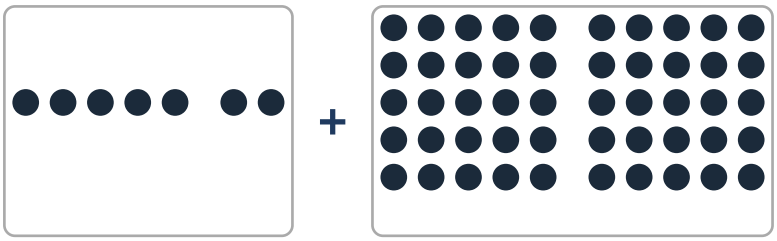

A) 58

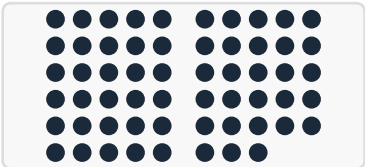

B) 56

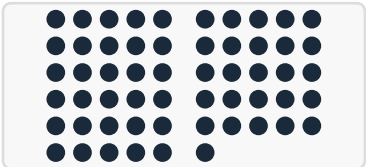

C) 57

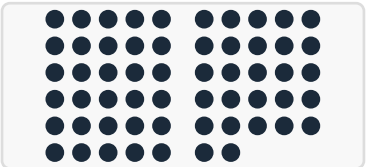

Add 1-100 — No. 10

Name: _____

8 **83 + 83 = ?**

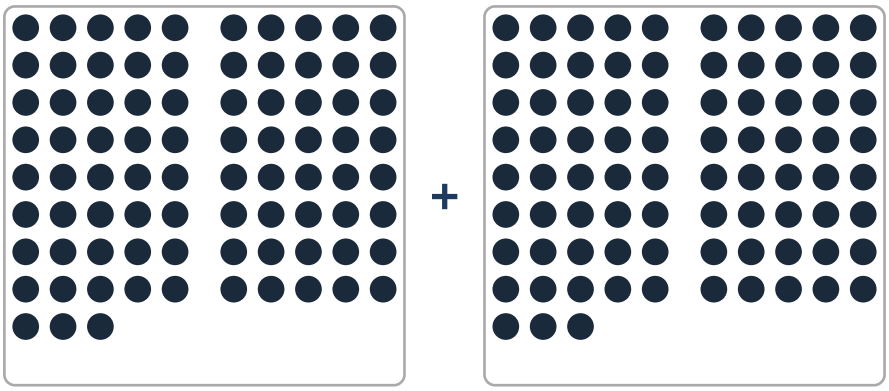

A) 168

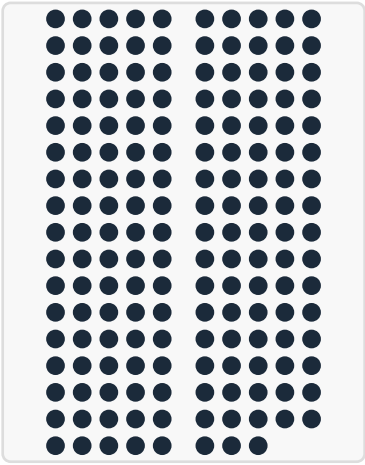

B) 166

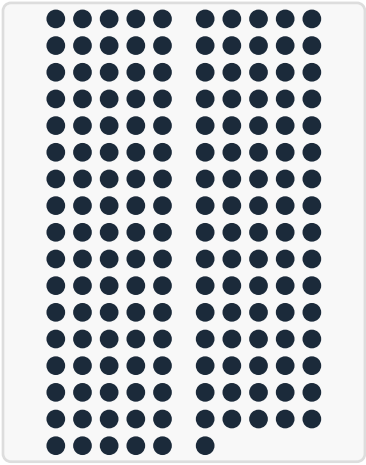

C) 169

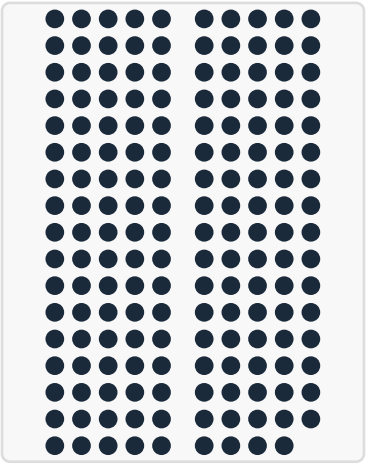

Add 1-100 — No. 10

Name: _____

9 **46 + 27 = ?**

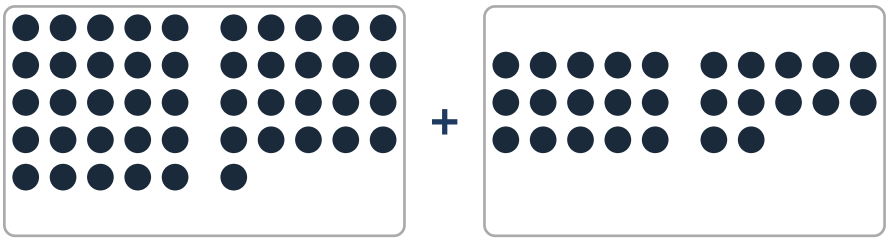

A) 73

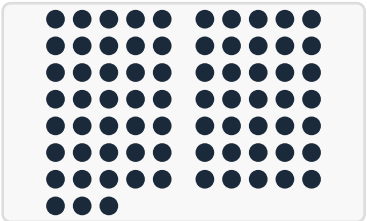

B) 72

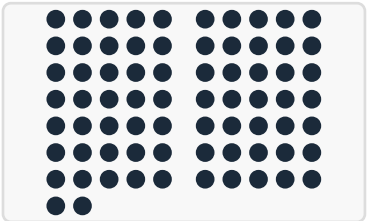

C) 71

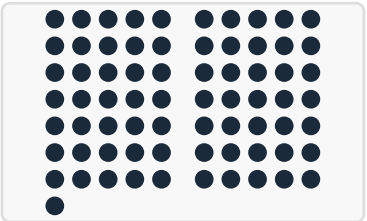

Add 1-100 — No. 10

Name: _____

10 **80 + 95 = ?**

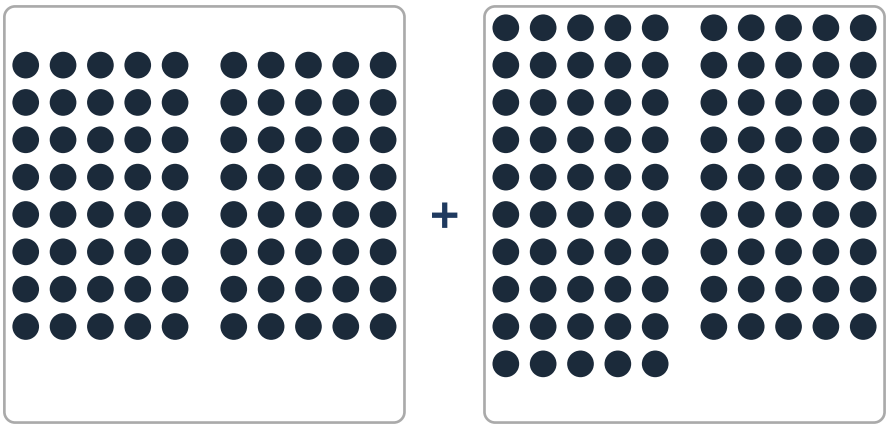

A) 177

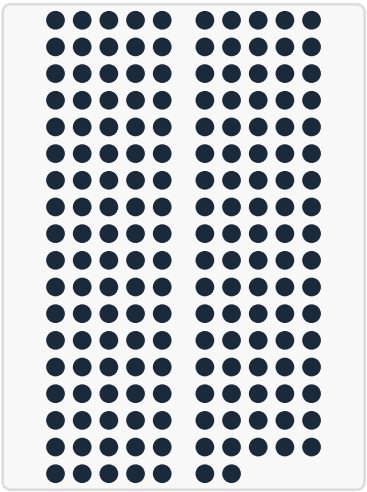

B) 175

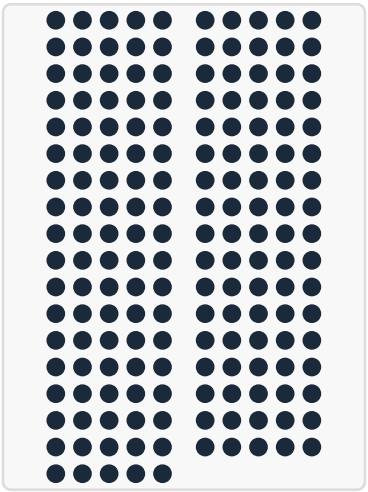

C) 172

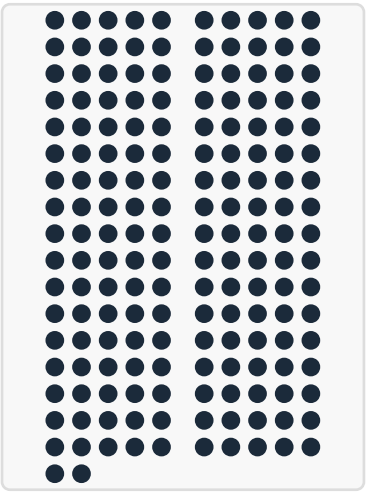

Add 1-100 — No. 10

Name: _____

11 **70 + 14 = ?**

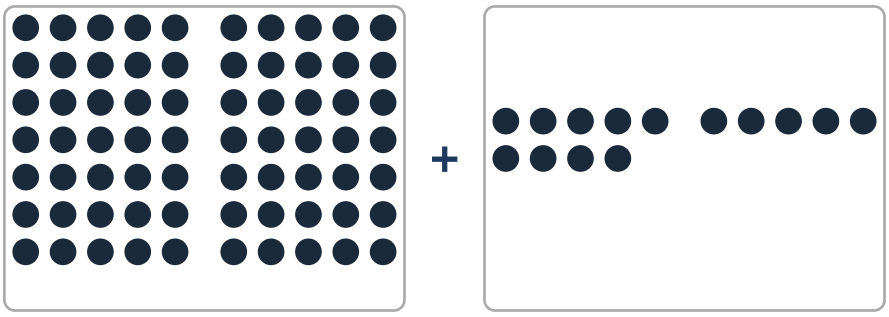

A) 81

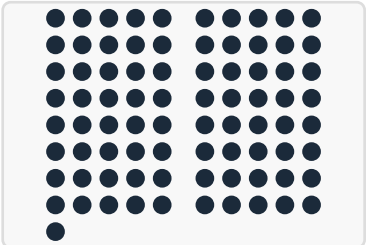

B) 86

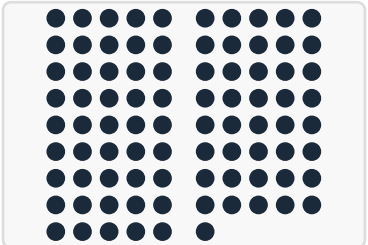

C) 84

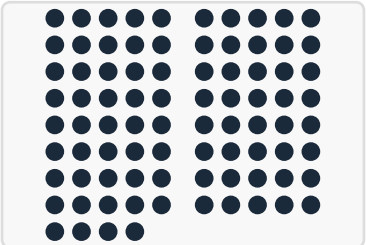

Add 1-100 — No. 10

Name: _____

12 **71 + 53 = ?**

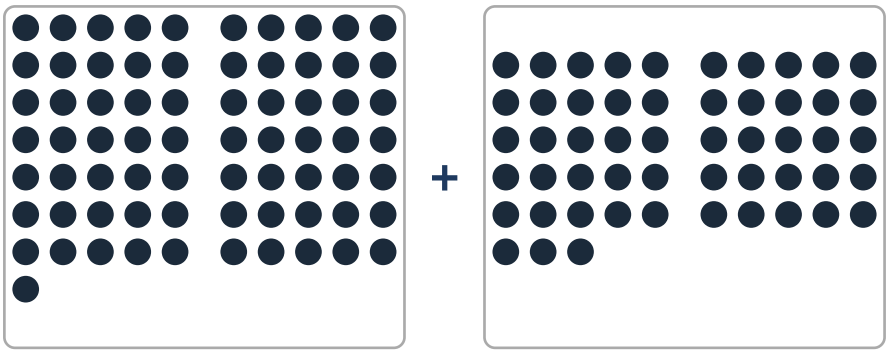

A) 124

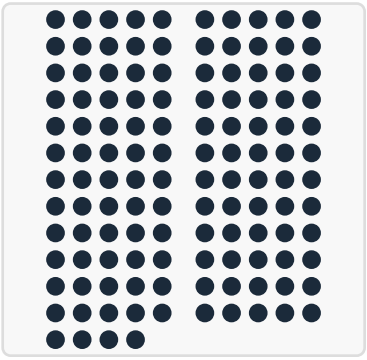

B) 127

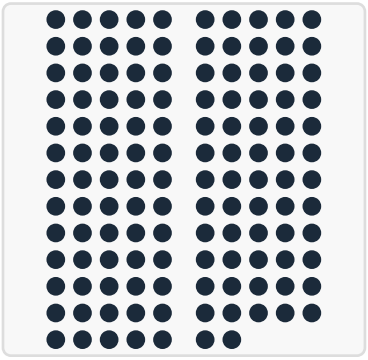

C) 123

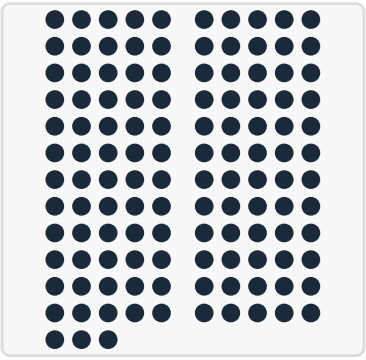

End of Add 1-100 — No. 10

Add 1-100 — No. 10 - Answer Key

1. B) 129	2. B) 83	3. A) 154	4. B) 103
5. A) 169	6. B) 109	7. C) 57	8. B) 166
9. A) 73	10. B) 175	11. C) 84	12. A) 124