Add 1-200

No. 1

12 Questions

Operations: Addition

Range: 1-200

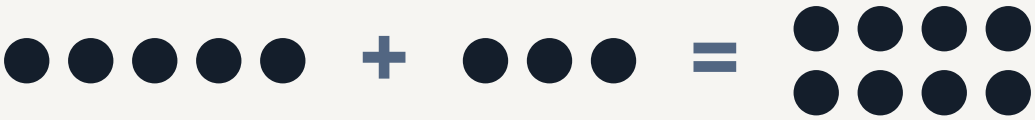

Supporting Differentiated Learning in Numeracy

Structured practice that supports skill development, growth, and confidence.

[1] *Based on research into differentiated instruction and numeracy progression.*

Add 1-200 — No. 1

Name: _____

1

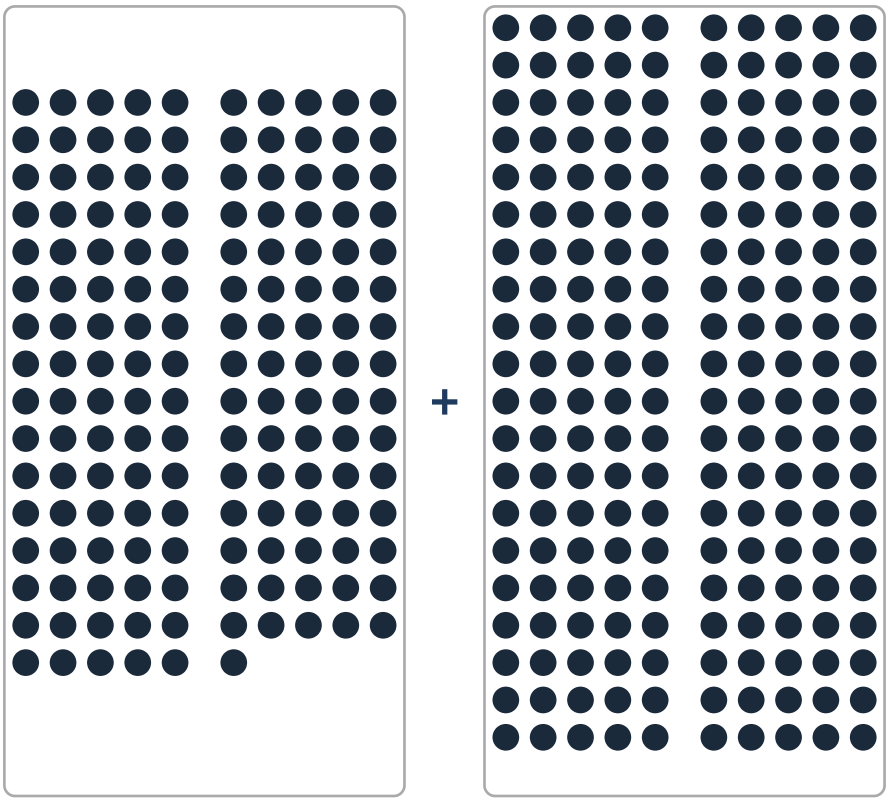

156 + 200 = ?

+ = ?

A) 356

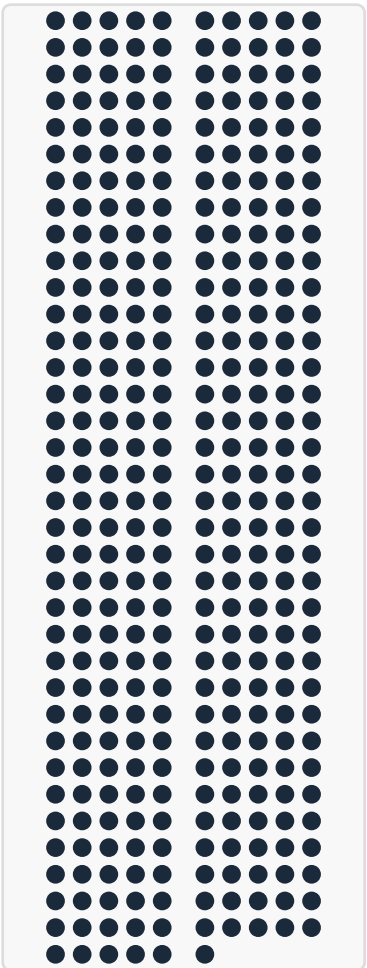

B) 355

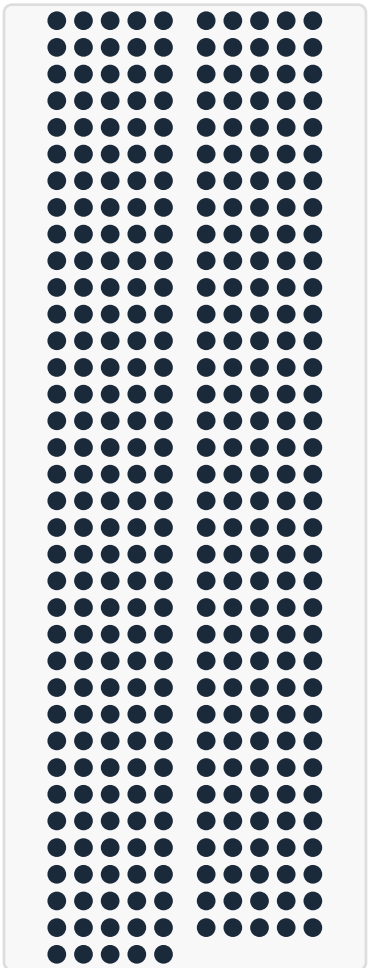

C) 359

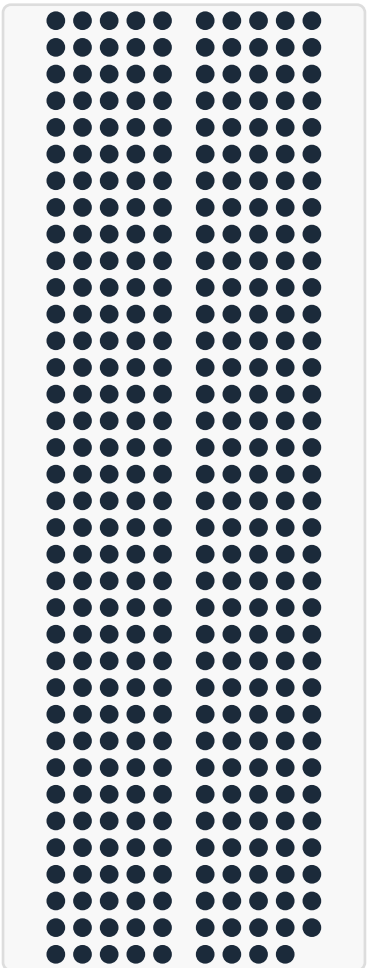

Add 1-200 — No. 1

Name: _____

2 **66 + 74 = ?**

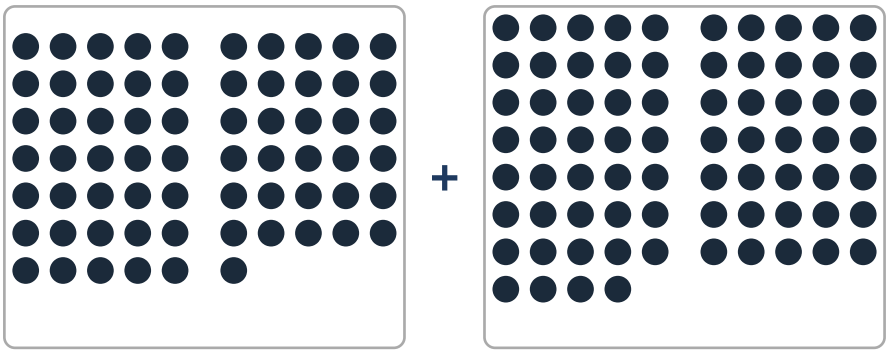

A) 143

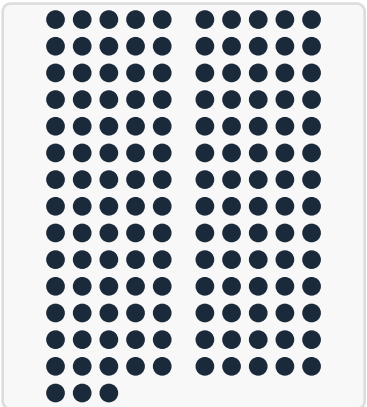

B) 140

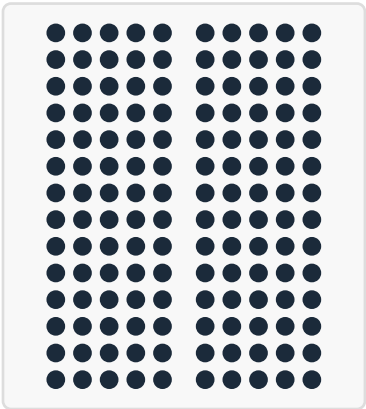

C) 141

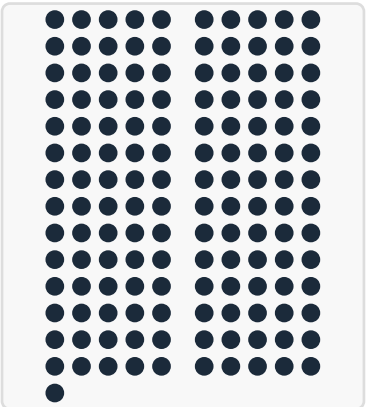

Add 1-200 — No. 1

Name: _____

3 **149 + 107 = ?**

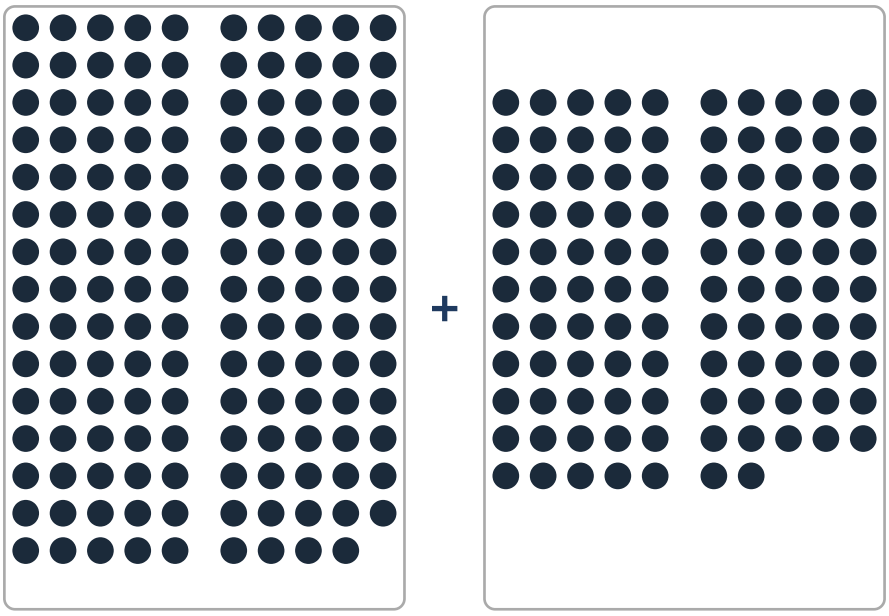

A) 255

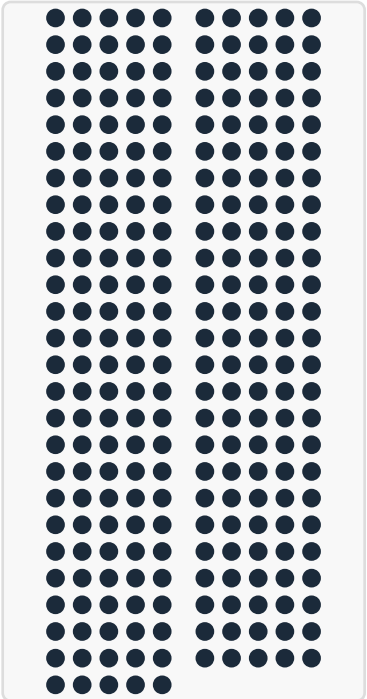

B) 257

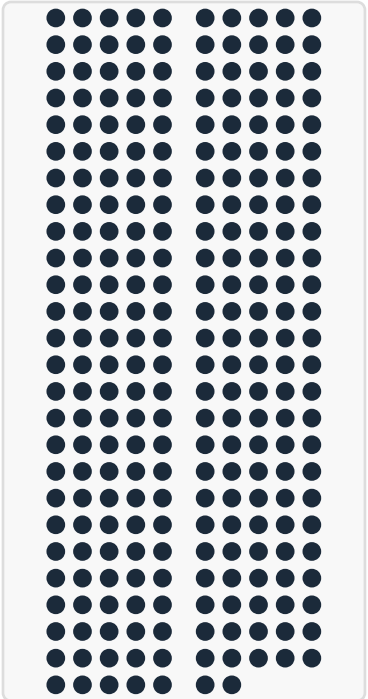

C) 256

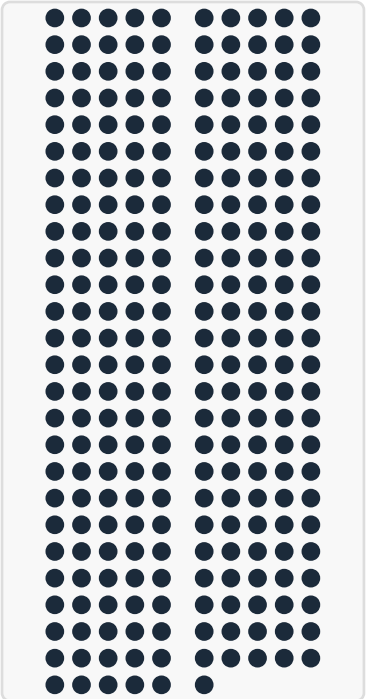

Add 1-200 — No. 1

Name: _____

4 **129 + 92 = ?**

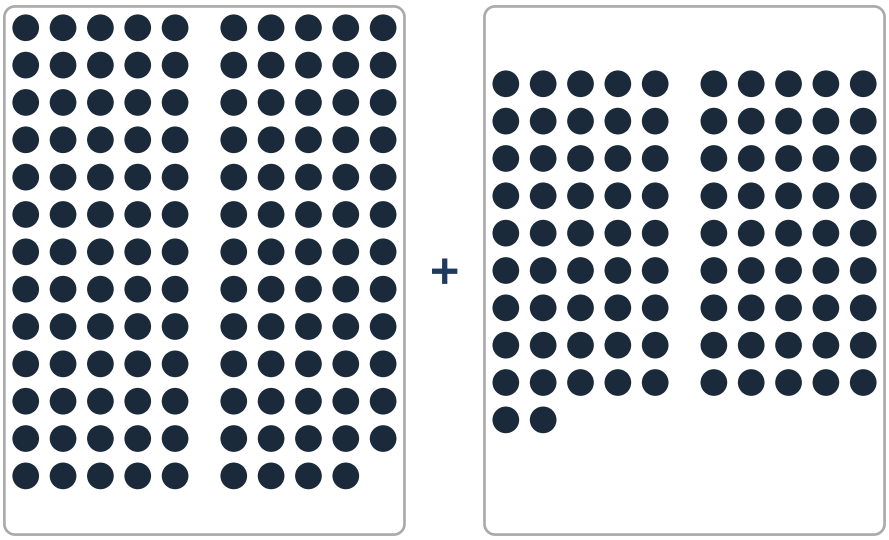

A) 221

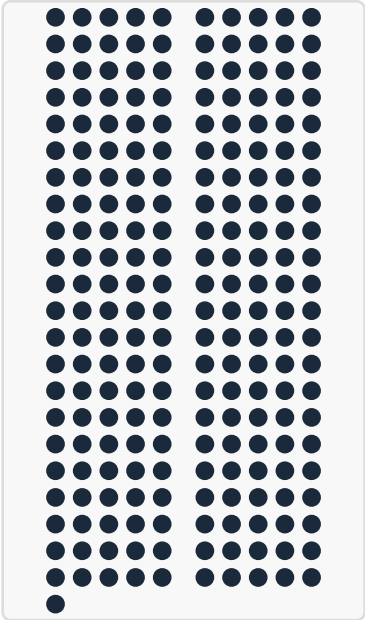

B) 219

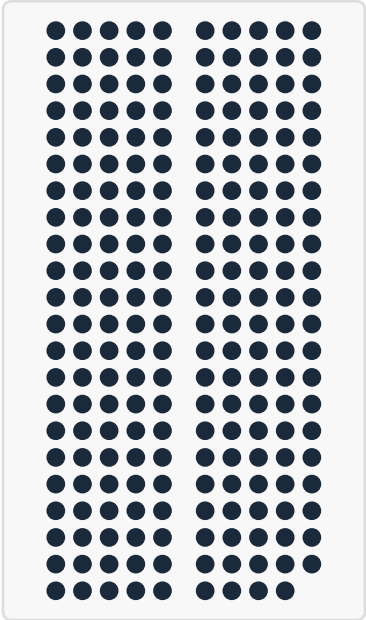

C) 220

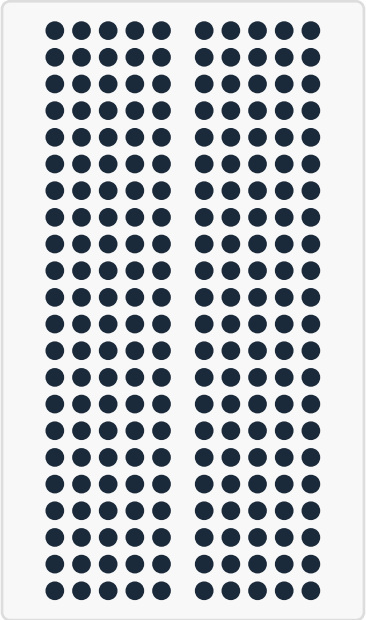

Add 1-200 — No. 1

Name: _____

5 **30 + 17 = ?**

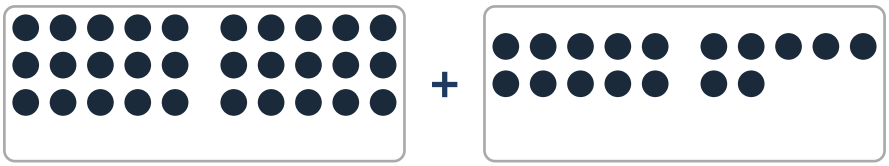

A) 46

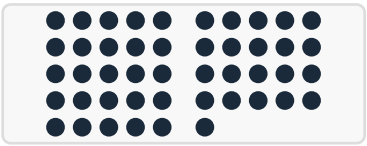

B) 44

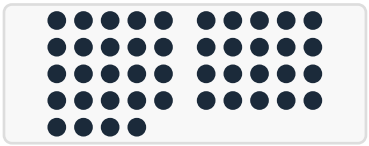

C) 47

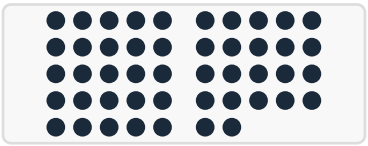

Add 1-200 — No. 1

Name: _____

6 **69 + 163 = ?**

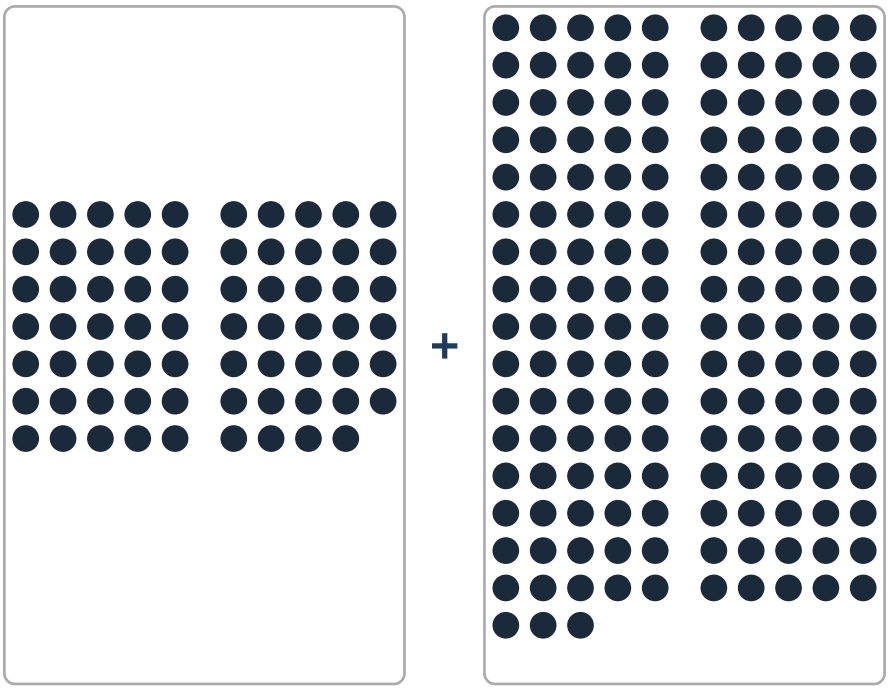

A) 232

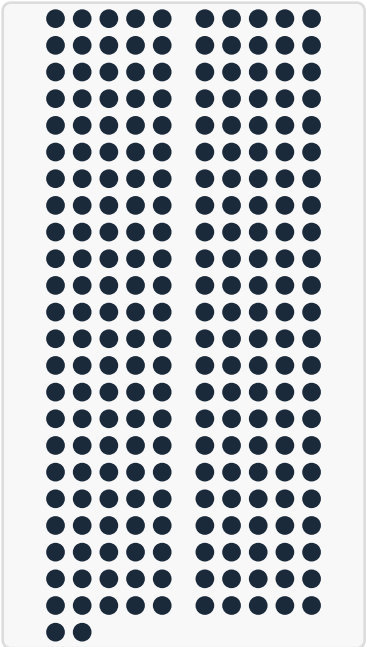

B) 233

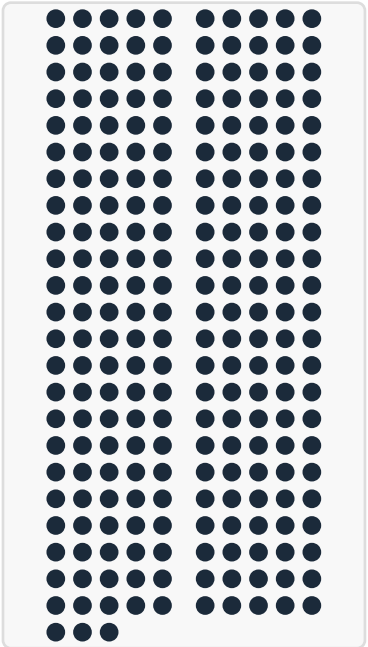

C) 229

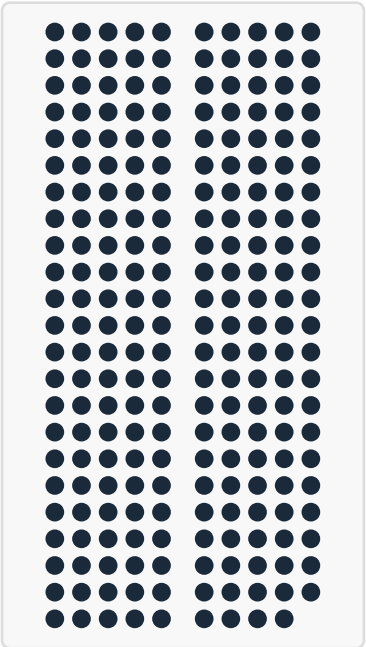

Add 1-200 — No. 1

Name: _____

7 **163 + 107 = ?**

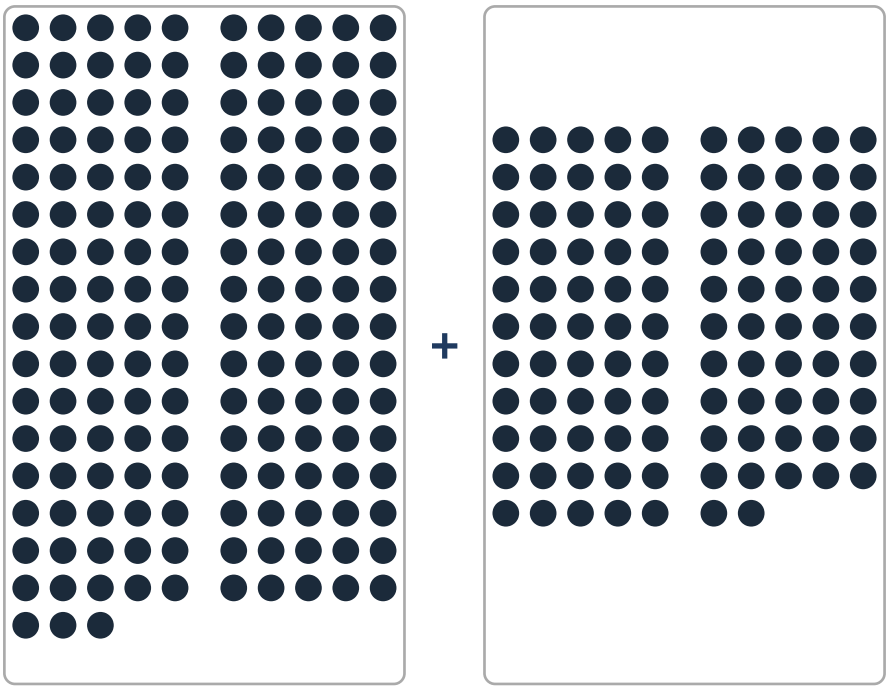

A) 270

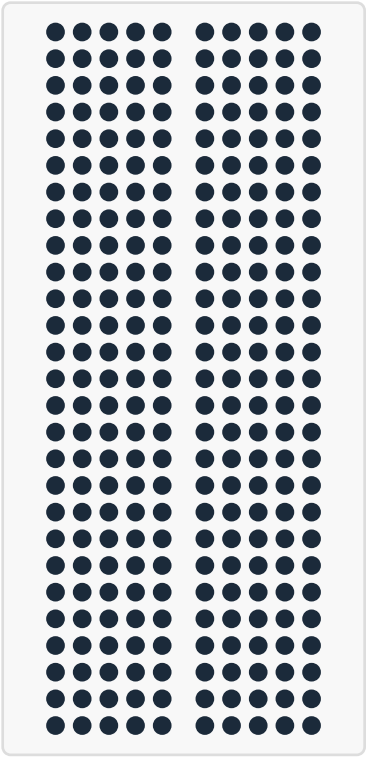

B) 269

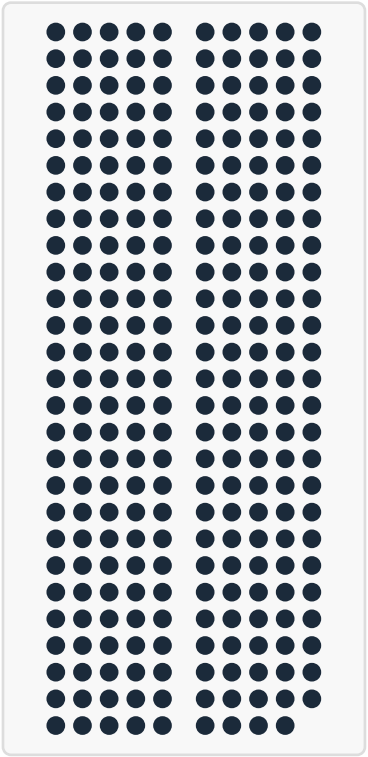

C) 273

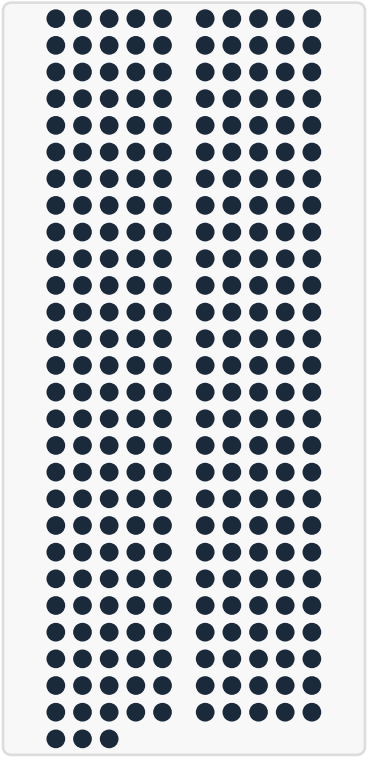

Add 1-200 — No. 1

Name: _____

8 **110 + 179 = ?**

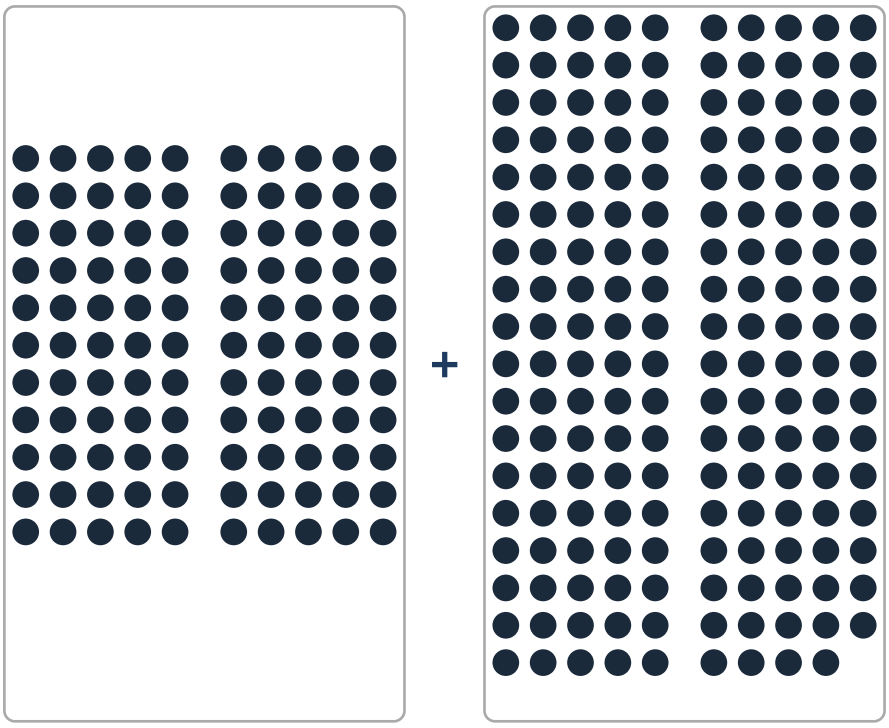

A) 286

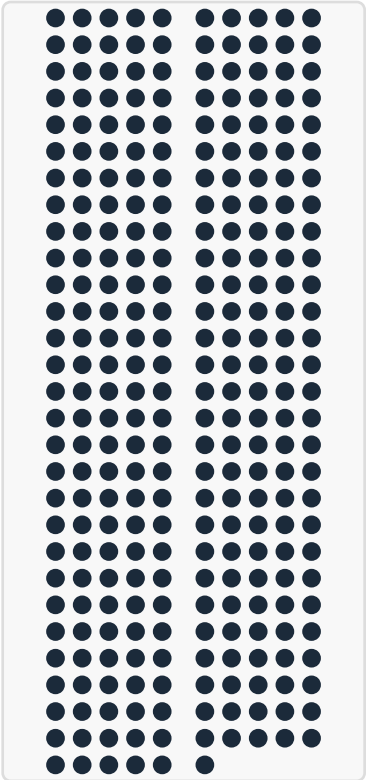

B) 290

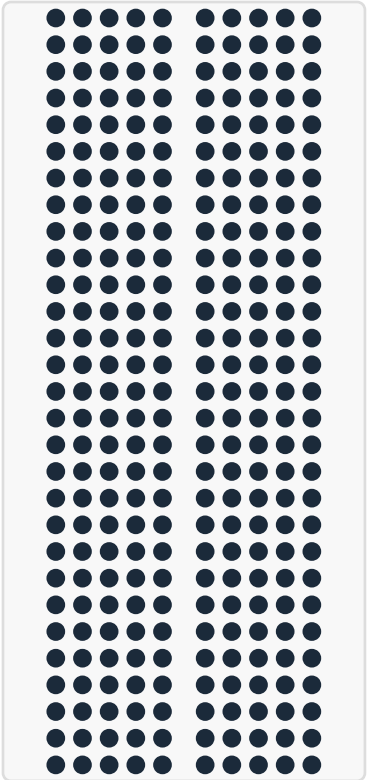

C) 289

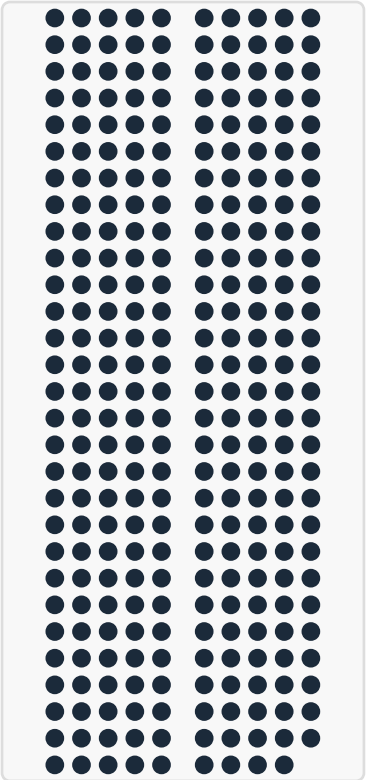

Add 1-200 — No. 1

Name: _____

9 **48 + 50 = ?**

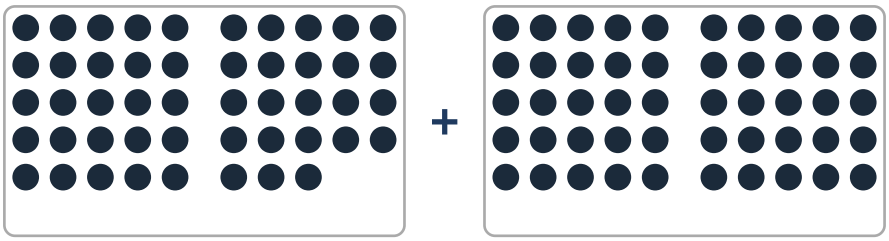

A) 100

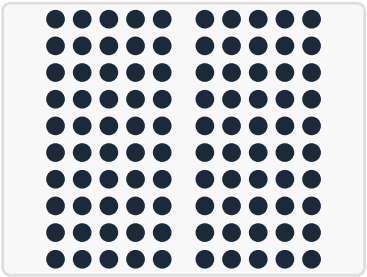

B) 98

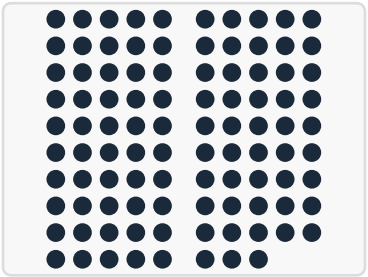

C) 99

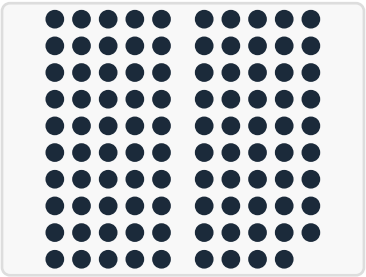

Add 1-200 — No. 1

Name: _____

10 **155 + 191 = ?**

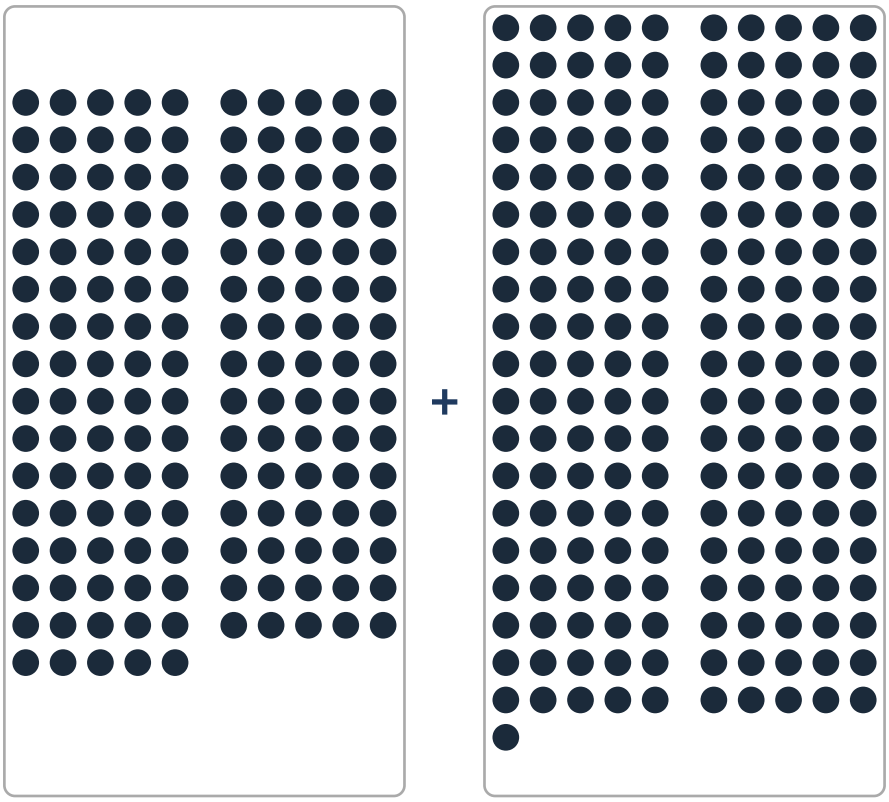

A) 346

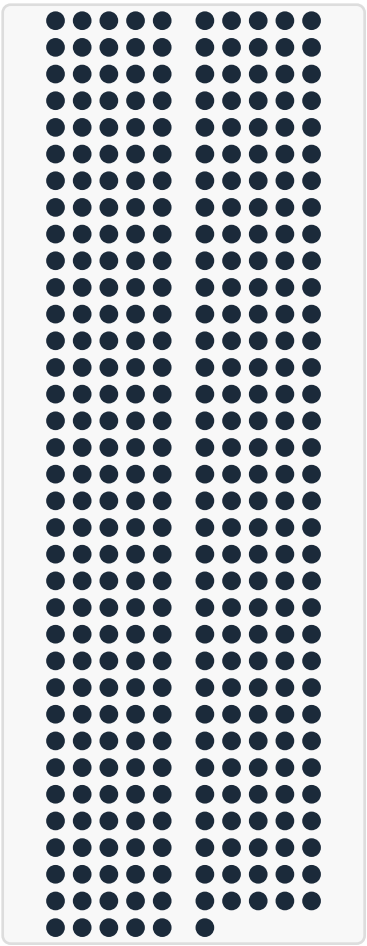

B) 343

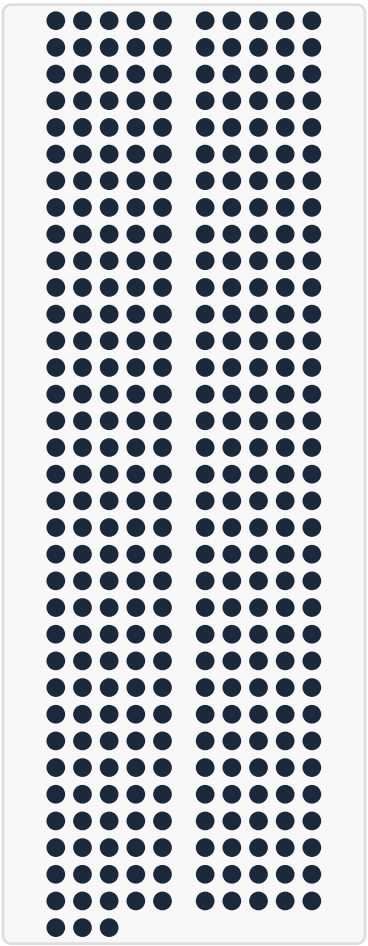

C) 348

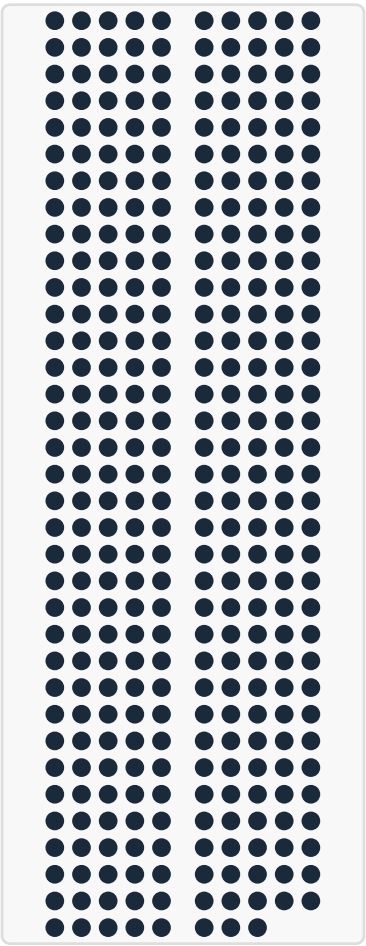

Add 1-200 — No. 1

Name: _____

11 **65 + 32 = ?**

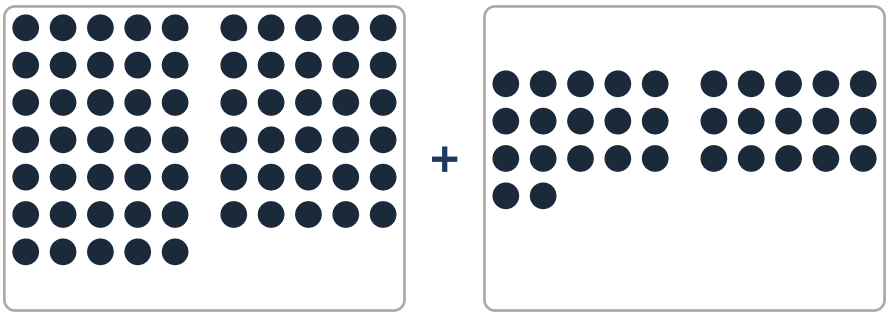

A) 98

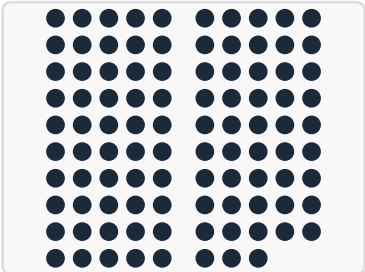

B) 100

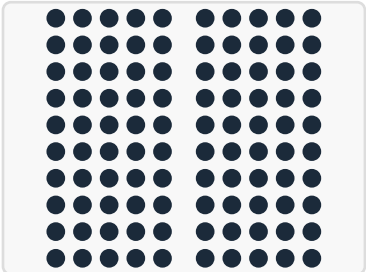

C) 97

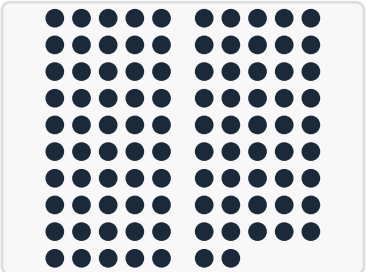

Add 1-200 — No. 1

Name: _____

12 **50 + 140 = ?**

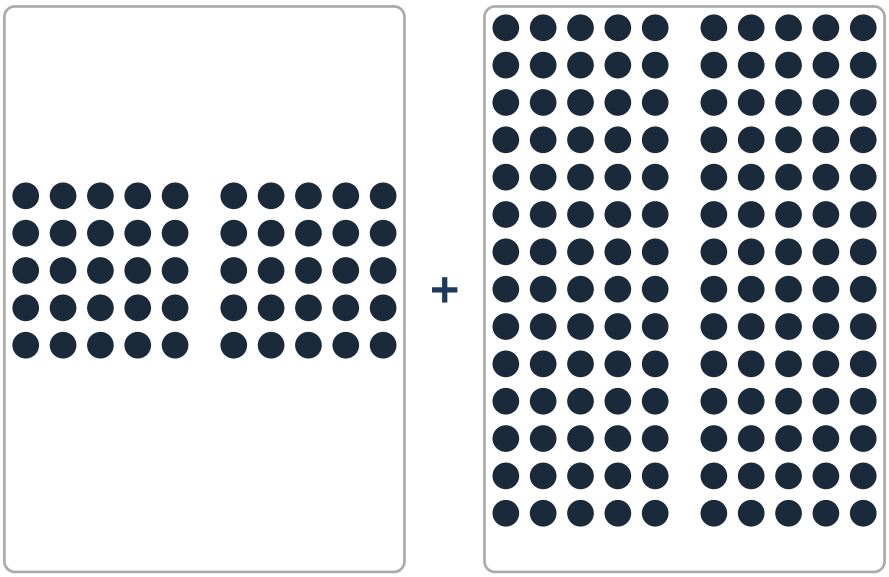

A) 192

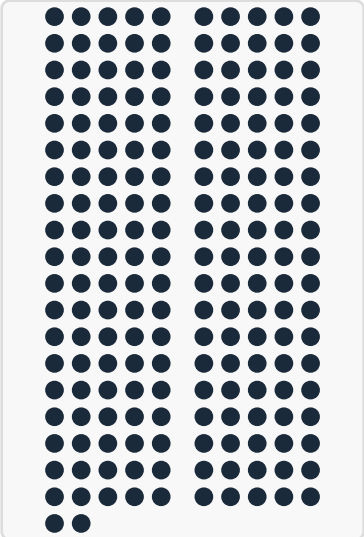

B) 187

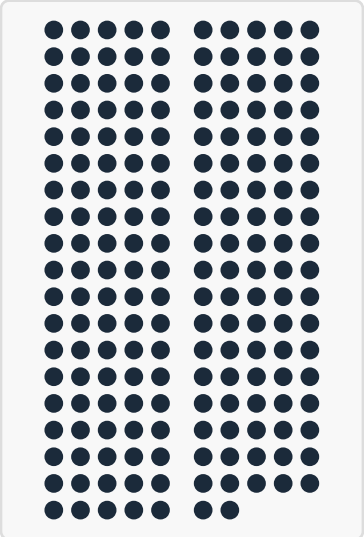

C) 190

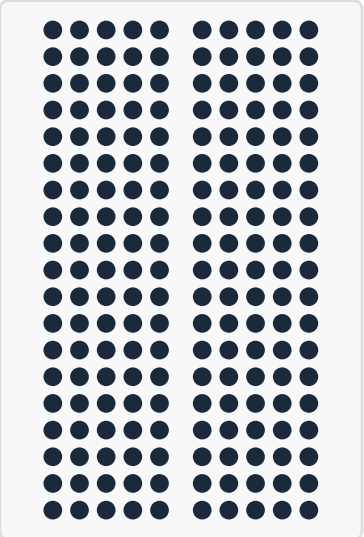

End of Add 1-200 — No. 1

Add 1-200 — No. 1 - Answer Key

1. A) 356	2. B) 140	3. C) 256	4. A) 221
5. C) 47	6. A) 232	7. A) 270	8. C) 289
9. B) 98	10. A) 346	11. C) 97	12. C) 190

Add 1-200

No. 2

12 Questions

Operations: Addition

Range: 1-200

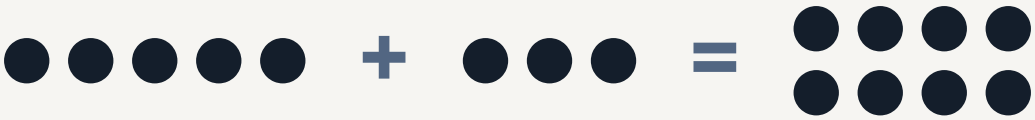

Supporting Differentiated Learning in Numeracy

Structured practice that supports skill development, growth, and confidence.

[1] *Based on research into differentiated instruction and numeracy progression.*

Add 1-200 — No. 2

Name: _____

1 199 + 178 = ?

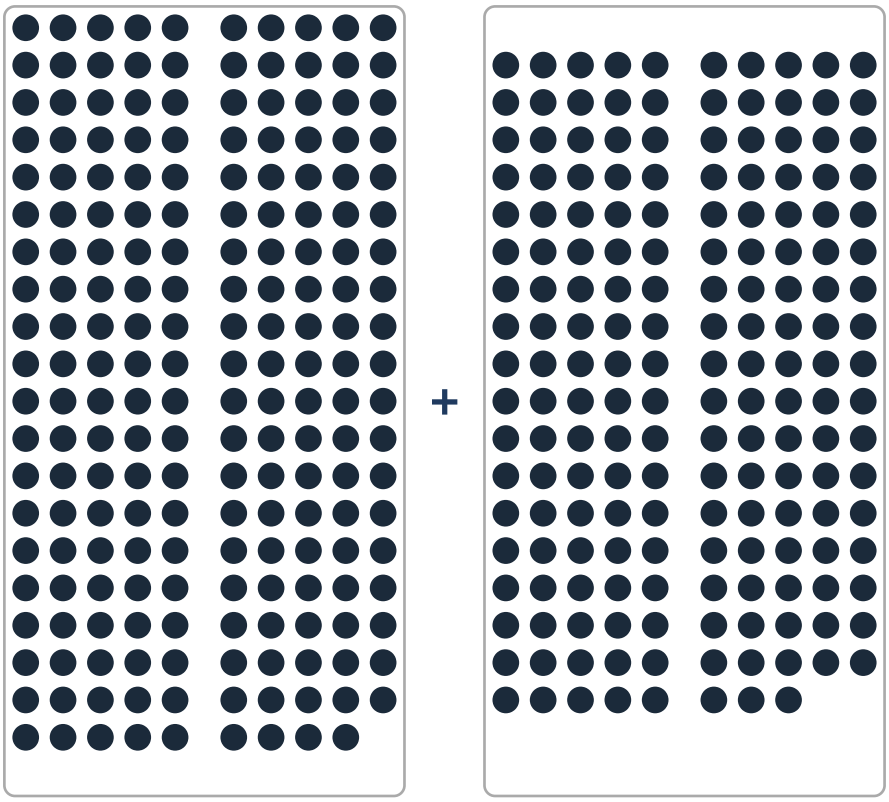

A) 376

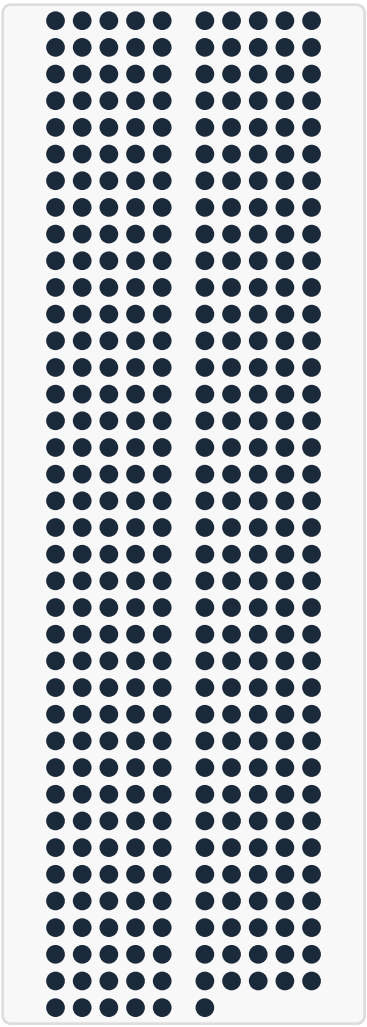

B) 379

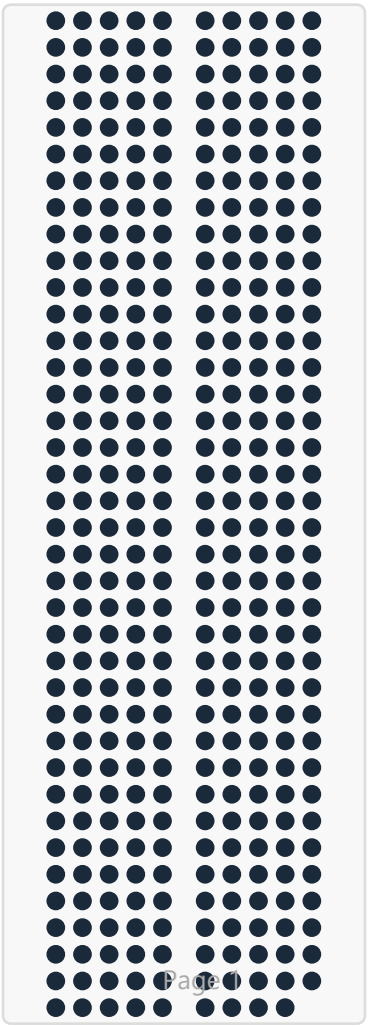

C) 377

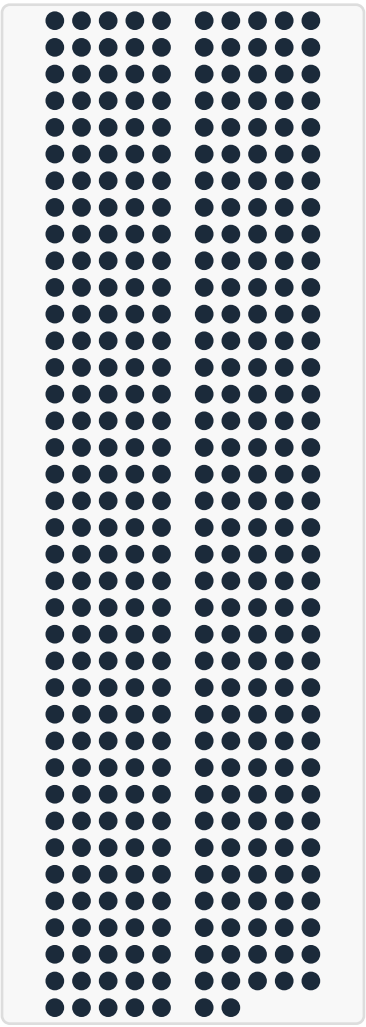

Add 1-200 — No. 2

Name: _____

2 **95 + 183 = ?**

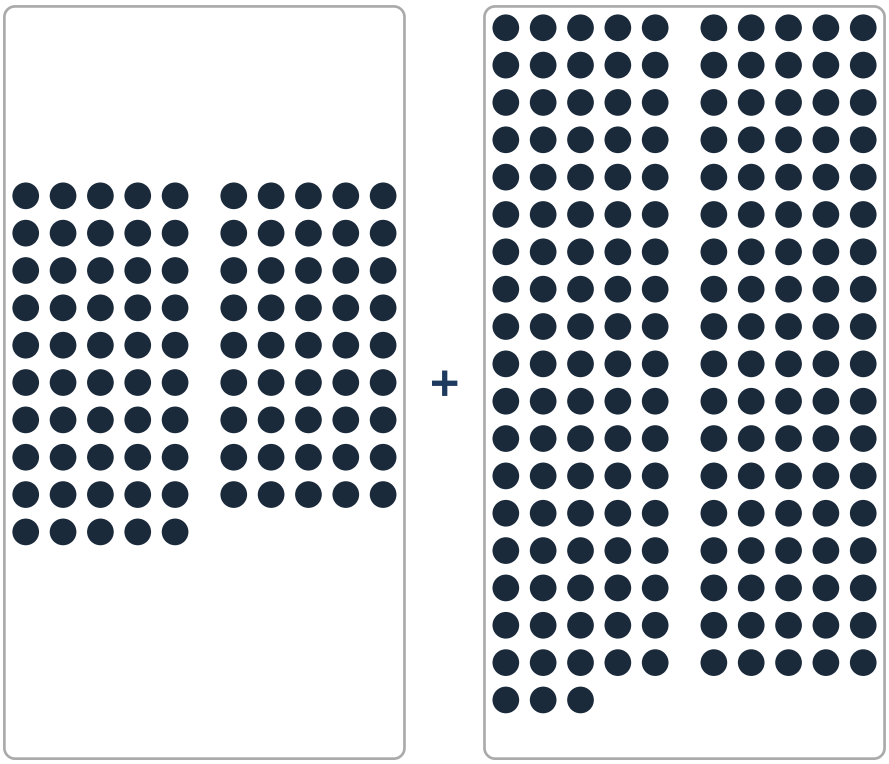

A) 277

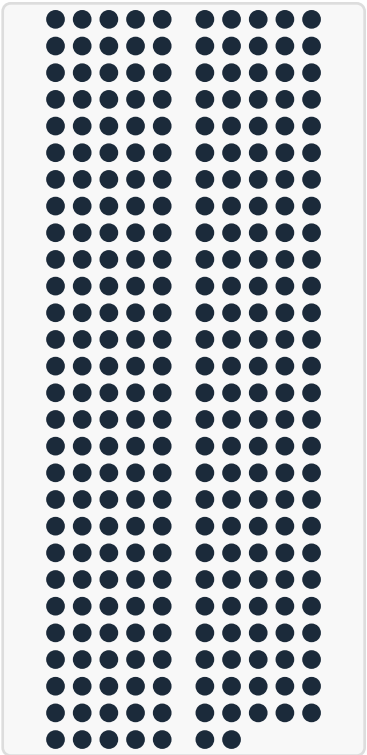

B) 278

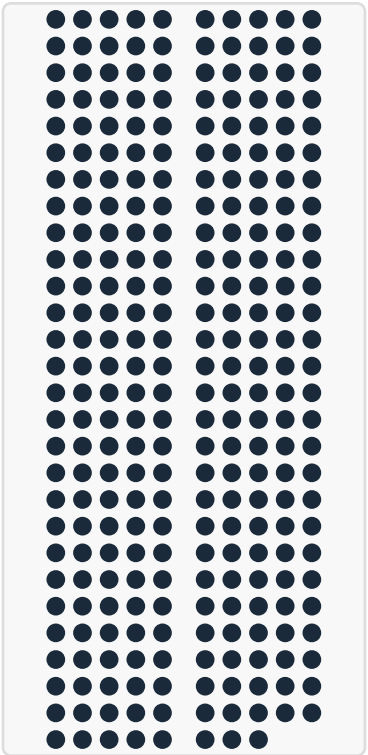

C) 280

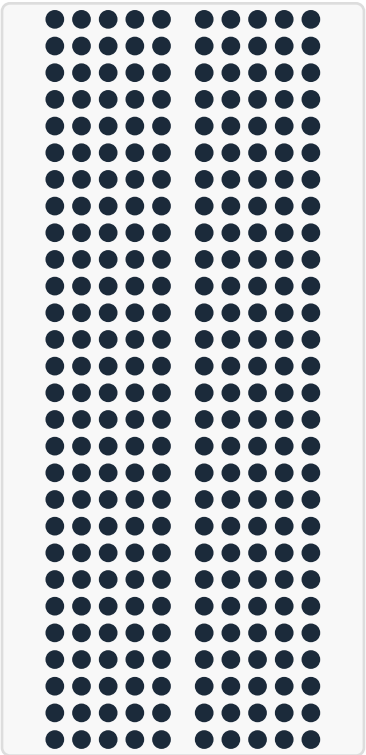

Add 1-200 — No. 2

Name: _____

3 **181 + 74 = ?**

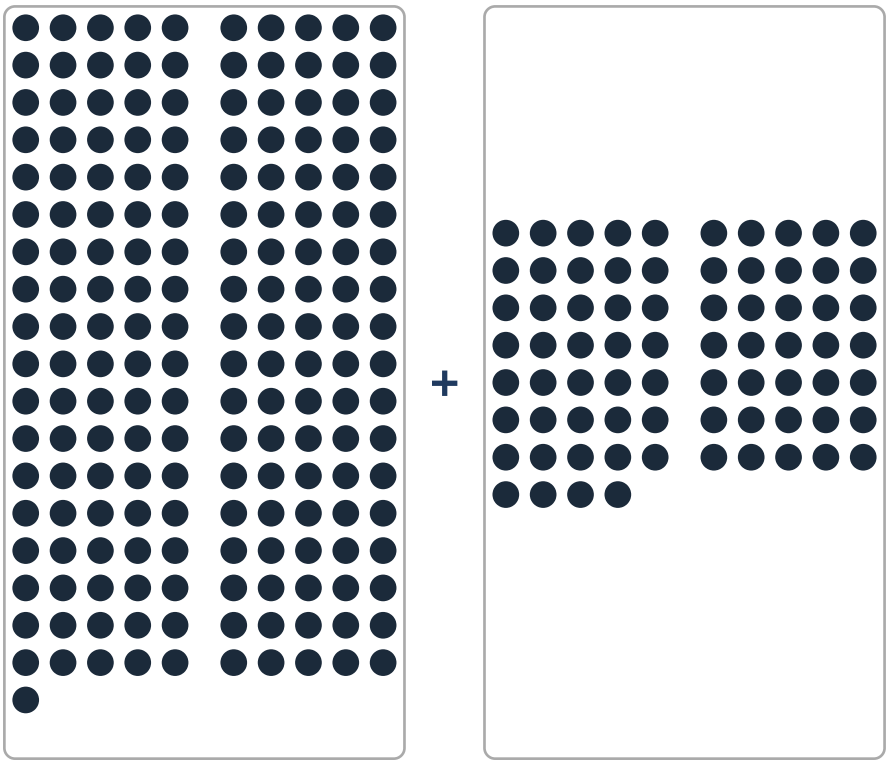

A) 253

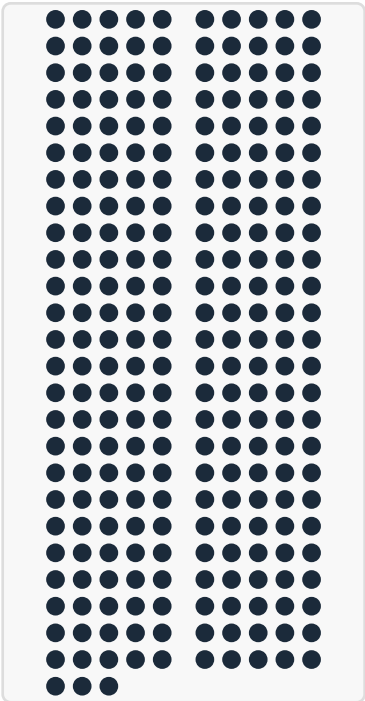

B) 255

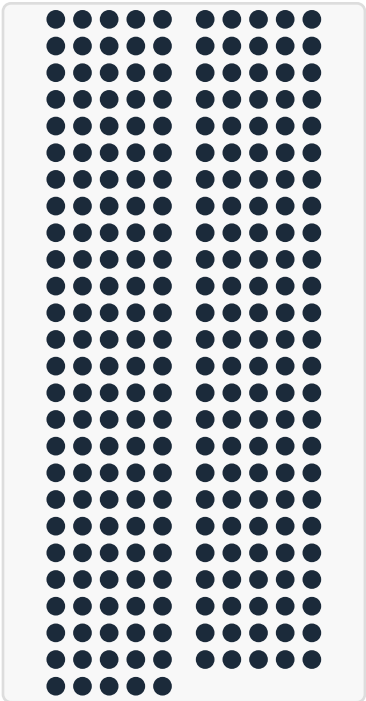

C) 257

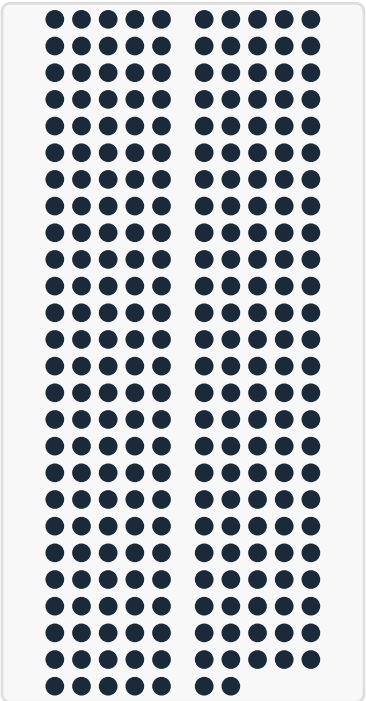

Add 1-200 — No. 2

Name: _____

4 **57 + 58 = ?**

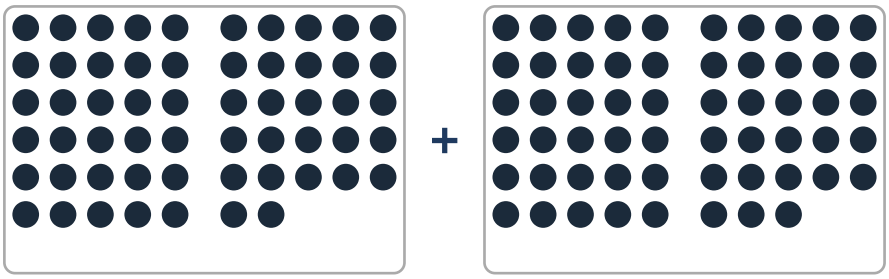

A) 115

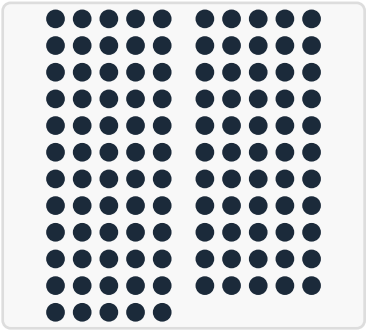

B) 112

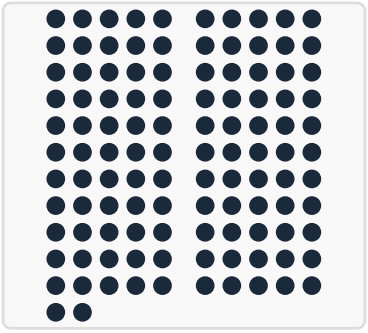

C) 117

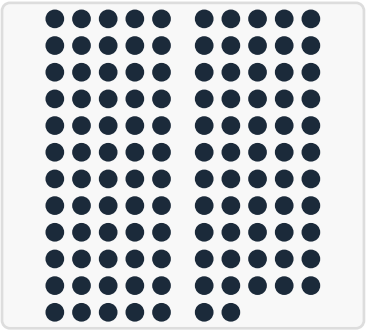

Add 1-200 — No. 2

Name: _____

5 **40 + 35 = ?**

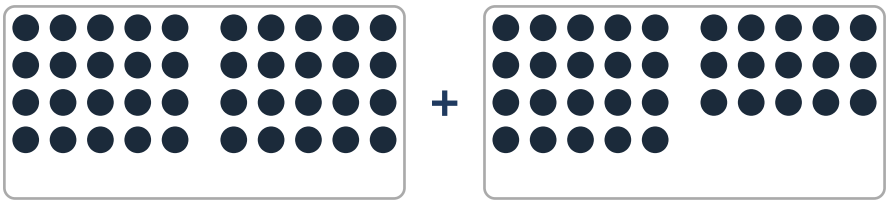

A) 75

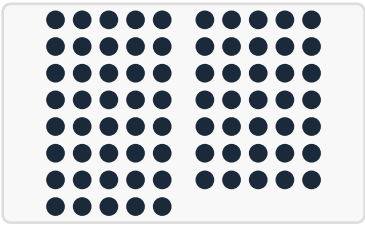

B) 74

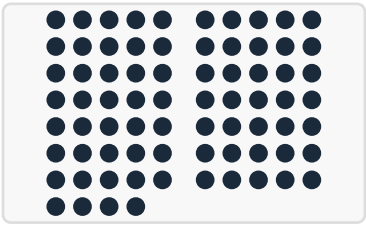

C) 72

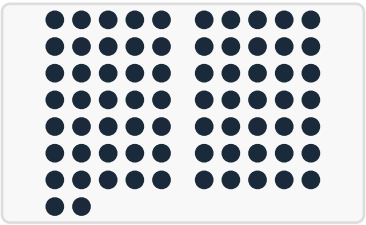

Add 1-200 — No. 2

Name: _____

6 **45 + 23 = ?**

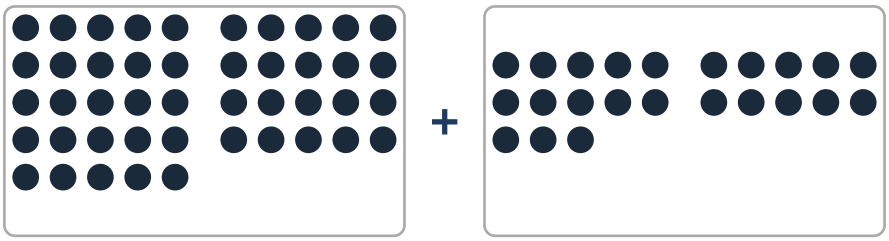

A) 68

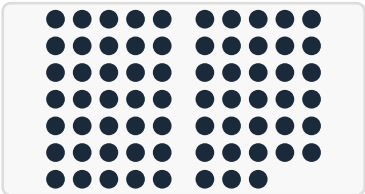

B) 66

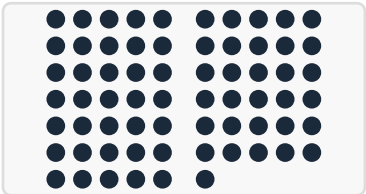

C) 69

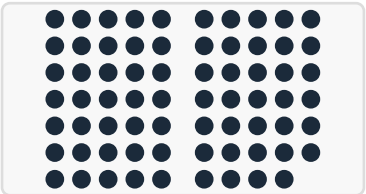

Add 1-200 — No. 2

Name: _____

7 **43 + 1 = ?**

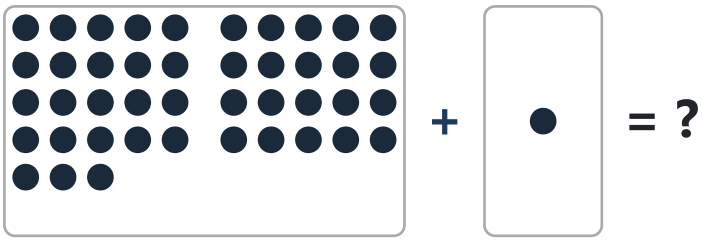

A) 44

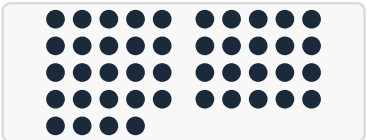

B) 42

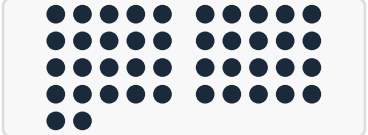

C) 43

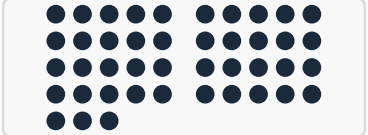

Add 1-200 — No. 2

Name: _____

8 **76 + 115 = ?**

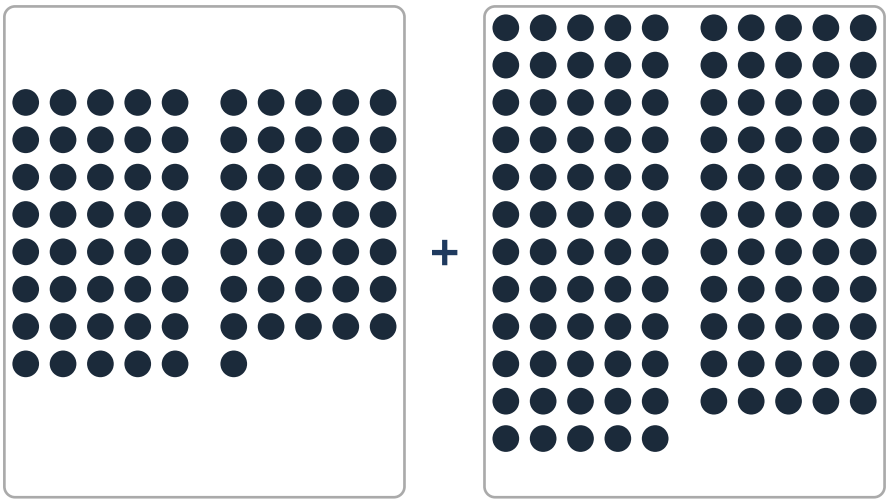

A) 191

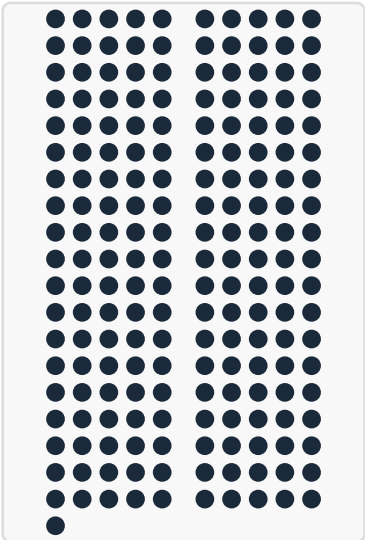

B) 192

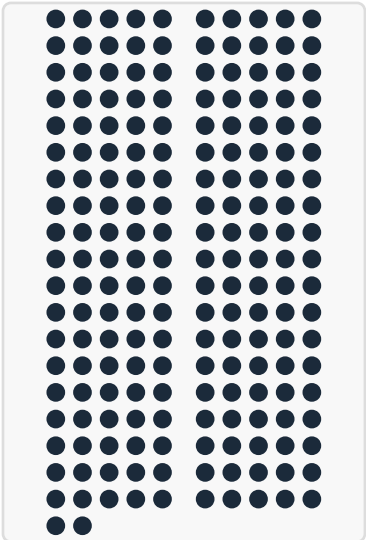

C) 190

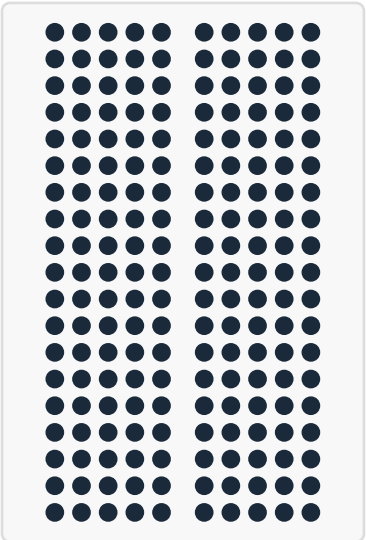

Add 1-200 — No. 2

Name: _____

9 **194 + 19 = ?**

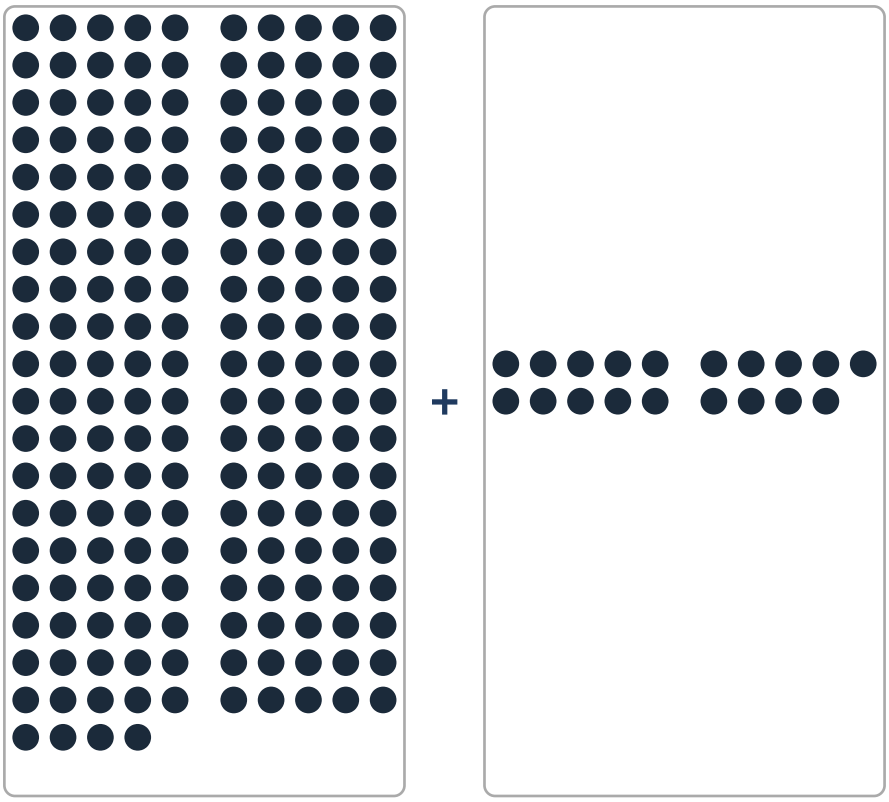

A) 210

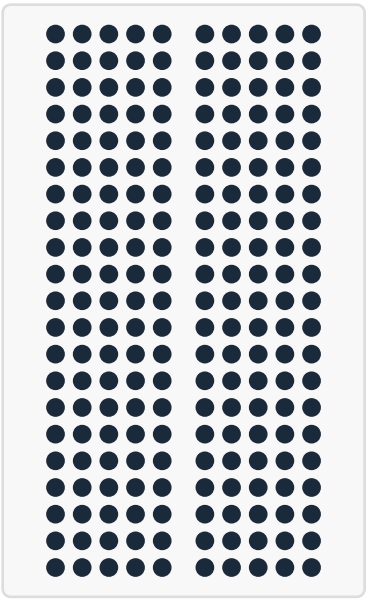

B) 216

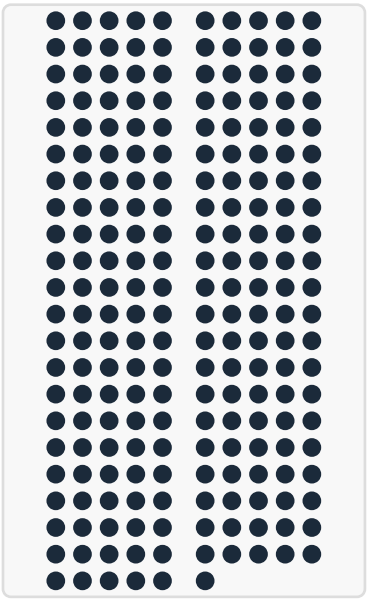

C) 213

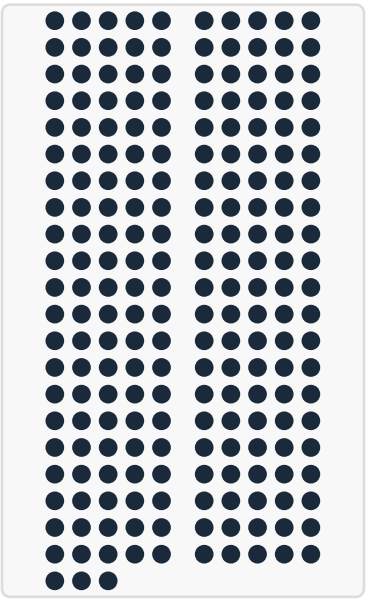

Add 1-200 — No. 2

Name: _____

10 **179 + 25 = ?**

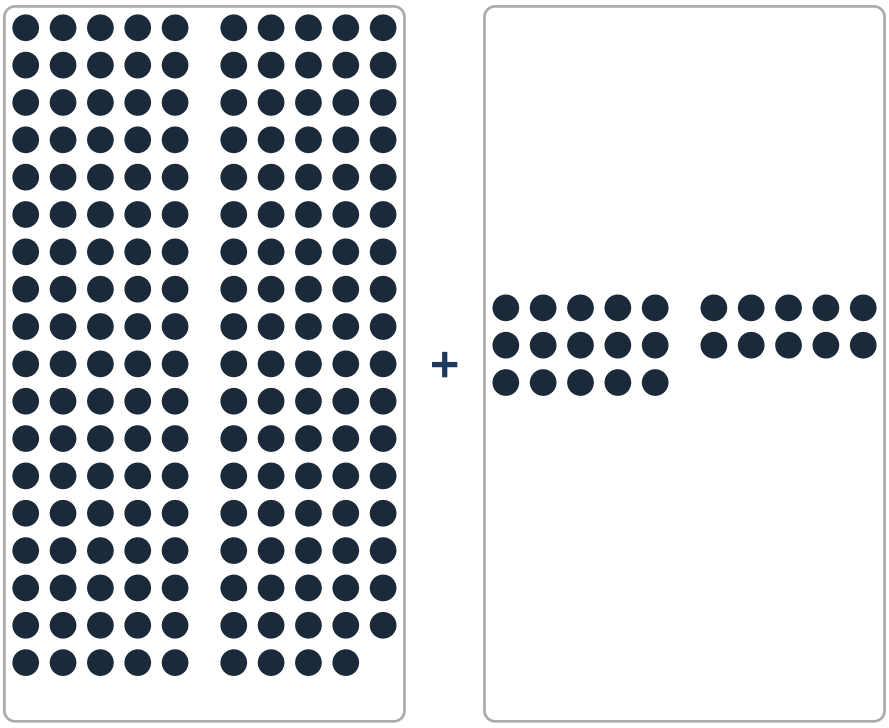

A) 207

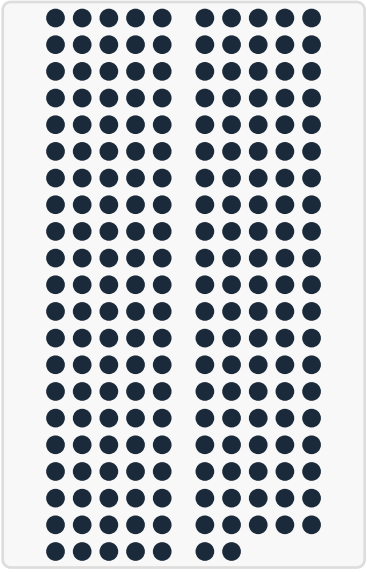

B) 204

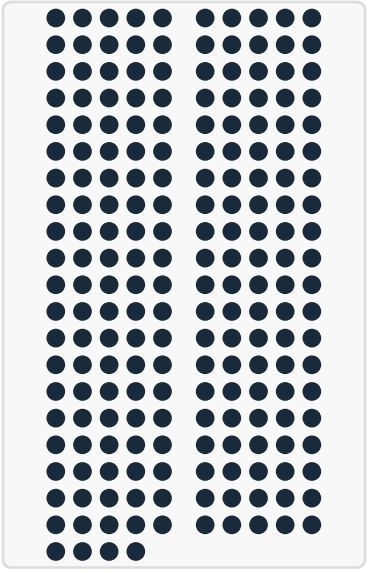

C) 202

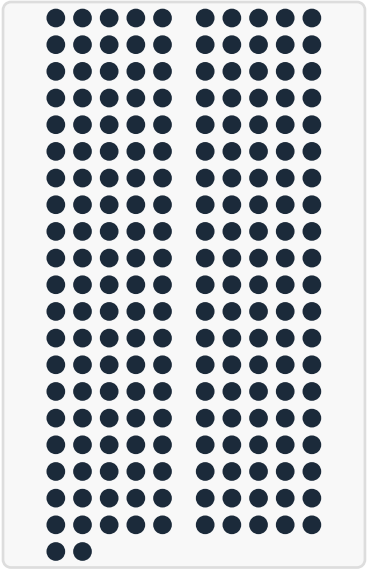

Add 1-200 — No. 2

Name: _____

11 **162 + 149 = ?**

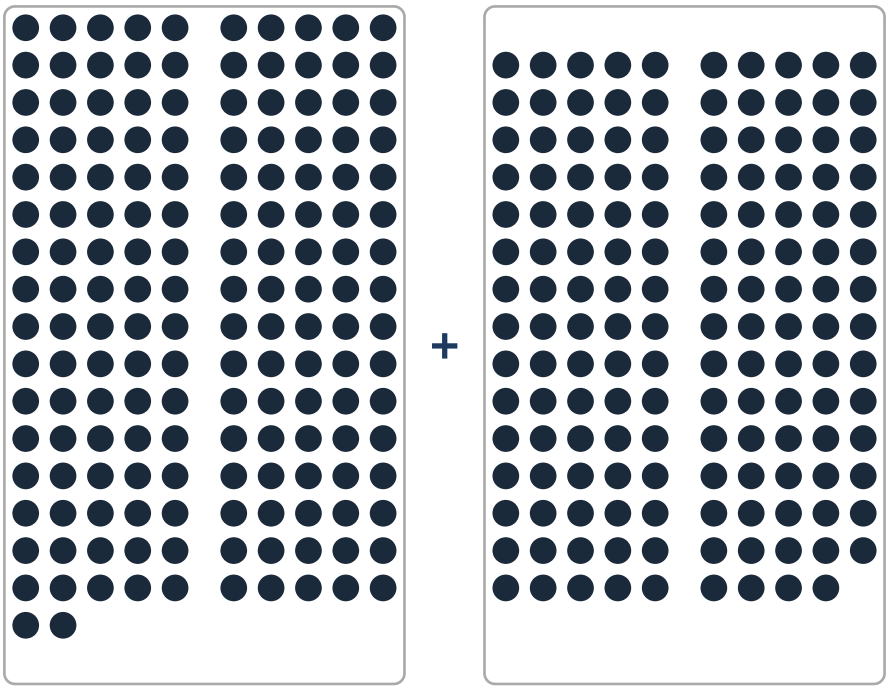

A) 311

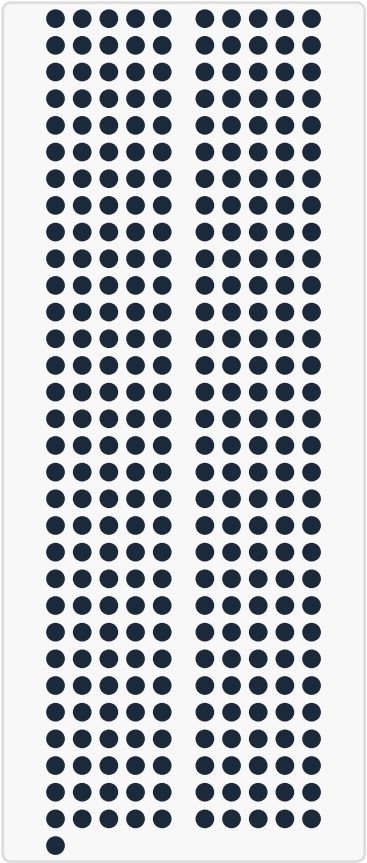

B) 313

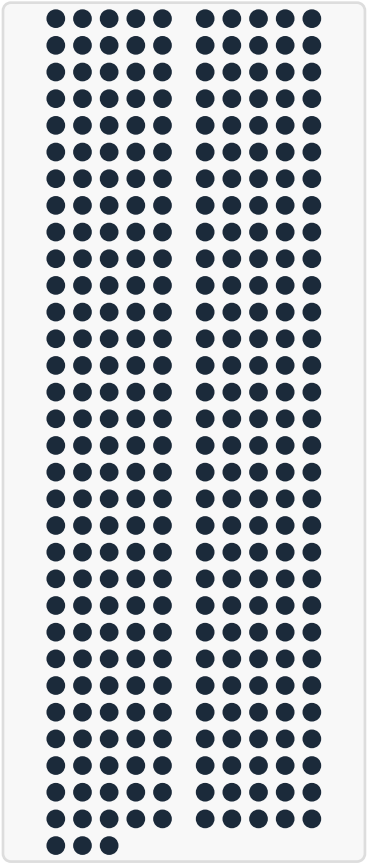

C) 312

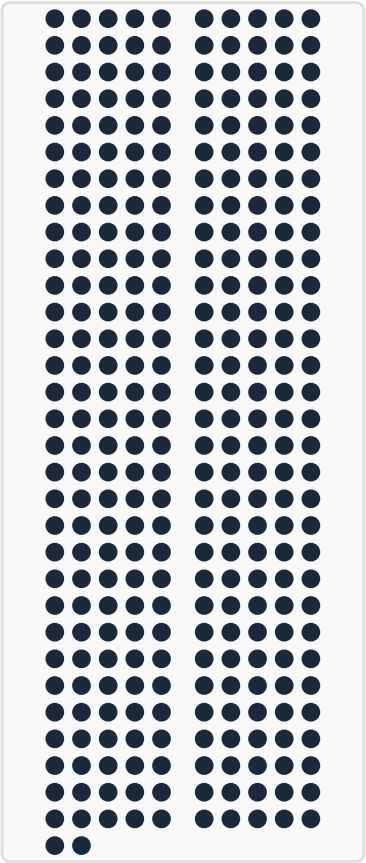

Add 1-200 — No. 2

Name: _____

12 **130 + 167 = ?**

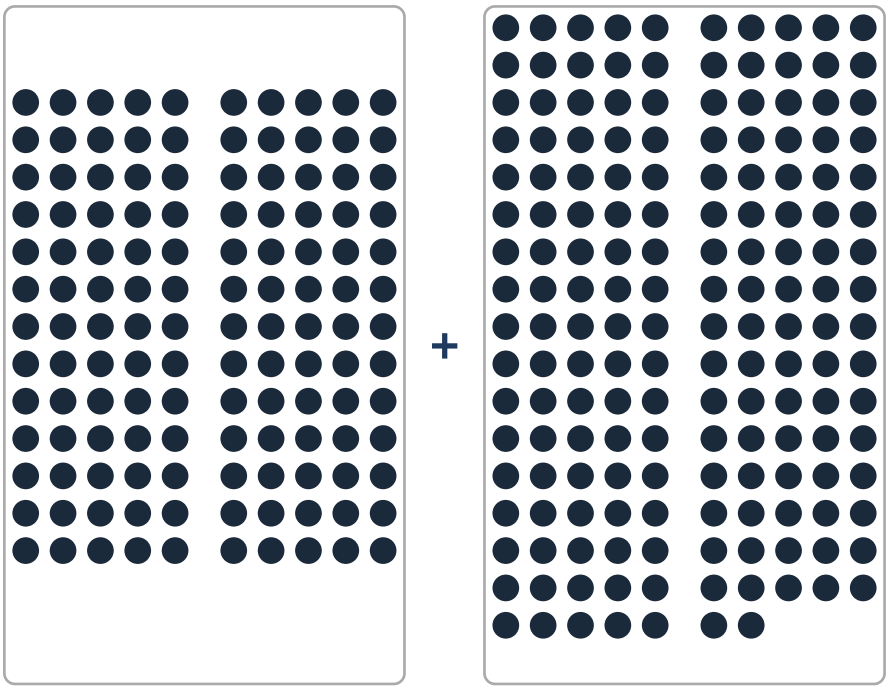

A) 298

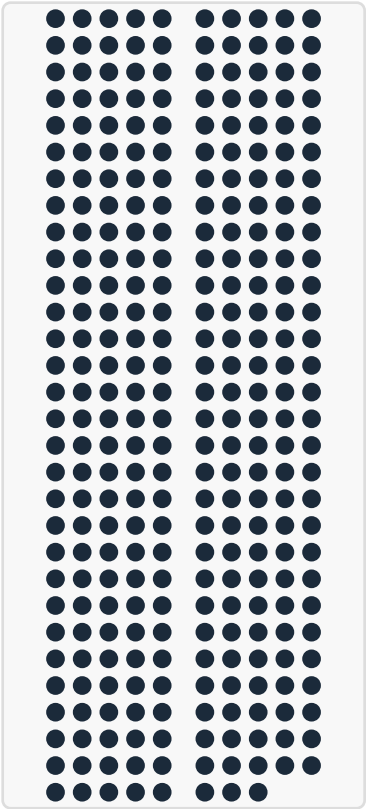

B) 297

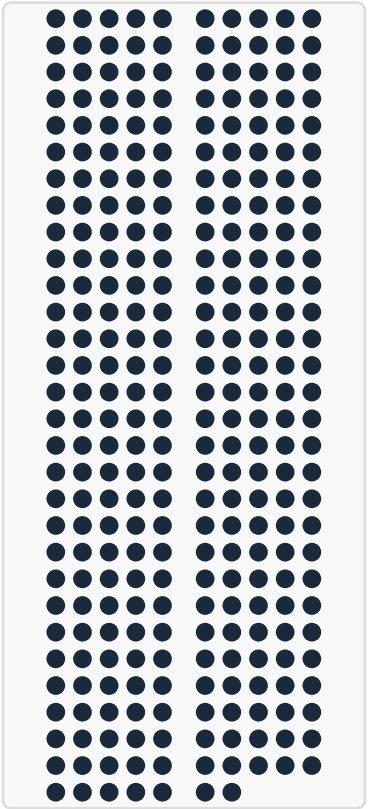

C) 294

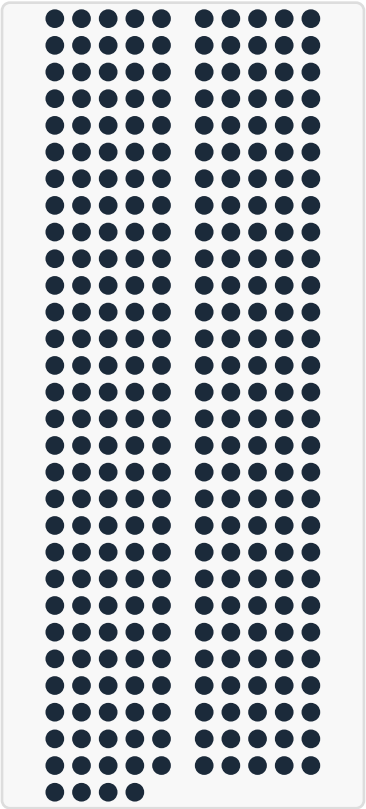

End of Add 1-200 — No. 2

Add 1-200 — No. 2 - Answer Key

1. C) 377	2. B) 278	3. B) 255	4. A) 115
5. A) 75	6. A) 68	7. A) 44	8. A) 191
9. C) 213	10. B) 204	11. A) 311	12. B) 297

Add 1-200

No. 3

12 Questions

Operations: Addition

Range: 1-200

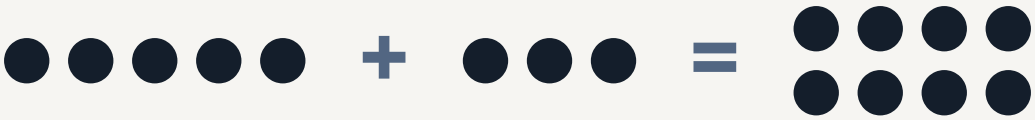

Supporting Differentiated Learning in Numeracy

Structured practice that supports skill development, growth, and confidence.

[1] *Based on research into differentiated instruction and numeracy progression.*

Add 1-200 — No. 3

Name: _____

1 **43 + 162 = ?**

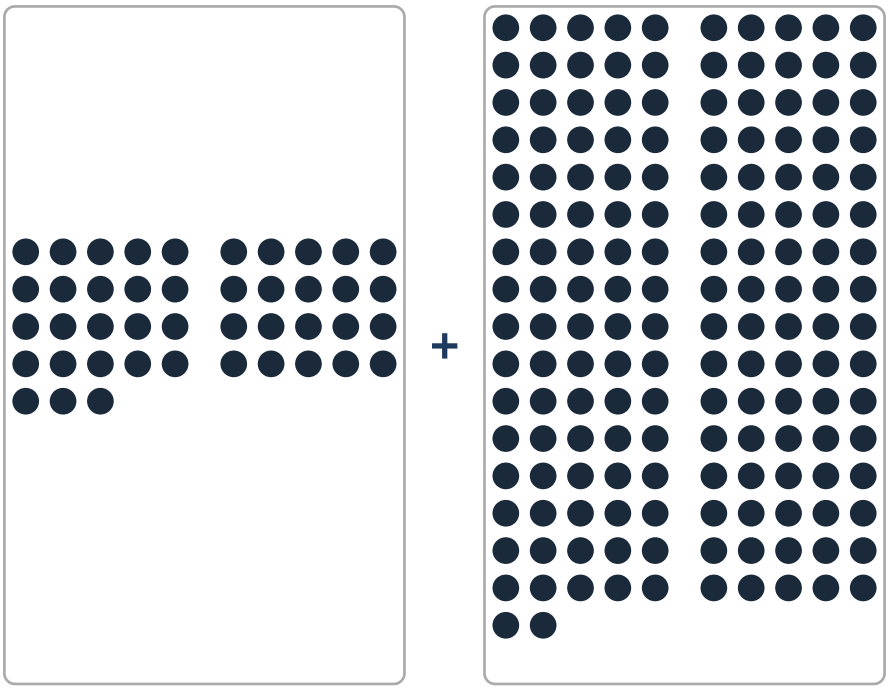

A) 205

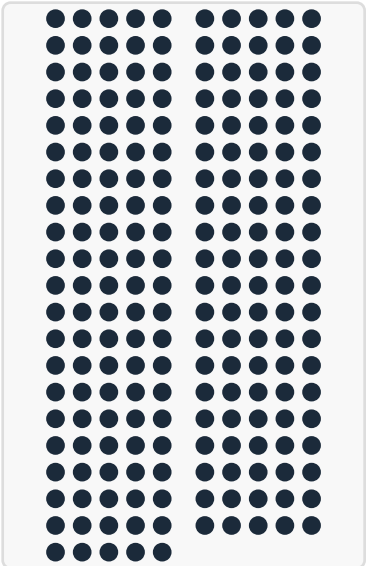

B) 206

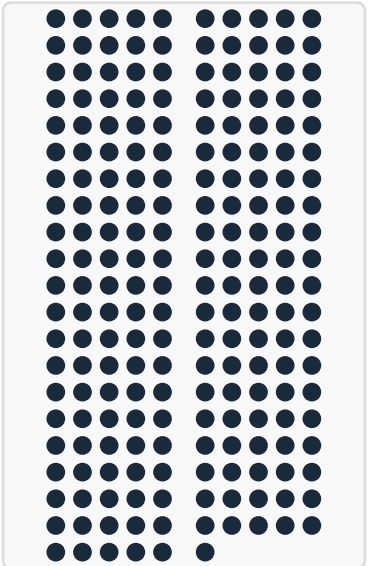

C) 208

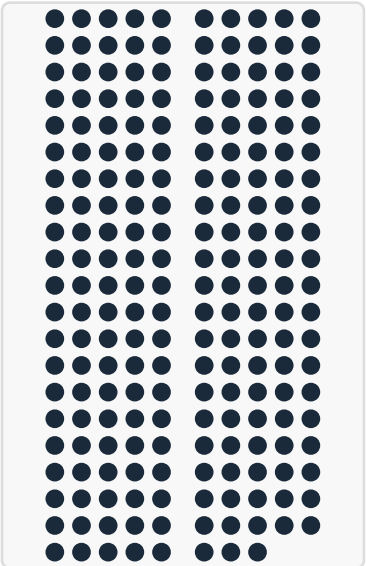

Add 1-200 — No. 3

Name: _____

2 **52 + 49 = ?**

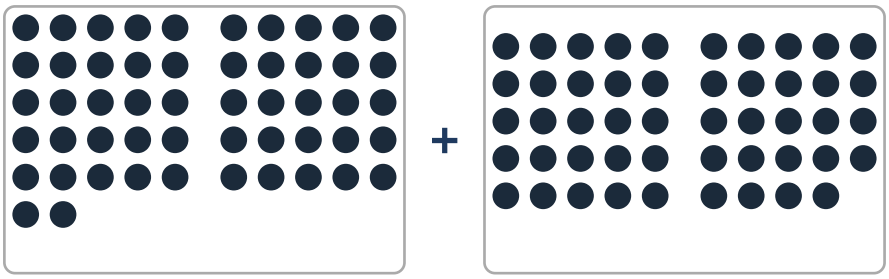

A) 103

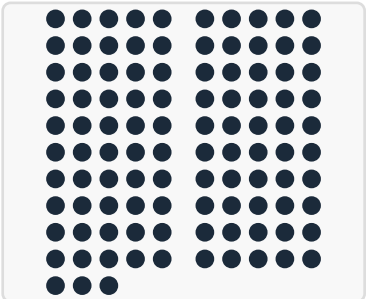

B) 102

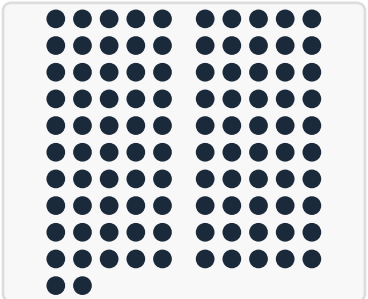

C) 101

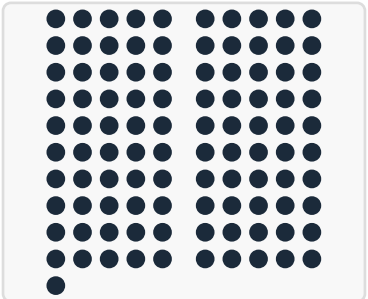

Add 1-200 — No. 3

Name: _____

3 **139 + 103 = ?**

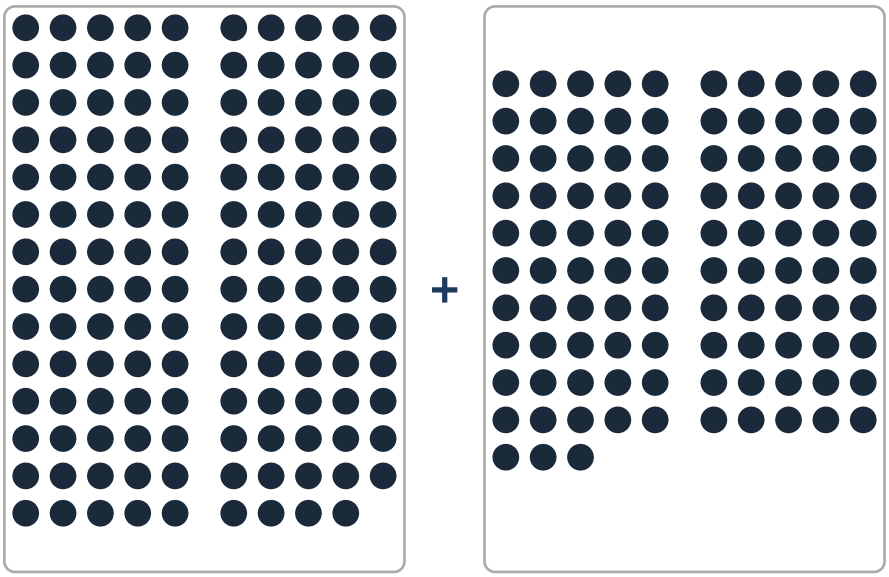

A) 241

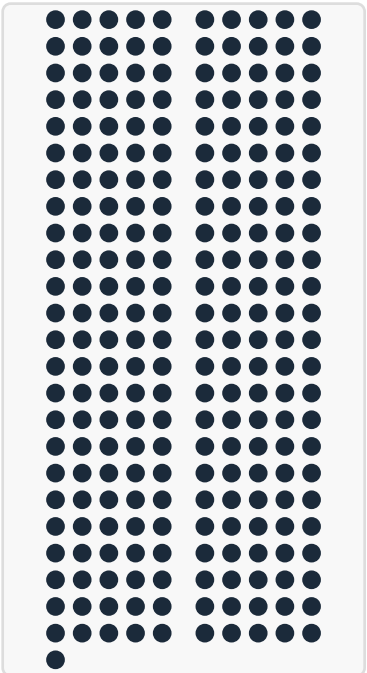

B) 242

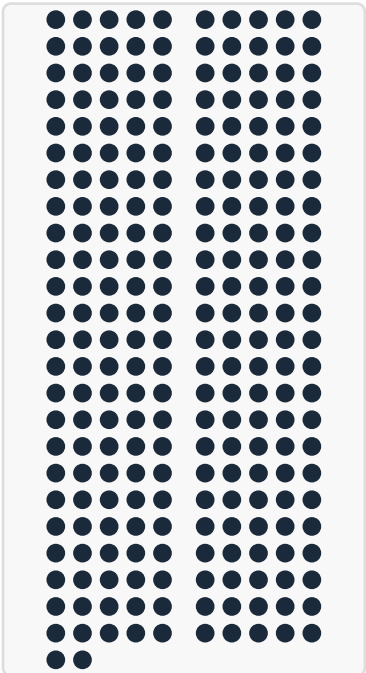

C) 240

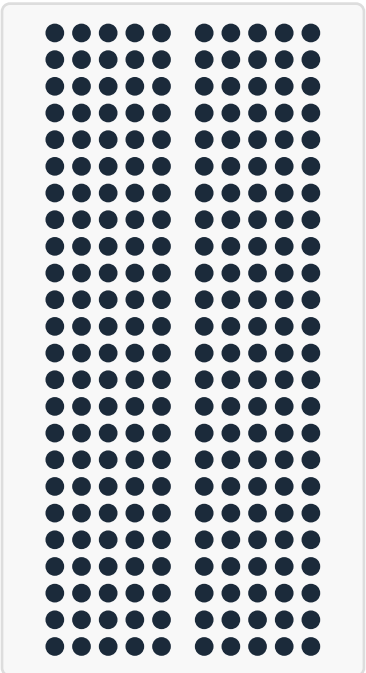

Add 1-200 — No. 3

Name: _____

4 **177 + 185 = ?**

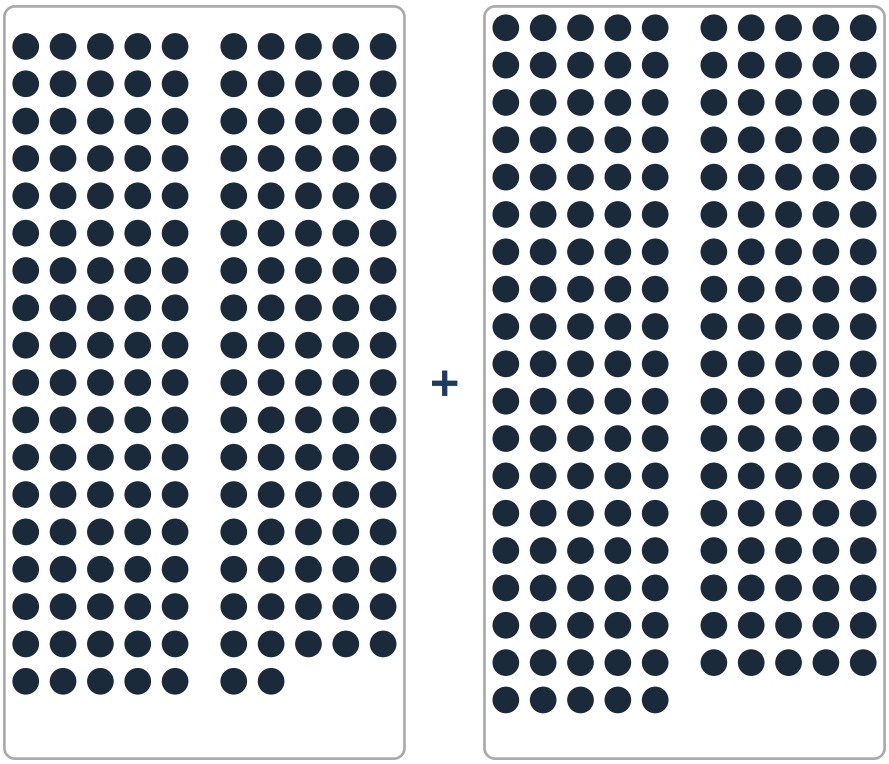

A) 362

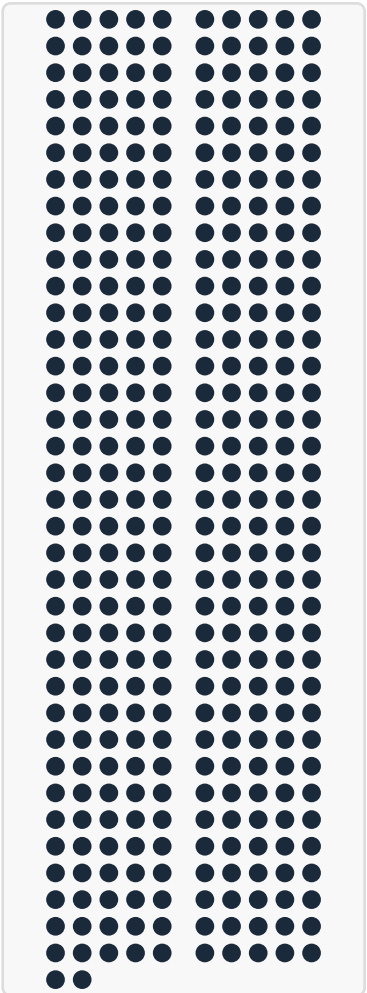

B) 365

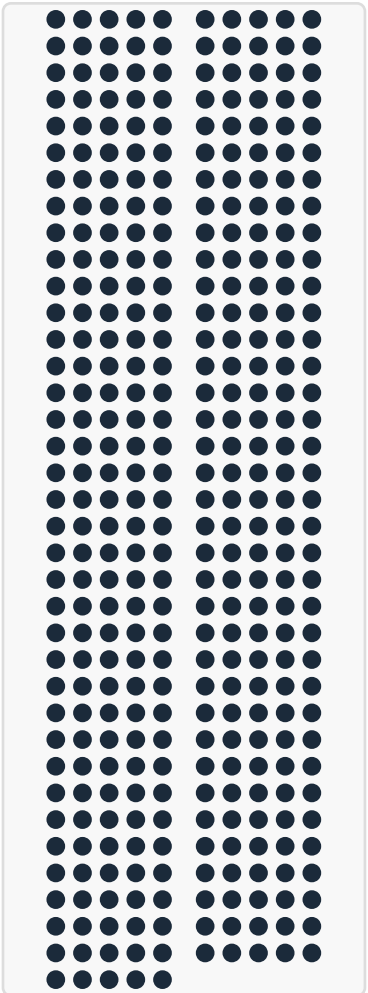

C) 361

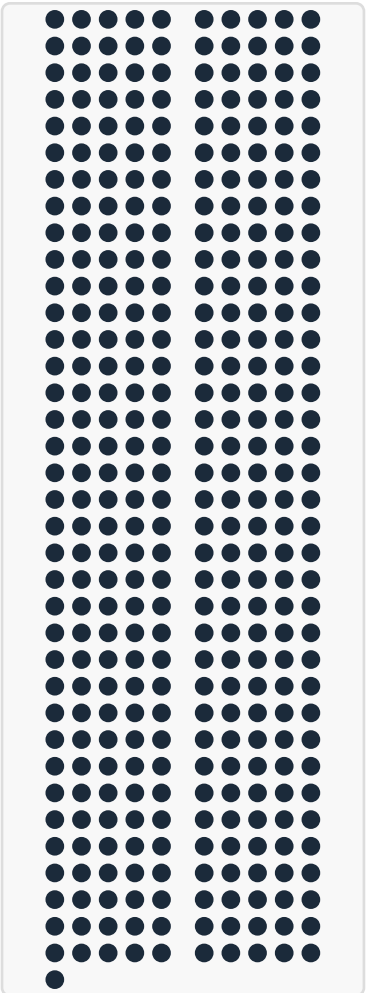

Add 1-200 — No. 3

Name: _____

5 **180 + 114 = ?**

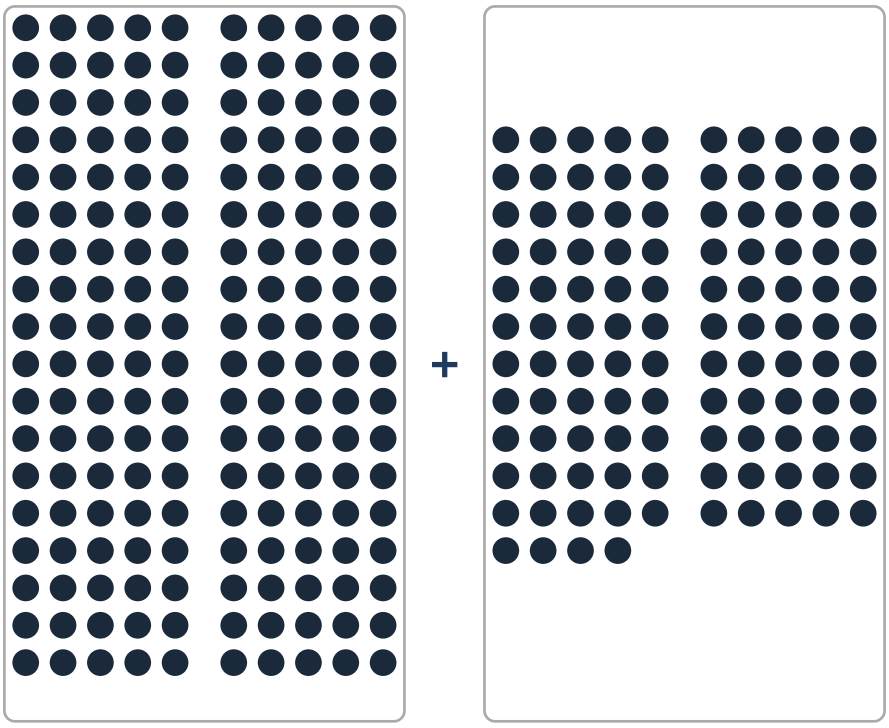

A) 295

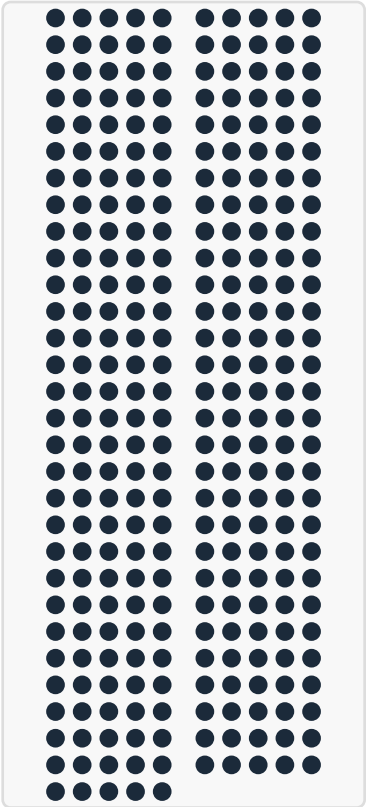

B) 291

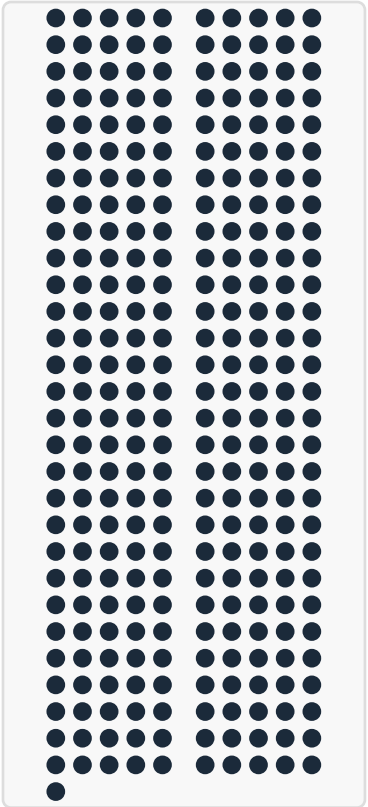

C) 294

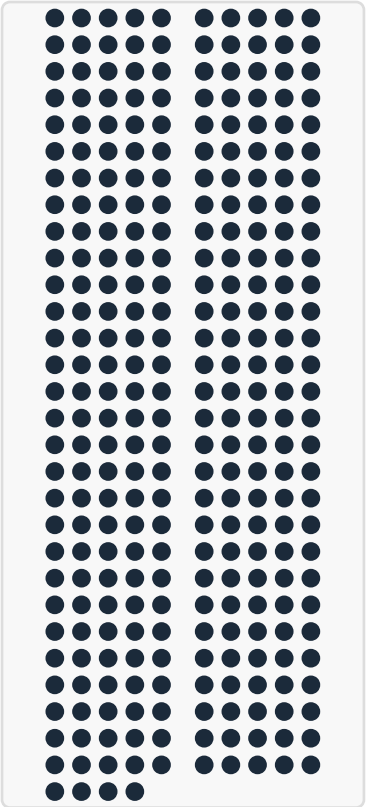

Add 1-200 — No. 3

Name: _____

6 **163 + 30 = ?**

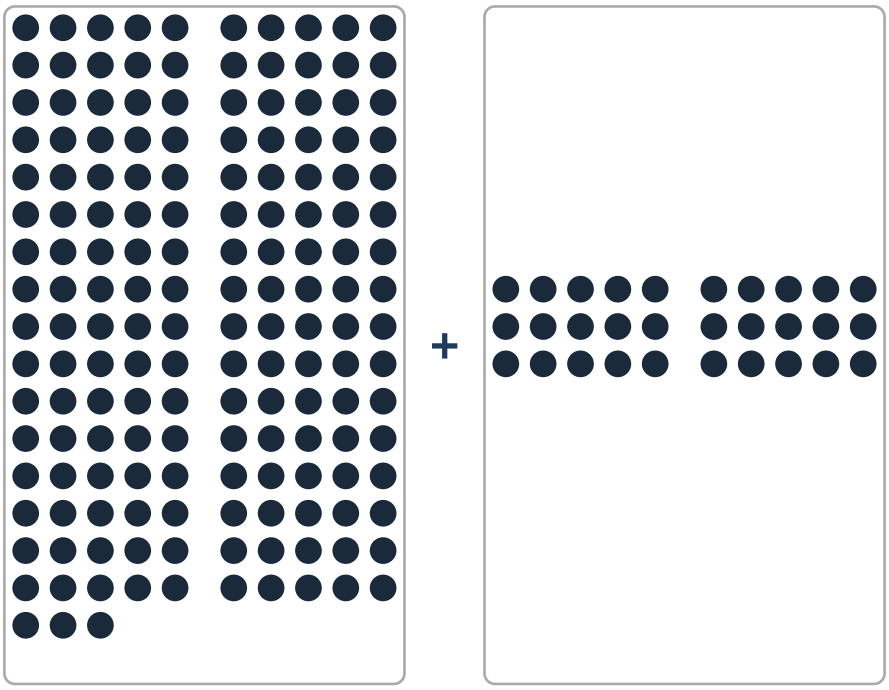

A) 196

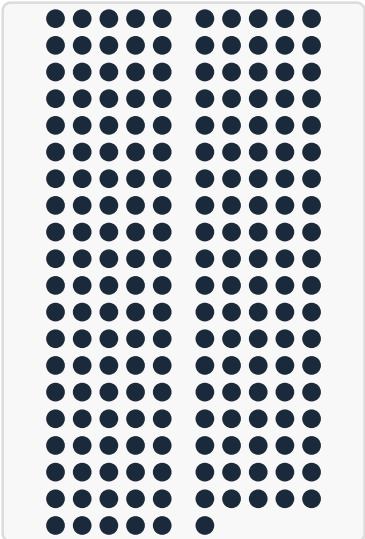

B) 192

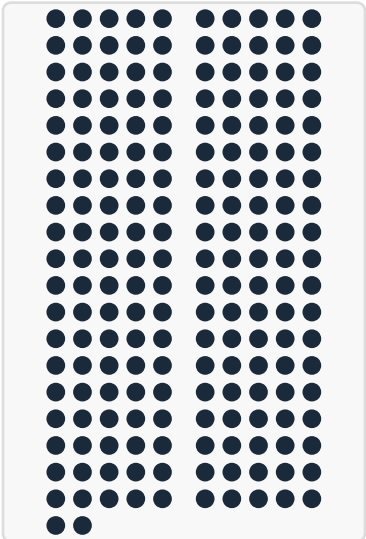

C) 193

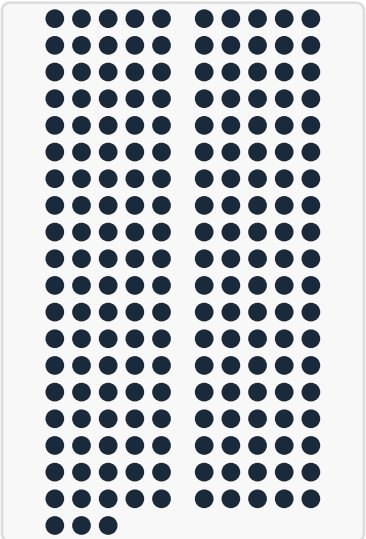

Add 1-200 — No. 3

Name: _____

7 **108 + 109 = ?**

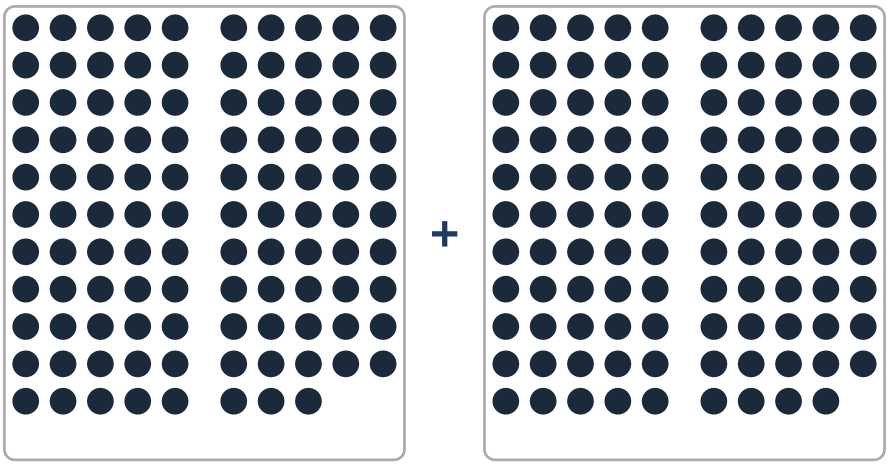

A) 218

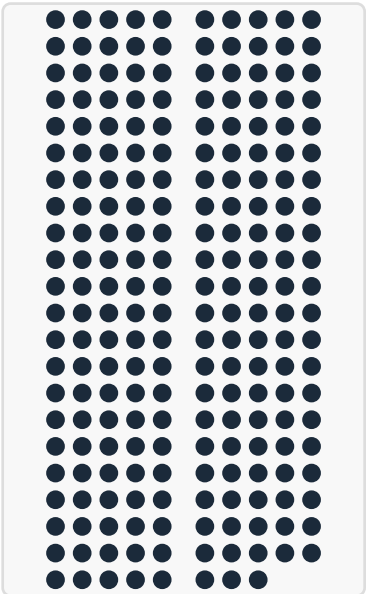

B) 220

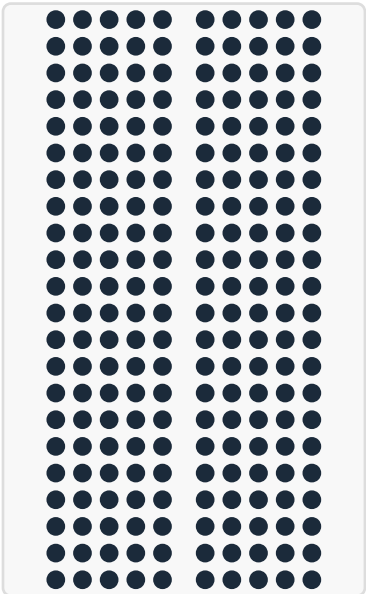

C) 217

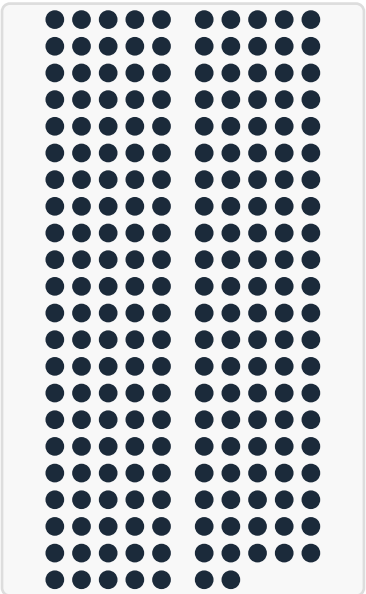

Add 1-200 — No. 3

Name: _____

8 **58 + 194 = ?**

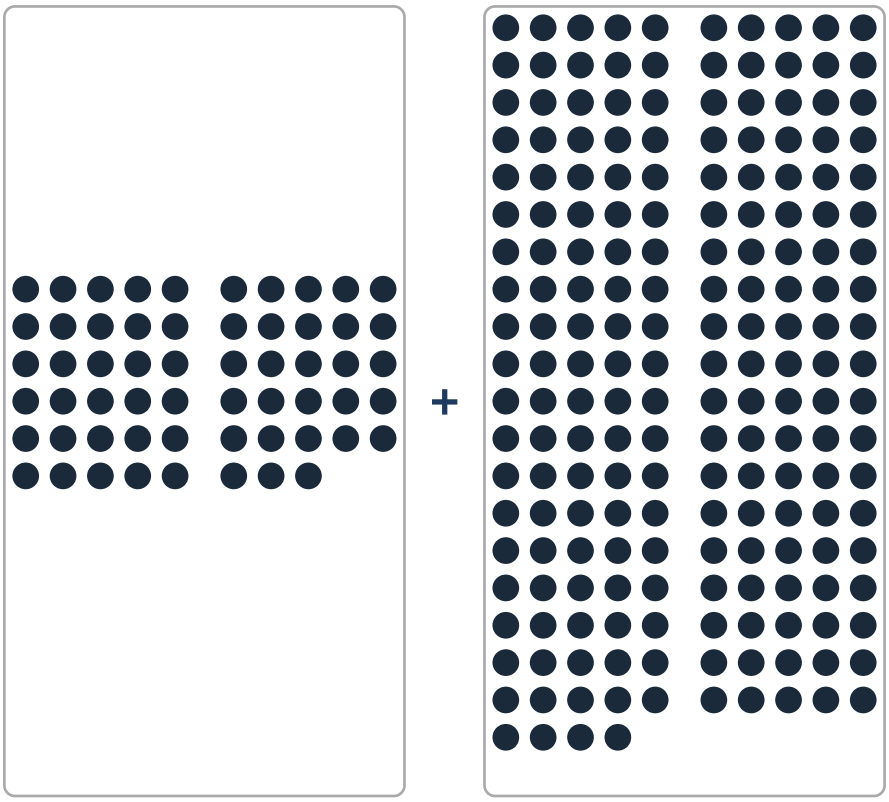

A) 252

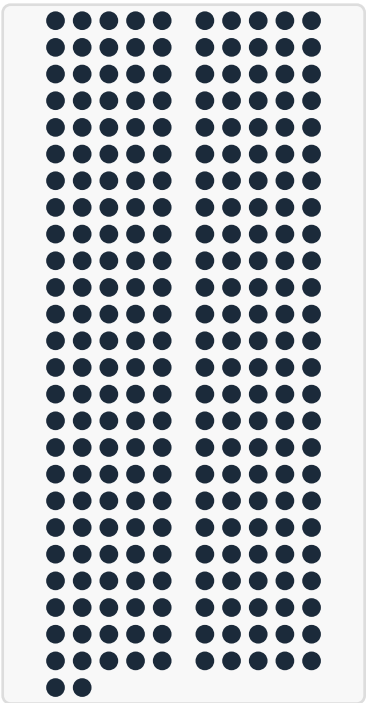

B) 255

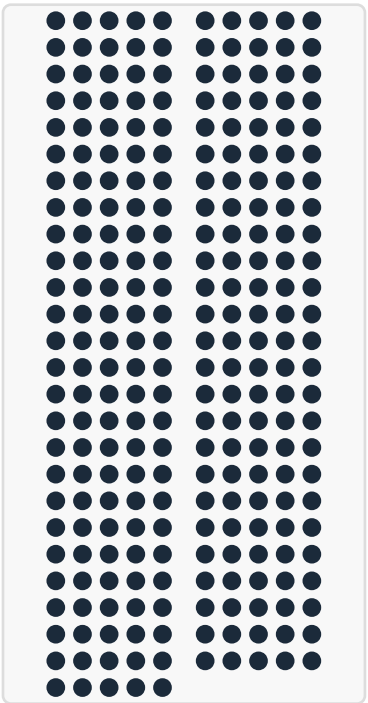

C) 254

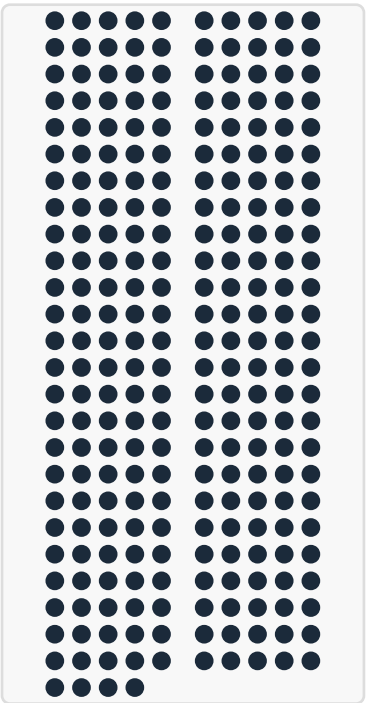

Add 1-200 — No. 3

Name: _____

9 **19 + 181 = ?**

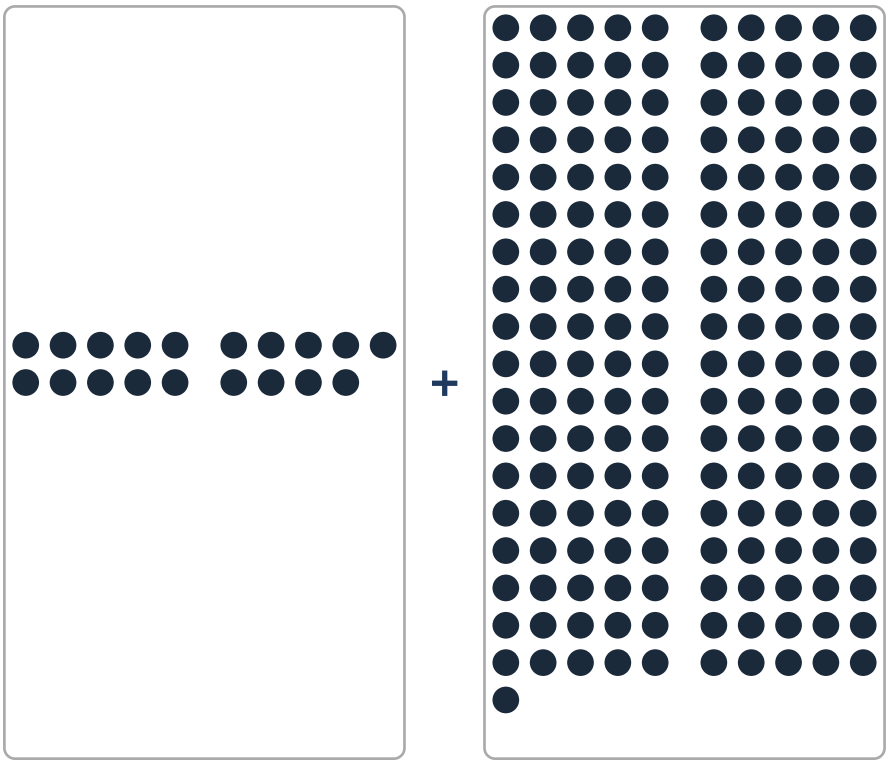

A) 198

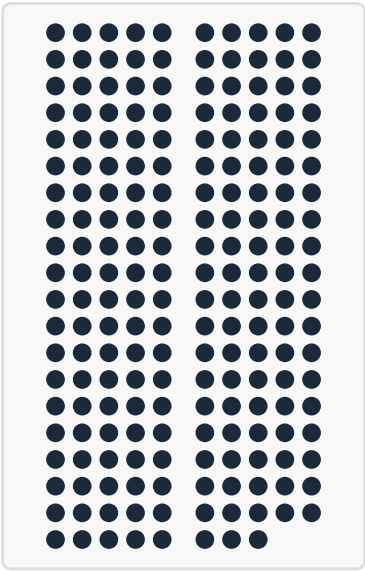

B) 200

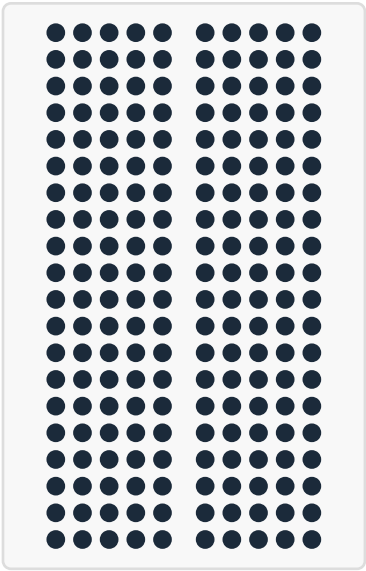

C) 203

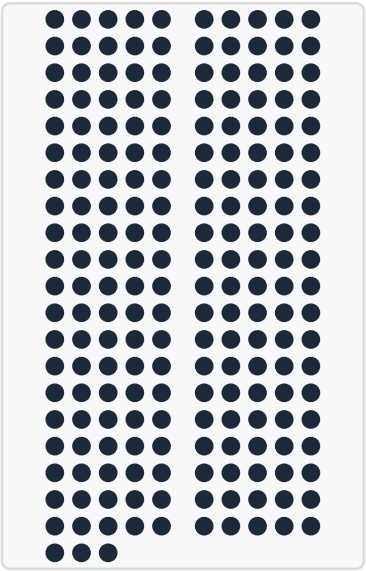

Add 1-200 — No. 3

Name: _____

10 **59 + 35 = ?**

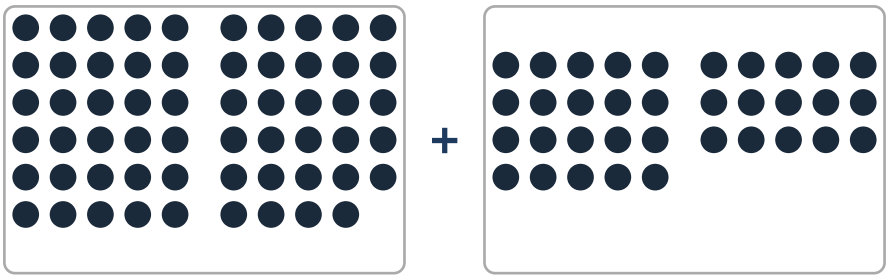

A) 93

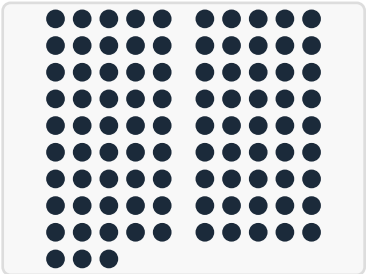

B) 96

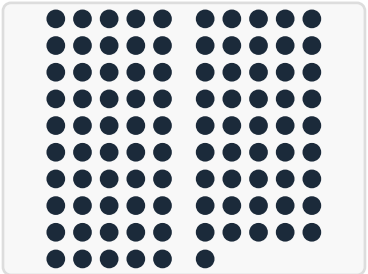

C) 94

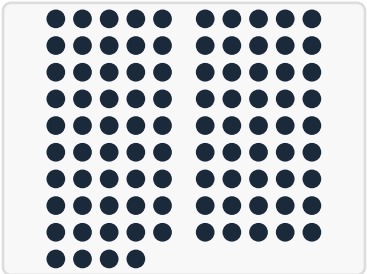

Add 1-200 — No. 3

Name: _____

11 **163 + 155 = ?**

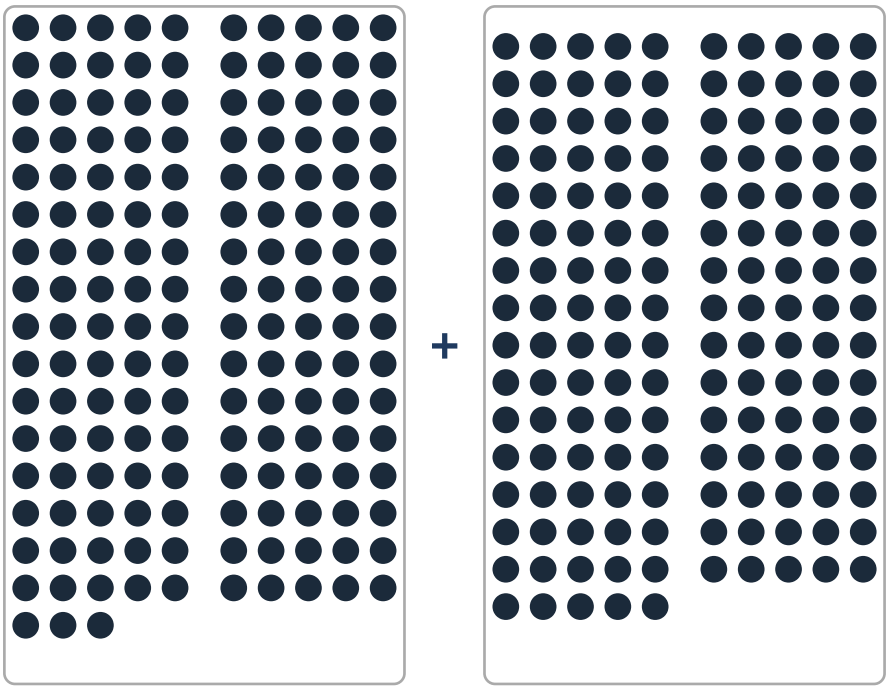

A) 318

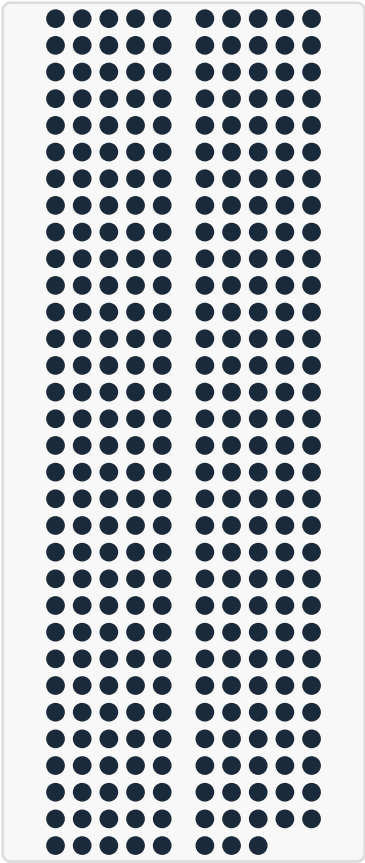

B) 319

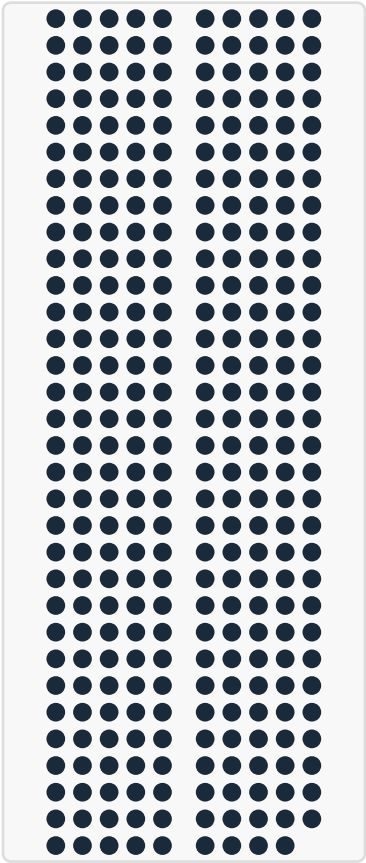

C) 320

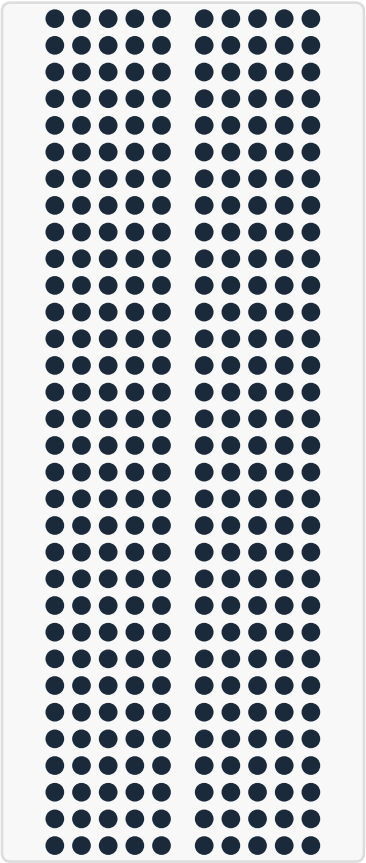

Add 1-200 — No. 3

Name: _____

12 **41 + 116 = ?**

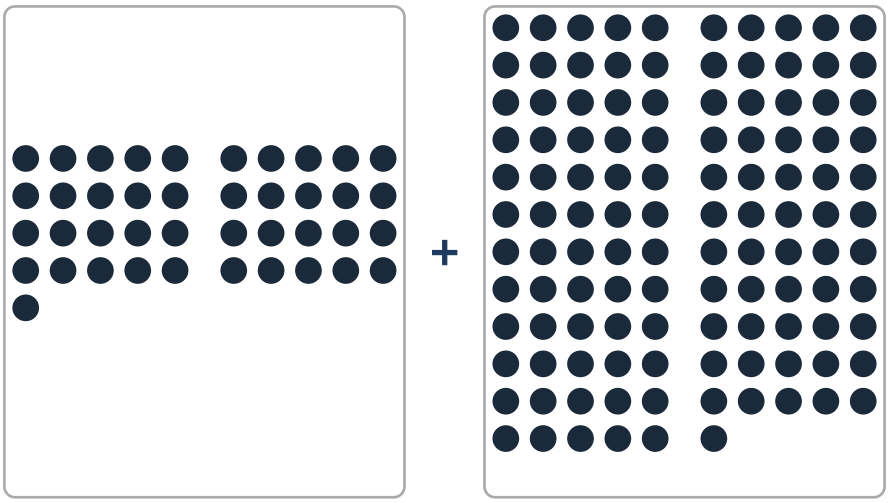

A) 157

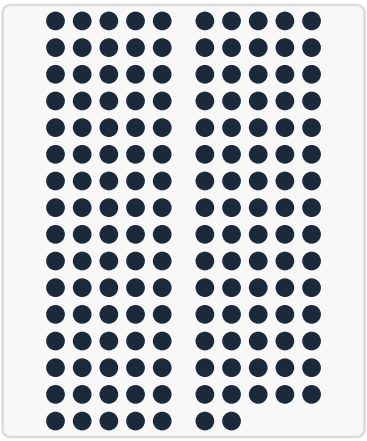

B) 159

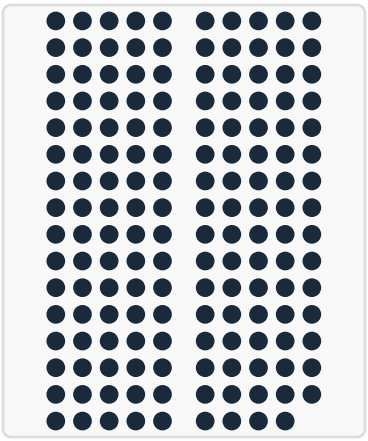

C) 158

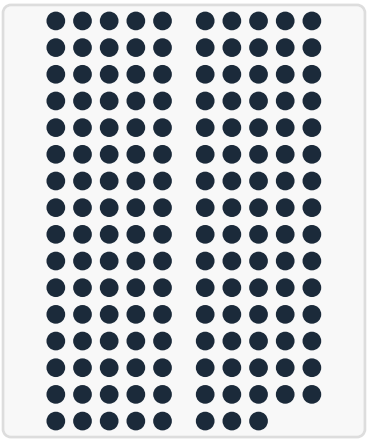

End of Add 1-200 — No. 3

Add 1-200 — No. 3 - Answer Key

1. A) 205	2. C) 101	3. B) 242	4. A) 362
5. C) 294	6. C) 193	7. C) 217	8. A) 252
9. B) 200	10. C) 94	11. A) 318	12. A) 157

Add 1-200

No. 4

12 Questions

Operations: Addition

Range: 1-200

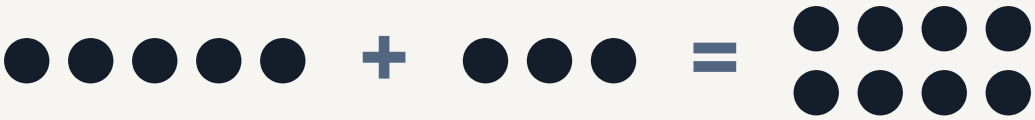

Supporting Differentiated Learning in Numeracy

Structured practice that supports skill development, growth, and confidence.

[1] *Based on research into differentiated instruction and numeracy progression.*

Add 1-200 — No. 4

Name: _____

1 **80 + 137 = ?**

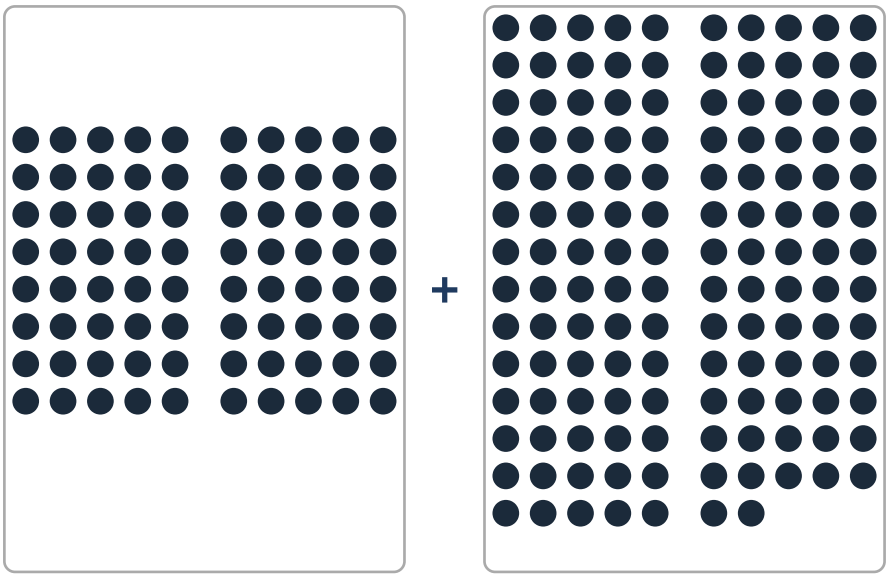

A) 217

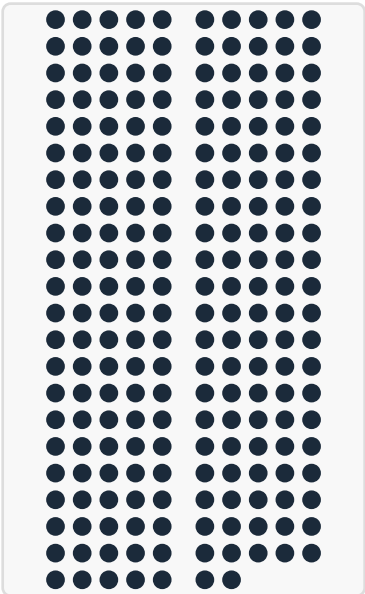

B) 219

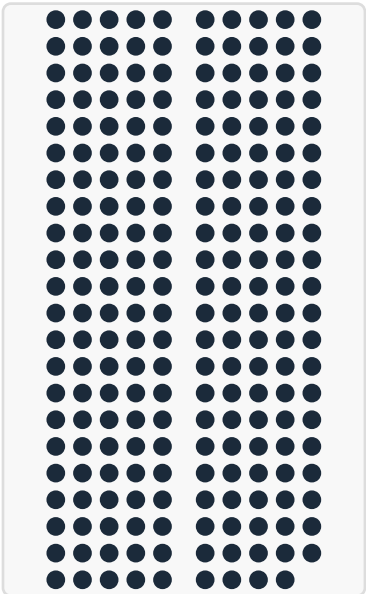

C) 216

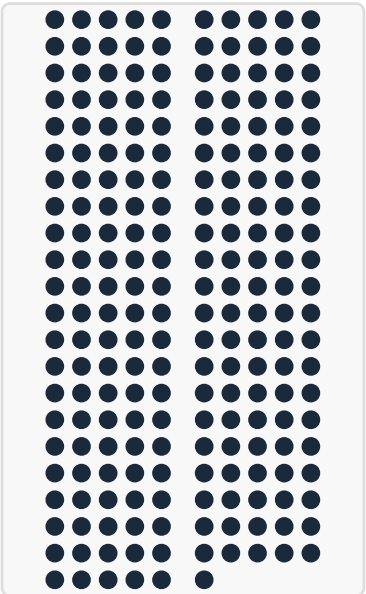

Add 1-200 — No. 4

Name: _____

2 **118 + 99 = ?**

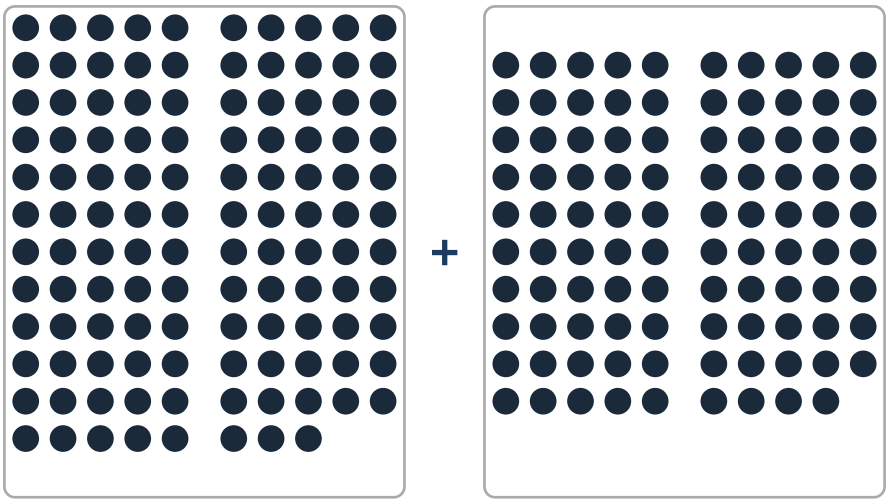

A) 219

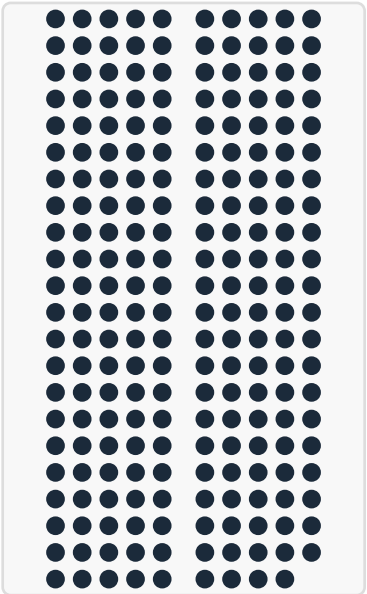

B) 217

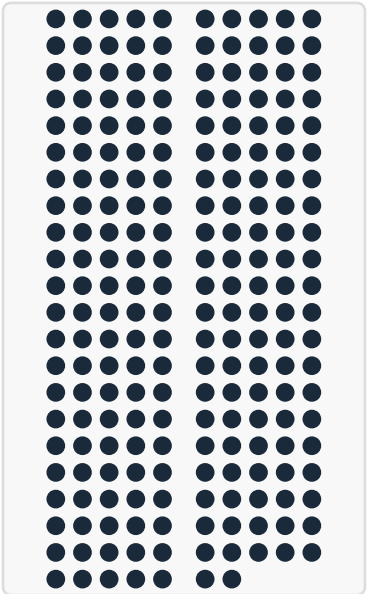

C) 218

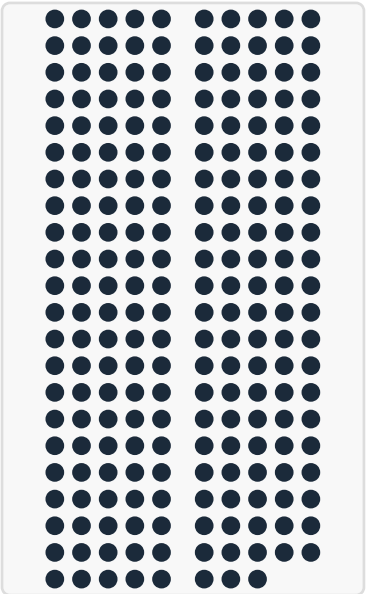

Add 1-200 — No. 4

Name: _____

3 **166 + 199 = ?**

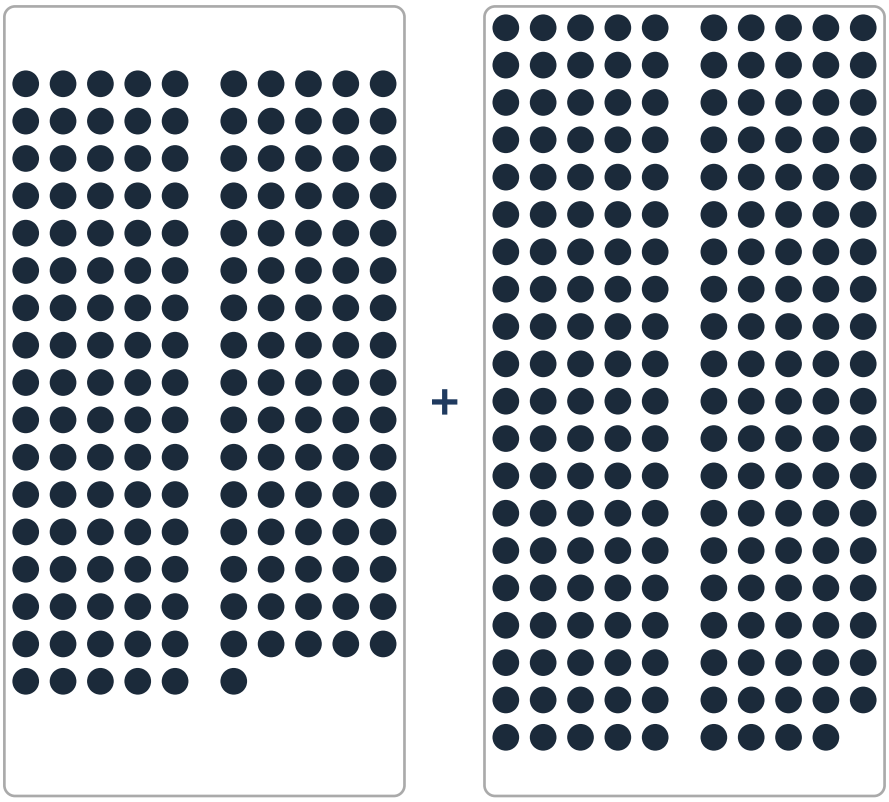

A) 367

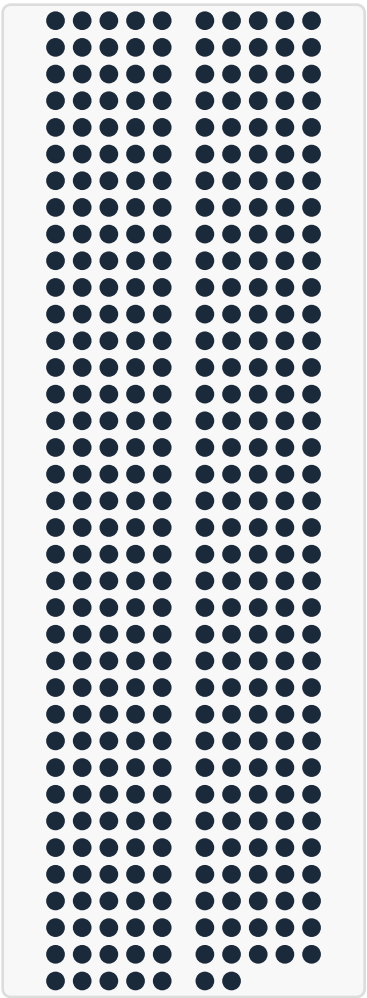

B) 366

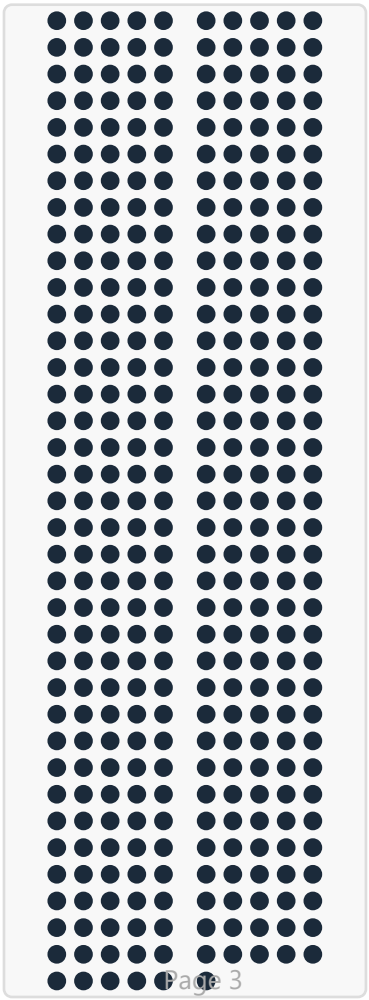

C) 365

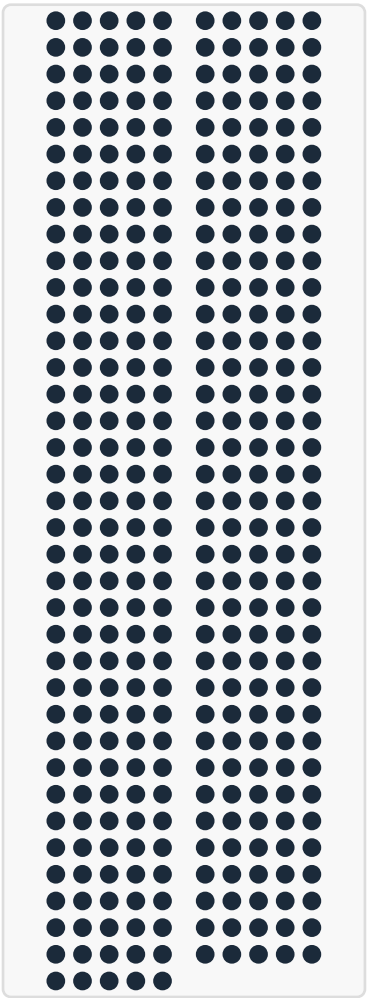

Add 1-200 — No. 4

Name: _____

4 **138 + 124 = ?**

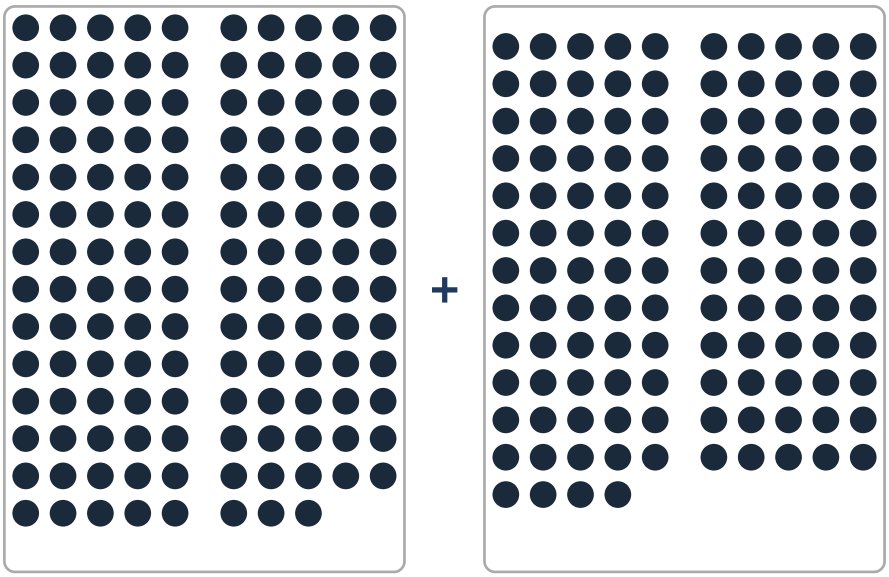

A) 262

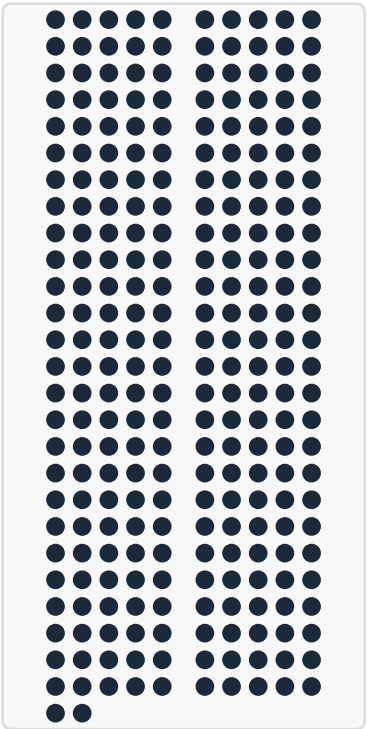

B) 264

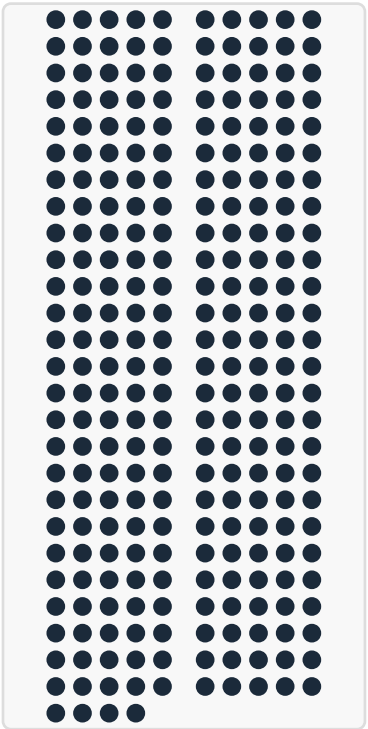

C) 265

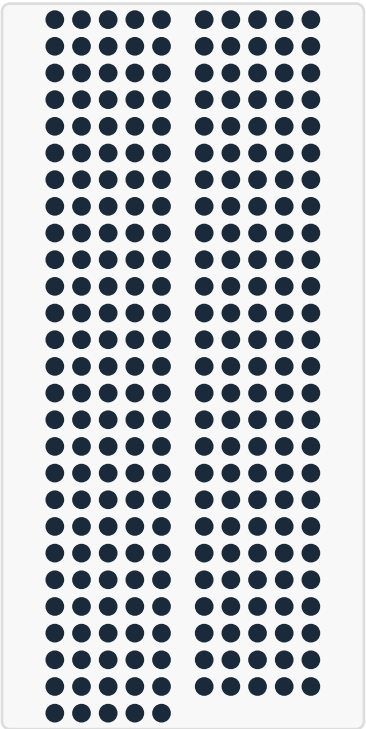

Add 1-200 — No. 4

Name: _____

5 **135 + 190 = ?**

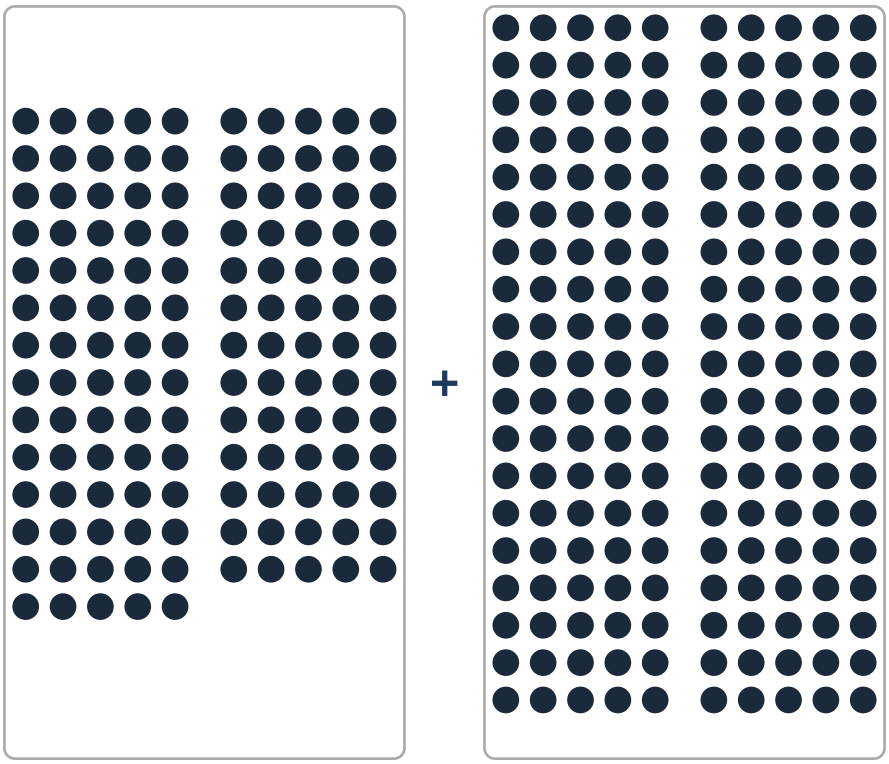

A) 325

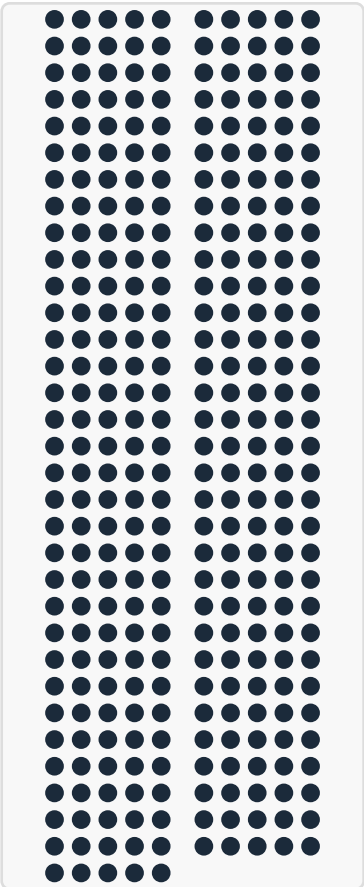

B) 324

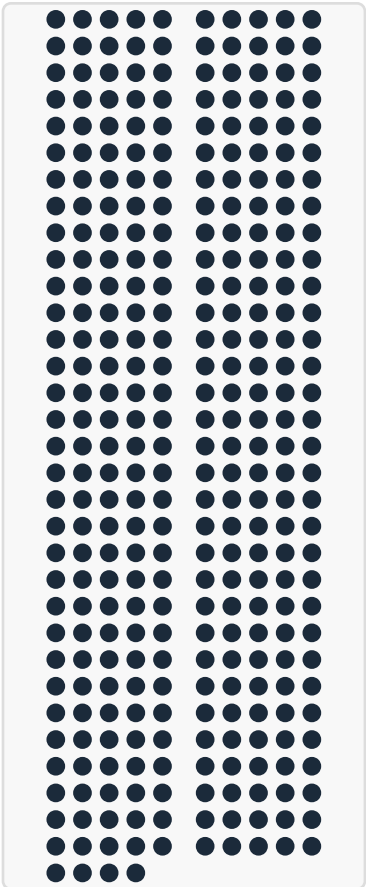

C) 322

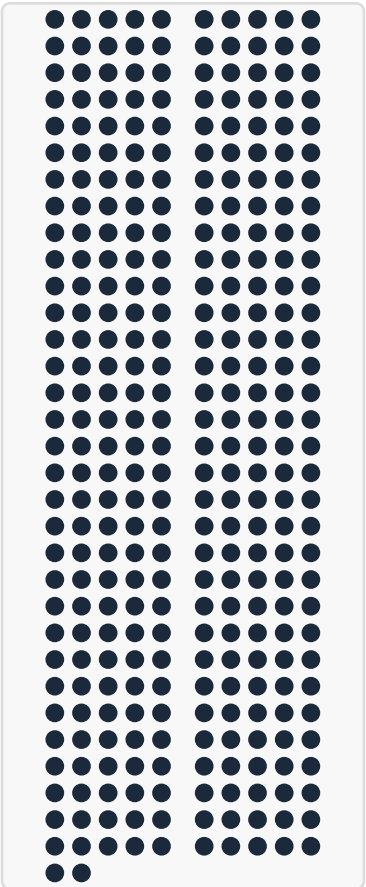

Add 1-200 — No. 4

Name: _____

6 **61 + 103 = ?**

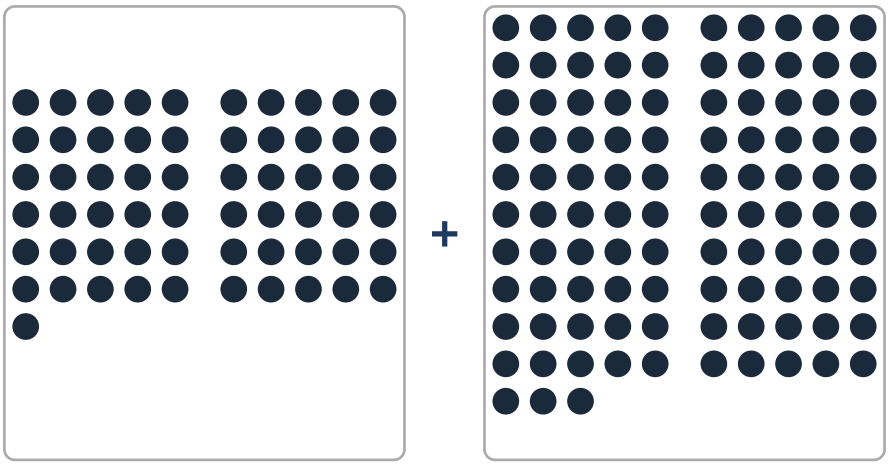

A) 161

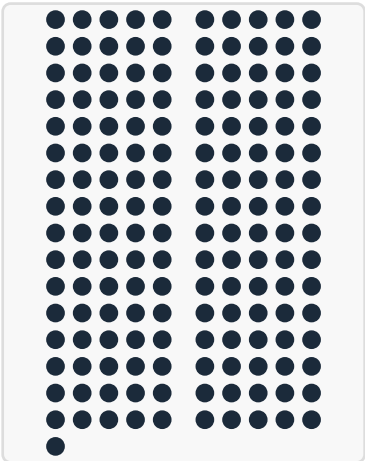

B) 162

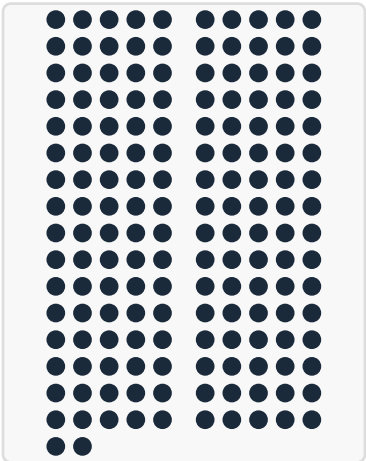

C) 164

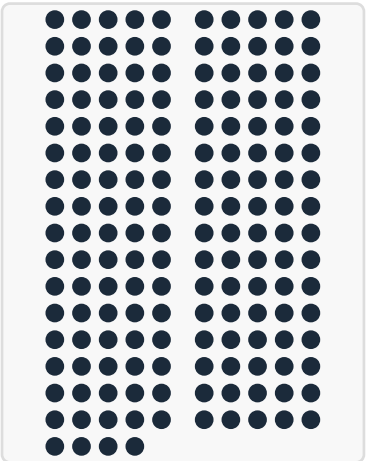

Add 1-200 — No. 4

Name: _____

7 **48 + 185 = ?**

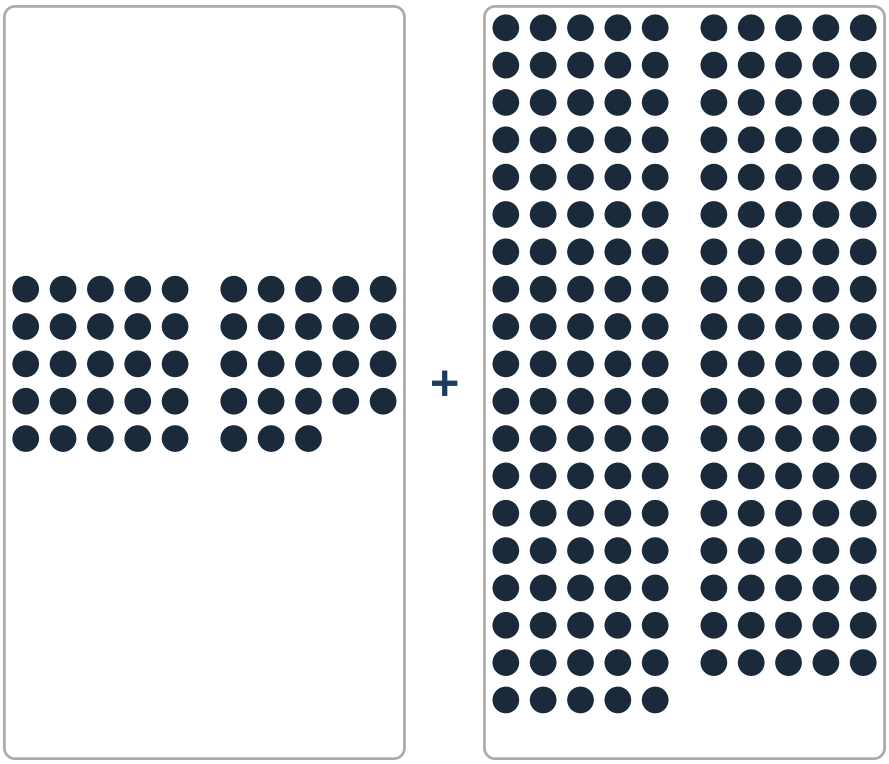

A) 230

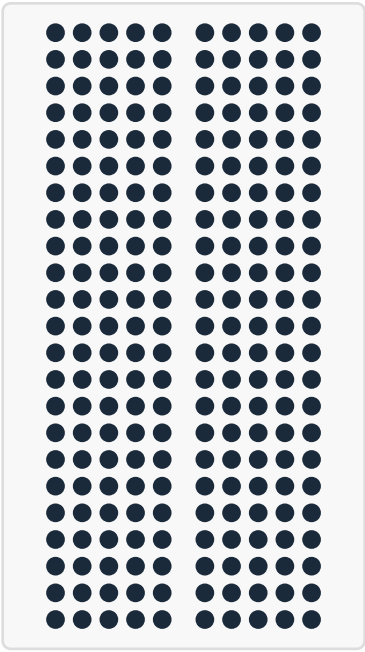

B) 236

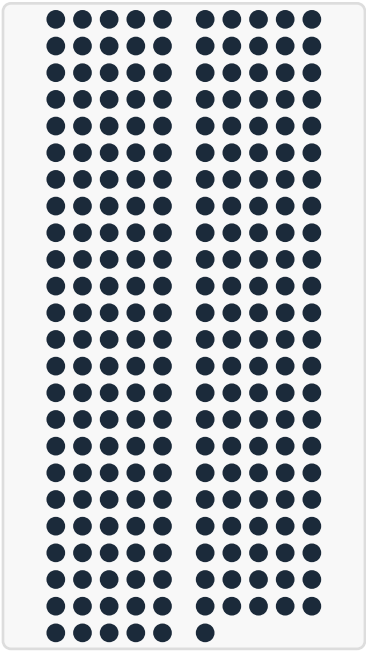

C) 233

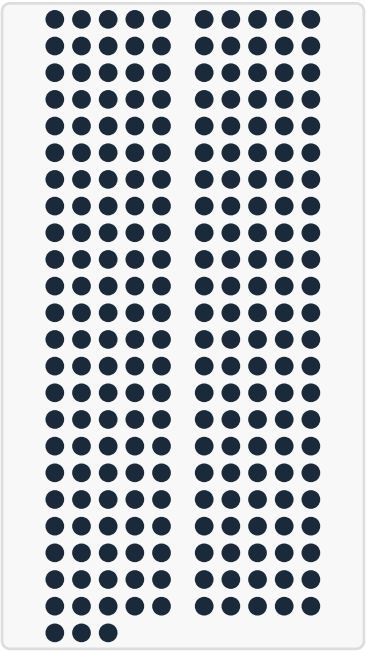

Add 1-200 — No. 4

Name: _____

8 **161 + 184 = ?**

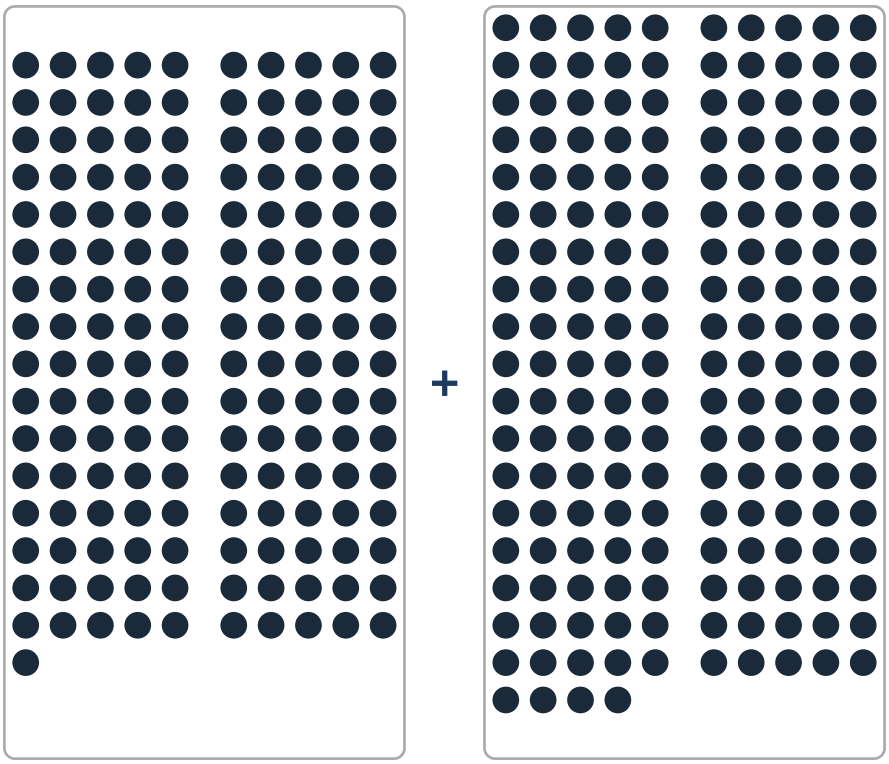

A) 345

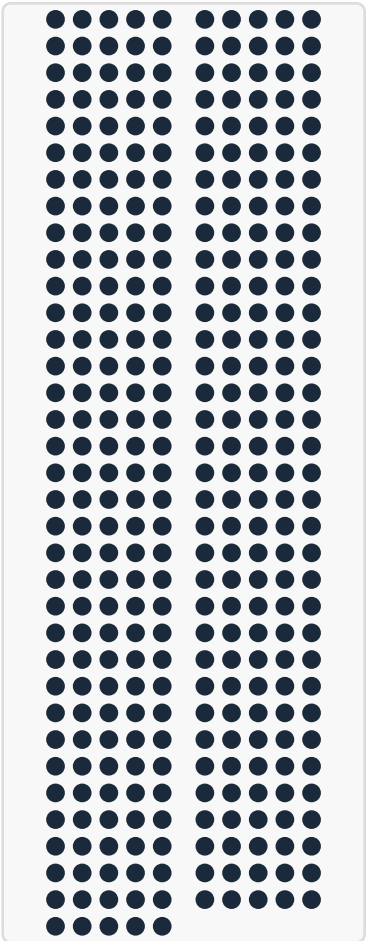

B) 344

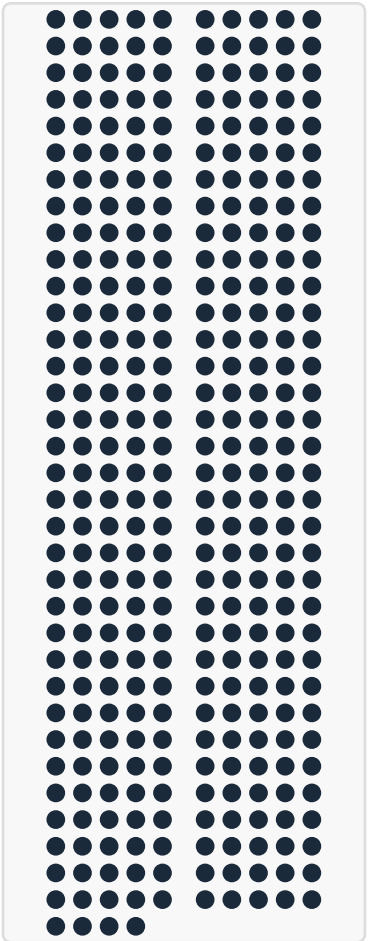

C) 347

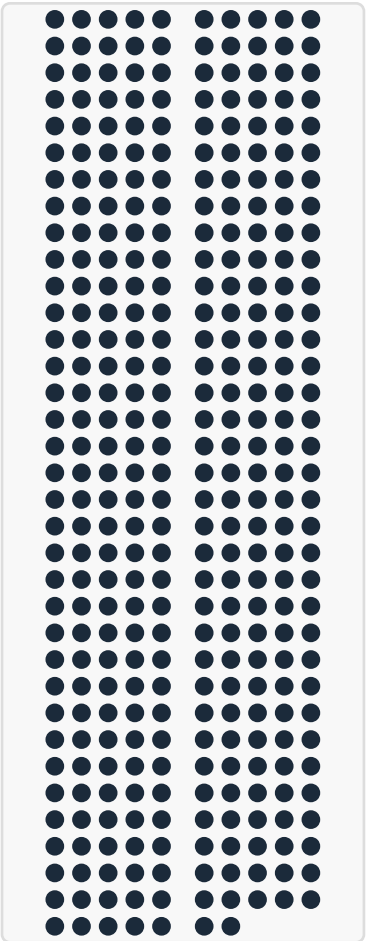

Add 1-200 — No. 4

Name: _____

9 **169 + 49 = ?**

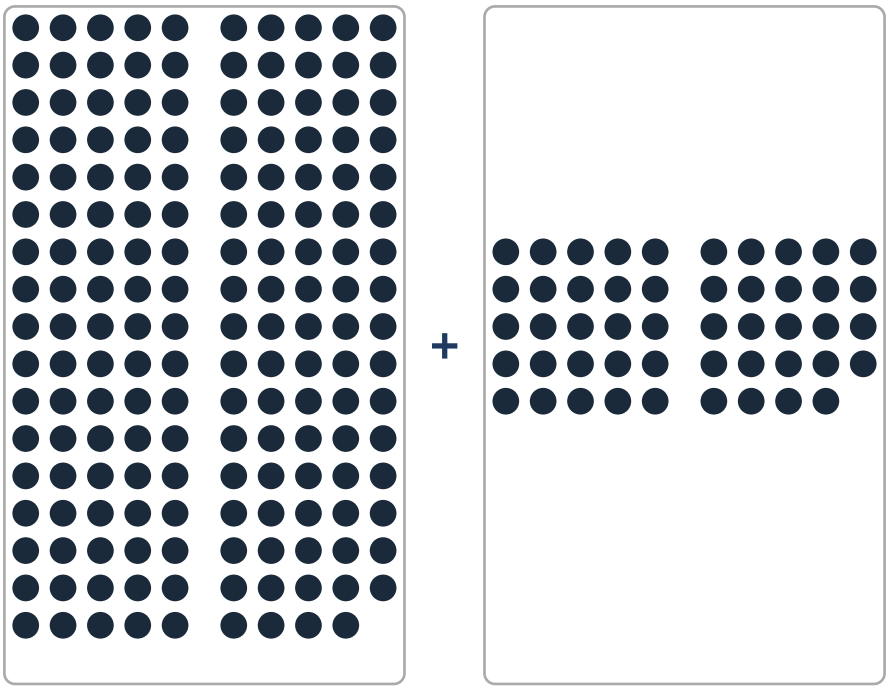

A) 218

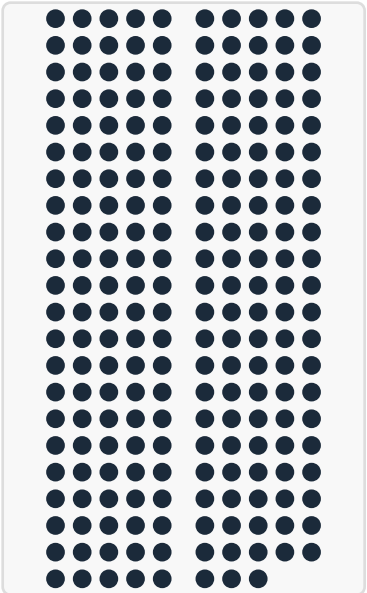

B) 216

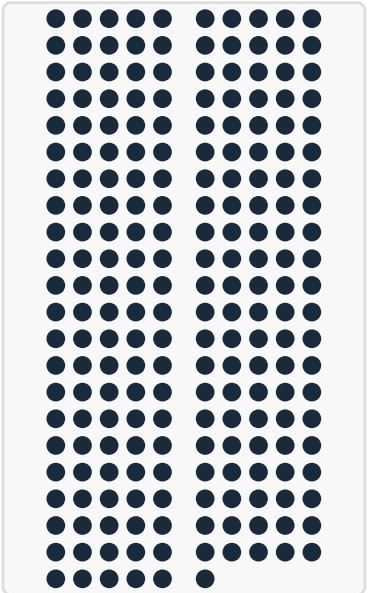

C) 215

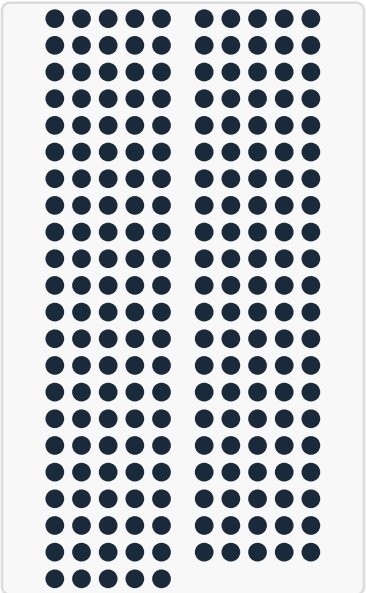

Add 1-200 — No. 4

Name: _____

10 **116 + 185 = ?**

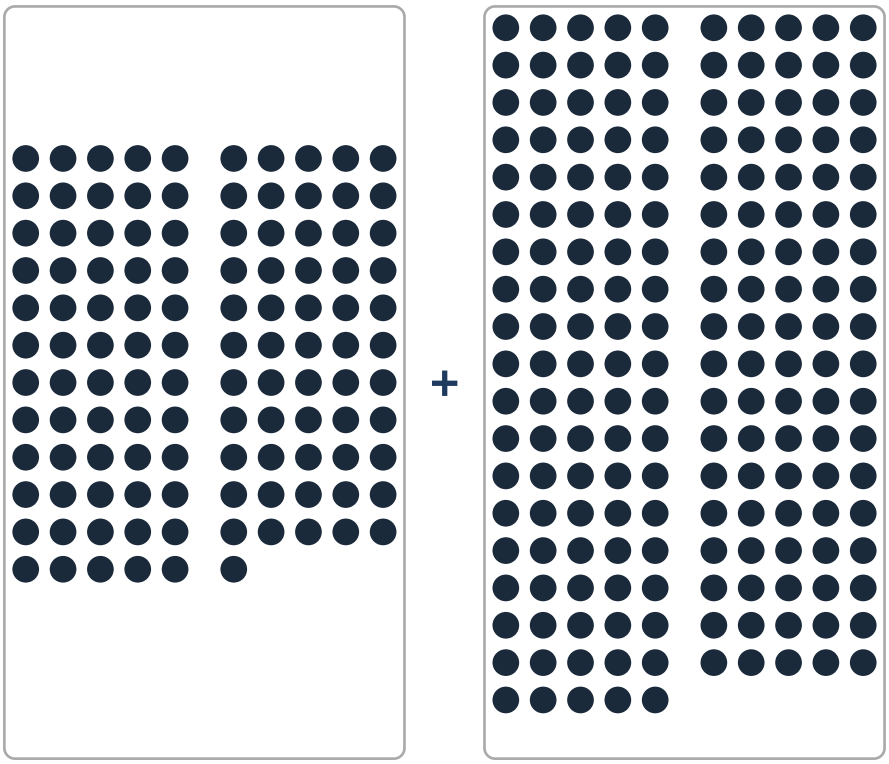

A) 302

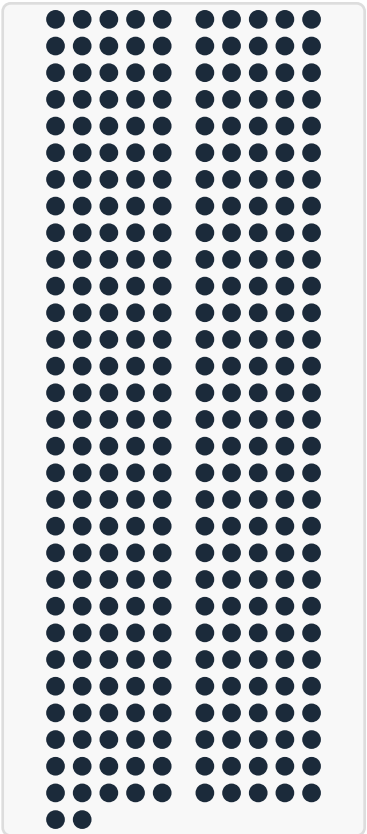

B) 301

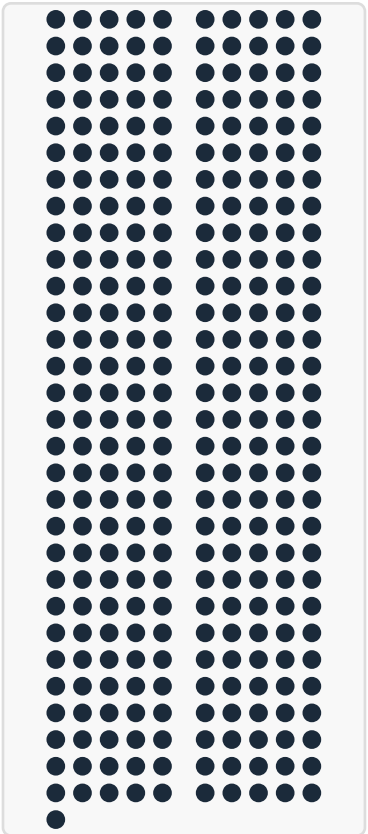

C) 298

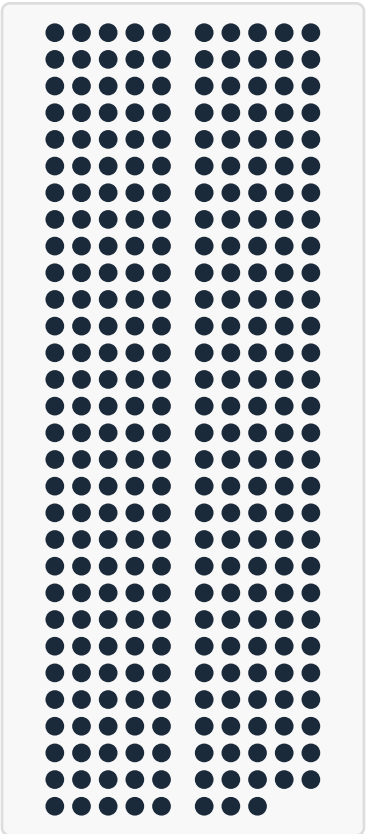

Add 1-200 — No. 4

Name: _____

11 **45 + 153 = ?**

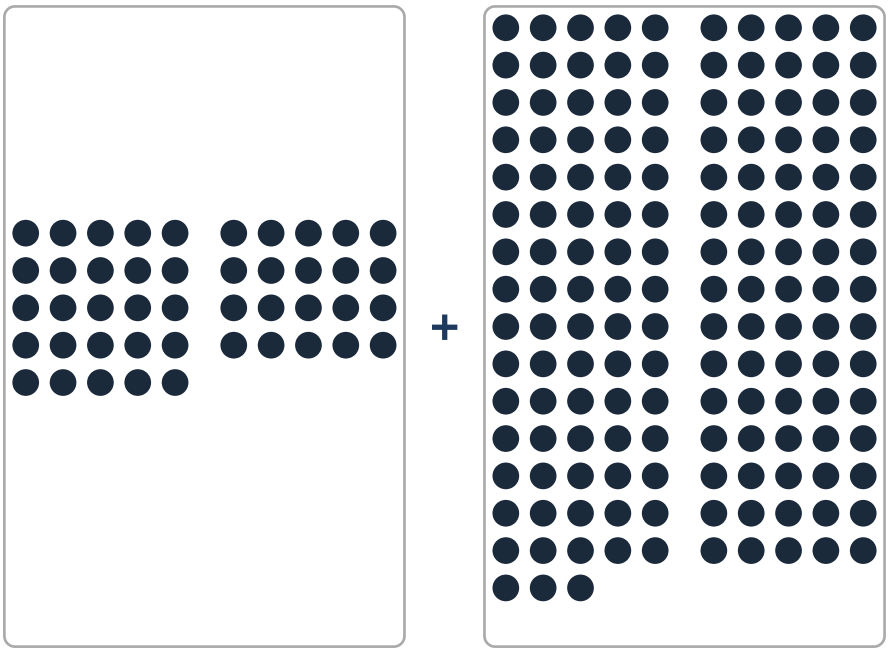

A) 196

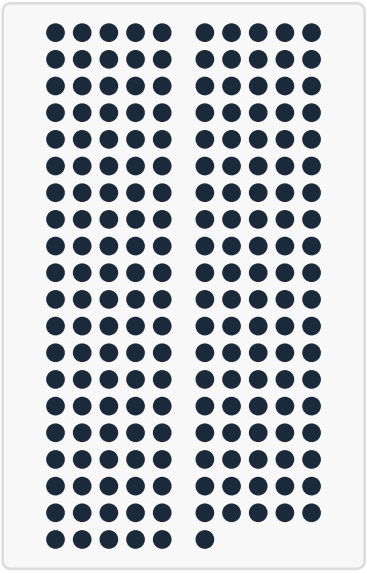

B) 201

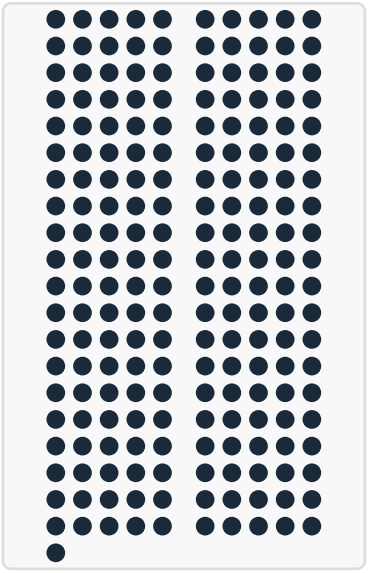

C) 198

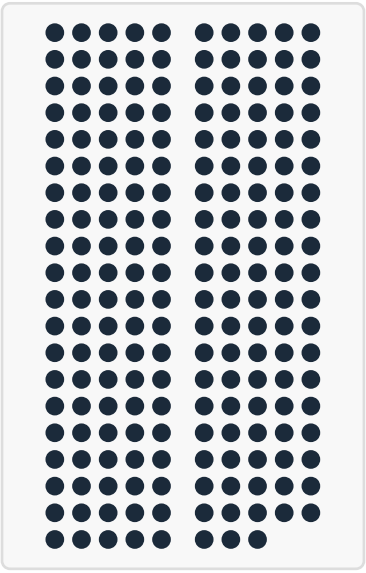

Add 1-200 — No. 4

Name: _____

12 **91 + 44 = ?**

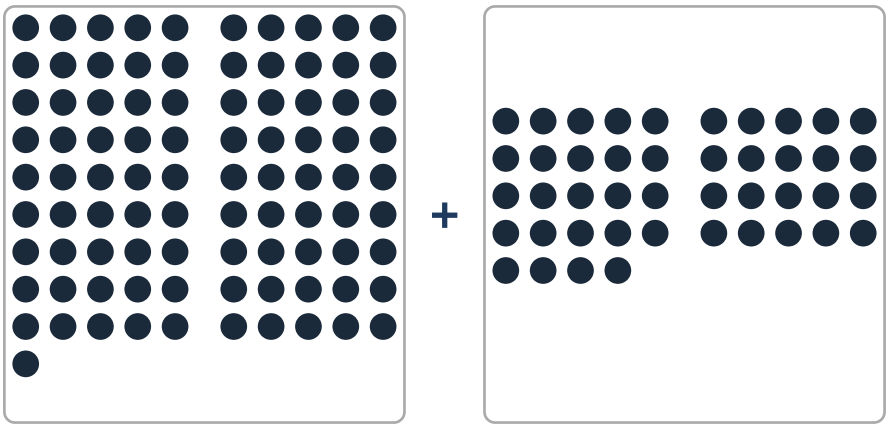

A) 137

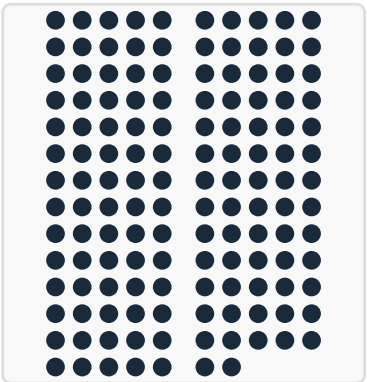

B) 135

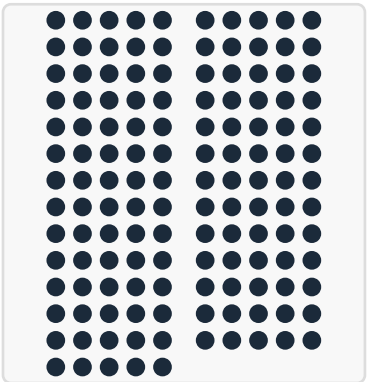

C) 134

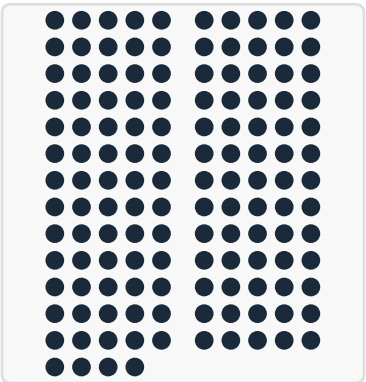

End of Add 1-200 — No. 4

Add 1-200 — No. 4 - Answer Key

1. A) 217	2. B) 217	3. C) 365	4. A) 262
5. A) 325	6. C) 164	7. C) 233	8. A) 345
9. A) 218	10. B) 301	11. C) 198	12. B) 135

Add 1-200

No. 5

12 Questions

Operations: Addition

Range: 1-200

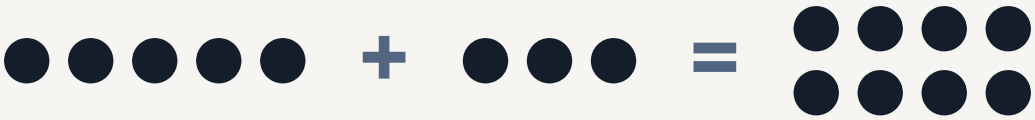

Supporting Differentiated Learning in Numeracy

Structured practice that supports skill development, growth, and confidence.

[1] *Based on research into differentiated instruction and numeracy progression.*

Add 1-200 — No. 5

Name: _____

1 **28 + 112 = ?**

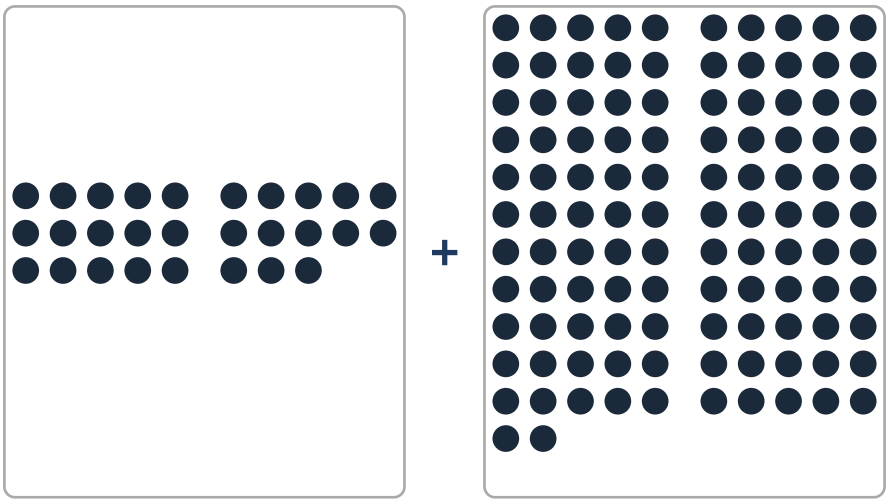

A) 137

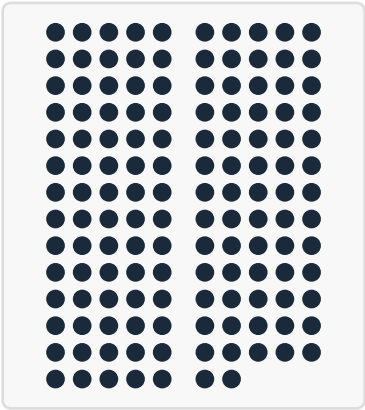

B) 143

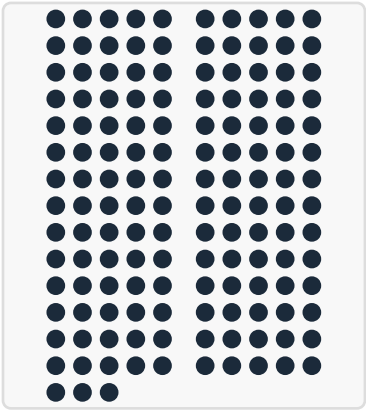

C) 140

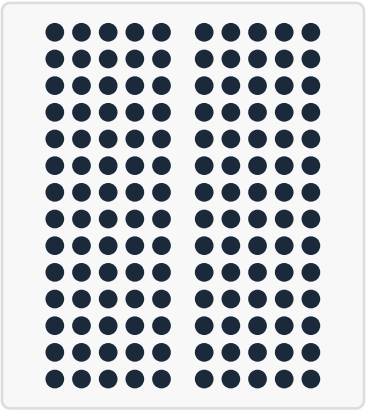

Add 1-200 — No. 5

Name: _____

2 **169 + 132 = ?**

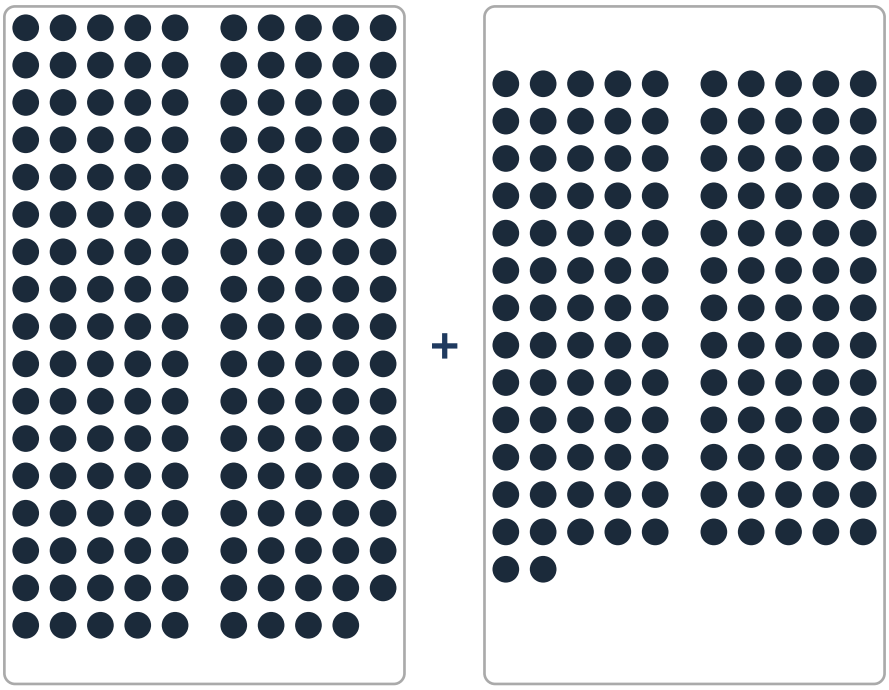

A) 300

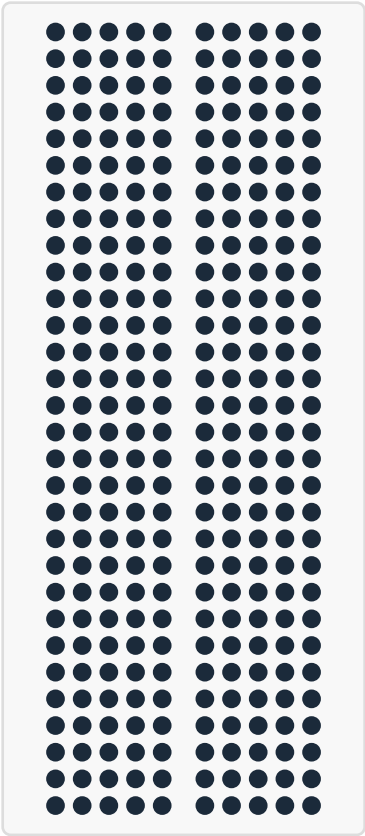

B) 304

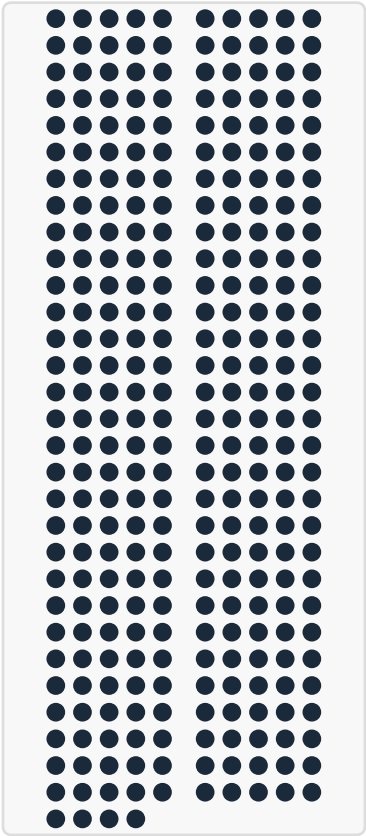

C) 301

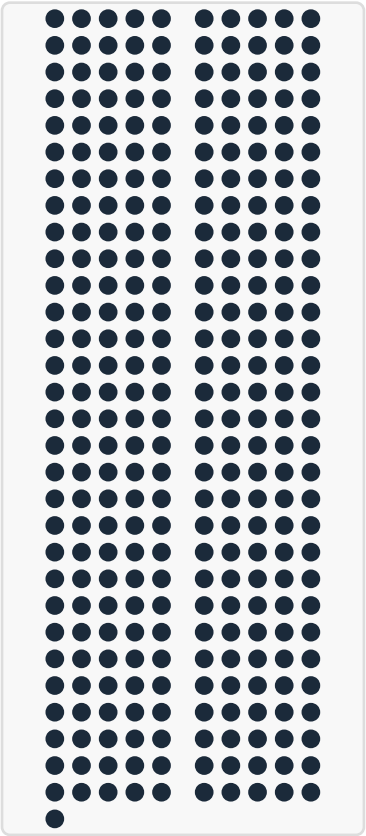

Add 1-200 — No. 5

Name: _____

3 **85 + 78 = ?**

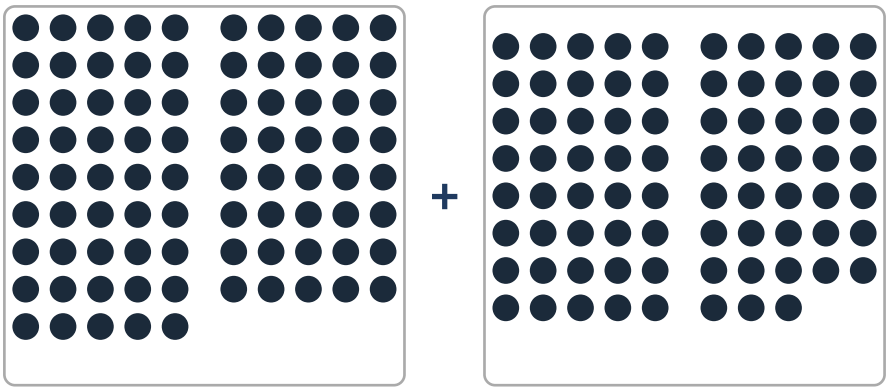

A) 165

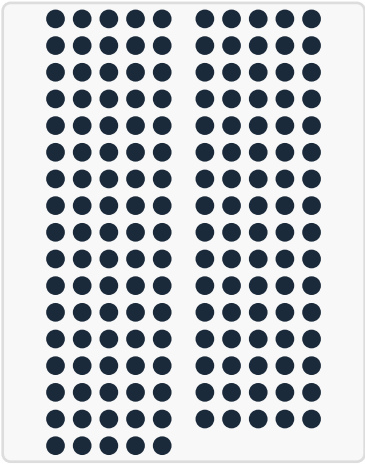

B) 166

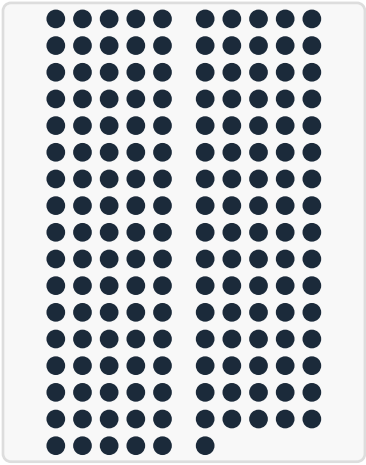

C) 163

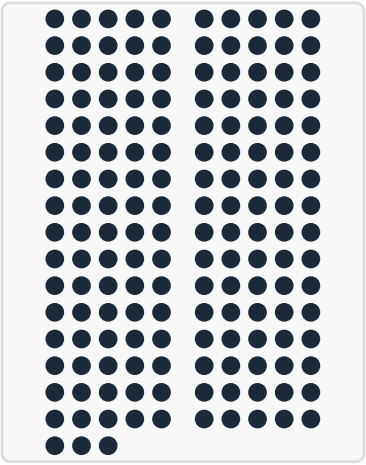

Add 1-200 — No. 5

Name: _____

4 **35 + 164 = ?**

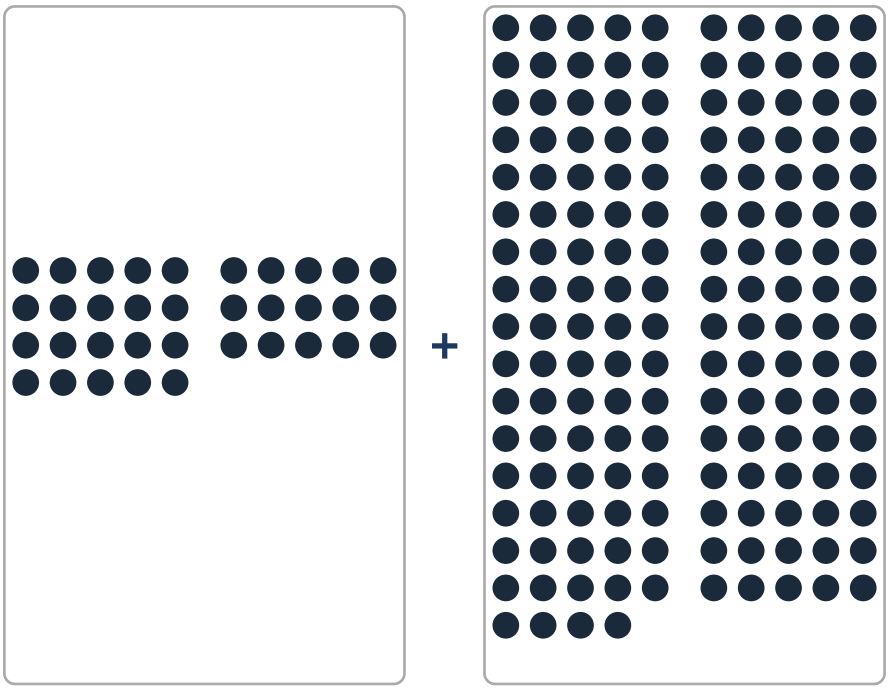

A) 201

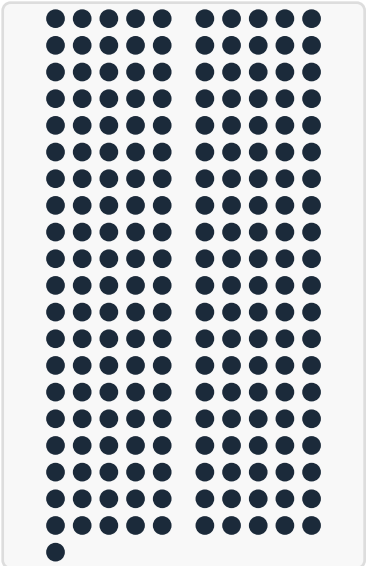

B) 199

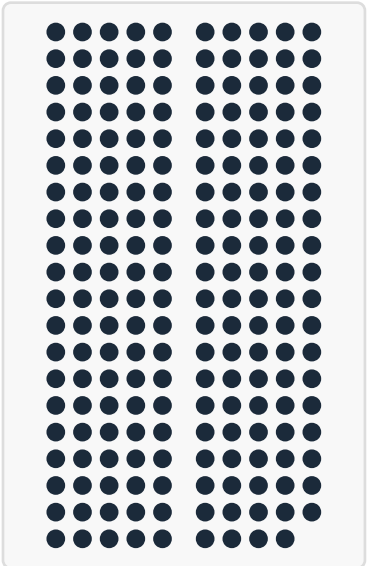

C) 198

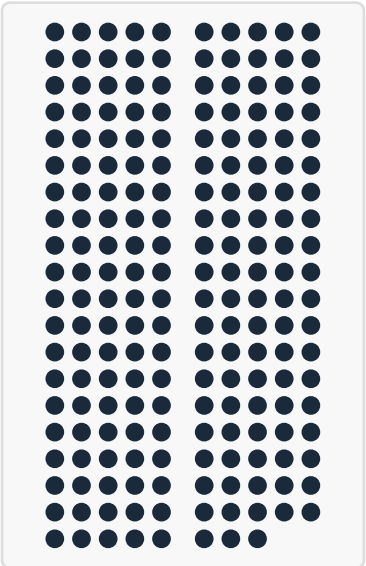

Add 1-200 — No. 5

Name: _____

5 **43 + 103 = ?**

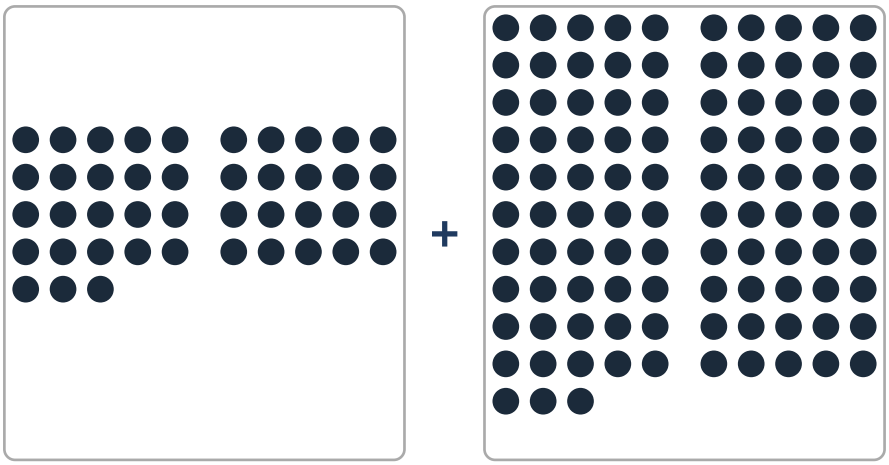

A) 143

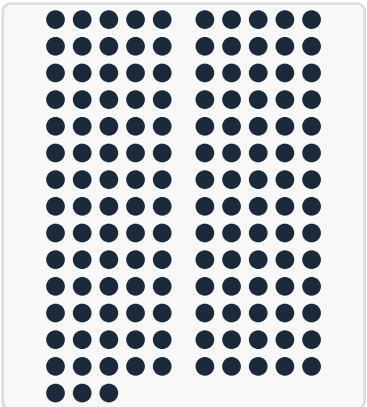

B) 148

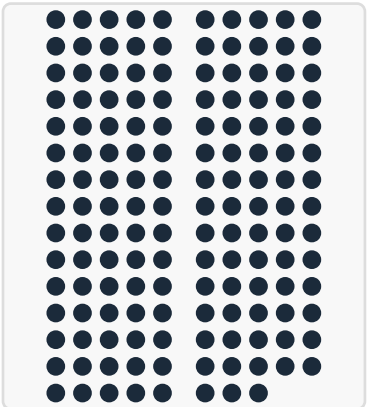

C) 146

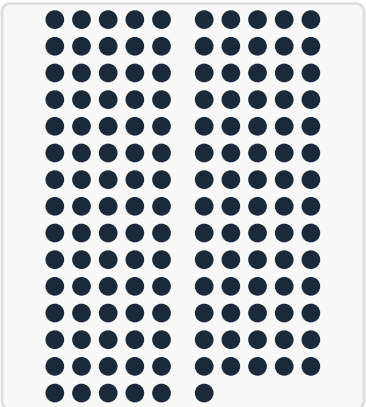

Add 1-200 — No. 5

Name: _____

6 **180 + 135 = ?**

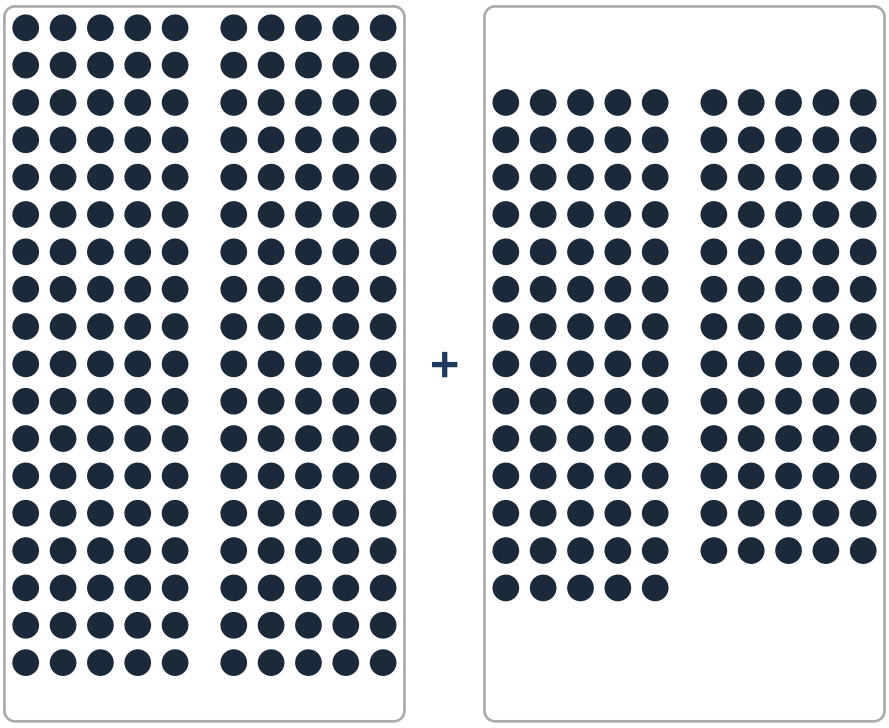

A) 317

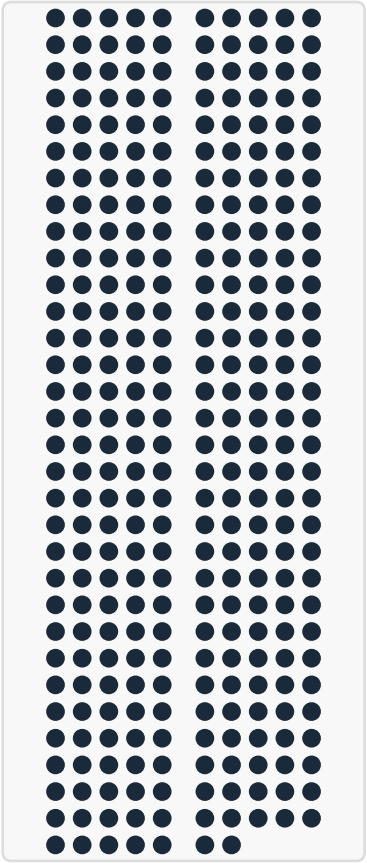

B) 315

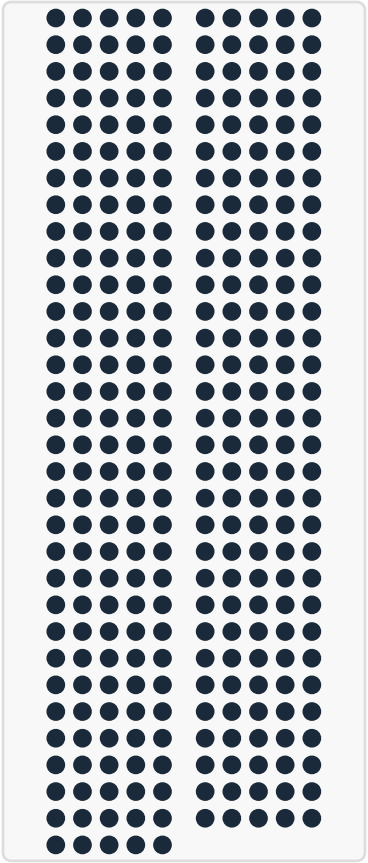

C) 316

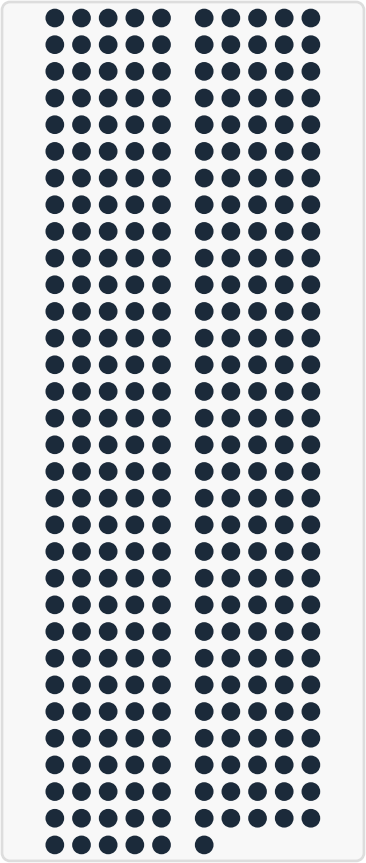

Add 1-200 — No. 5

Name: _____

7 **197 + 133 = ?**

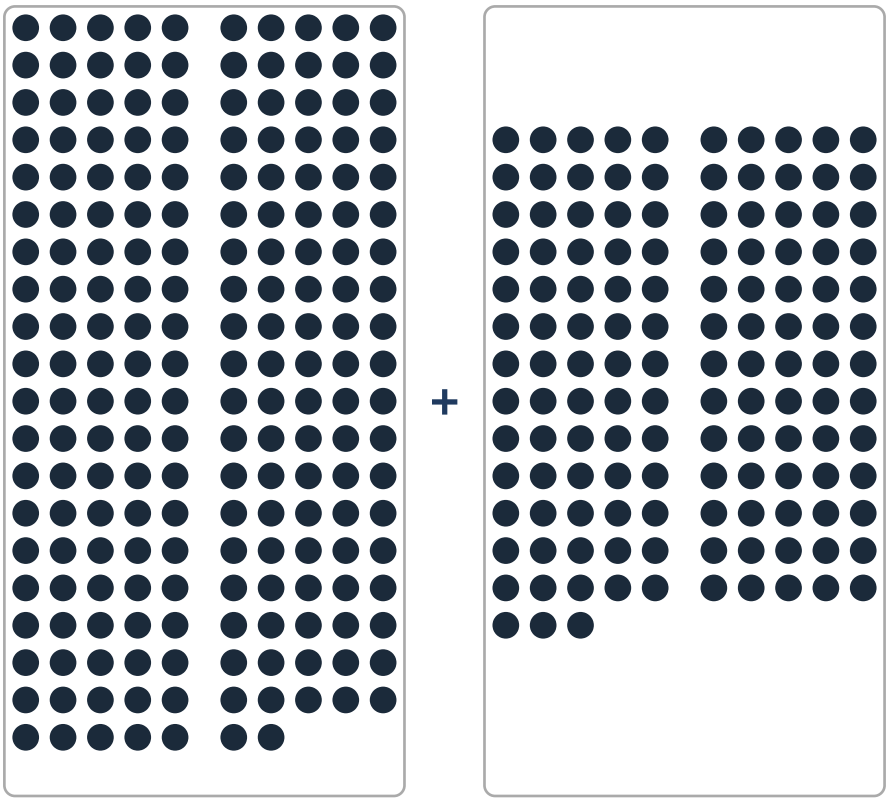

A) 328

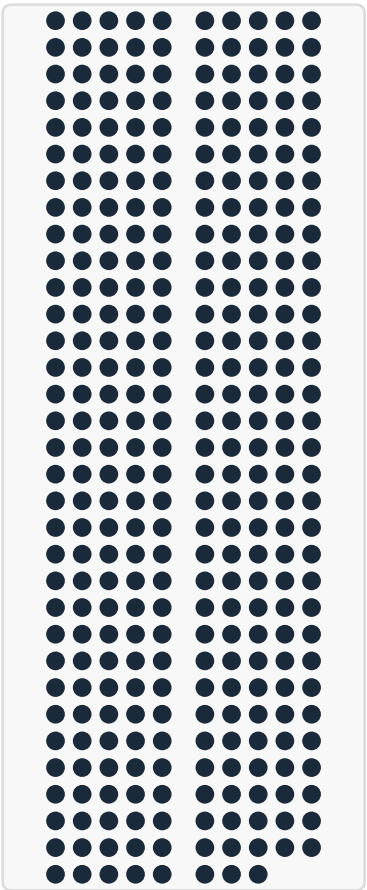

B) 327

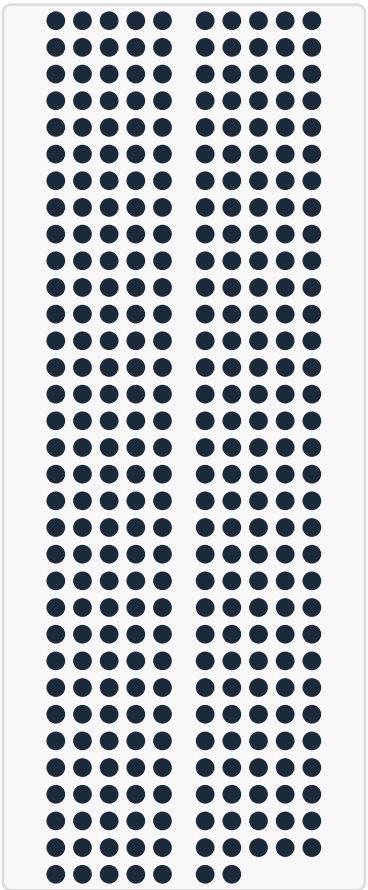

C) 330

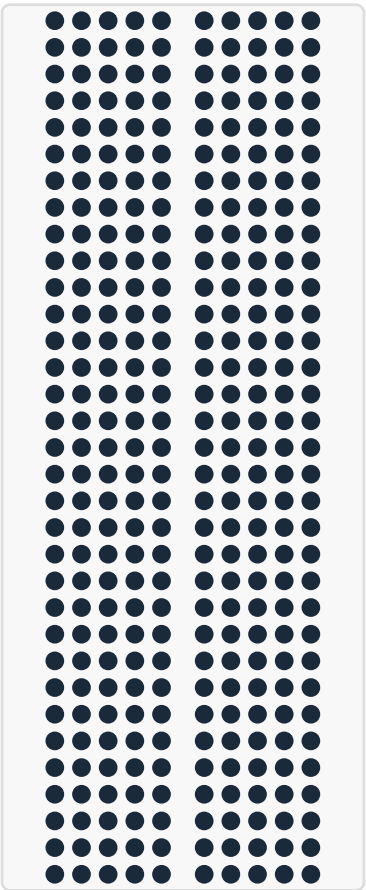

Add 1-200 — No. 5

Name: _____

8 **26 + 41 = ?**

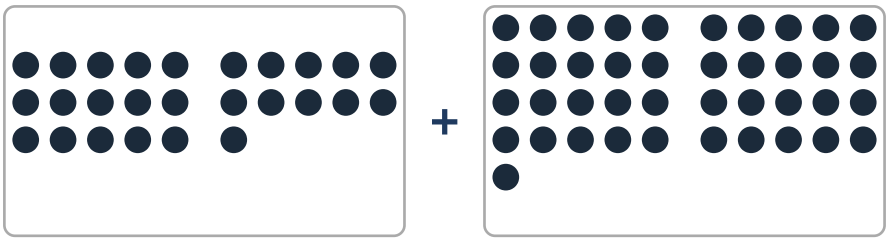

A) 68

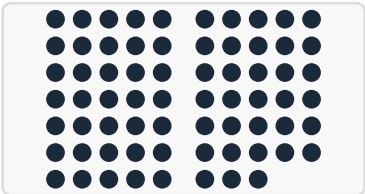

B) 67

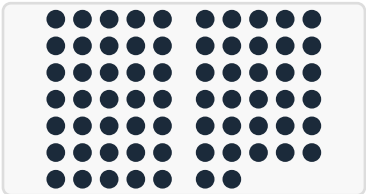

C) 69

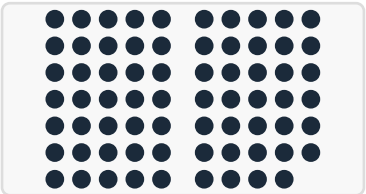

Add 1-200 — No. 5

Name: _____

9 **114 + 160 = ?**

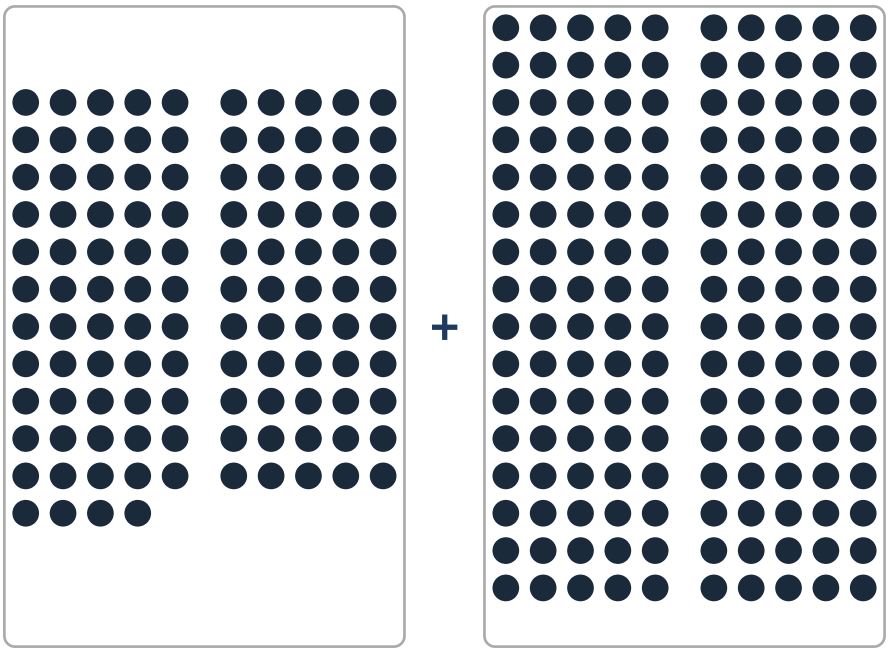

A) 274

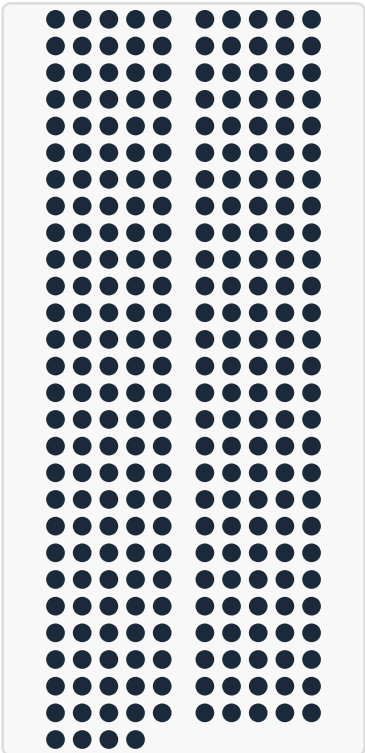

B) 275

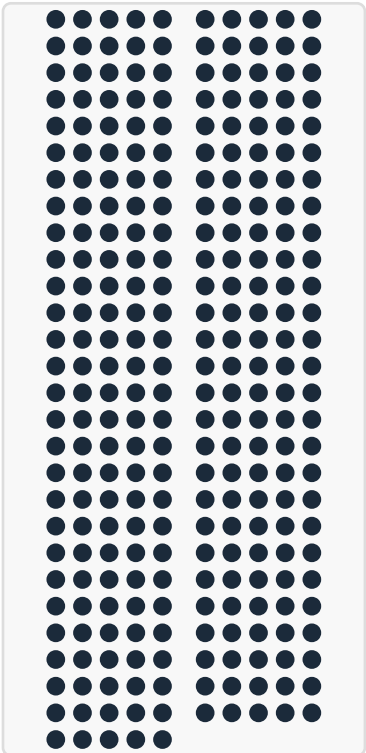

C) 272

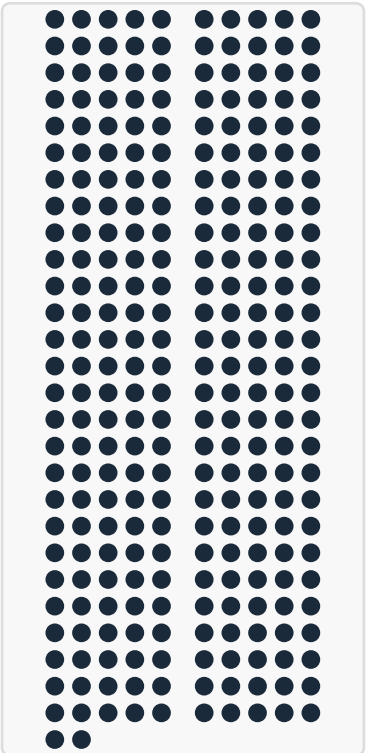

Add 1-200 — No. 5

Name: _____

10 **113 + 14 = ?**

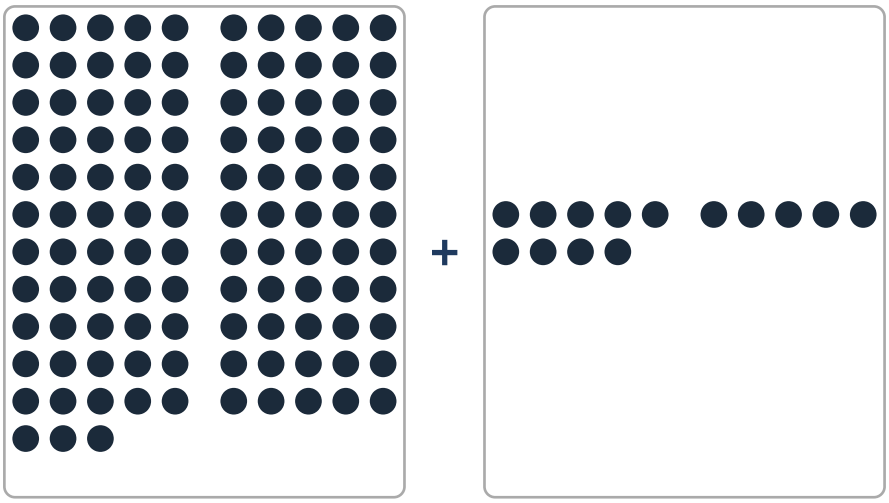

A) 127

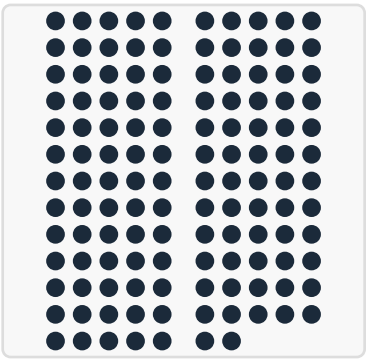

B) 130

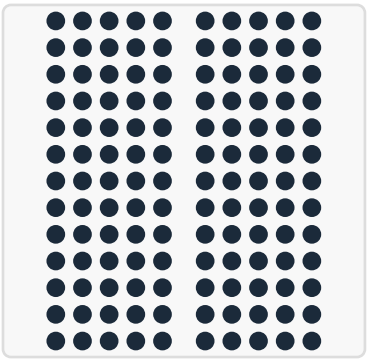

C) 129

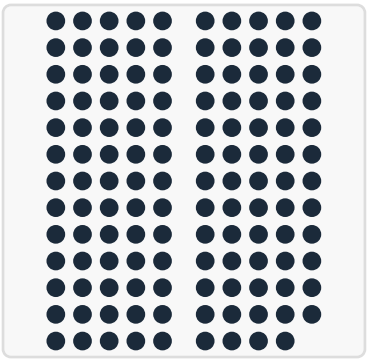

Add 1-200 — No. 5

Name: _____

11 **125 + 181 = ?**

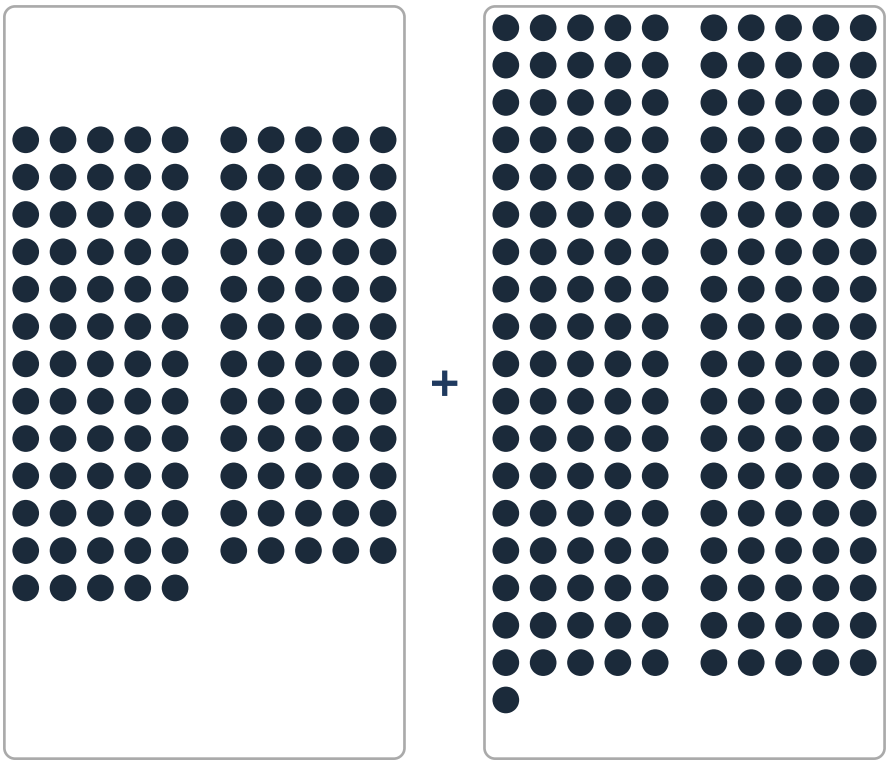

A) 305

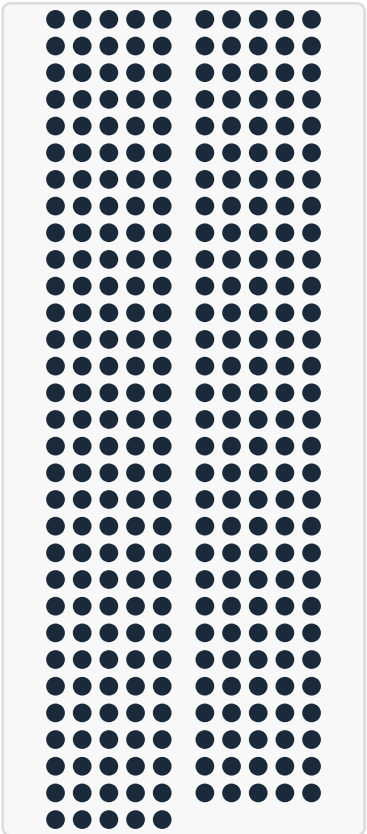

B) 304

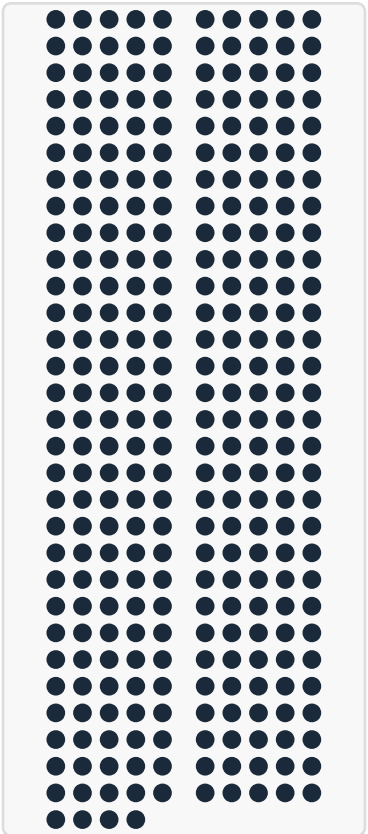

C) 306

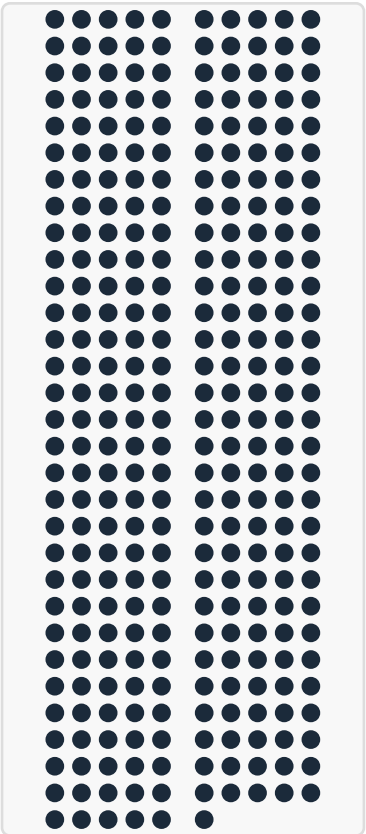

Add 1-200 — No. 5

Name: _____

12 **149 + 66 = ?**

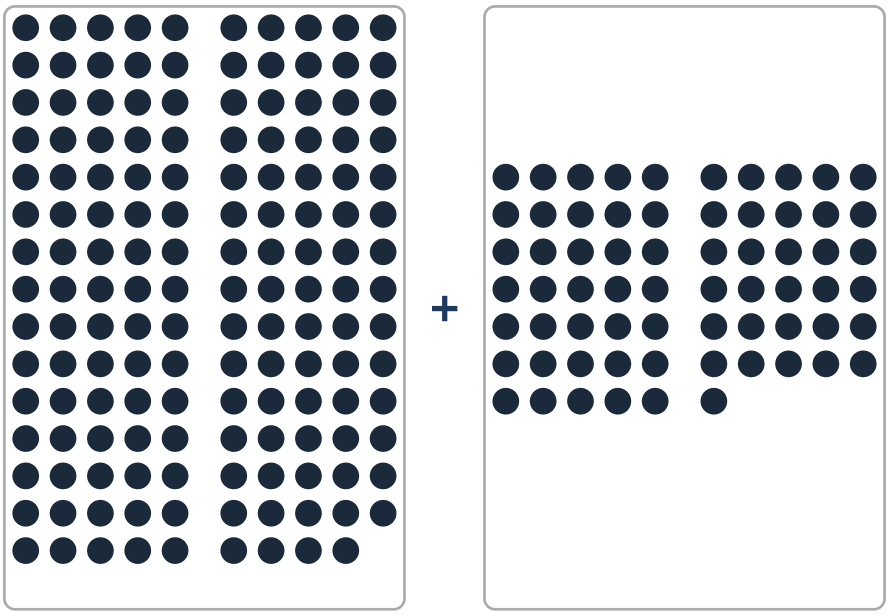

A) 214

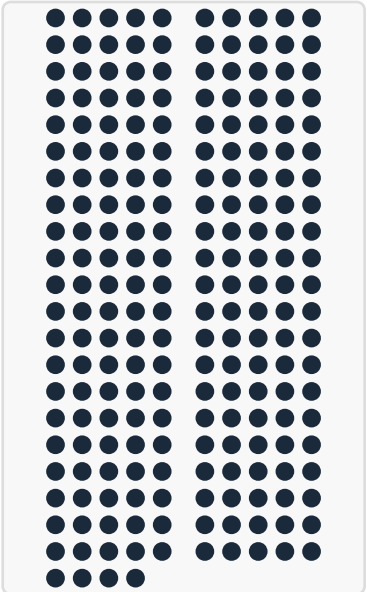

B) 215

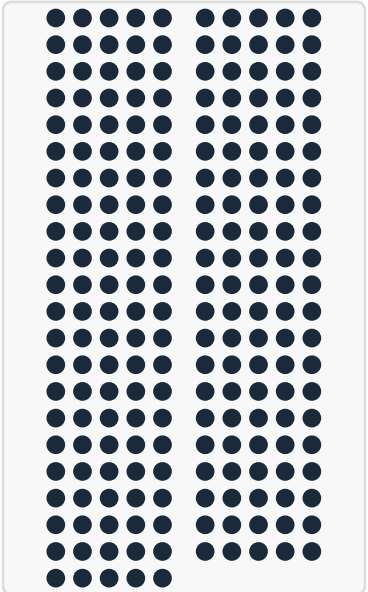

C) 213

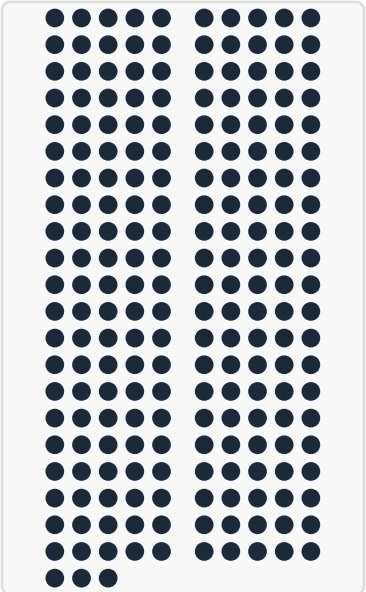

End of Add 1-200 — No. 5

Add 1-200 — No. 5 - Answer Key

1. C) 140	2. C) 301	3. C) 163	4. B) 199
5. C) 146	6. B) 315	7. C) 330	8. B) 67
9. A) 274	10. A) 127	11. C) 306	12. B) 215

Add 1-200

No. 6

12 Questions

Operations: Addition

Range: 1-200

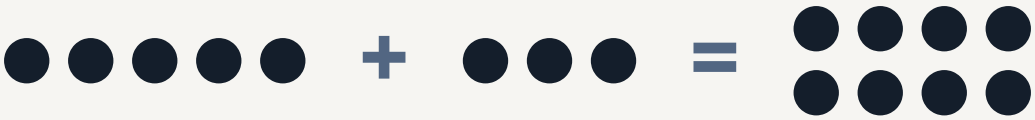

Supporting Differentiated Learning in Numeracy

Structured practice that supports skill development, growth, and confidence.

[1] *Based on research into differentiated instruction and numeracy progression.*

Add 1-200 — No. 6

Name: _____

1 **186 + 24 = ?**

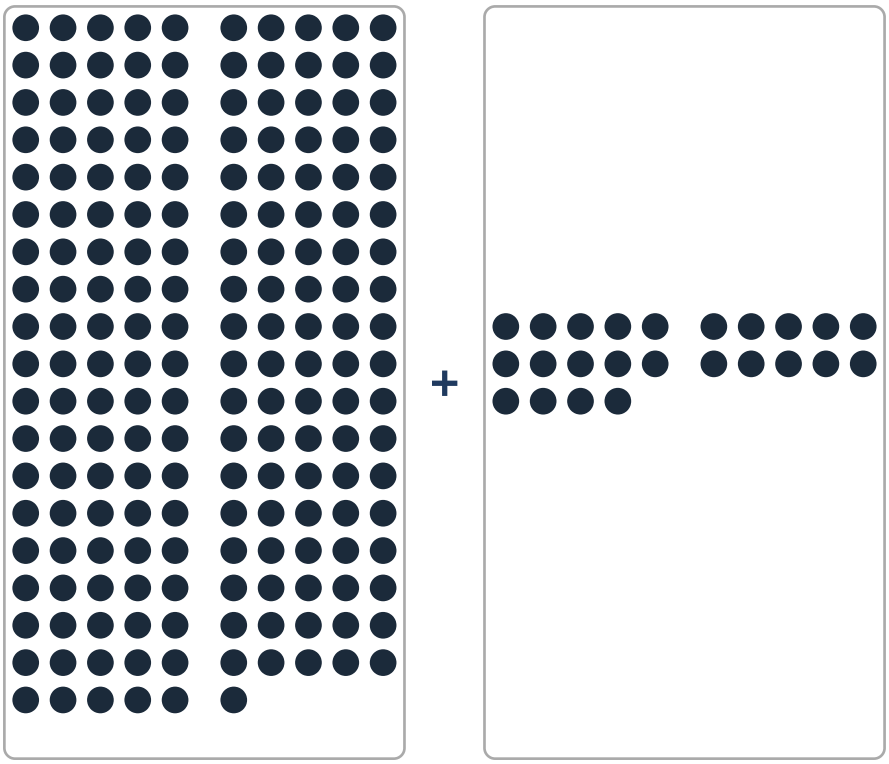

A) 210

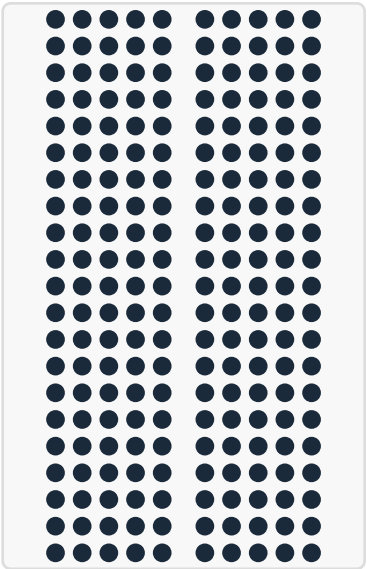

B) 207

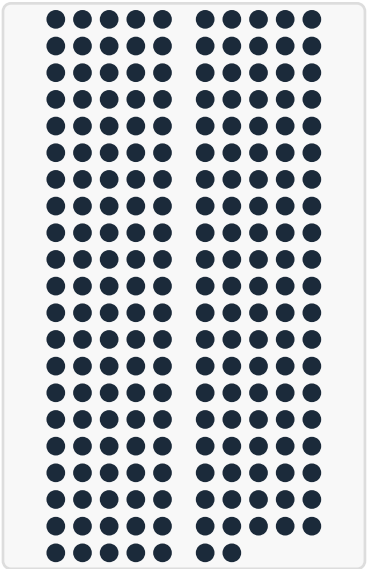

C) 208

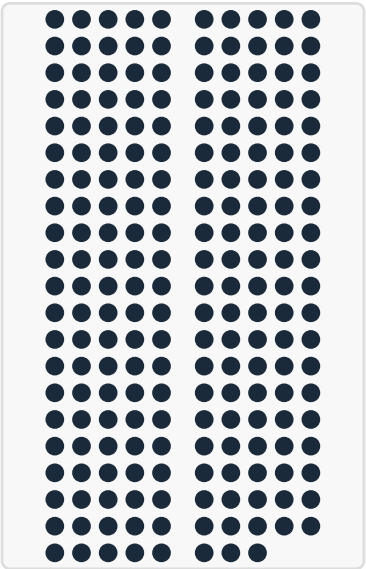

Add 1-200 — No. 6

Name: _____

2 **21 + 191 = ?**

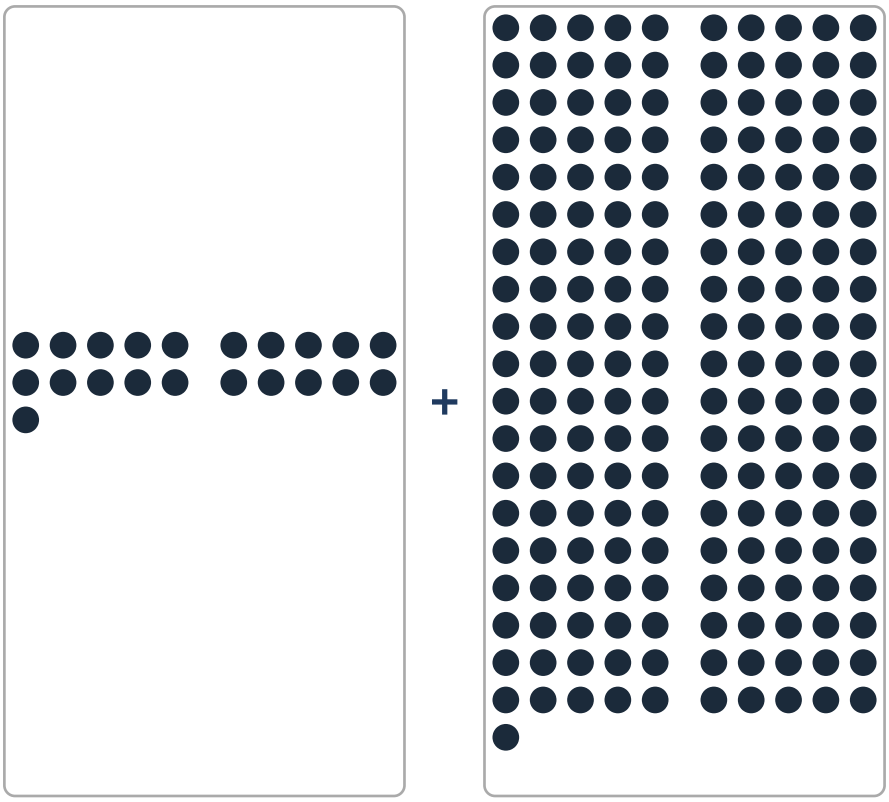

A) 211

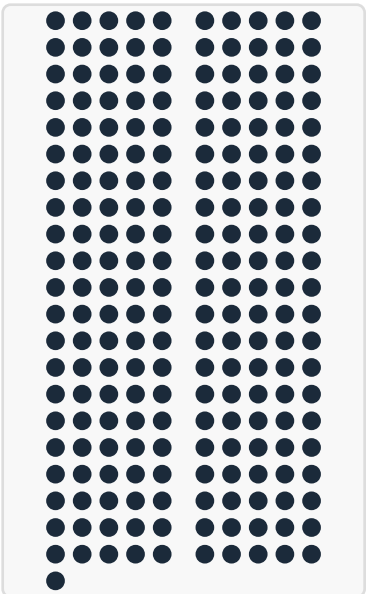

B) 212

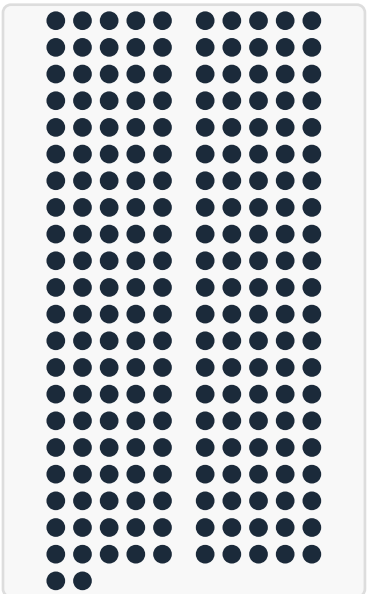

C) 209

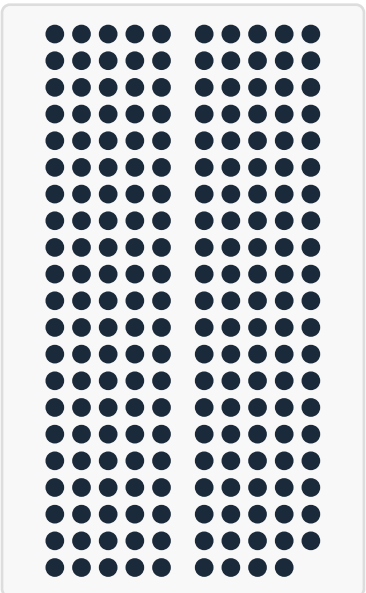

Add 1-200 — No. 6

Name: _____

3 **106 + 59 = ?**

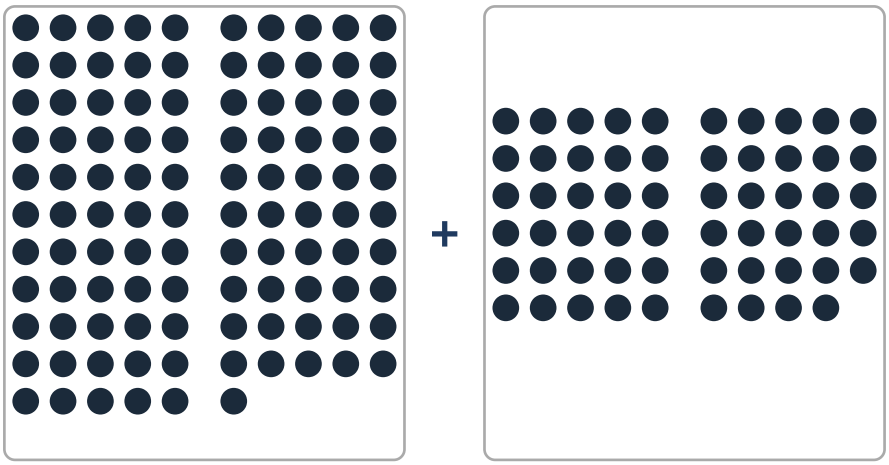

A) 163

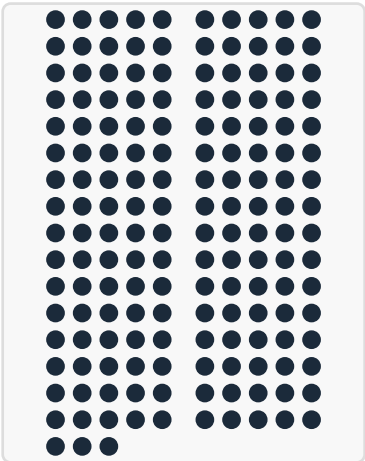

B) 168

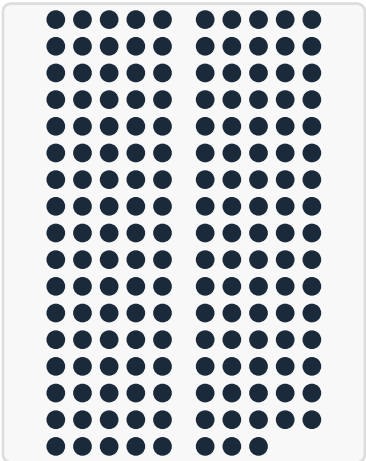

C) 165

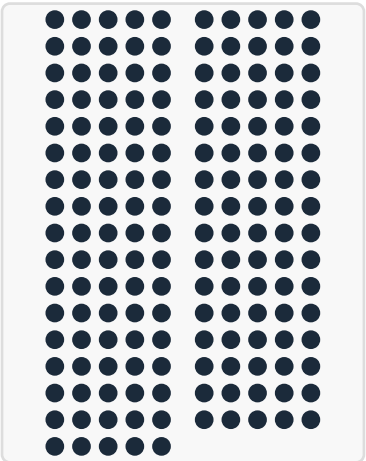

Add 1-200 — No. 6

Name: _____

4 **85 + 80 = ?**

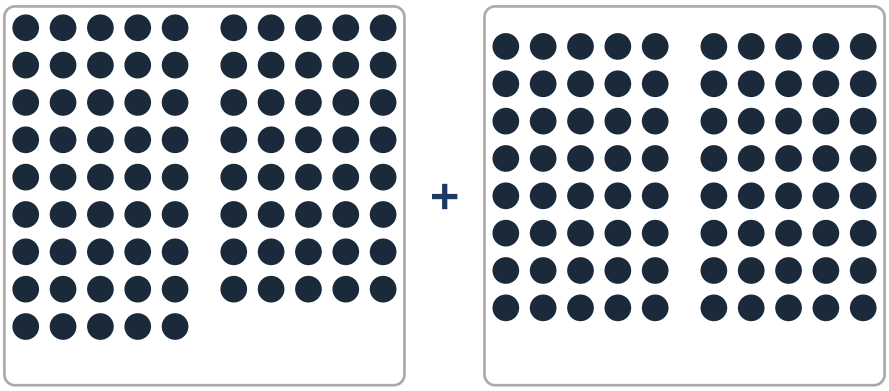

A) 168

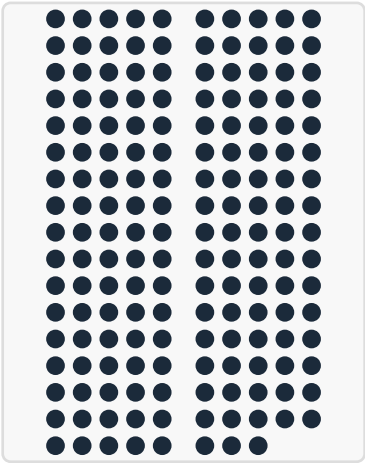

B) 166

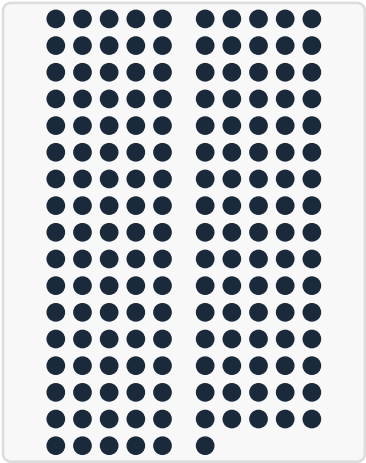

C) 165

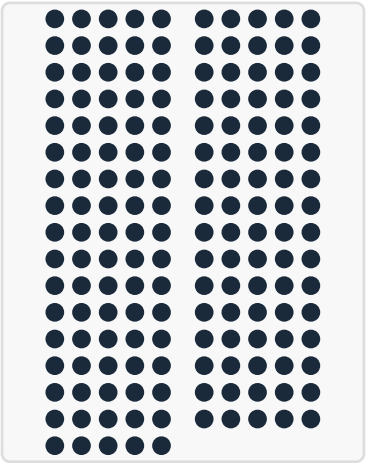

Add 1-200 — No. 6

Name: _____

5 **131 + 178 = ?**

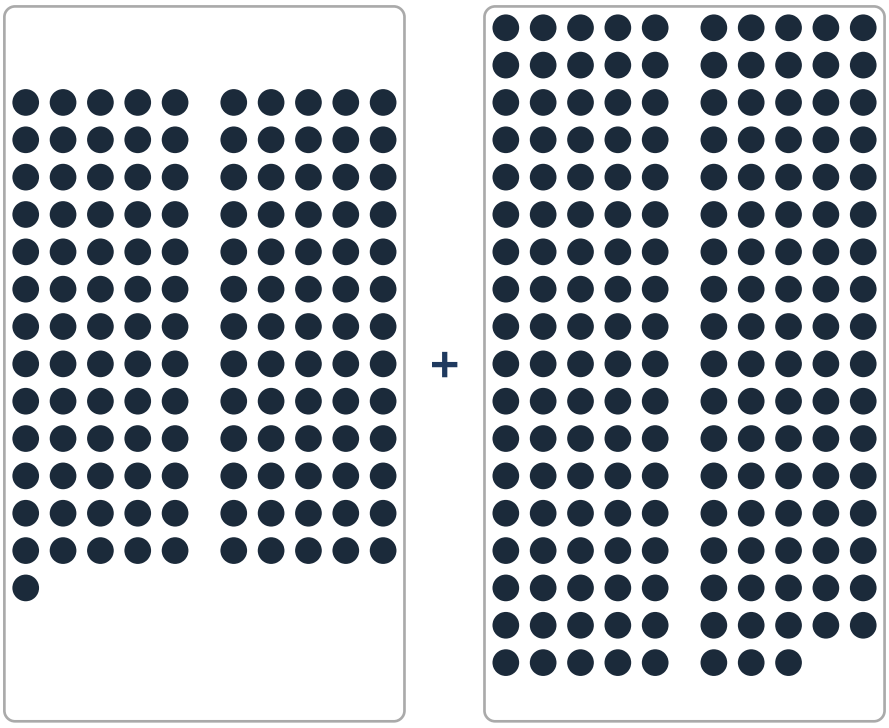

A) 312

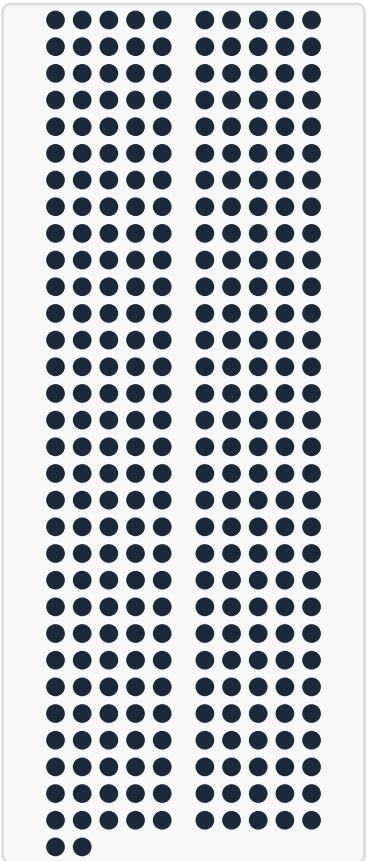

B) 308

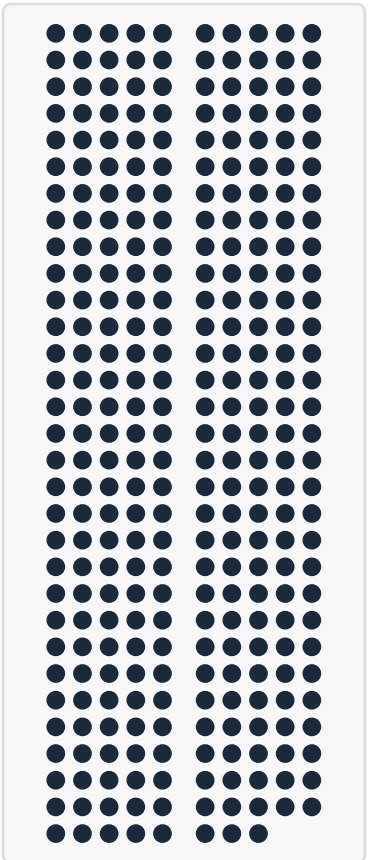

C) 309

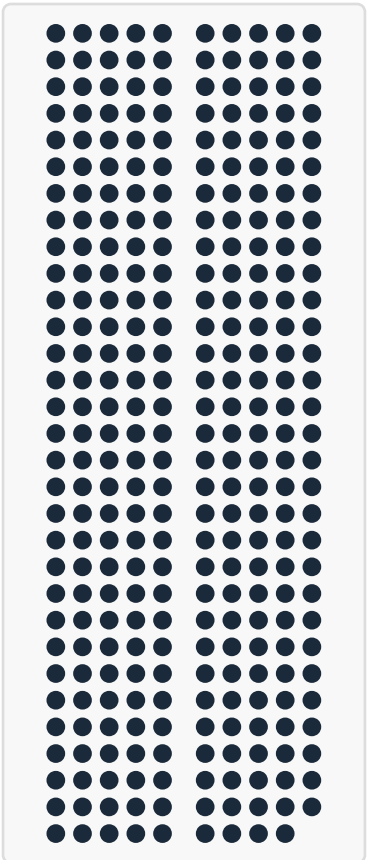

Add 1-200 — No. 6

Name: _____

6 **80 + 35 = ?**

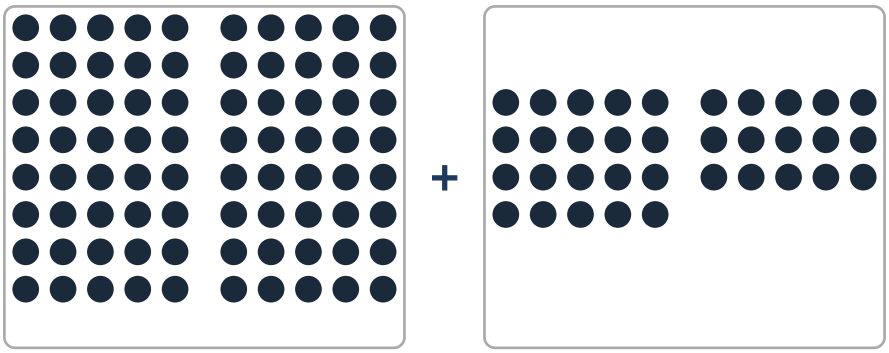

A) 116

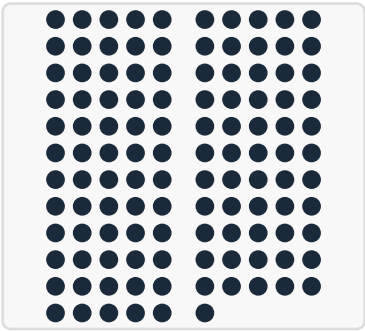

B) 115

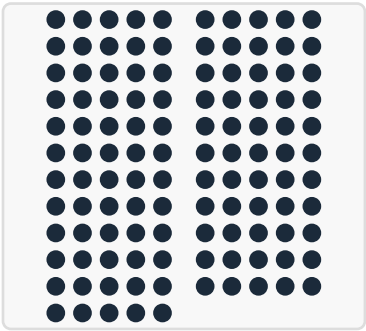

C) 117

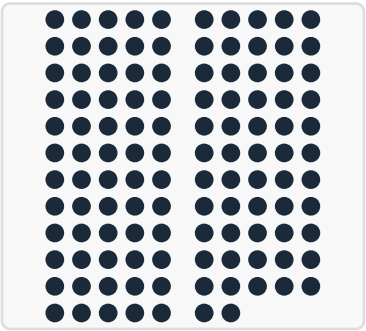

Add 1-200 — No. 6

Name: _____

7 **19 + 91 = ?**

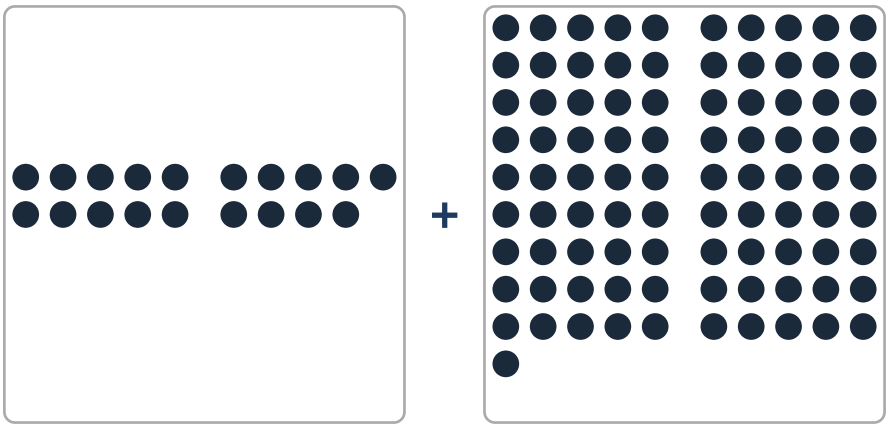

A) 108

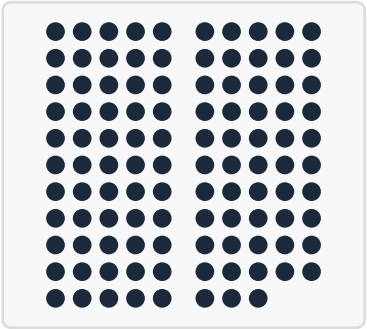

B) 111

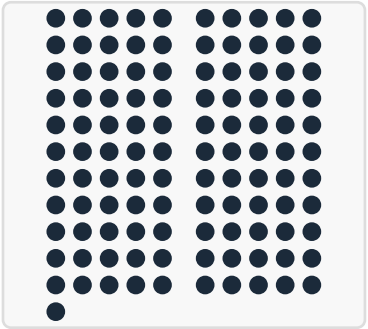

C) 110

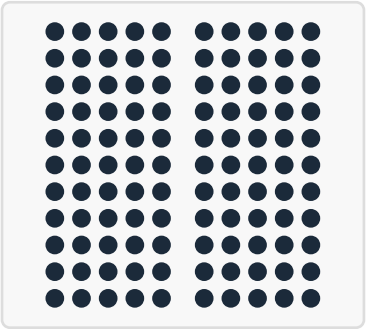

Add 1-200 — No. 6

Name: _____

8

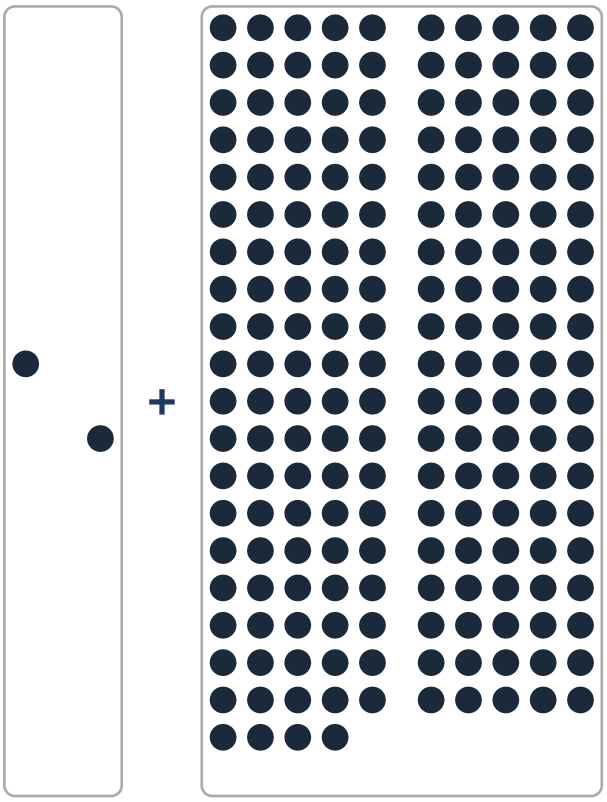

2 + 194 = ?

= ?

A) 197

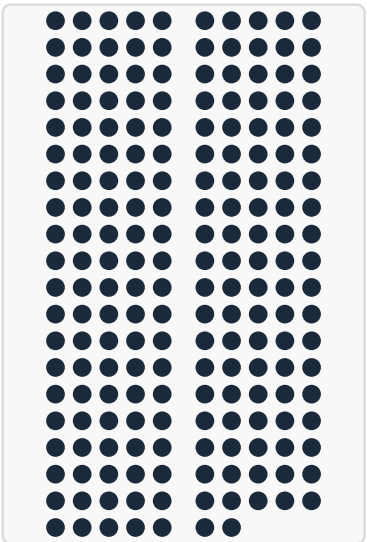

B) 196

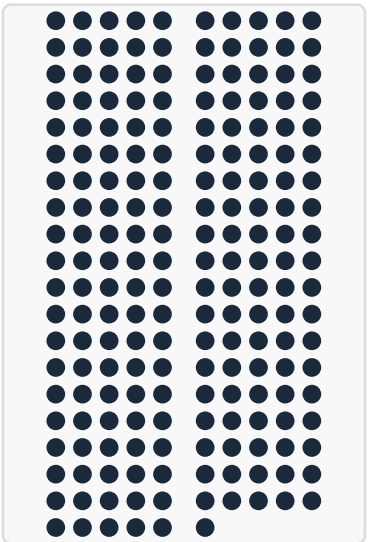

C) 195

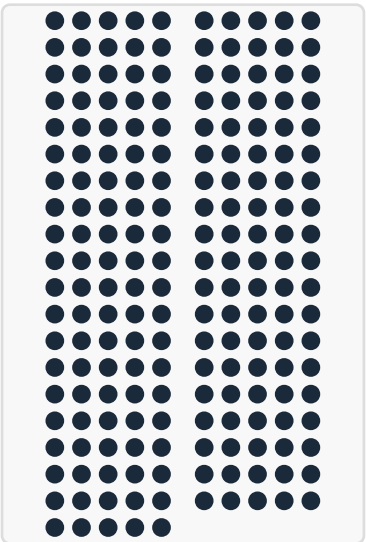

Add 1-200 — No. 6

Name: _____

9 **39 + 171 = ?**

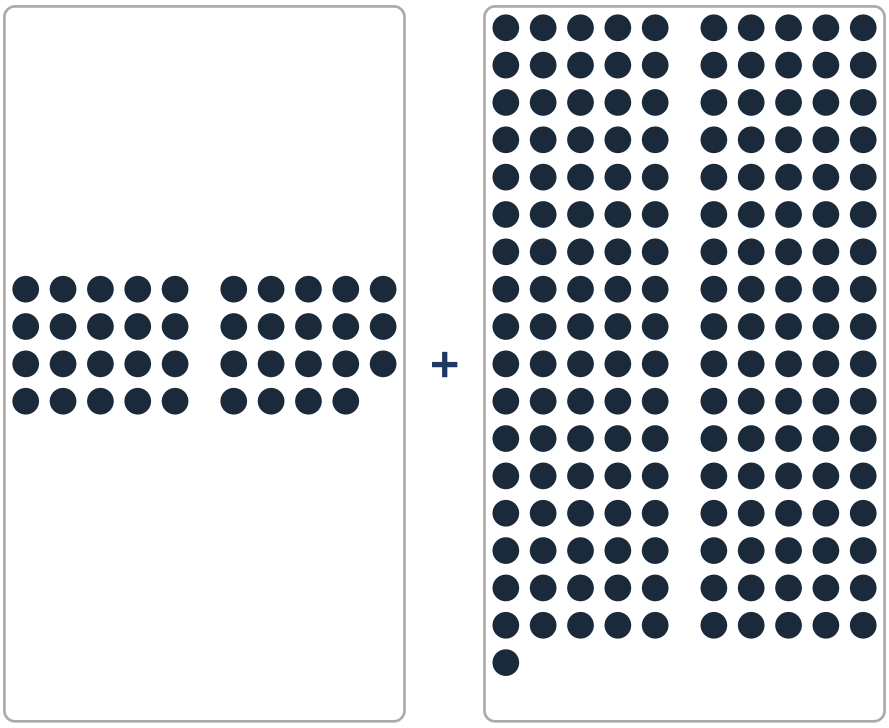

A) 207

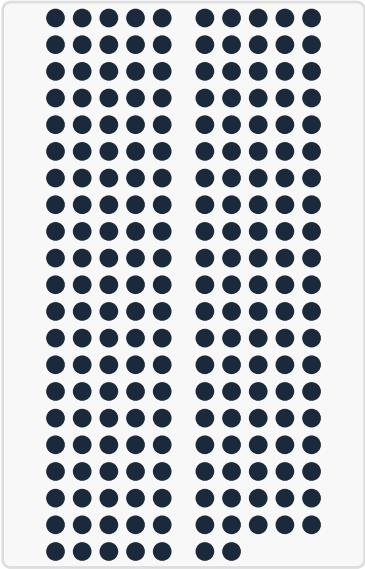

B) 208

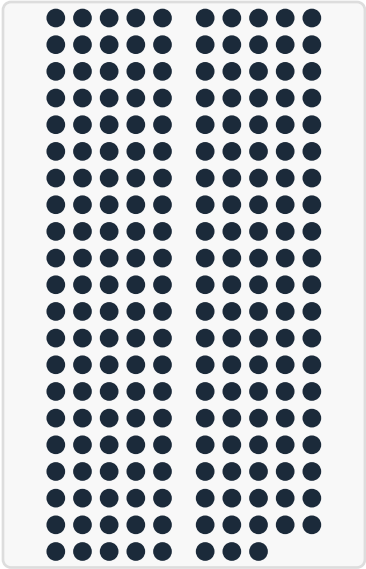

C) 210

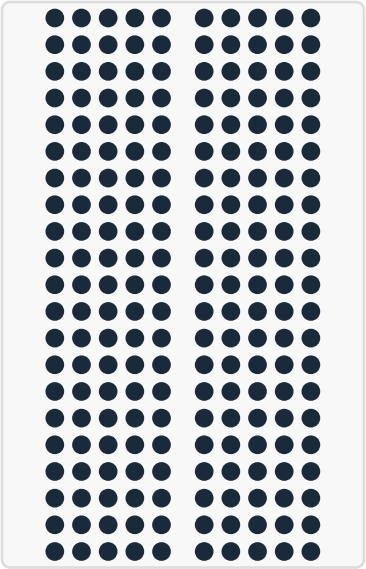

Add 1-200 — No. 6

Name: _____

10 **88 + 141 = ?**

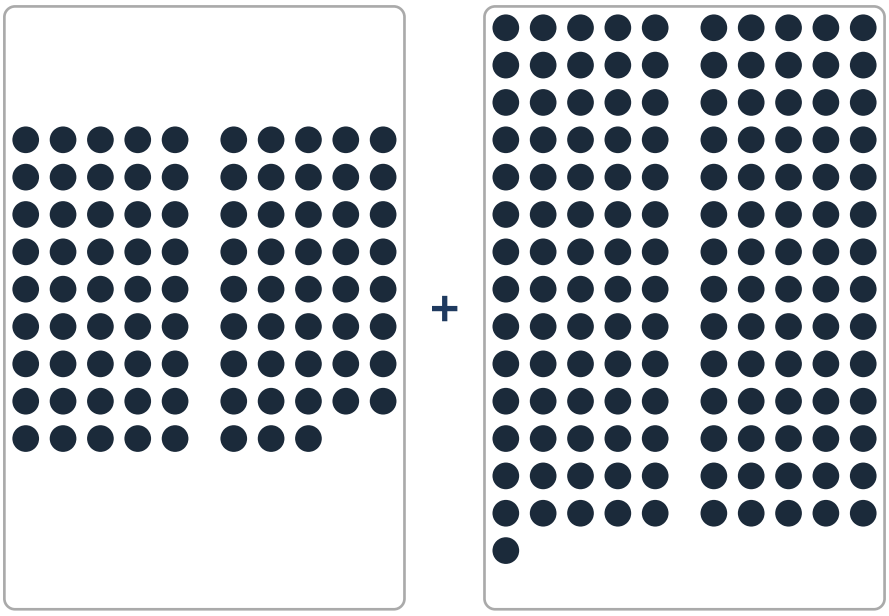

A) 229

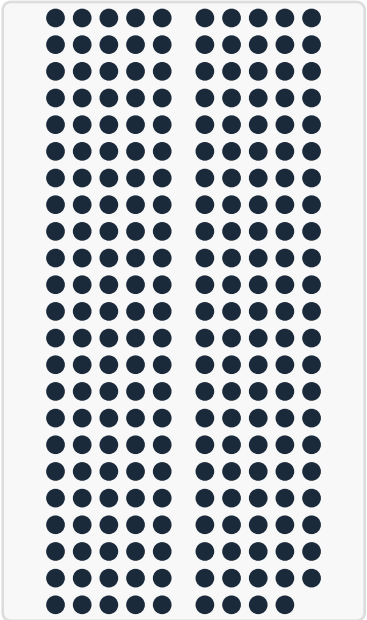

B) 228

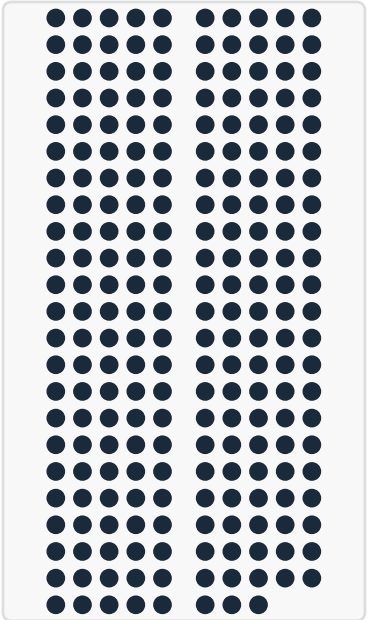

C) 227

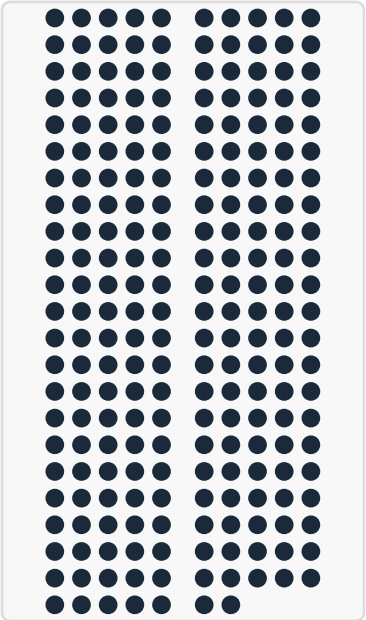

Add 1-200 — No. 6

Name: _____

11 **25 + 79 = ?**

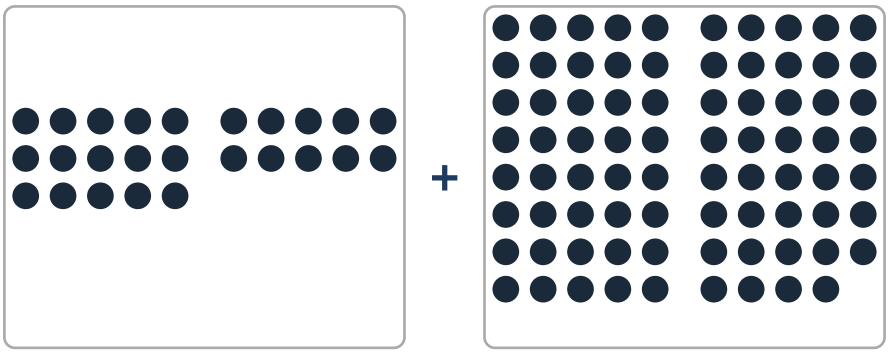

A) 103

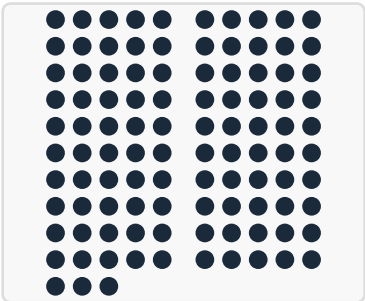

B) 104

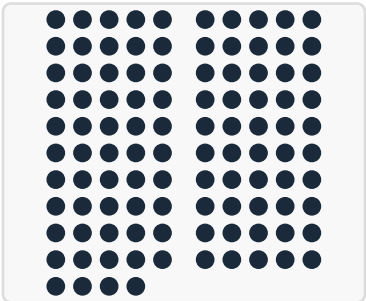

C) 102

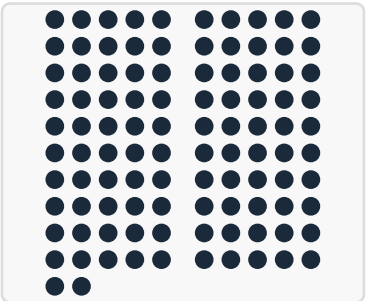

Add 1-200 — No. 6

Name: _____

12 **178 + 53 = ?**

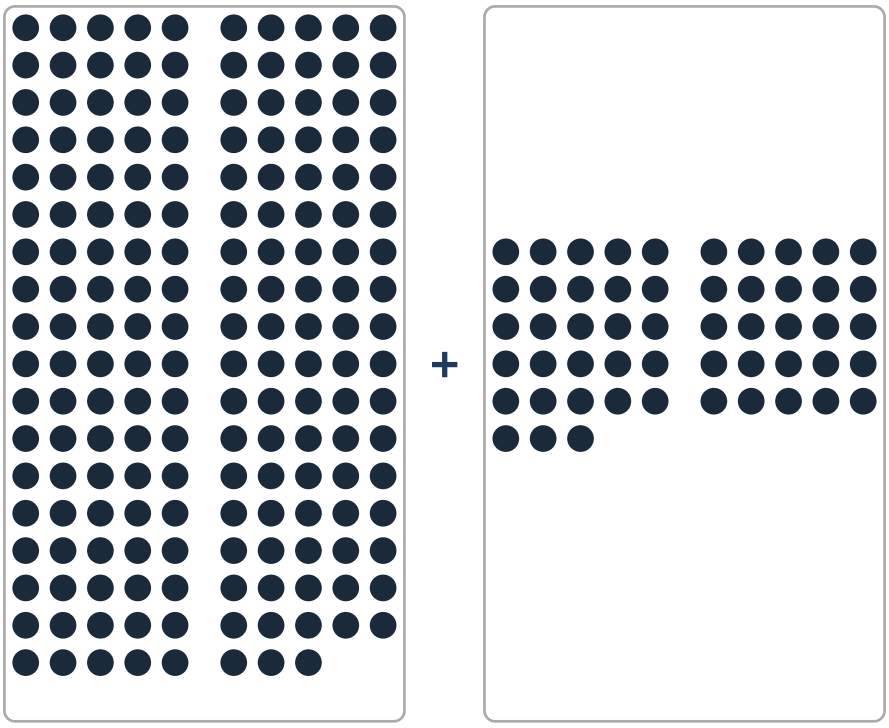

A) 232

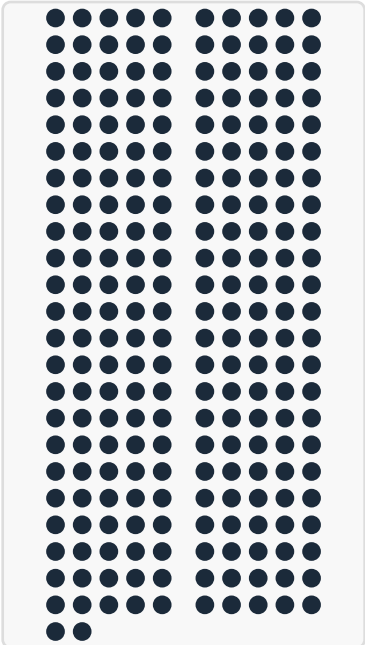

B) 233

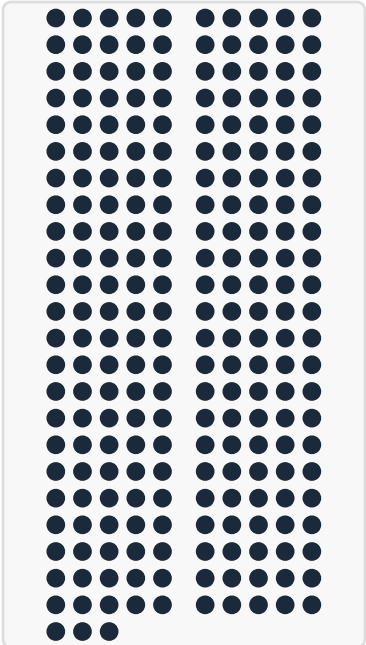

C) 231

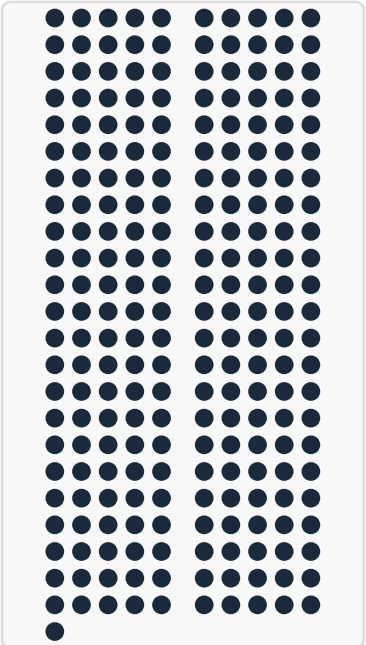

End of Add 1-200 — No. 6

Add 1-200 — No. 6 - Answer Key

1. A) 210	2. B) 212	3. C) 165	4. C) 165
5. C) 309	6. B) 115	7. C) 110	8. B) 196
9. C) 210	10. A) 229	11. B) 104	12. C) 231

Add 1-200

No. 7

12 Questions

Operations: Addition

Range: 1-200

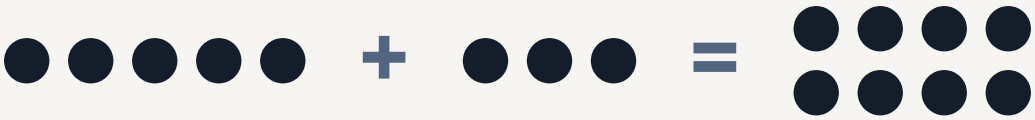

Supporting Differentiated Learning in Numeracy

Structured practice that supports skill development, growth, and confidence.

[1] *Based on research into differentiated instruction and numeracy progression.*

Add 1-200 — No. 7

Name: _____

1 68 + 18 = ?

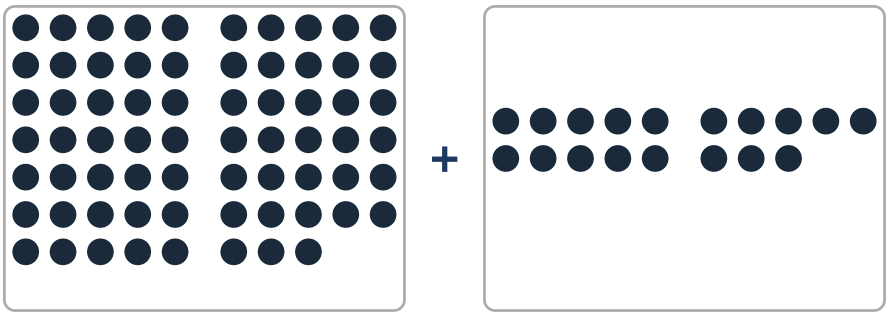

A) 86

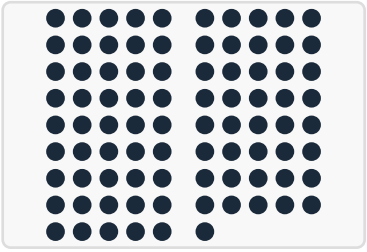

B) 88

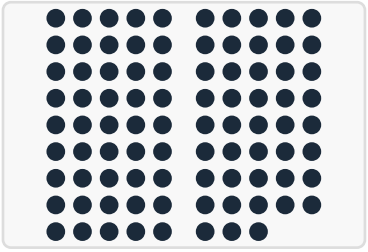

C) 87

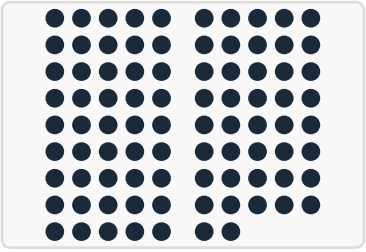

Add 1-200 — No. 7

Name: _____

2 **13 + 78 = ?**

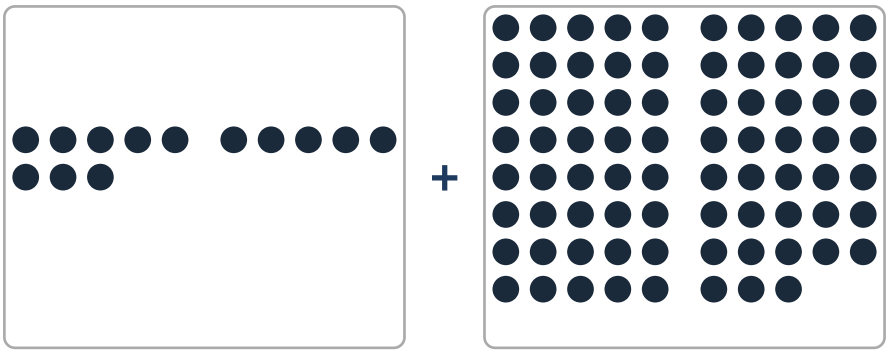

A) 91

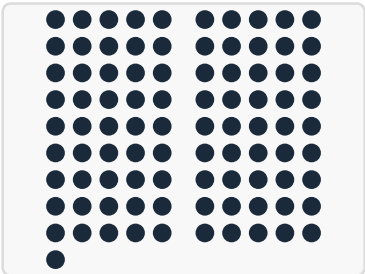

B) 93

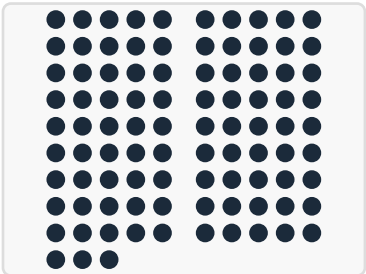

C) 94

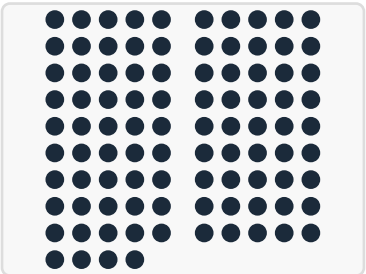

Add 1-200 — No. 7

Name: _____

3 **189 + 2 = ?**

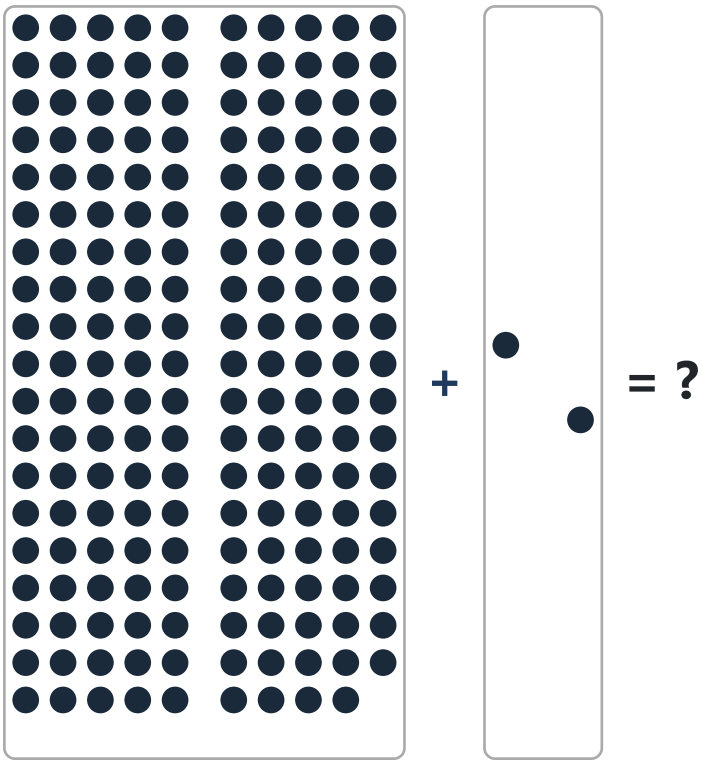

A) 189

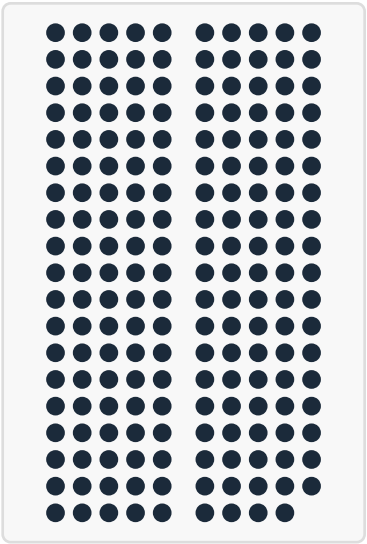

B) 191

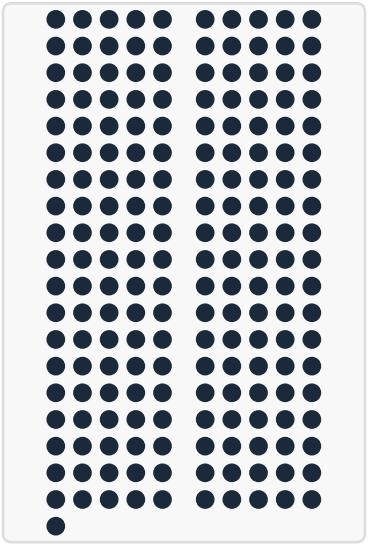

C) 192

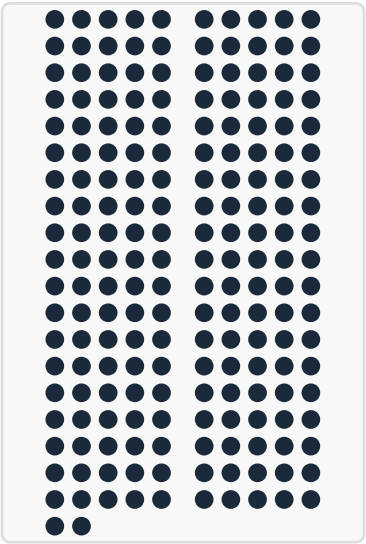

Add 1-200 — No. 7

Name: _____

4 **48 + 148 = ?**

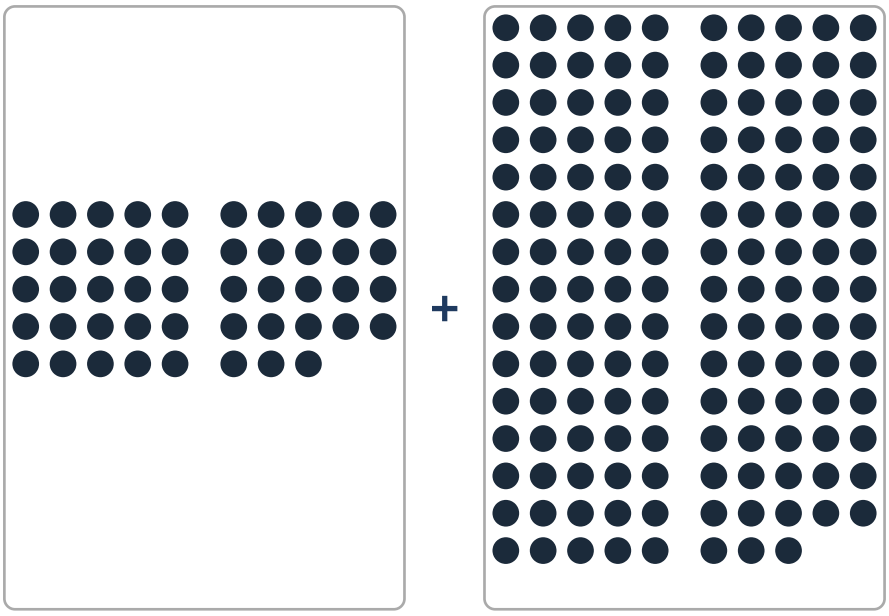

A) 194

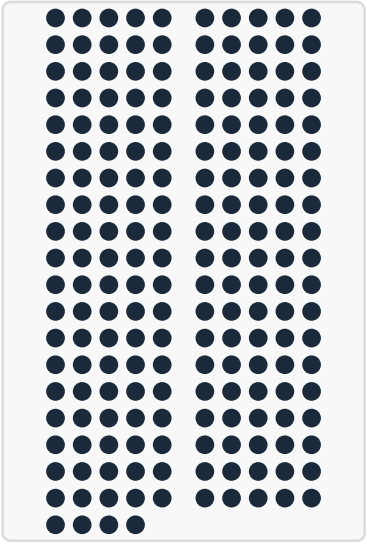

B) 195

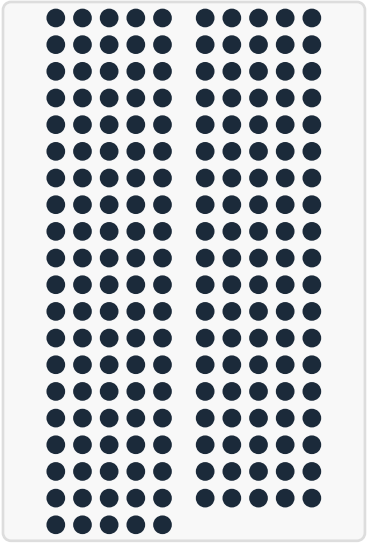

C) 196

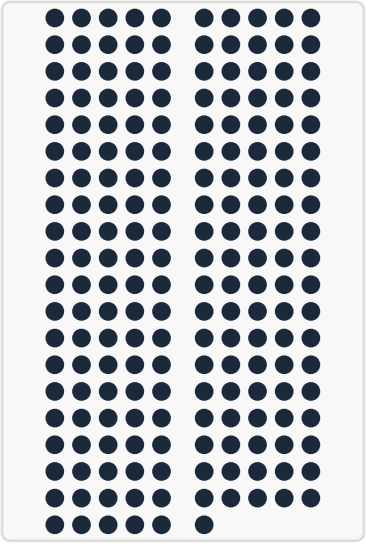

Add 1-200 — No. 7

Name: _____

5 **167 + 26 = ?**

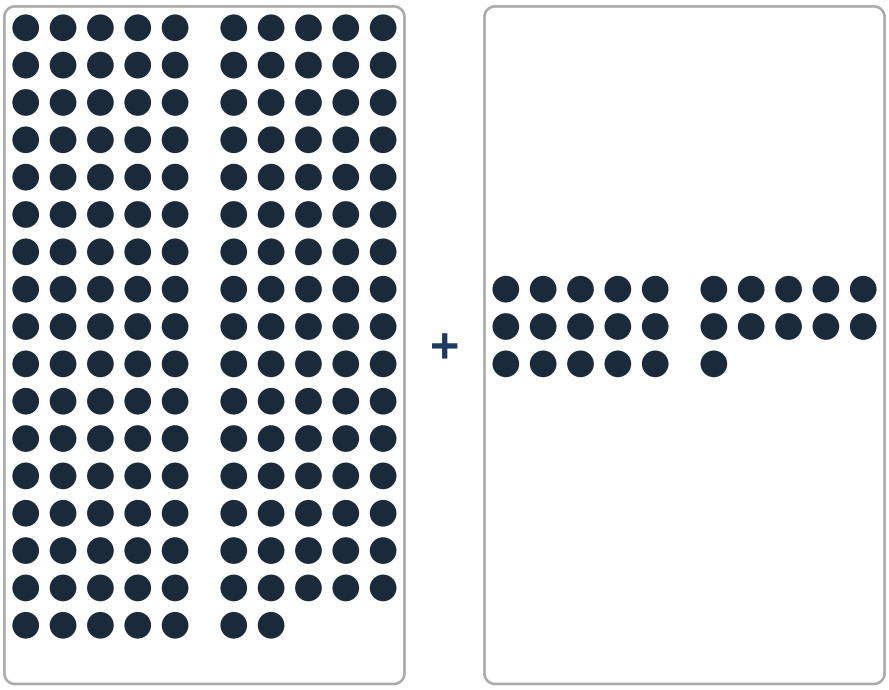

A) 193

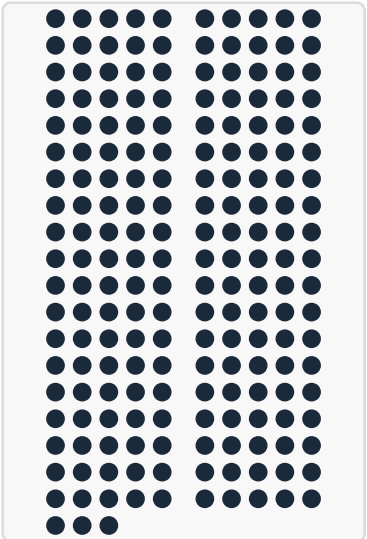

B) 196

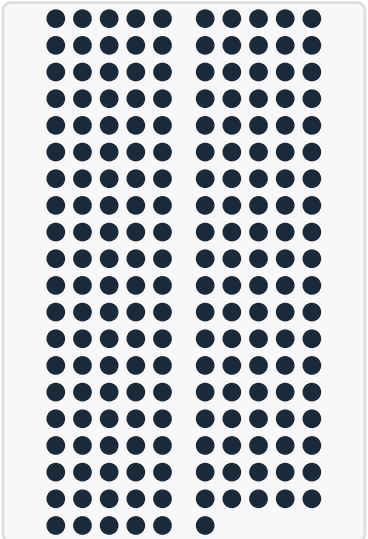

C) 191

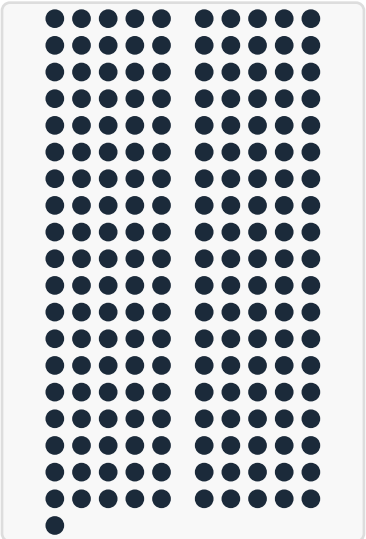

Add 1-200 — No. 7

Name: _____

6 **50 + 129 = ?**

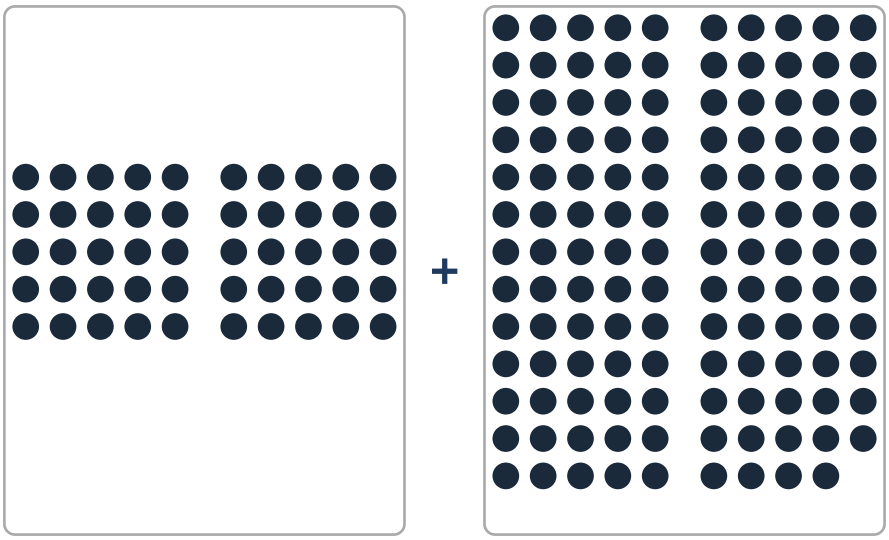

A) 179

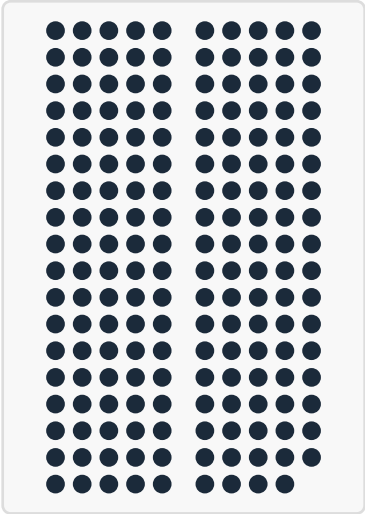

B) 180

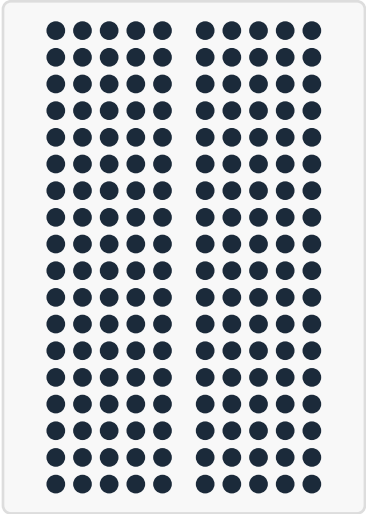

C) 181

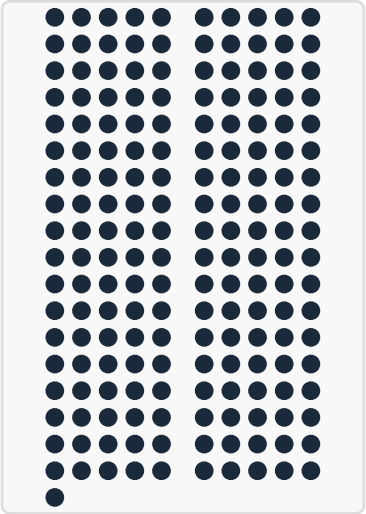

Add 1-200 — No. 7

Name: _____

7 **194 + 120 = ?**

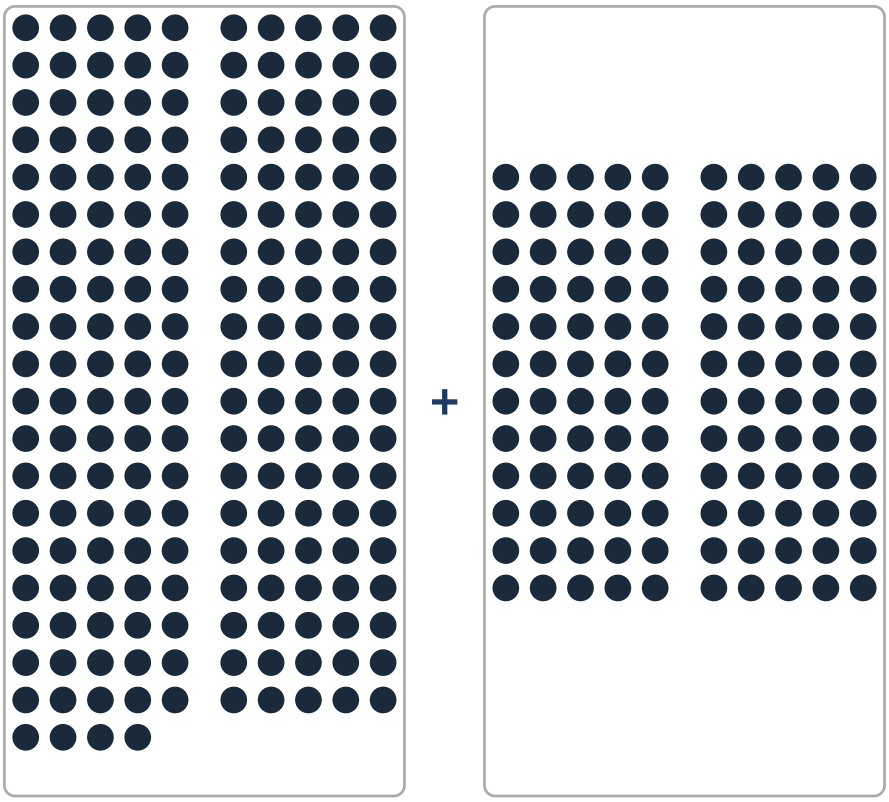

A) 311

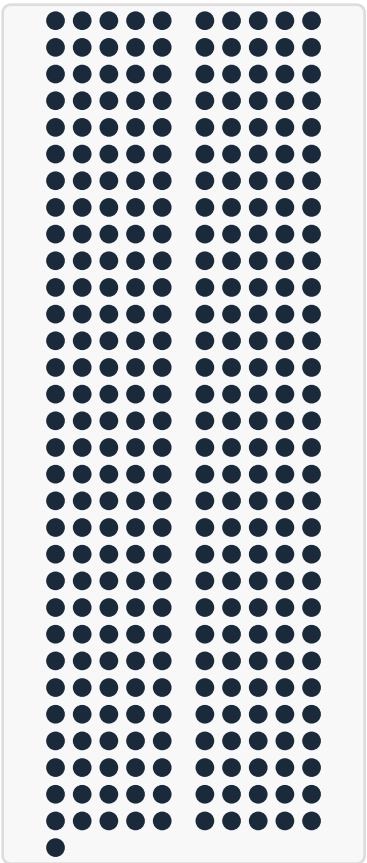

B) 314

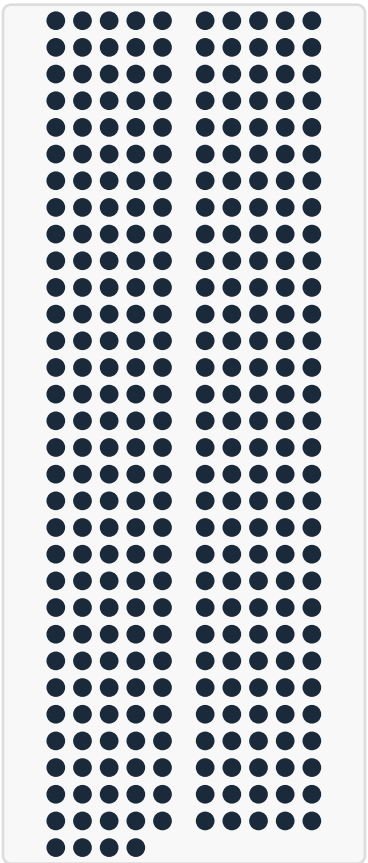

C) 317

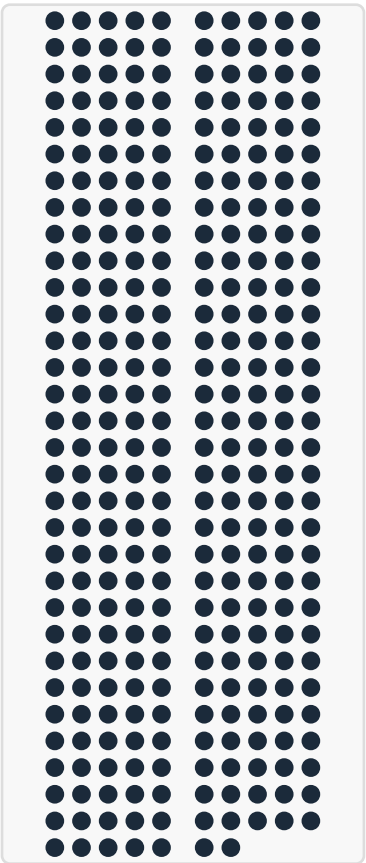

Add 1-200 — No. 7

Name: _____

8 **16 + 137 = ?**

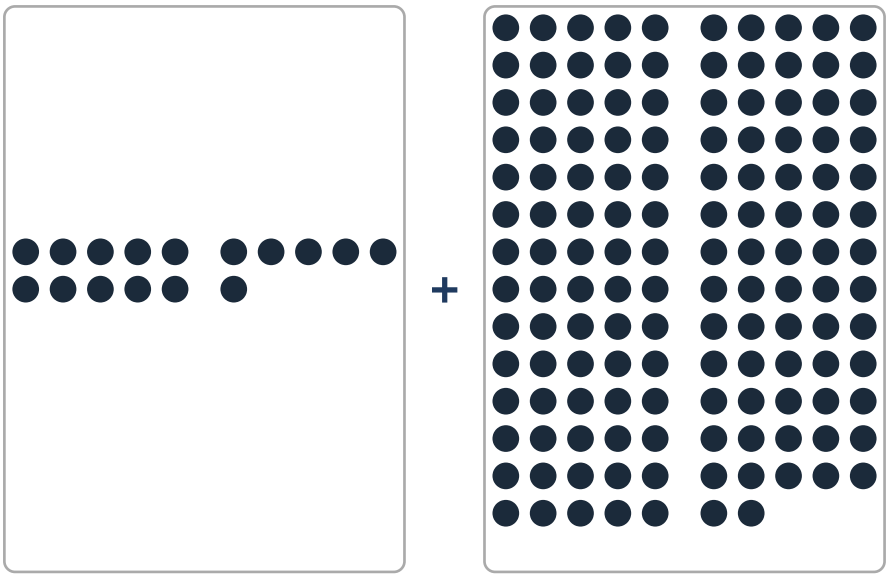

A) 150

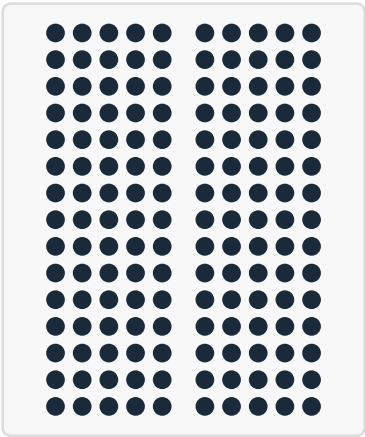

B) 153

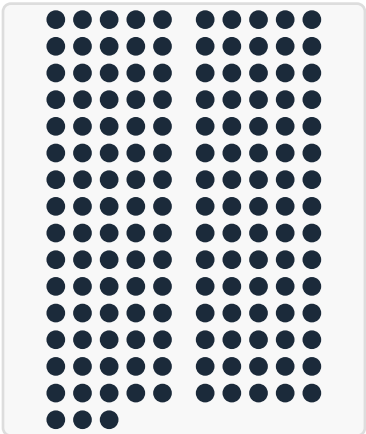

C) 151

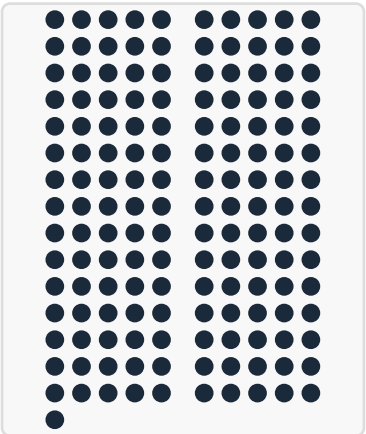

Add 1-200 — No. 7

Name: _____

9 **160 + 88 = ?**

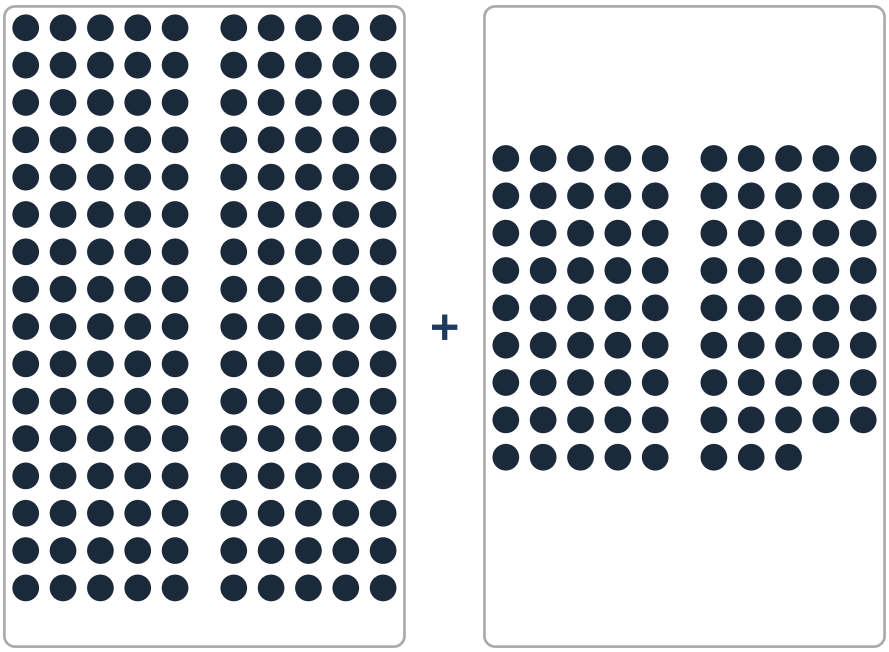

A) 251

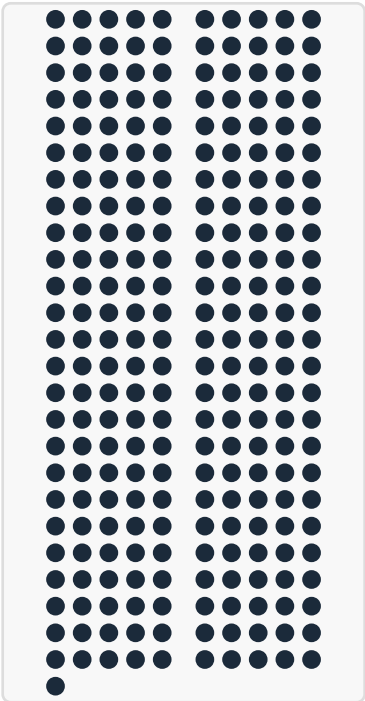

B) 248

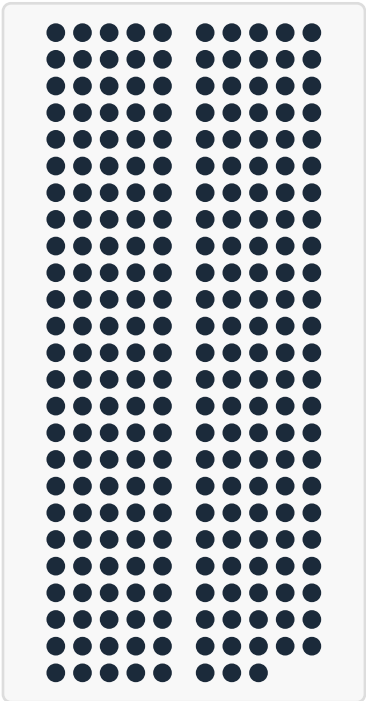

C) 246

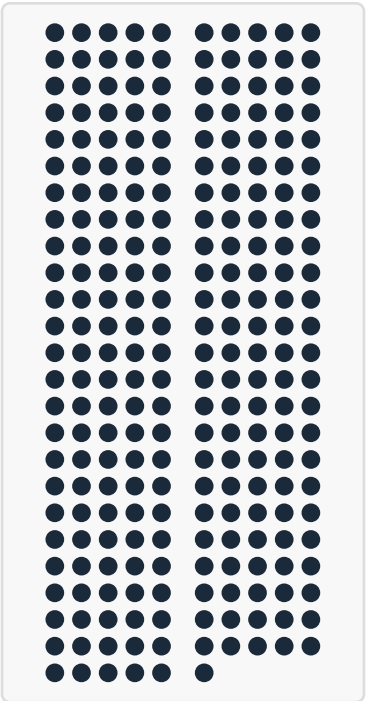

Add 1-200 — No. 7

Name: _____

10 **196 + 68 = ?**

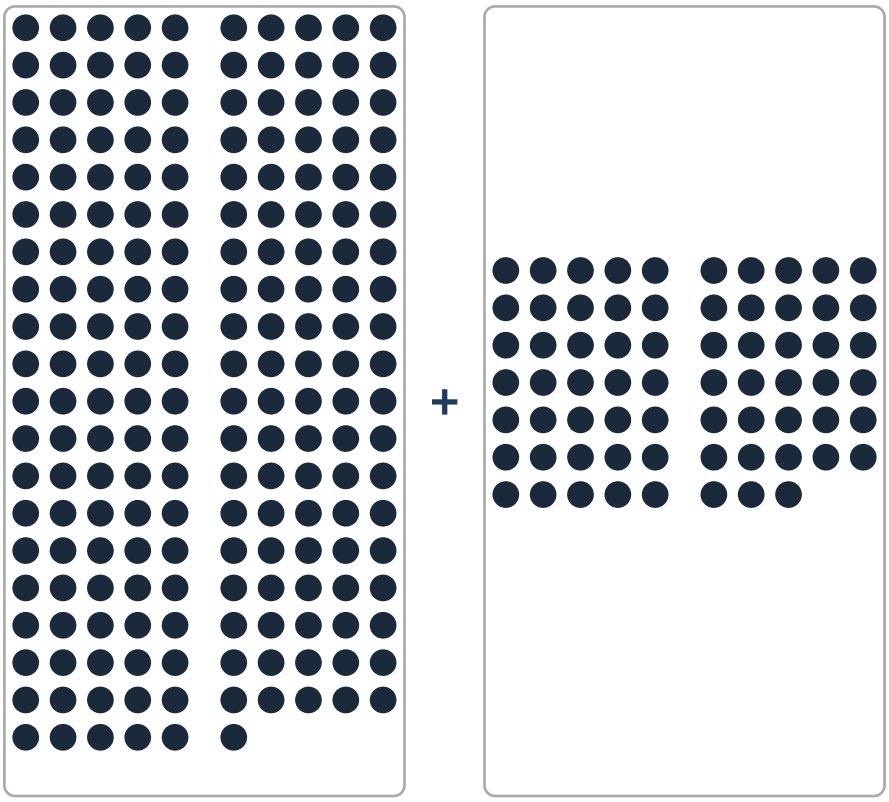

A) 262

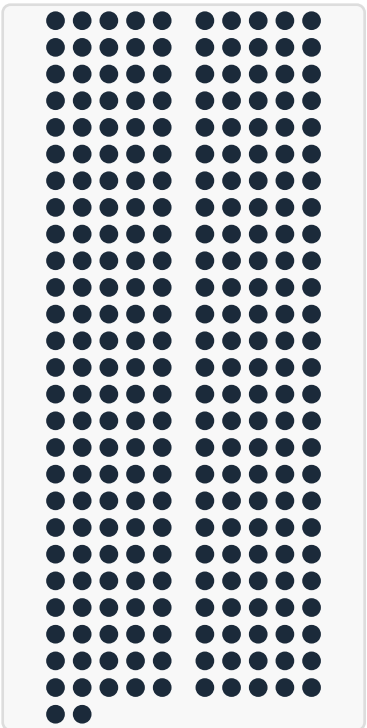

B) 263

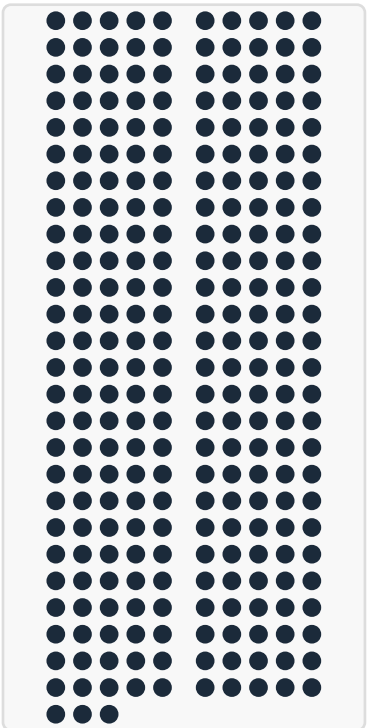

C) 264

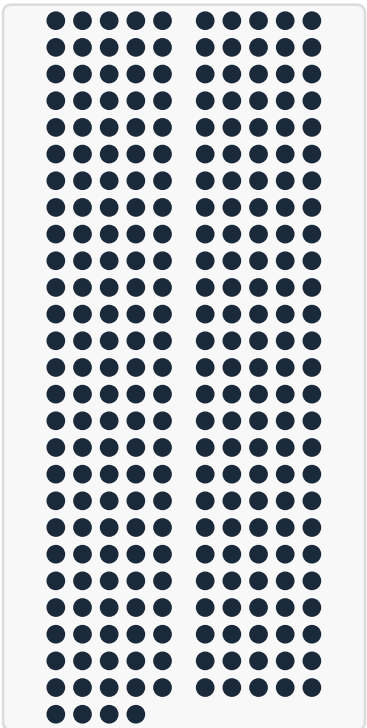

Add 1-200 — No. 7

Name: _____

11 **35 + 88 = ?**

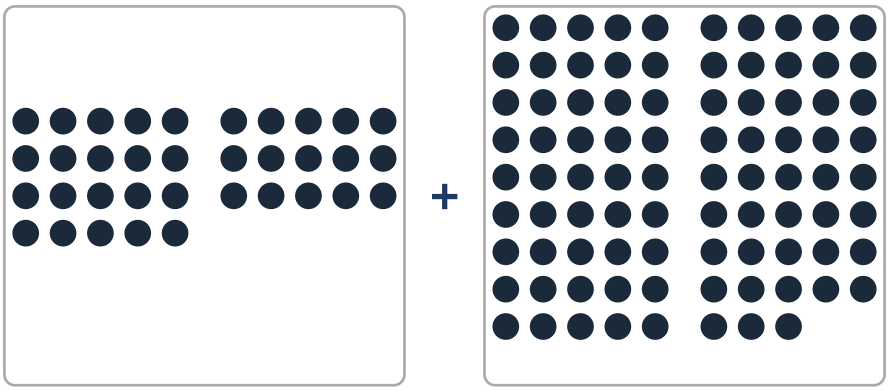

A) 122

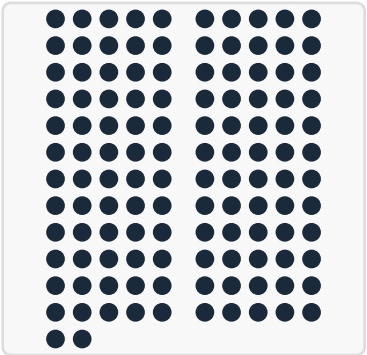

B) 123

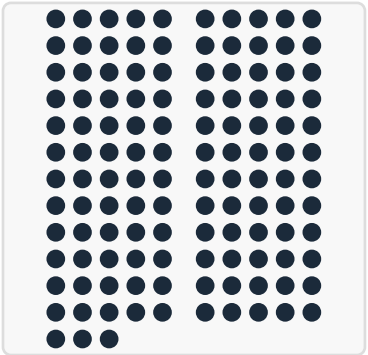

C) 124

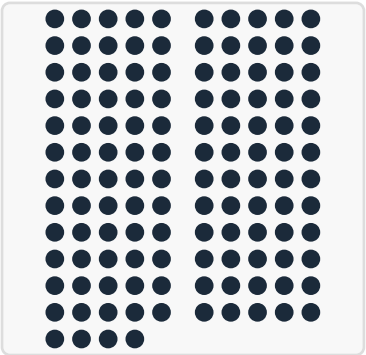

Add 1-200 — No. 7

Name: _____

12 **32 + 155 = ?**

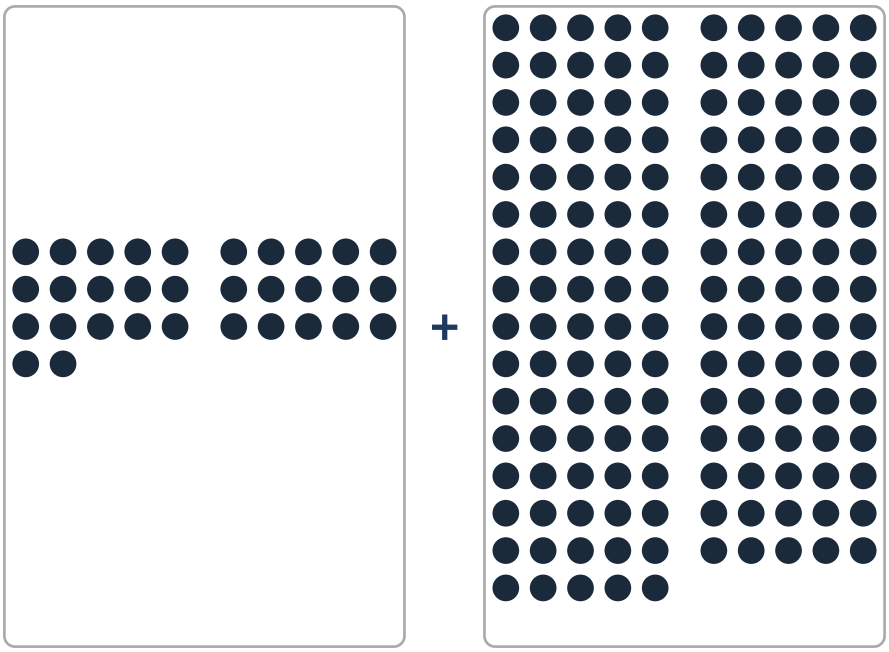

A) 185

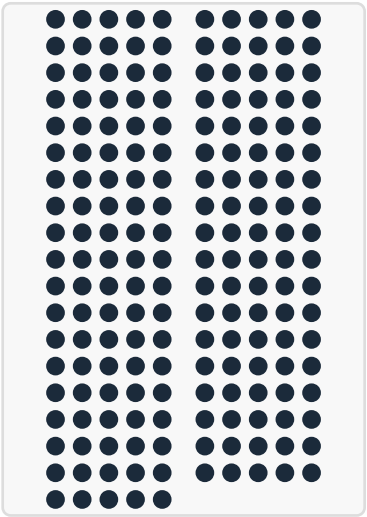

B) 186

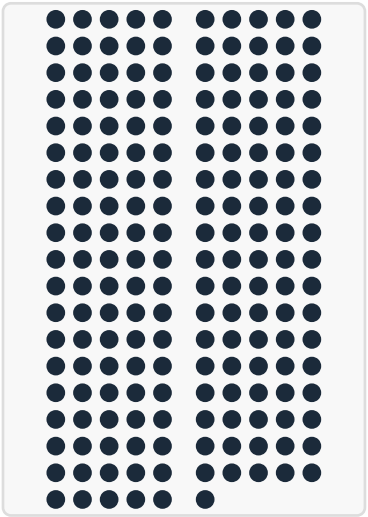

C) 187

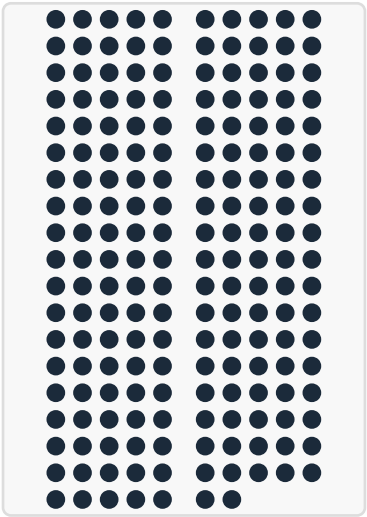

End of Add 1-200 — No. 7

Add 1-200 — No. 7 - Answer Key

1. A) 86	2. A) 91	3. B) 191	4. C) 196
5. A) 193	6. A) 179	7. B) 314	8. B) 153
9. B) 248	10. C) 264	11. B) 123	12. C) 187

Add 1-200

No. 8

12 Questions

Operations: Addition

Range: 1-200

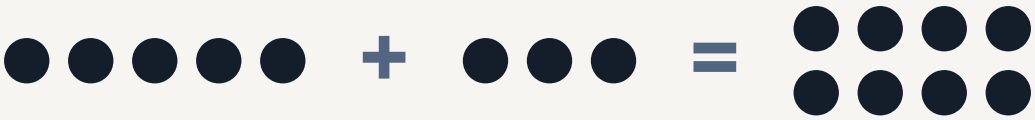

Supporting Differentiated Learning in Numeracy

Structured practice that supports skill development, growth, and confidence.

[1] *Based on research into differentiated instruction and numeracy progression.*

Add 1-200 — No. 8

Name: _____

1 **45 + 127 = ?**

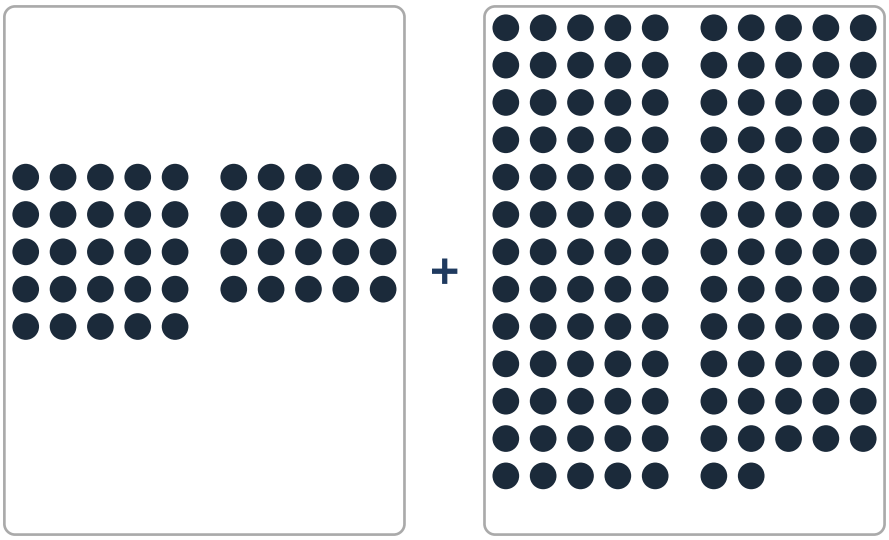

A) 172

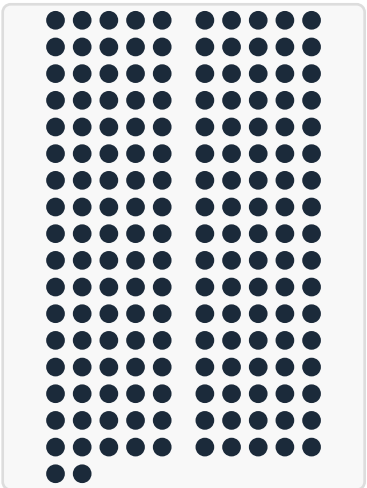

B) 174

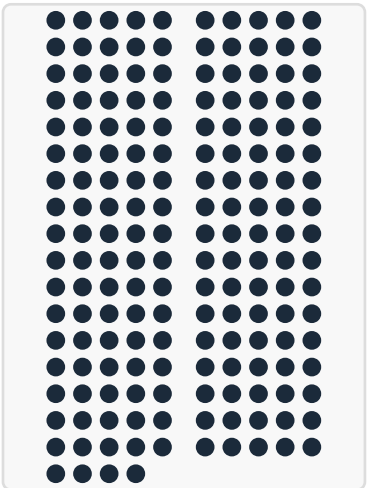

C) 173

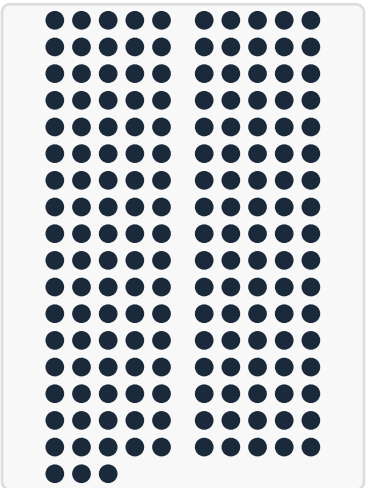

Add 1-200 — No. 8

Name: _____

2 **170 + 94 = ?**

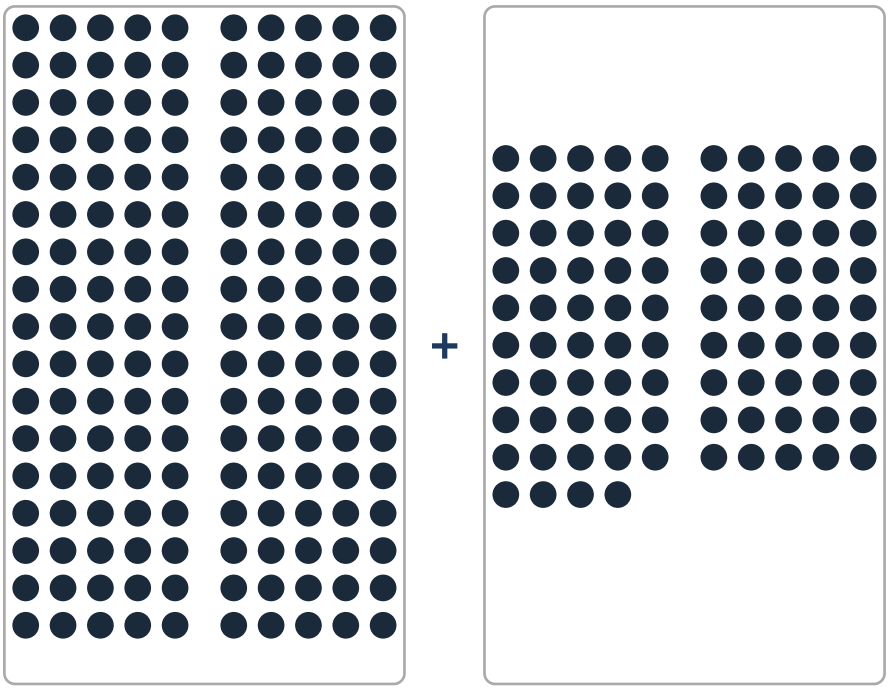

A) 261

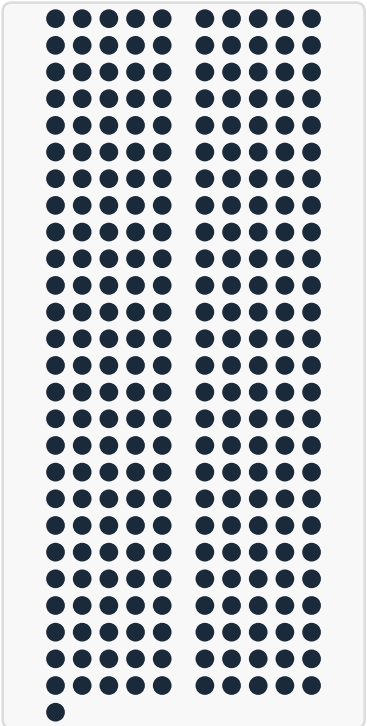

B) 265

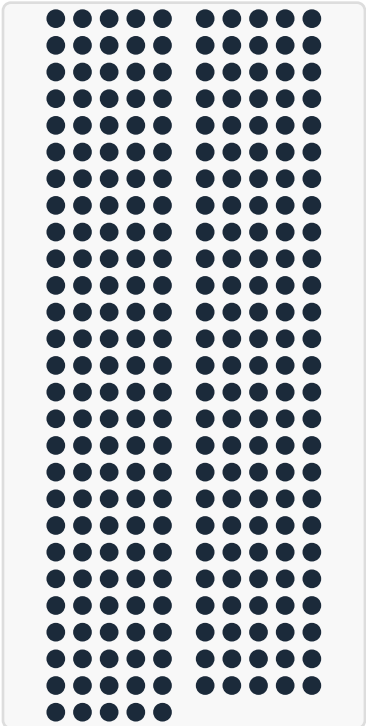

C) 264

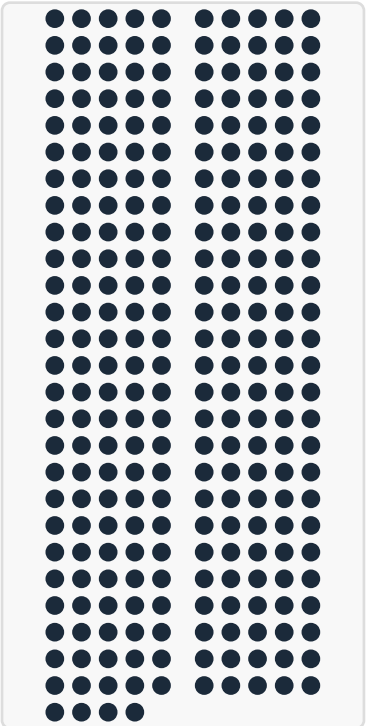

Add 1-200 — No. 8

Name: _____

3 **172 + 198 = ?**

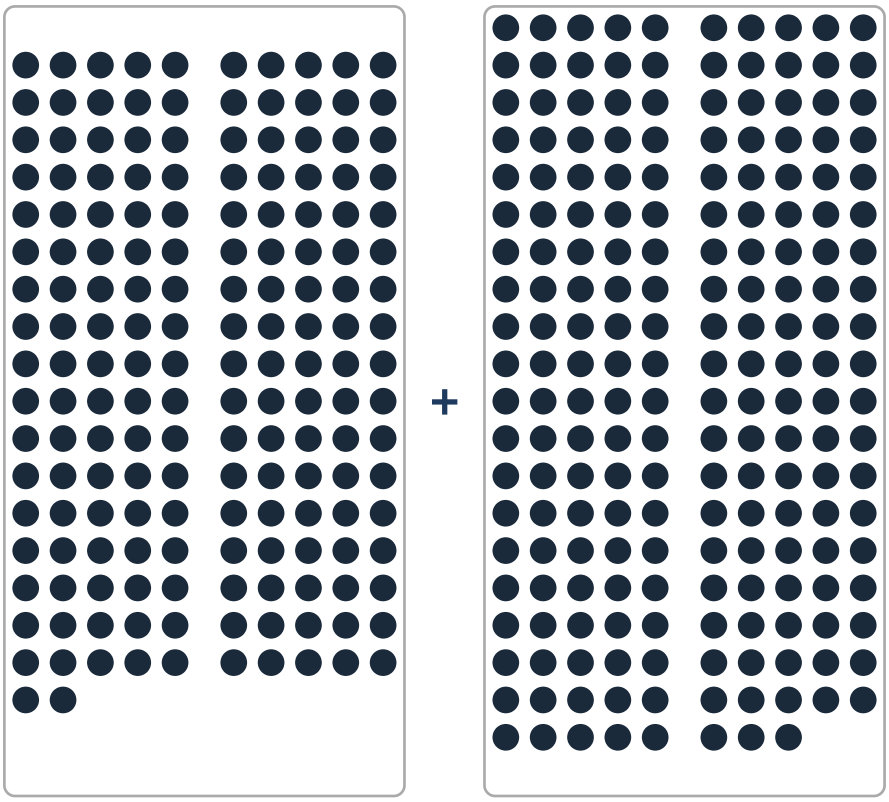

A) 369

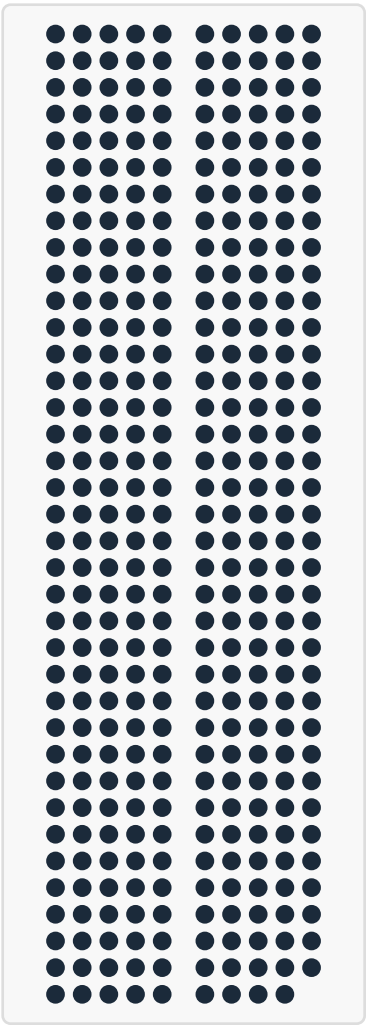

B) 371

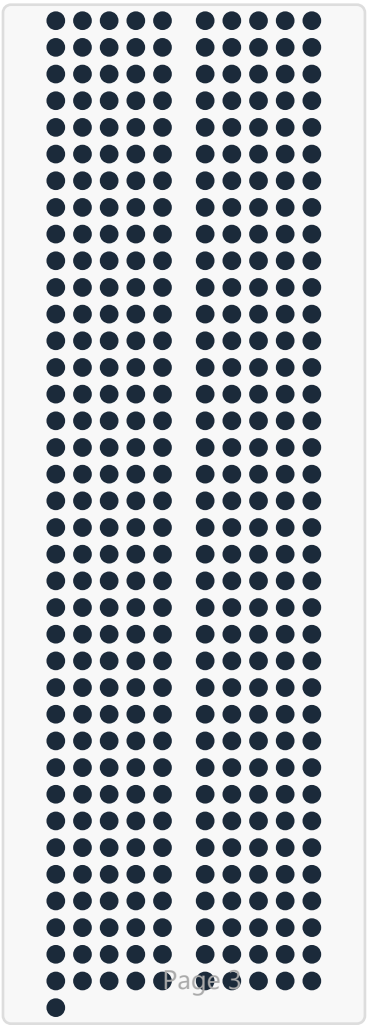

C) 370

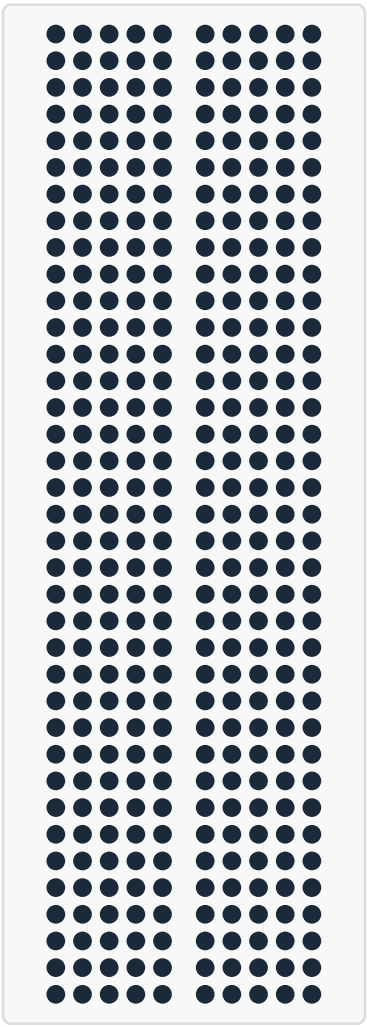

Add 1-200 — No. 8

Name: _____

4 **57 + 90 = ?**

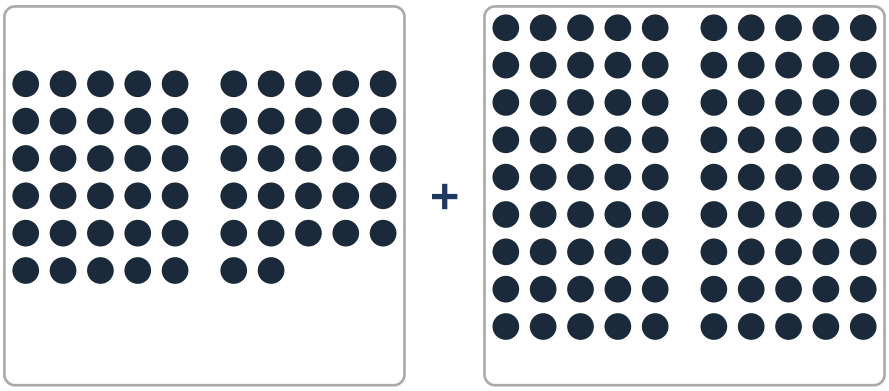

A) 150

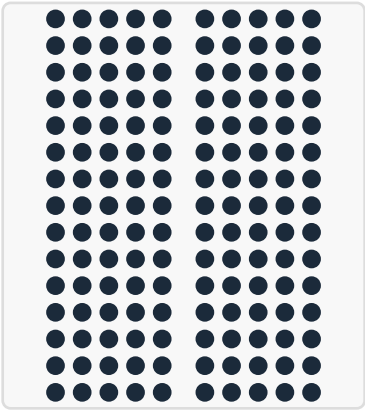

B) 147

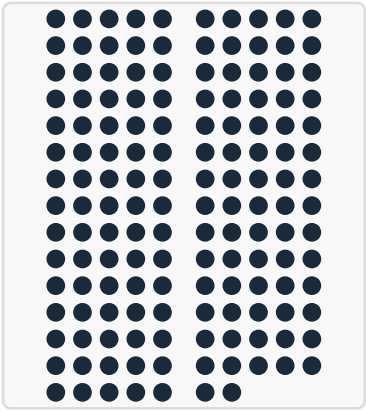

C) 146

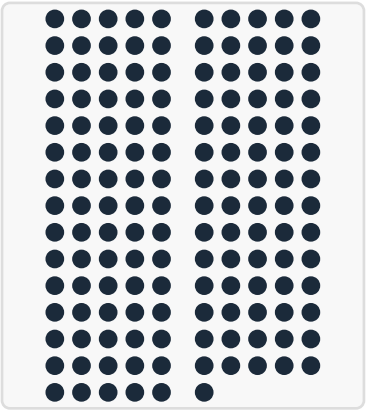

Add 1-200 — No. 8

Name: _____

5 **196 + 67 = ?**

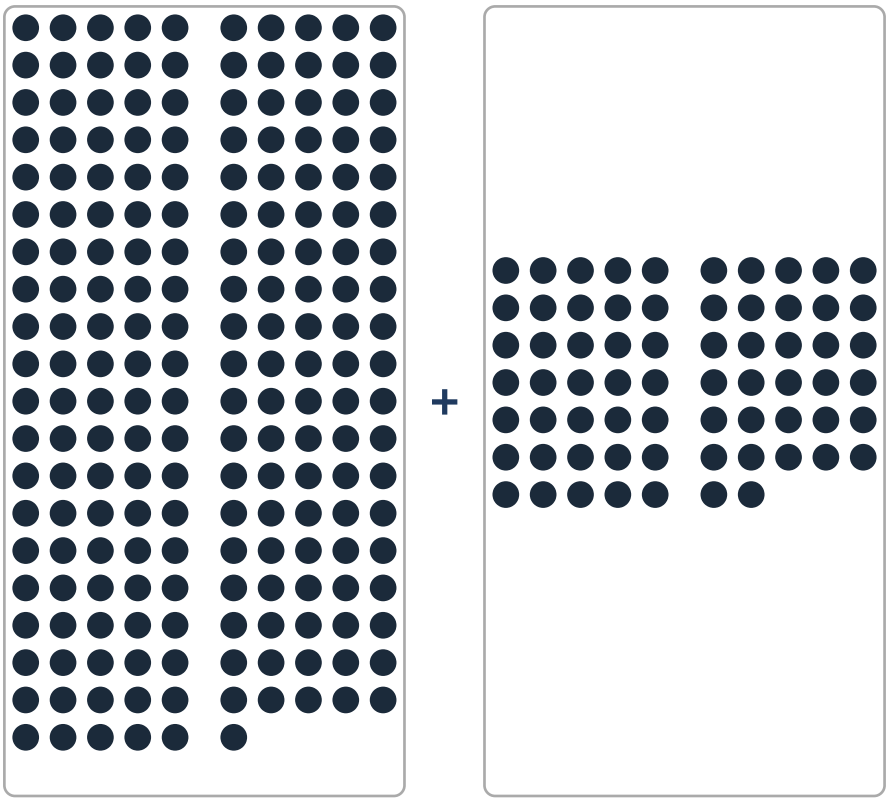

A) 260

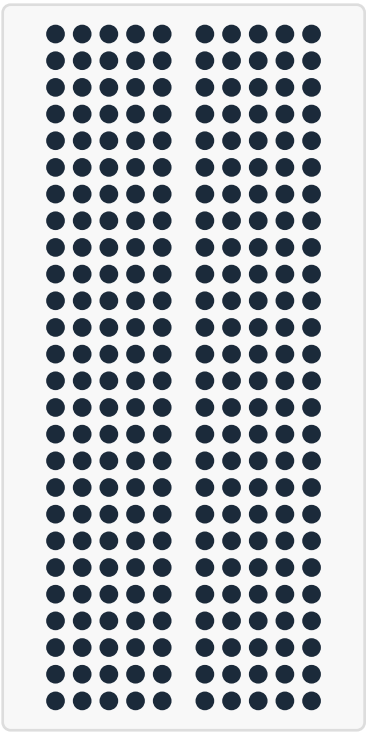

B) 263

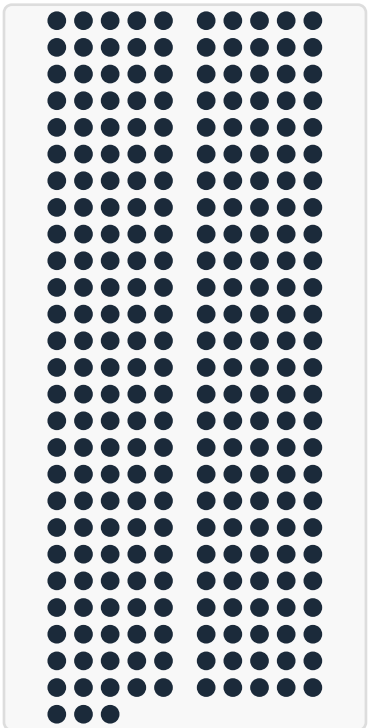

C) 261

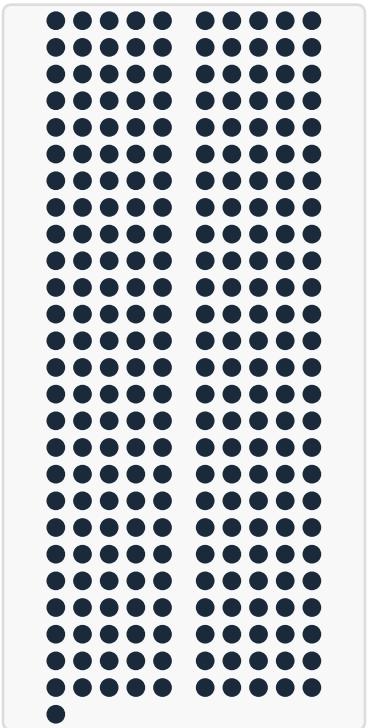

Add 1-200 — No. 8

Name: _____

6 **113 + 191 = ?**

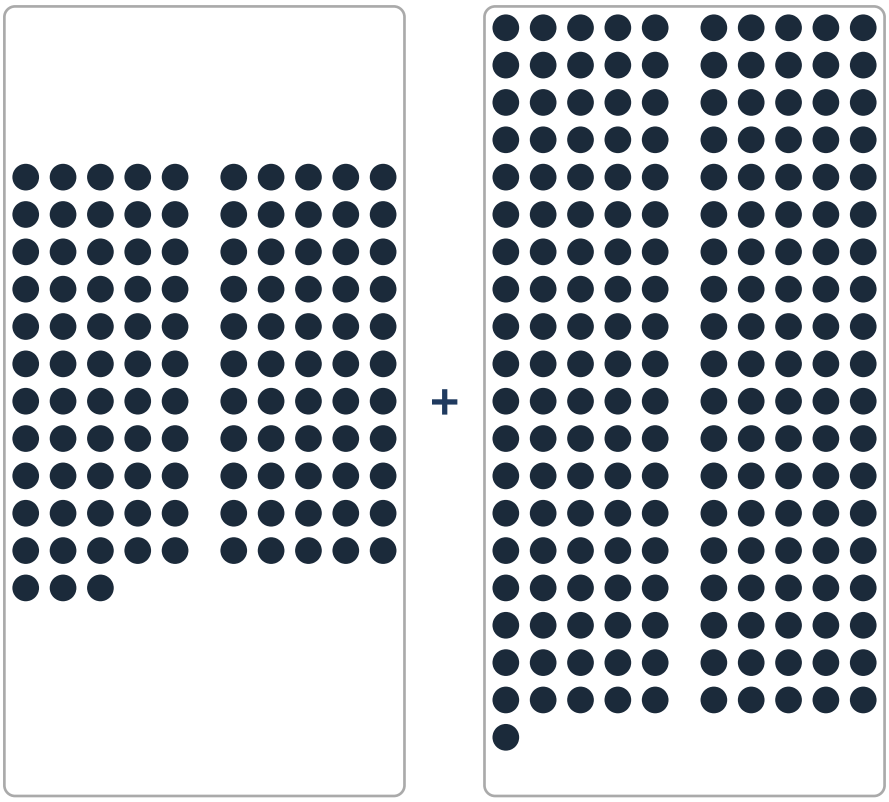

A) 305

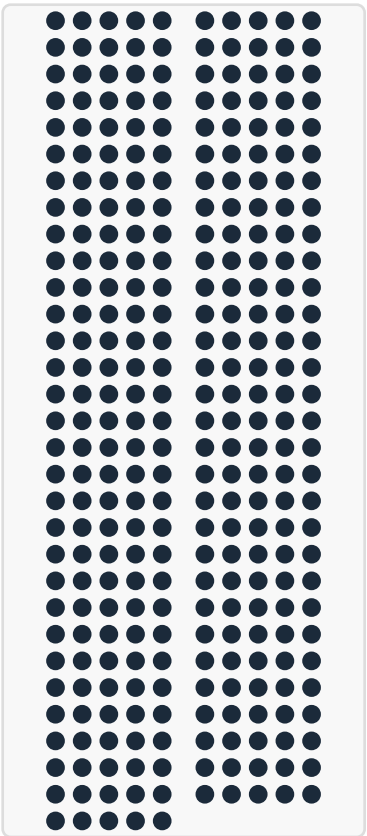

B) 304

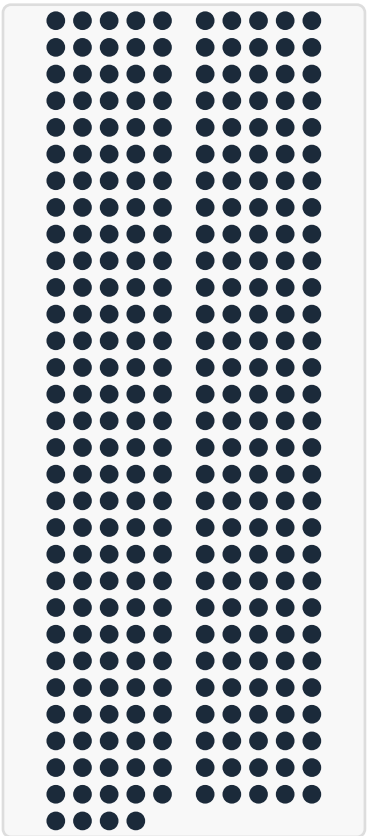

C) 307

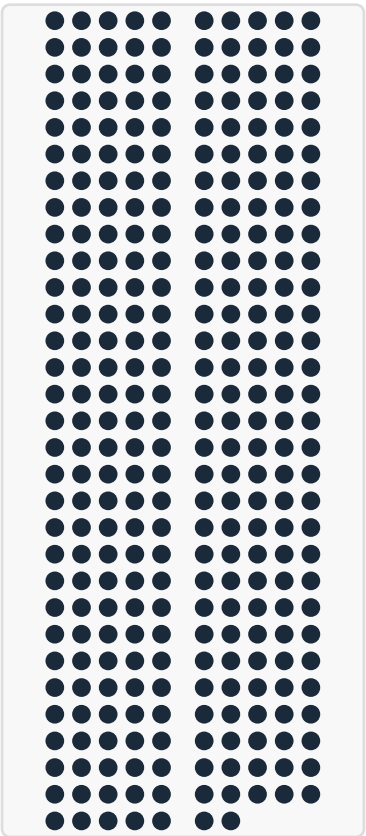

Add 1-200 — No. 8

Name: _____

7 **118 + 18 = ?**

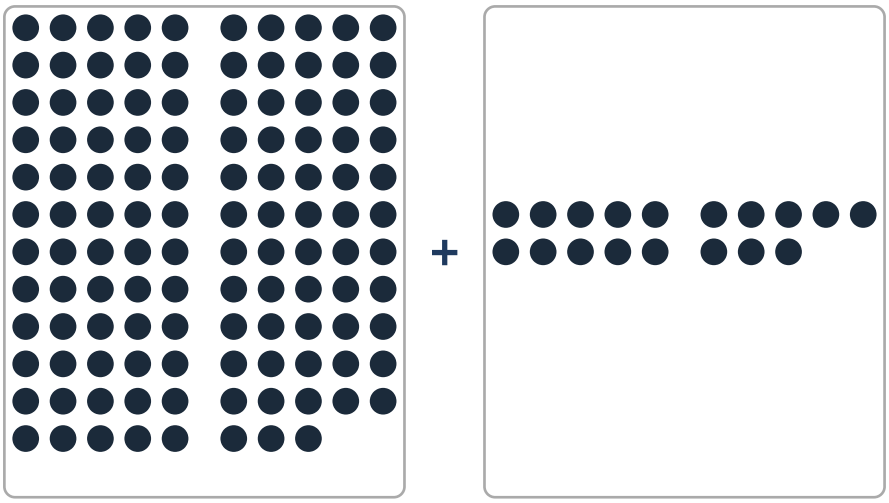

A) 136

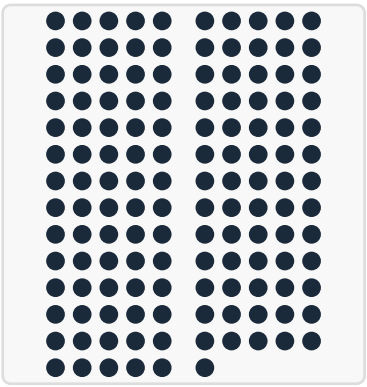

B) 133

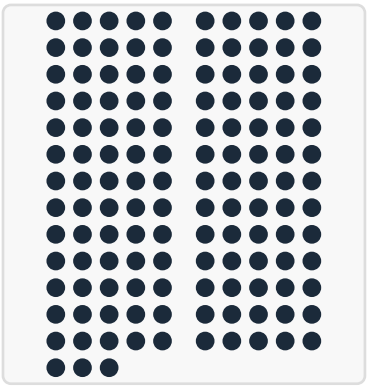

C) 135

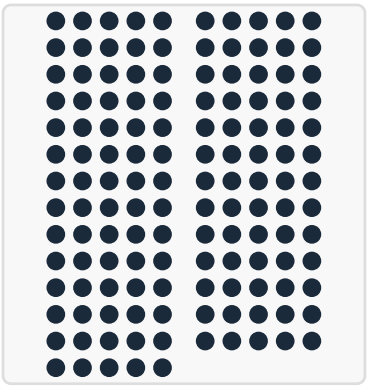

Add 1-200 — No. 8

Name: _____

8 **136 + 113 = ?**

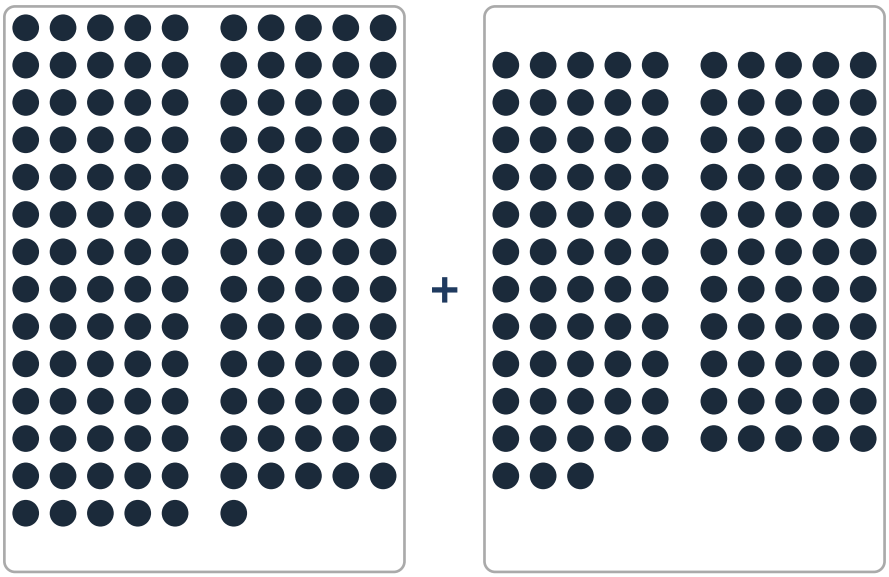

A) 247

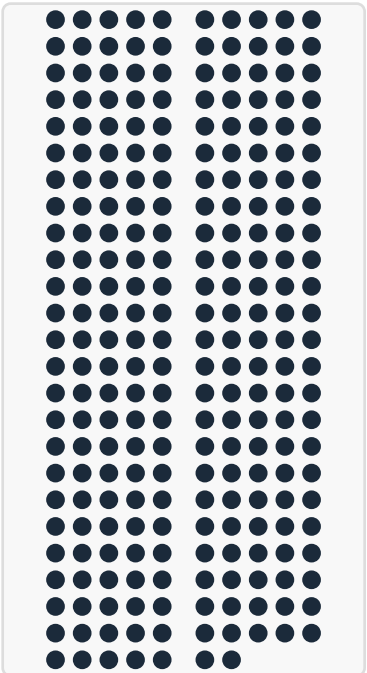

B) 250

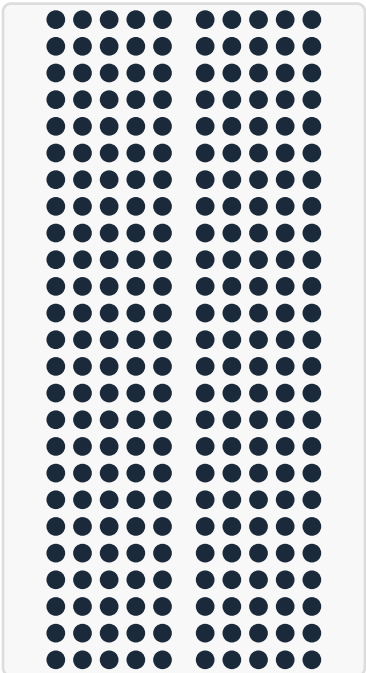

C) 249

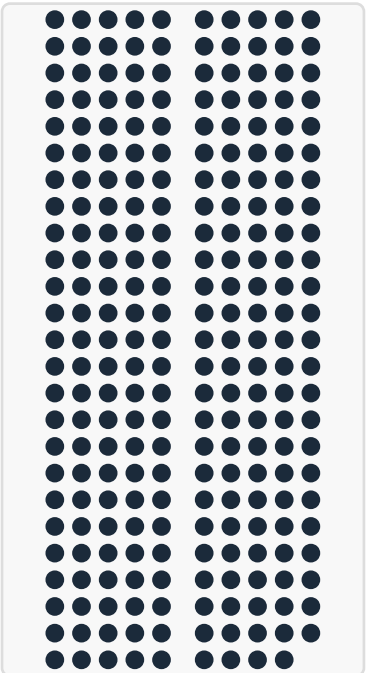

Add 1-200 — No. 8

Name: _____

9 **85 + 83 = ?**

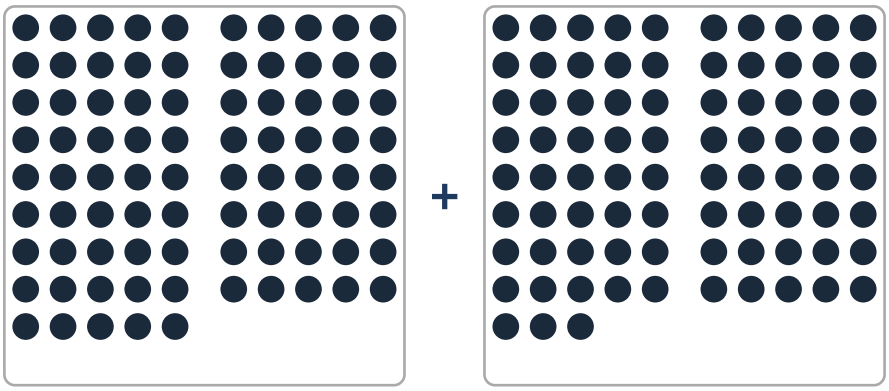

A) 165

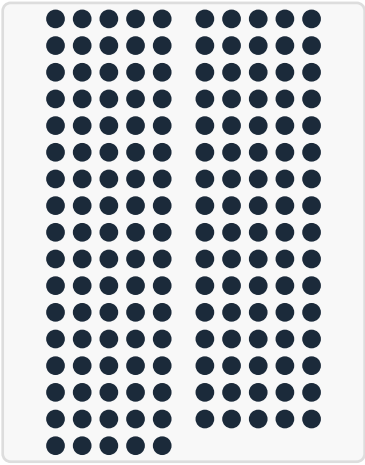

B) 169

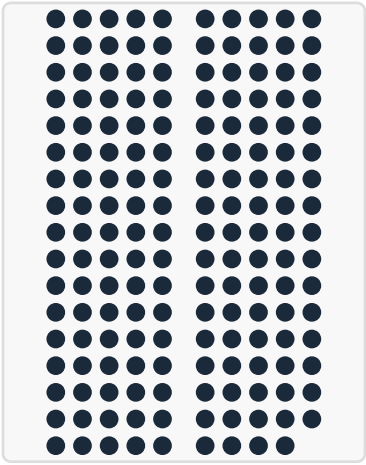

C) 168

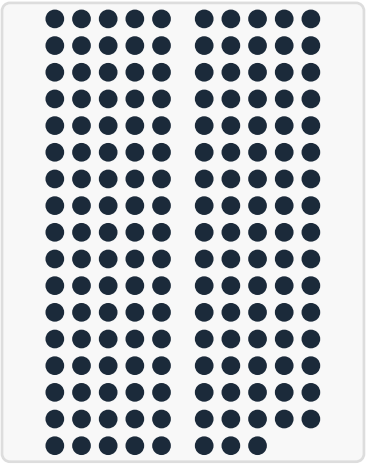

Add 1-200 — No. 8

Name: _____

10 **109 + 137 = ?**

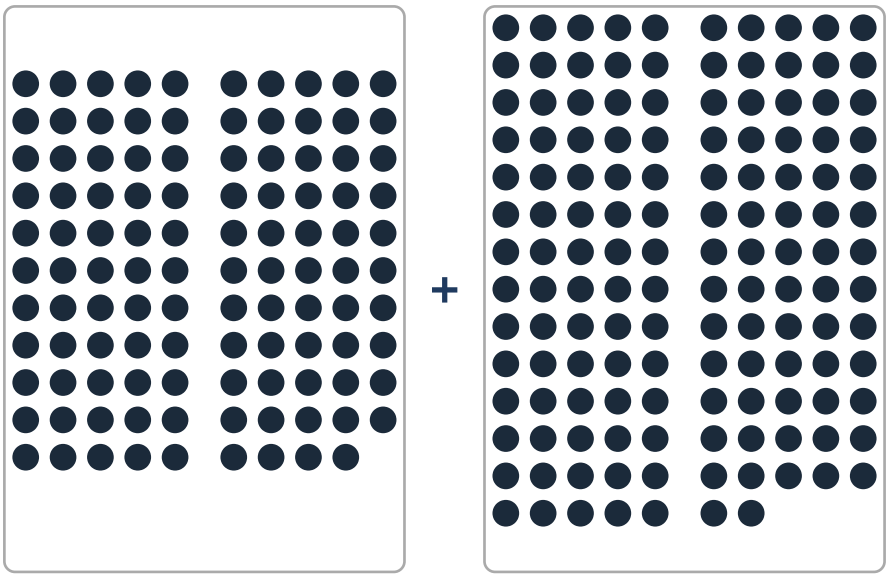

A) 246

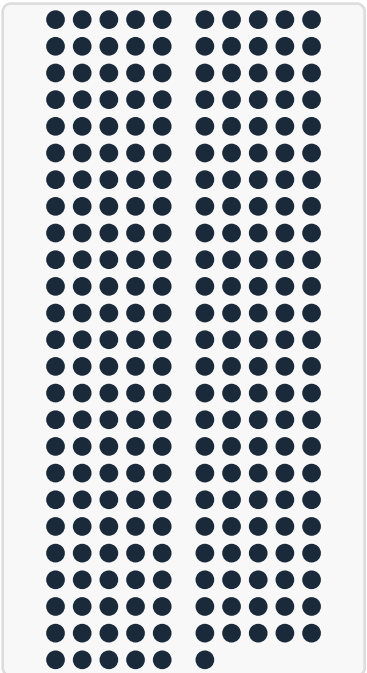

B) 248

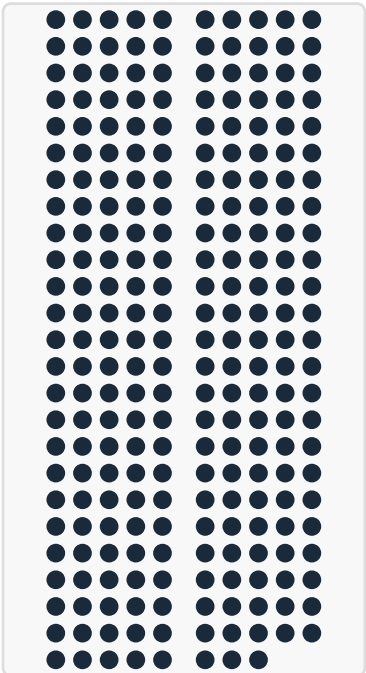

C) 243

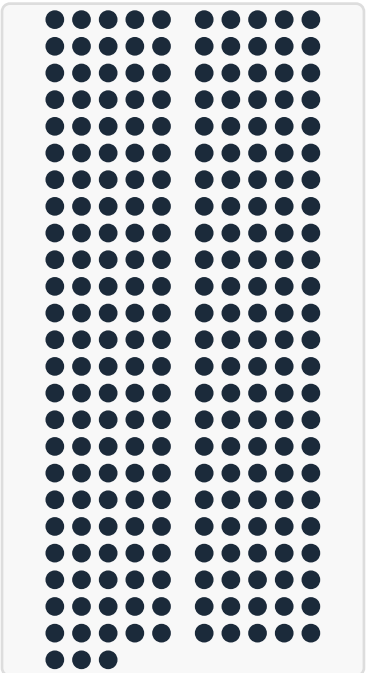

Add 1-200 — No. 8

Name: _____

11 12 + 71 = ?

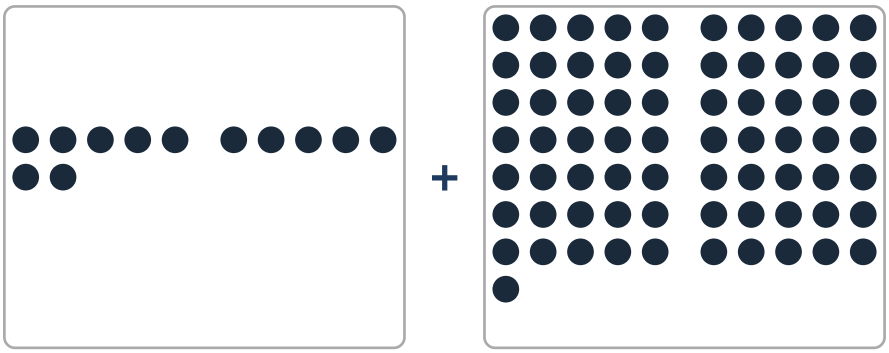

A) 84

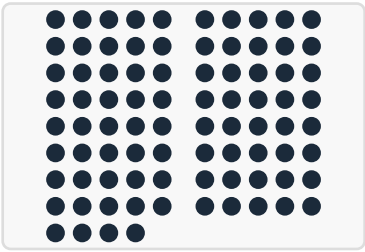

B) 85

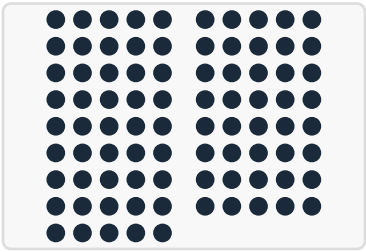

C) 83

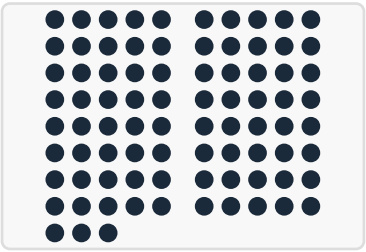

Add 1-200 — No. 8

Name: _____

12 **141 + 159 = ?**

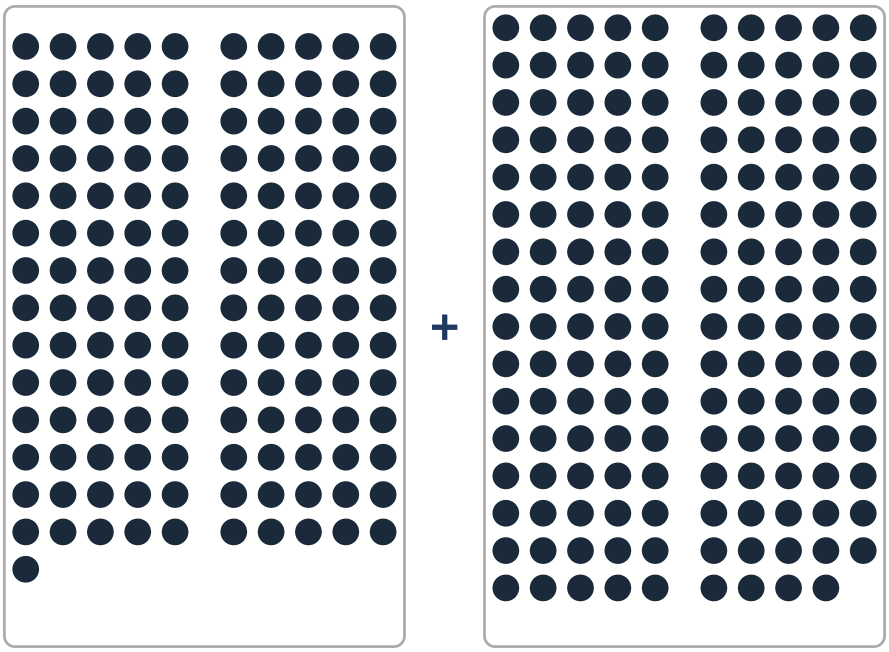

A) 300

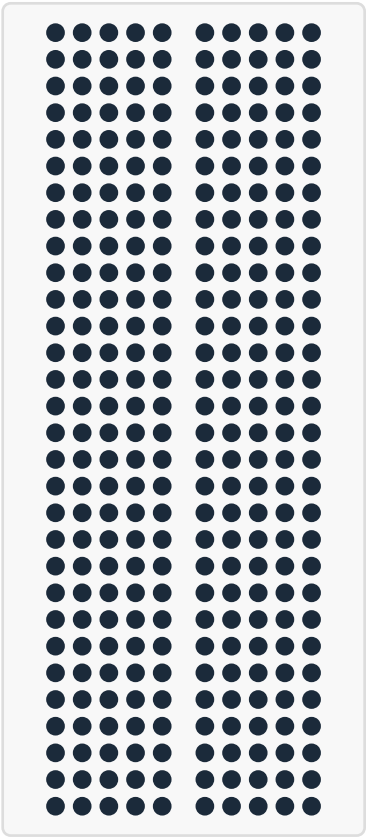

B) 301

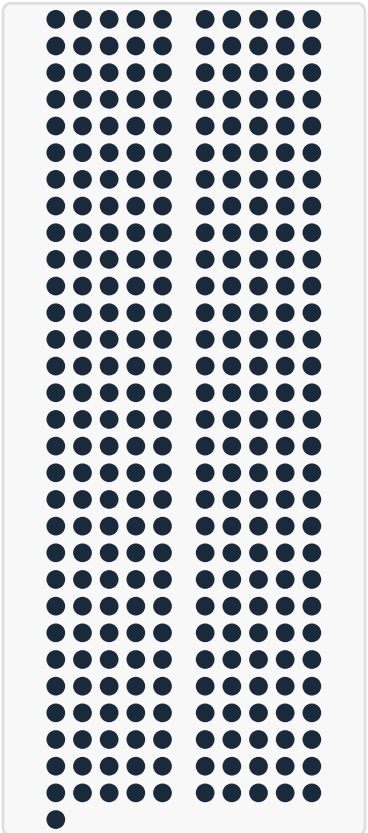

C) 303

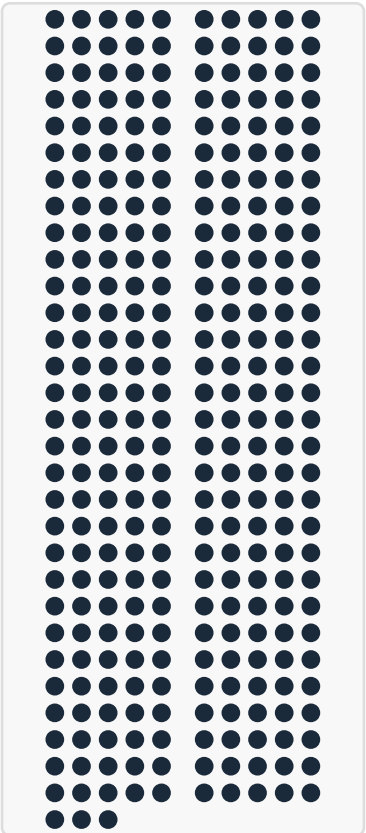

End of Add 1-200 — No. 8

Add 1-200 — No. 8 - Answer Key

1. A) 172	2. C) 264	3. C) 370	4. B) 147
5. B) 263	6. B) 304	7. A) 136	8. C) 249
9. C) 168	10. A) 246	11. C) 83	12. A) 300

Add 1-200

No. 9

12 Questions

Operations: Addition

Range: 1-200

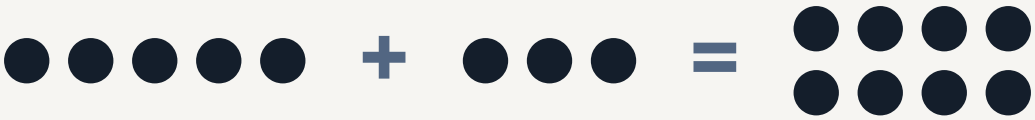

Supporting Differentiated Learning in Numeracy

Structured practice that supports skill development, growth, and confidence.

[1] *Based on research into differentiated instruction and numeracy progression.*

Add 1-200 — No. 9

Name: _____

1 **133 + 98 = ?**

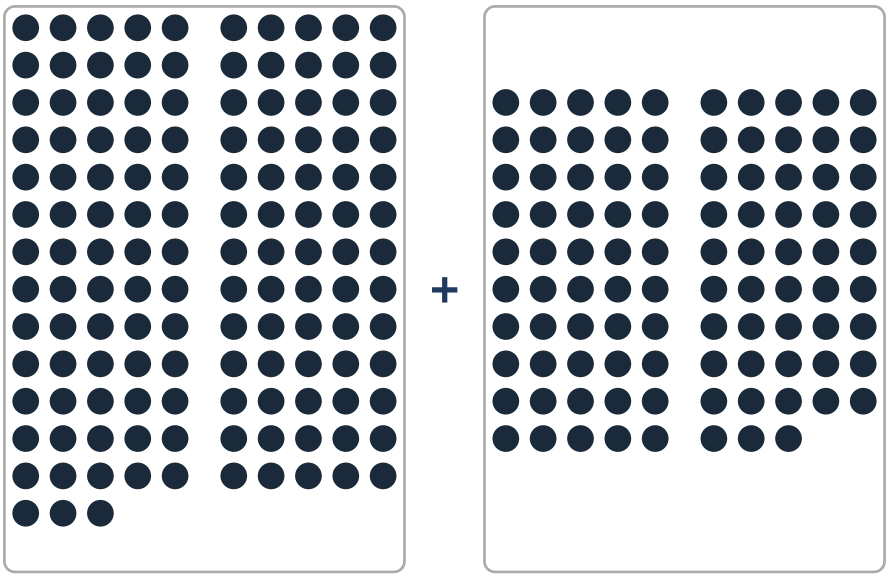

A) 228

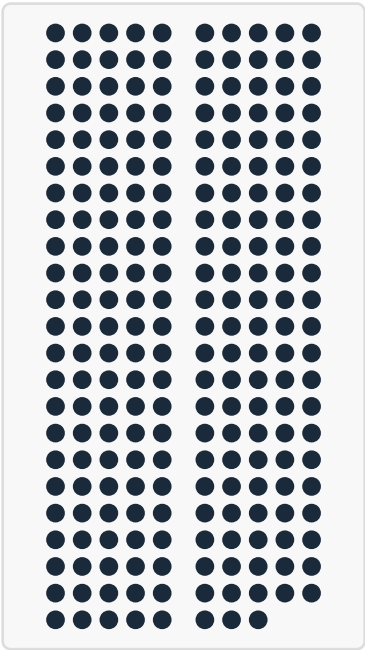

B) 233

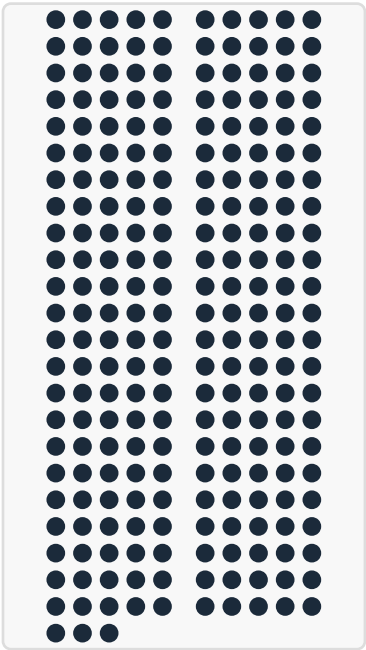

C) 231

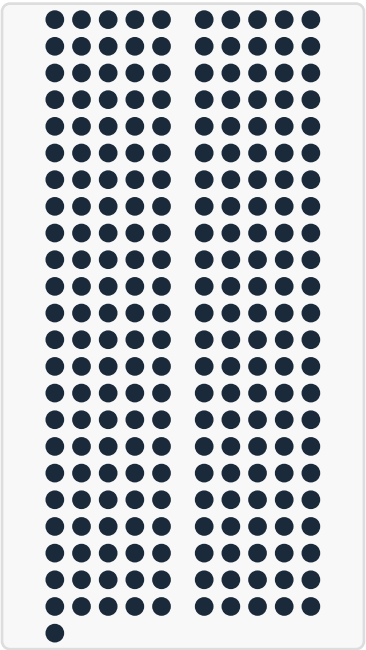

Add 1-200 — No. 9

Name: _____

2 **148 + 112 = ?**

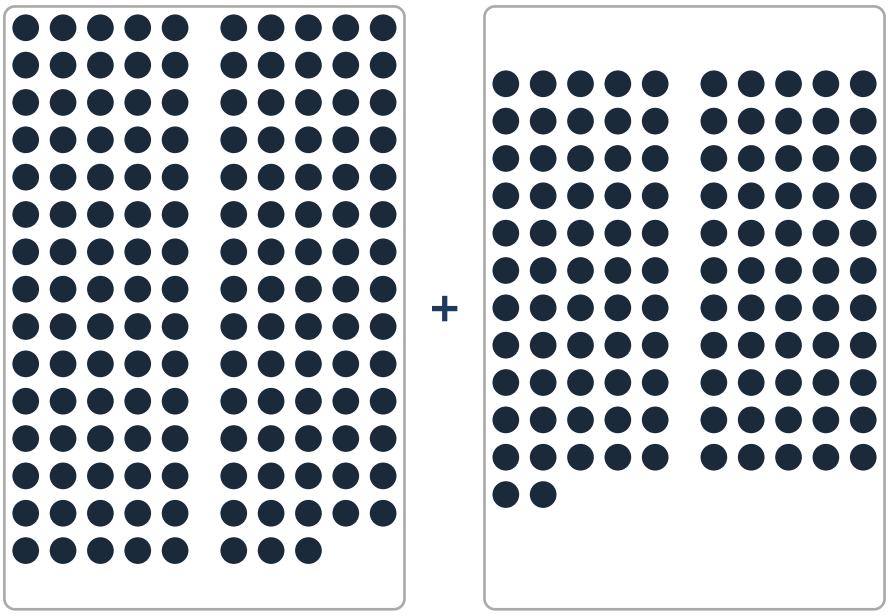

A) 261

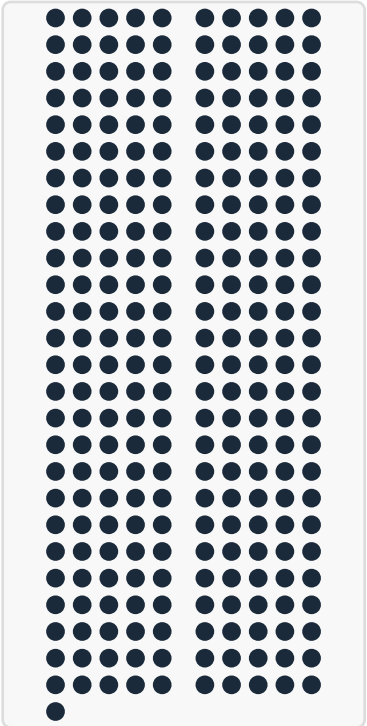

B) 260

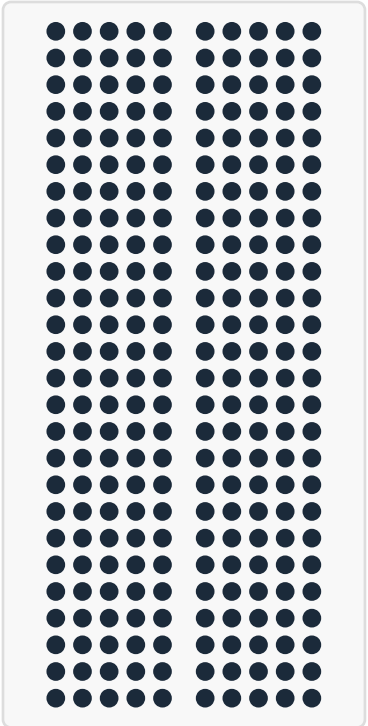

C) 257

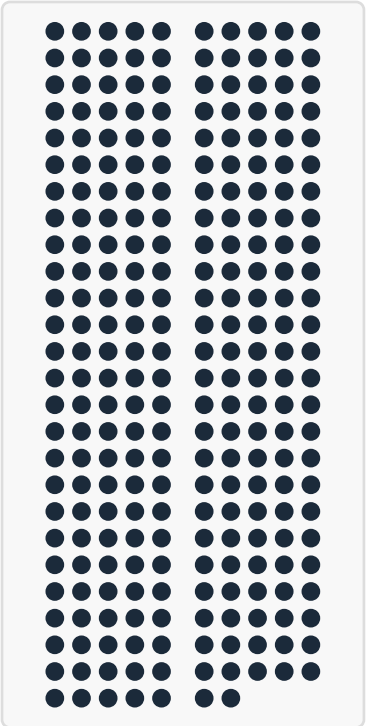

Add 1-200 — No. 9

Name: _____

3 **146 + 49 = ?**

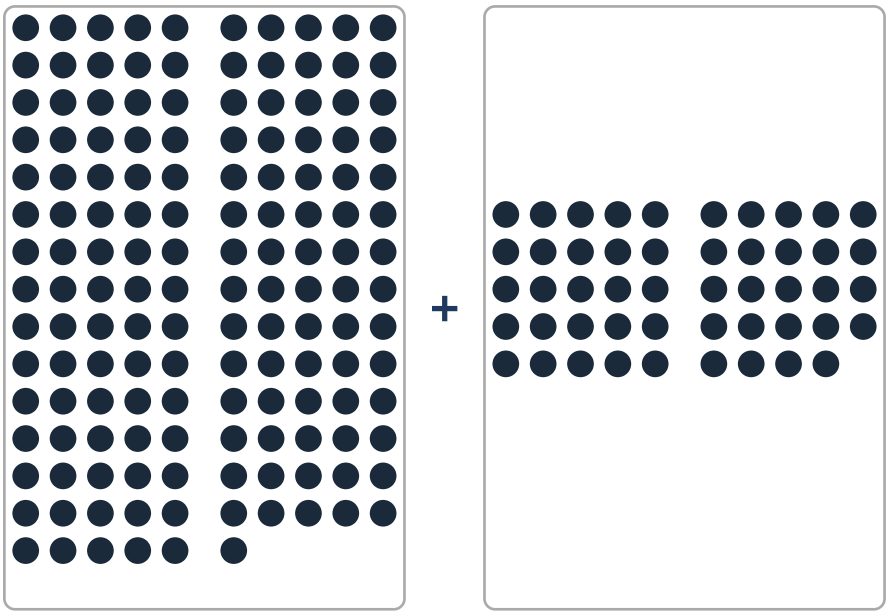

A) 197

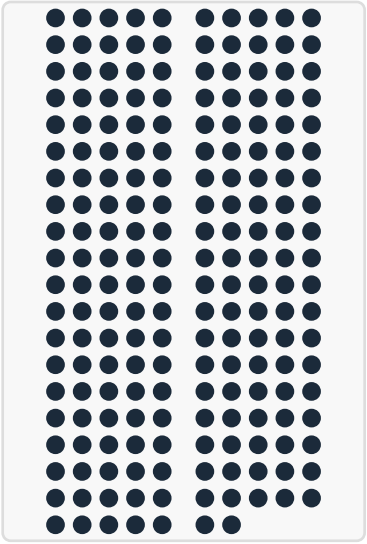

B) 192

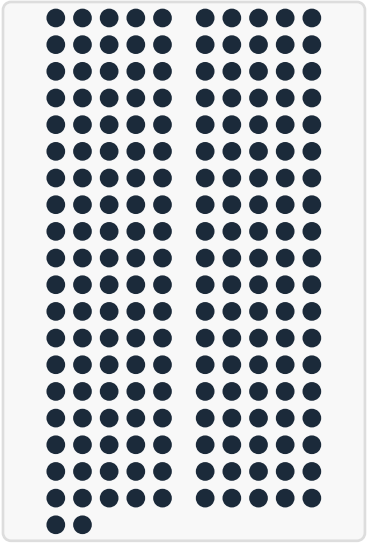

C) 195

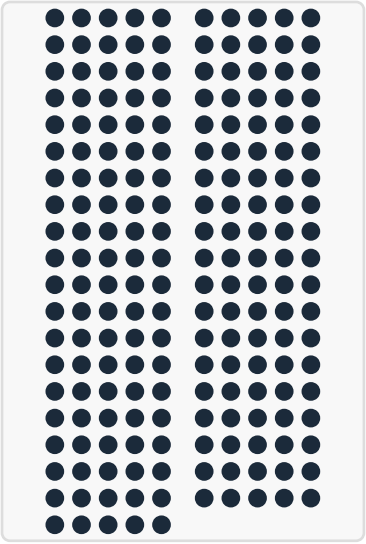

Add 1-200 — No. 9

Name: _____

4 **142 + 99 = ?**

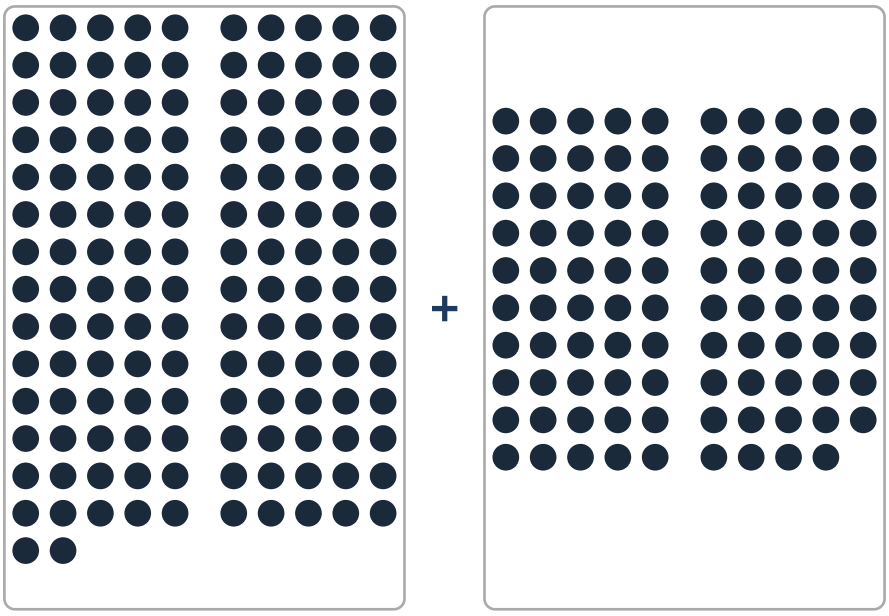

A) 241

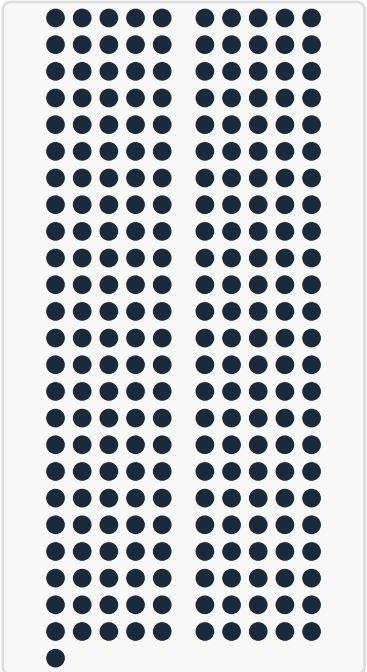

B) 243

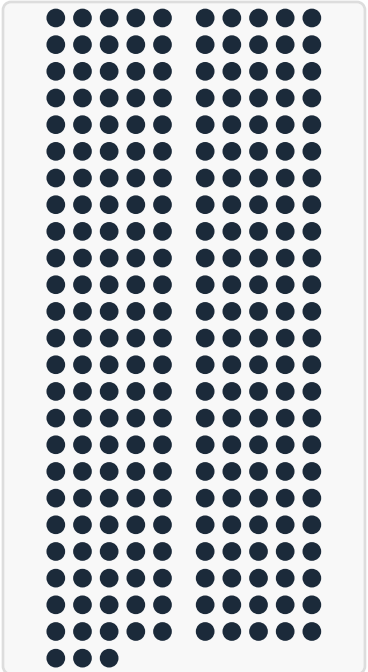

C) 239

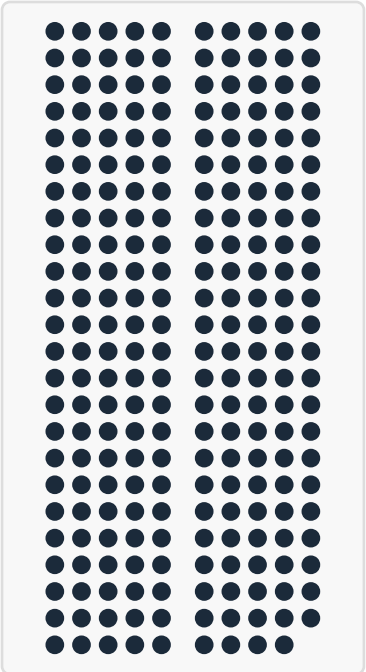

Add 1-200 — No. 9

Name: _____

5 **104 + 3 = ?**

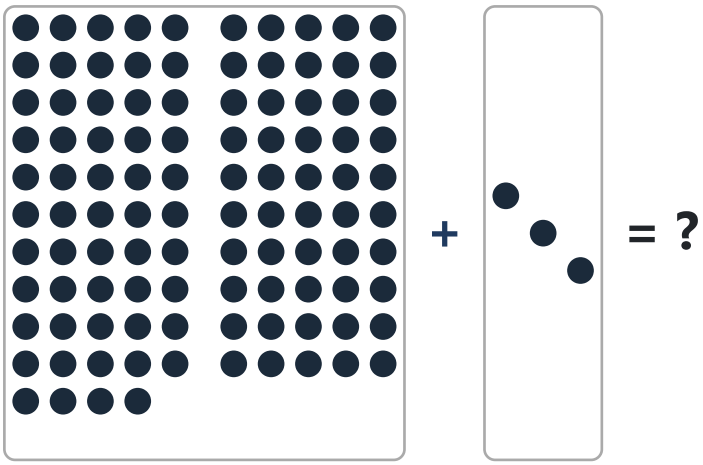

A) 110

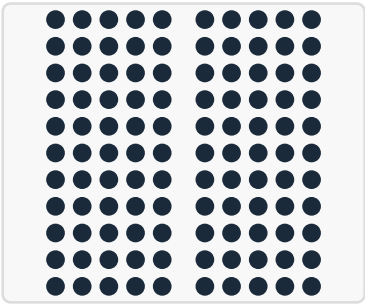

B) 105

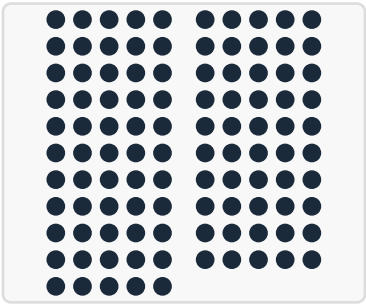

C) 107

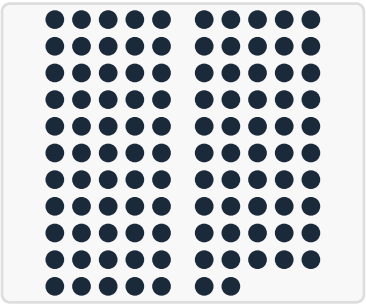

Add 1-200 — No. 9

Name: _____

6 **170 + 180 = ?**

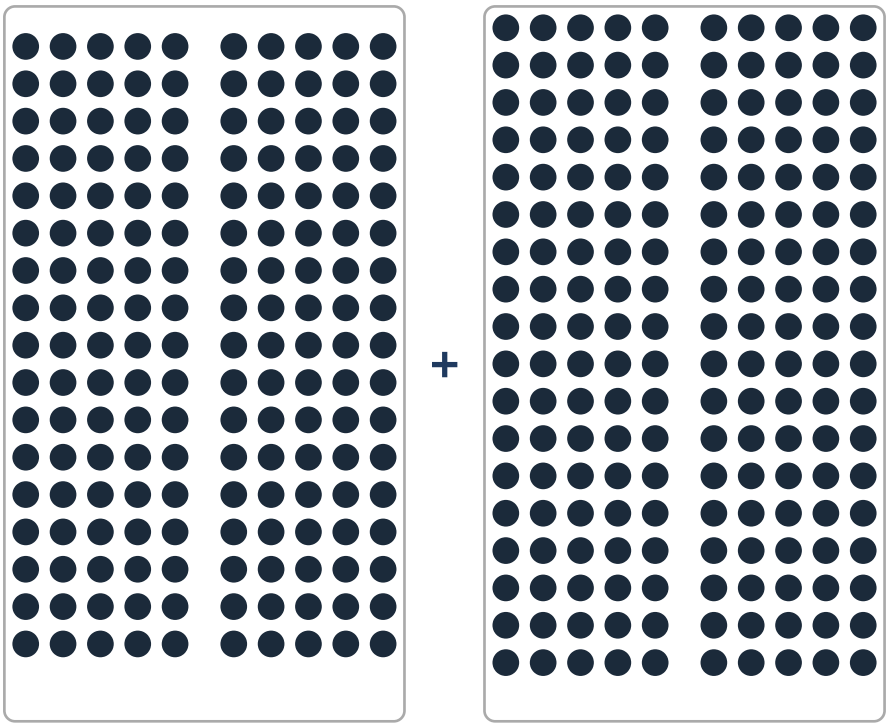

A) 351

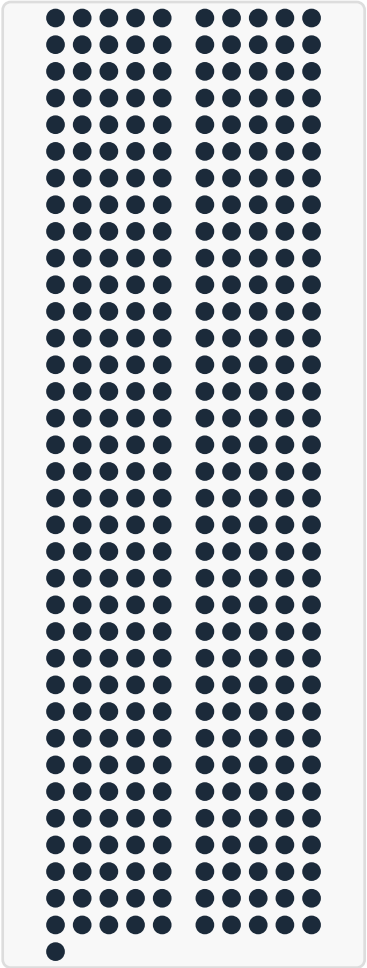

B) 349

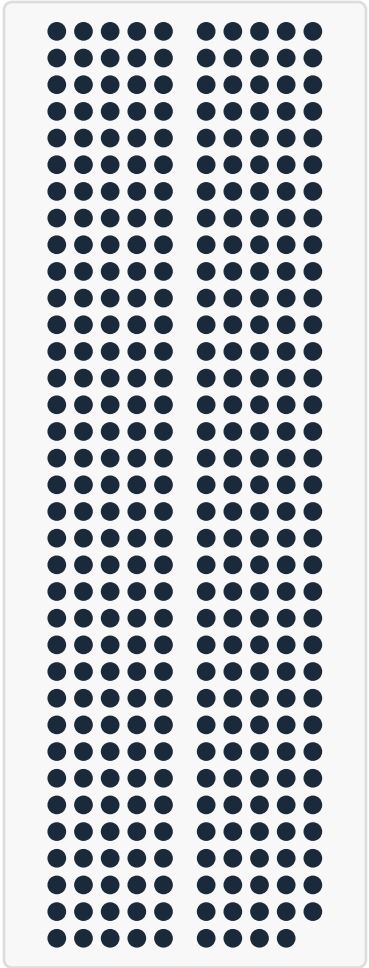

C) 350

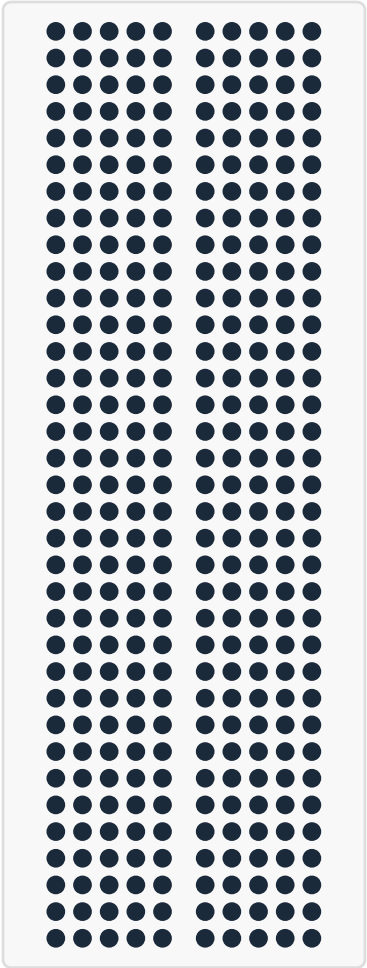

Add 1-200 — No. 9

Name: _____

7 **42 + 146 = ?**

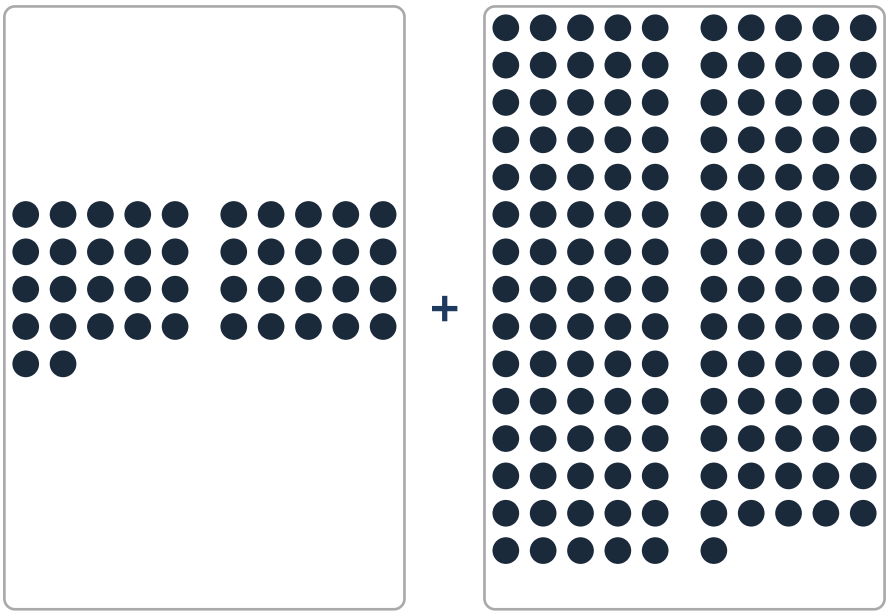

A) 185

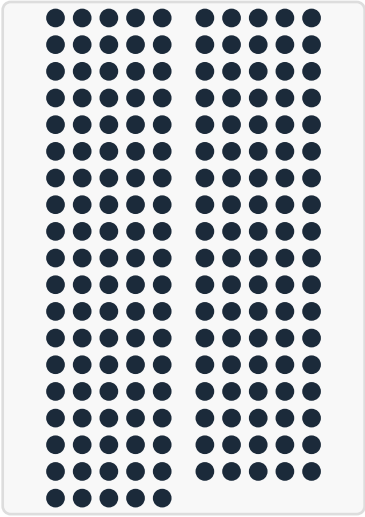

B) 186

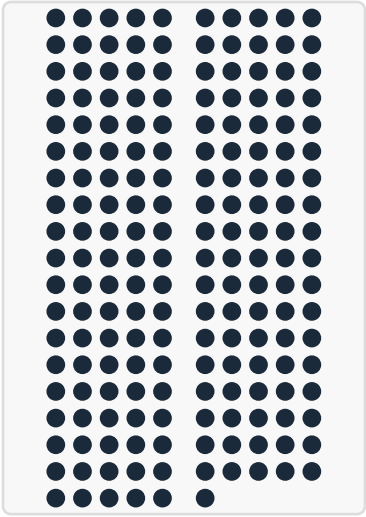

C) 188

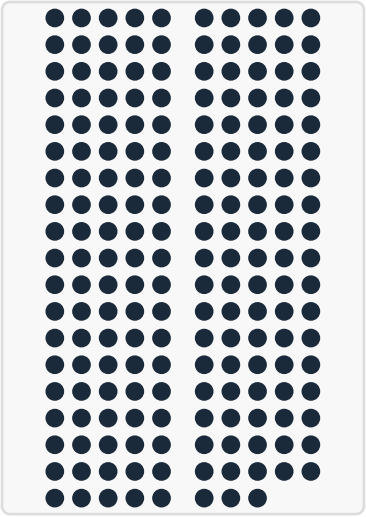

Add 1-200 — No. 9

Name: _____

8 **168 + 168 = ?**

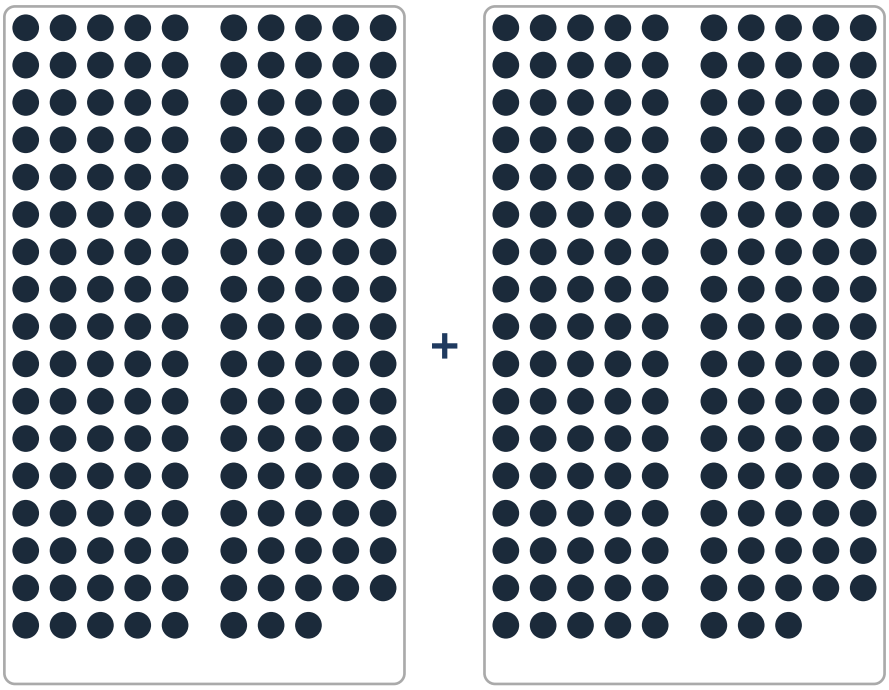

A) 334

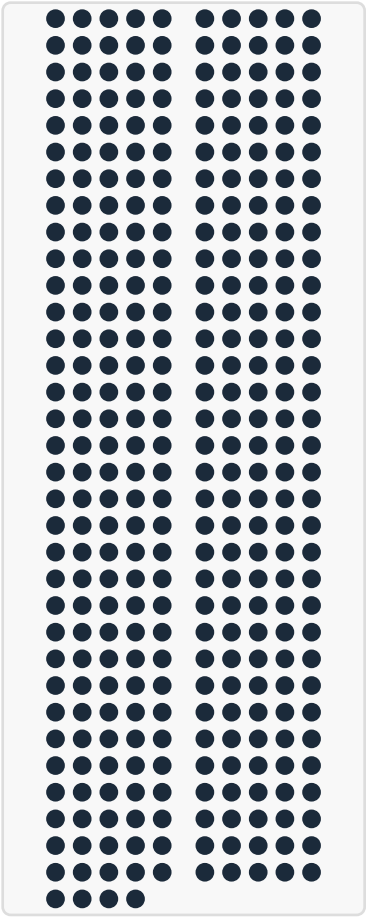

B) 339

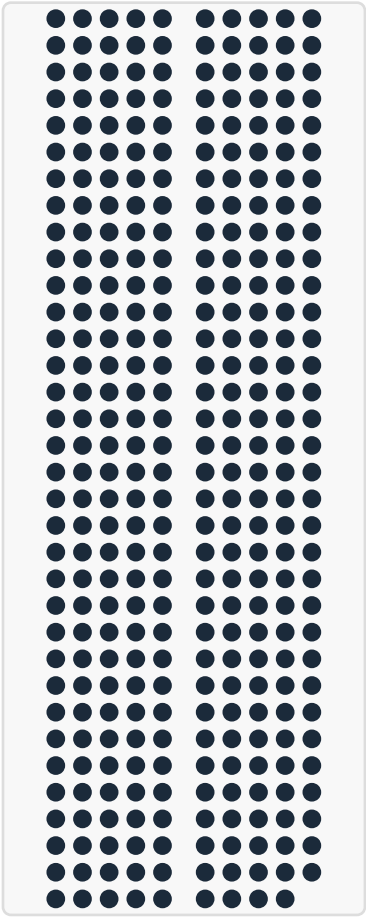

C) 336

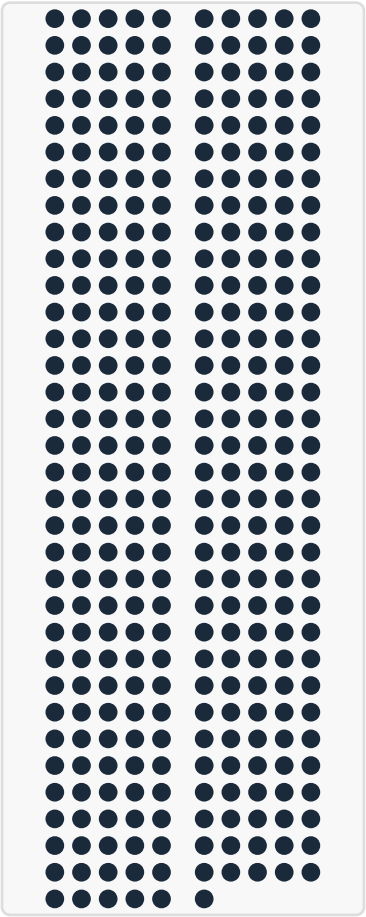

Add 1-200 — No. 9

Name: _____

9 **84 + 195 = ?**

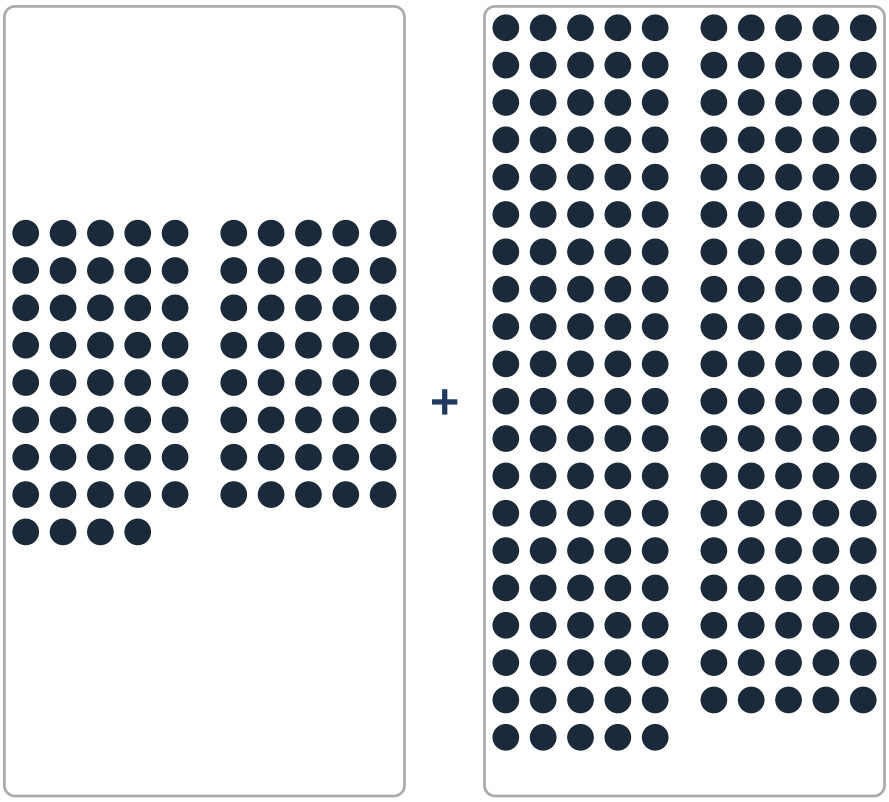

A) 280

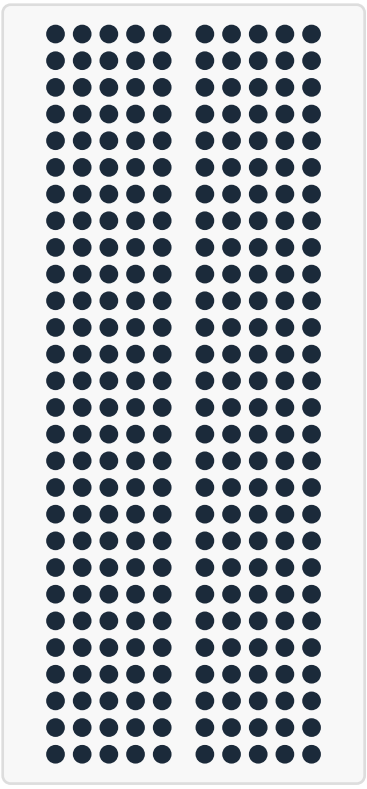

B) 279

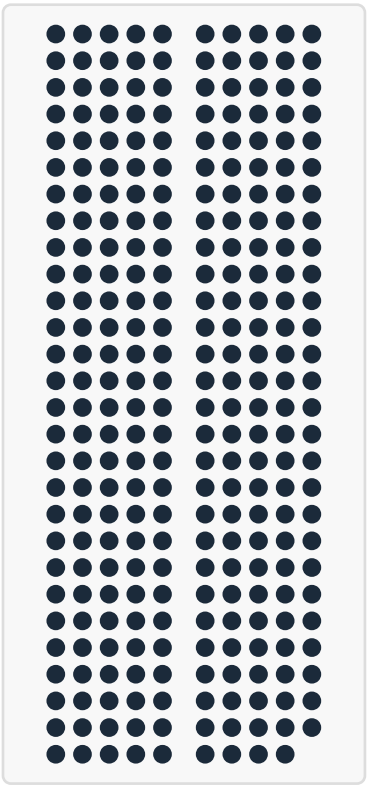

C) 281

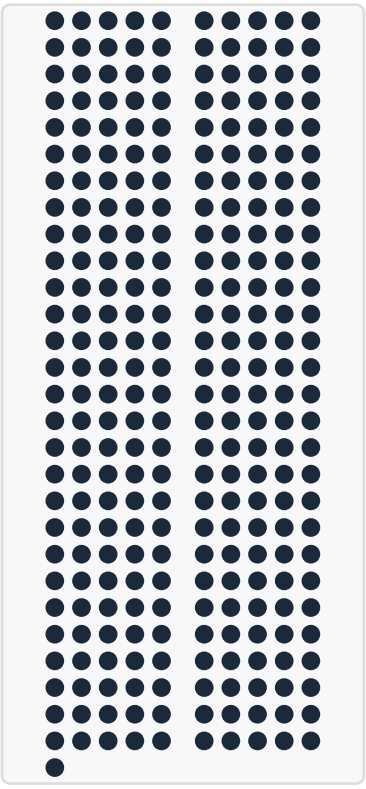

Add 1-200 — No. 9

Name: _____

10 **125 + 100 = ?**

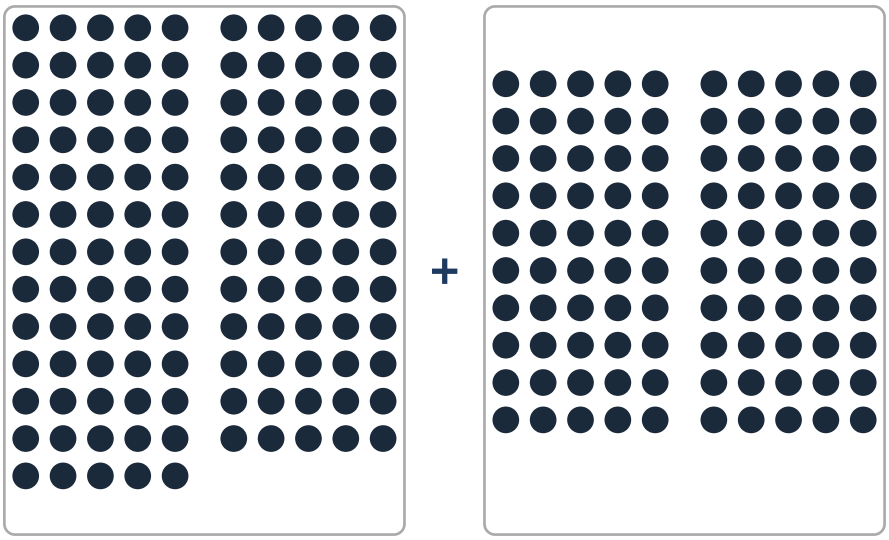

A) 222

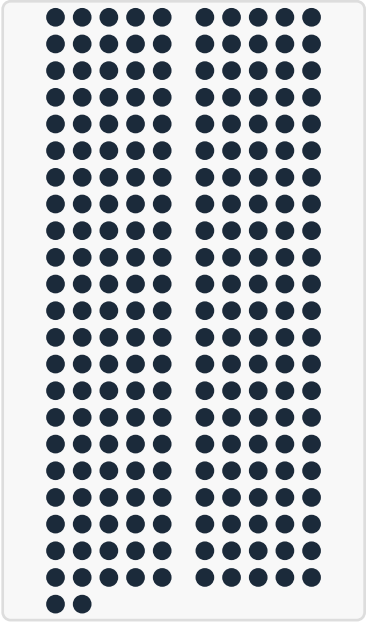

B) 225

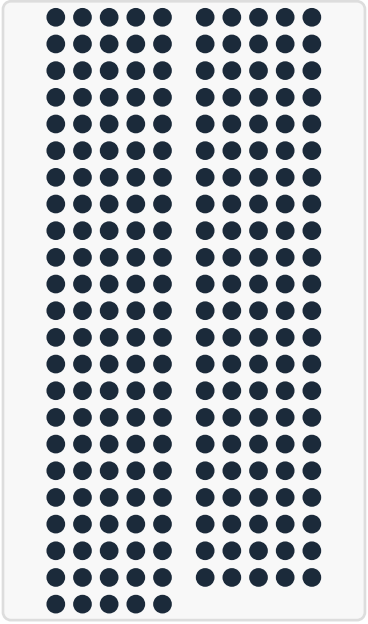

C) 223

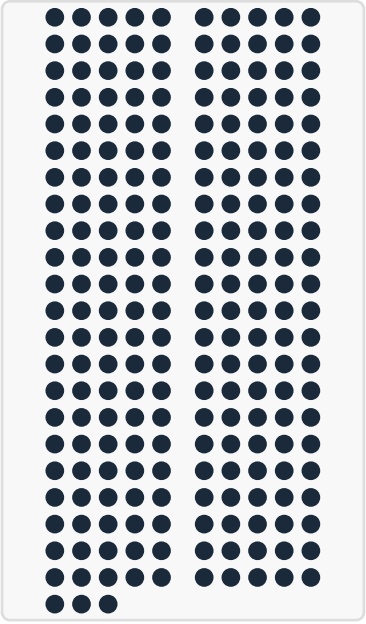

Add 1-200 — No. 9

Name: _____

11 **139 + 112 = ?**

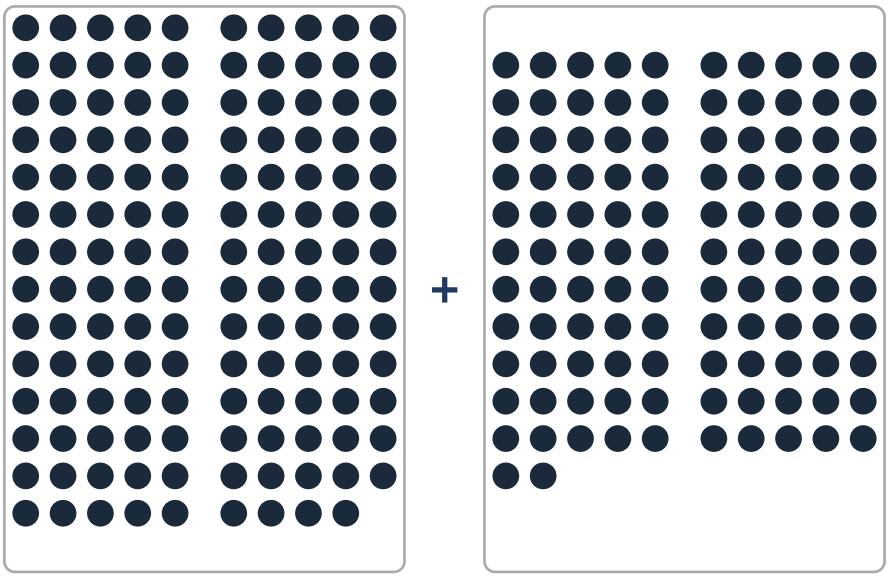

A) 251

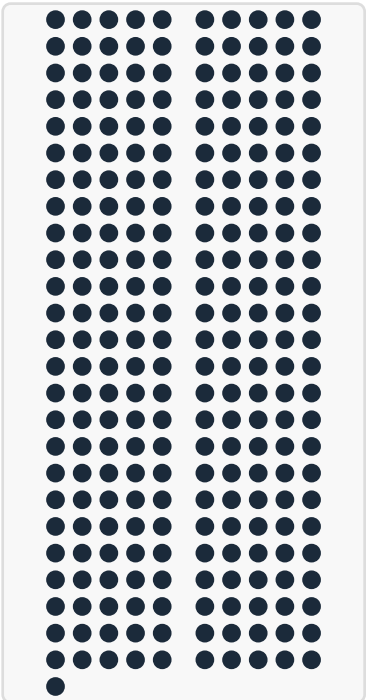

B) 252

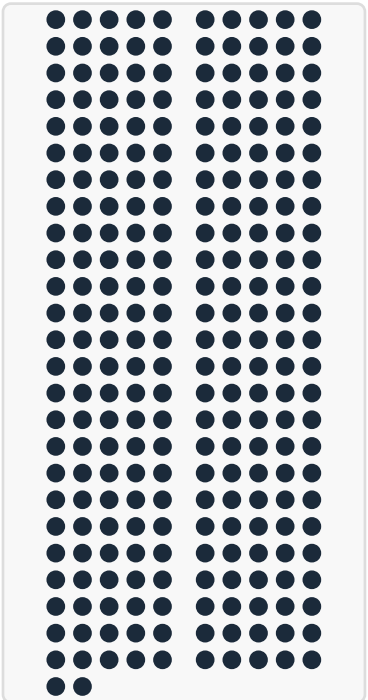

C) 248

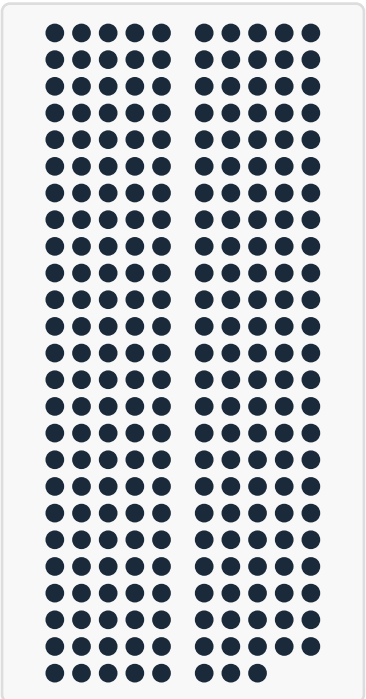

Add 1-200 — No. 9

Name: _____

12 **144 + 120 = ?**

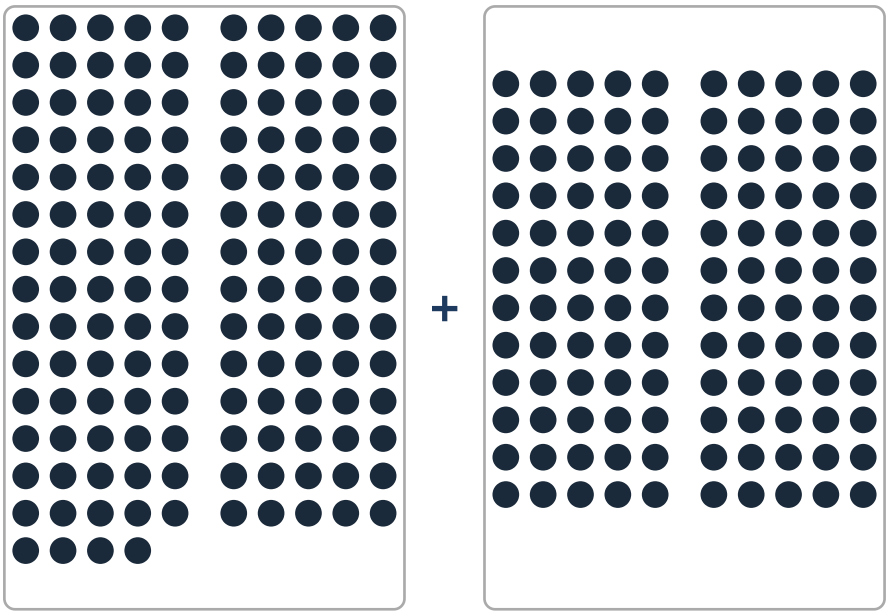

A) 261

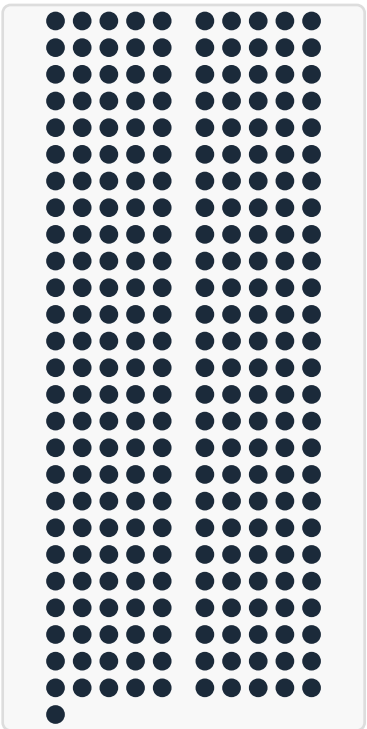

B) 264

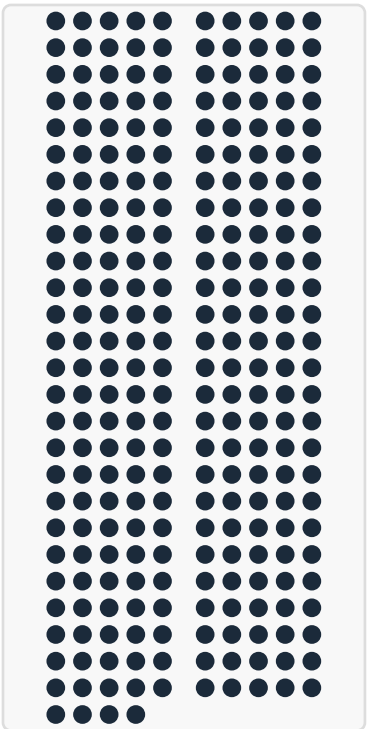

C) 267

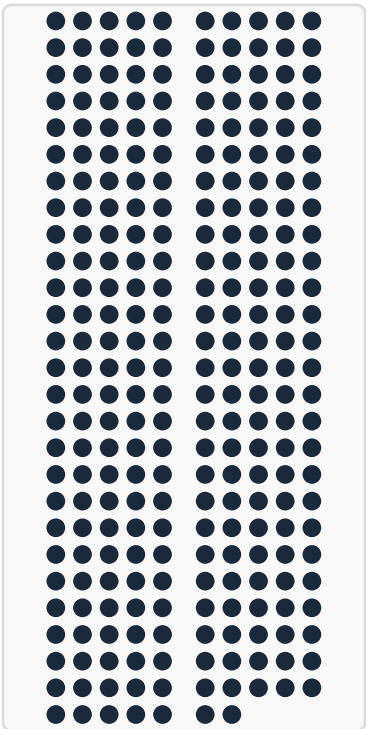

End of Add 1-200 — No. 9

Add 1-200 — No. 9 - Answer Key

1. C) 231	2. B) 260	3. C) 195	4. A) 241
5. C) 107	6. C) 350	7. C) 188	8. C) 336
9. B) 279	10. B) 225	11. A) 251	12. B) 264

Add 1-200

No. 10

12 Questions

Operations: Addition

Range: 1-200

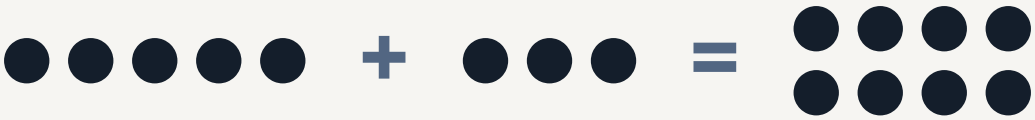

Supporting Differentiated Learning in Numeracy

Structured practice that supports skill development, growth, and confidence.

[1] *Based on research into differentiated instruction and numeracy progression.*

Add 1-200 — No. 10

Name: _____

1 **134 + 36 = ?**

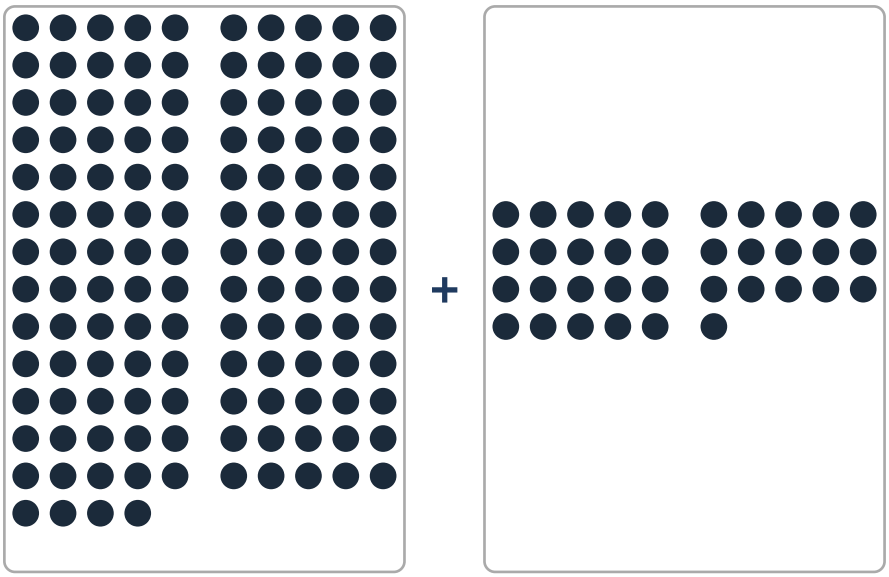

A) 169

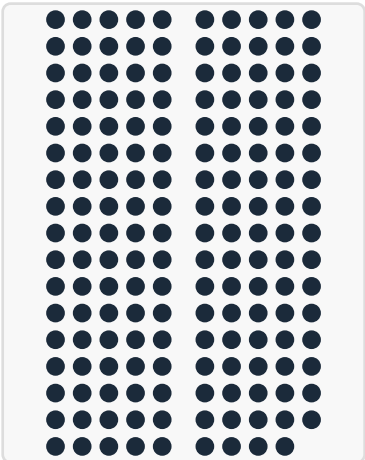

B) 170

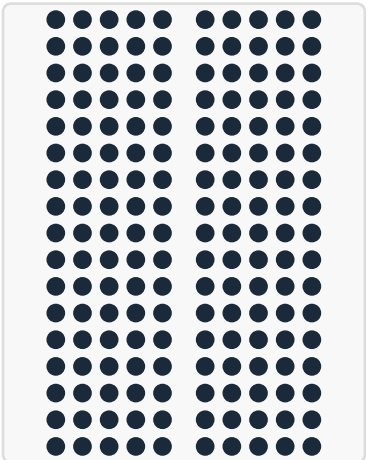

C) 167

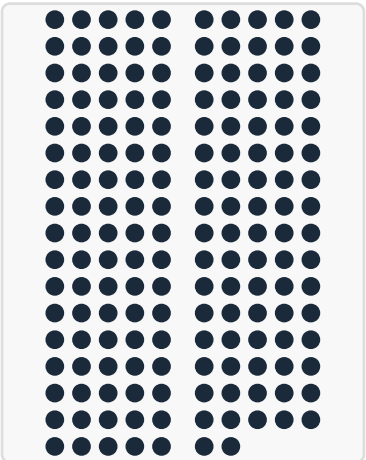

Add 1-200 — No. 10

Name: _____

2 **99 + 188 = ?**

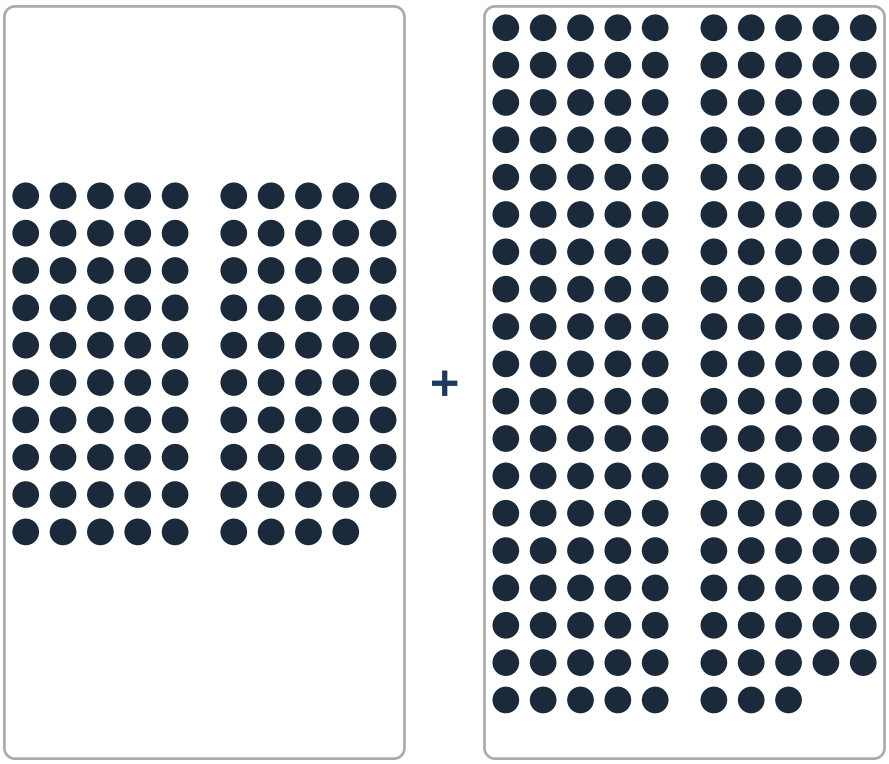

A) 287

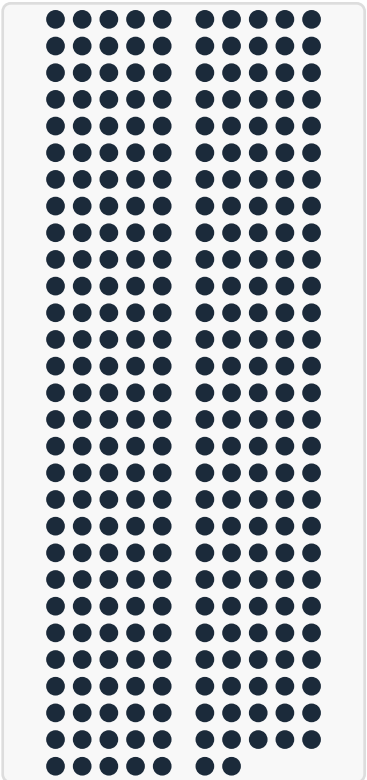

B) 290

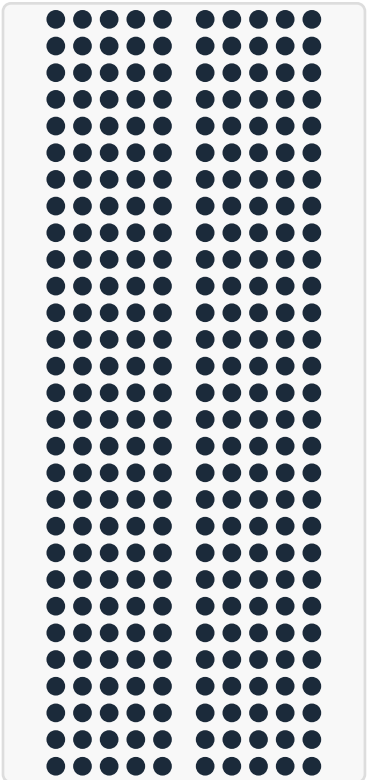

C) 288

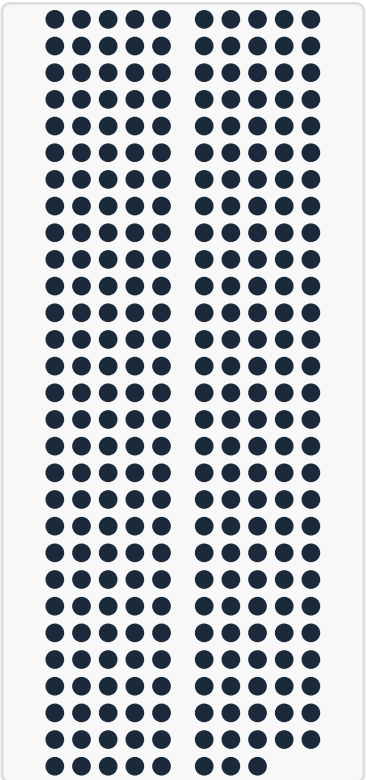

Add 1-200 — No. 10

Name: _____

3 **32 + 108 = ?**

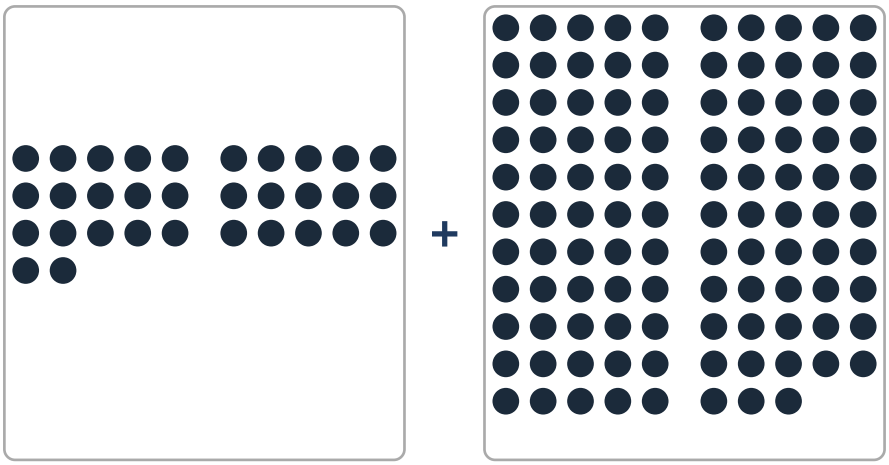

A) 140

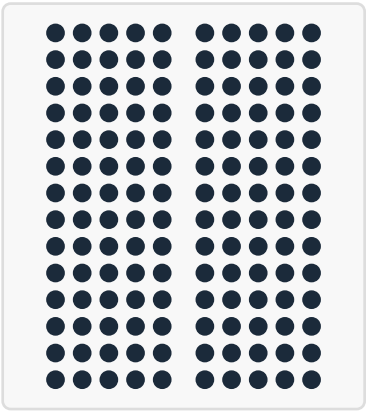

B) 138

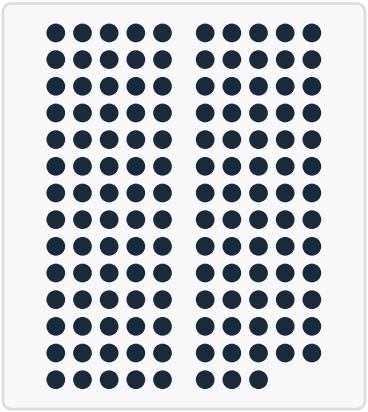

C) 143

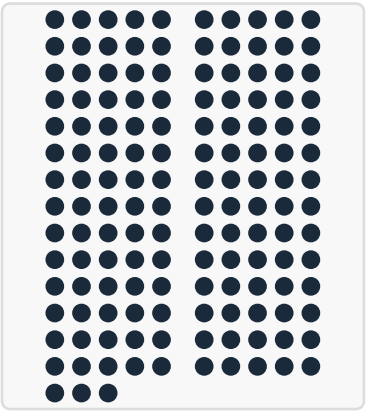

Add 1-200 — No. 10

Name: _____

4 **186 + 42 = ?**

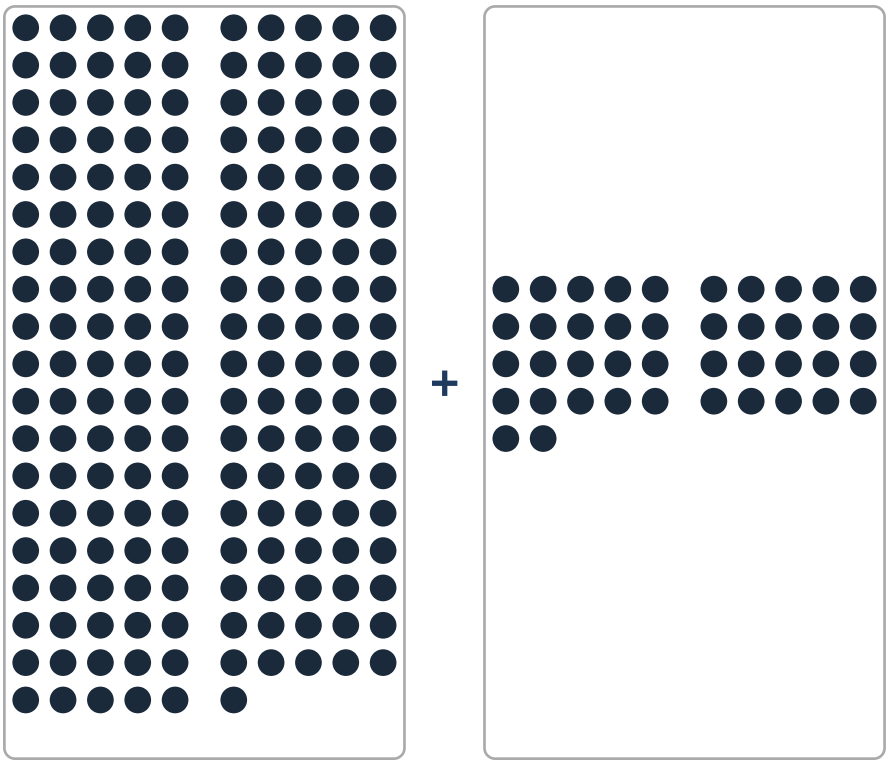

A) 228

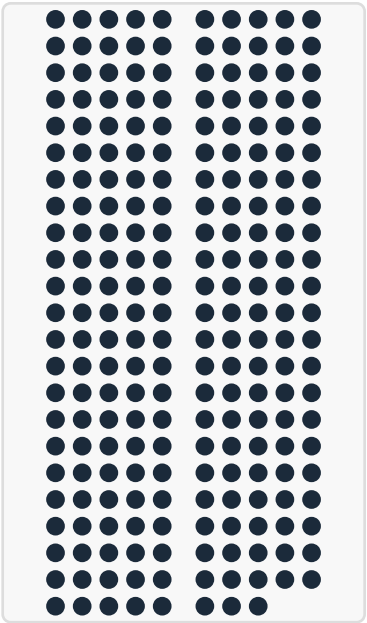

B) 227

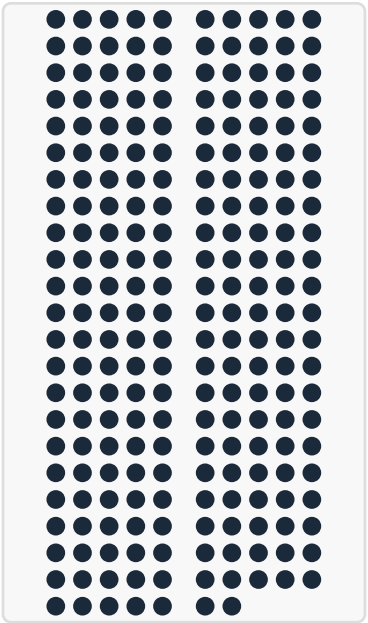

C) 229

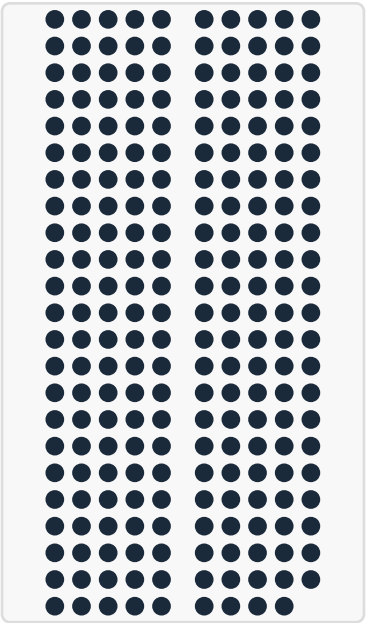

Add 1-200 — No. 10

Name: _____

5 **191 + 137 = ?**

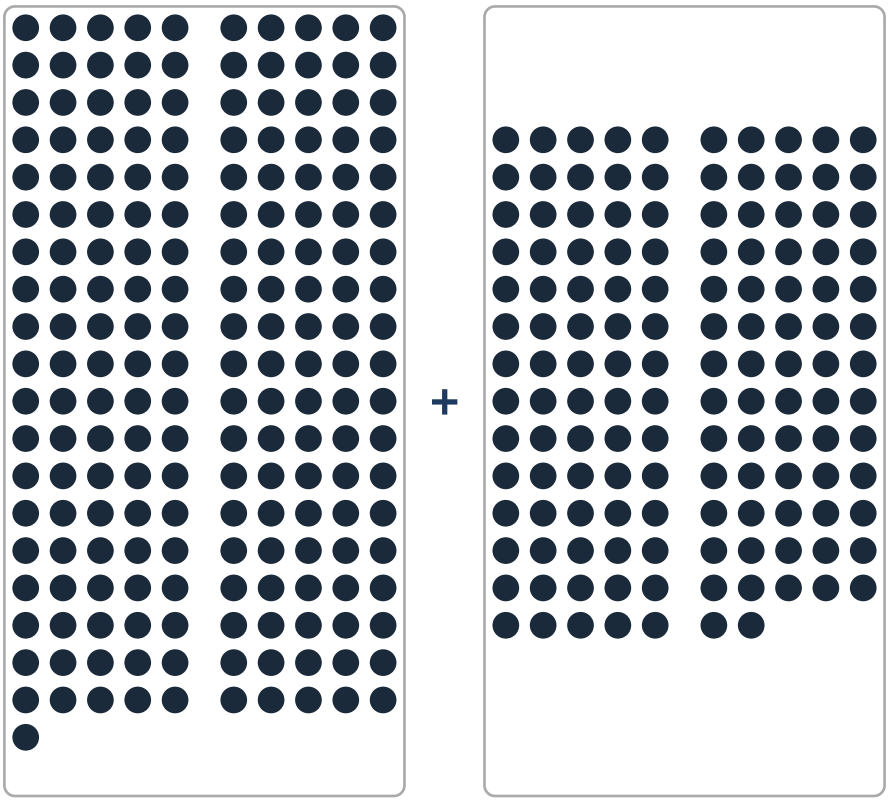

A) 331

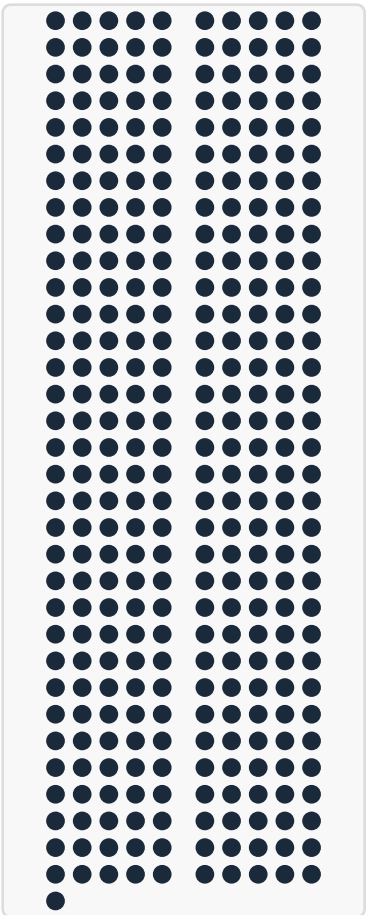

B) 328

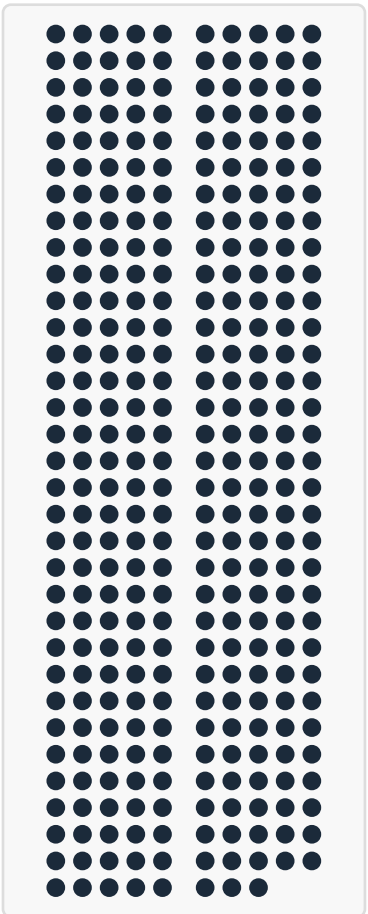

C) 330

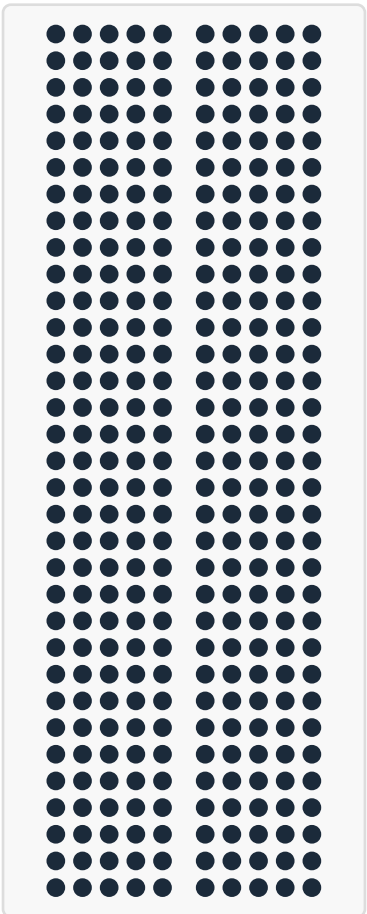

Add 1-200 — No. 10

Name: _____

6 **14 + 183 = ?**

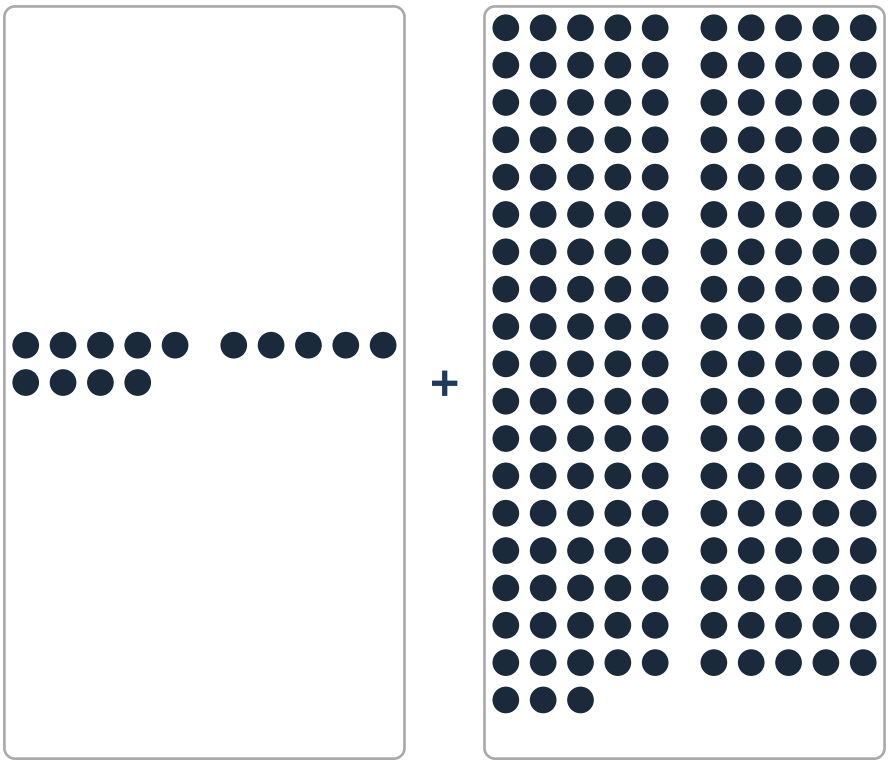

A) 197

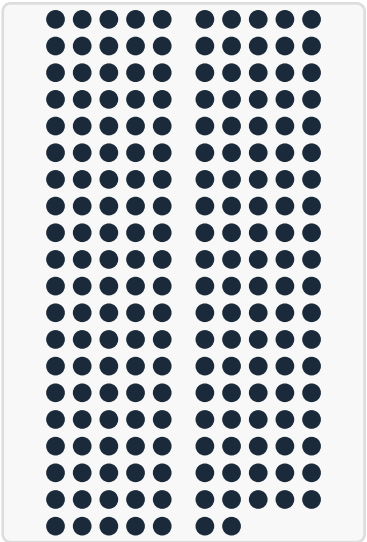

B) 196

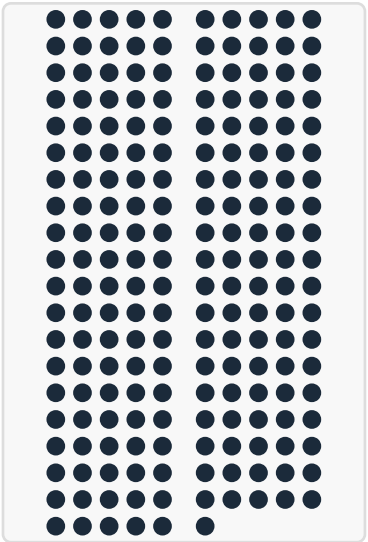

C) 195

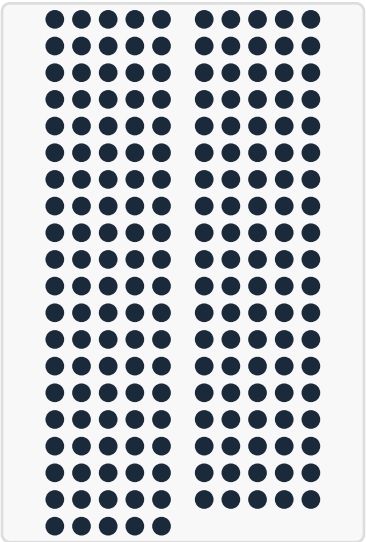

Add 1-200 — No. 10

Name: _____

7 **63 + 17 = ?**

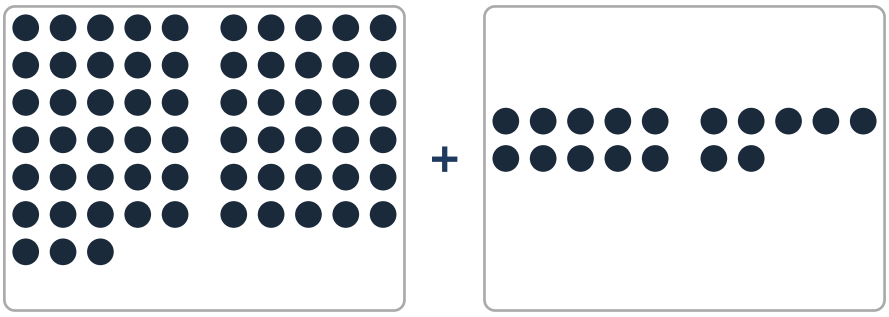

A) 79

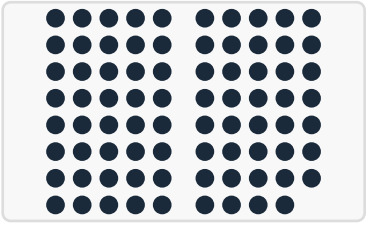

B) 80

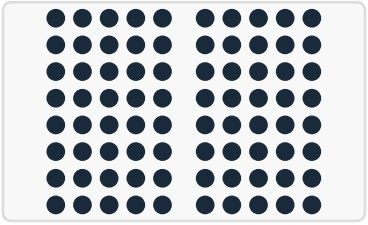

C) 77

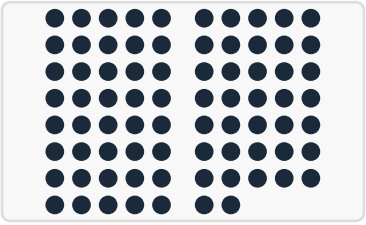

Add 1-200 — No. 10

Name: _____

8 **131 + 136 = ?**

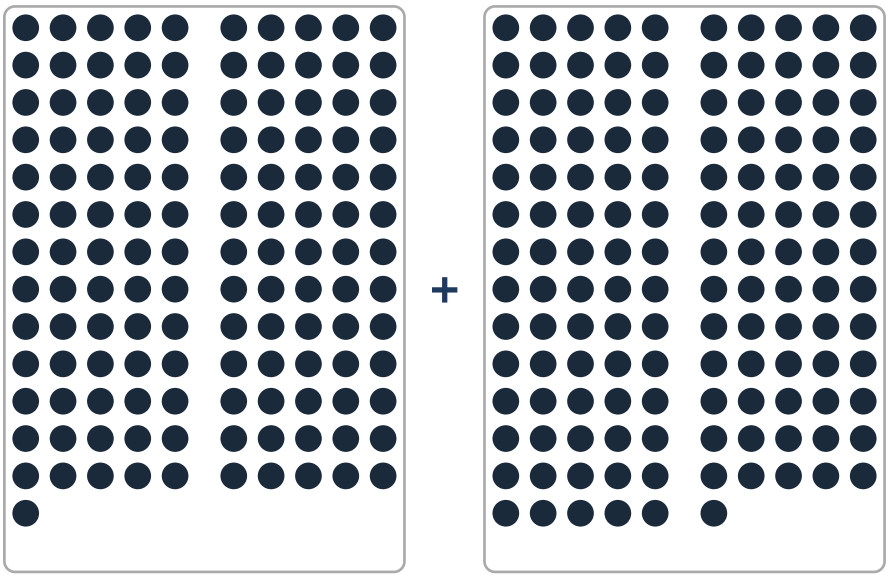

A) 268

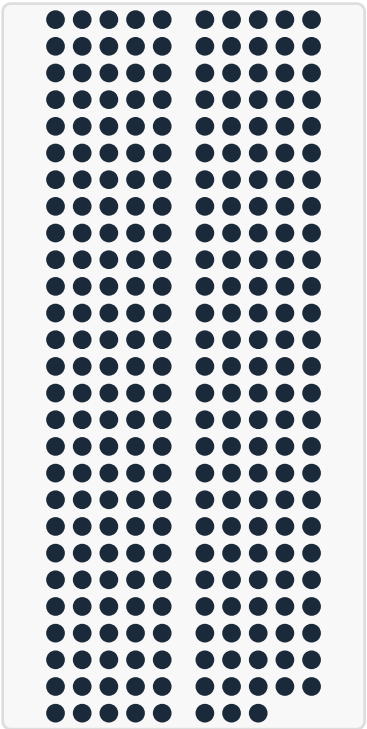

B) 267

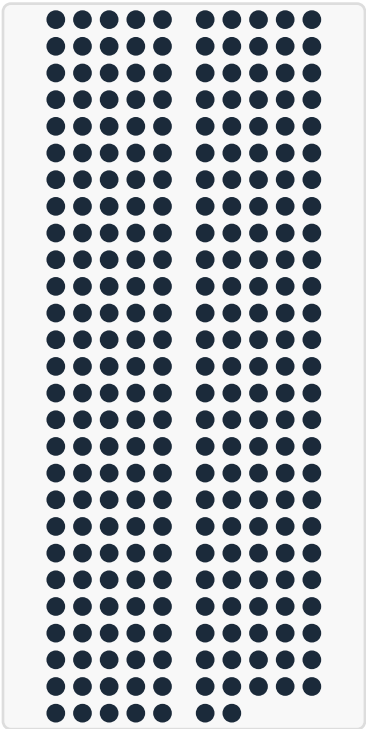

C) 264

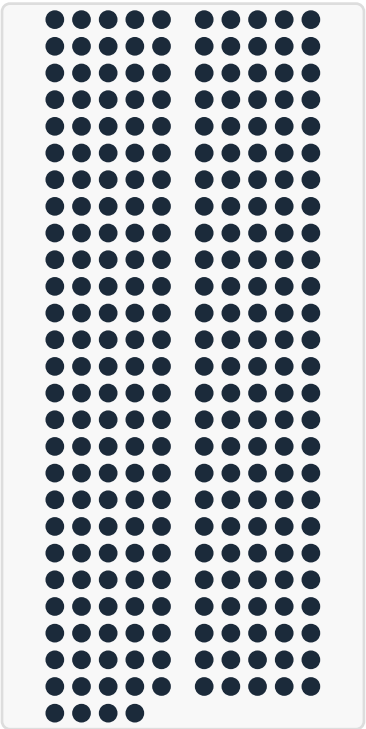

Add 1-200 — No. 10

Name: _____

9 **110 + 156 = ?**

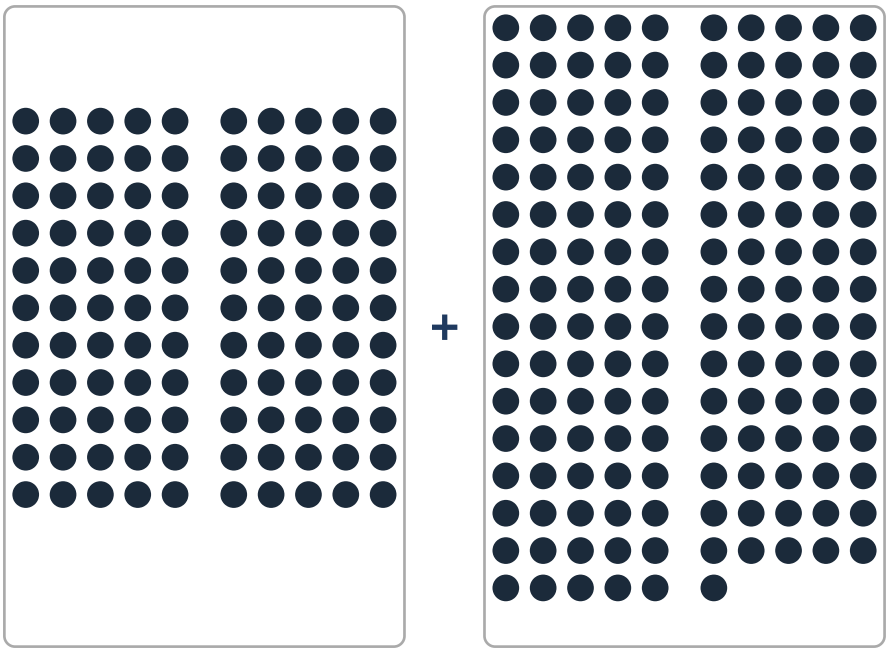

A) 266

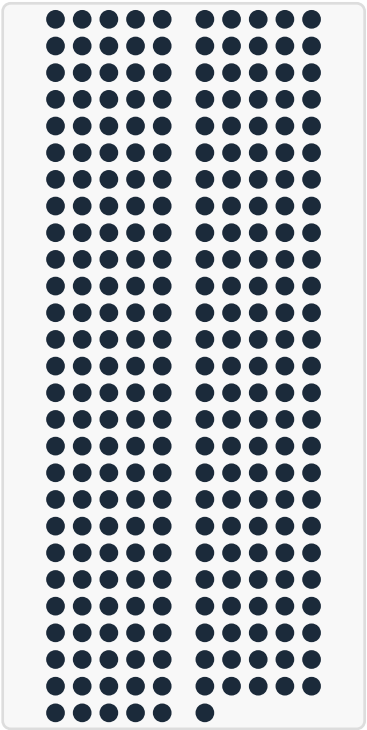

B) 269

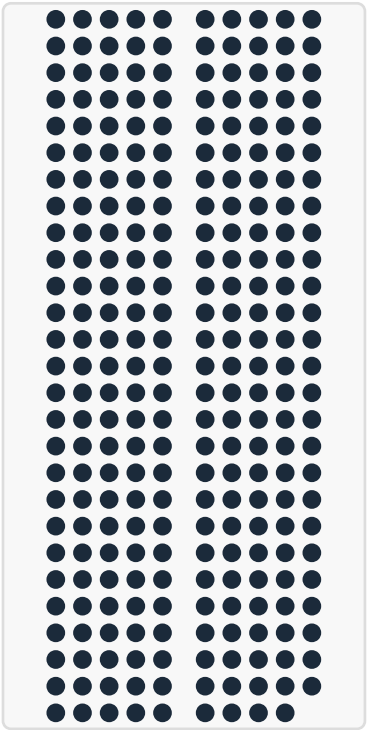

C) 263

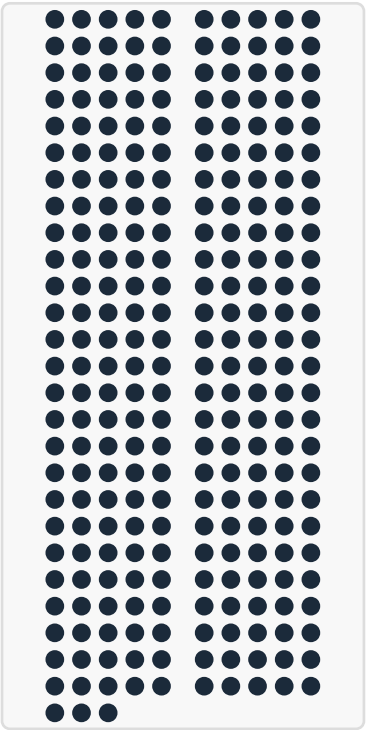

Add 1-200 — No. 10

Name: _____

10 **30 + 95 = ?**

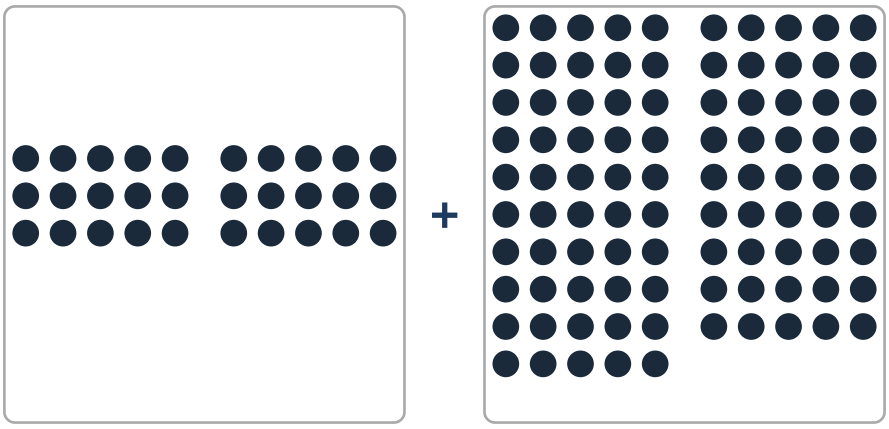

A) 124

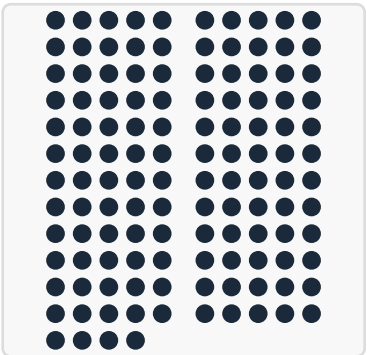

B) 125

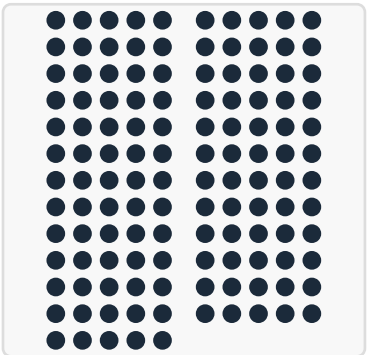

C) 127

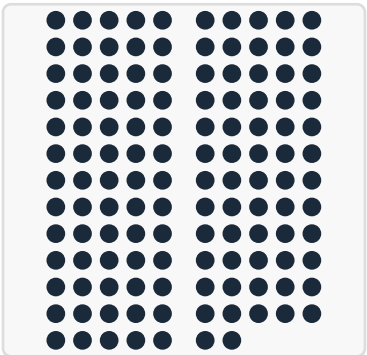

Add 1-200 — No. 10

Name: _____

11 **11 + 42 = ?**

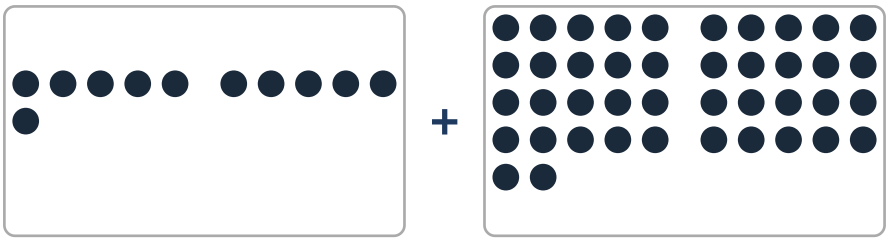

A) 56

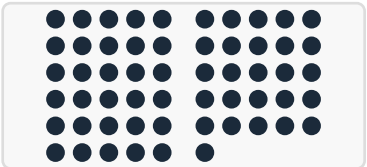

B) 55

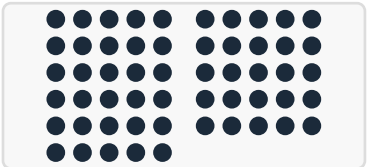

C) 53

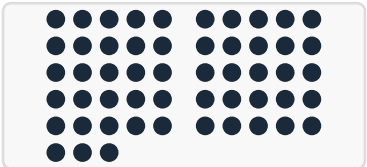

Add 1-200 — No. 10

Name: _____

12 **136 + 63 = ?**

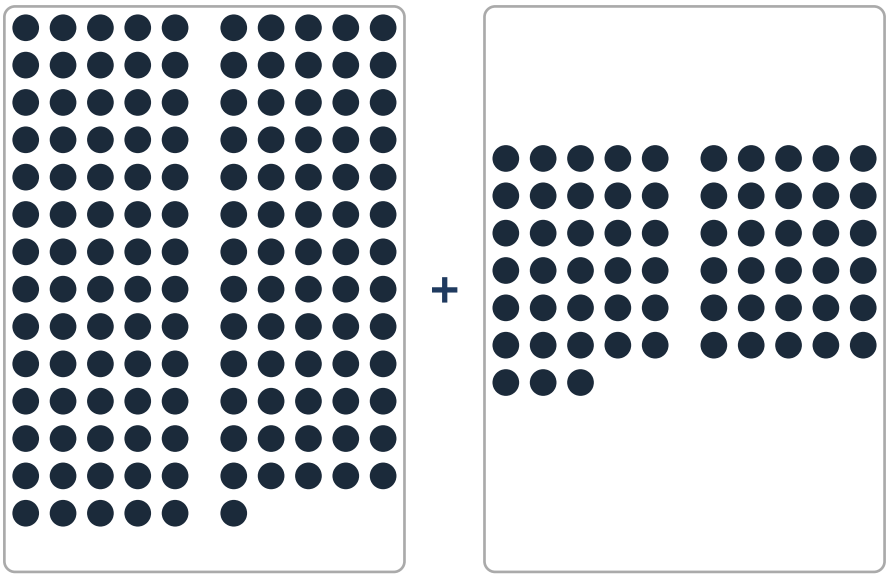

A) 199

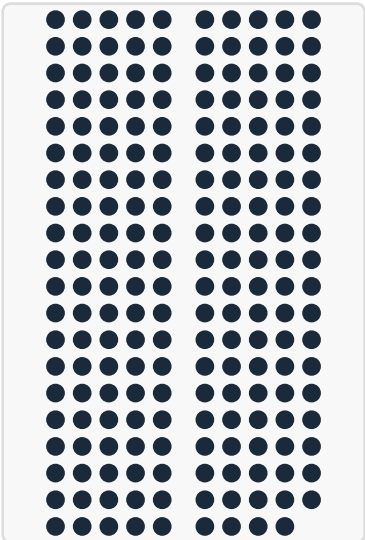

B) 198

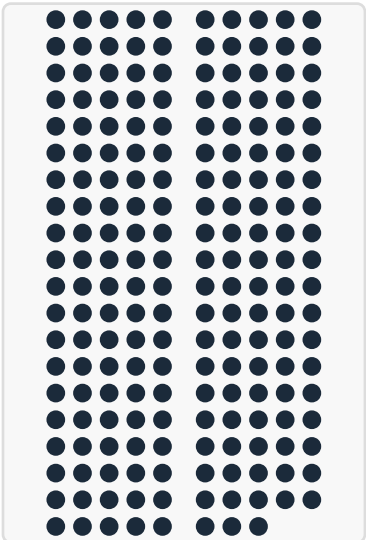

C) 197

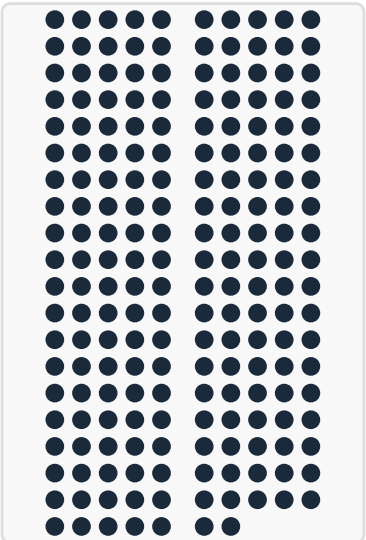

End of Add 1-200 — No. 10

Add 1-200 — No. 10 - Answer Key

1. B) 170	2. A) 287	3. A) 140	4. A) 228
5. B) 328	6. A) 197	7. B) 80	8. B) 267
9. A) 266	10. B) 125	11. C) 53	12. A) 199