Add 100-200

No. 1

12 Questions

Operations: Addition

Range: 100-200

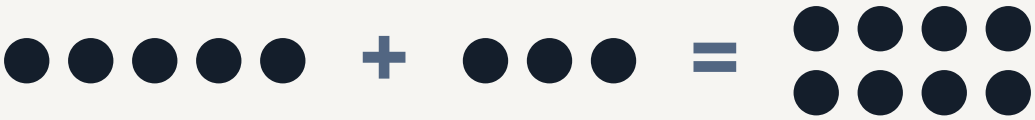

Supporting Differentiated Learning in Numeracy

Structured practice that supports skill development, growth, and confidence.

[1] Based on research into differentiated instruction and numeracy progression.

Add 100-200 — No. 1

Name: _____

1 198 + 138 = ?

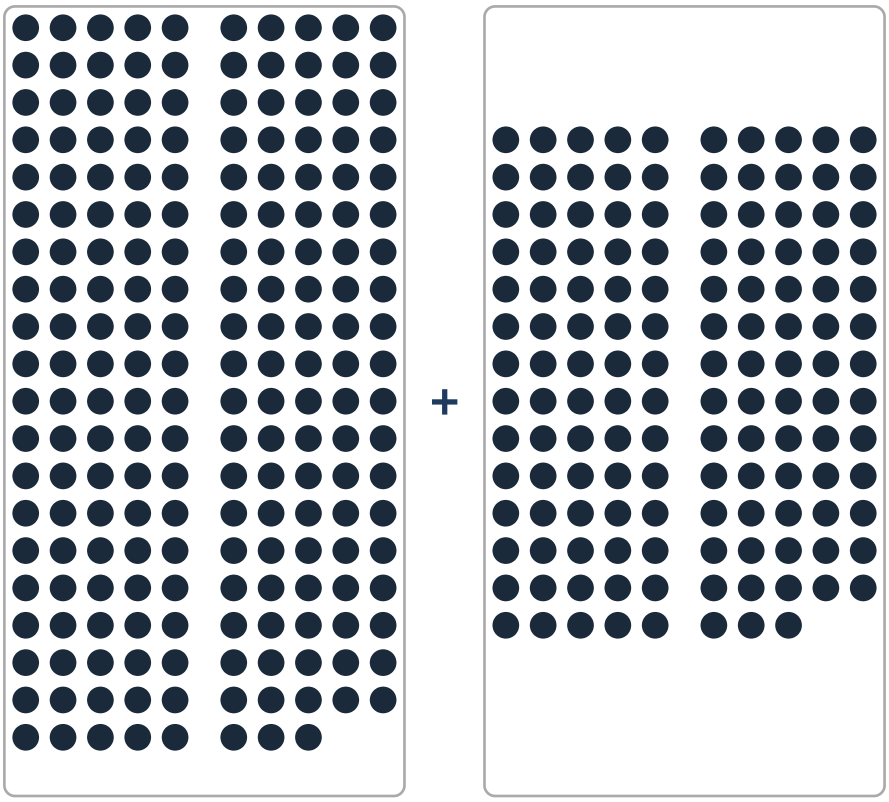

A) 338

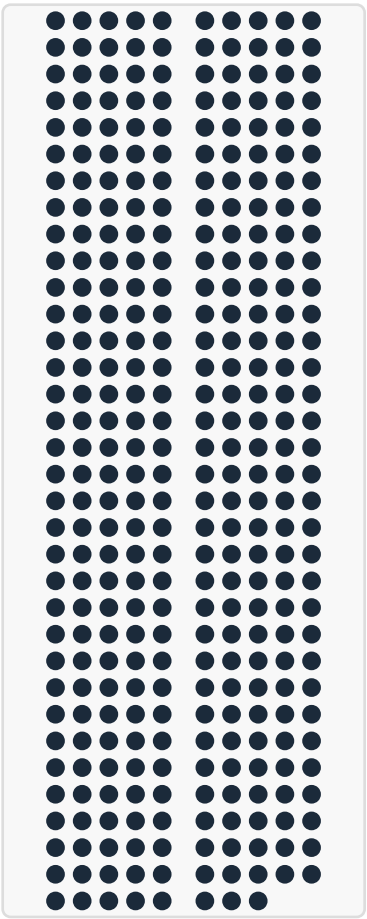

B) 336

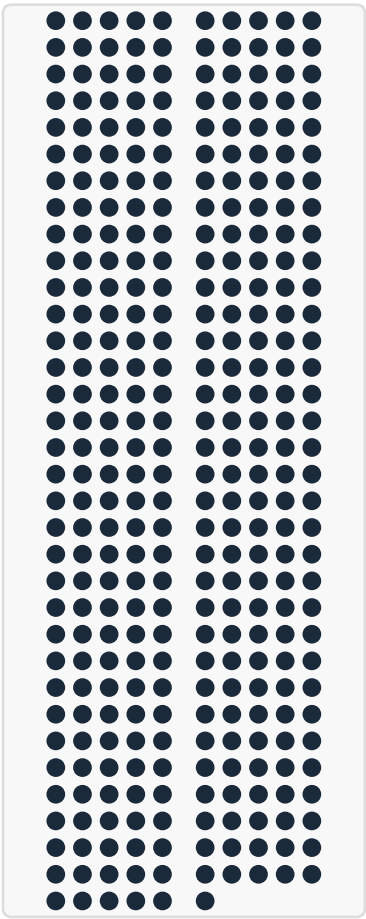

C) 334

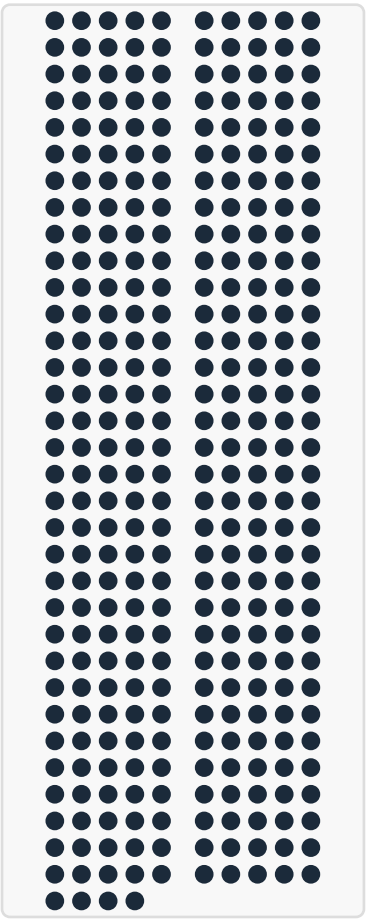

Add 100-200 — No. 1

Name: _____

2 **127 + 161 = ?**

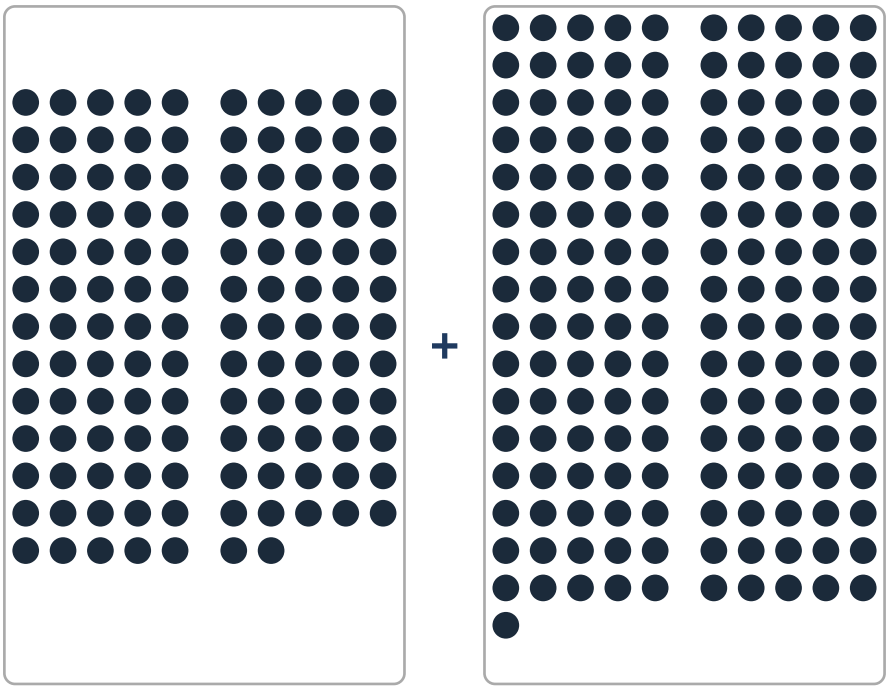

A) 288

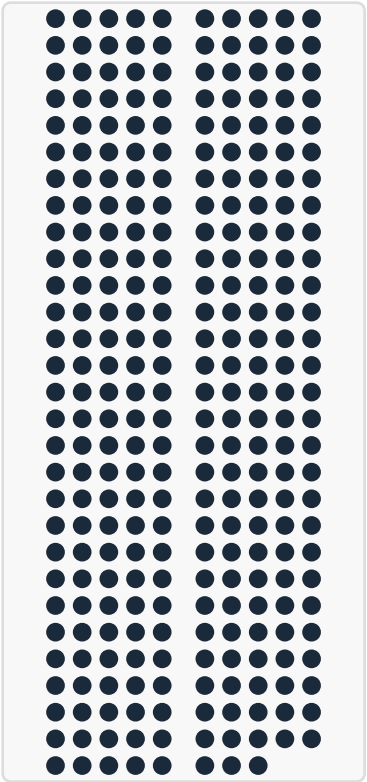

B) 285

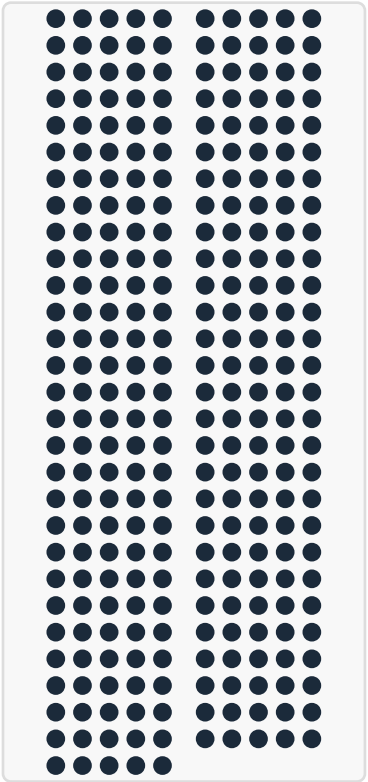

C) 286

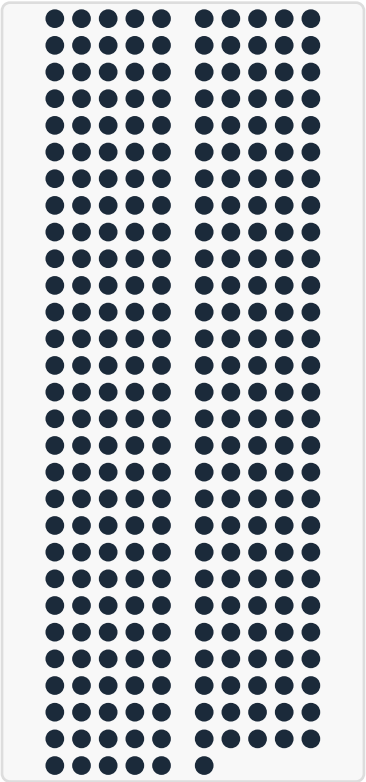

Add 100-200 — No. 1

Name: _____

3 **125 + 166 = ?**

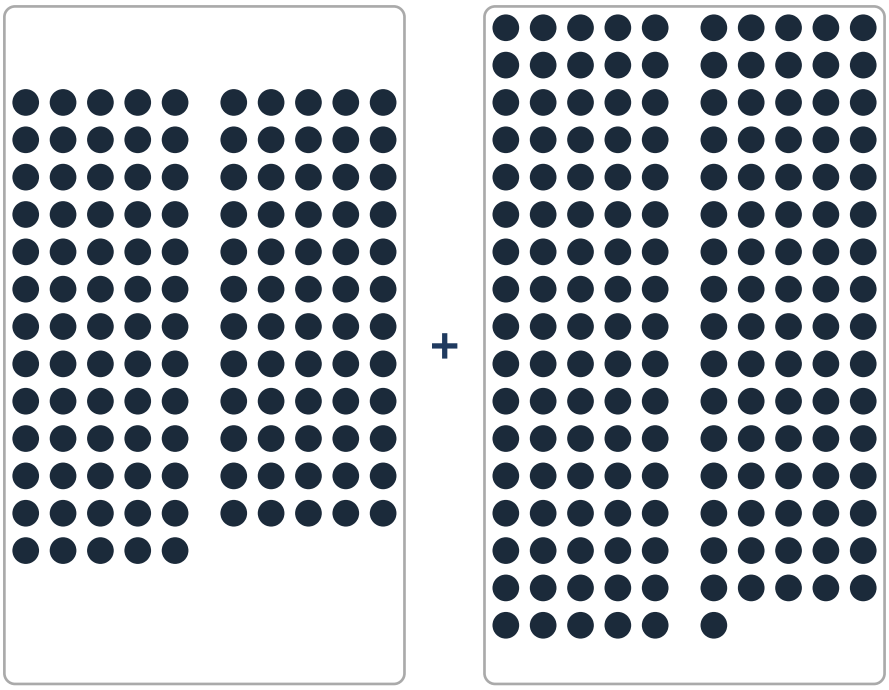

A) 293

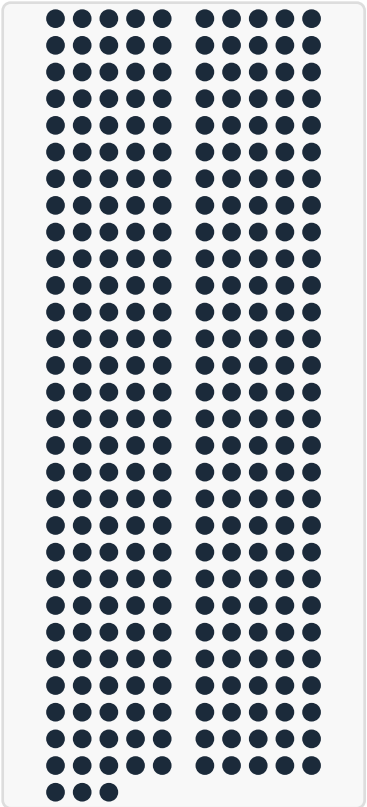

B) 288

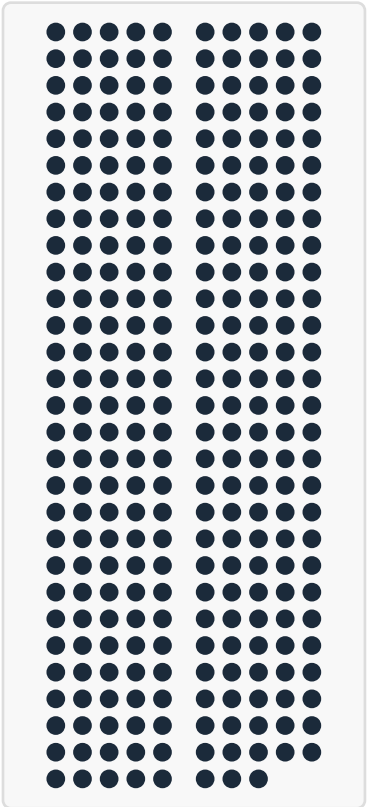

C) 291

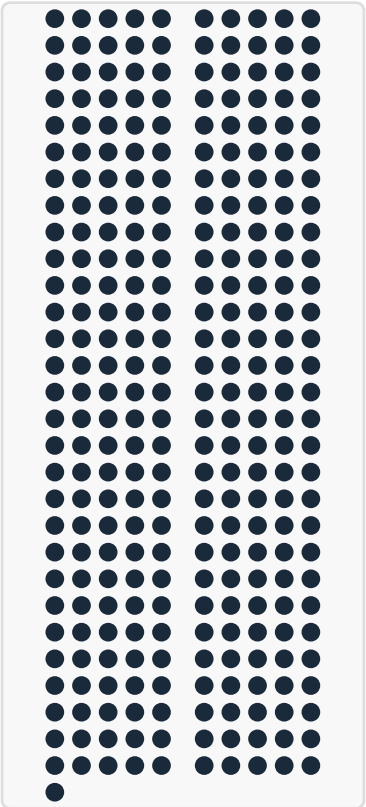

Add 100-200 — No. 1

Name: _____

4 **114 + 125 = ?**

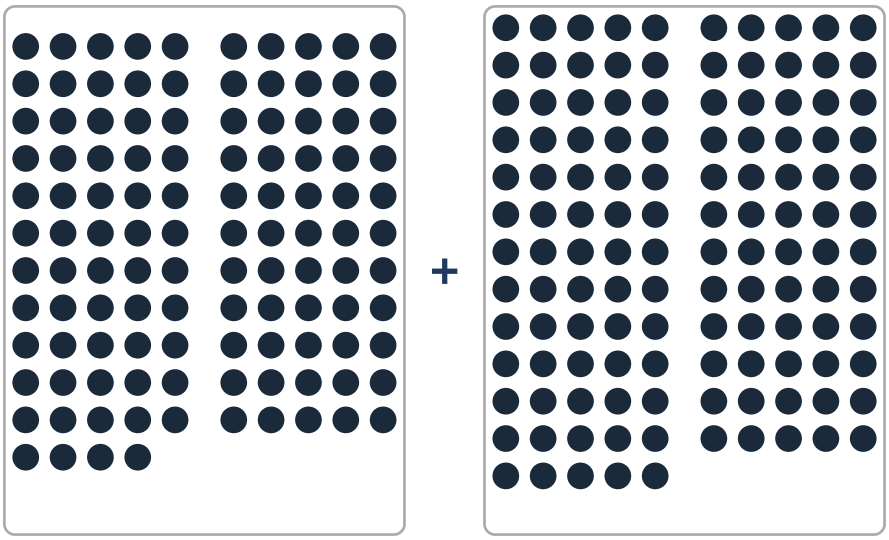

A) 239

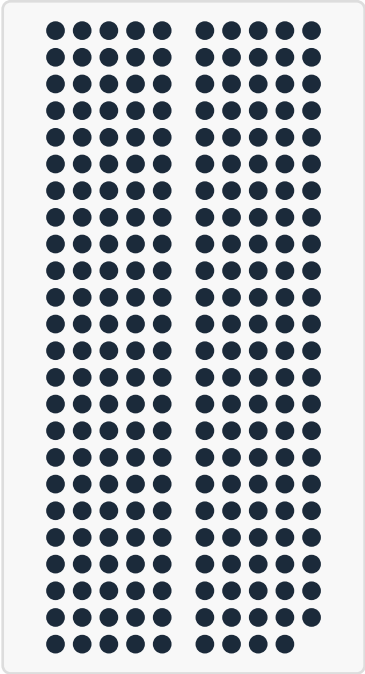

B) 242

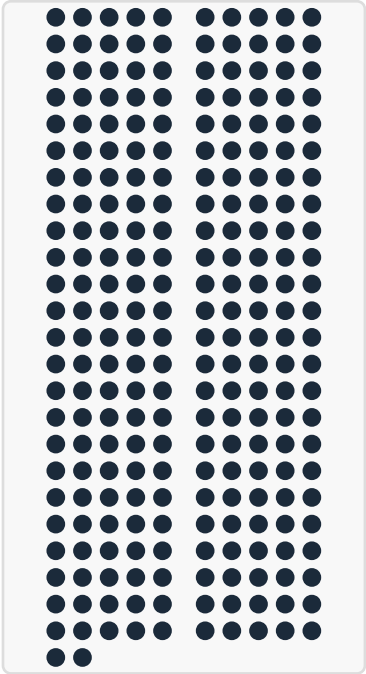

C) 237

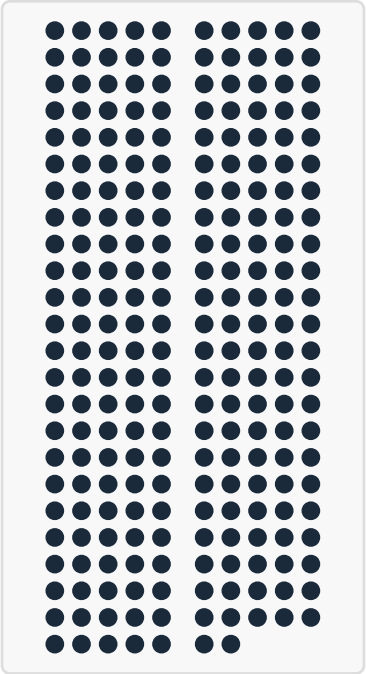

Add 100-200 — No. 1

Name: _____

5 **144 + 125 = ?**

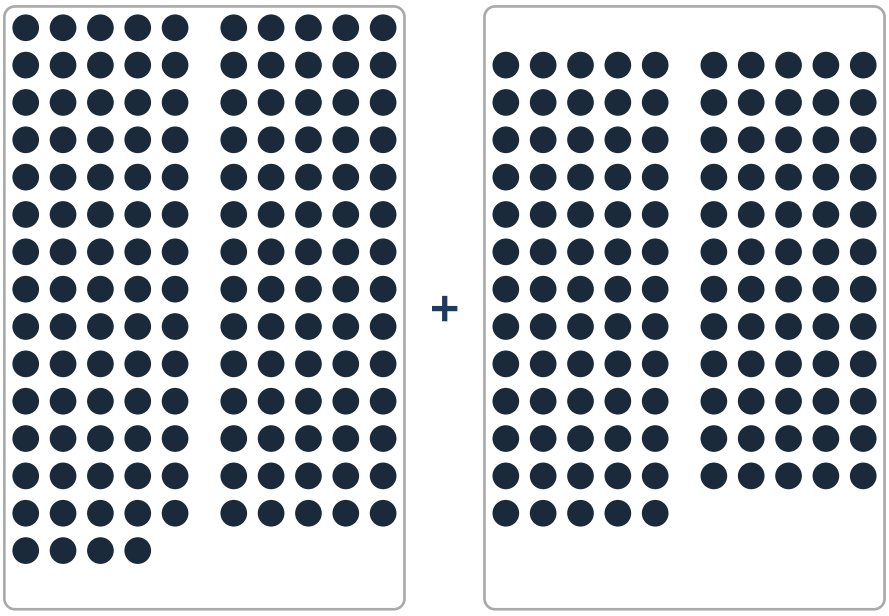

A) 268

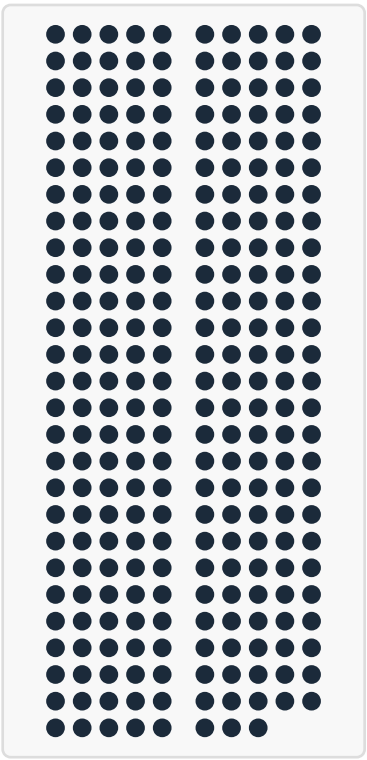

B) 272

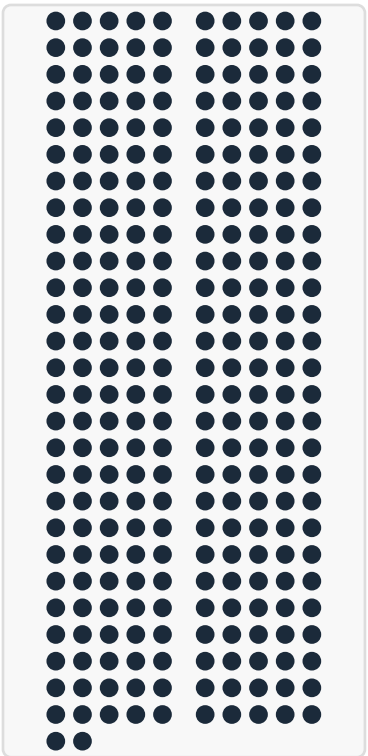

C) 269

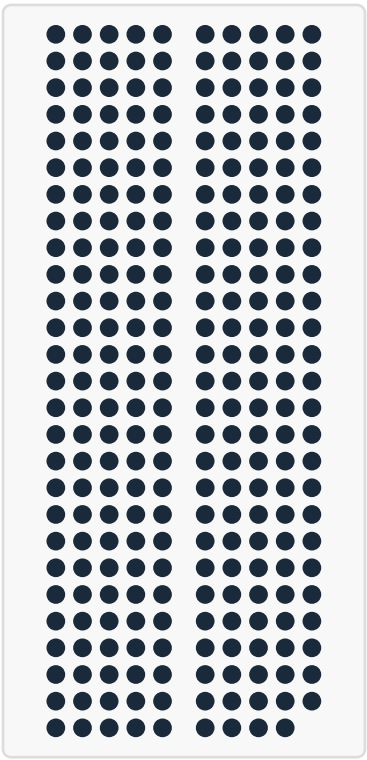

Add 100-200 — No. 1

Name: _____

6 **162 + 163 = ?**

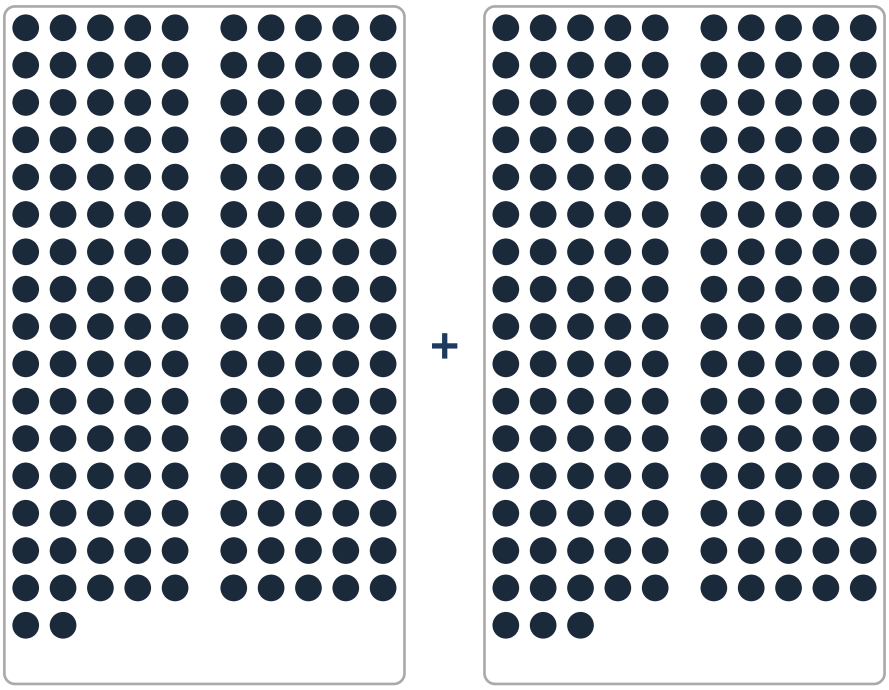

A) 324

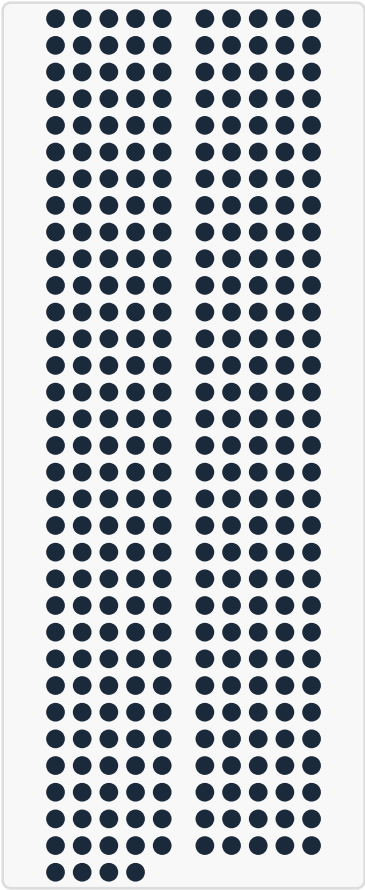

B) 325

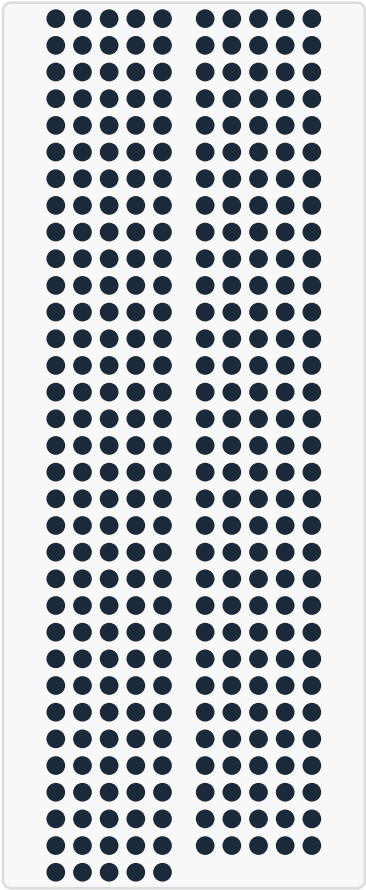

C) 328

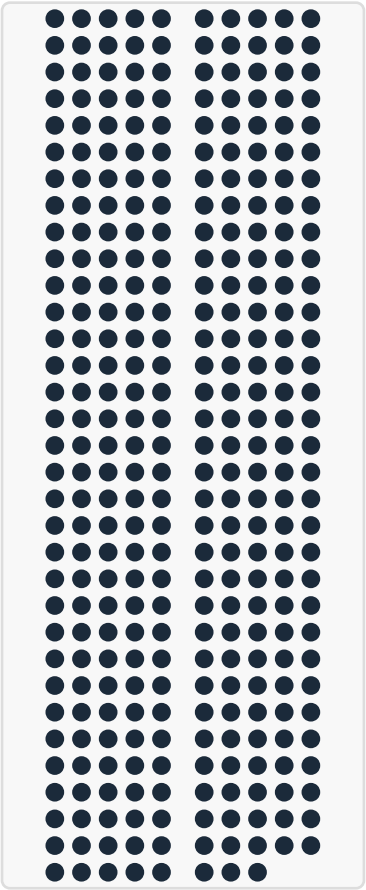

Add 100-200 — No. 1

Name: _____

7 **168 + 145 = ?**

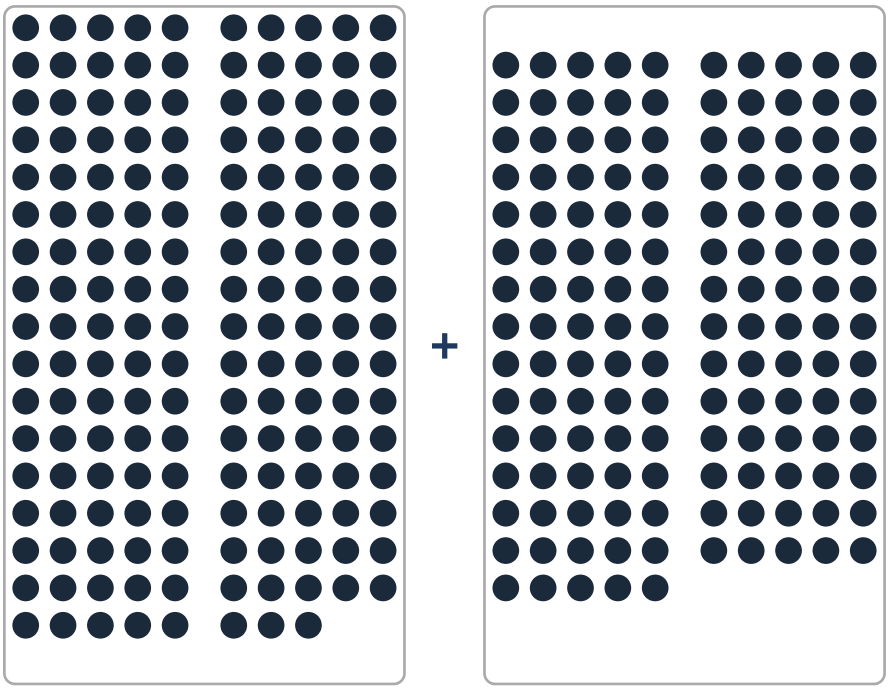

A) 315

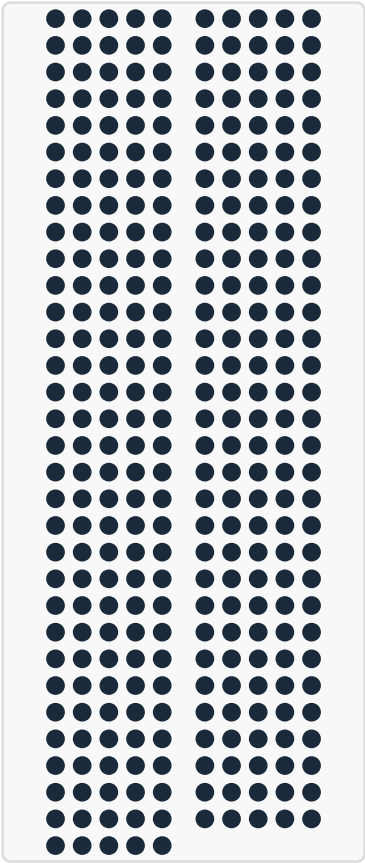

B) 313

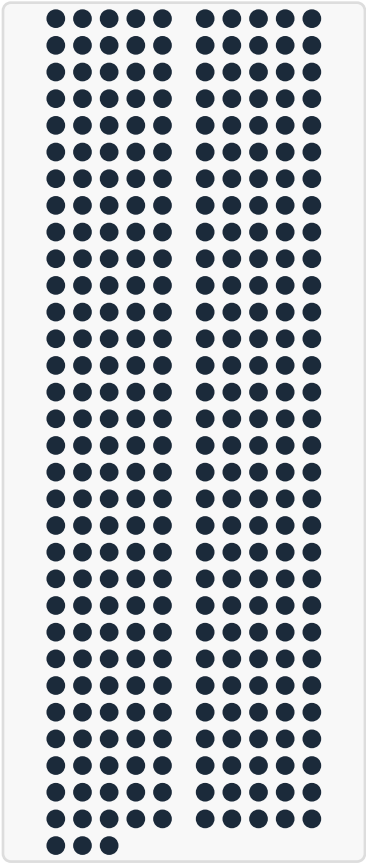

C) 314

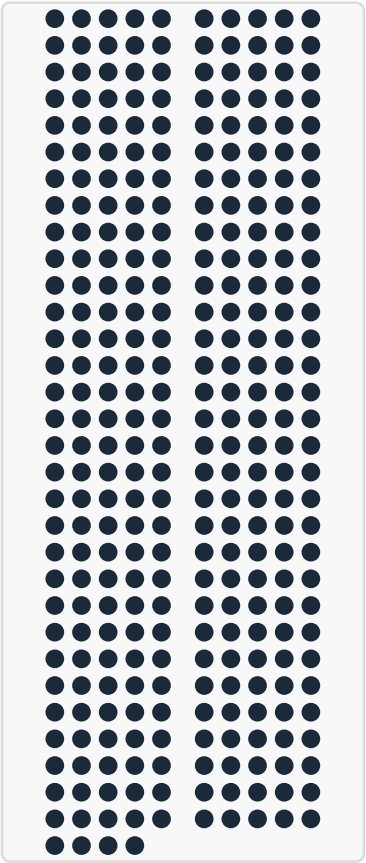

Add 100-200 — No. 1

Name: _____

8 **164 + 174 = ?**

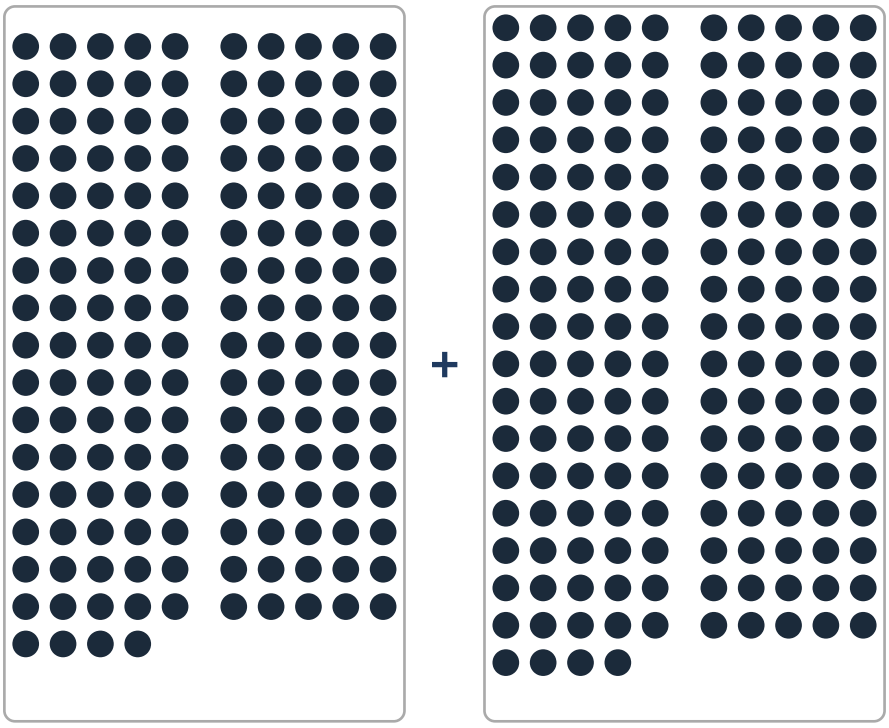

A) 337

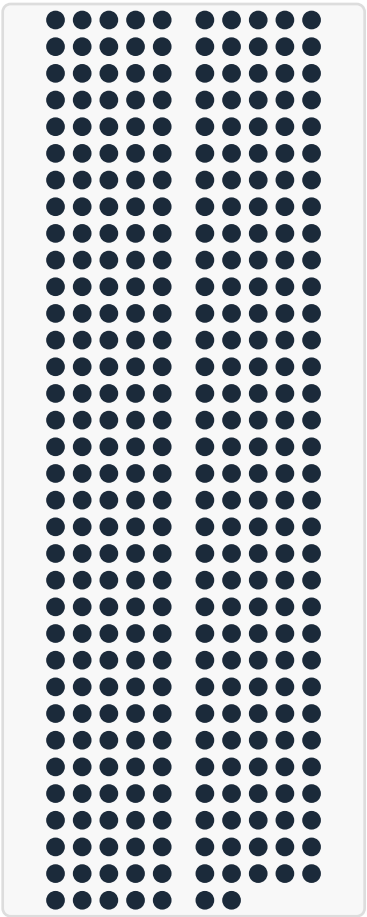

B) 336

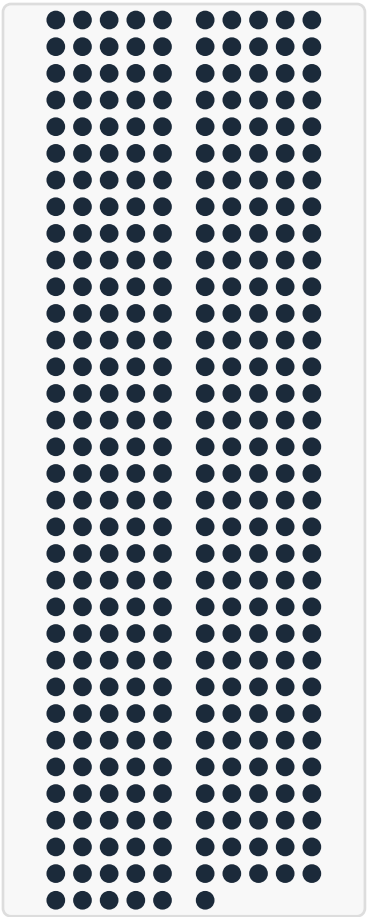

C) 338

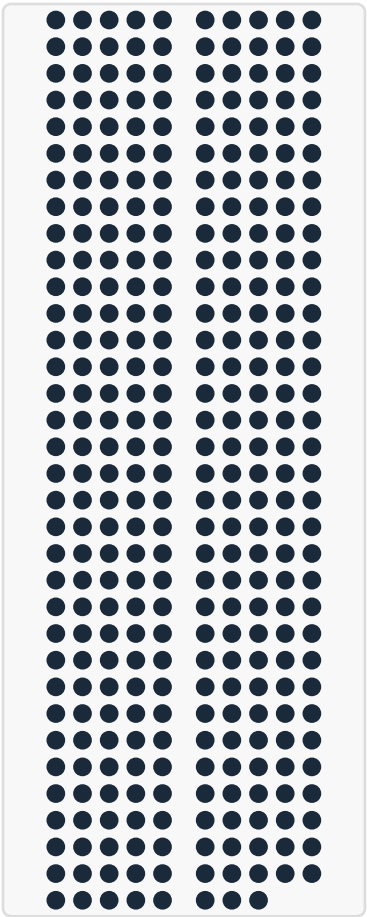

Add 100-200 — No. 1

Name: _____

9 **133 + 142 = ?**

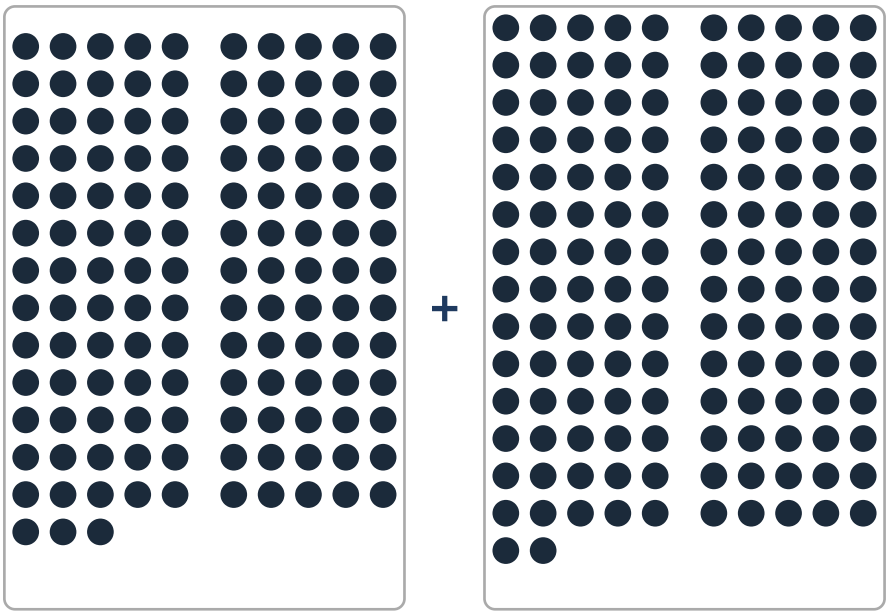

A) 272

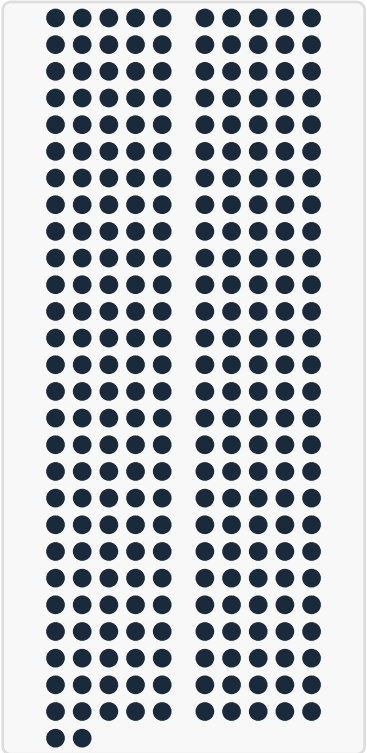

B) 278

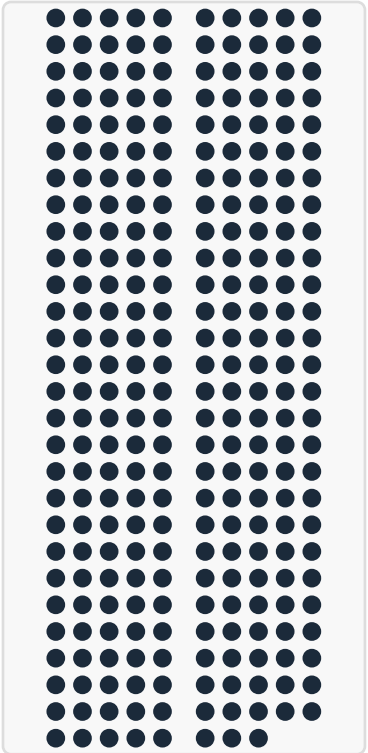

C) 275

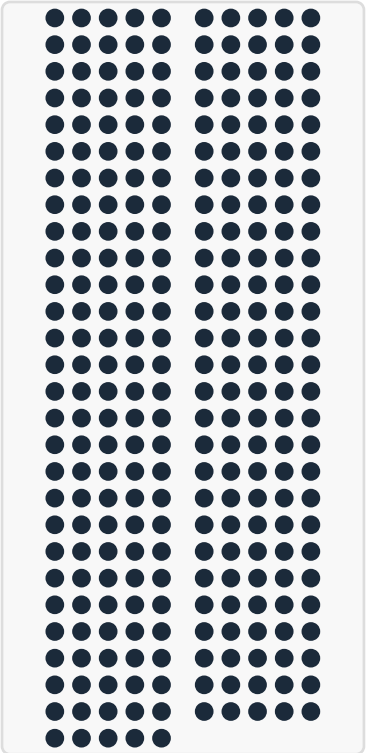

Add 100-200 — No. 1

Name: _____

10 **130 + 113 = ?**

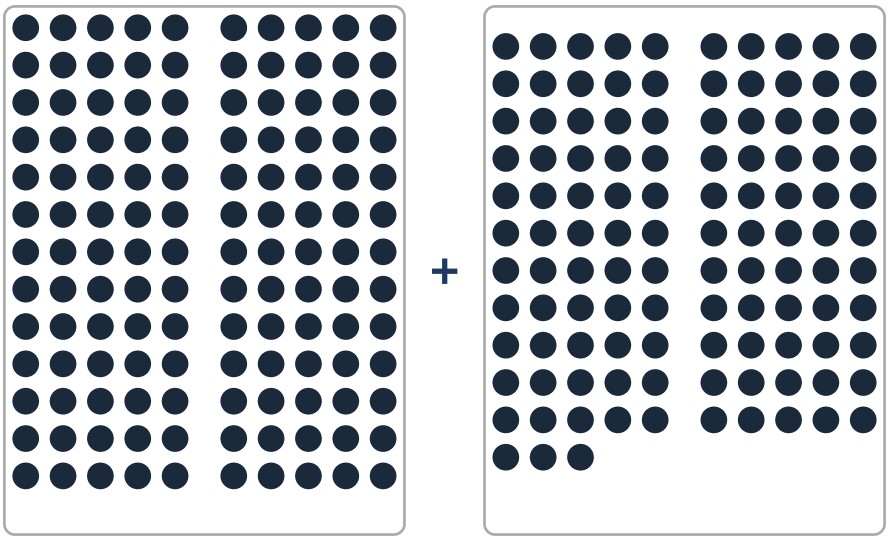

A) 241

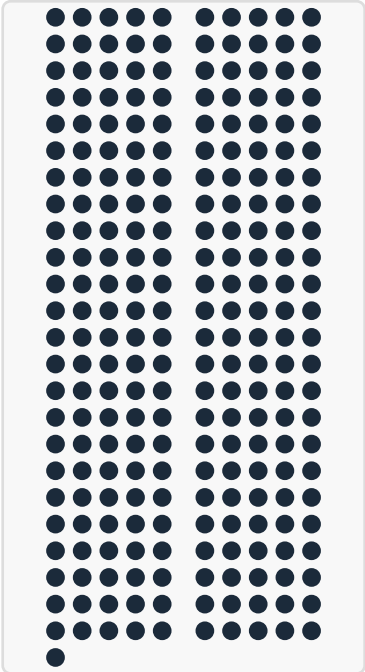

B) 243

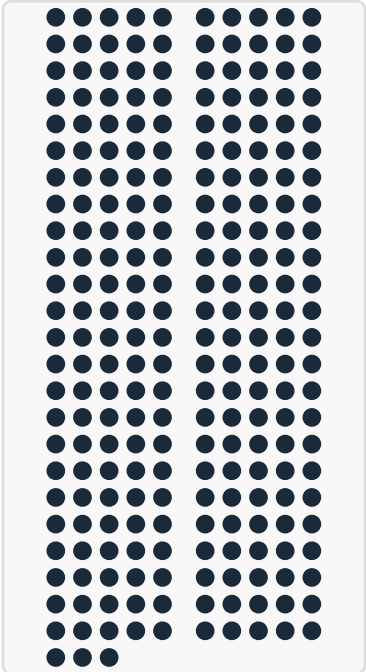

C) 240

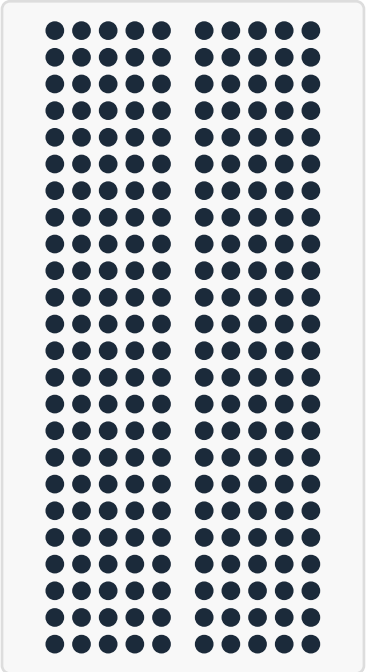

Add 100-200 — No. 1

Name: _____

11 **136 + 112 = ?**

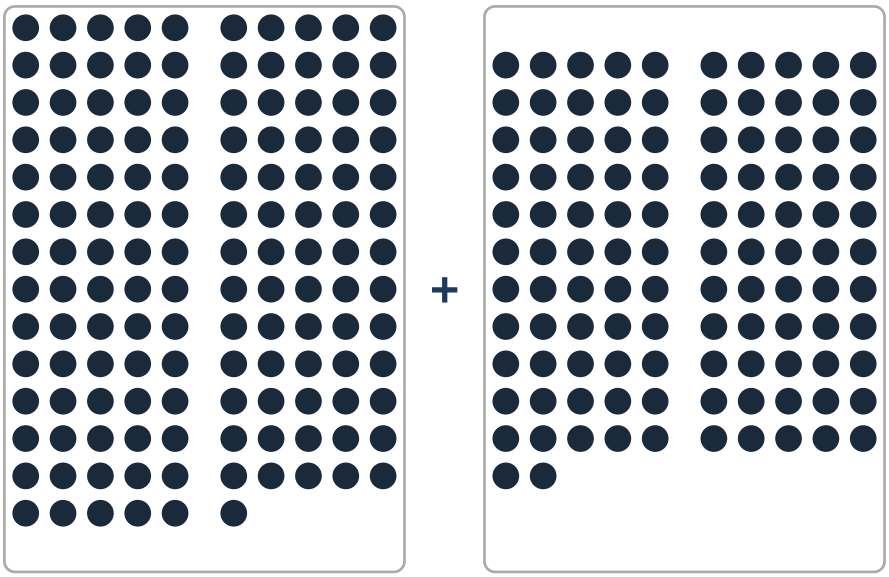

A) 249

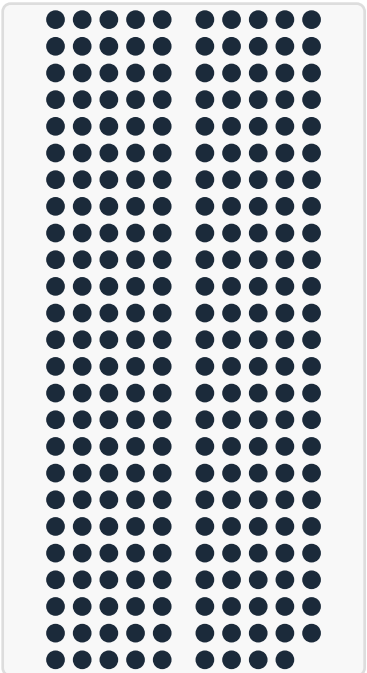

B) 248

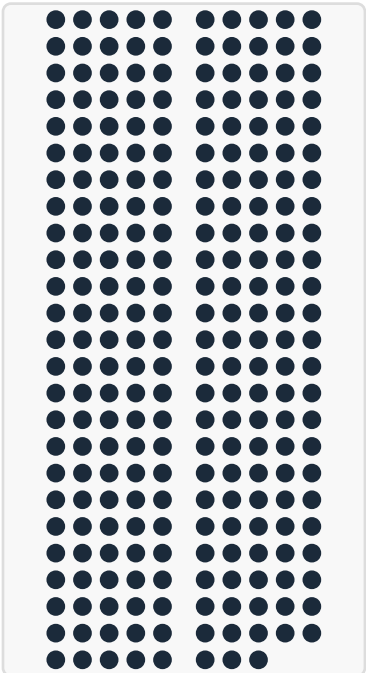

C) 245

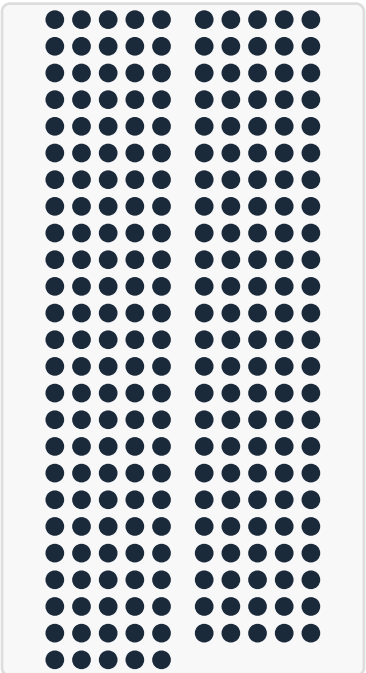

Add 100-200 — No. 1

Name: _____

12 **139 + 128 = ?**

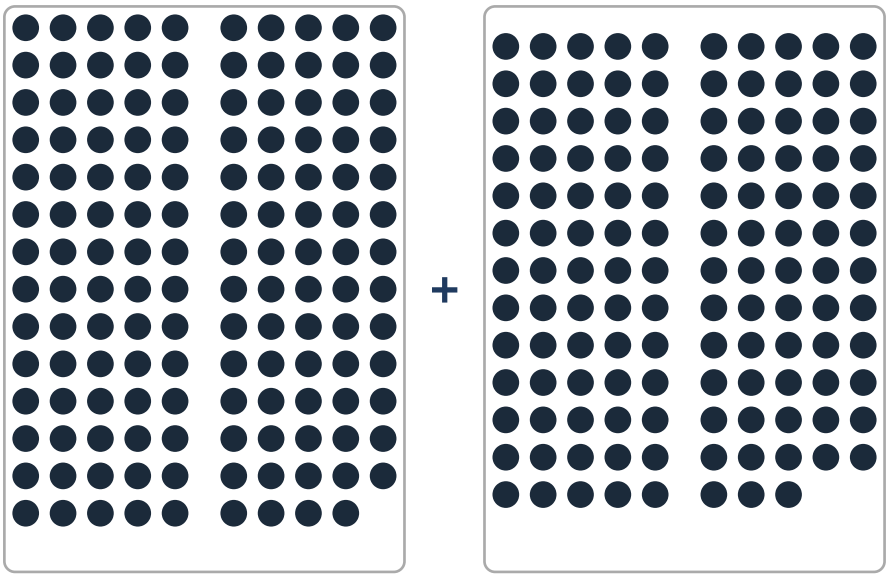

A) 269

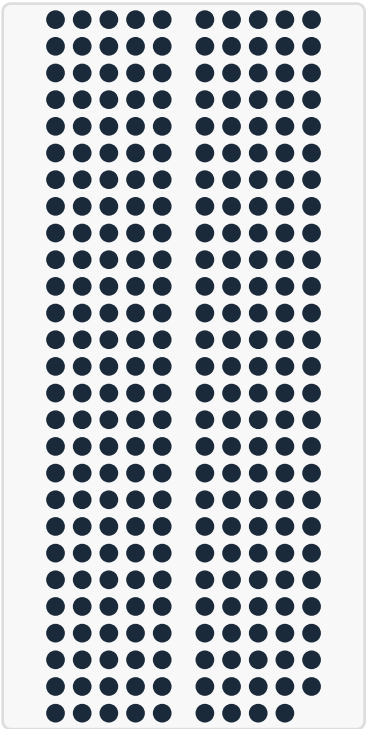

B) 267

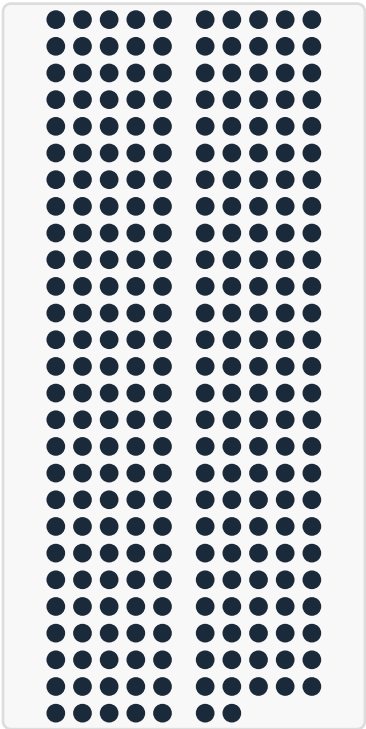

C) 266

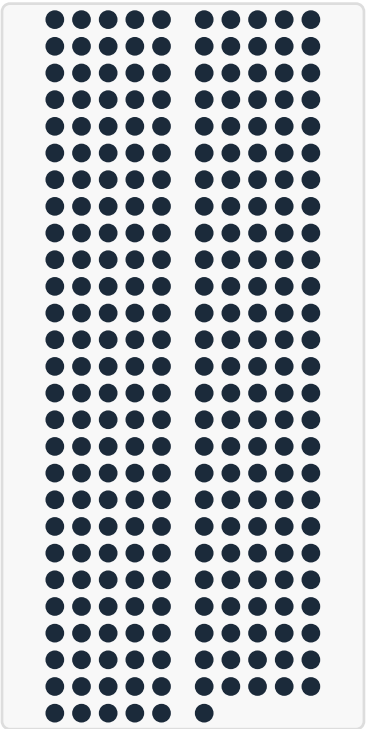

End of Add 100-200 — No. 1

Add 100-200 — No. 1 - Answer Key

1. B) 336	2. A) 288	3. C) 291	4. A) 239
5. C) 269	6. B) 325	7. B) 313	8. C) 338
9. C) 275	10. B) 243	11. B) 248	12. B) 267

Add 100-200

No. 2

12 Questions

Operations: Addition

Range: 100-200

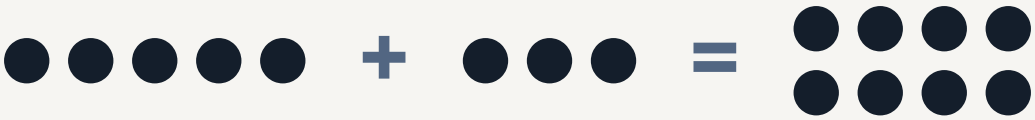

Supporting Differentiated Learning in Numeracy

Structured practice that supports skill development, growth, and confidence.

[1] Based on research into differentiated instruction and numeracy progression.

Add 100-200 — No. 2

Name: _____

1 **123 + 155 = ?**

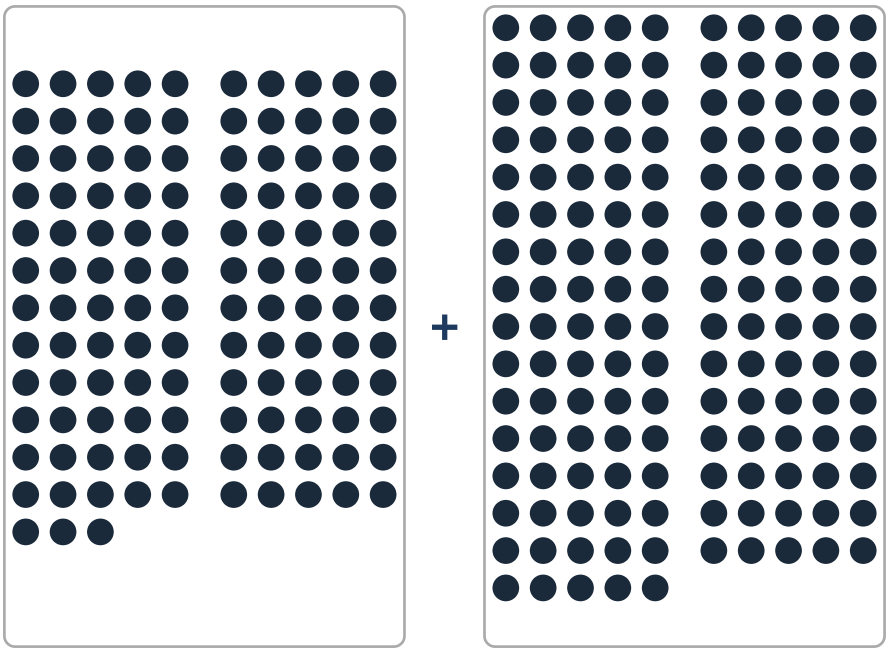

A) 278

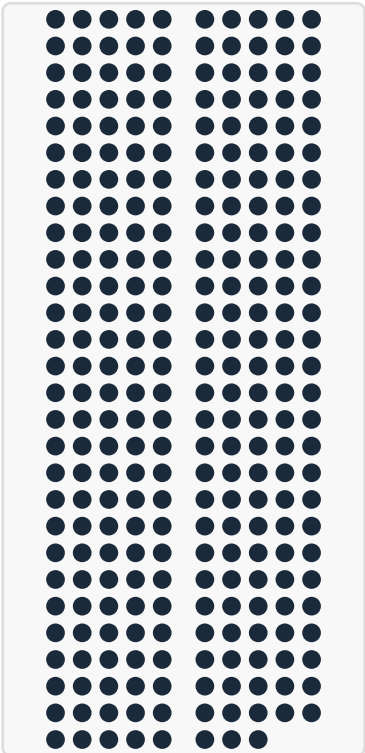

B) 277

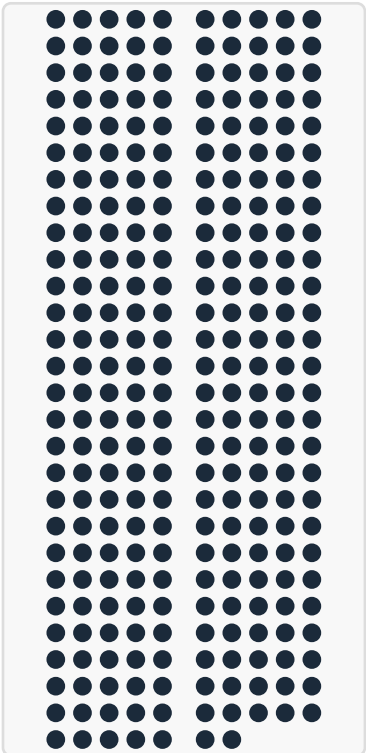

C) 275

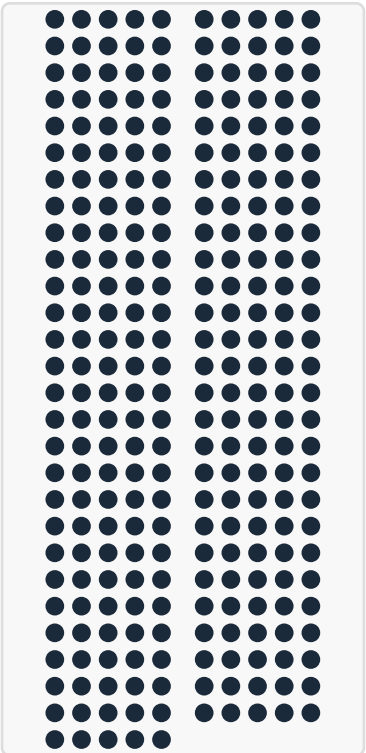

Add 100-200 — No. 2

Name: _____

2 **174 + 199 = ?**

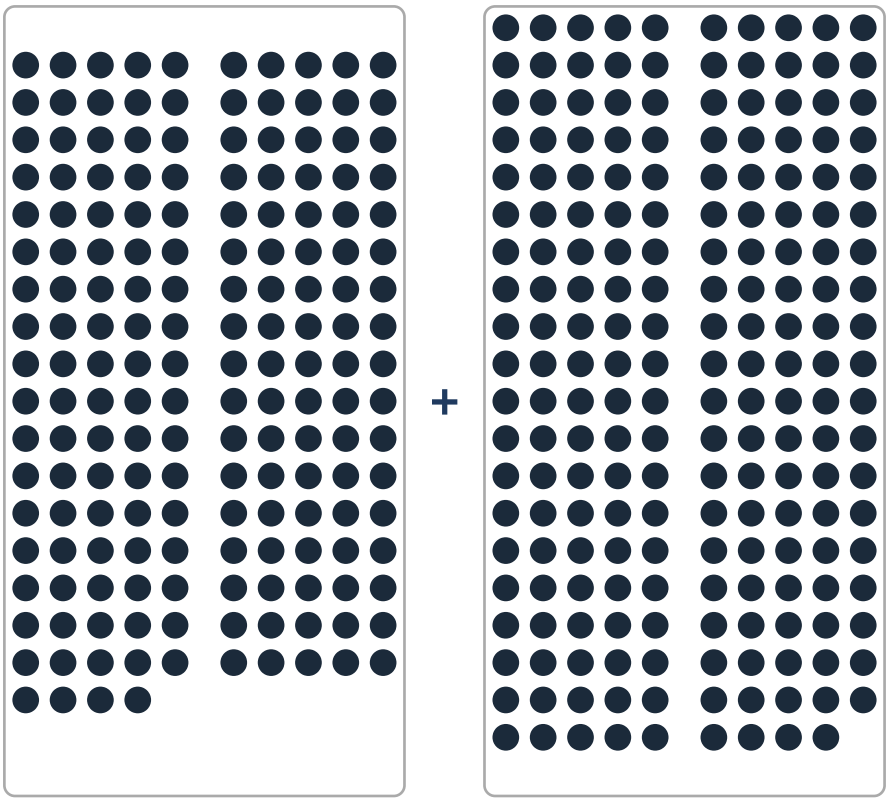

A) 375

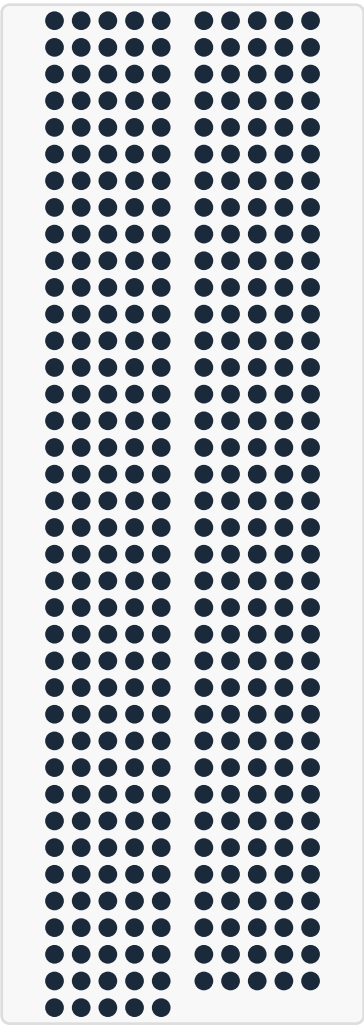

B) 371

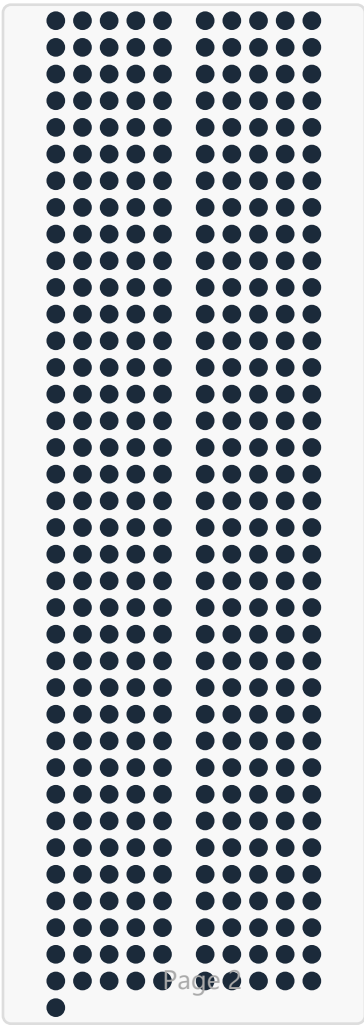

C) 373

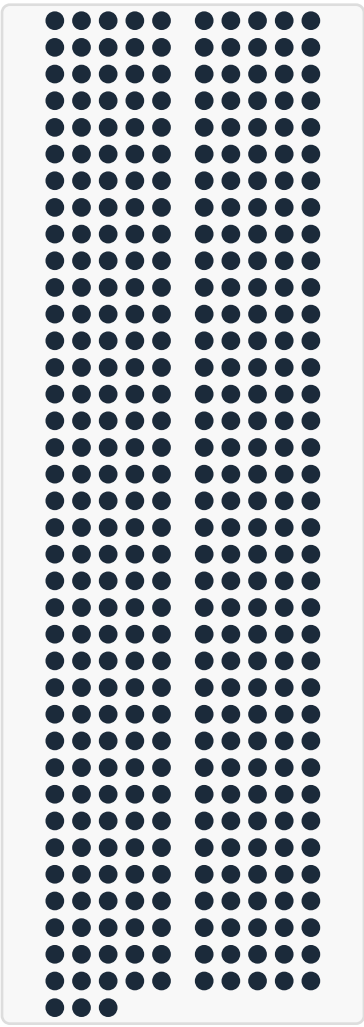

Add 100-200 — No. 2

Name: _____

3 **109 + 139 = ?**

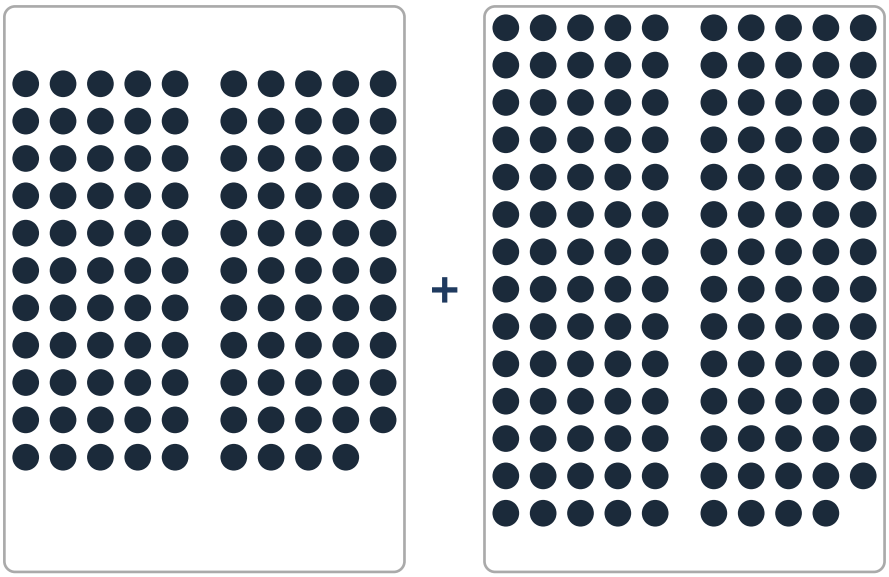

A) 250

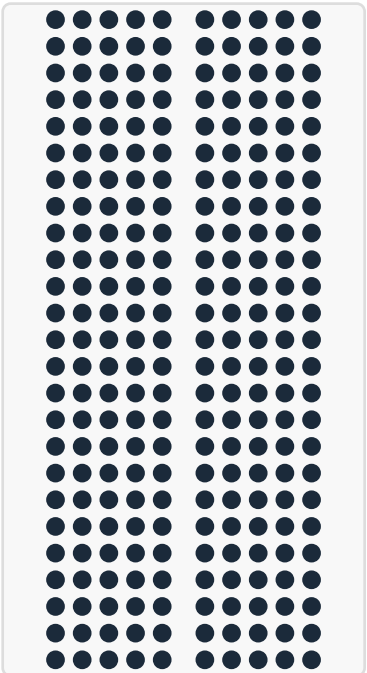

B) 248

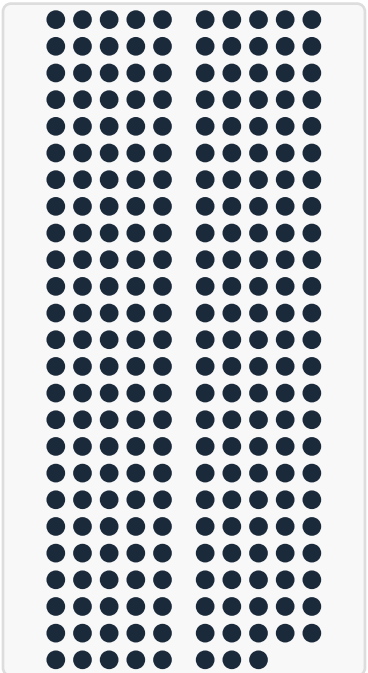

C) 249

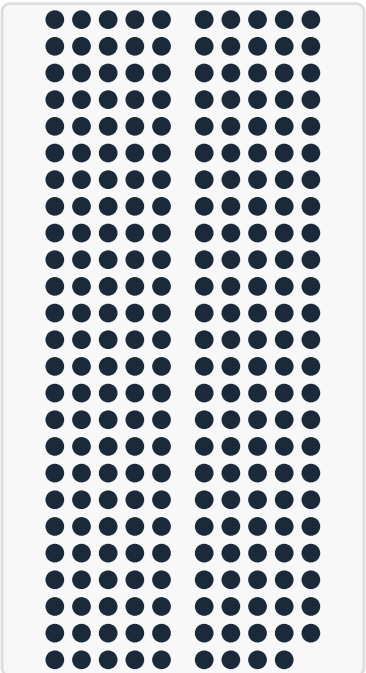

Add 100-200 — No. 2

Name: _____

4 **127 + 104 = ?**

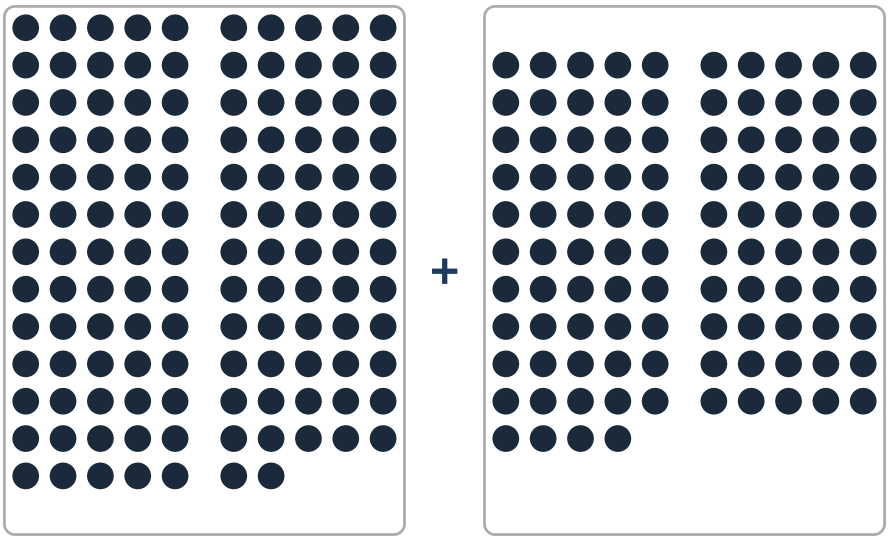

A) 231

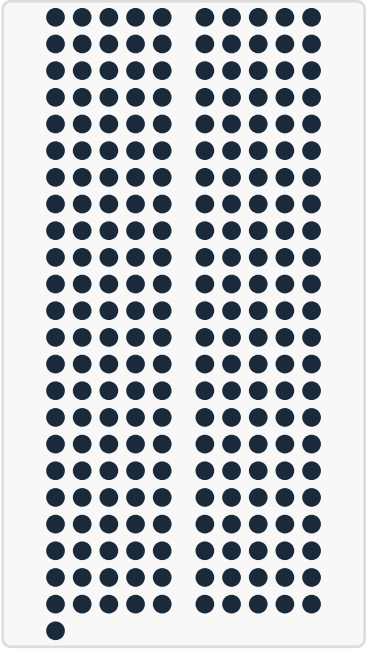

B) 234

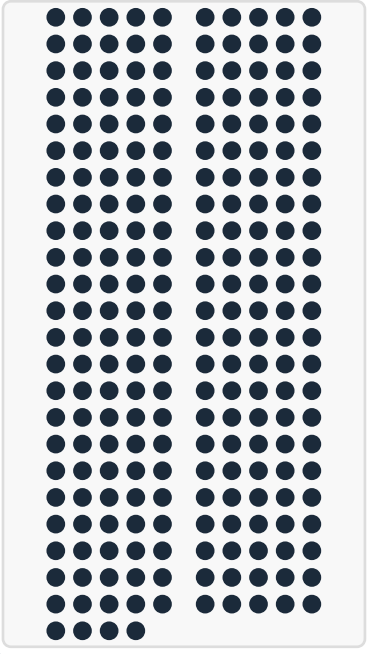

C) 232

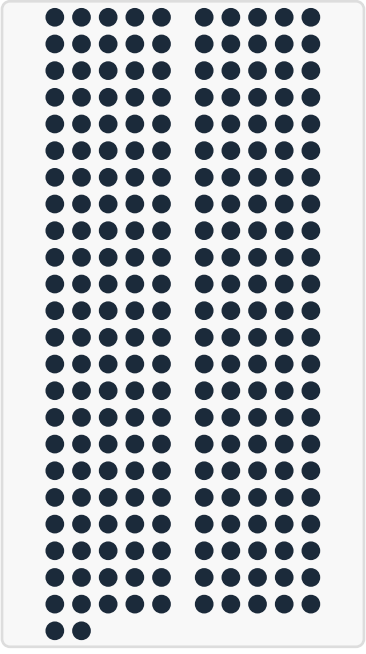

Add 100-200 — No. 2

Name: _____

5 185 + 182 = ?

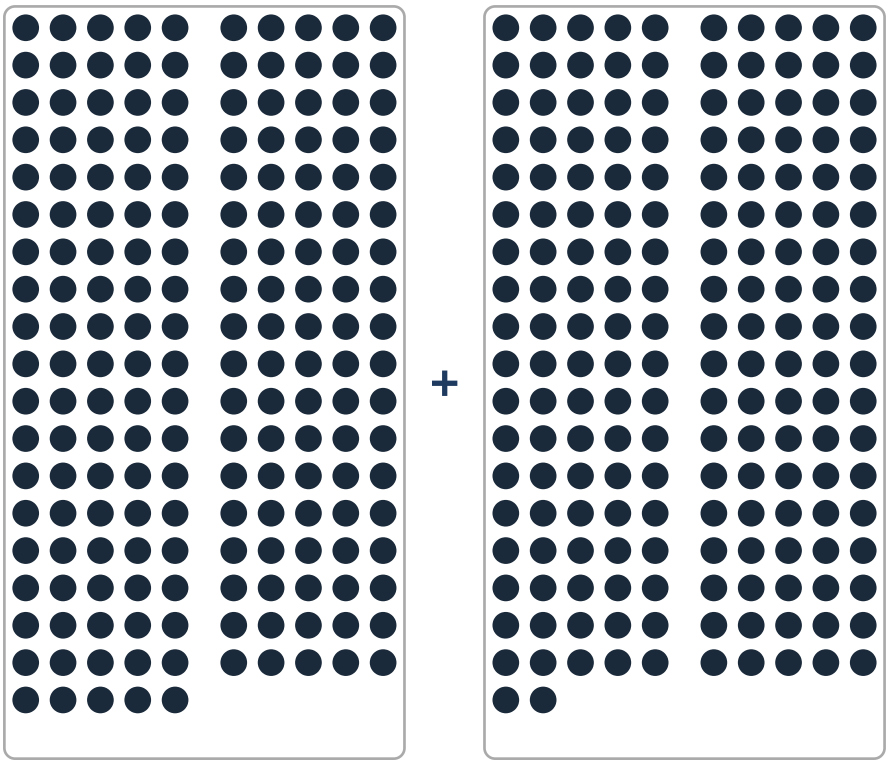

A) 365

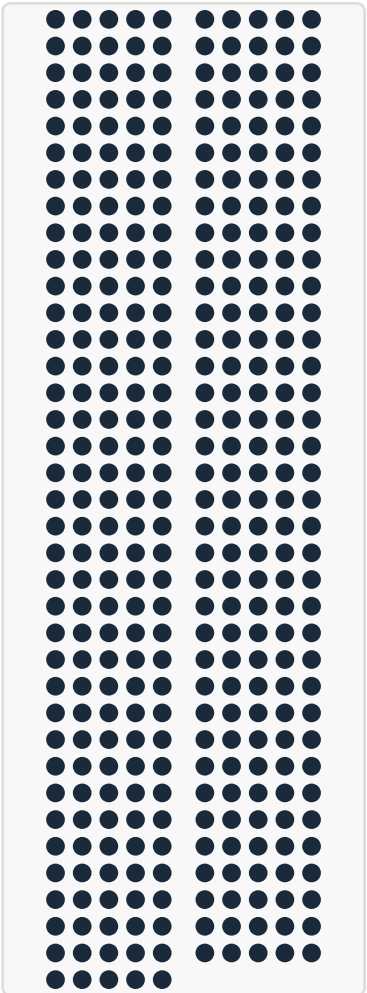

B) 370

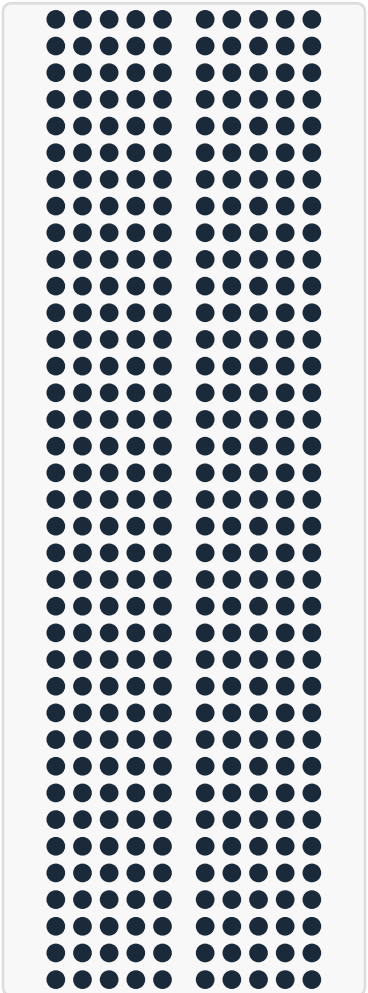

C) 367

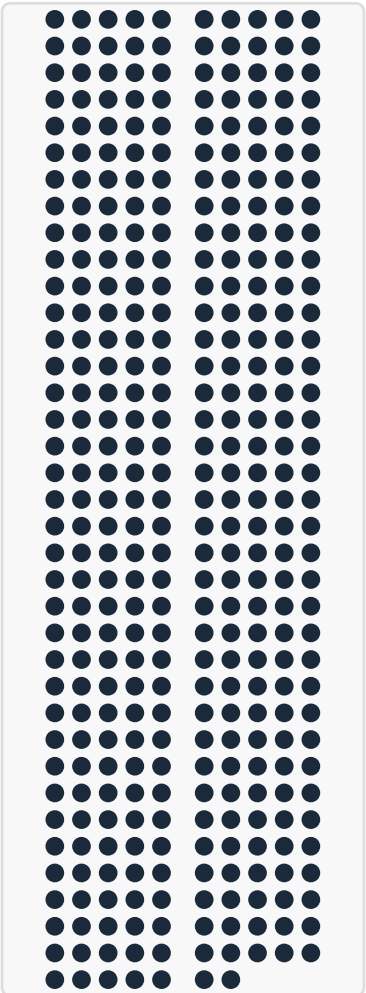

Add 100-200 — No. 2

Name: _____

6 **104 + 120 = ?**

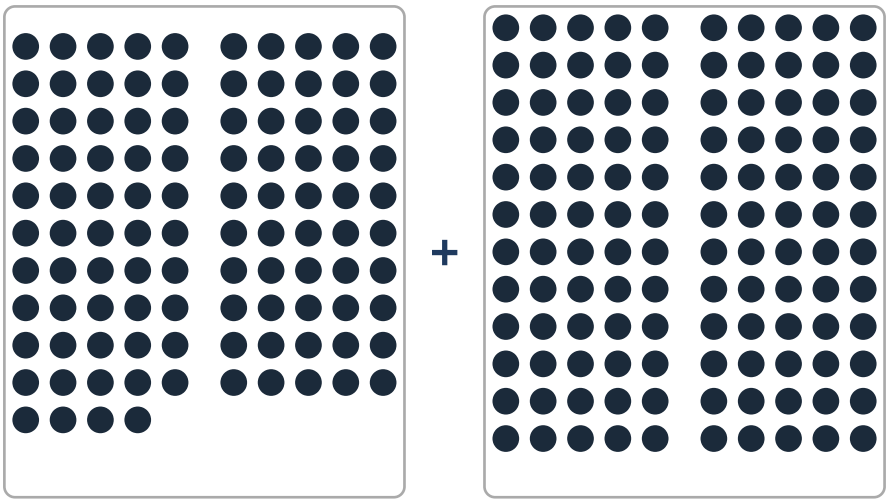

A) 225

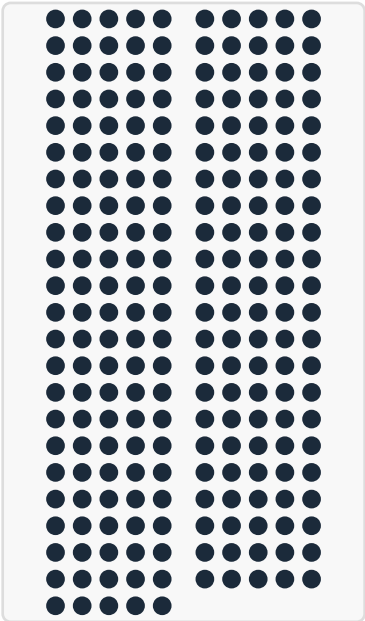

B) 226

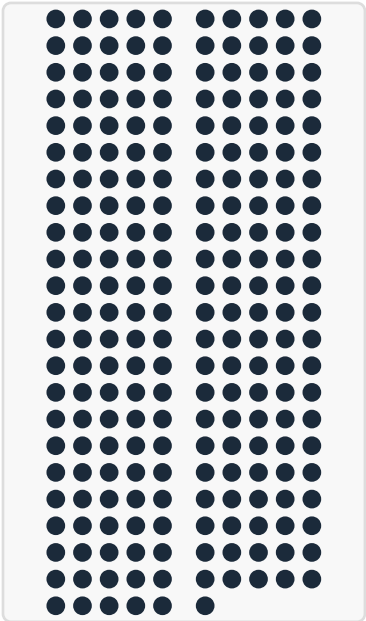

C) 224

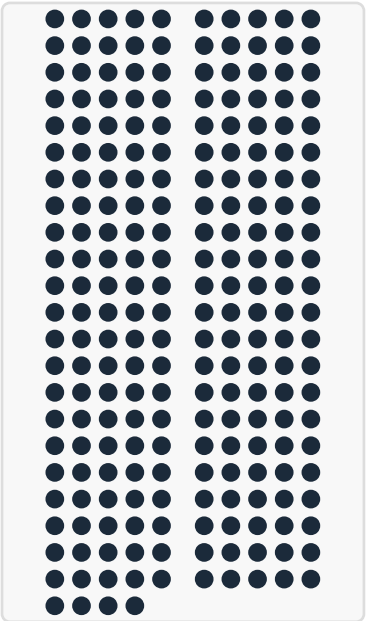

Add 100-200 — No. 2

Name: _____

7 **148 + 129 = ?**

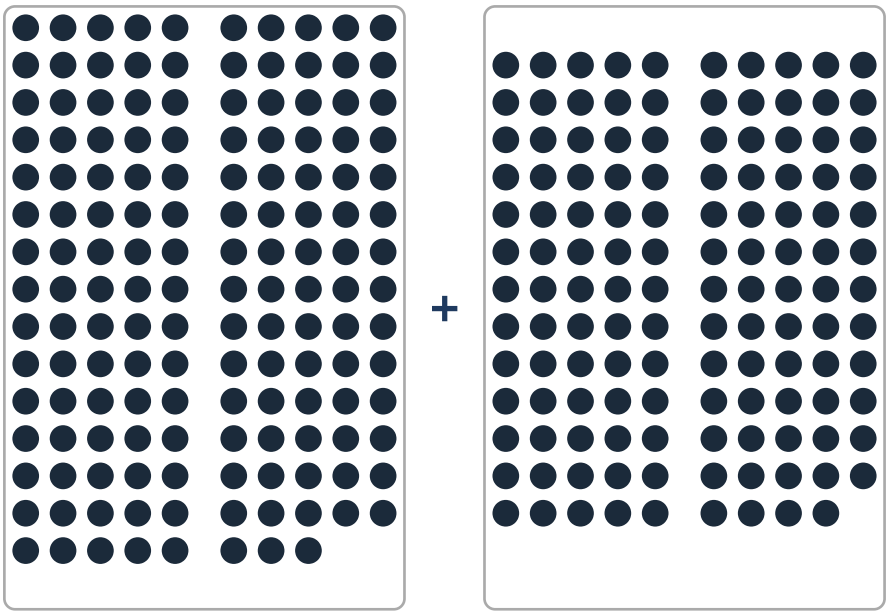

A) 278

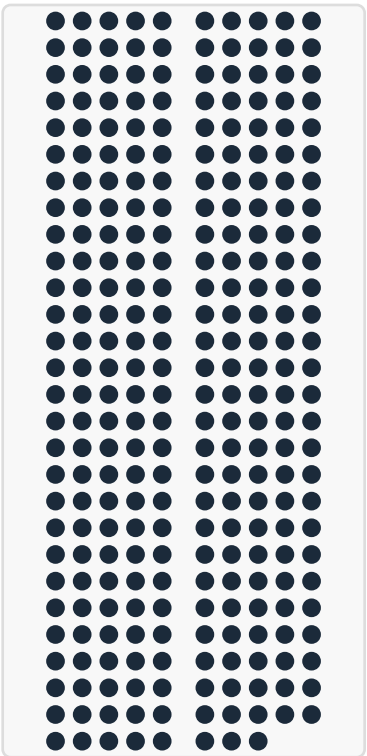

B) 279

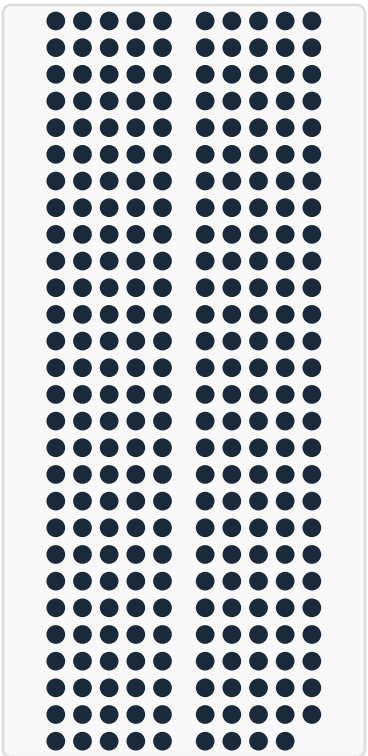

C) 277

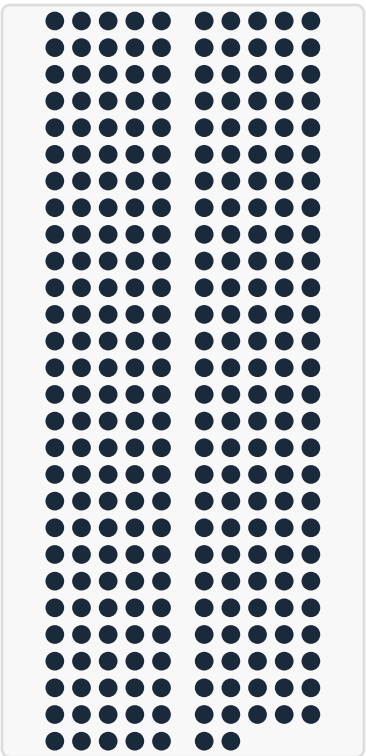

Add 100-200 — No. 2

Name: _____

8 **178 + 128 = ?**

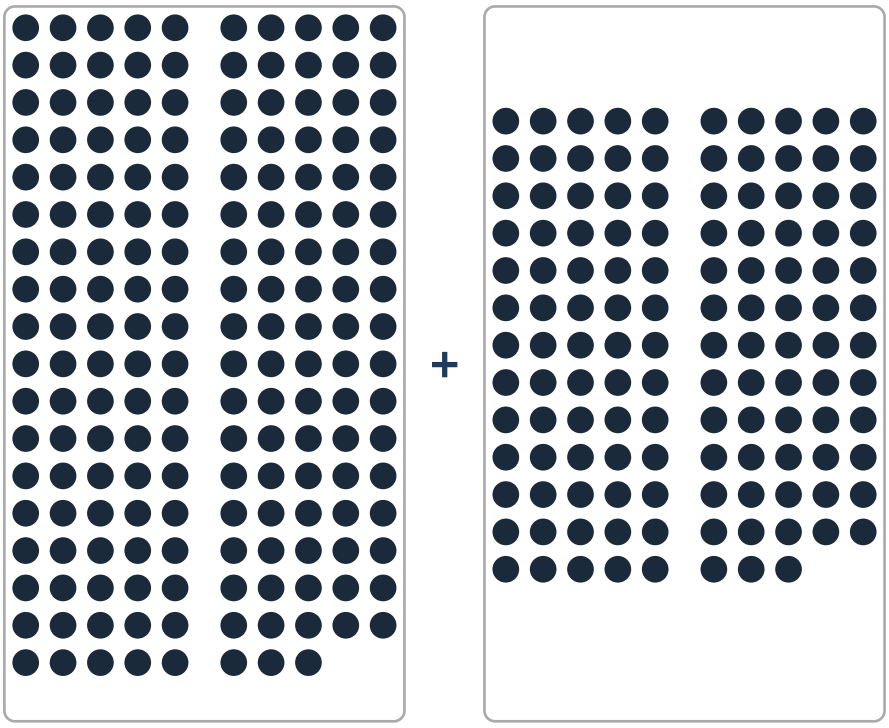

A) 307

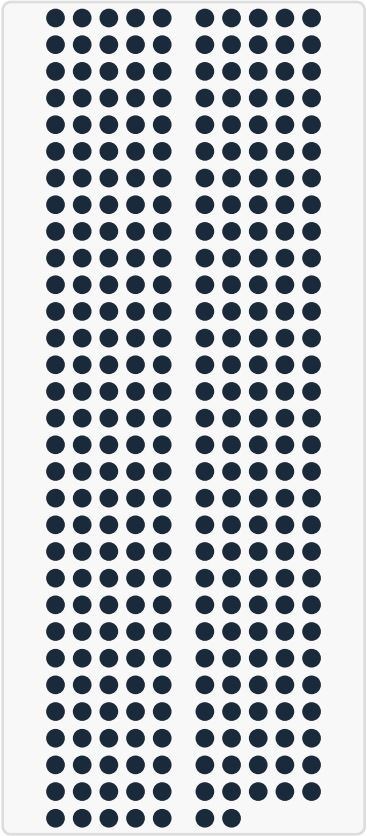

B) 304

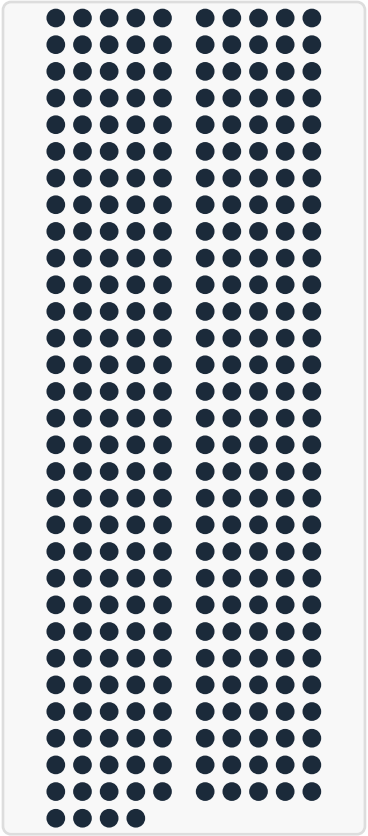

C) 306

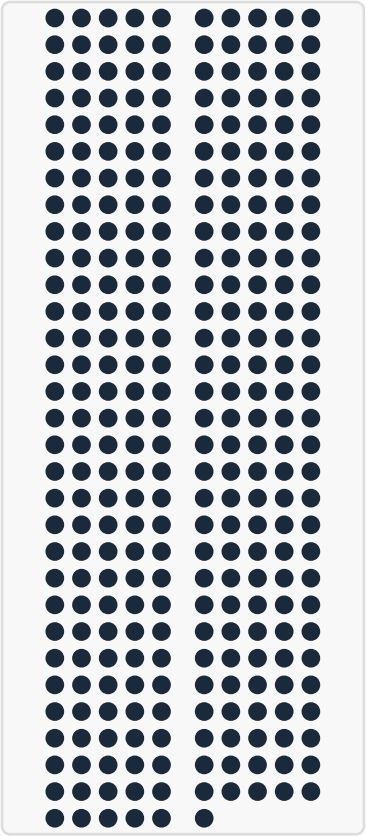

Add 100-200 — No. 2

Name: _____

9 **169 + 162 = ?**

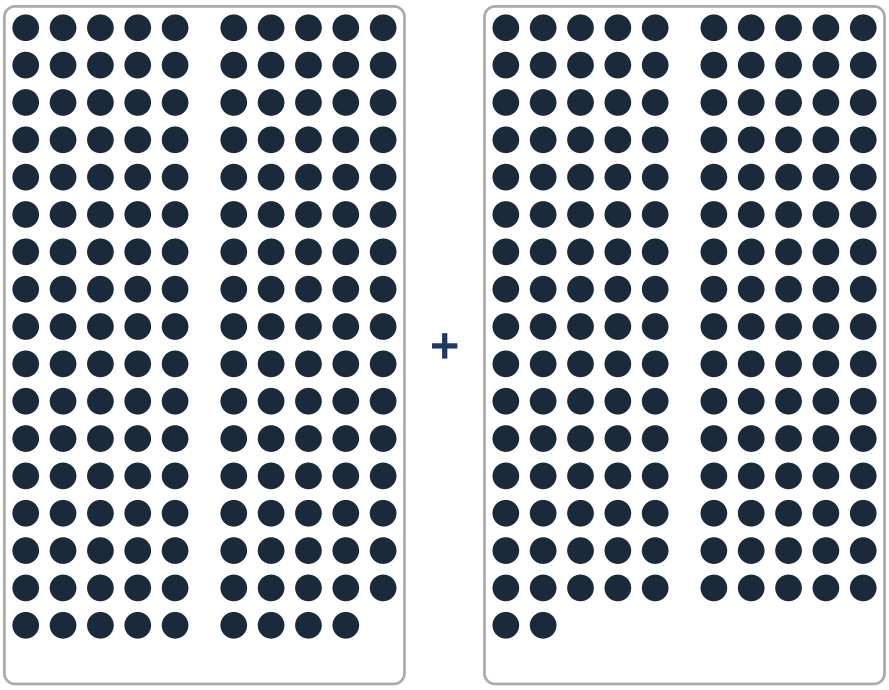

A) 334

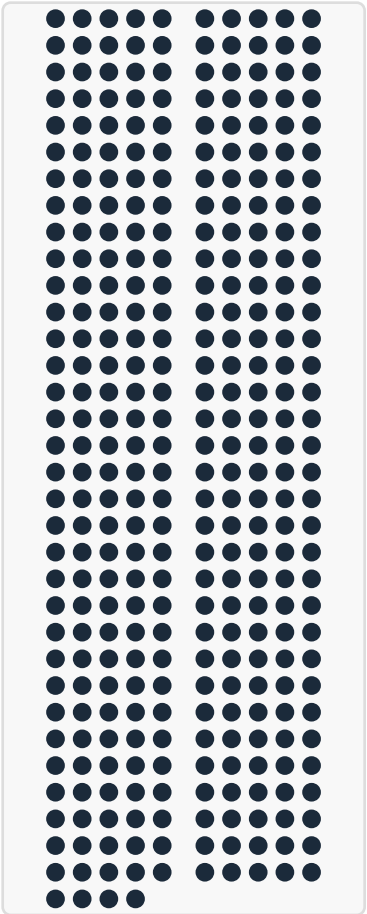

B) 331

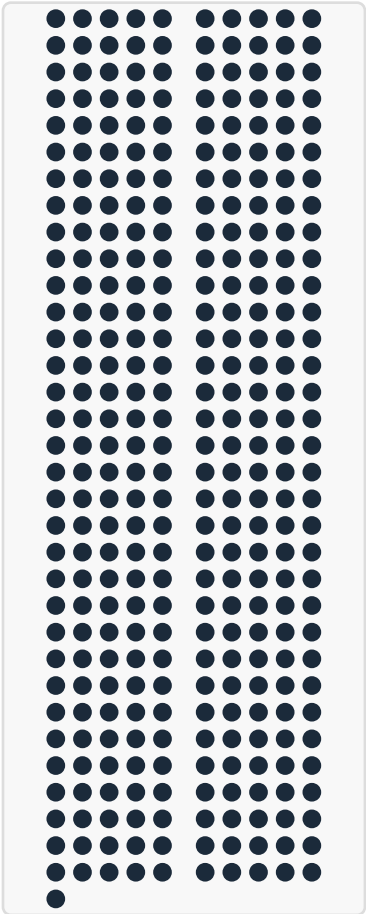

C) 330

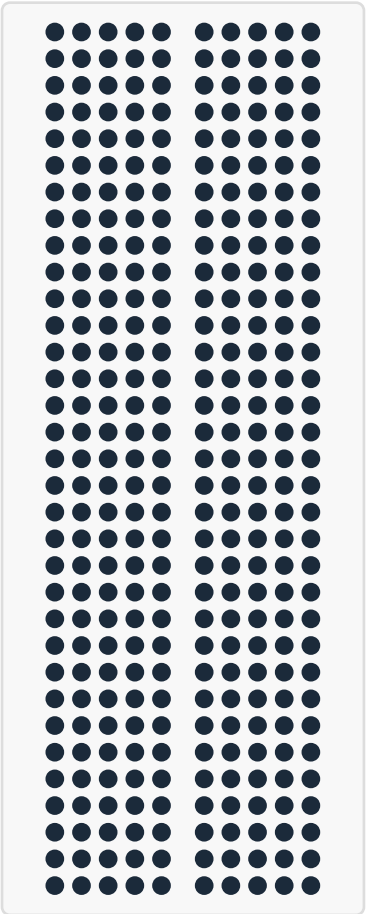

Add 100-200 — No. 2

Name: _____

10 **181 + 155 = ?**

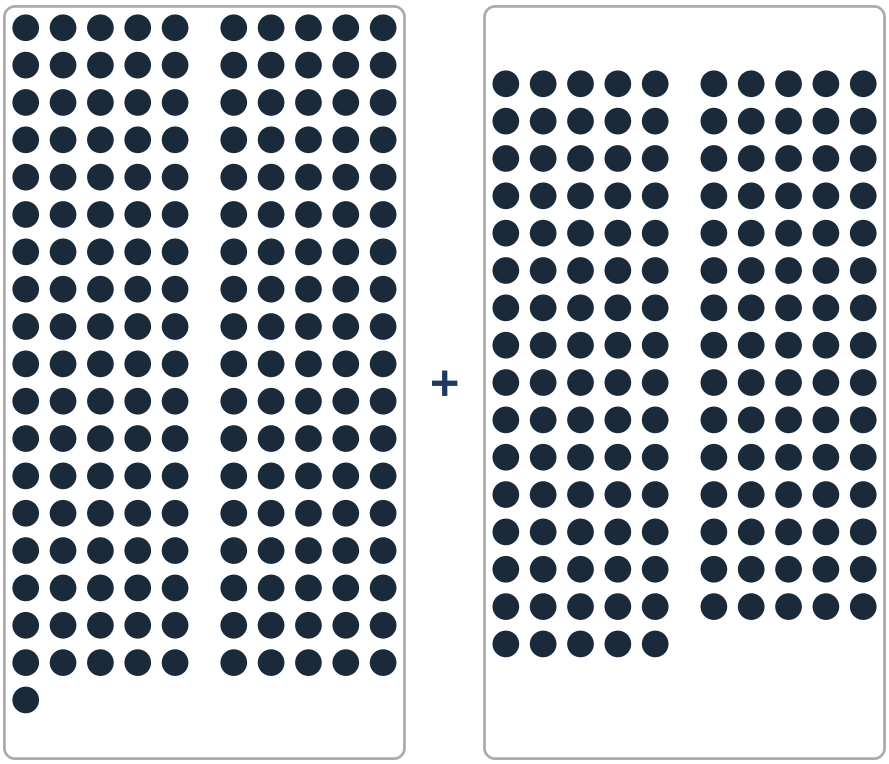

A) 333

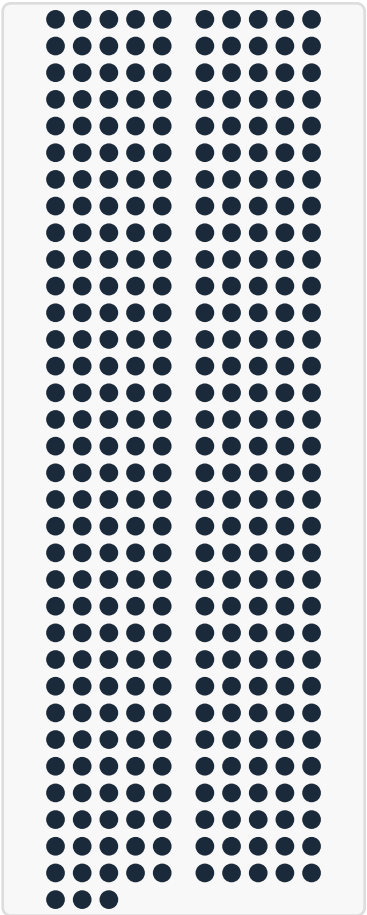

B) 334

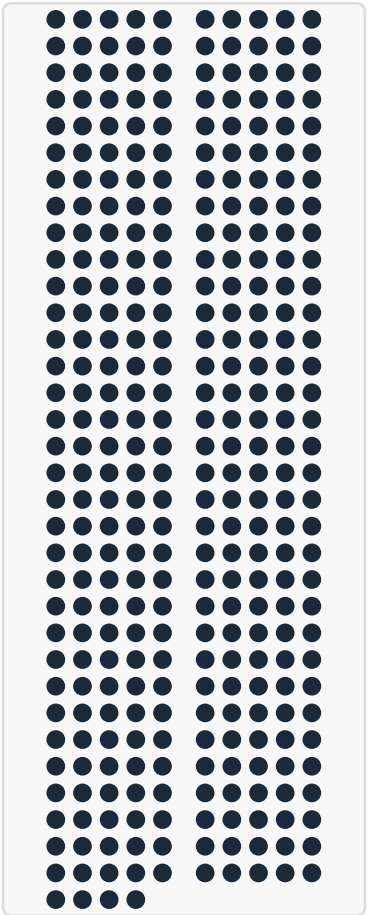

C) 336

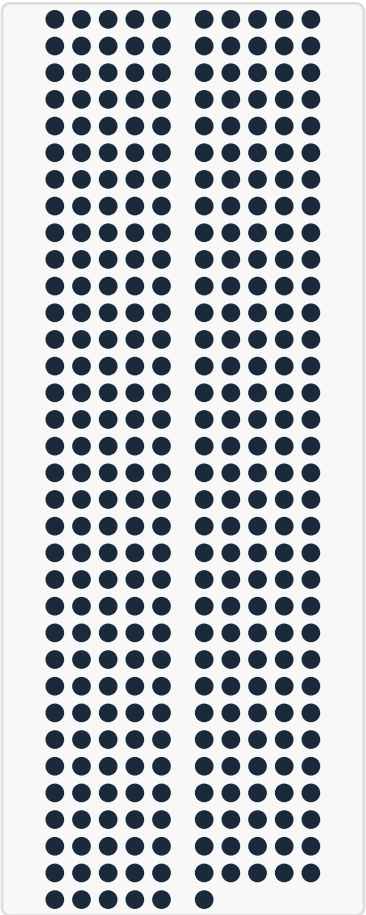

Add 100-200 — No. 2

Name: _____

11 **117 + 189 = ?**

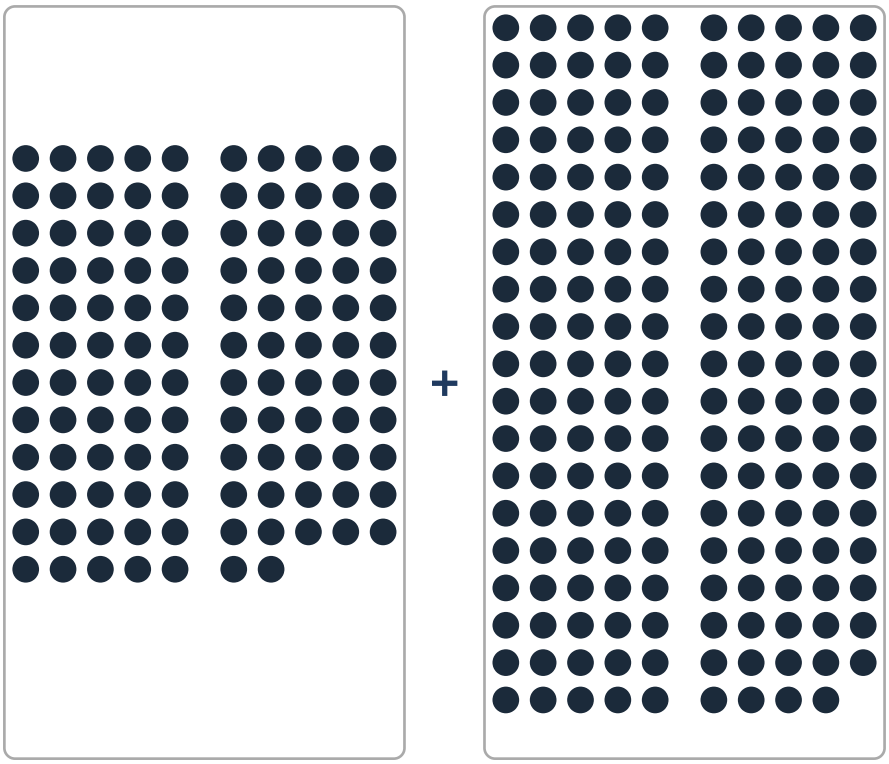

A) 307

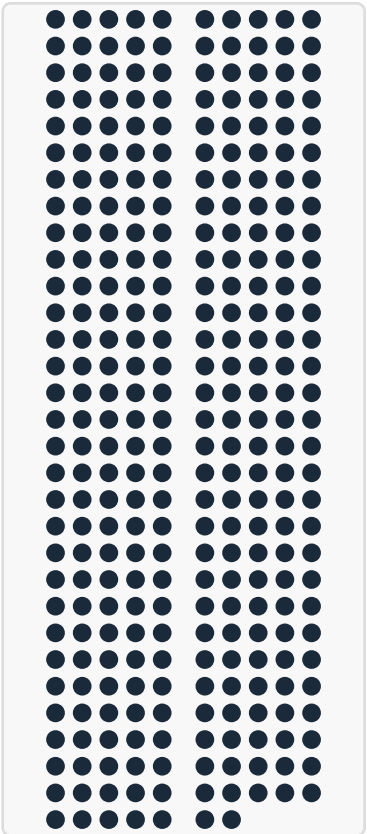

B) 306

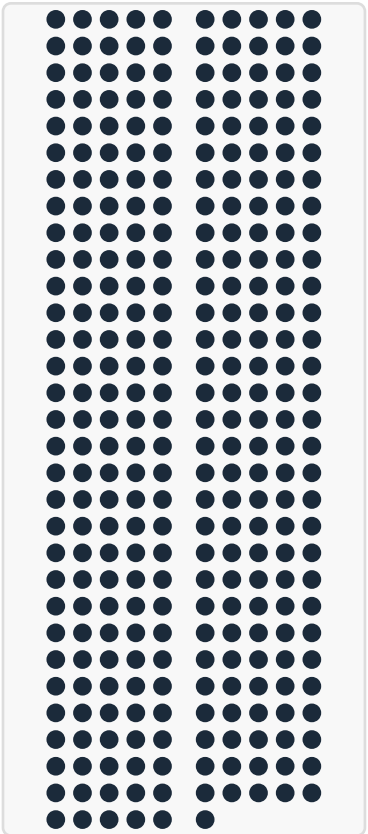

C) 303

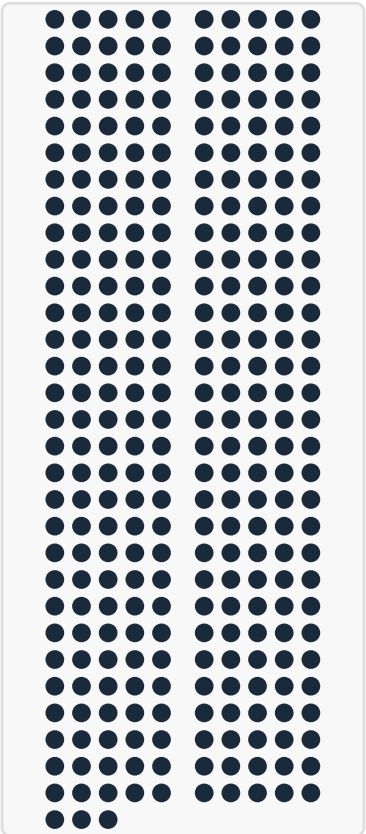

Add 100-200 — No. 2

Name: _____

12 **161 + 185 = ?**

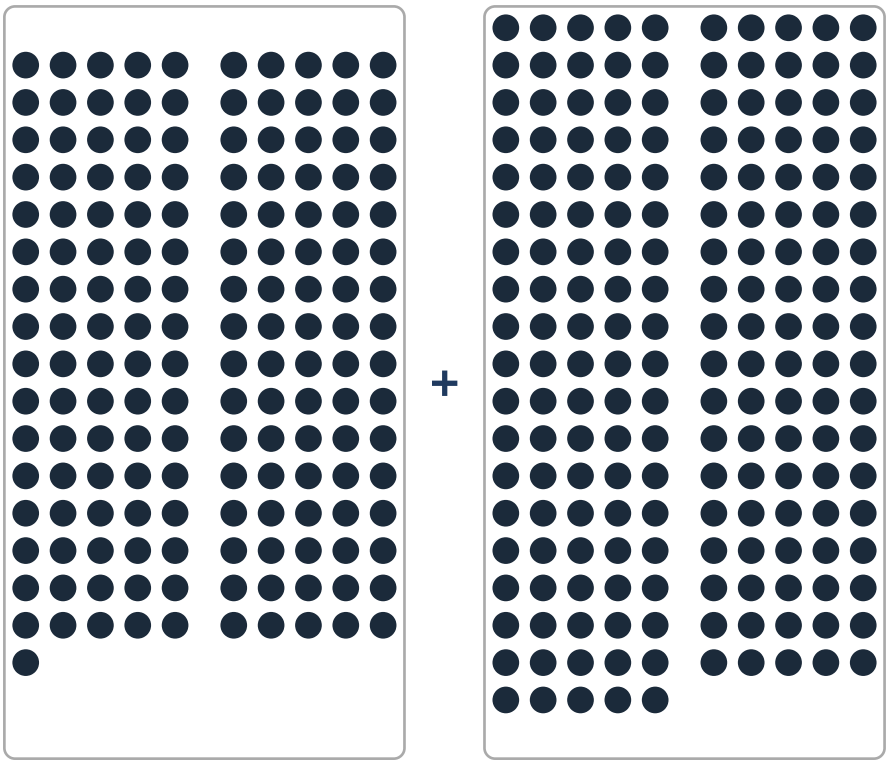

A) 346

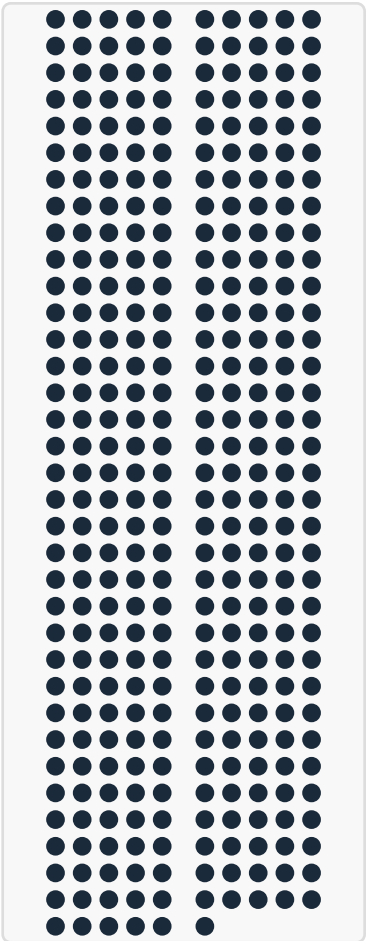

B) 347

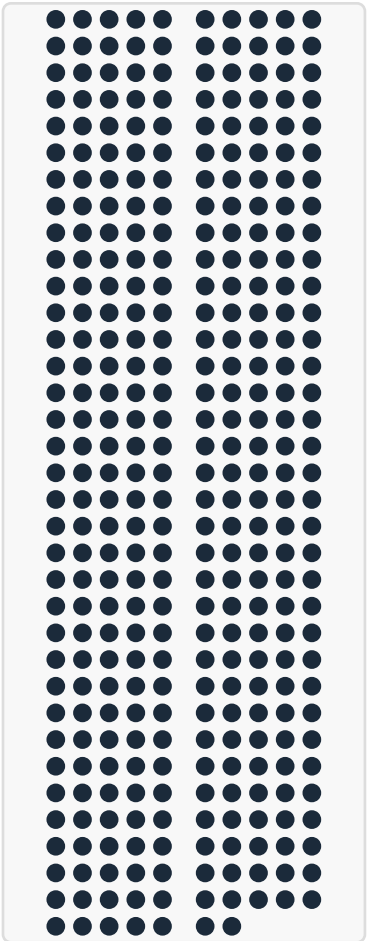

C) 344

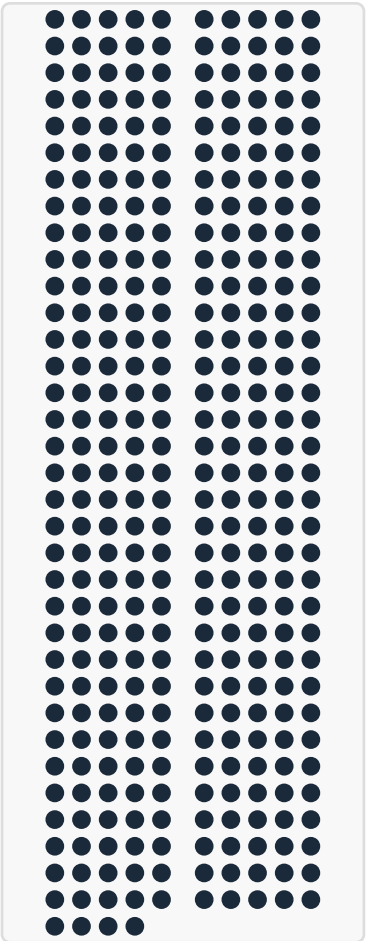

End of Add 100-200 — No. 2

Add 100-200 — No. 2 - Answer Key

1. A) 278	2. C) 373	3. B) 248	4. A) 231
5. C) 367	6. C) 224	7. C) 277	8. C) 306
9. B) 331	10. C) 336	11. B) 306	12. A) 346

Add 100-200

No. 3

12 Questions

Operations: Addition

Range: 100-200

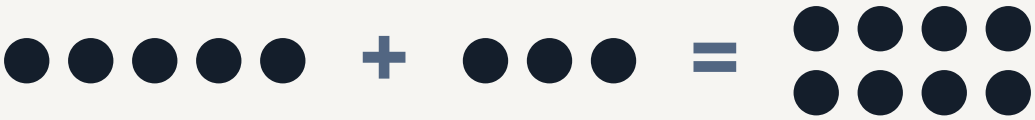

Supporting Differentiated Learning in Numeracy

Structured practice that supports skill development, growth, and confidence.

[1] Based on research into differentiated instruction and numeracy progression.

Add 100-200 — No. 3

Name: _____

1 **119 + 115 = ?**

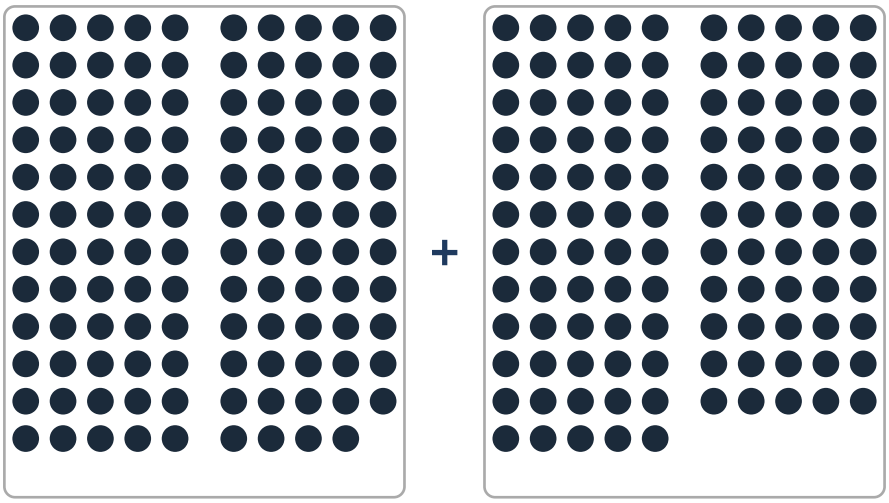

A) 234

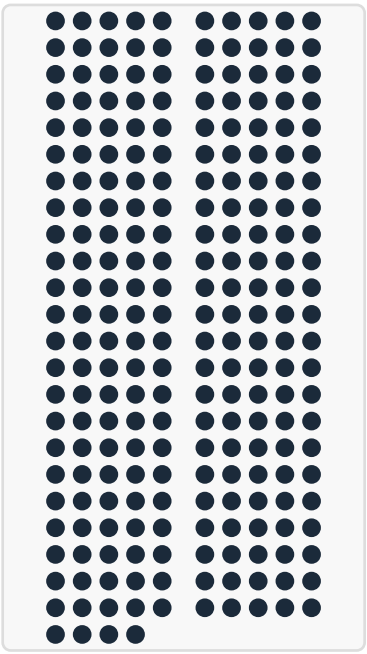

B) 236

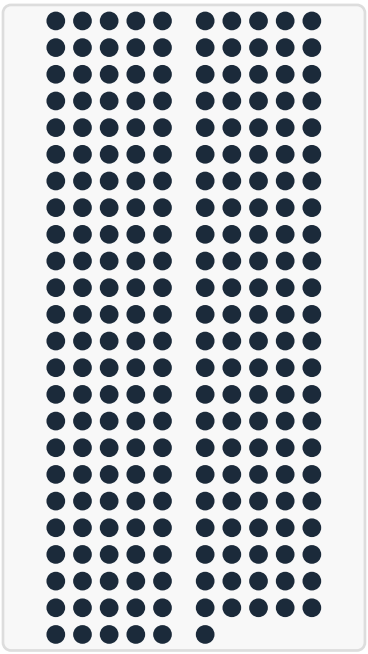

C) 235

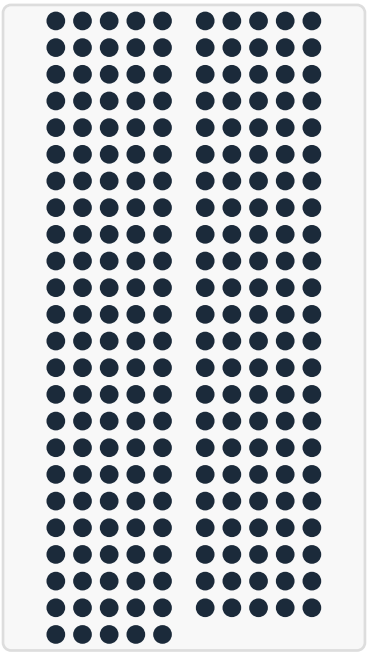

Add 100-200 — No. 3

Name: _____

2 **134 + 154 = ?**

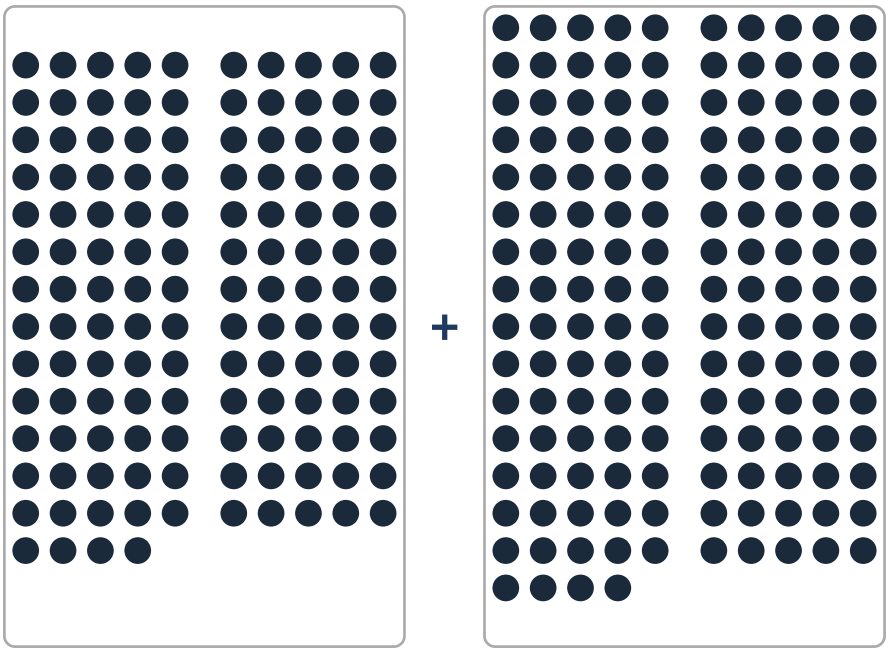

A) 286

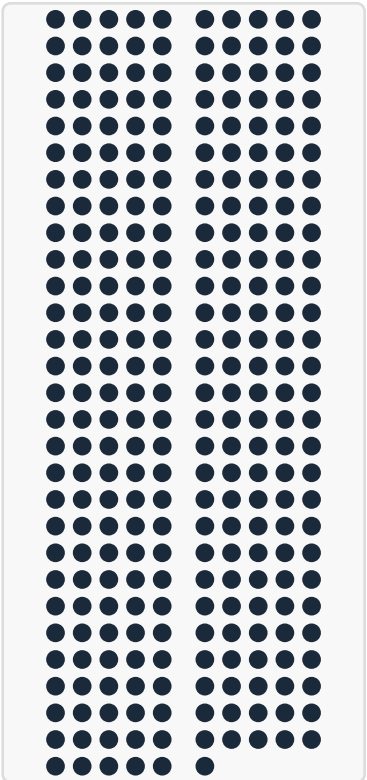

B) 288

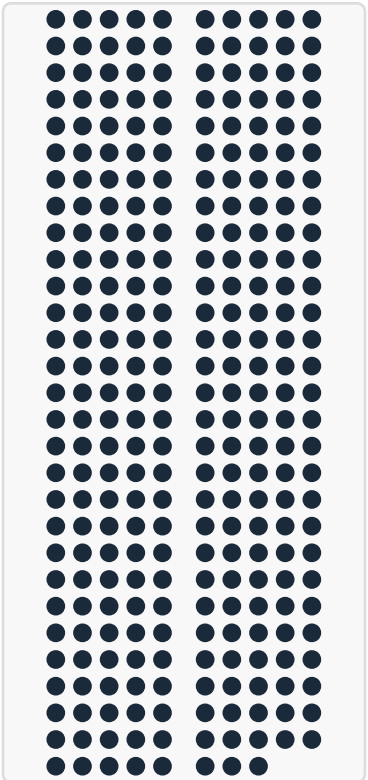

C) 290

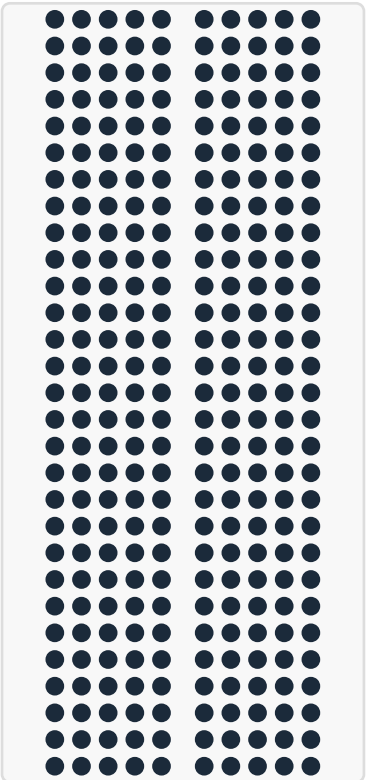

Add 100-200 — No. 3

Name: _____

3 192 + 175 = ?

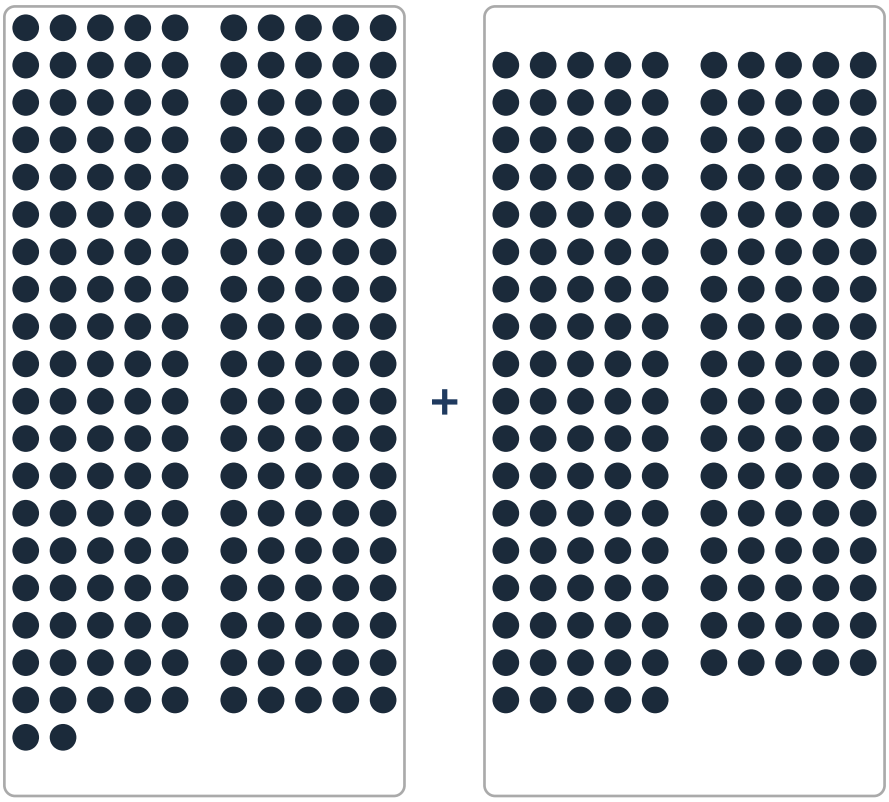

A) 370

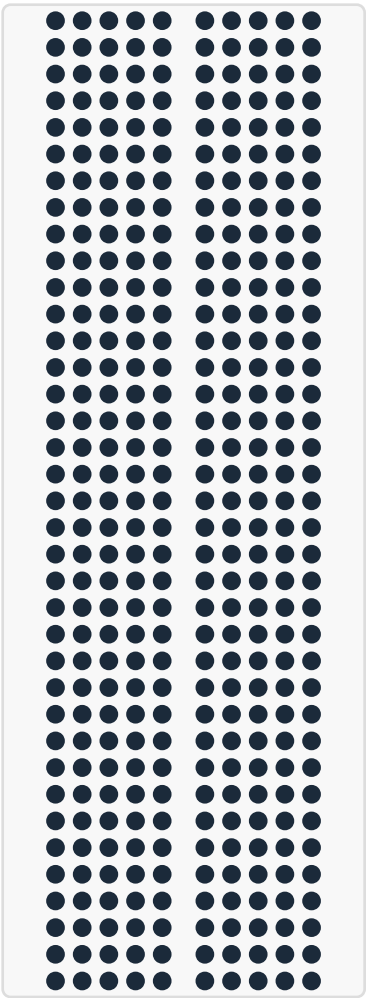

B) 367

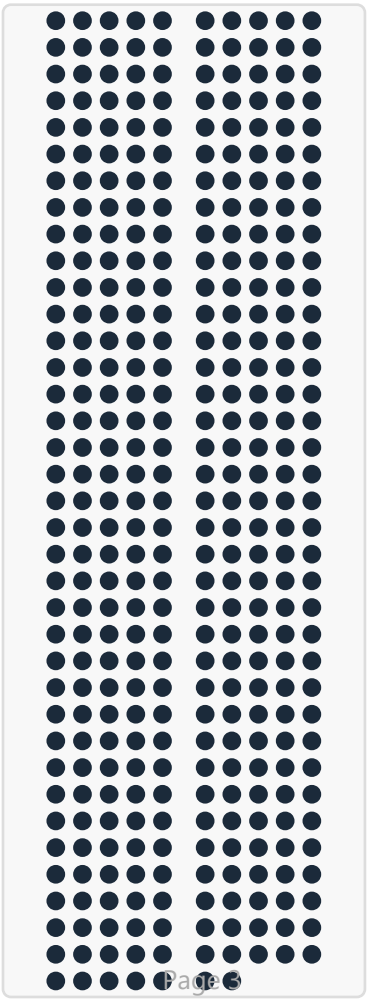

C) 364

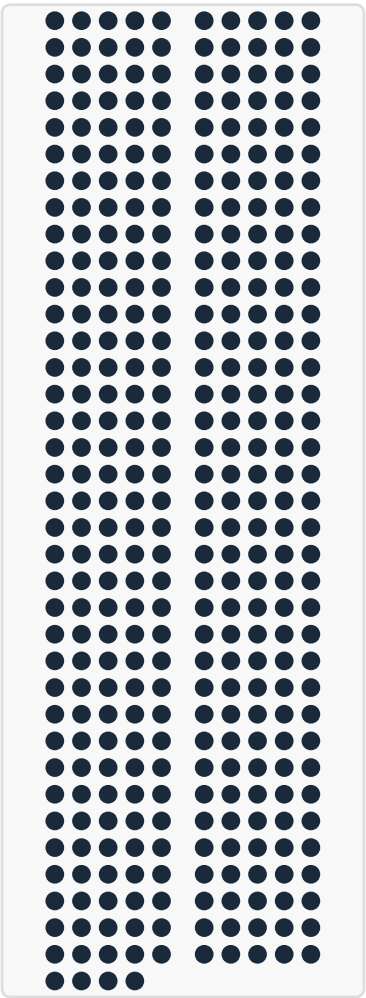

Add 100-200 — No. 3

Name: _____

4 **129 + 109 = ?**

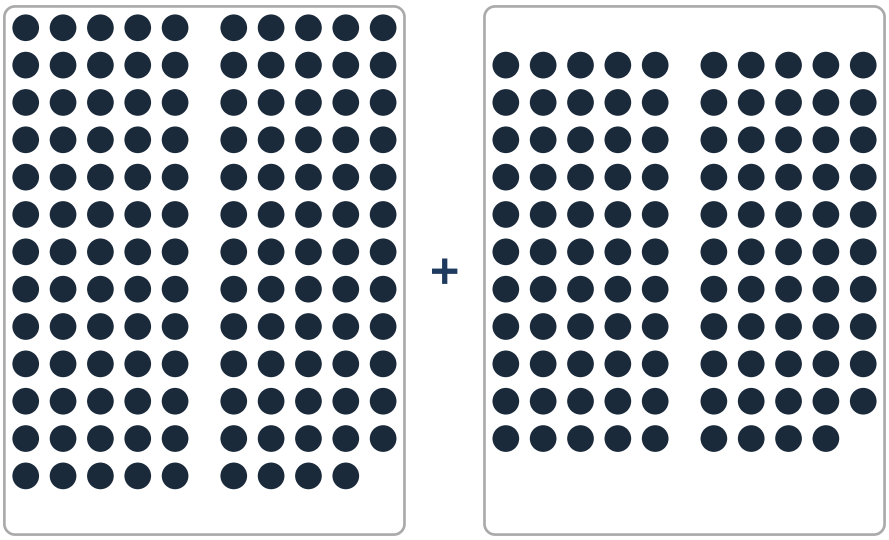

A) 240

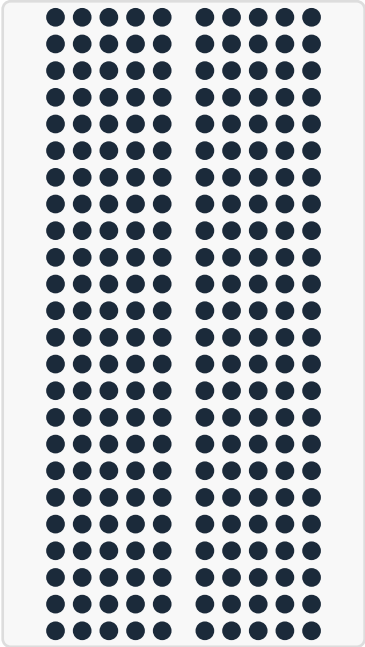

B) 236

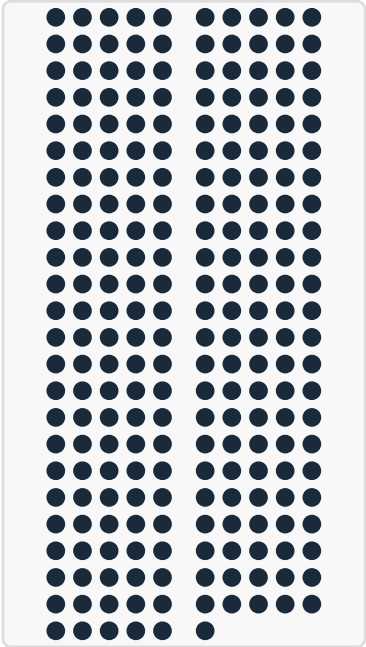

C) 238

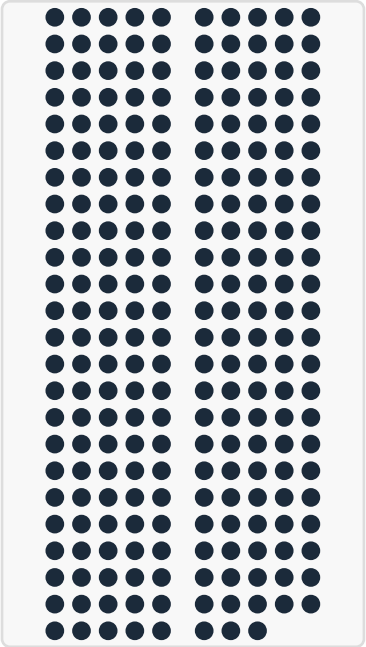

Add 100-200 — No. 3

Name: _____

5 **142 + 141 = ?**

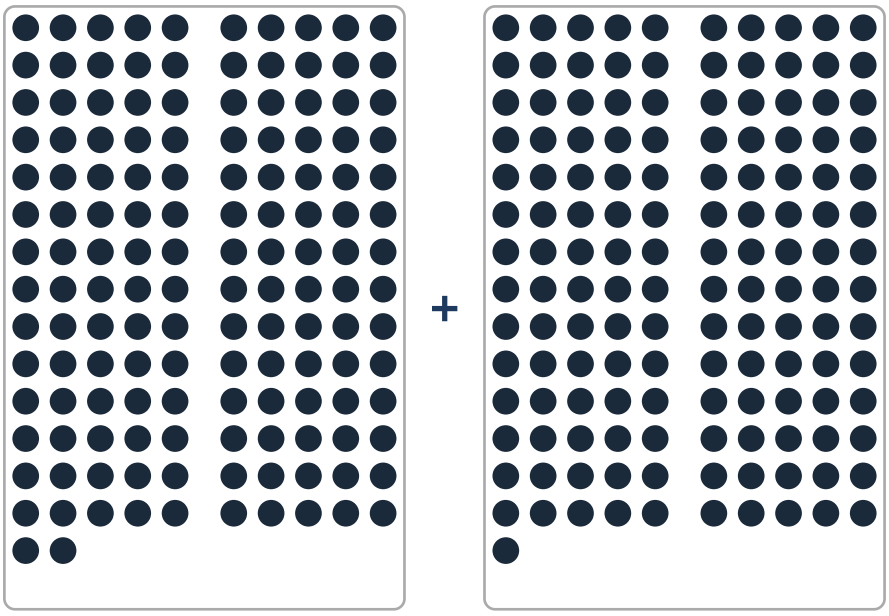

A) 283

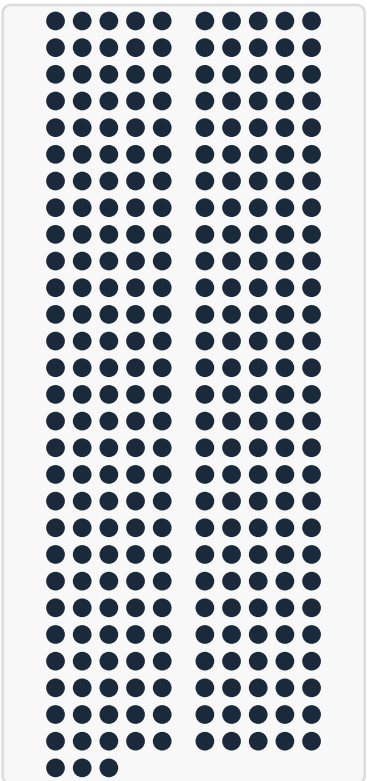

B) 286

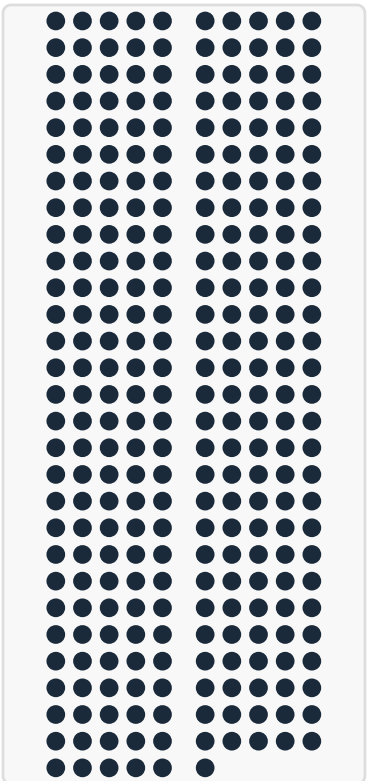

C) 284

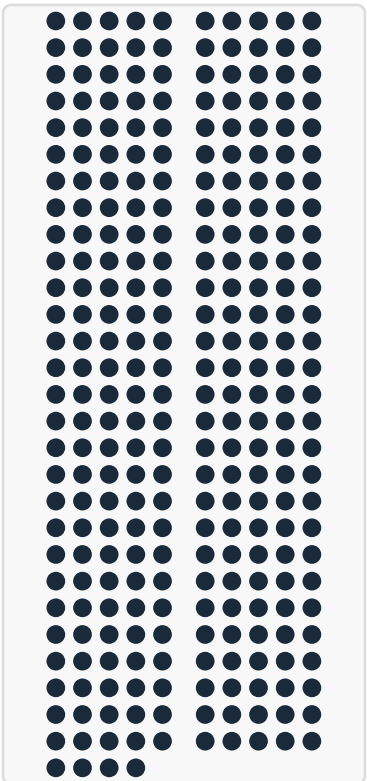

Add 100-200 — No. 3

Name: _____

6 **139 + 107 = ?**

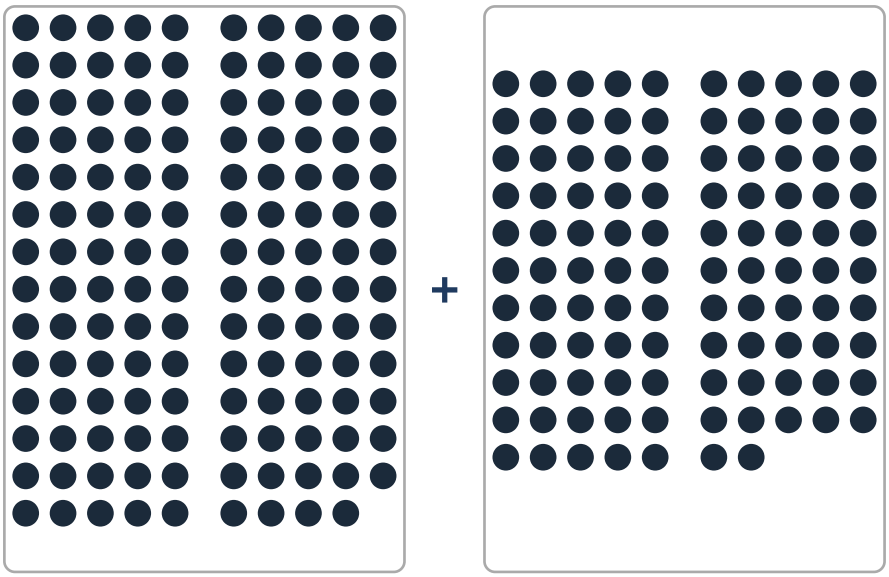

A) 249

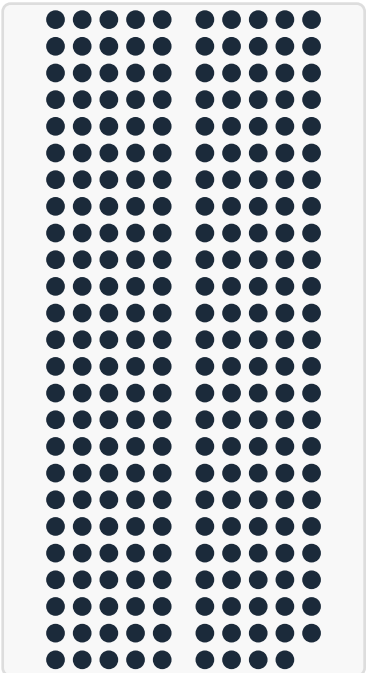

B) 246

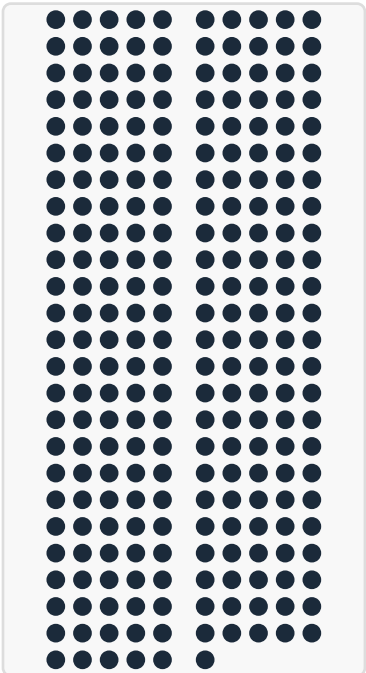

C) 245

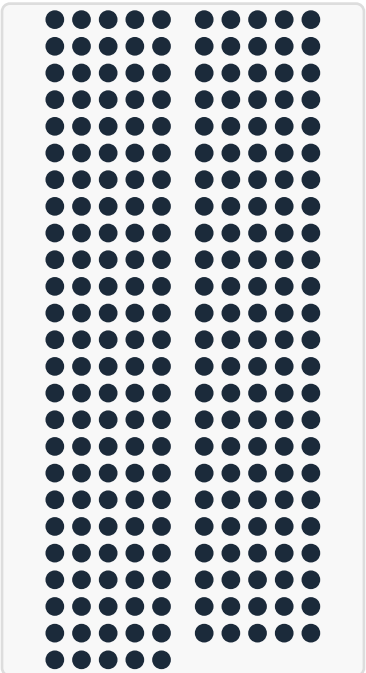

Add 100-200 — No. 3

Name: _____

7 **123 + 194 = ?**

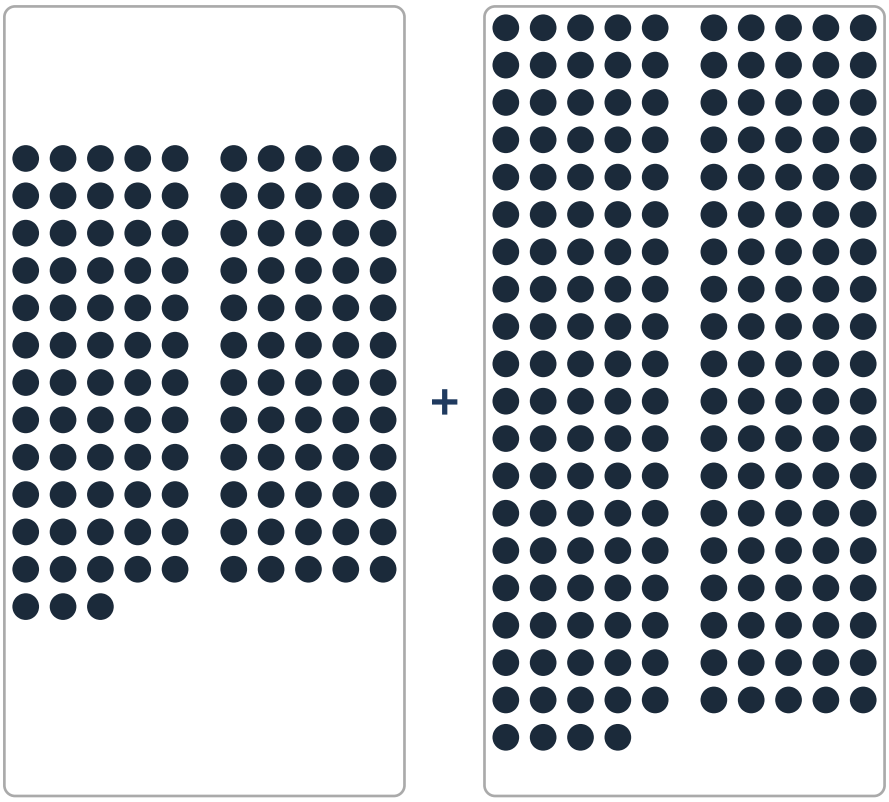

A) 314

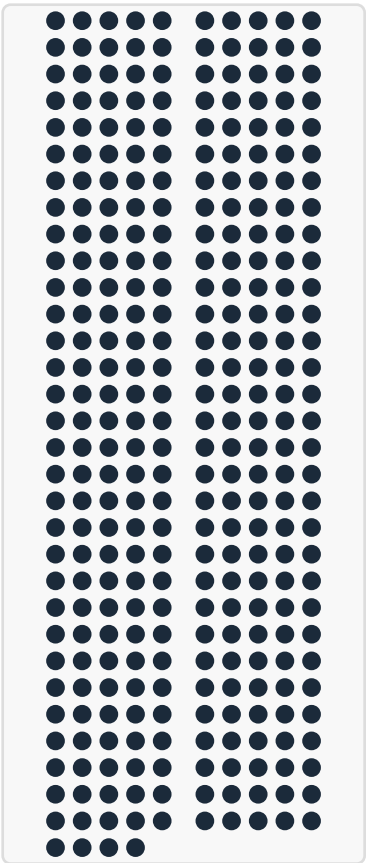

B) 319

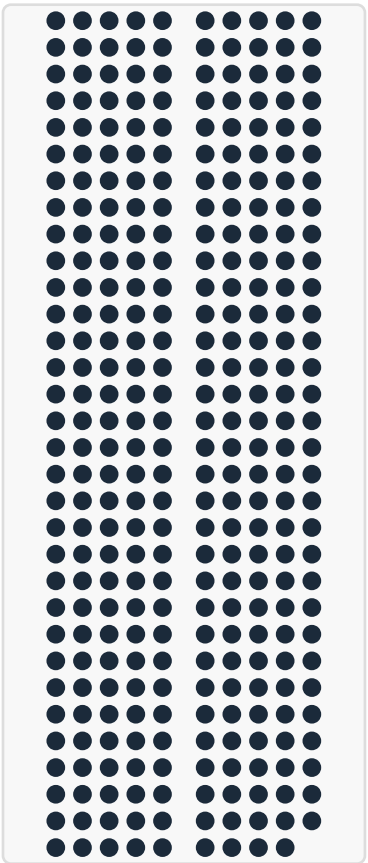

C) 317

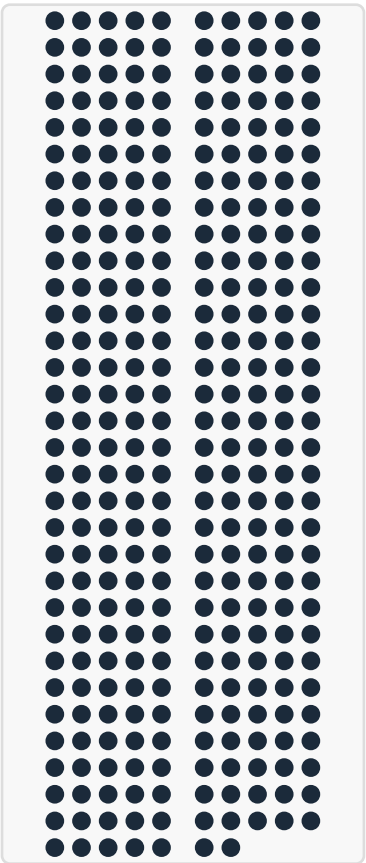

Add 100-200 — No. 3

Name: _____

8 **143 + 164 = ?**

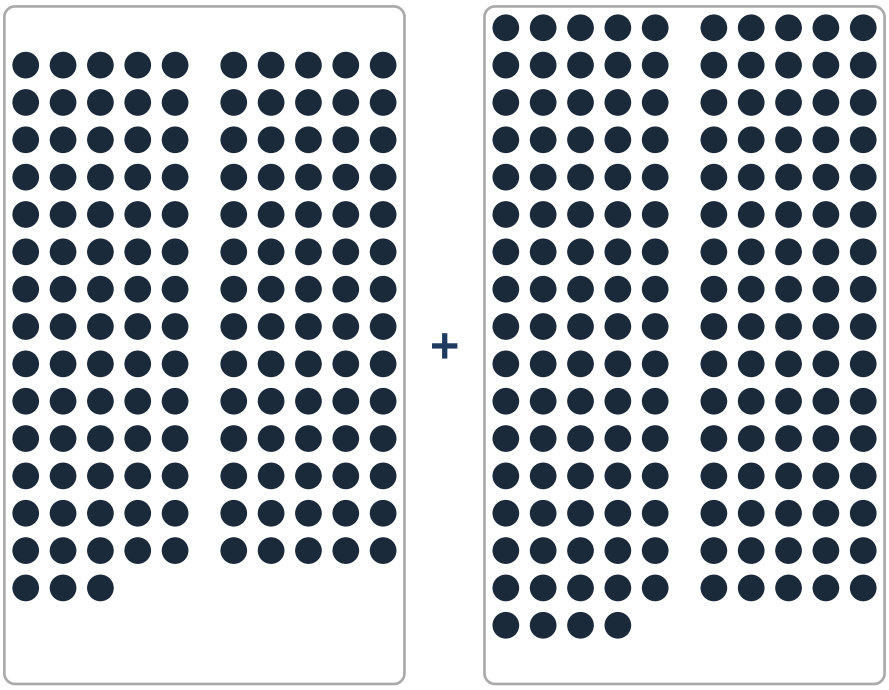

A) 307

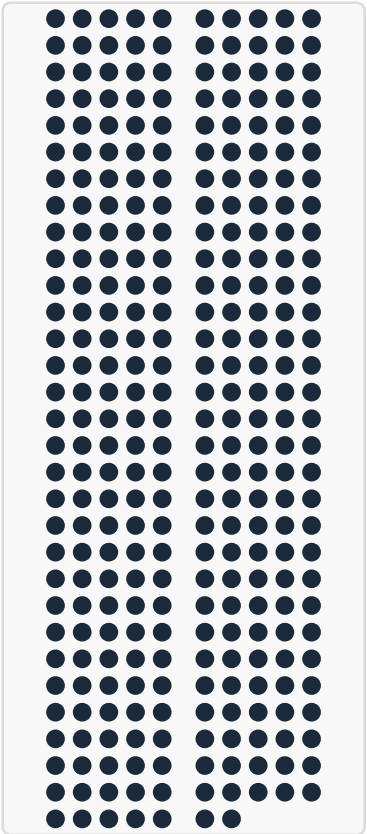

B) 308

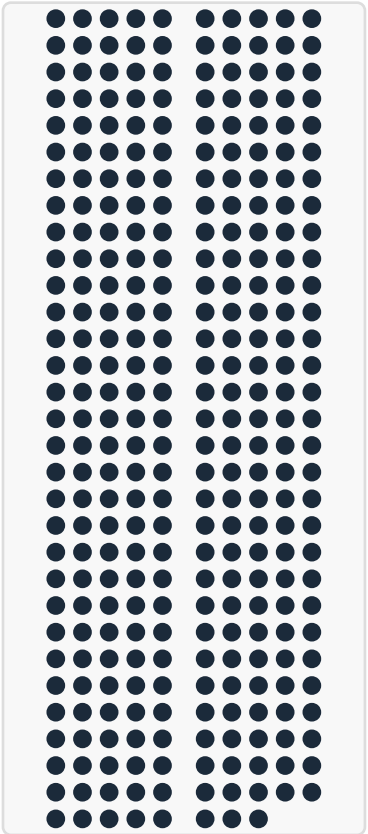

C) 304

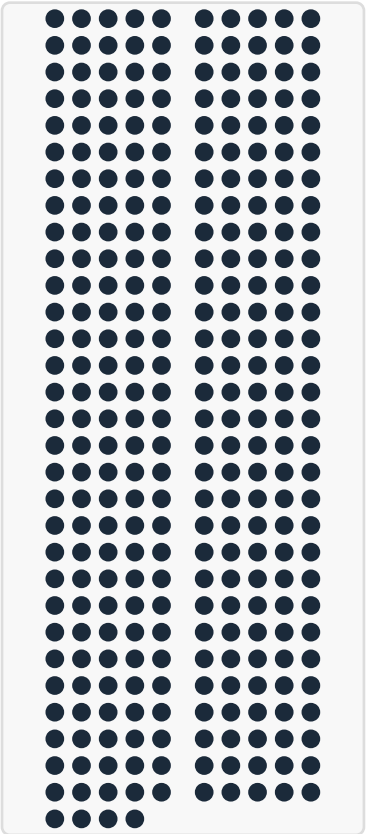

Add 100-200 — No. 3

Name: _____

9 **168 + 118 = ?**

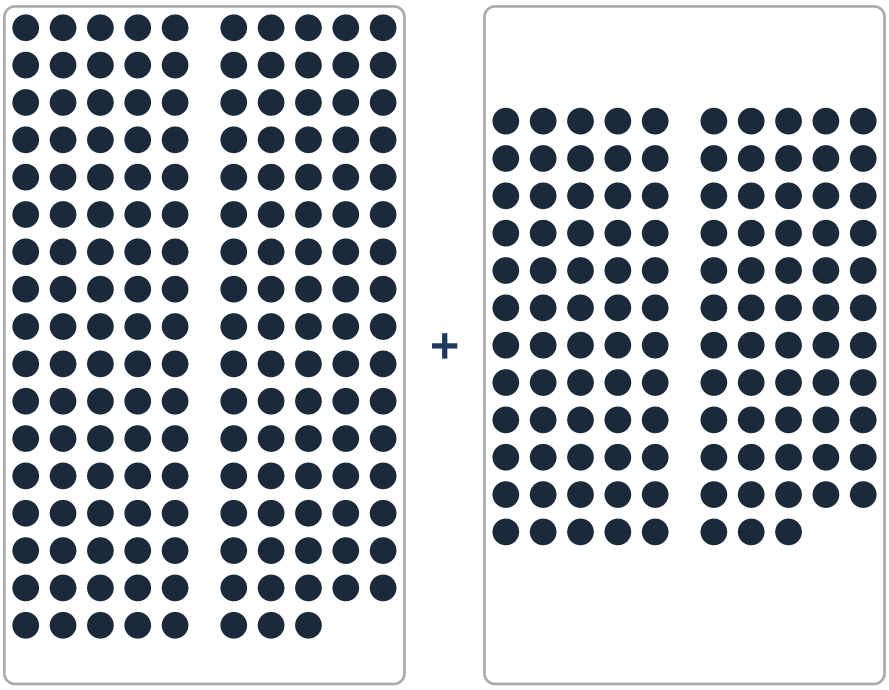

A) 285

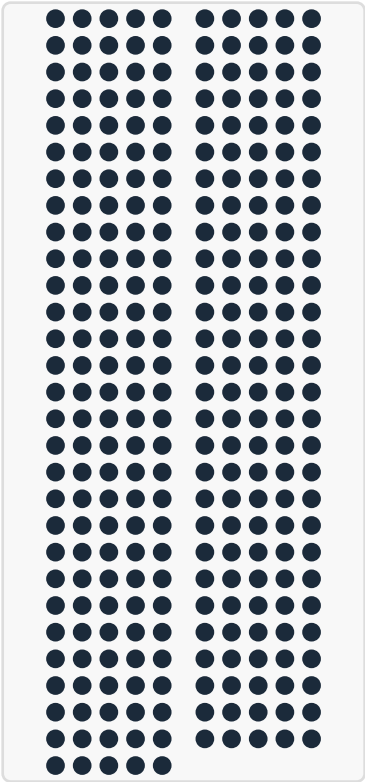

B) 287

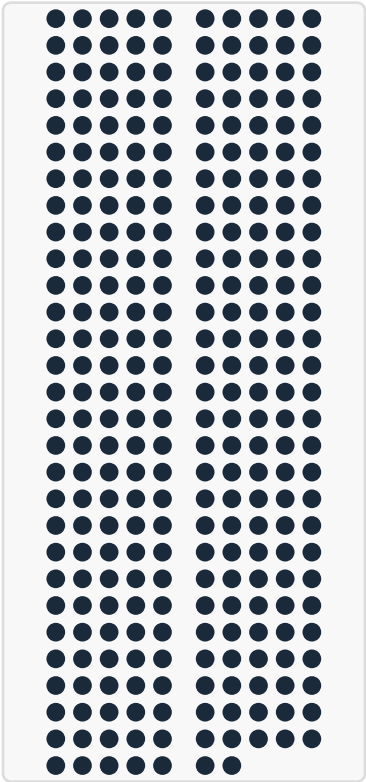

C) 286

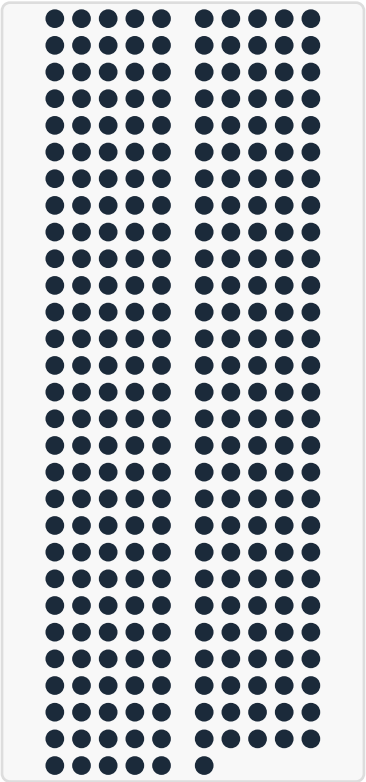

Add 100-200 — No. 3

Name: _____

10 **184 + 135 = ?**

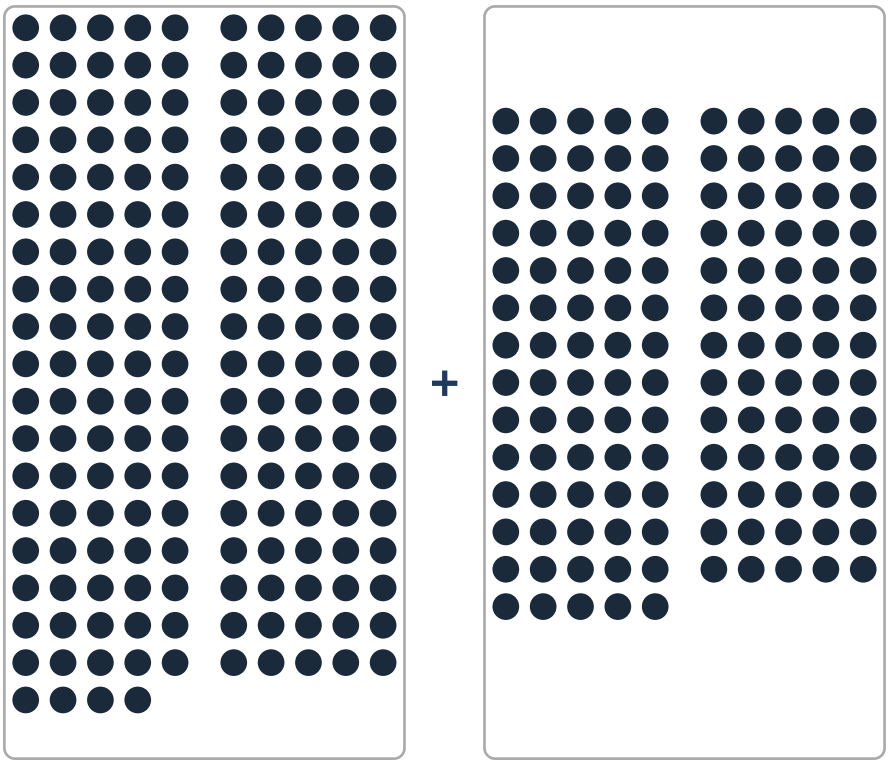

A) 316

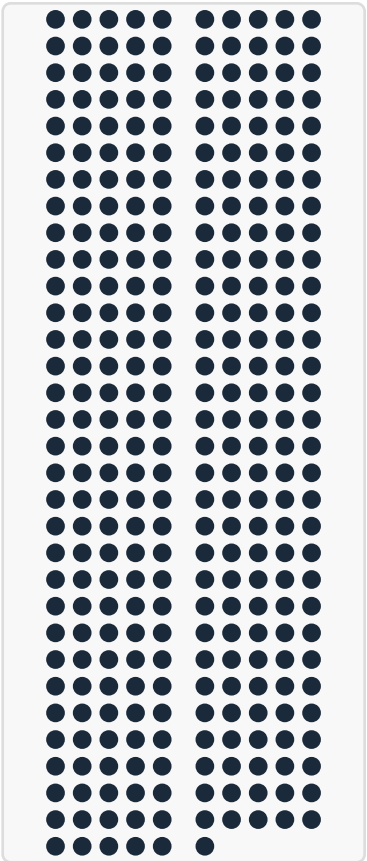

B) 317

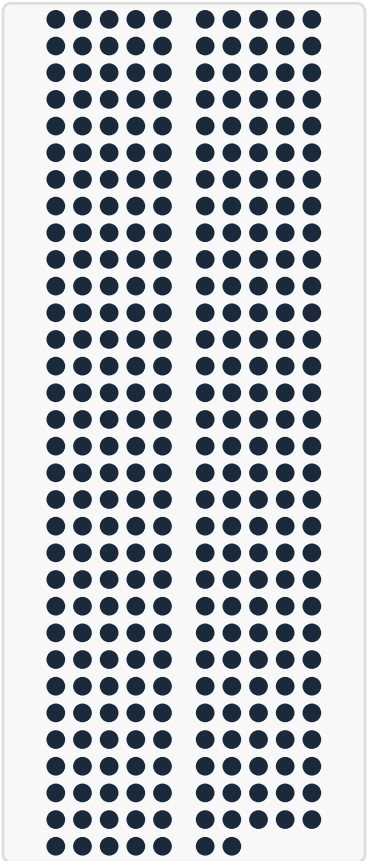

C) 319

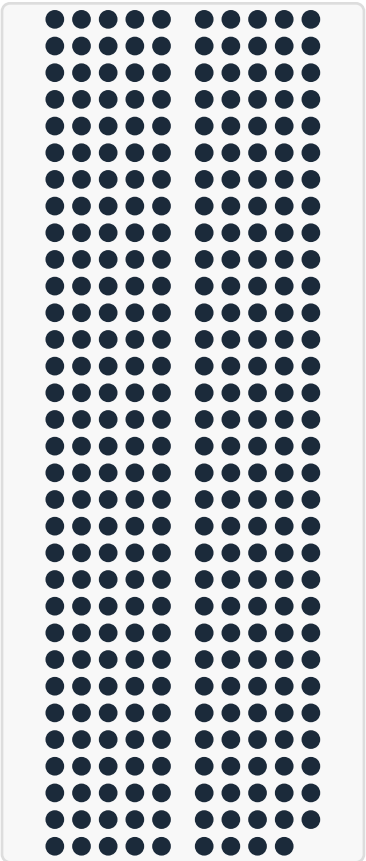

Add 100-200 — No. 3

Name: _____

11 **170 + 190 = ?**

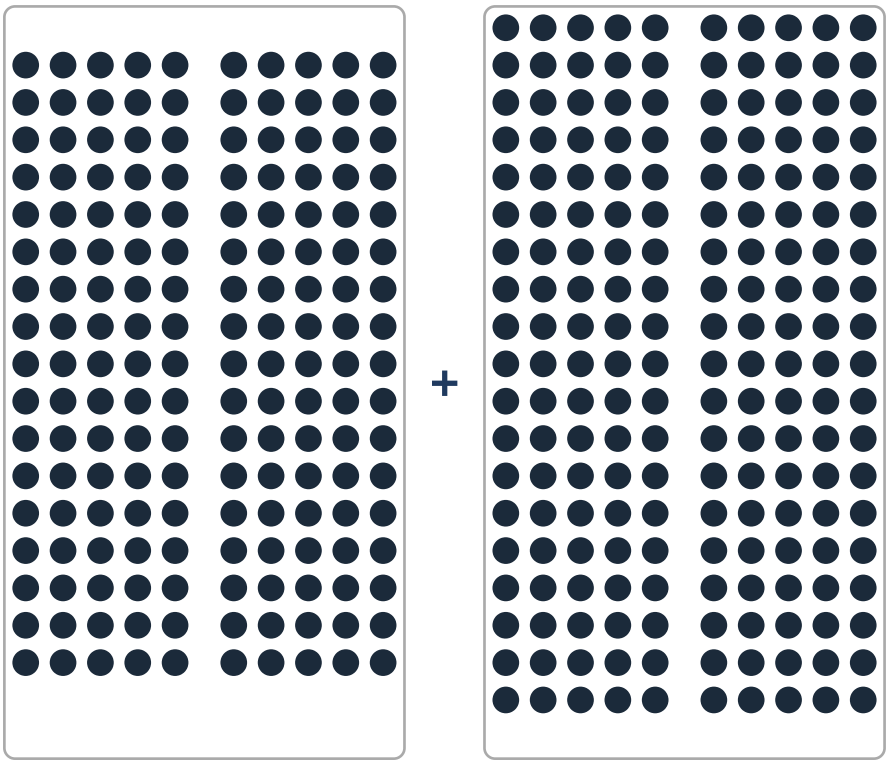

A) 360

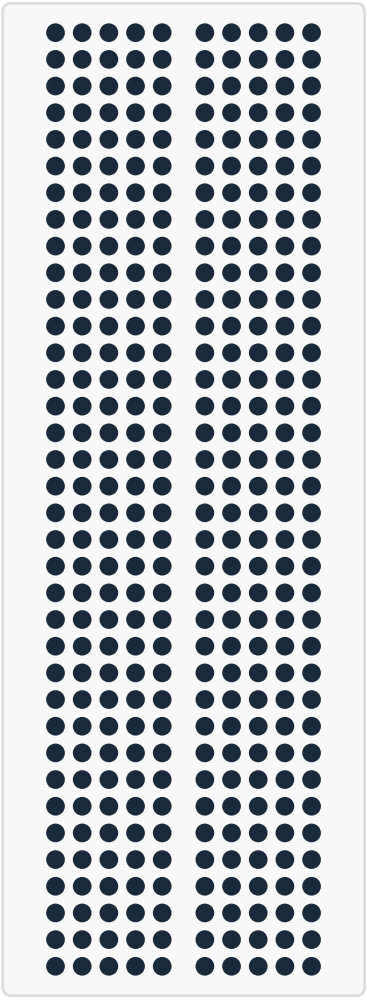

B) 361

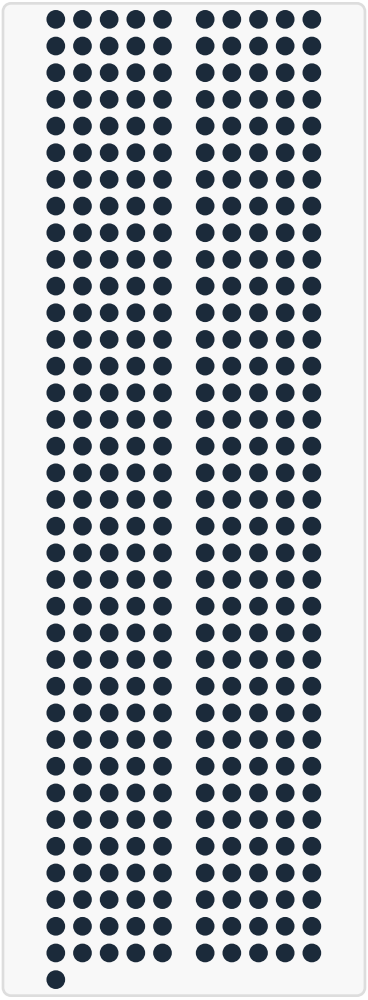

C) 359

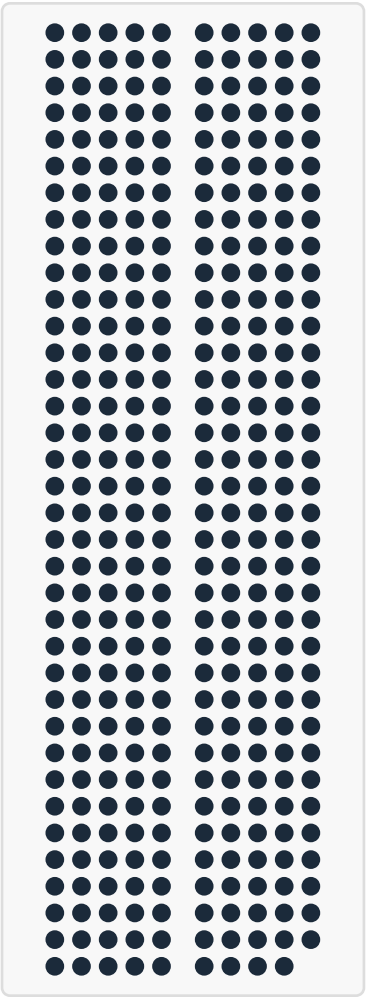

Add 100-200 — No. 3

Name: _____

12 197 + 140 = ?

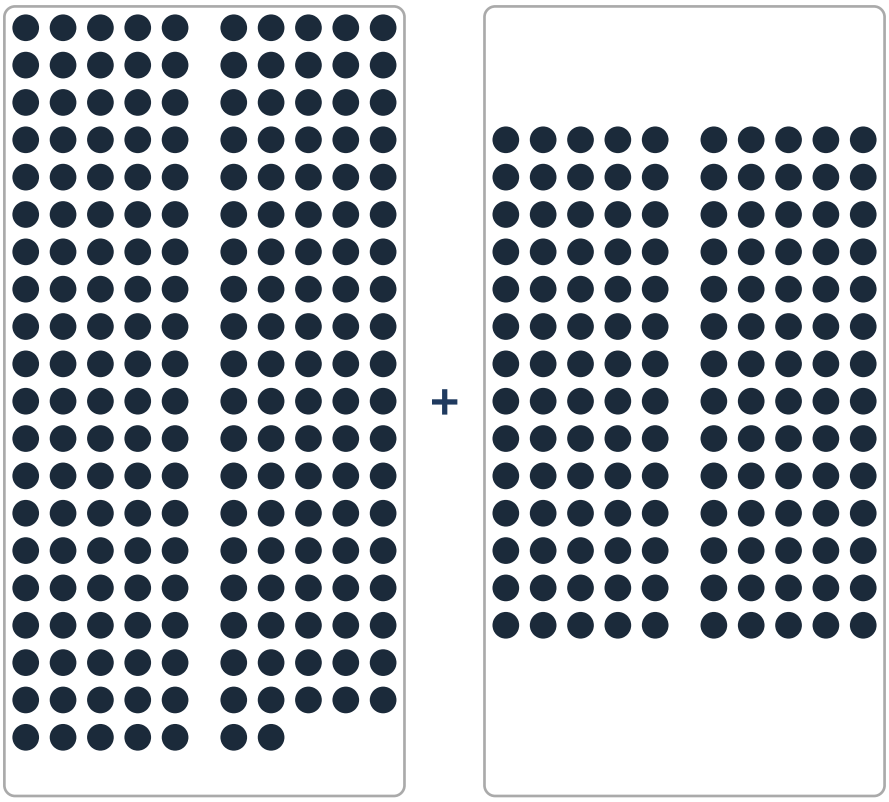

A) 337

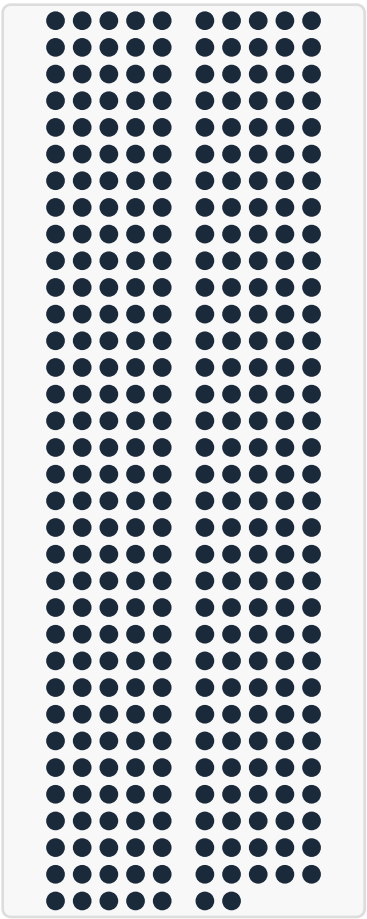

B) 335

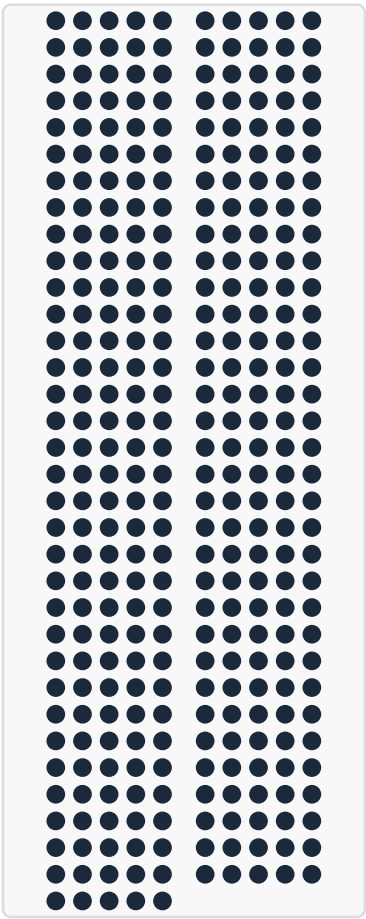

C) 340

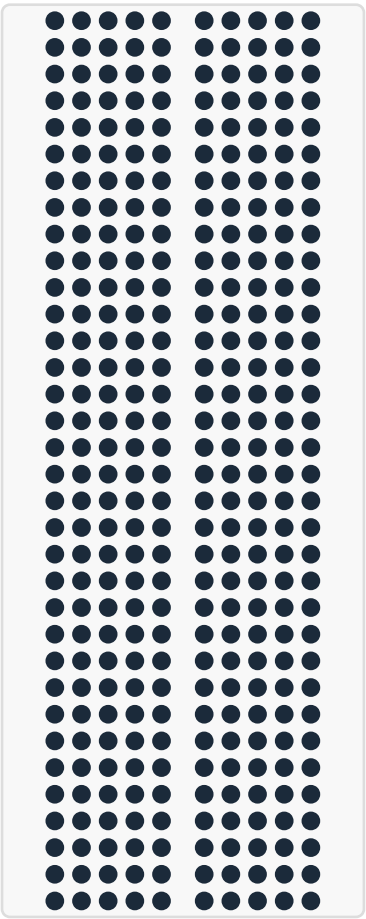

End of Add 100-200 — No. 3

Add 100-200 — No. 3 - Answer Key

1. A) 234	2. B) 288	3. B) 367	4. C) 238
5. A) 283	6. B) 246	7. C) 317	8. A) 307
9. C) 286	10. C) 319	11. A) 360	12. A) 337

Add 100-200

No. 4

12 Questions

Operations: Addition

Range: 100-200

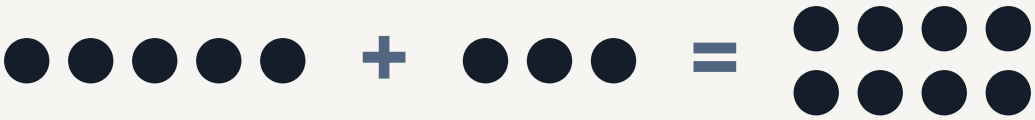

Supporting Differentiated Learning in Numeracy

Structured practice that supports skill development, growth, and confidence.

[1] *Based on research into differentiated instruction and numeracy progression.*

Add 100-200 — No. 4

Name: _____

1

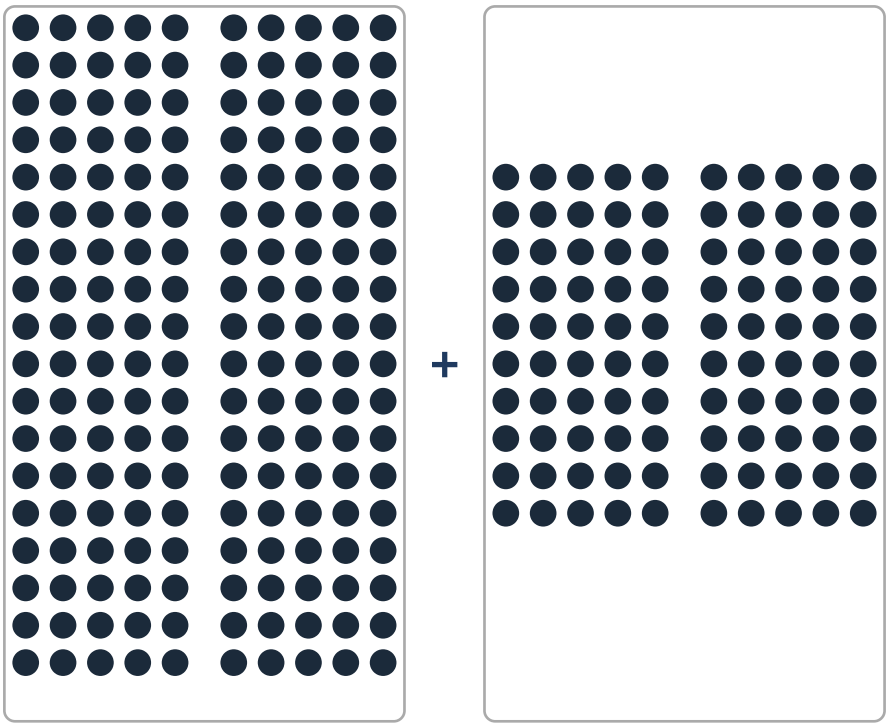

180 + 100 = ?

= ?

A) 280

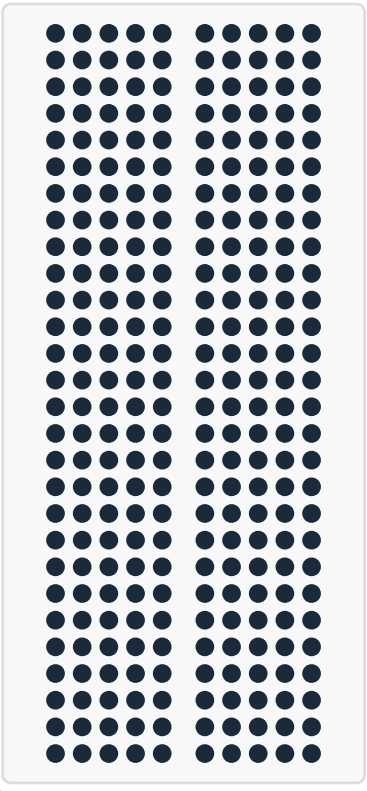

B) 283

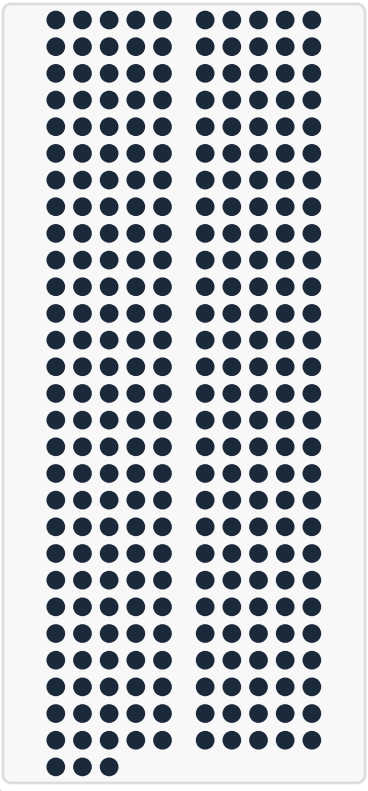

C) 277

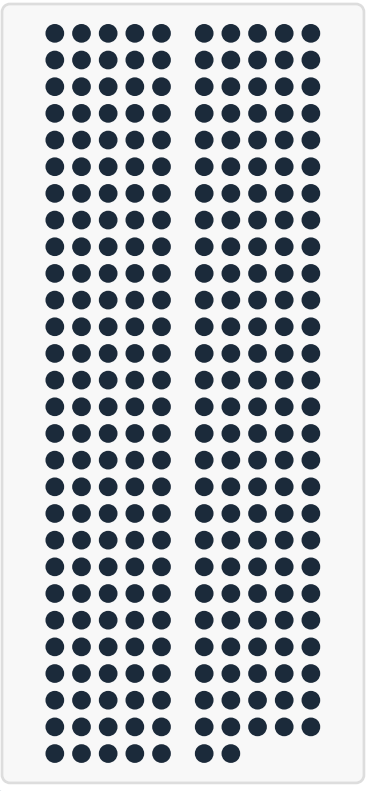

Add 100-200 — No. 4

Name: _____

2 **102 + 183 = ?**

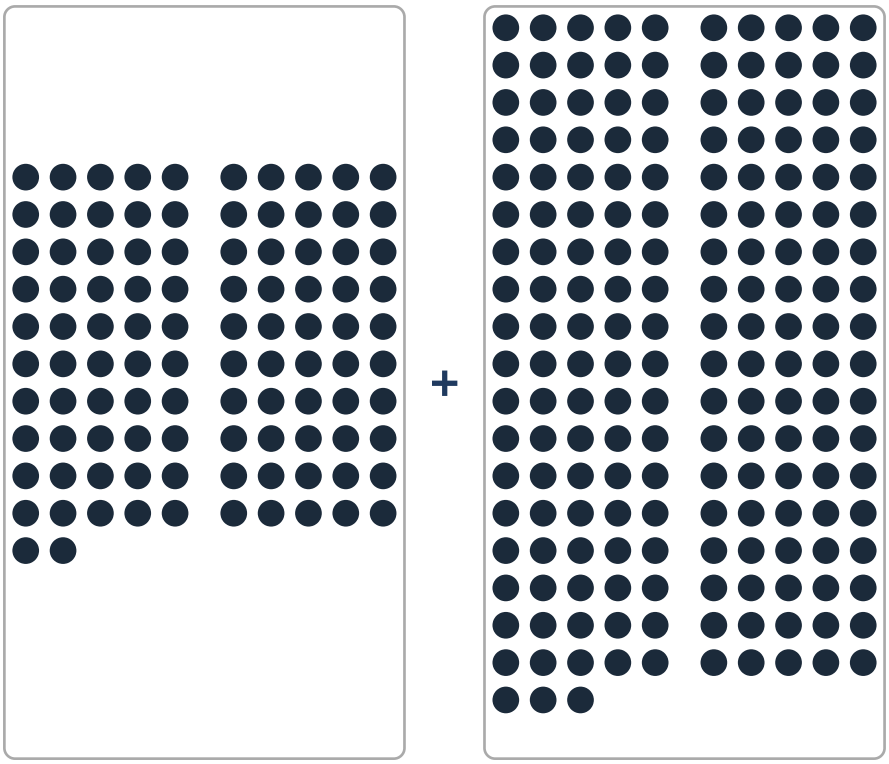

A) 283

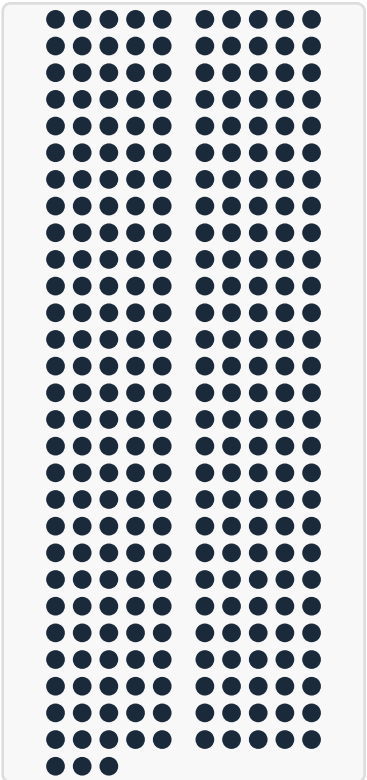

B) 285

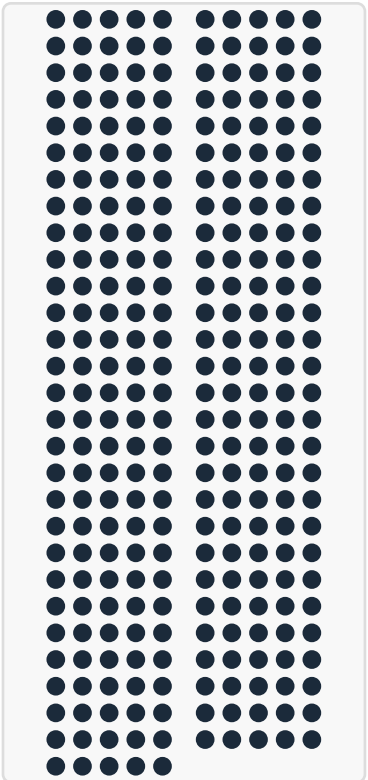

C) 284

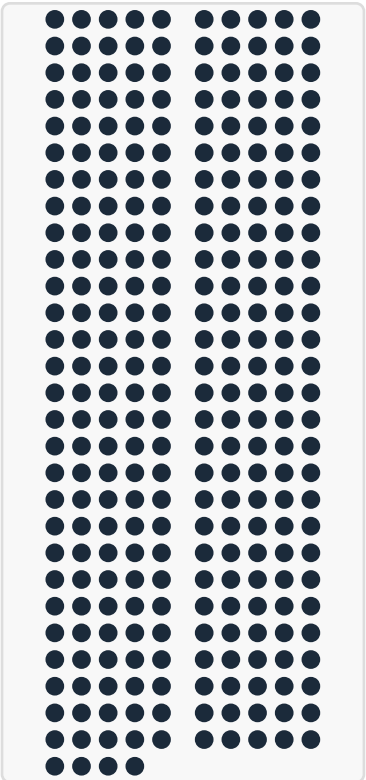

Add 100-200 — No. 4

Name: _____

3 123 + 183 = ?

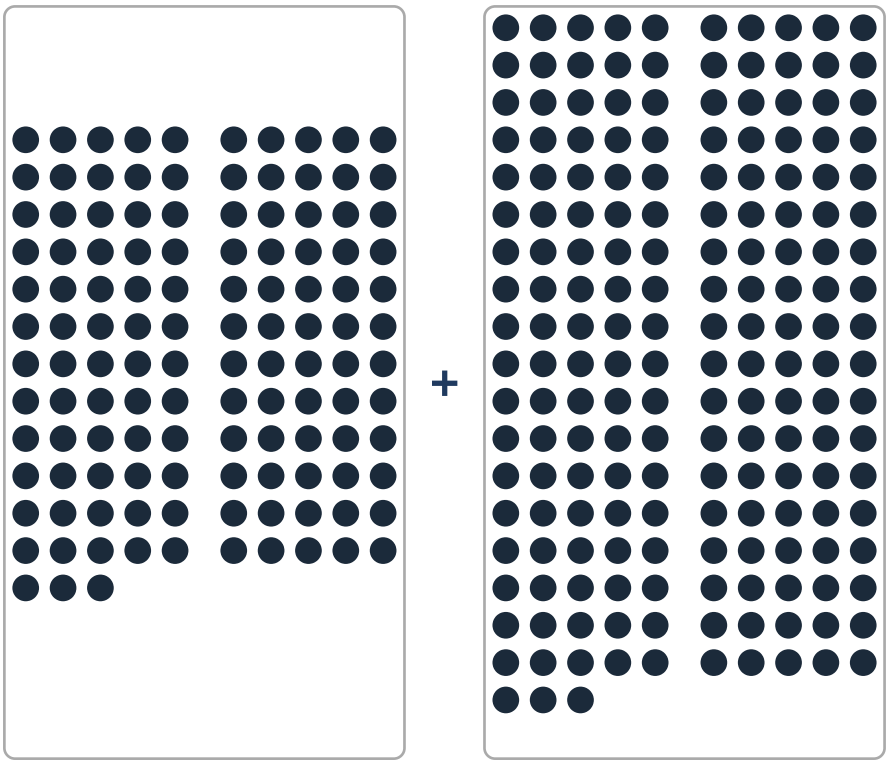

A) 305

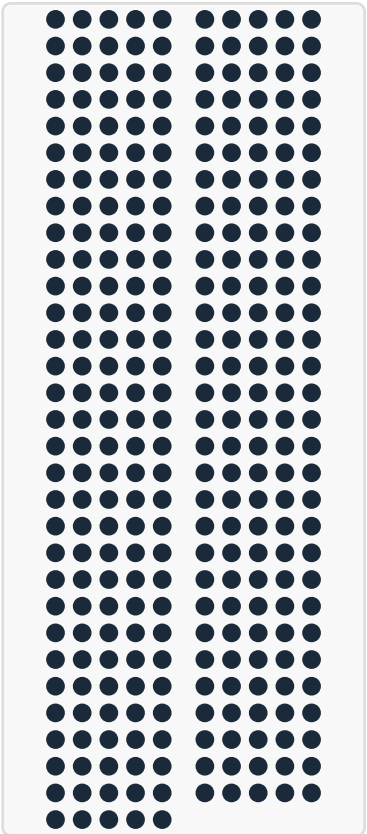

B) 304

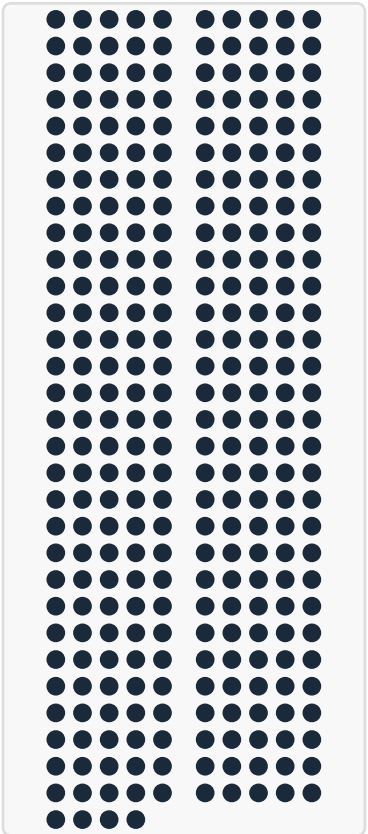

C) 306

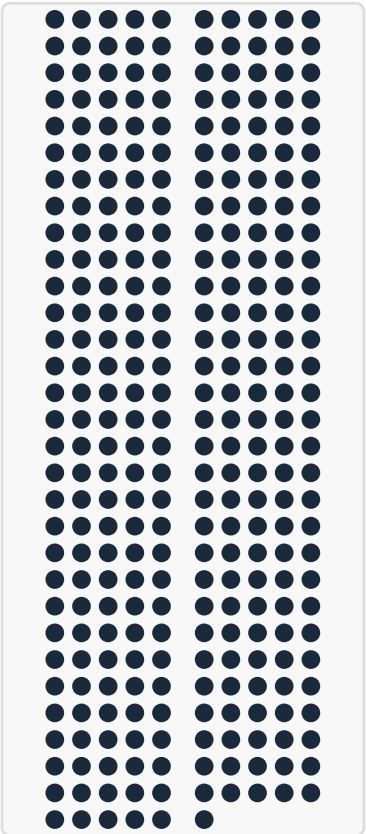

Add 100-200 — No. 4

Name: _____

4 **196 + 123 = ?**

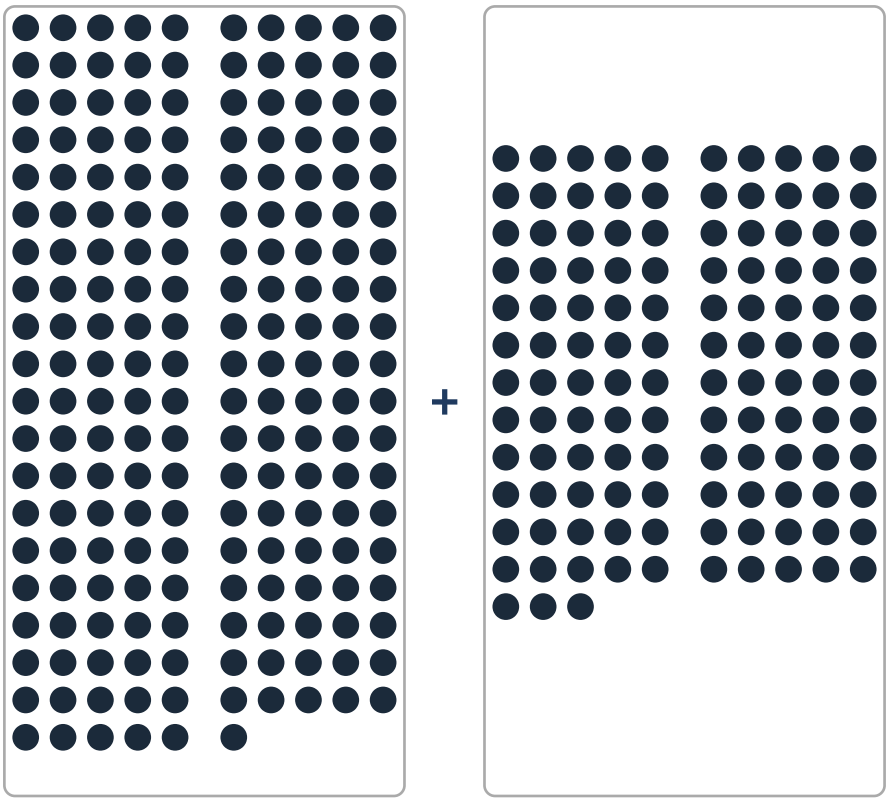

A) 319

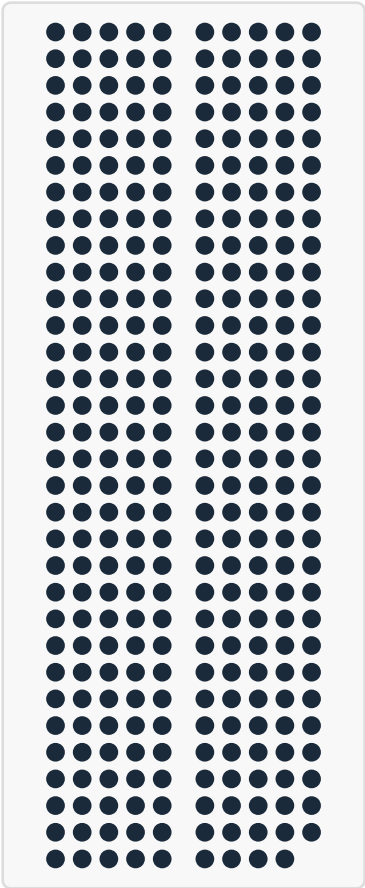

B) 322

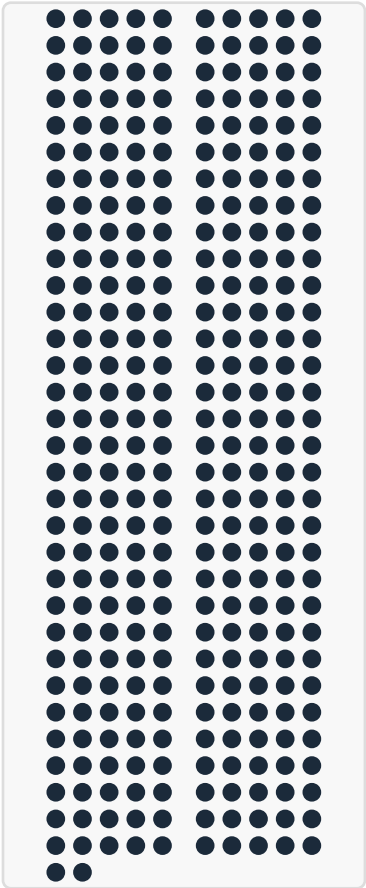

C) 316

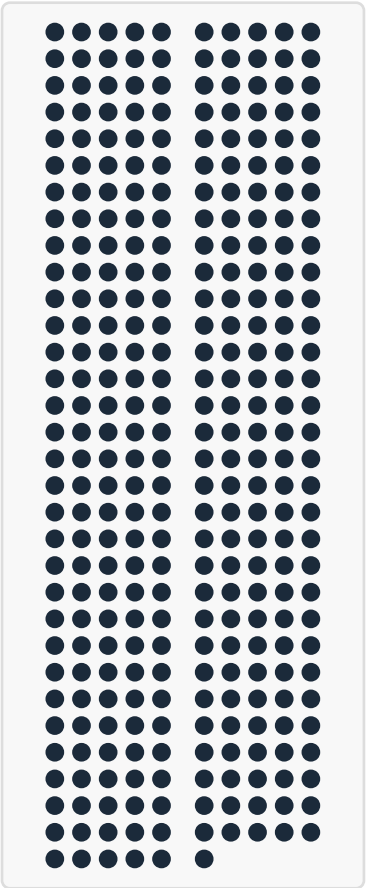

Add 100-200 — No. 4

Name: _____

5 **124 + 149 = ?**

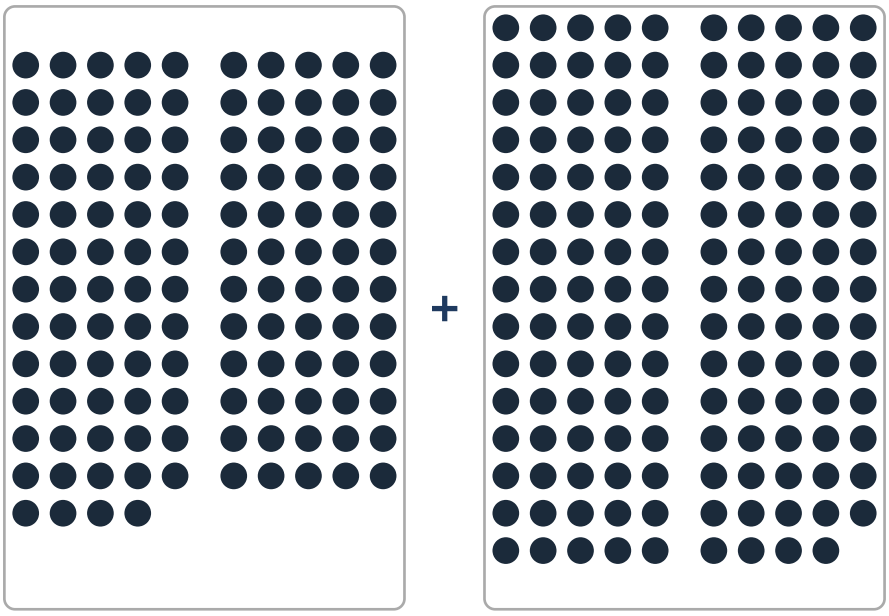

A) 273

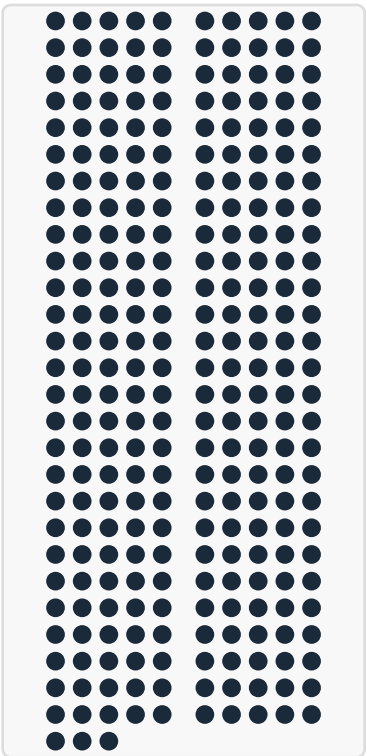

B) 271

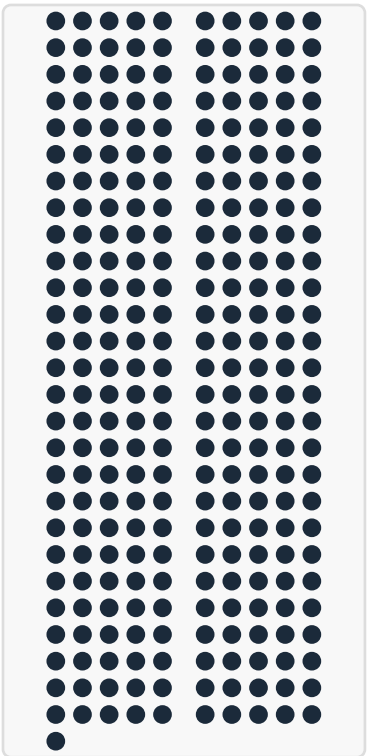

C) 272

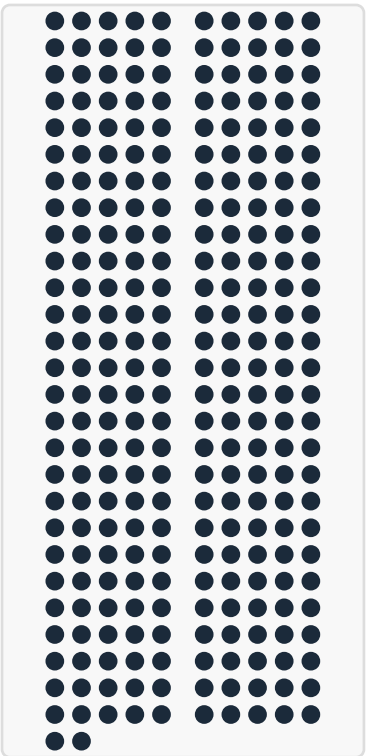

Add 100-200 — No. 4

Name: _____

6 **166 + 176 = ?**

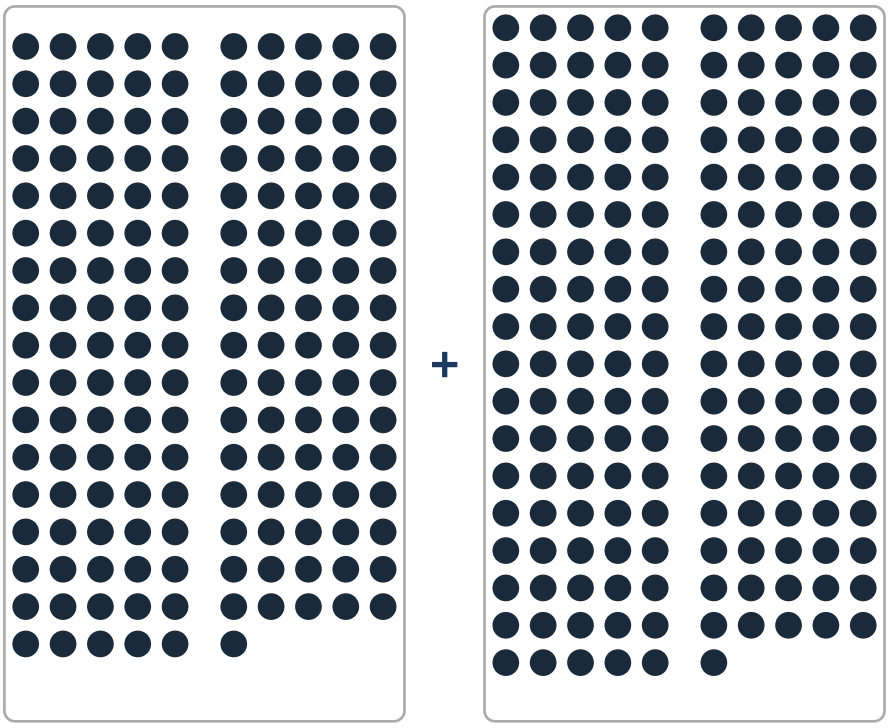

A) 339

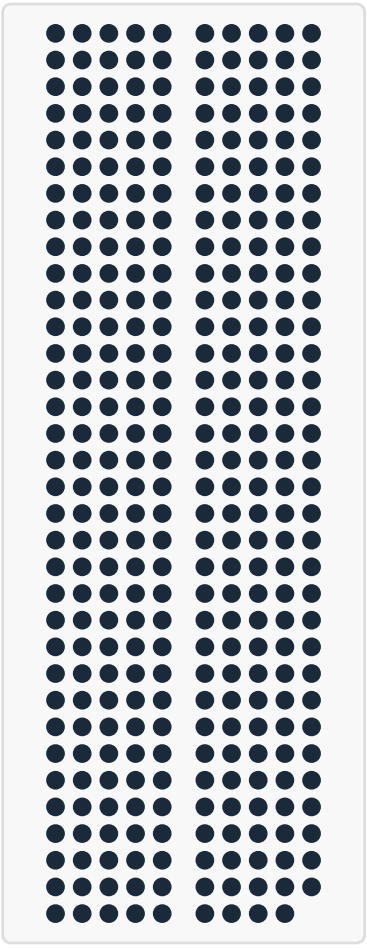

B) 340

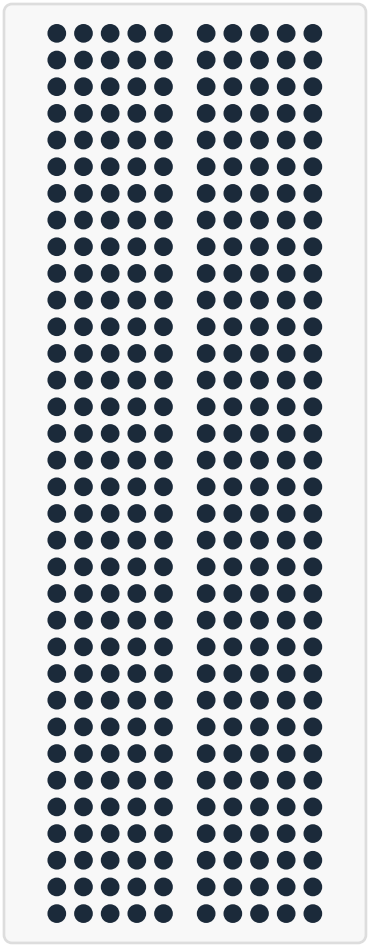

C) 342

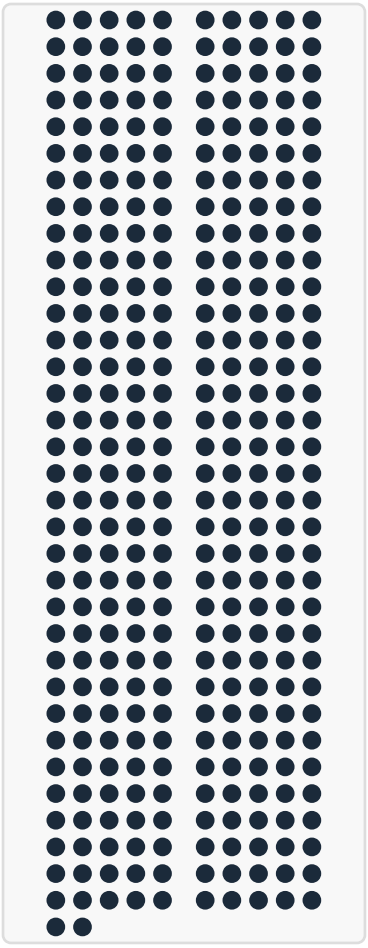

Add 100-200 — No. 4

Name: _____

7 **139 + 164 = ?**

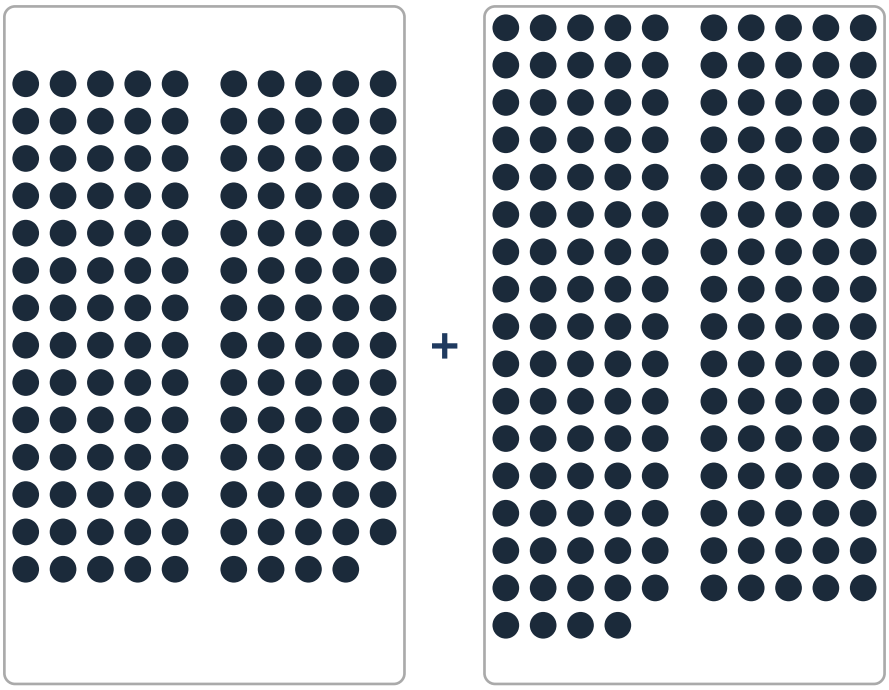

A) 303

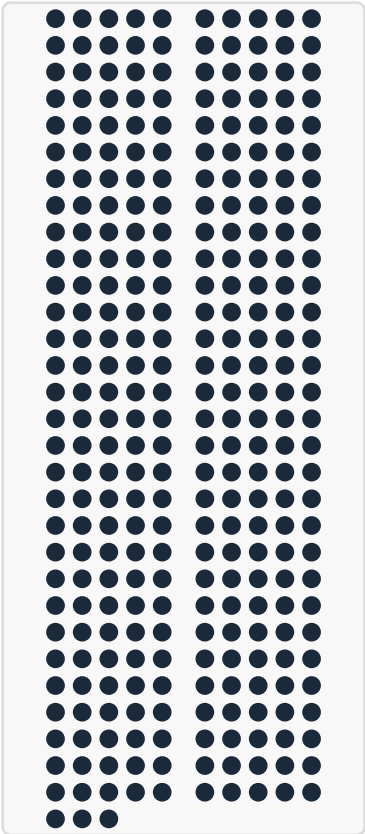

B) 305

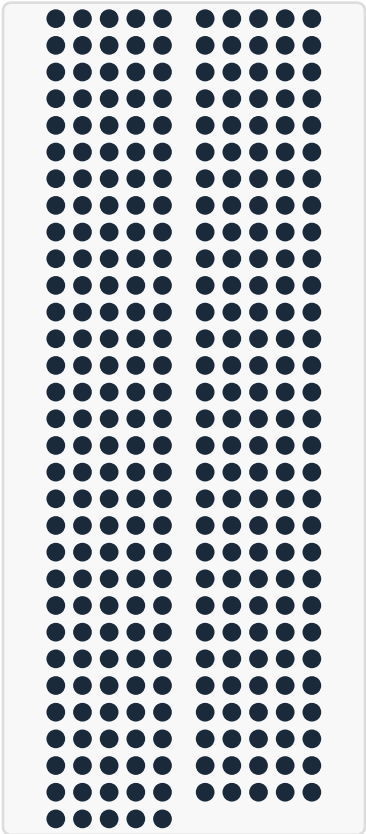

C) 306

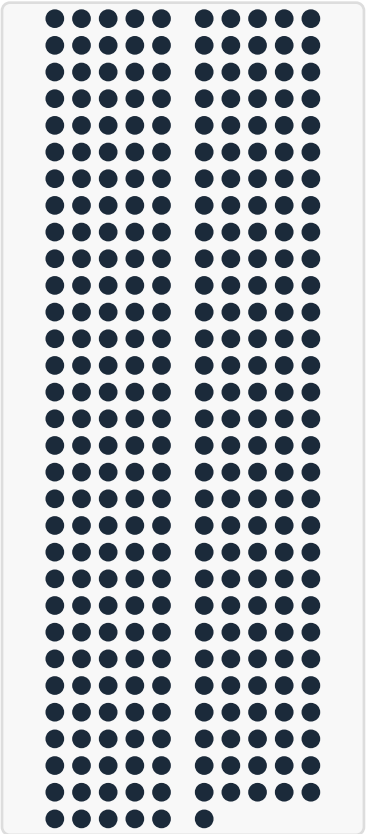

Add 100-200 — No. 4

Name: _____

8 **188 + 115 = ?**

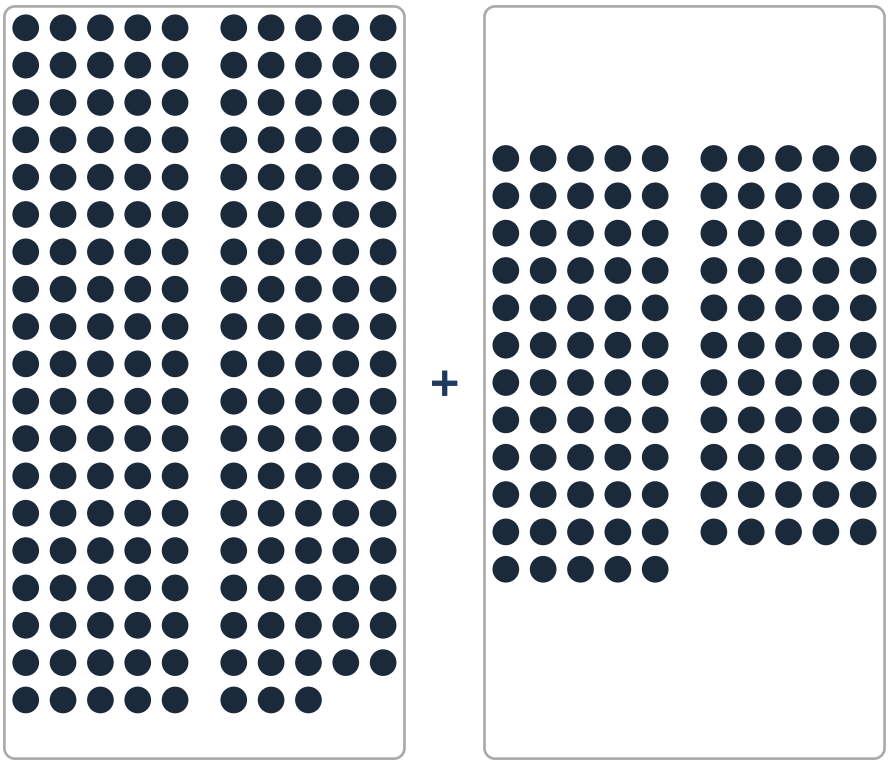

A) 302

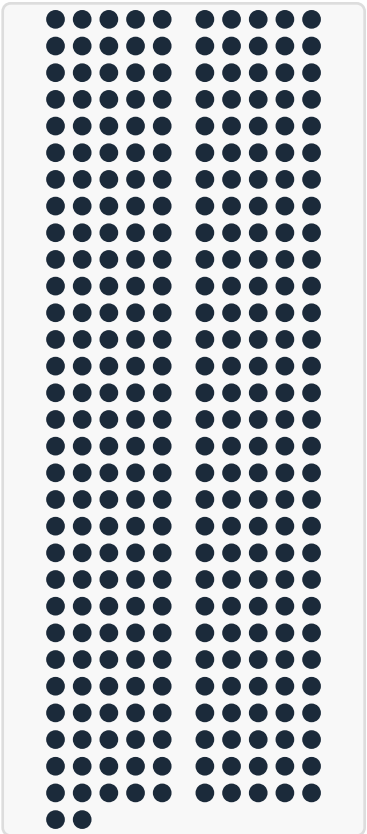

B) 306

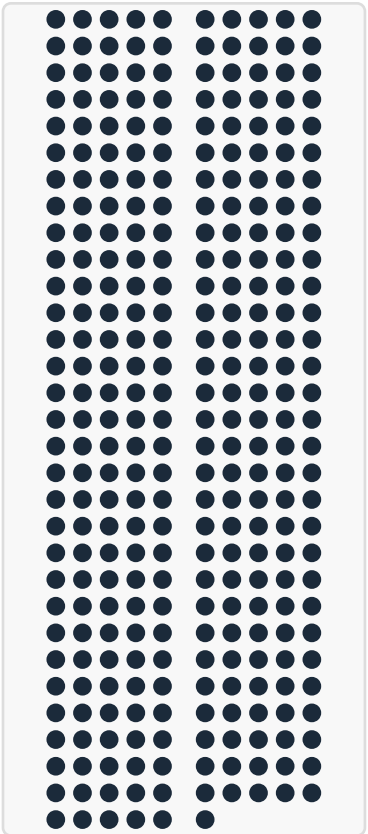

C) 303

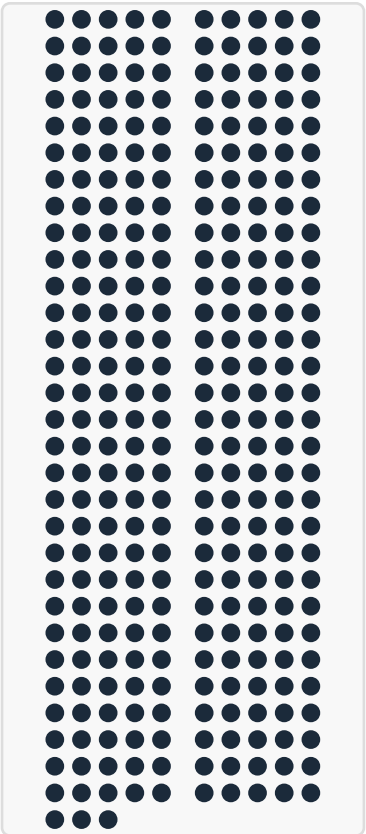

Add 100-200 — No. 4

Name: _____

9 **140 + 147 = ?**

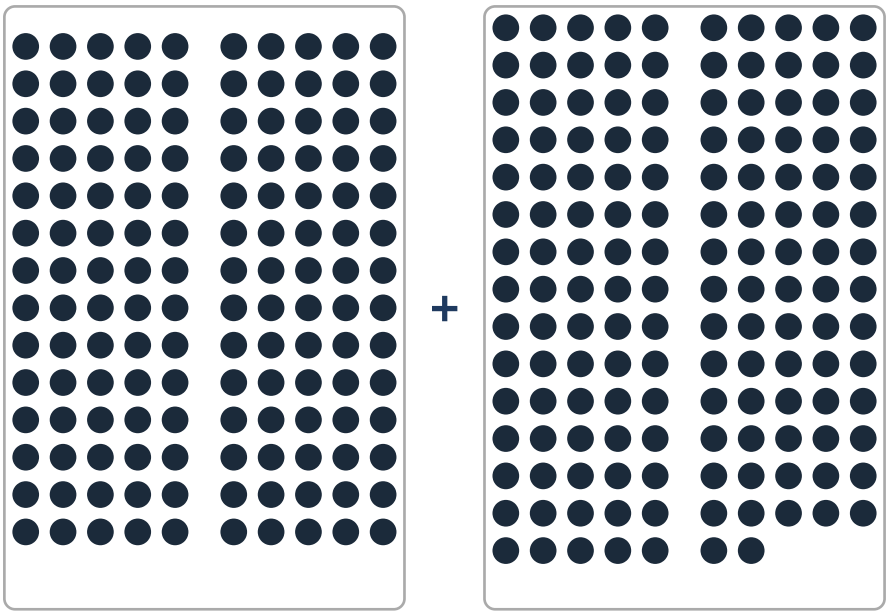

A) 289

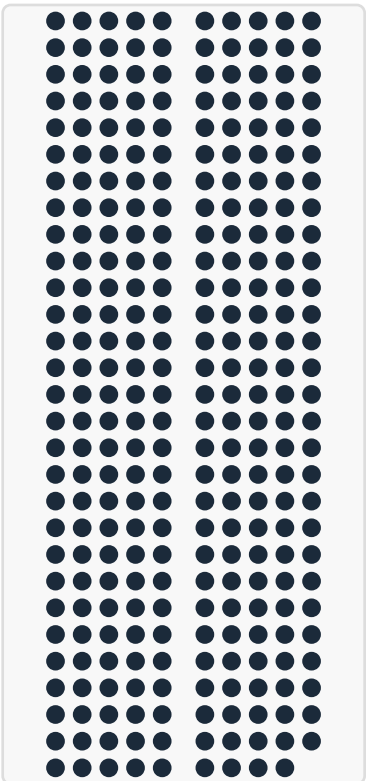

B) 285

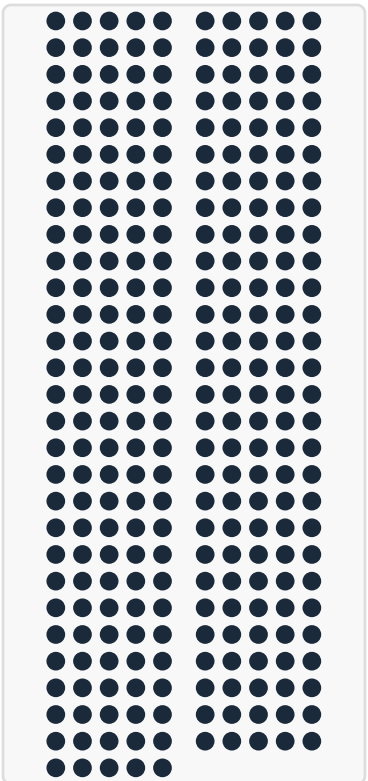

C) 287

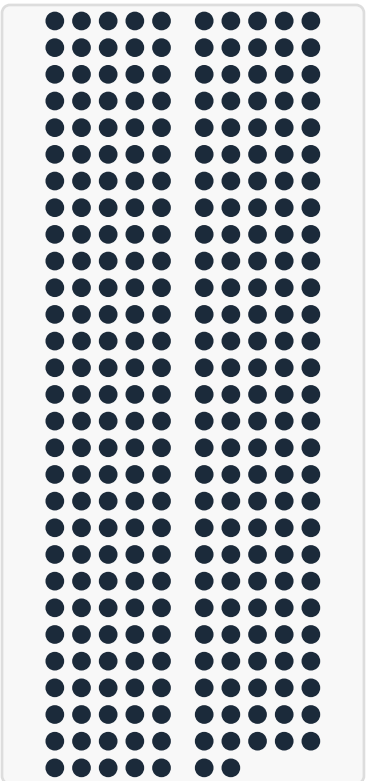

Add 100-200 — No. 4

Name: _____

10 **154 + 111 = ?**

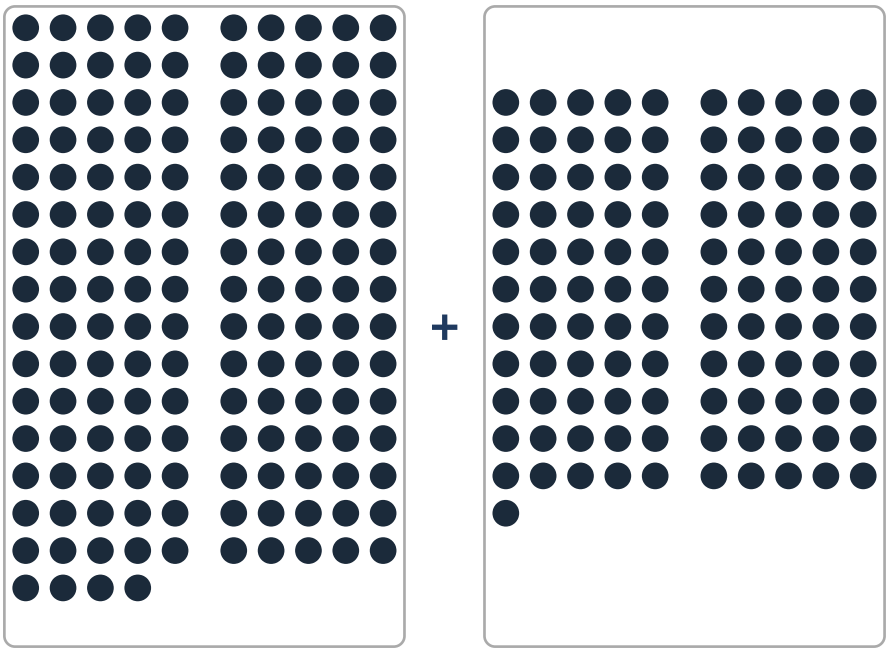

A) 265

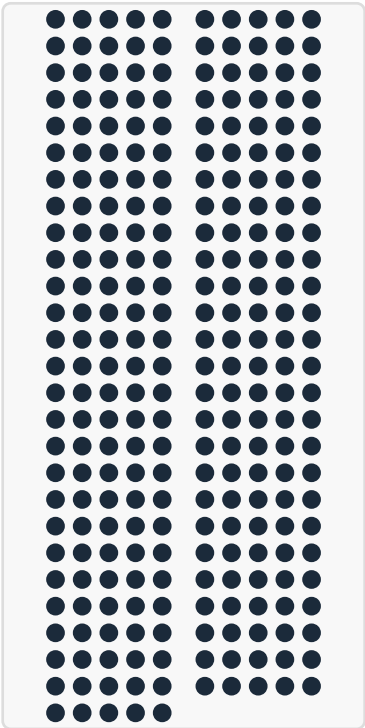

B) 262

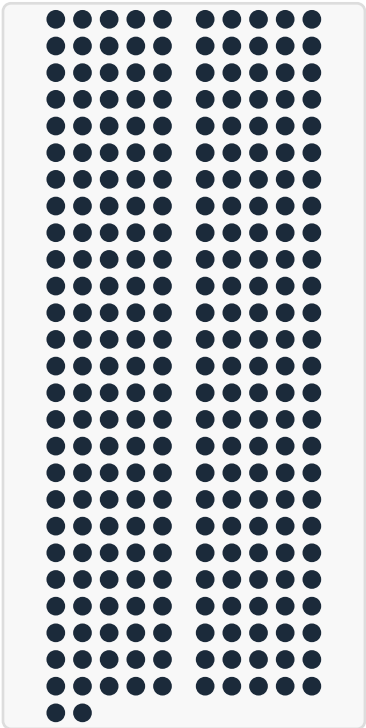

C) 266

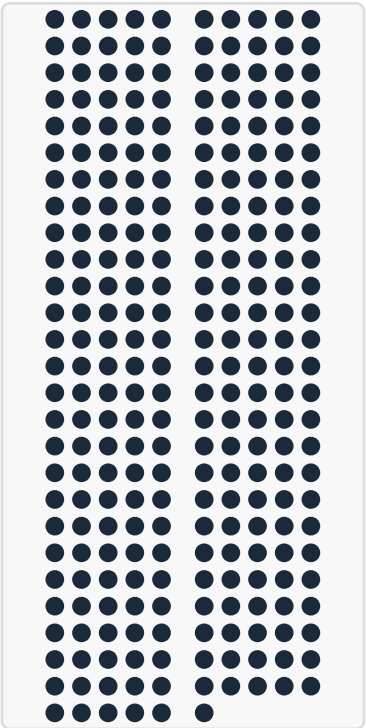

Add 100-200 — No. 4

Name: _____

11 **176 + 184 = ?**

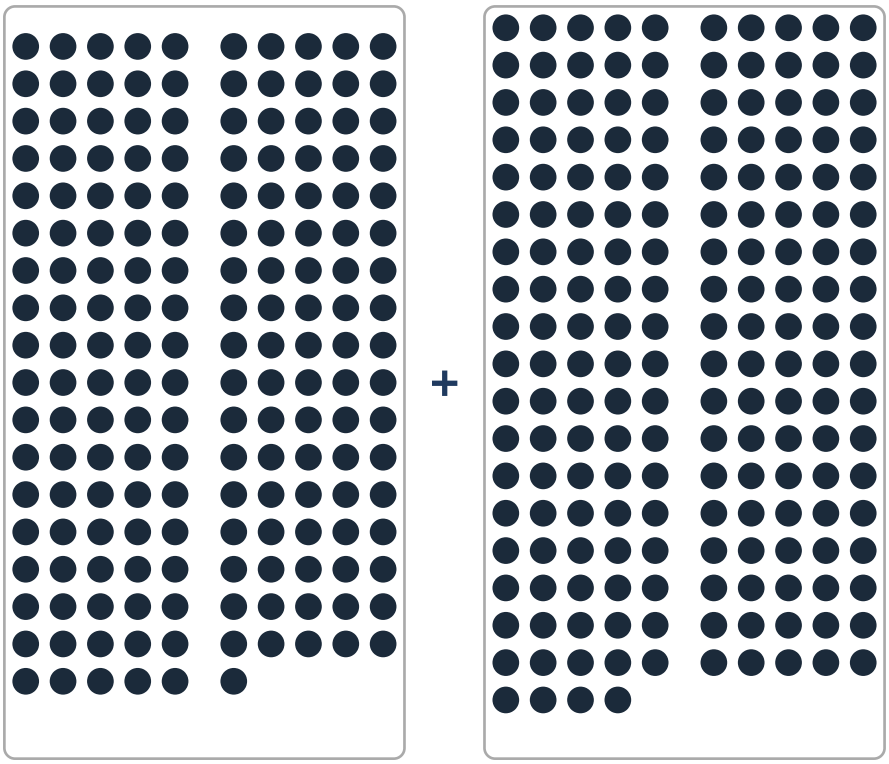

A) 358

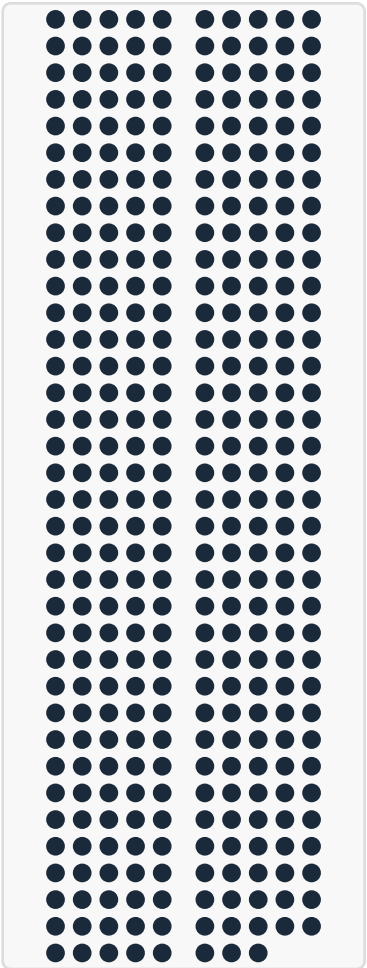

B) 360

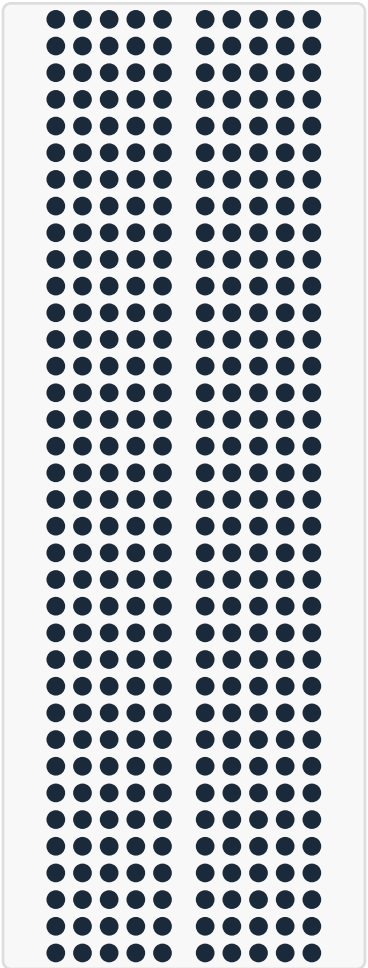

C) 357

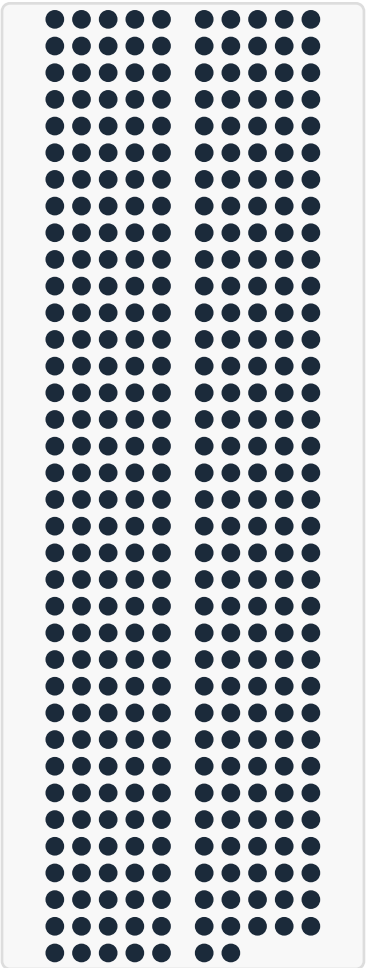

Add 100-200 — No. 4

Name: _____

12 **105 + 129 = ?**

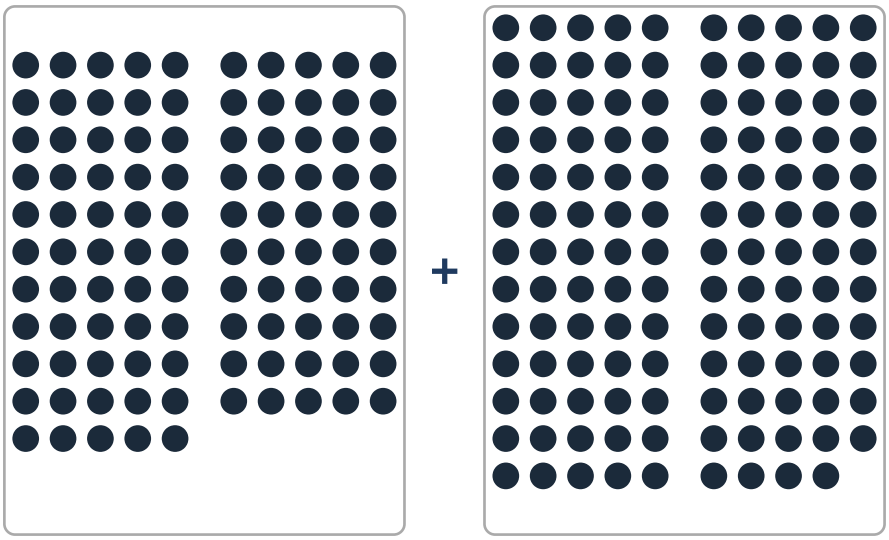

A) 234

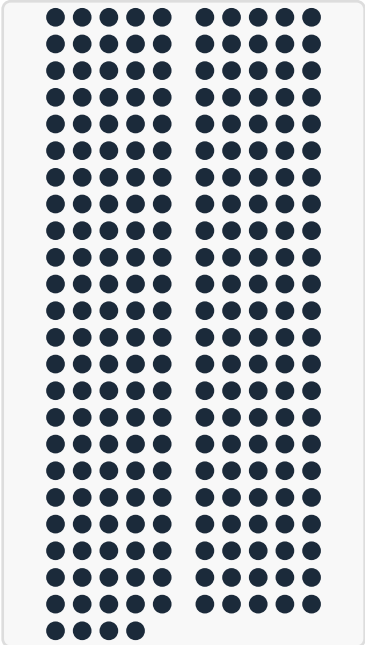

B) 236

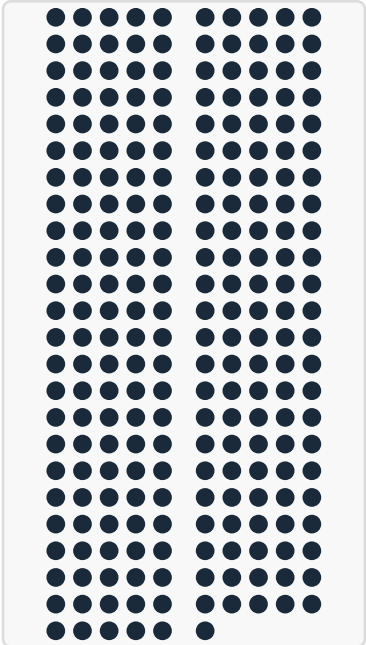

C) 237

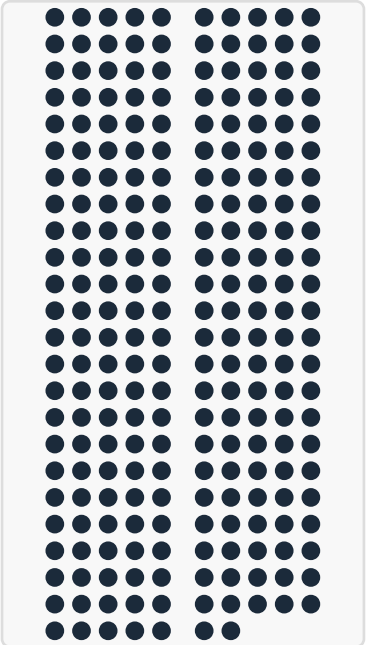

End of Add 100-200 — No. 4

Add 100-200 — No. 4 - Answer Key

1. A) 280	2. B) 285	3. C) 306	4. A) 319
5. A) 273	6. C) 342	7. A) 303	8. C) 303
9. C) 287	10. A) 265	11. B) 360	12. A) 234

Add 100-200

No. 5

12 Questions

Operations: Addition

Range: 100-200

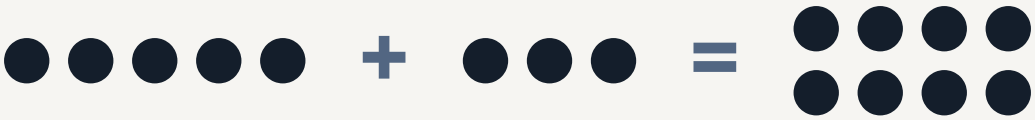

Supporting Differentiated Learning in Numeracy

Structured practice that supports skill development, growth, and confidence.

[1] *Based on research into differentiated instruction and numeracy progression.*

Add 100-200 — No. 5

Name: _____

1 139 + 162 = ?

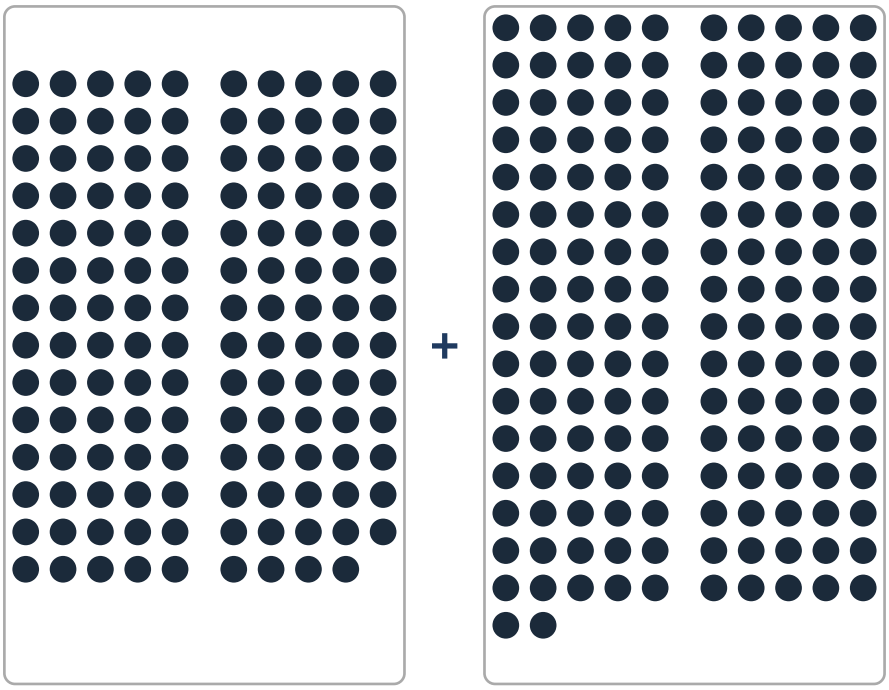

A) 299

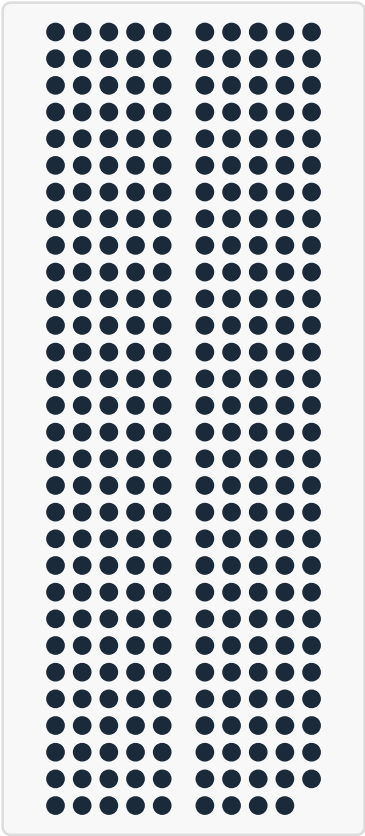

B) 301

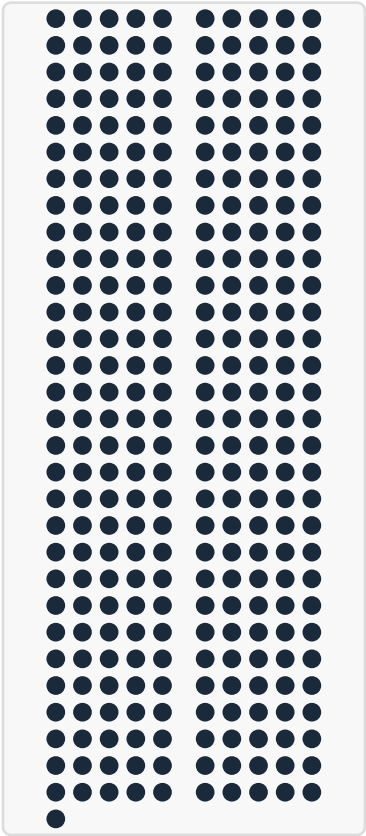

C) 303

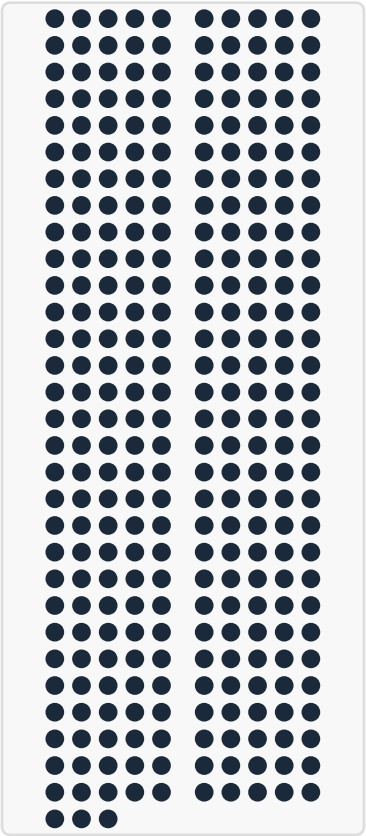

Add 100-200 — No. 5

Name: _____

2 **190 + 130 = ?**

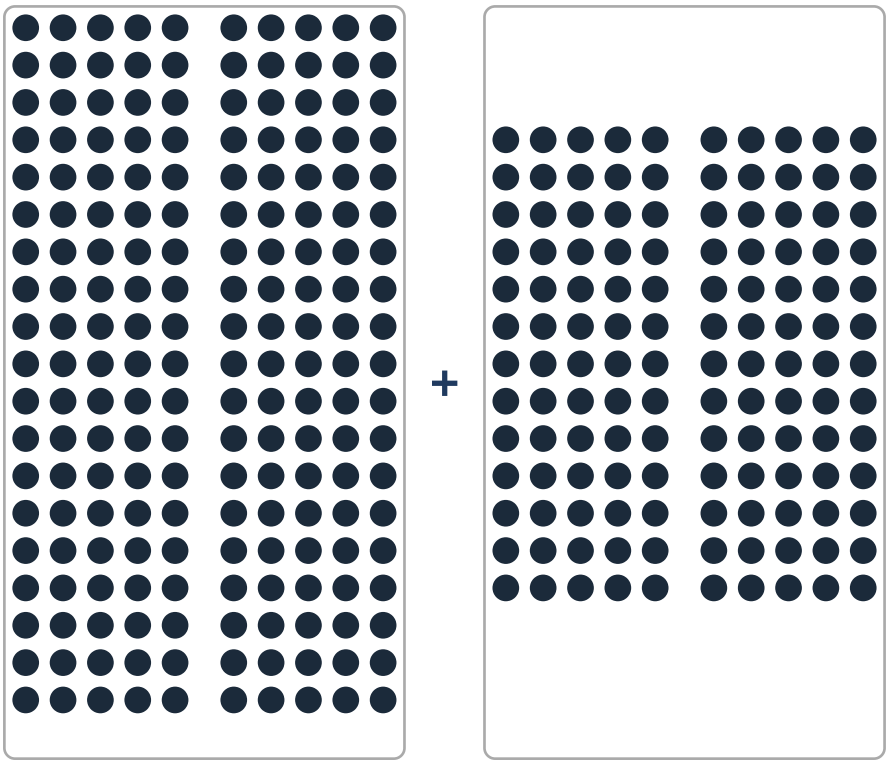

A) 320

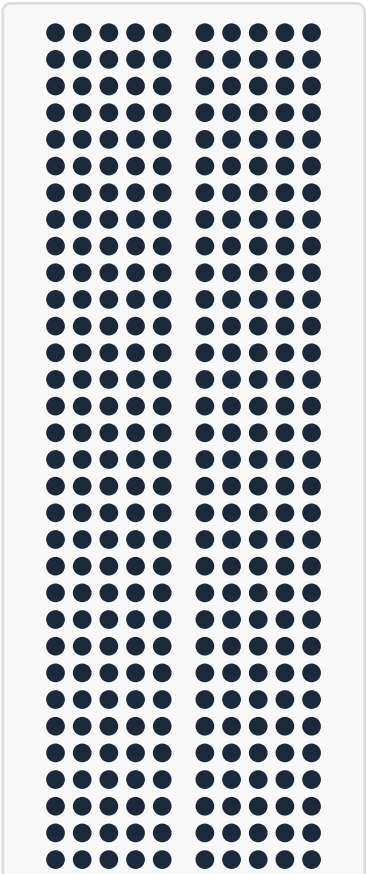

B) 321

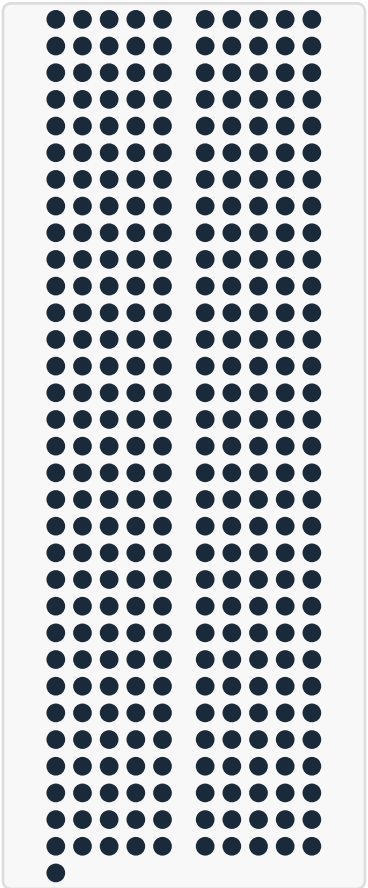

C) 322

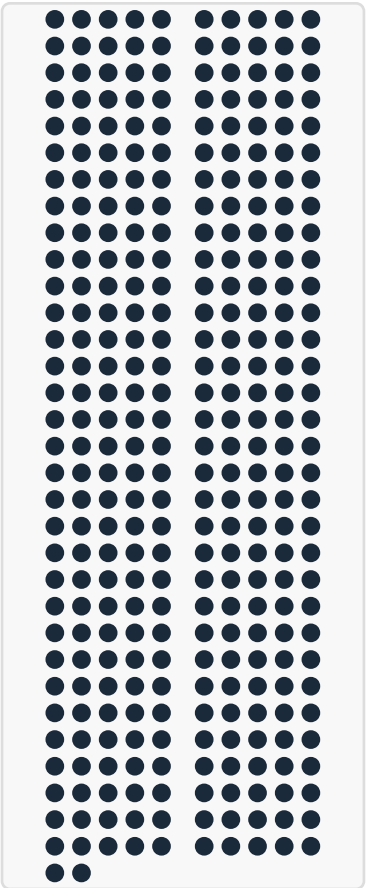

Add 100-200 — No. 5

Name: _____

3 **164 + 119 = ?**

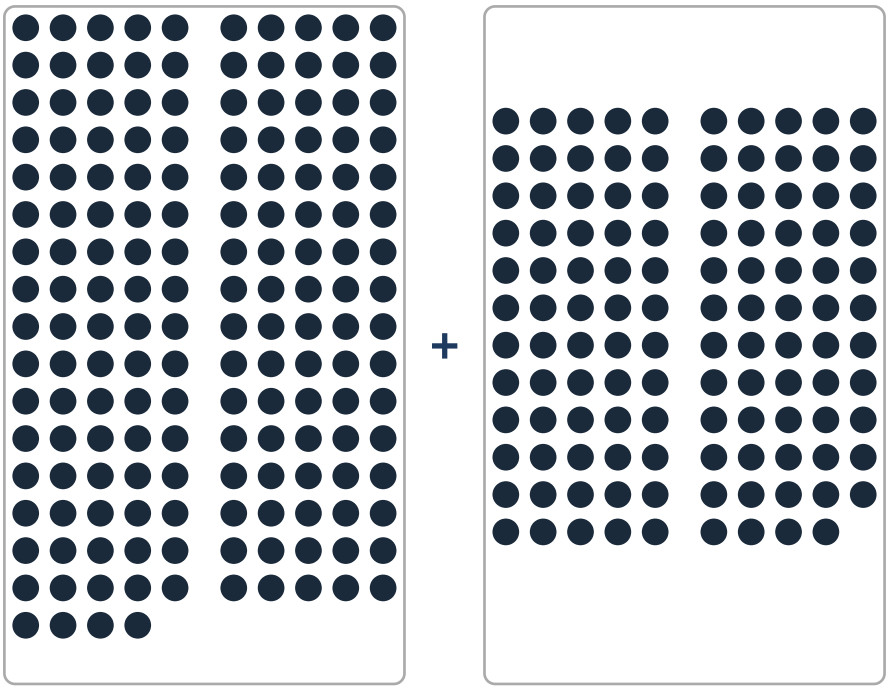

A) 281

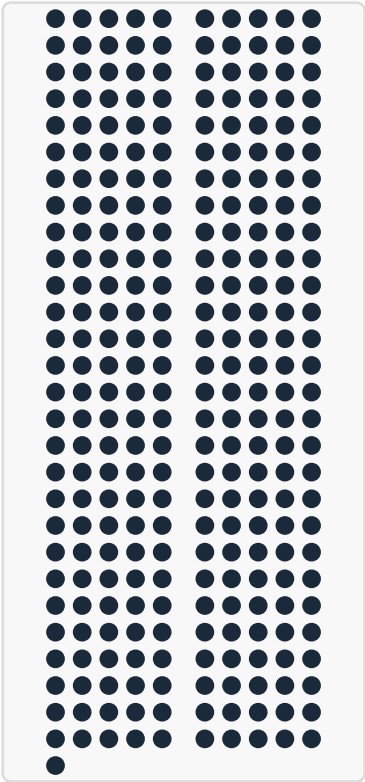

B) 282

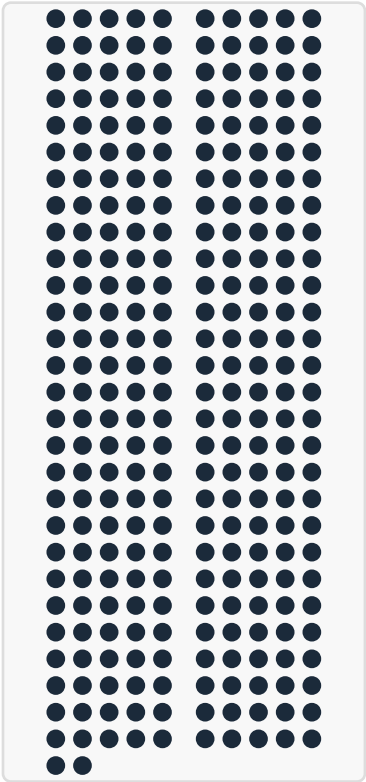

C) 283

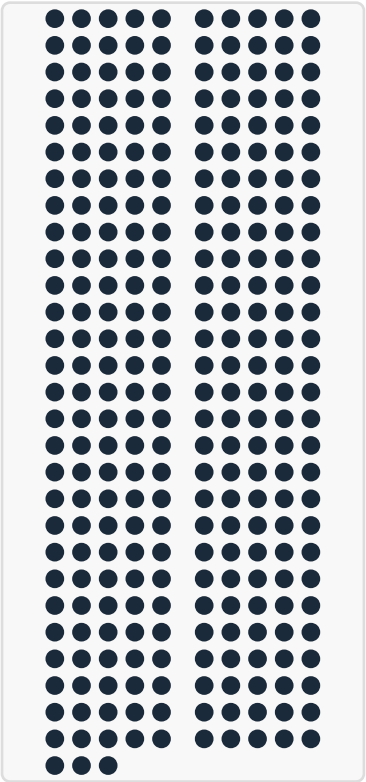

Add 100-200 — No. 5

Name: _____

4 180 + 127 = ?

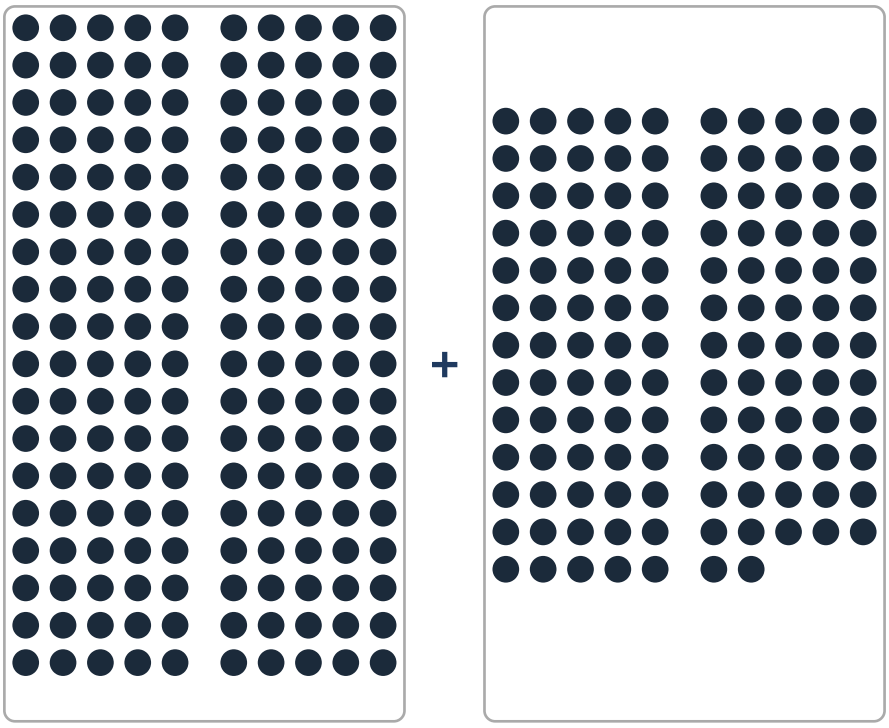

A) 307

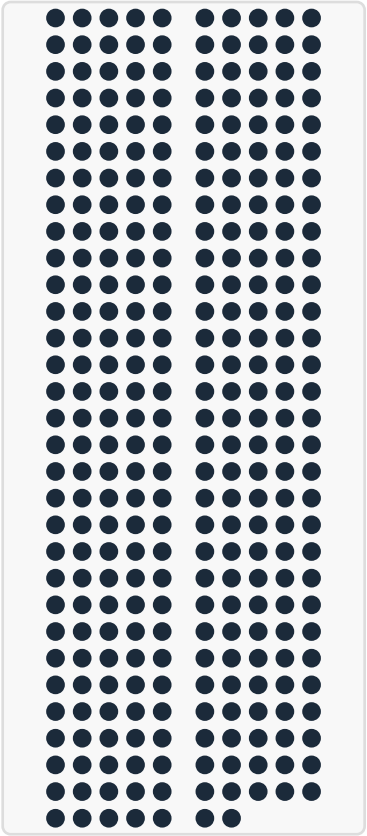

B) 308

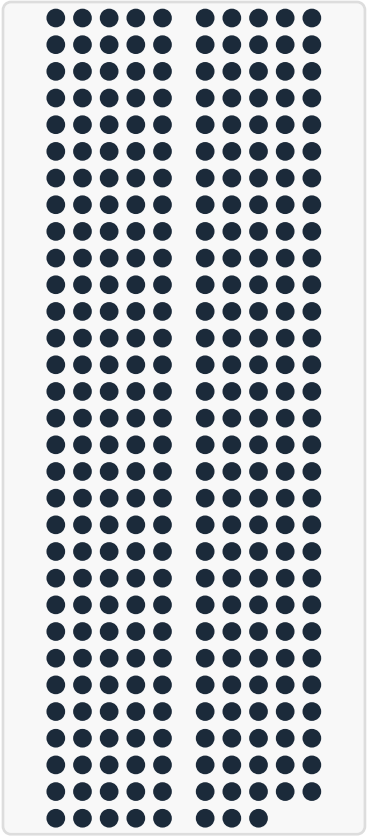

C) 304

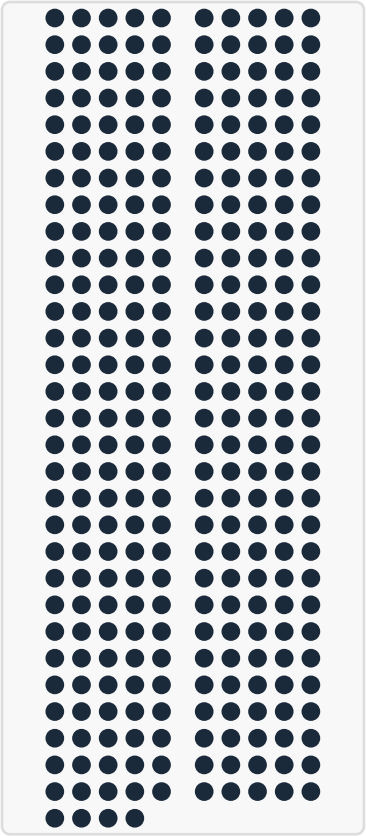

Add 100-200 — No. 5

Name: _____

5 **125 + 127 = ?**

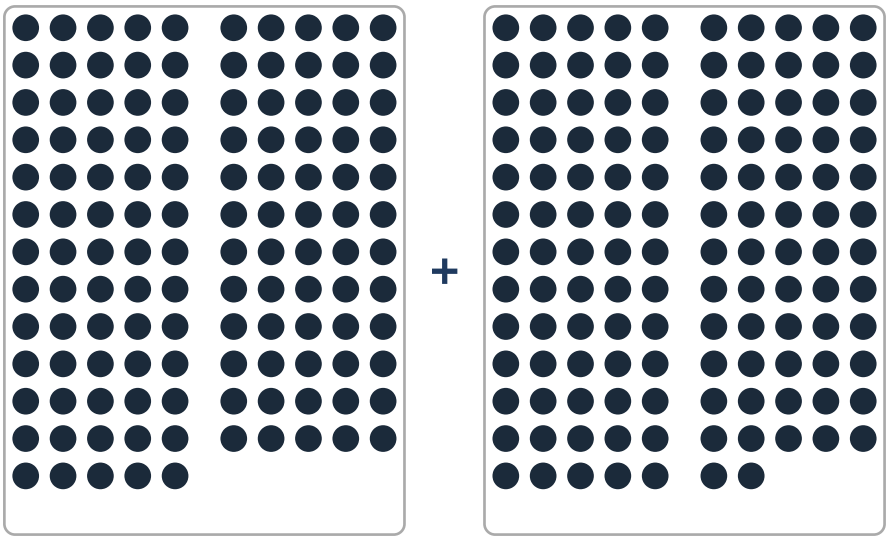

A) 250

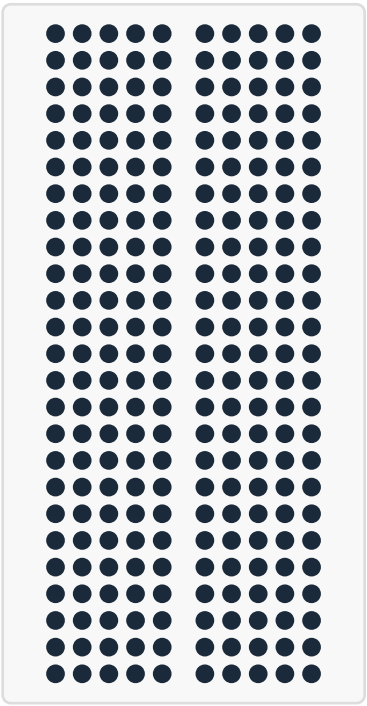

B) 253

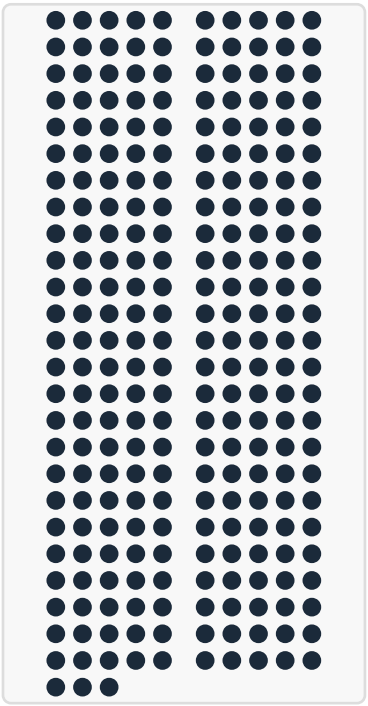

C) 252

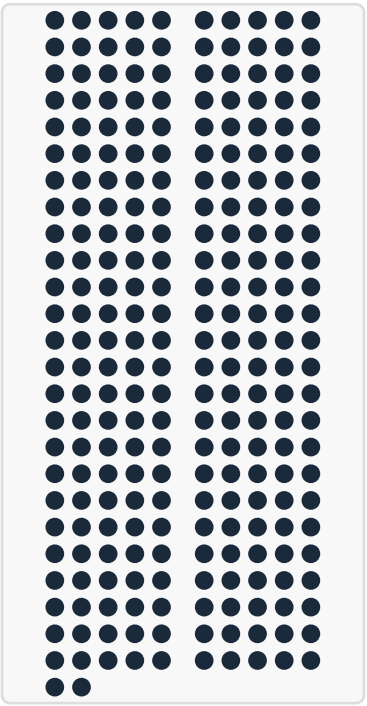

Add 100-200 — No. 5

Name: _____

6 **154 + 172 = ?**

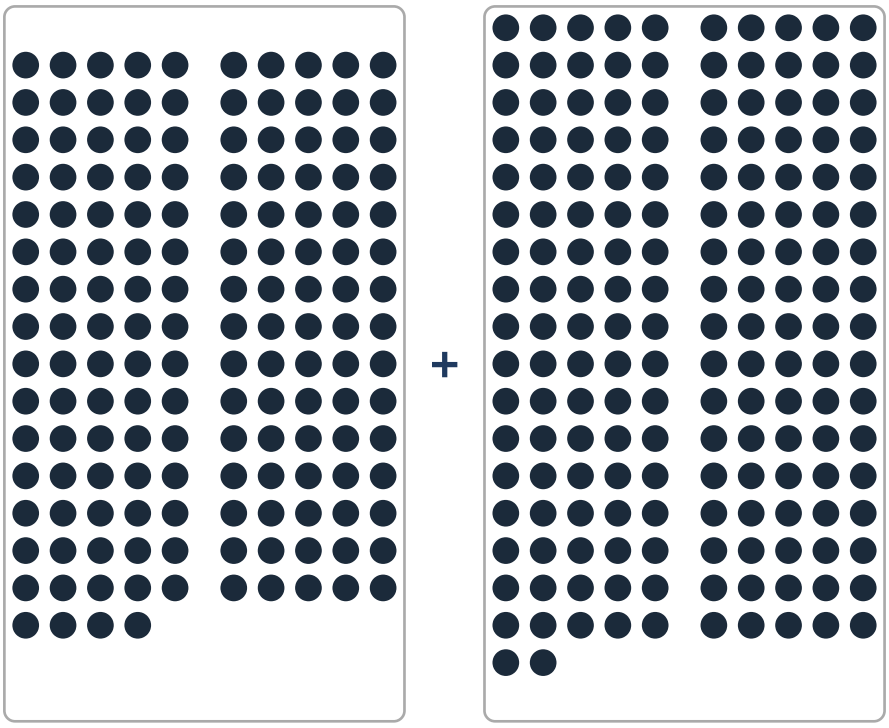

A) 325

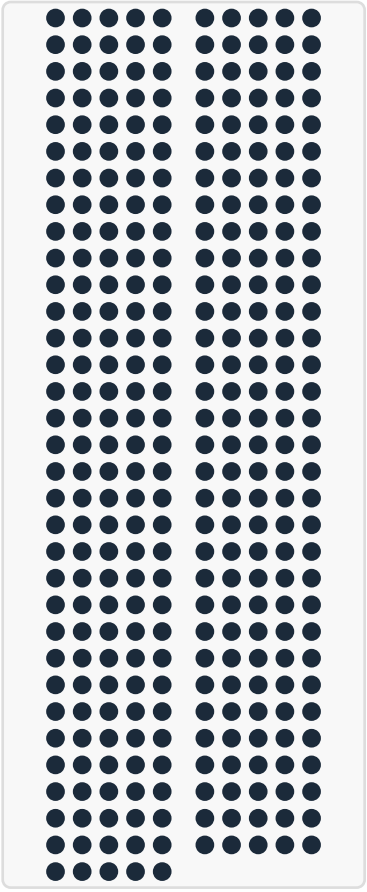

B) 326

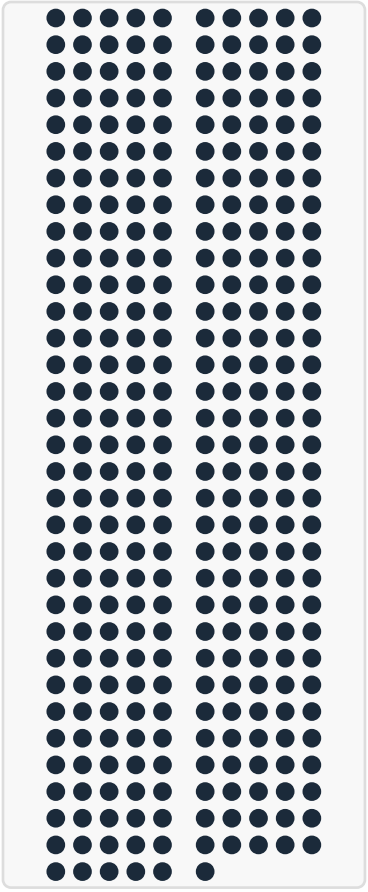

C) 328

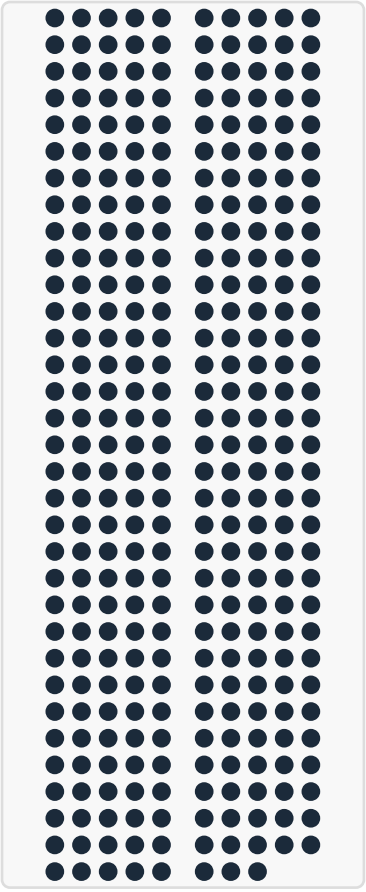

Add 100-200 — No. 5

Name: _____

7 **106 + 146 = ?**

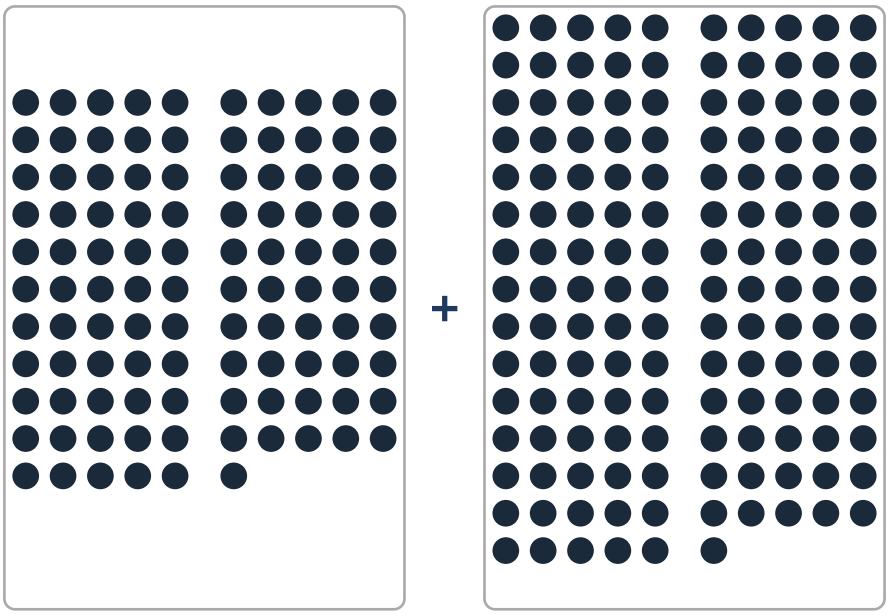

A) 250

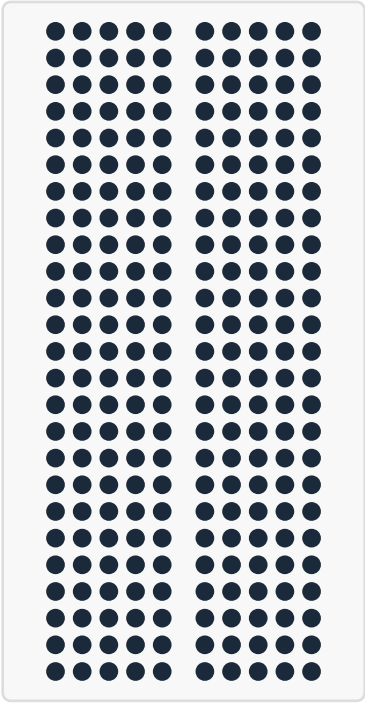

B) 252

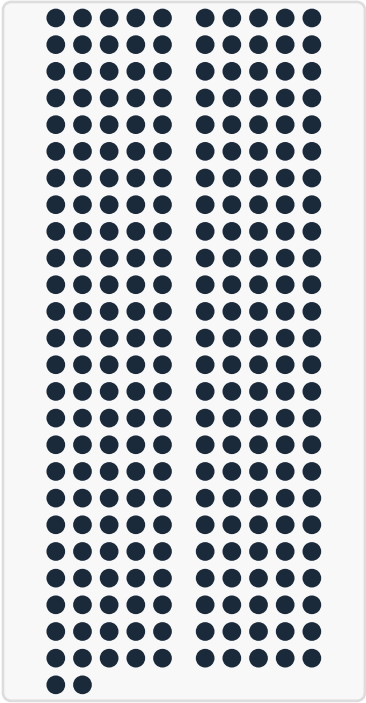

C) 254

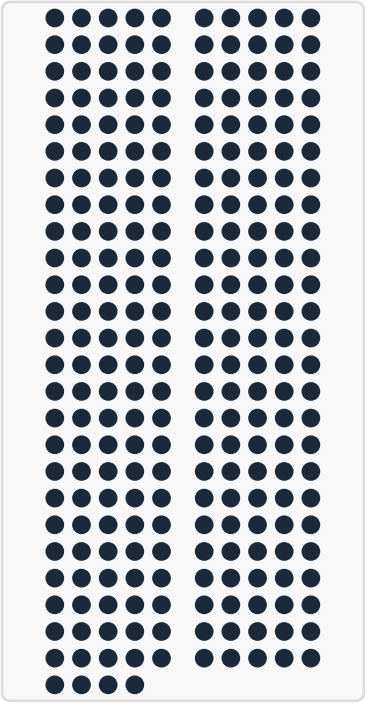

Add 100-200 — No. 5

Name: _____

8 192 + 122 = ?

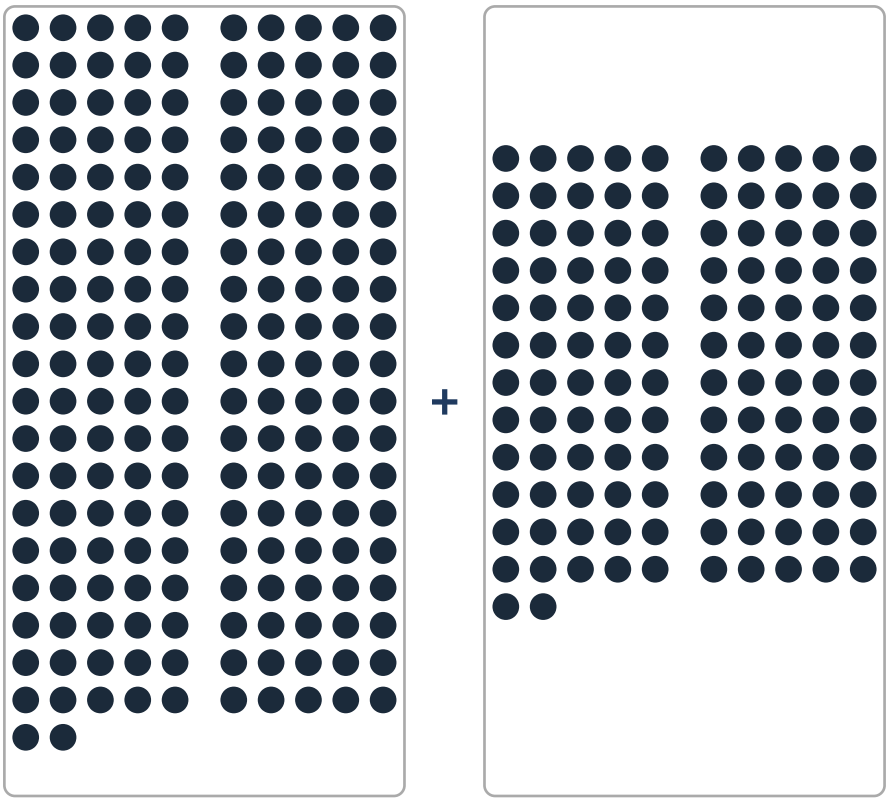

A) 312

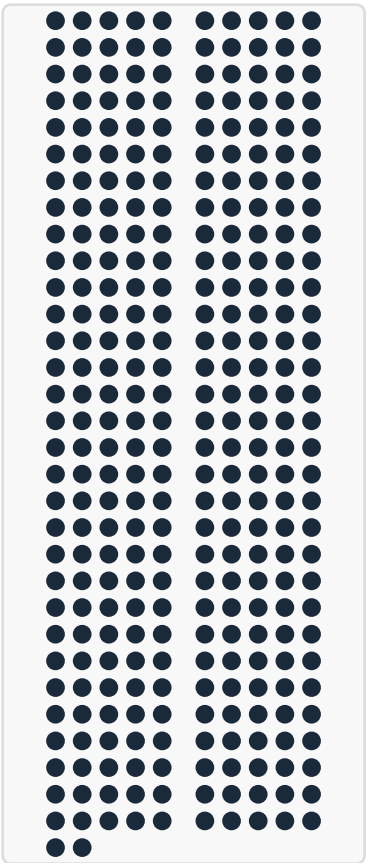

B) 315

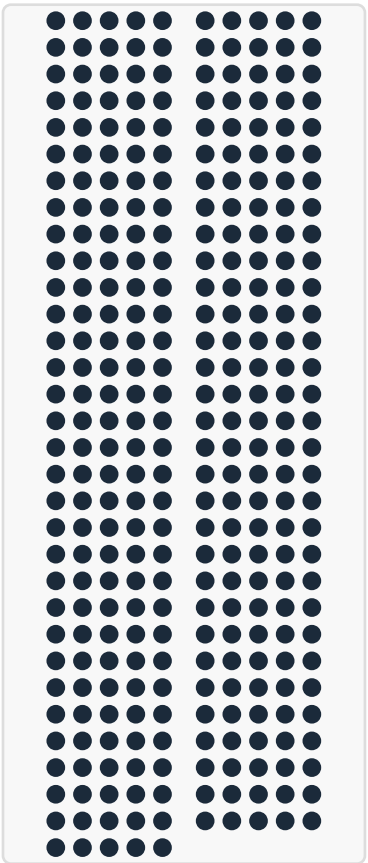

C) 314

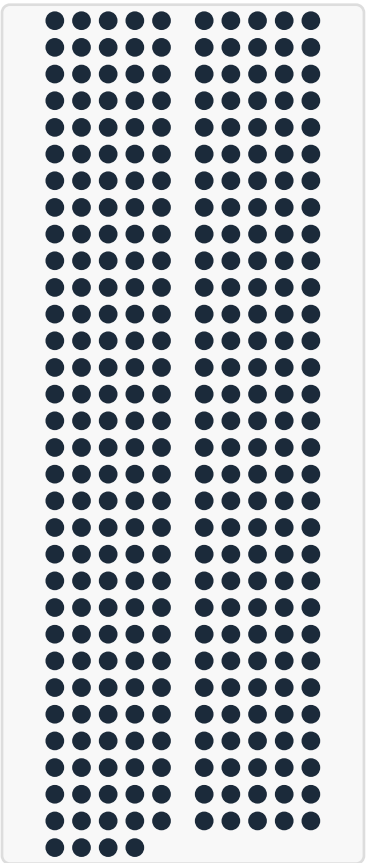

Add 100-200 — No. 5

Name: _____

9 **139 + 104 = ?**

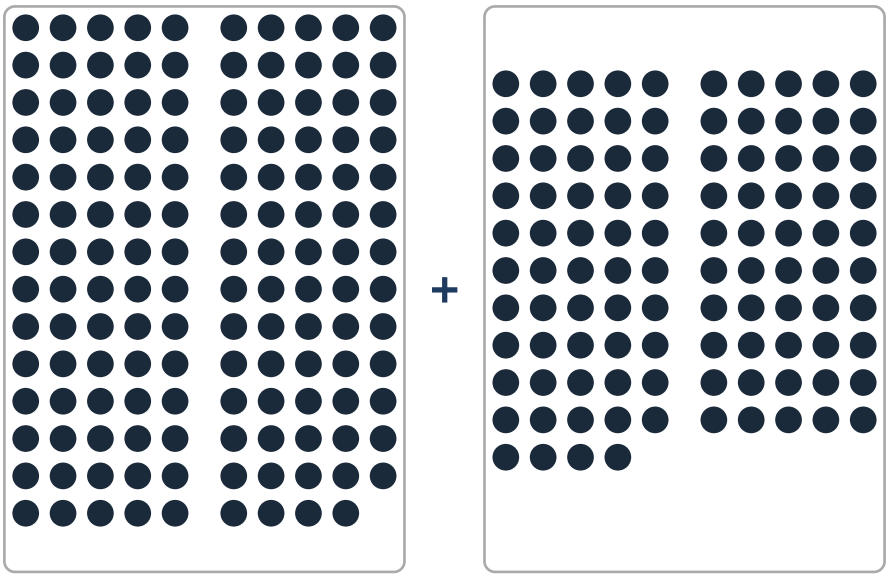

A) 244

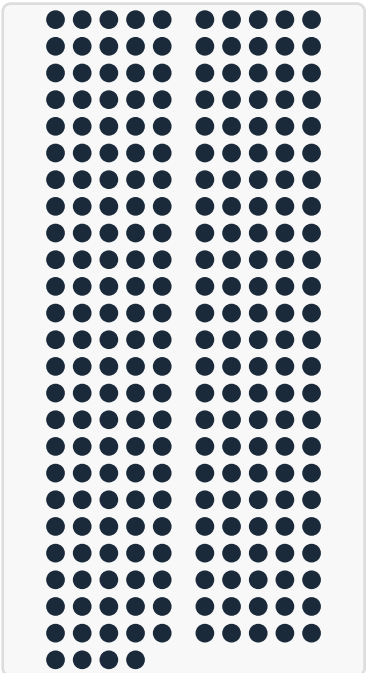

B) 243

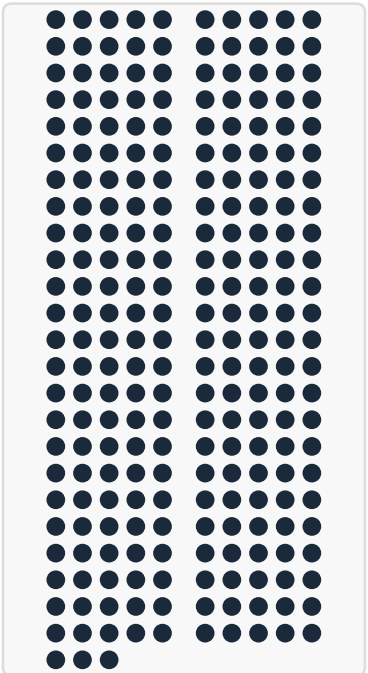

C) 245

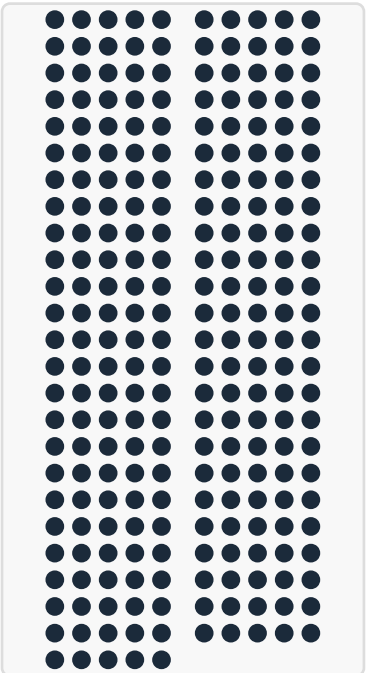

Add 100-200 — No. 5

Name: _____

10 **175 + 136 = ?**

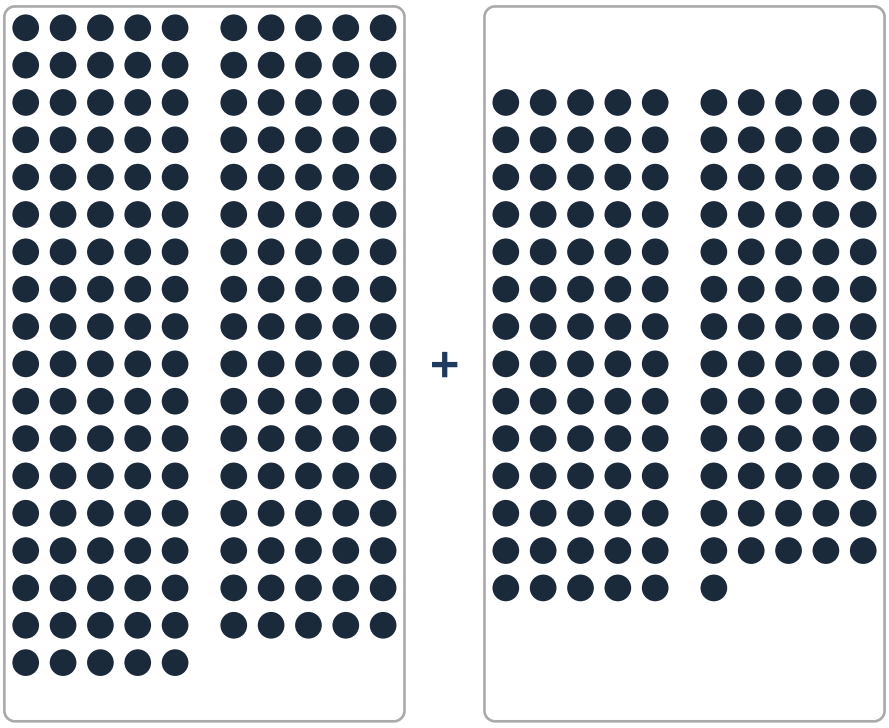

A) 311

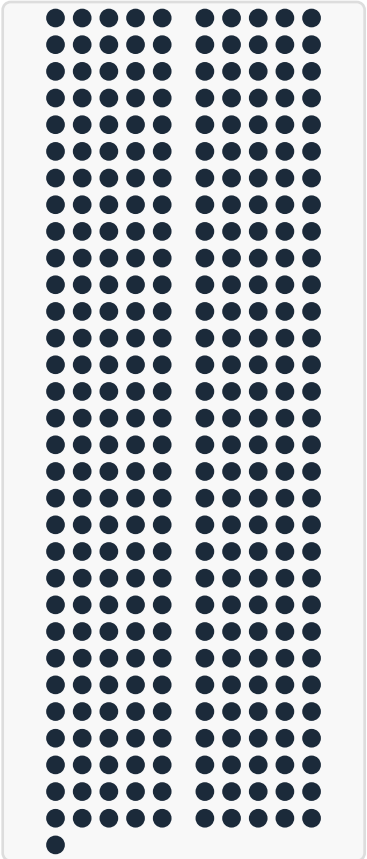

B) 308

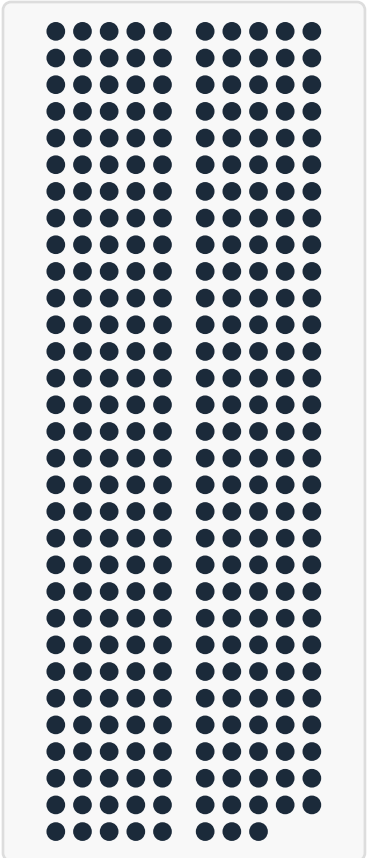

C) 309

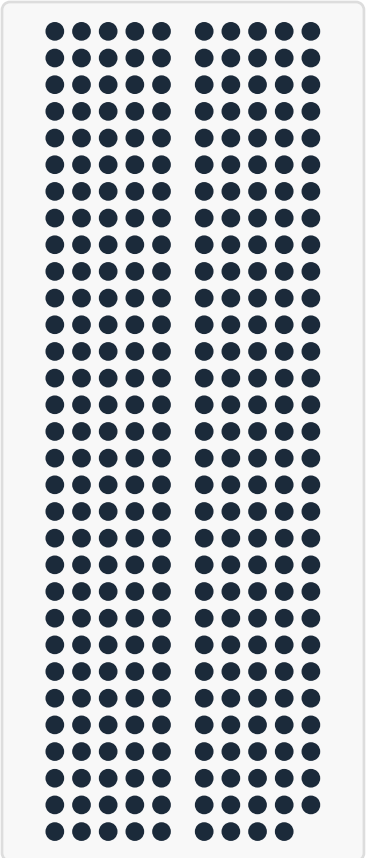

Add 100-200 — No. 5

Name: _____

11 **124 + 131 = ?**

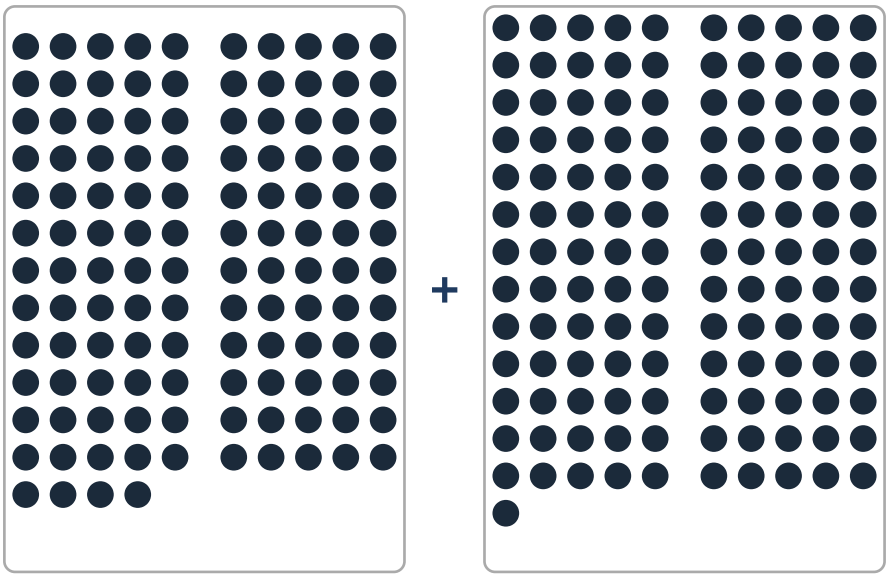

A) 255

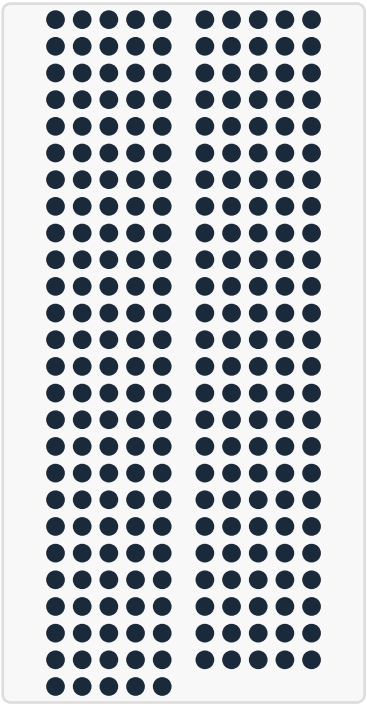

B) 257

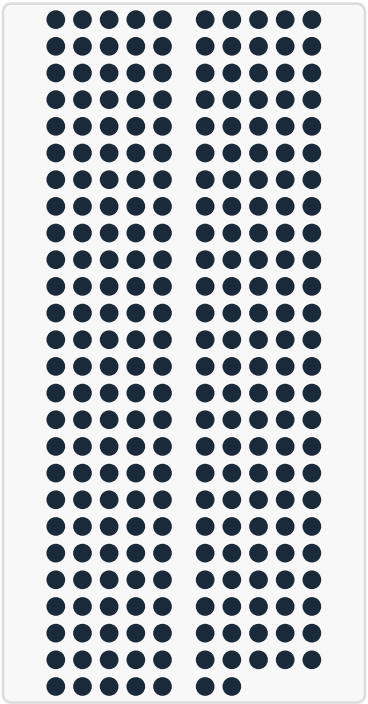

C) 252

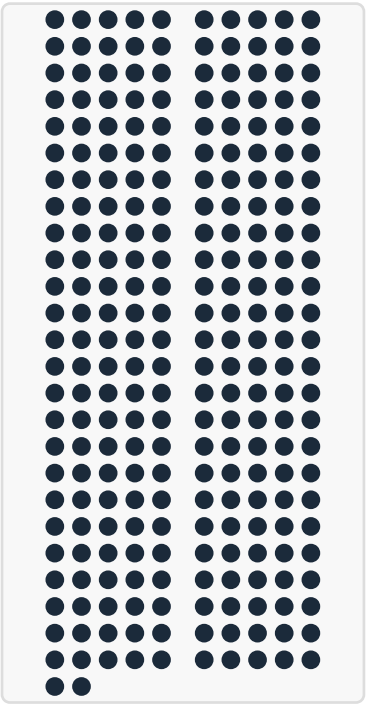

Add 100-200 — No. 5

Name: _____

12 **138 + 112 = ?**

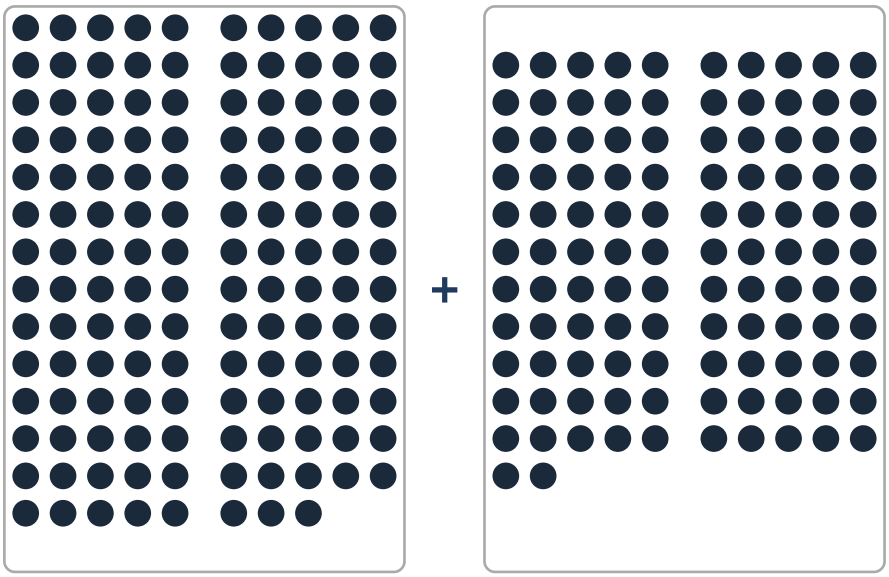

A) 250

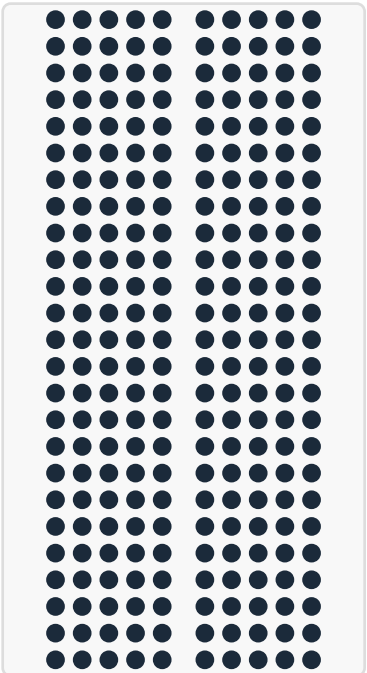

B) 248

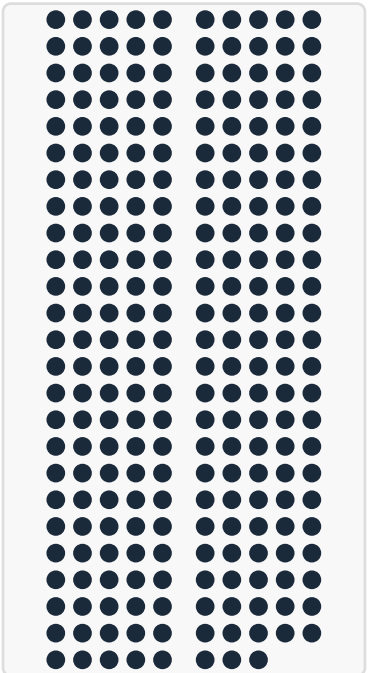

C) 247

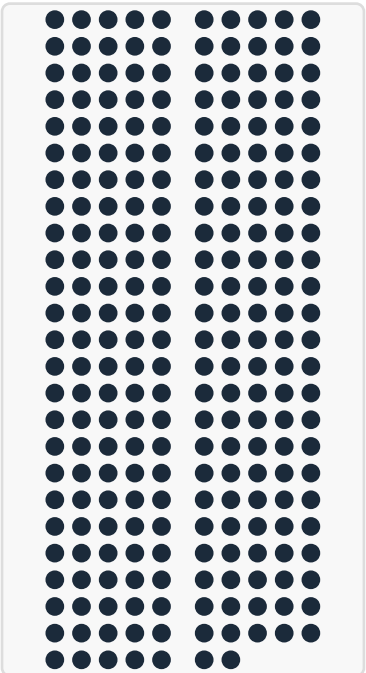

End of Add 100-200 — No. 5

Add 100-200 — No. 5 - Answer Key

1. B) 301	2. A) 320	3. C) 283	4. A) 307
5. C) 252	6. B) 326	7. B) 252	8. C) 314
9. B) 243	10. A) 311	11. A) 255	12. A) 250

Add 100-200

No. 6

12 Questions

Operations: Addition

Range: 100-200

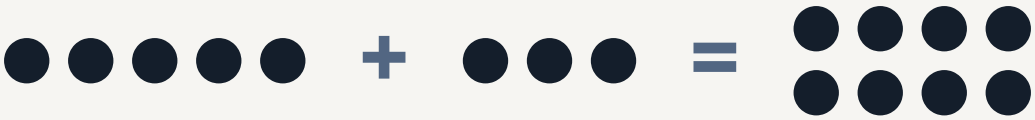

Supporting Differentiated Learning in Numeracy

Structured practice that supports skill development, growth, and confidence.

[1] Based on research into differentiated instruction and numeracy progression.

Add 100-200 — No. 6

Name: _____

1 **120 + 145 = ?**

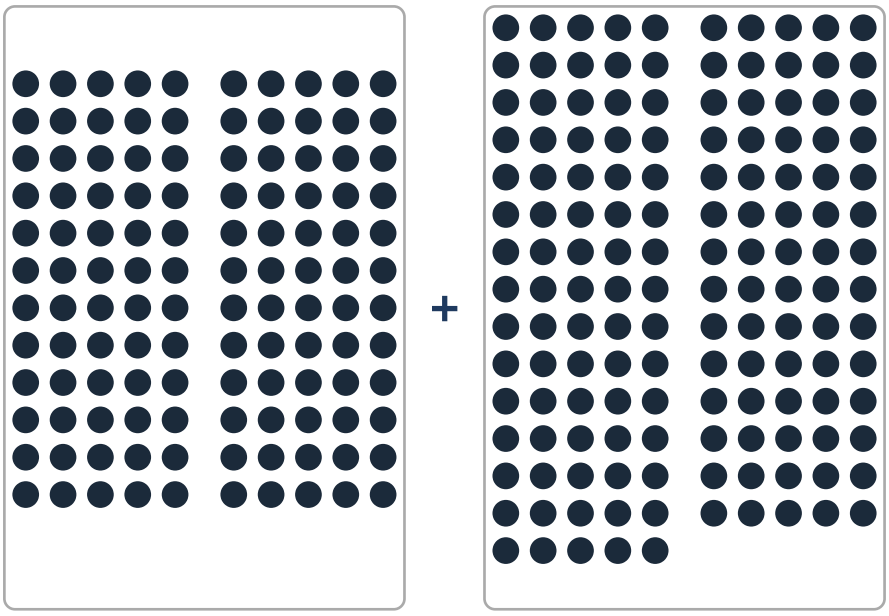

A) 266

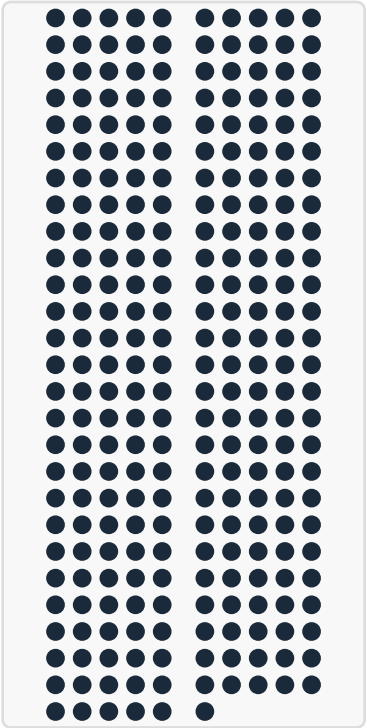

B) 268

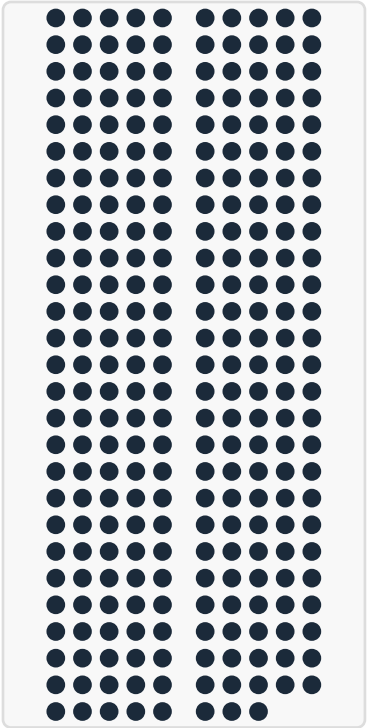

C) 265

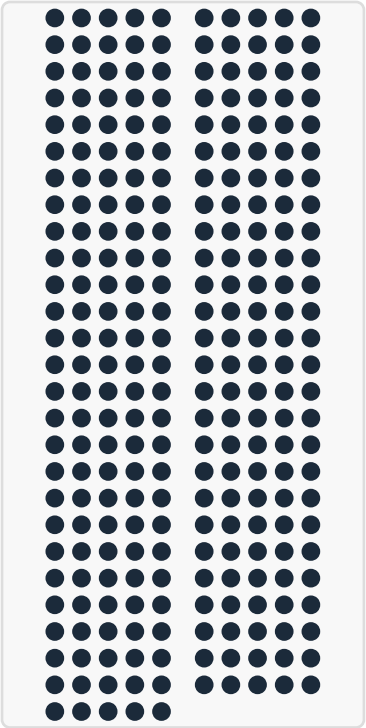

Add 100-200 — No. 6

Name: _____

2 **109 + 125 = ?**

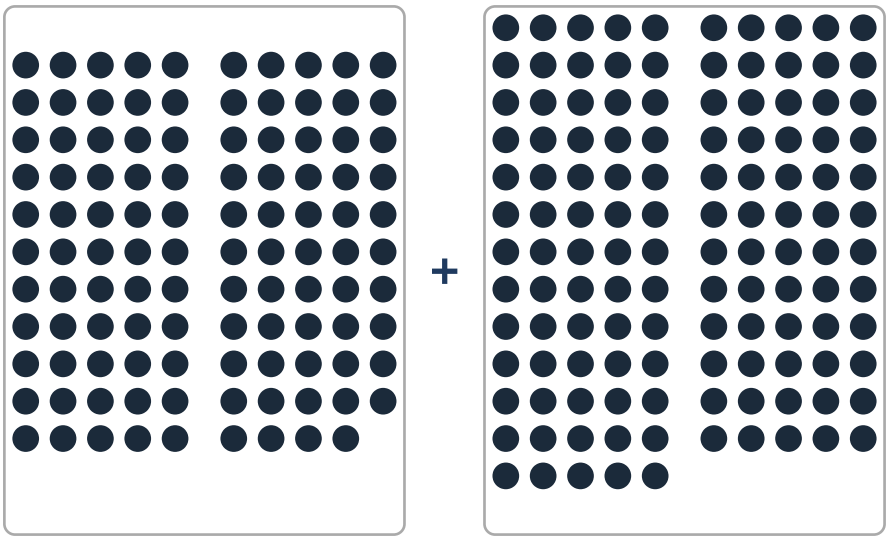

A) 236

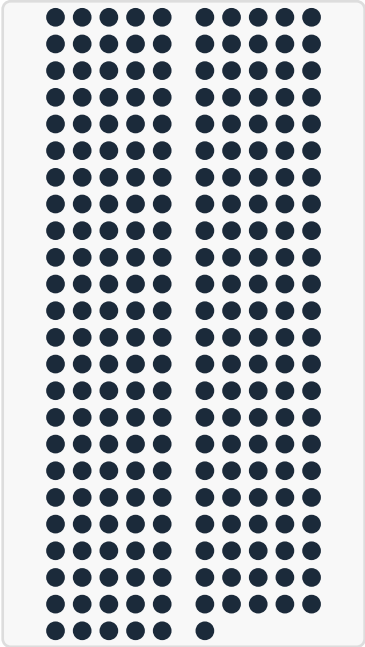

B) 234

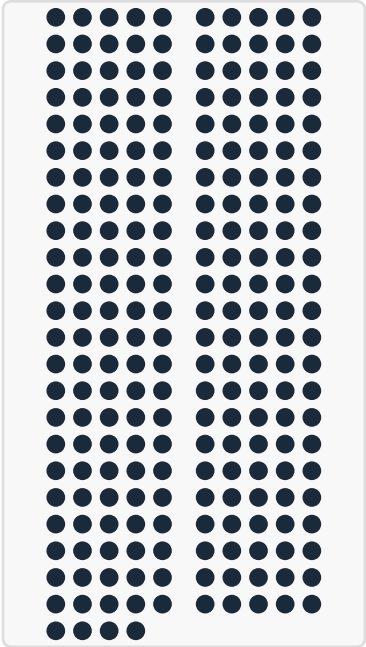

C) 232

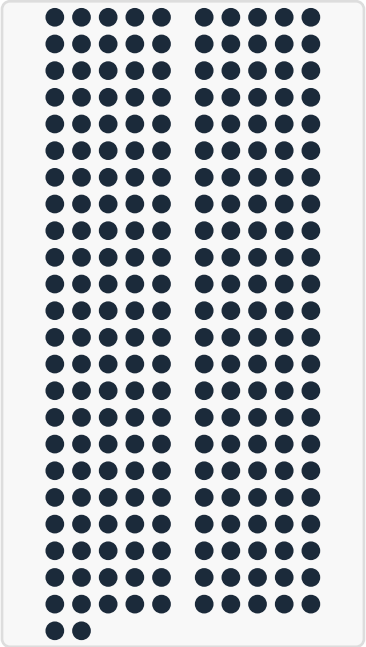

Add 100-200 — No. 6

Name: _____

3 **174 + 128 = ?**

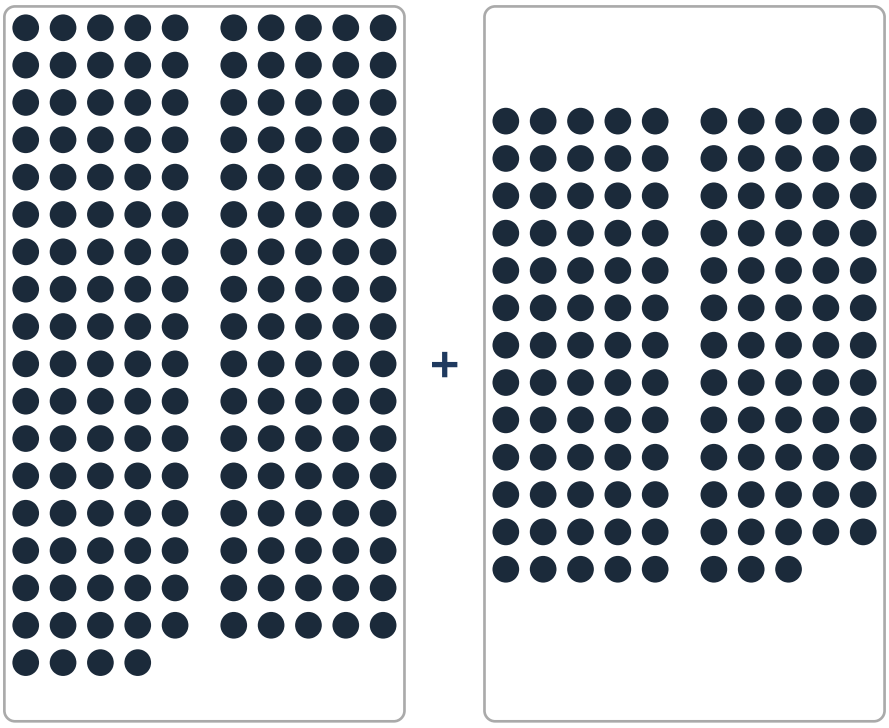

A) 302

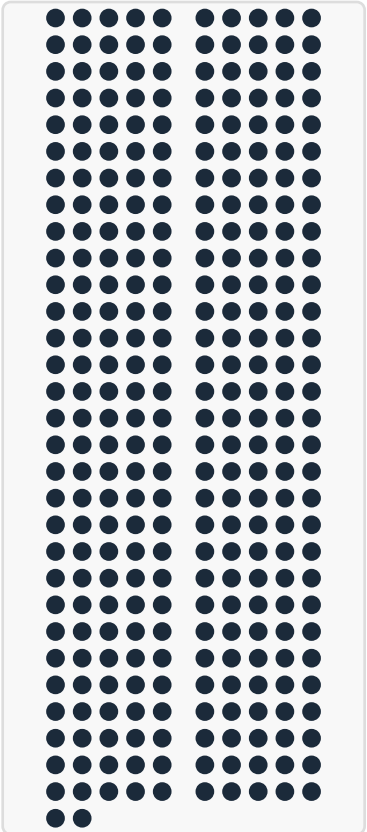

B) 299

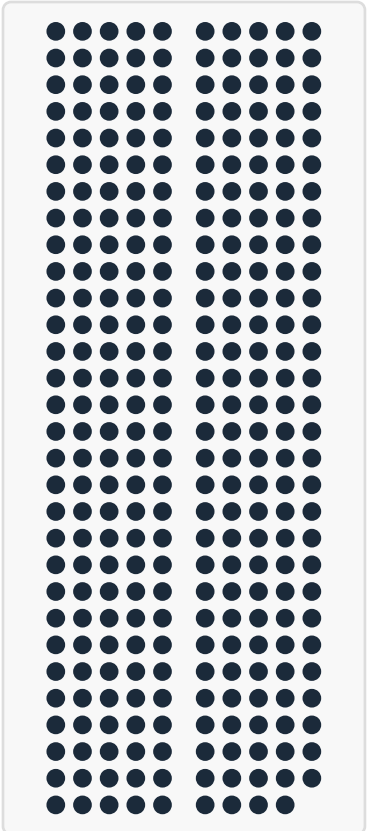

C) 304

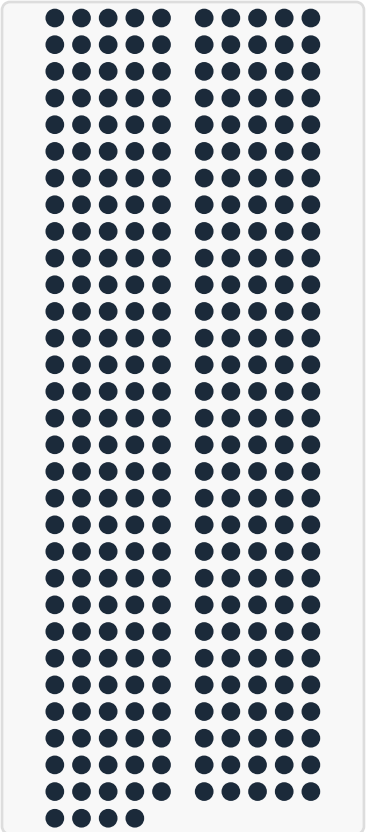

Add 100-200 — No. 6

Name: _____

4 **120 + 118 = ?**

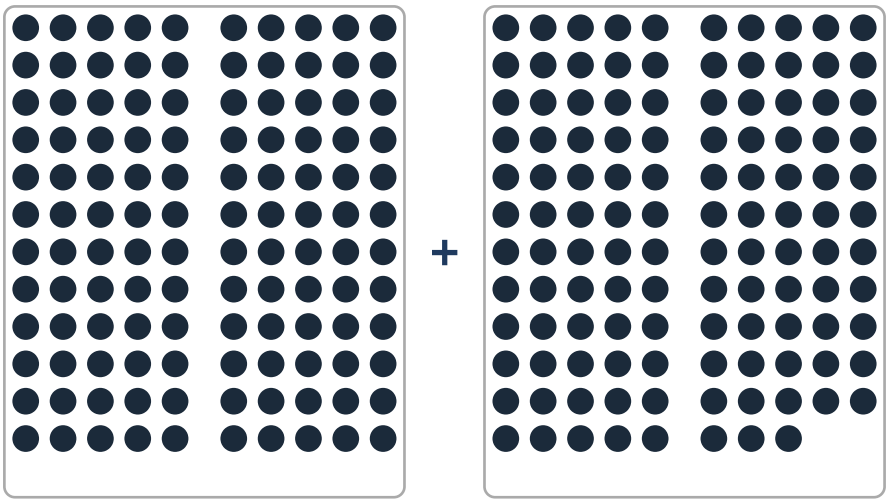

A) 238

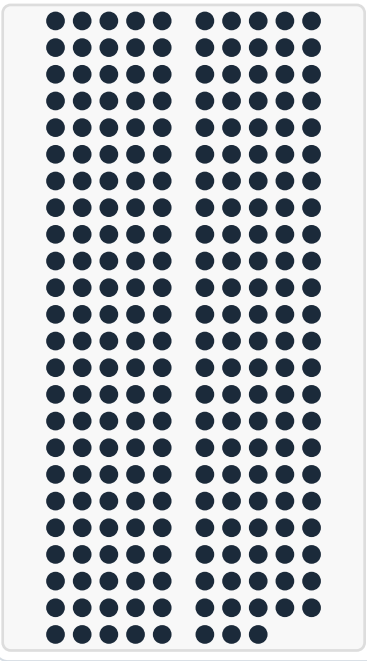

B) 237

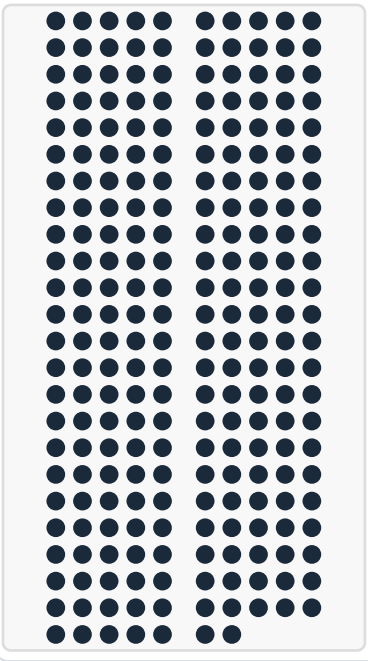

C) 239

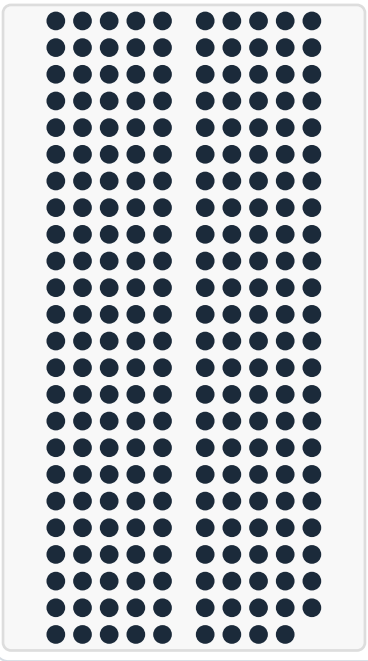

Add 100-200 — No. 6

Name: _____

5 122 + 182 = ?

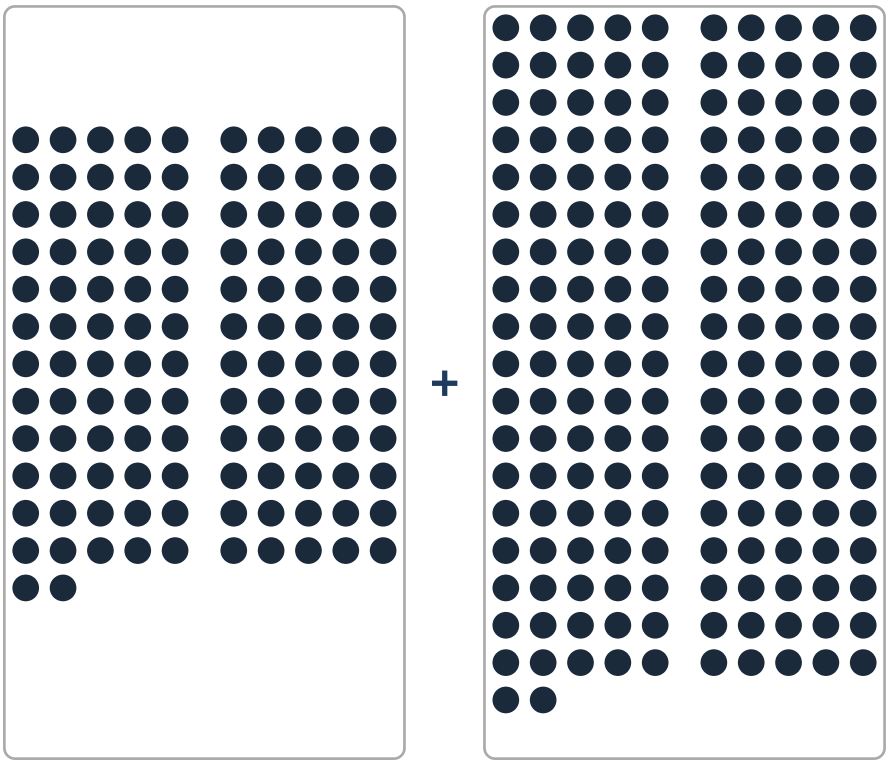

A) 304

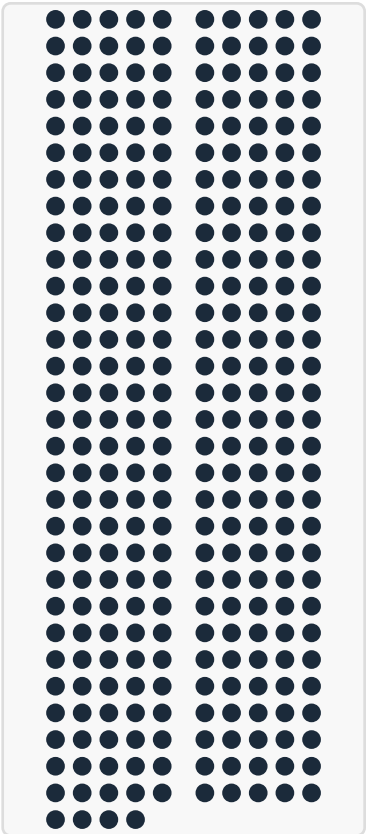

B) 301

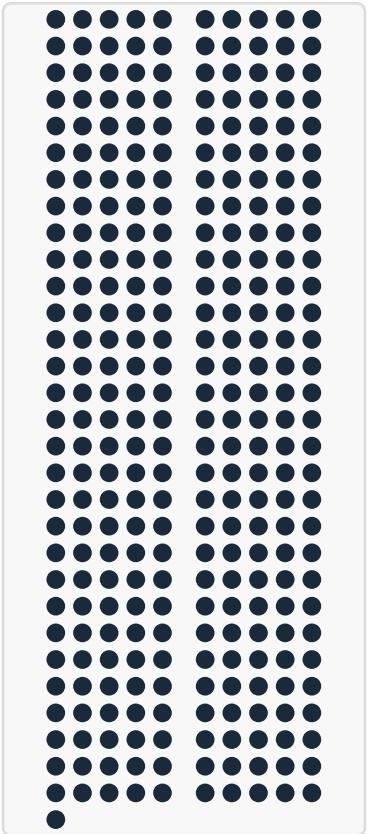

C) 307

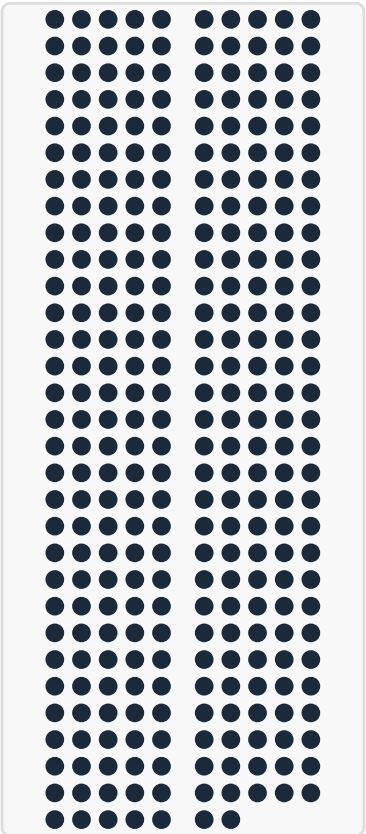

Add 100-200 — No. 6

Name: _____

6 **138 + 199 = ?**

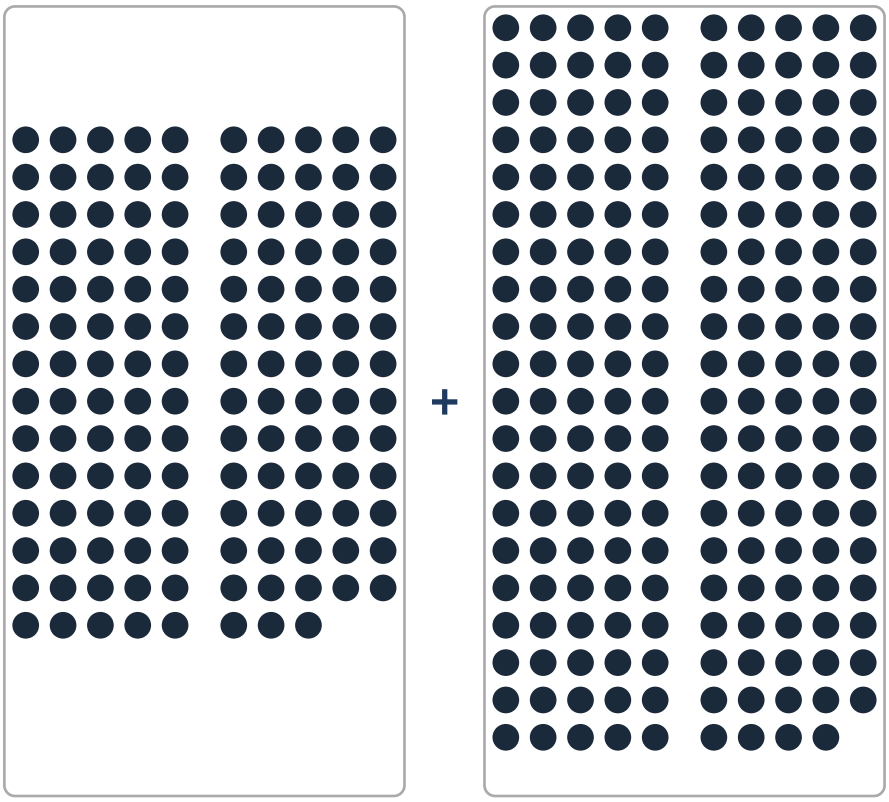

A) 336

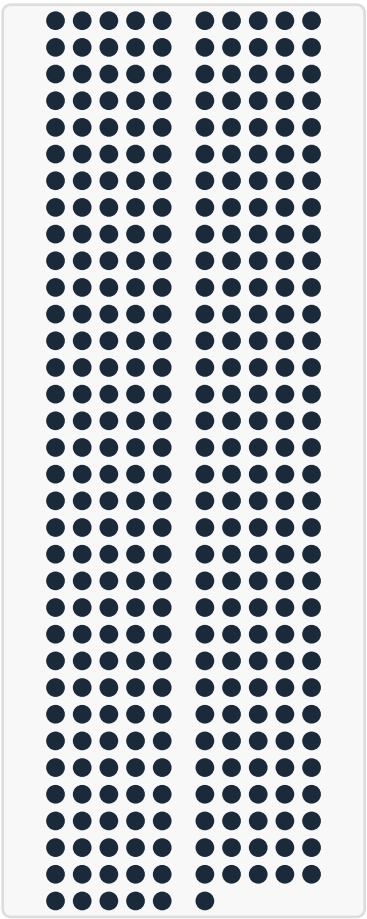

B) 334

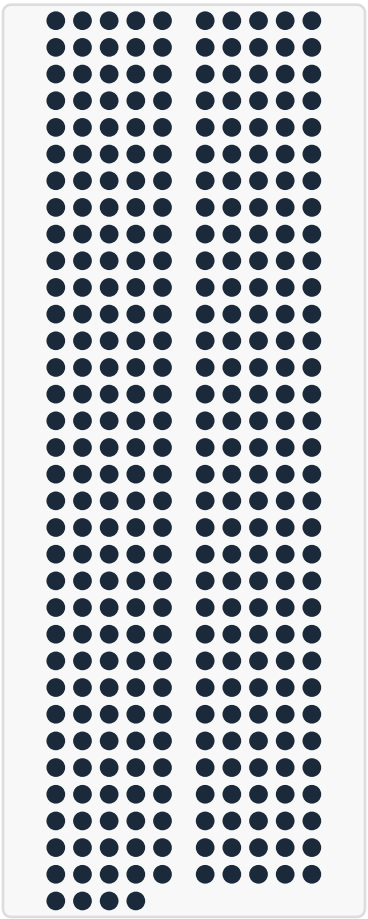

C) 337

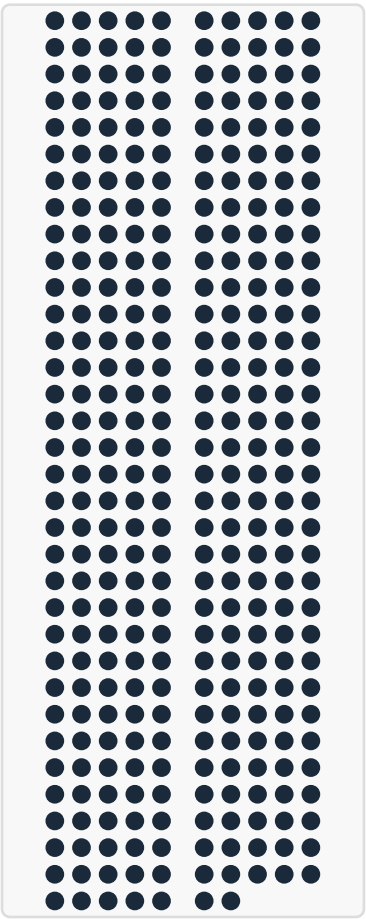

Add 100-200 — No. 6

Name: _____

7 **159 + 129 = ?**

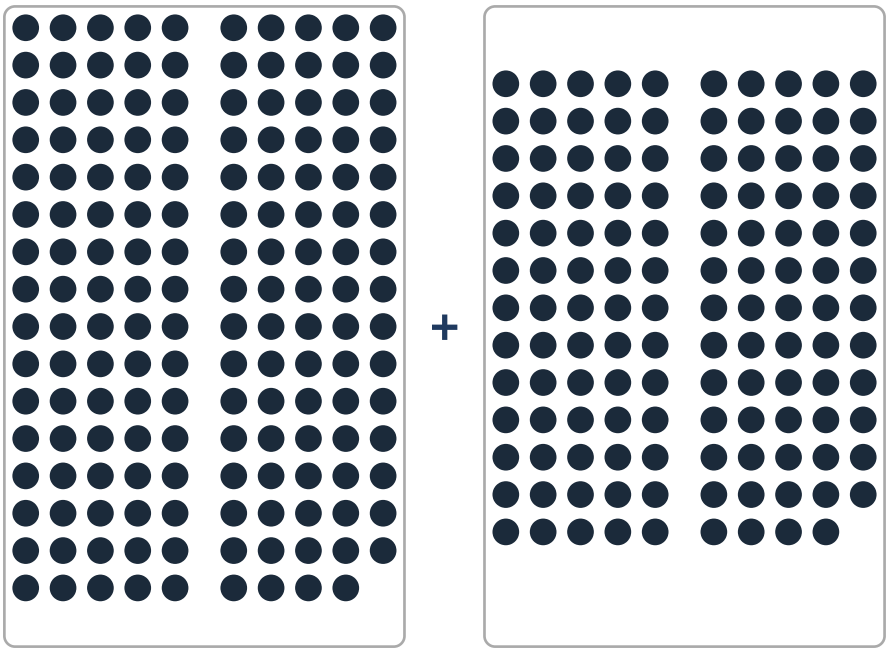

A) 290

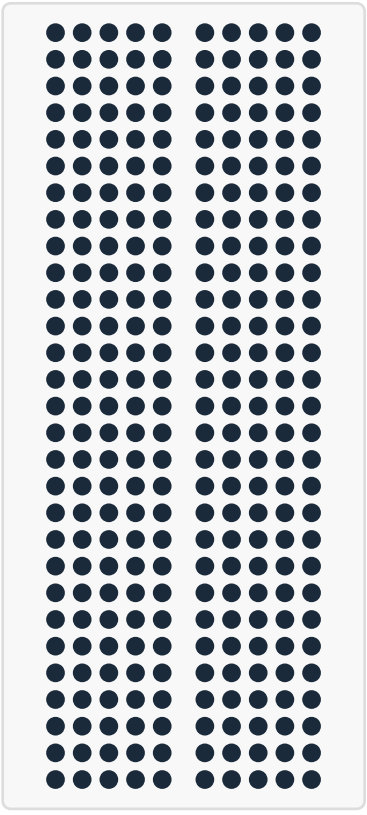

B) 288

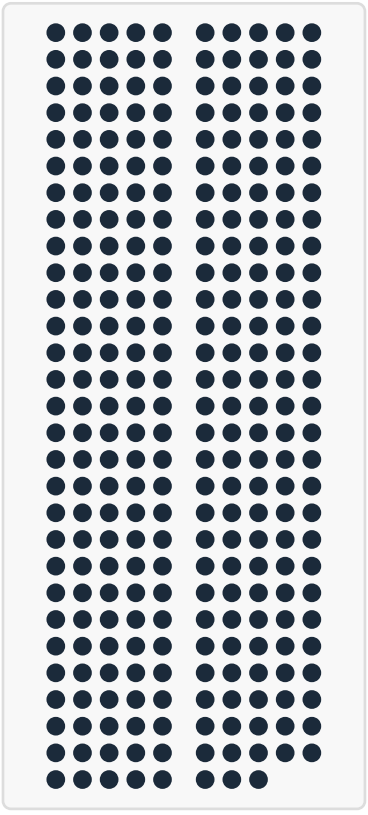

C) 291

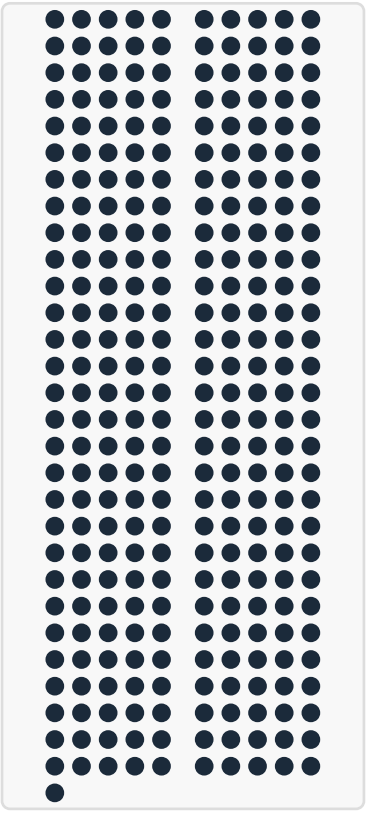

Add 100-200 — No. 6

Name: _____

8 **132 + 200 = ?**

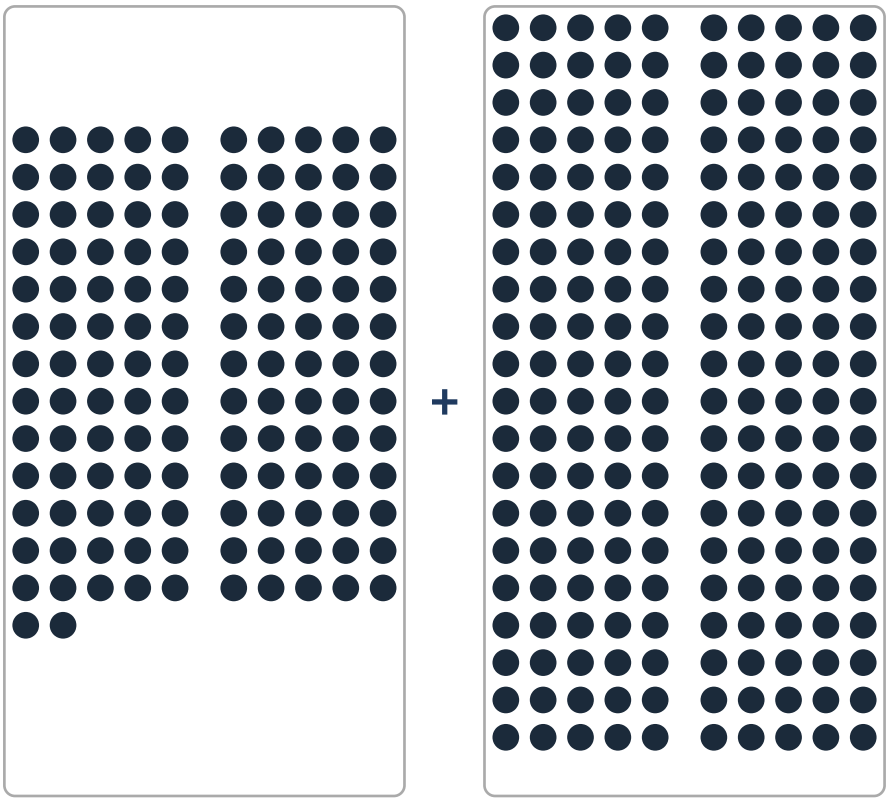

A) 332

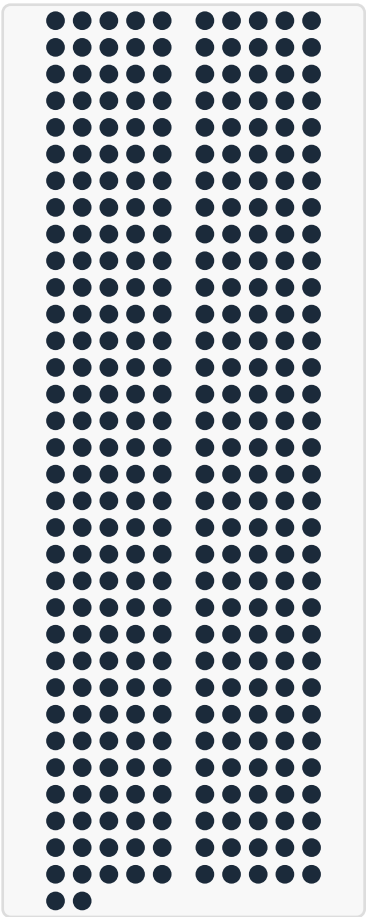

B) 329

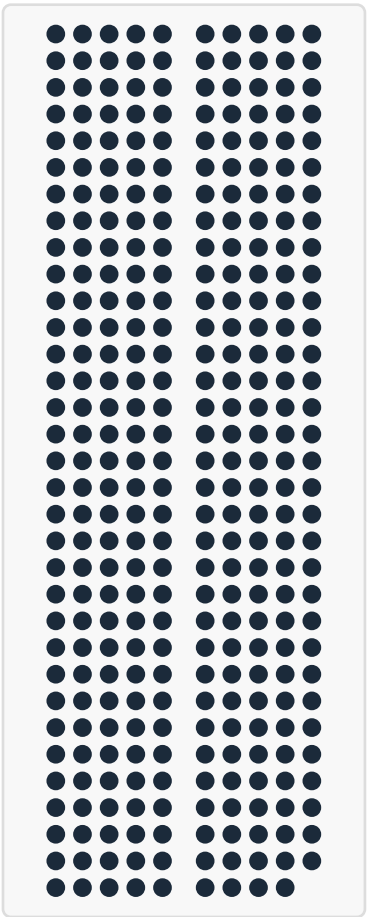

C) 335

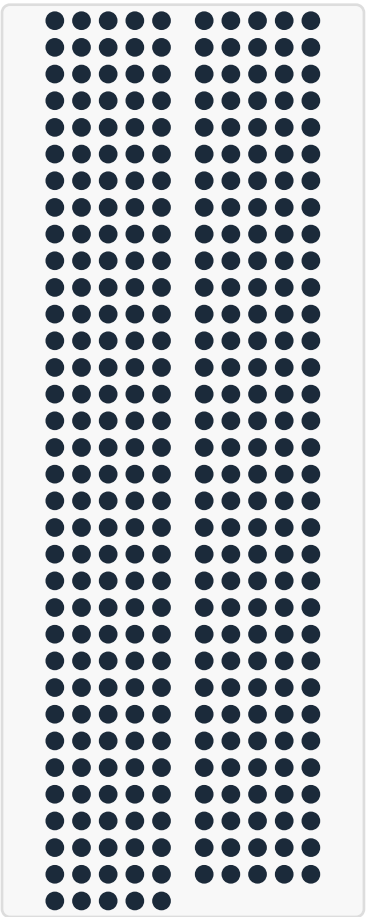

Add 100-200 — No. 6

Name: _____

9 **124 + 151 = ?**

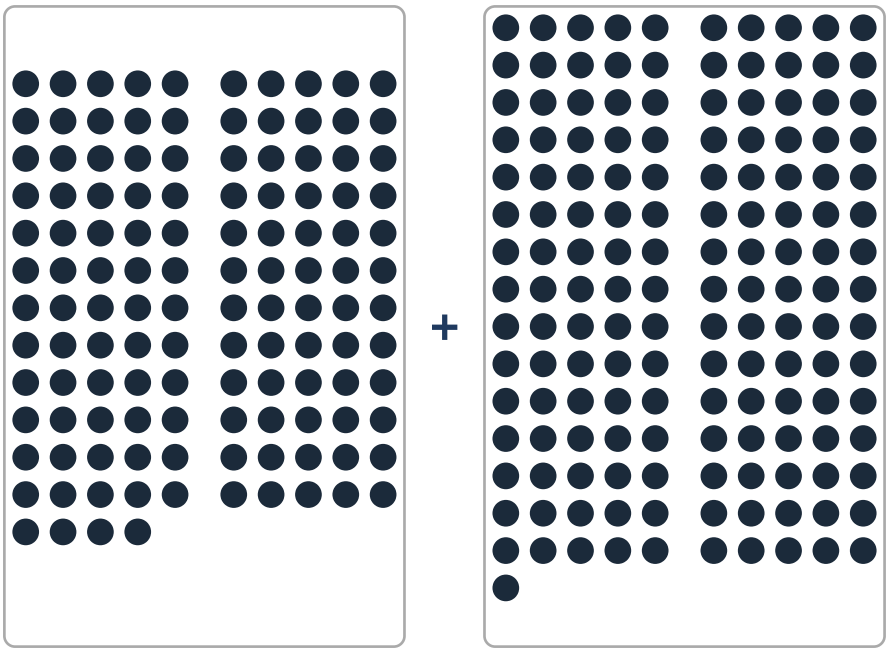

A) 275

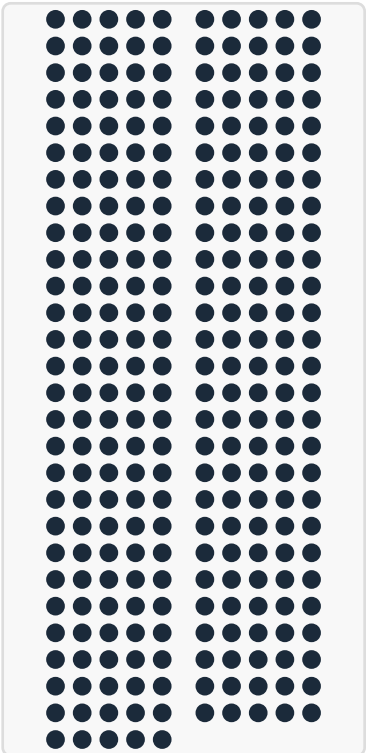

B) 273

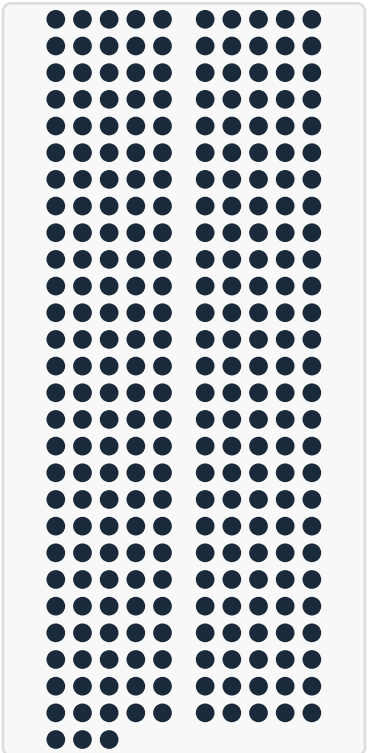

C) 278

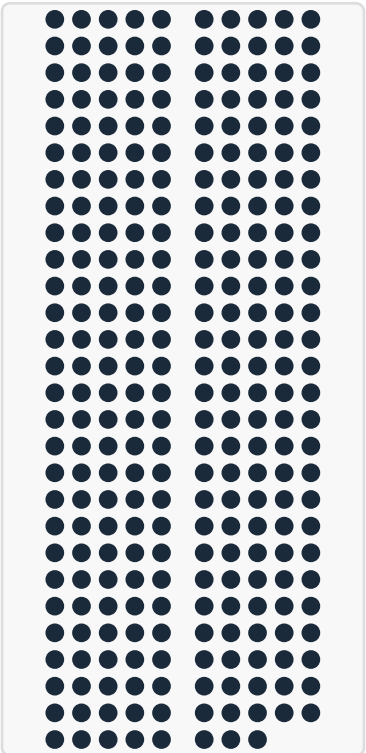

Add 100-200 — No. 6

Name: _____

10 **102 + 198 = ?**

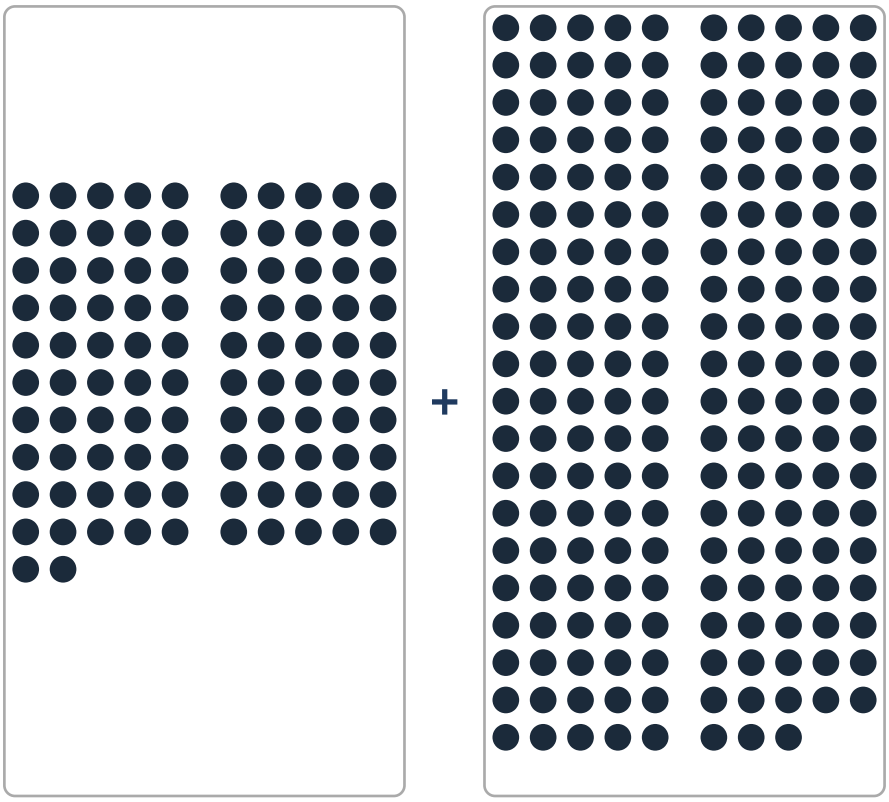

A) 301

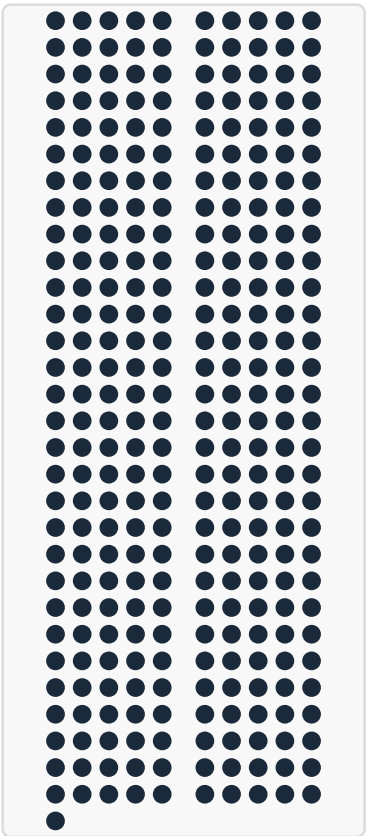

B) 299

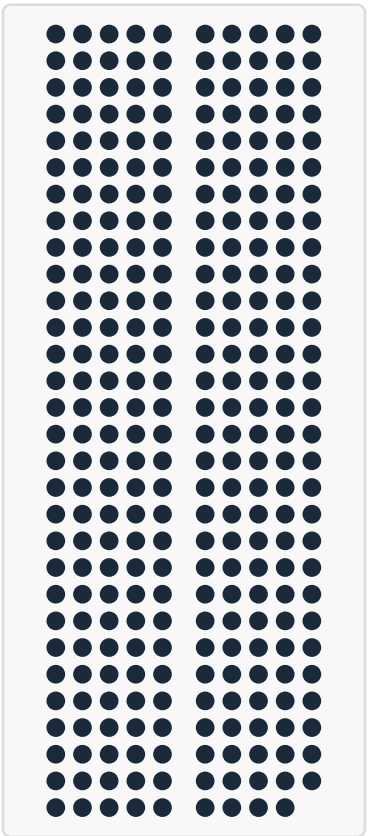

C) 300

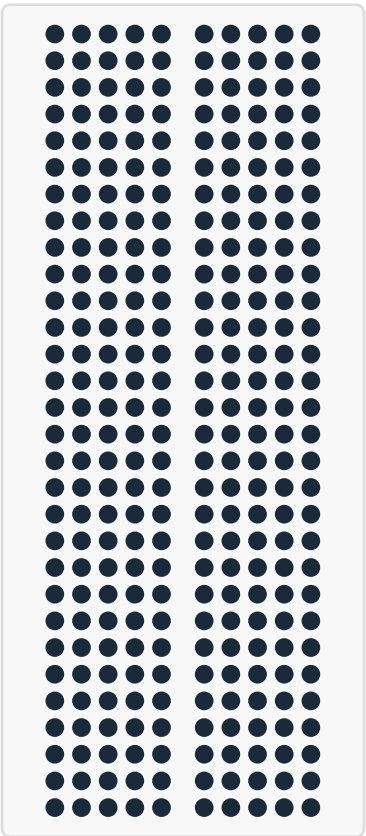

Add 100-200 — No. 6

Name: _____

11 **137 + 171 = ?**

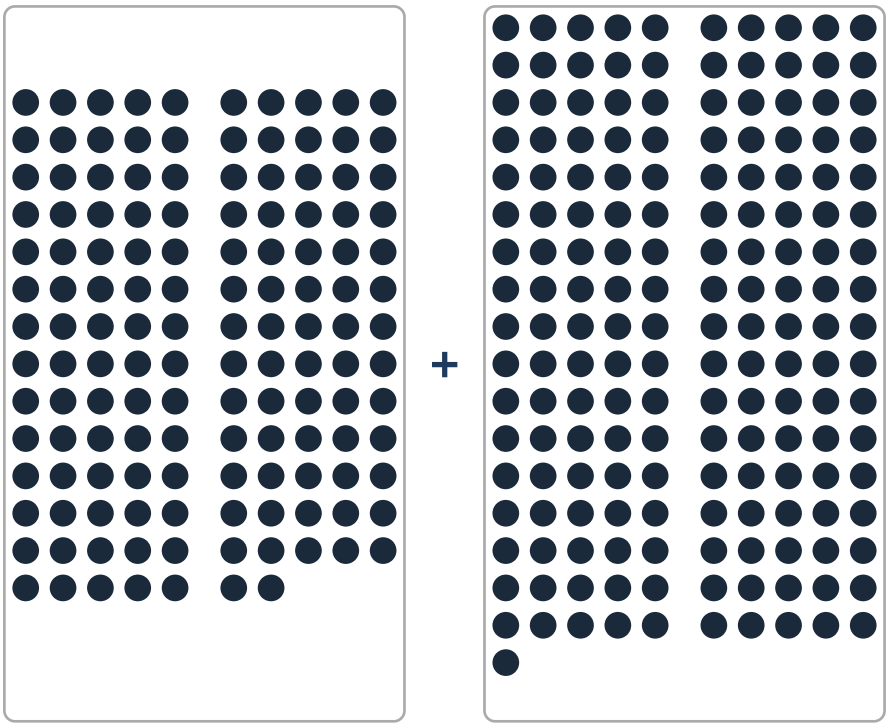

A) 308

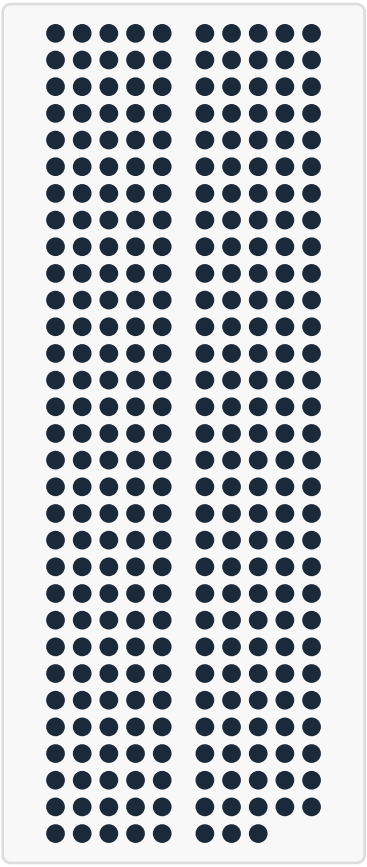

B) 307

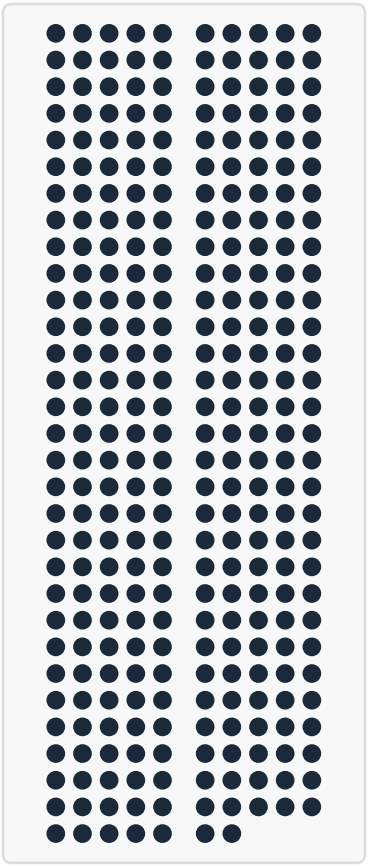

C) 311

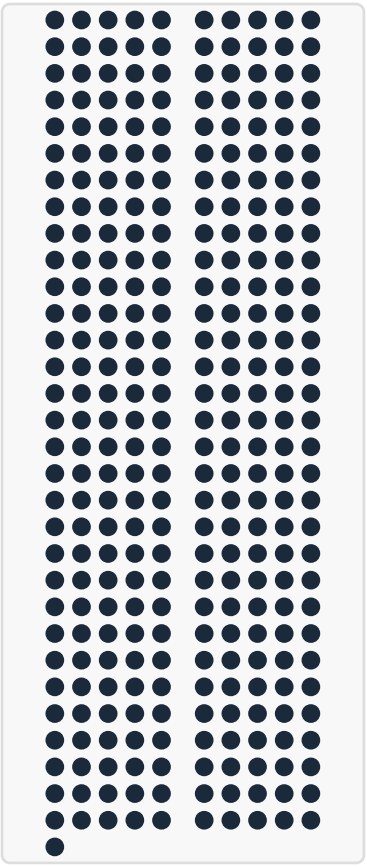

Add 100-200 — No. 6

Name: _____

12 197 + 192 = ?

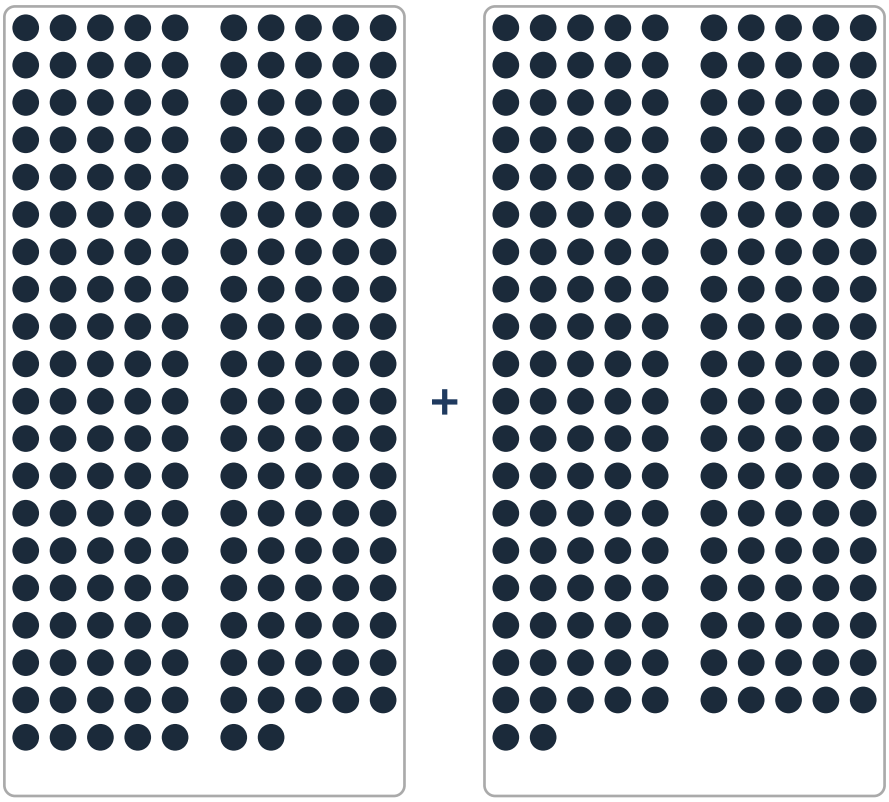

A) 390

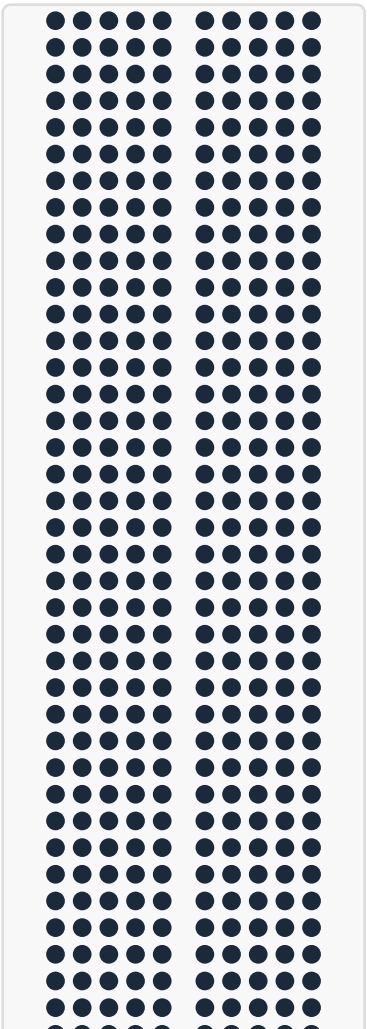

B) 389

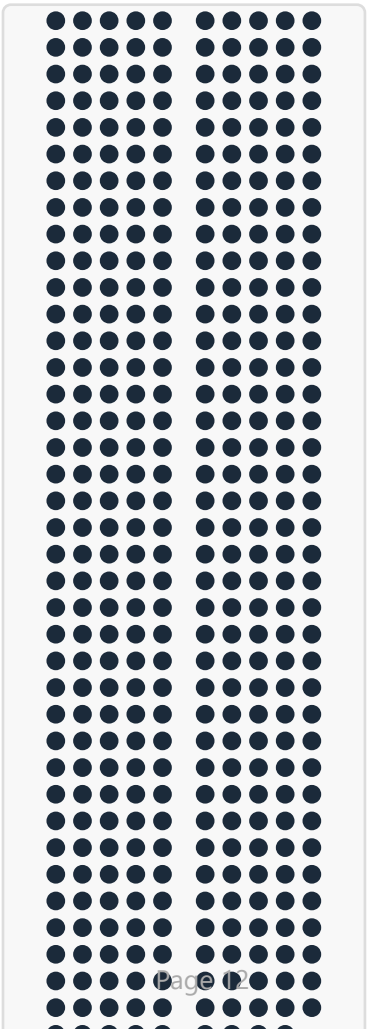

C) 388

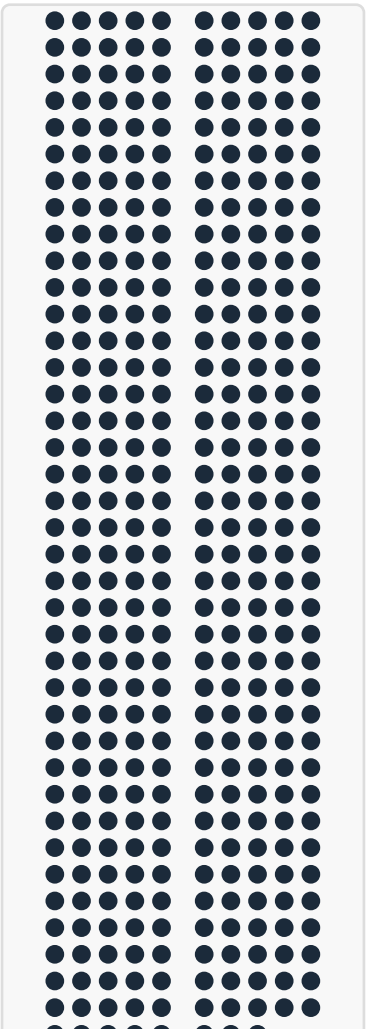

End of Add 100-200 — No. 6

Add 100-200 — No. 6 - Answer Key

1. C) 265	2. B) 234	3. A) 302	4. A) 238
5. A) 304	6. C) 337	7. B) 288	8. A) 332
9. A) 275	10. C) 300	11. A) 308	12. B) 389

Add 100-200

No. 7

12 Questions

Operations: Addition

Range: 100-200

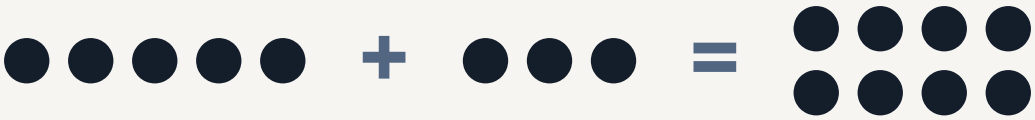

Supporting Differentiated Learning in Numeracy

Structured practice that supports skill development, growth, and confidence.

[1] *Based on research into differentiated instruction and numeracy progression.*

Add 100-200 — No. 7

Name: _____

1 **142 + 147 = ?**

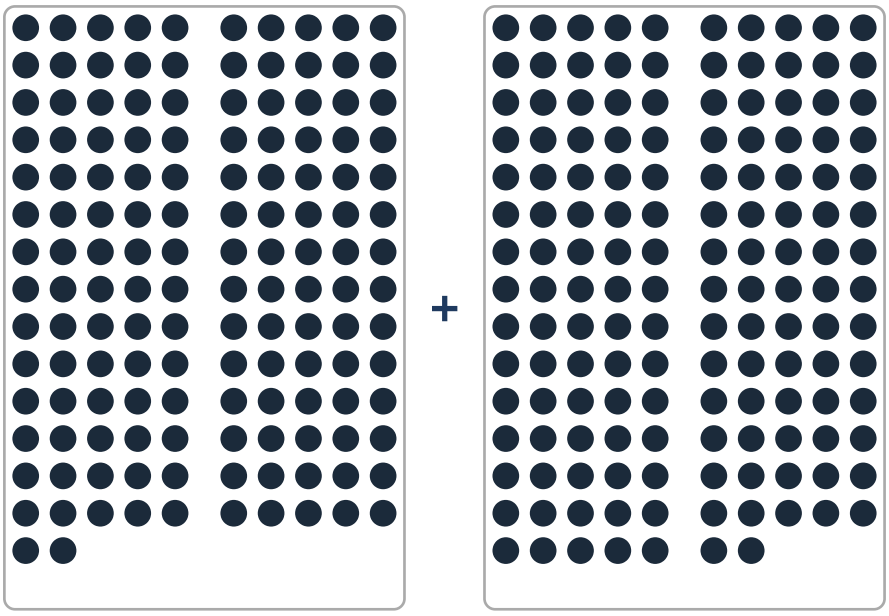

A) 288

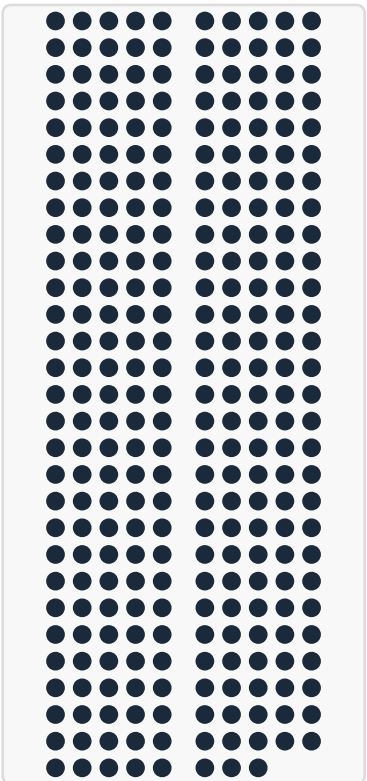

B) 289

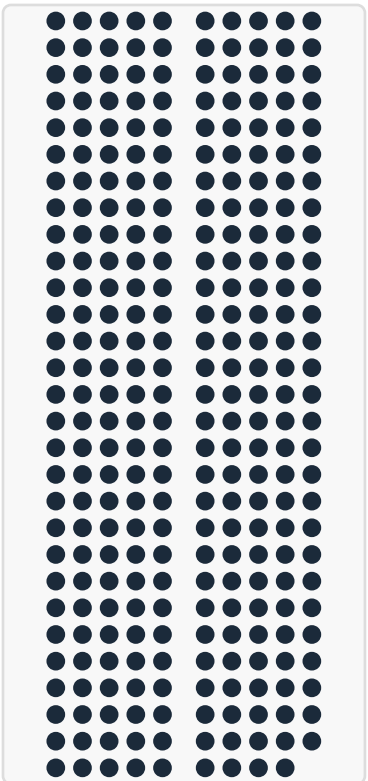

C) 287

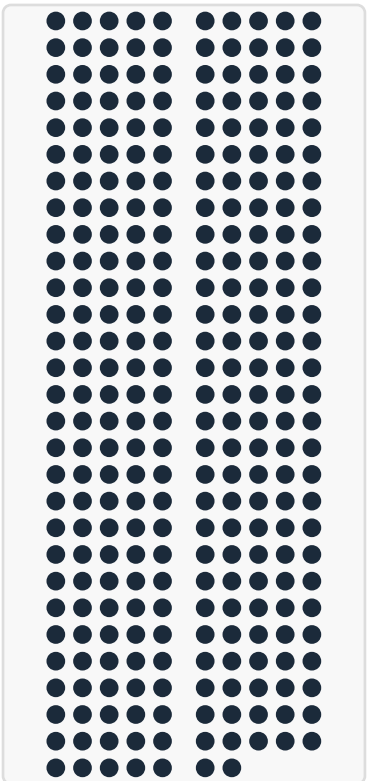

Add 100-200 — No. 7

Name: _____

2 195 + 190 = ?

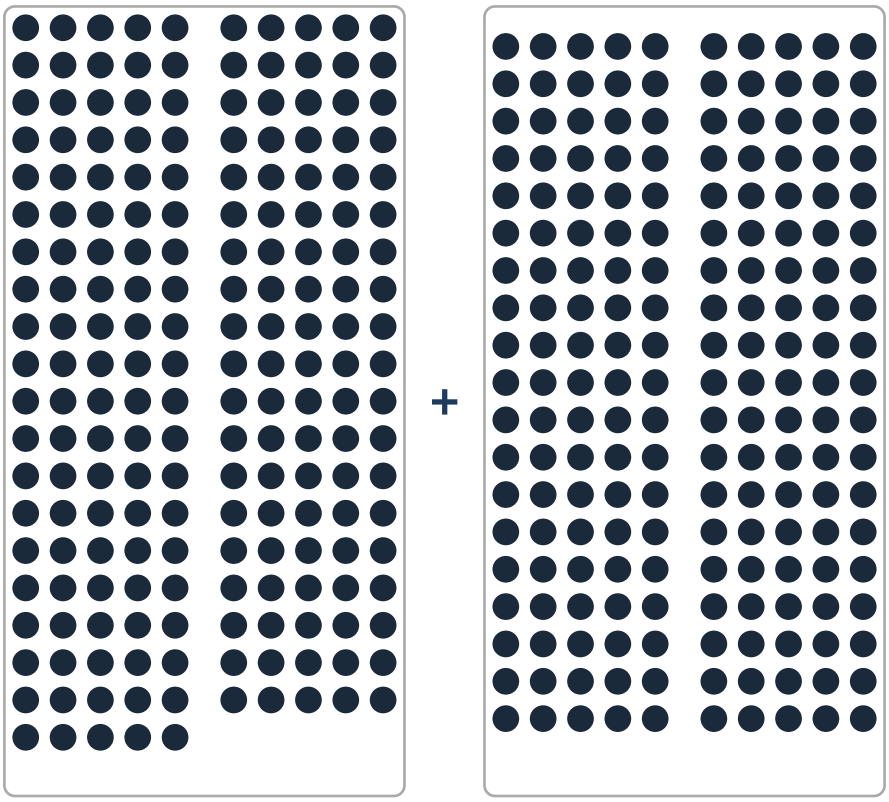

A) 385

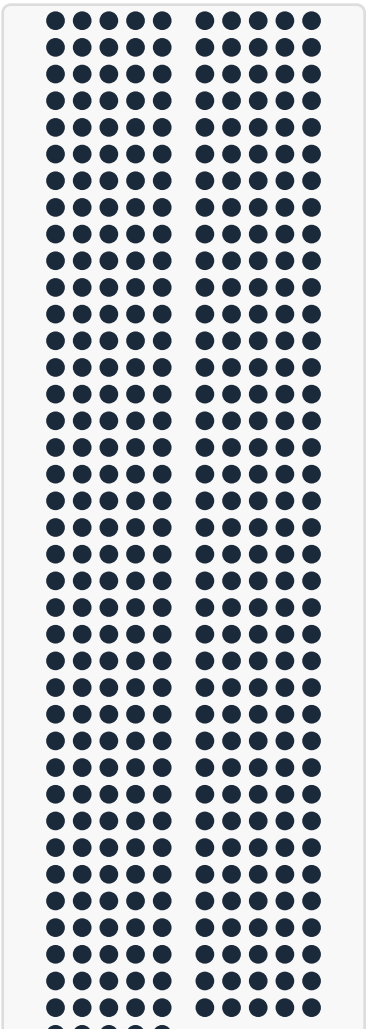

B) 382

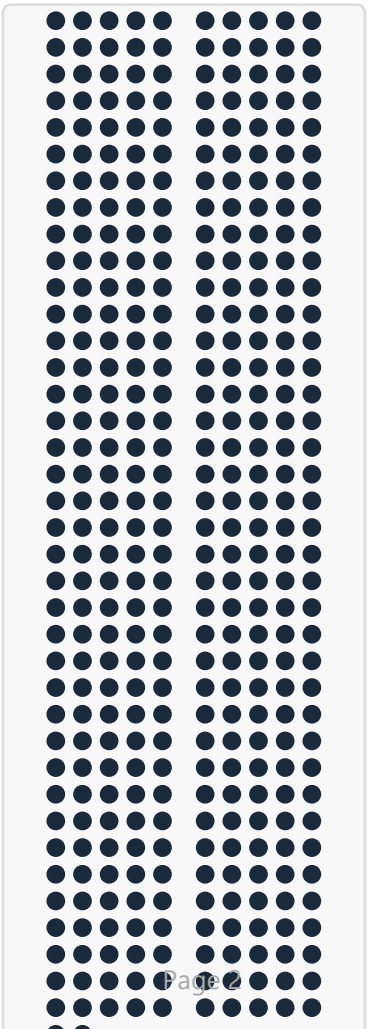

C) 388

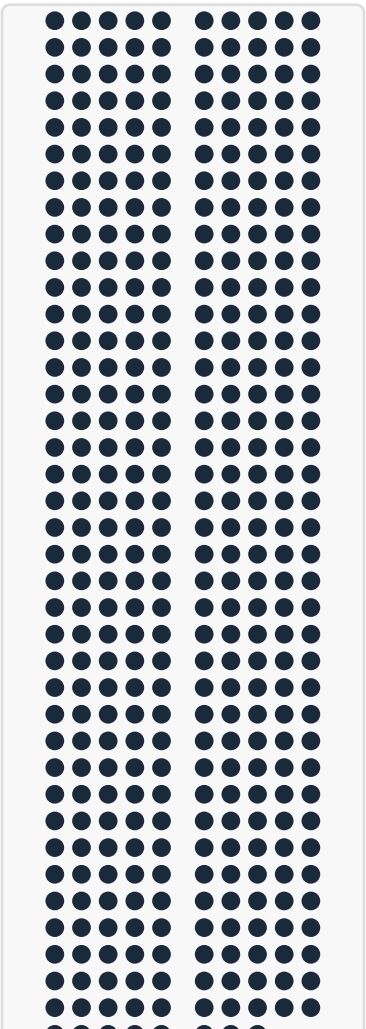

Add 100-200 — No. 7

Name: _____

3 185 + 162 = ?

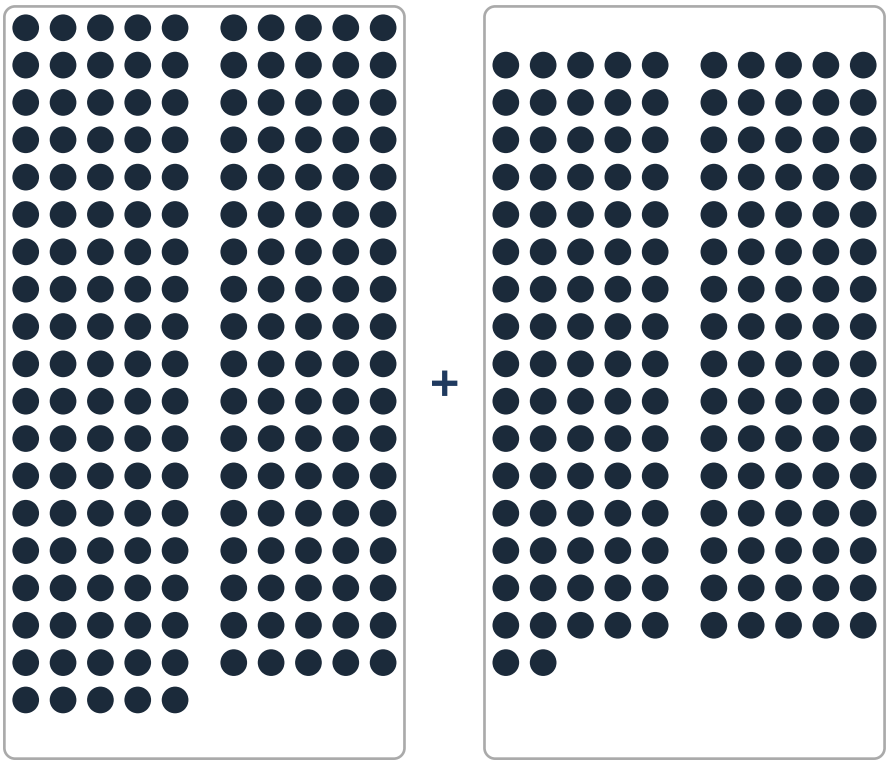

A) 347

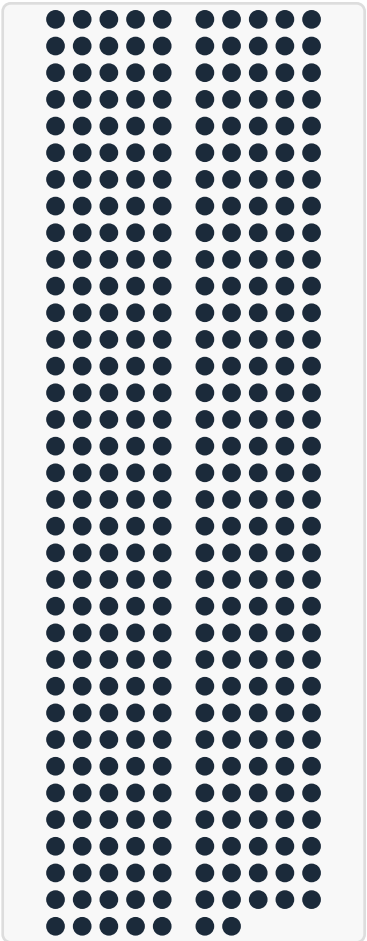

B) 345

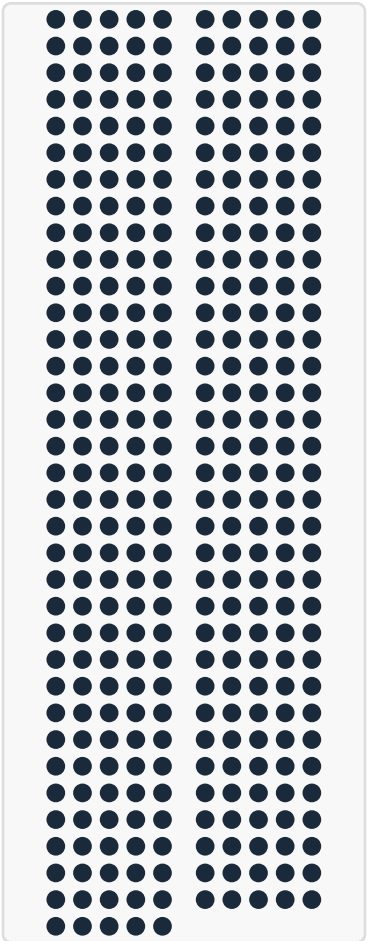

C) 348

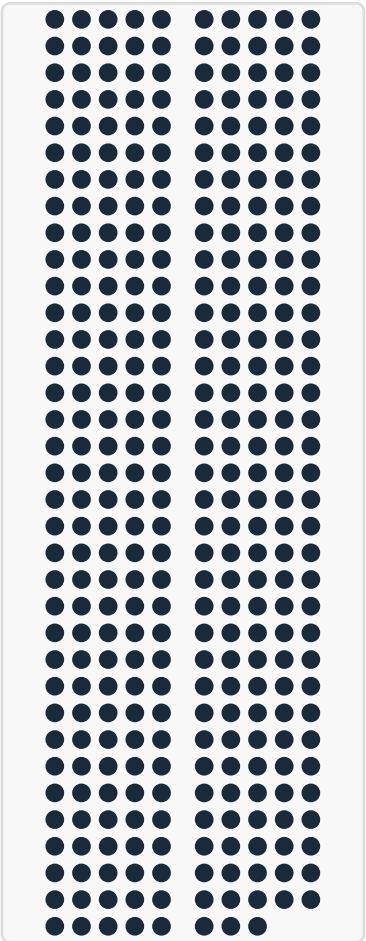

Add 100-200 — No. 7

Name: _____

4 192 + 153 = ?

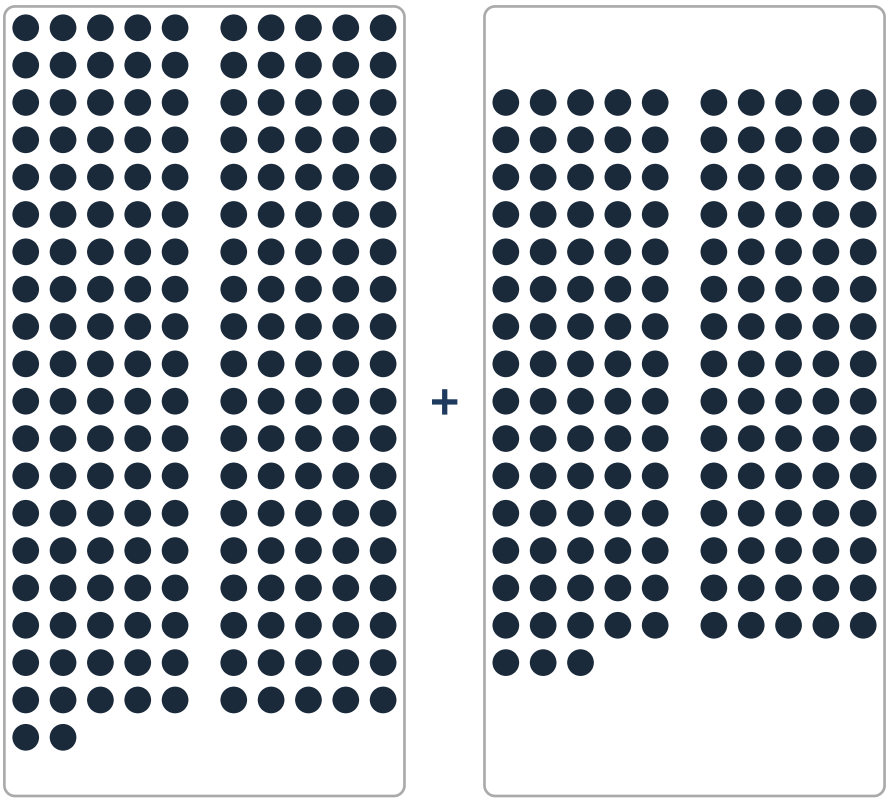

A) 345

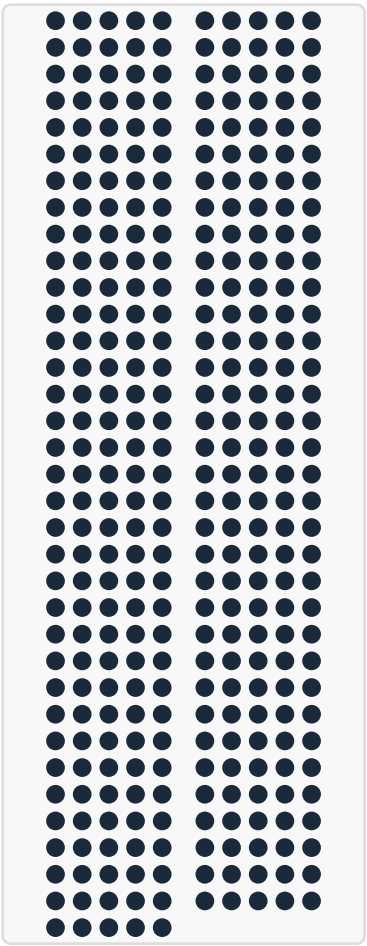

B) 347

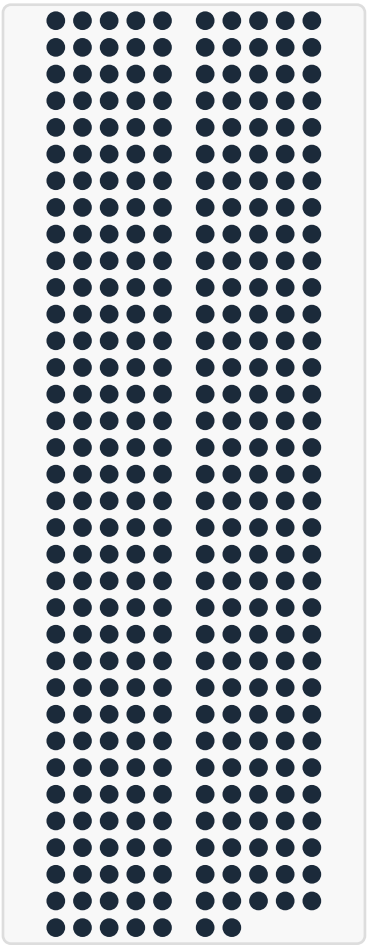

C) 343

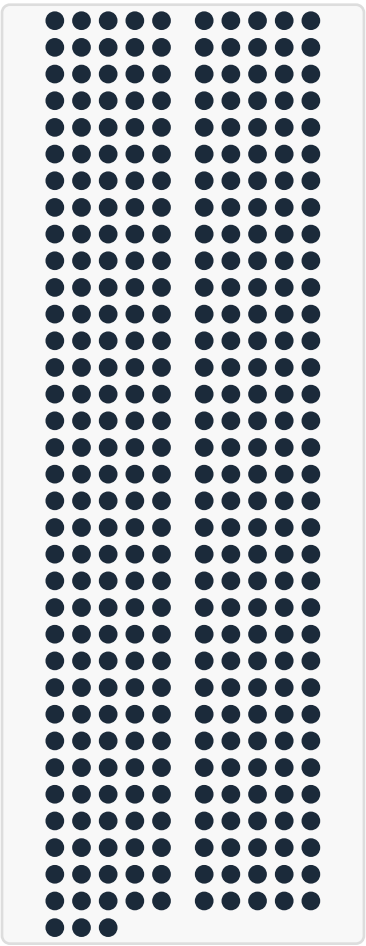

Add 100-200 — No. 7

Name: _____

5 122 + 174 = ?

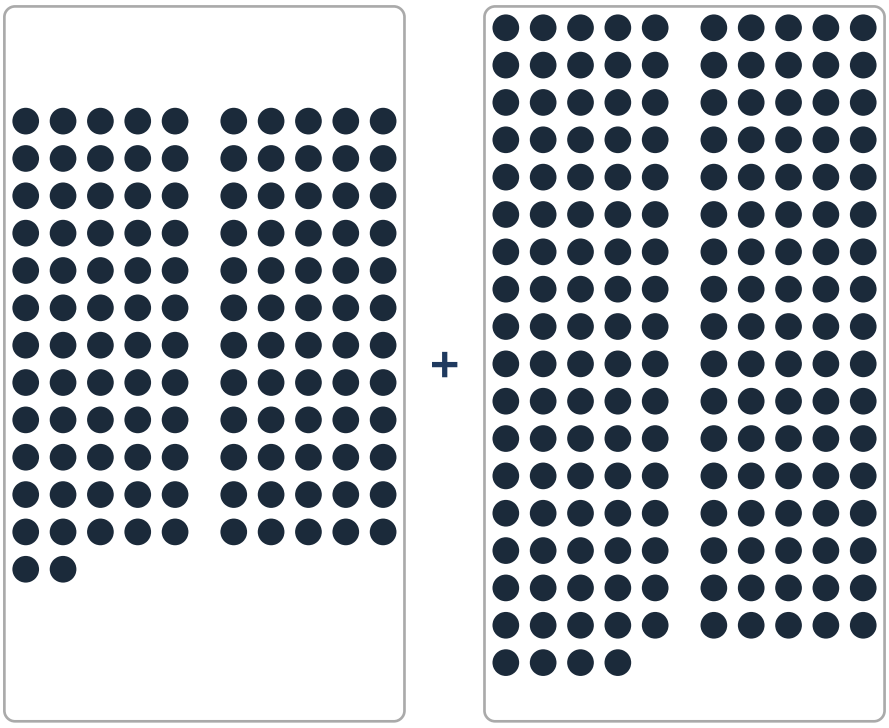

A) 295

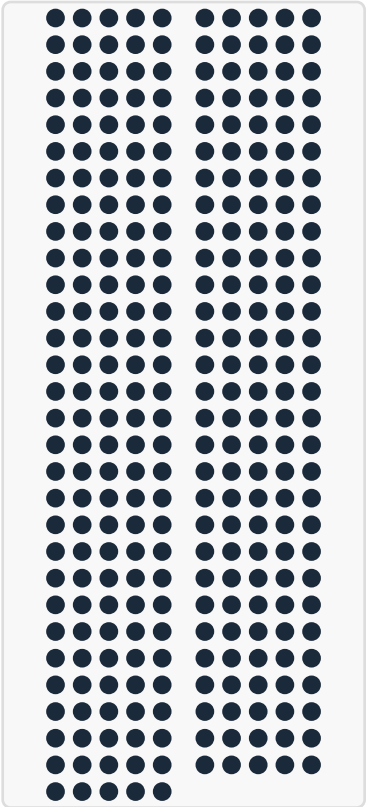

B) 296

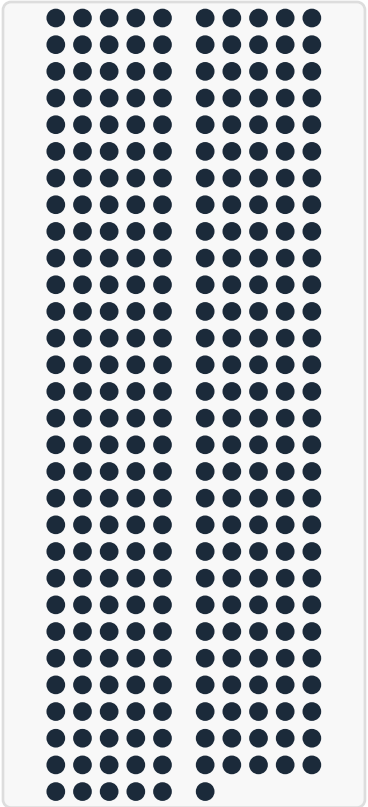

C) 294

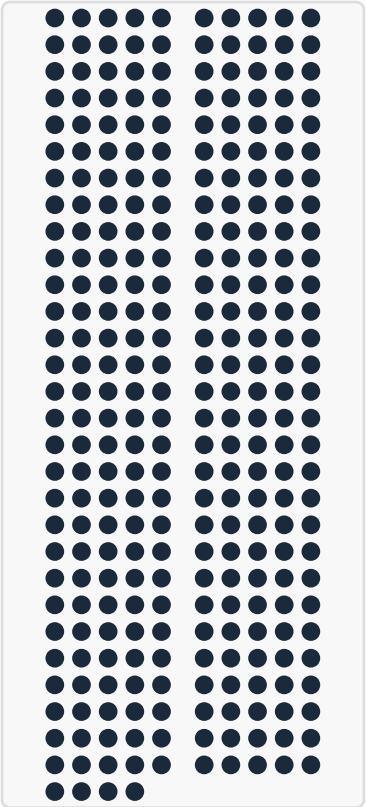

Add 100-200 — No. 7

Name: _____

6 **181 + 162 = ?**

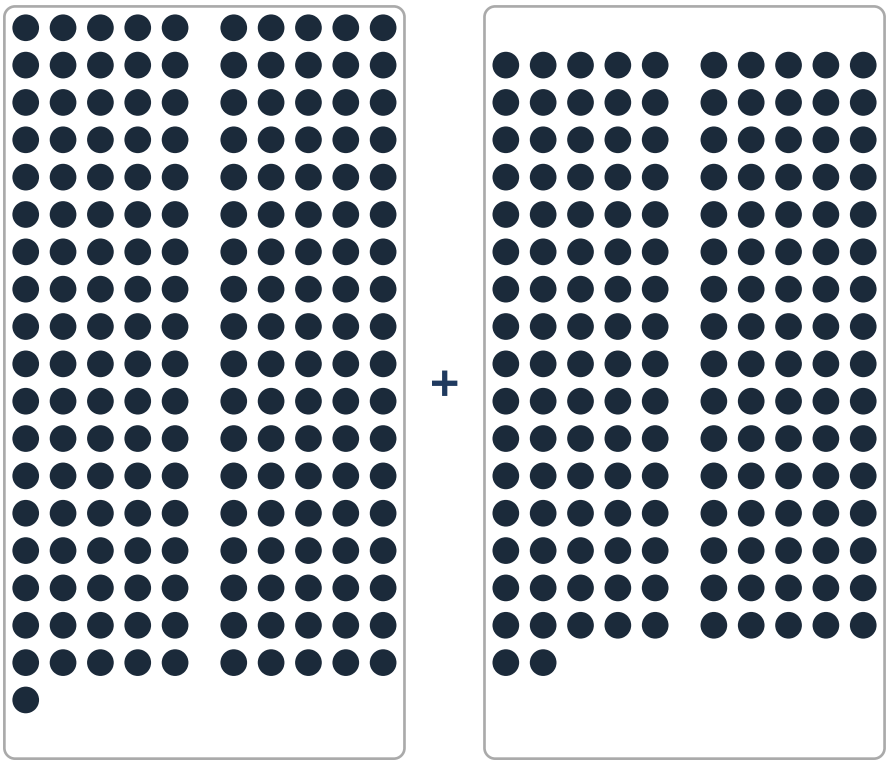

A) 345

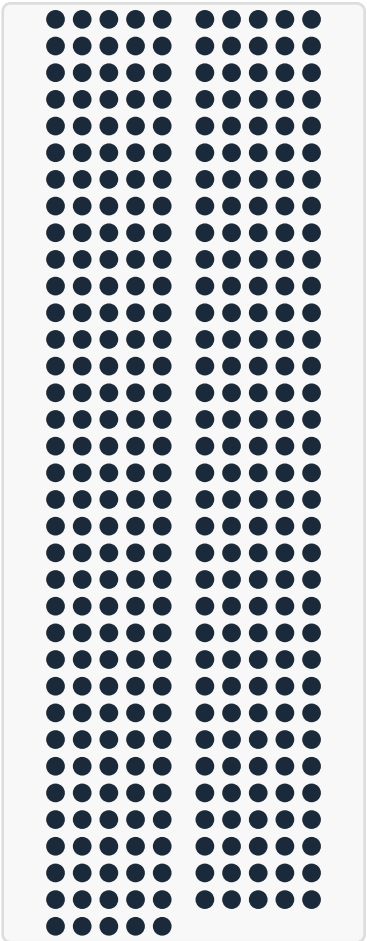

B) 343

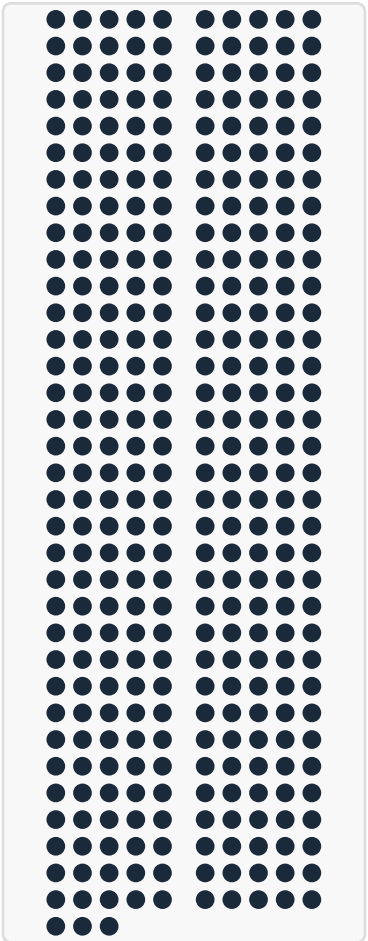

C) 341

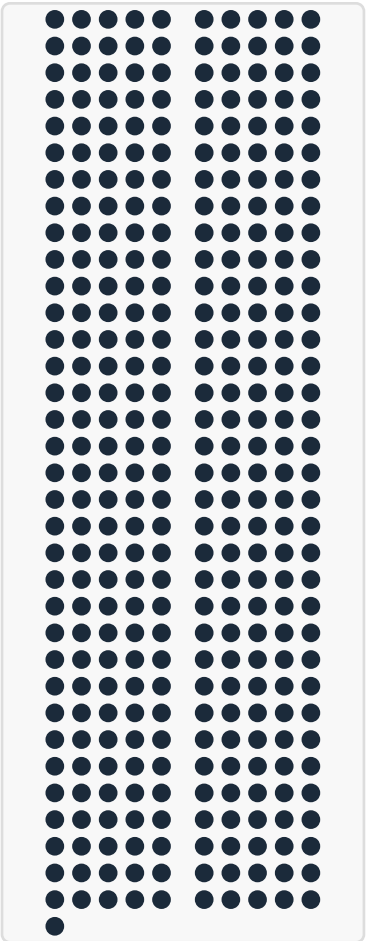

Add 100-200 — No. 7

Name: _____

7 **158 + 186 = ?**

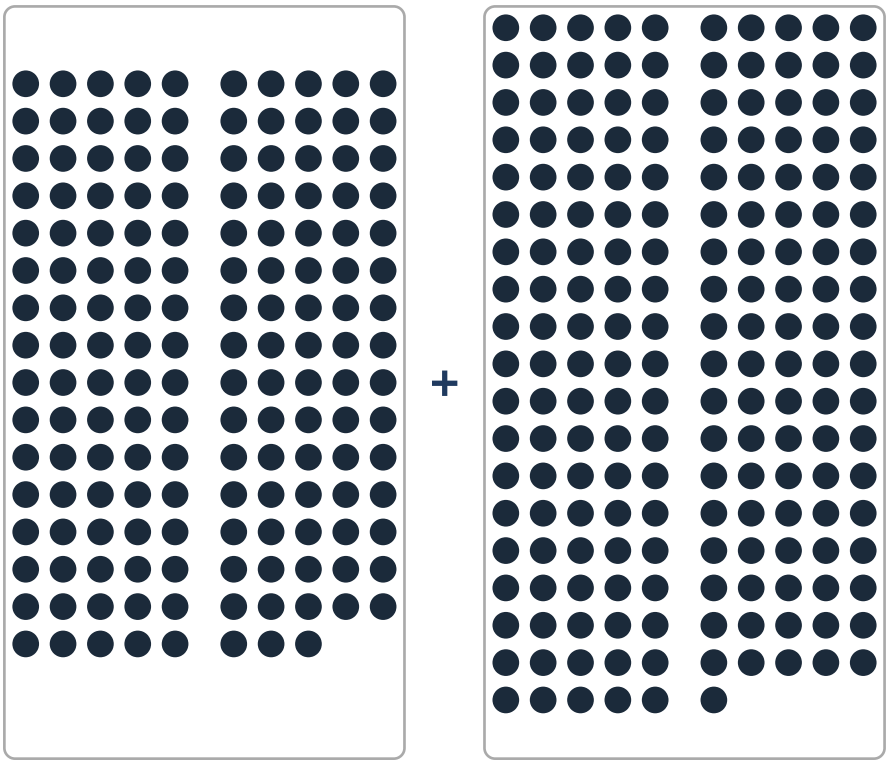

A) 341

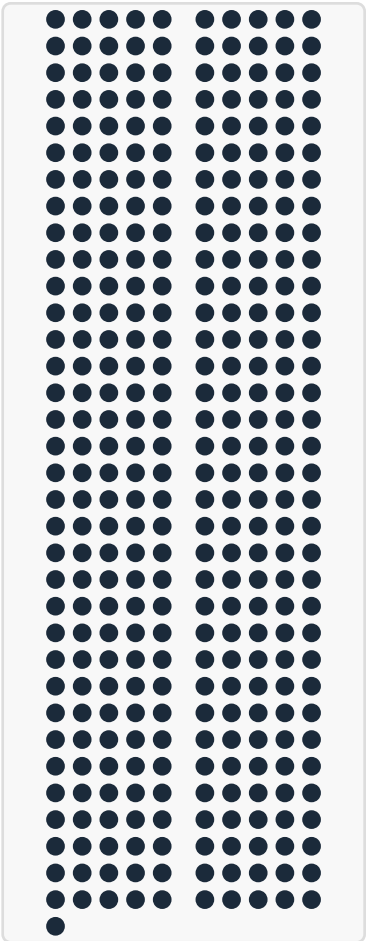

B) 347

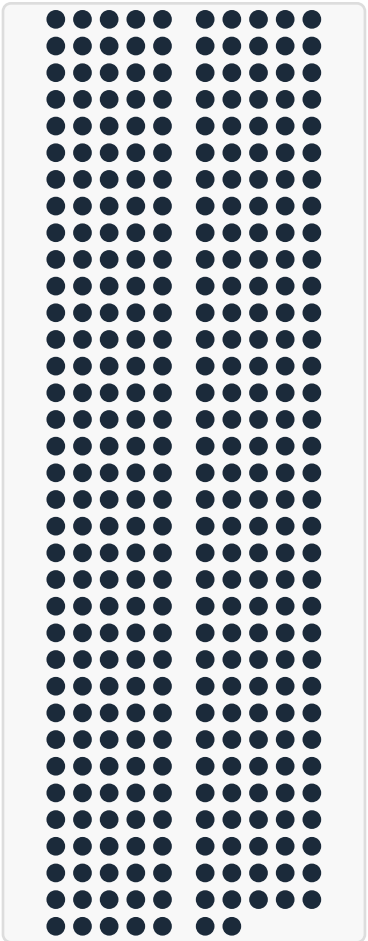

C) 344

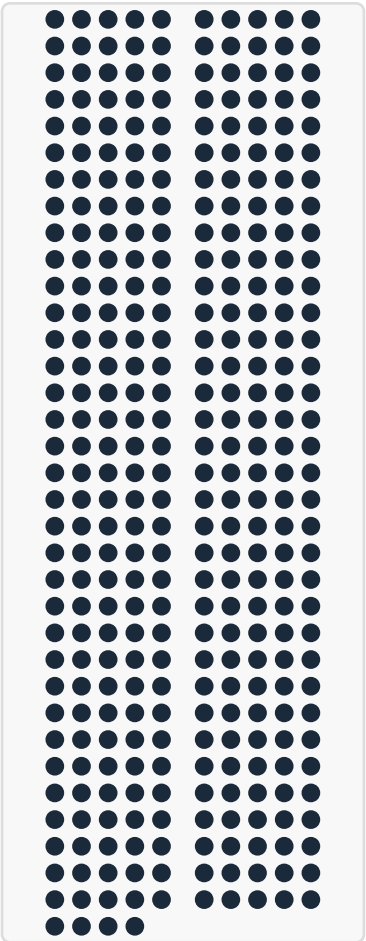

Add 100-200 — No. 7

Name: _____

8 **144 + 169 = ?**

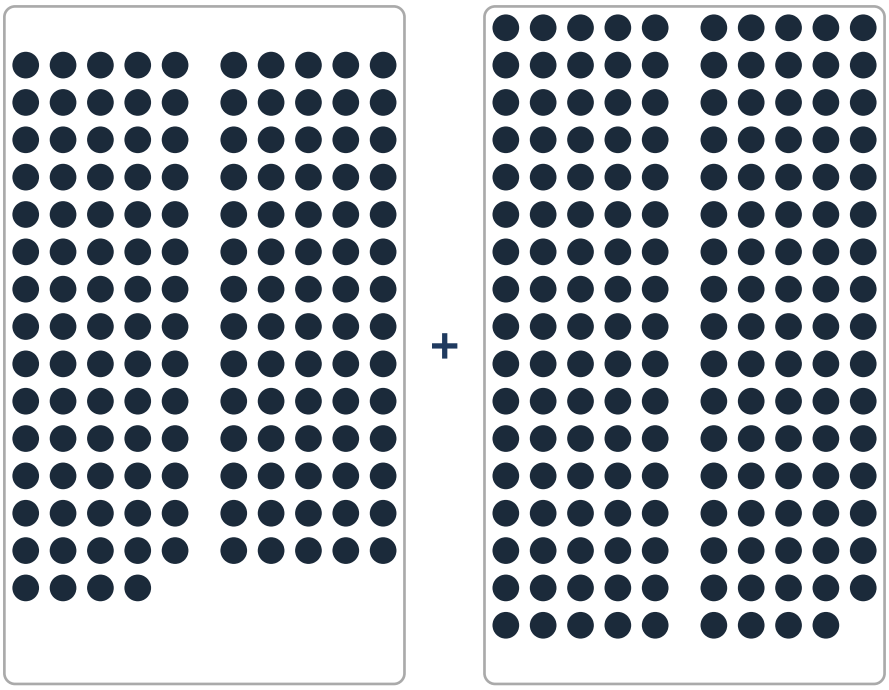

A) 313

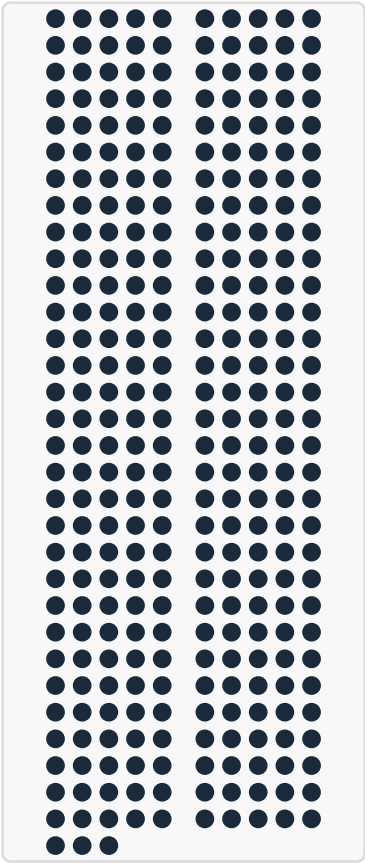

B) 311

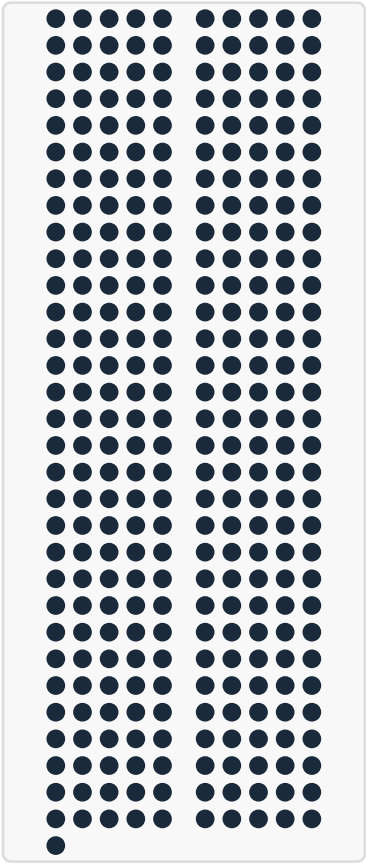

C) 312

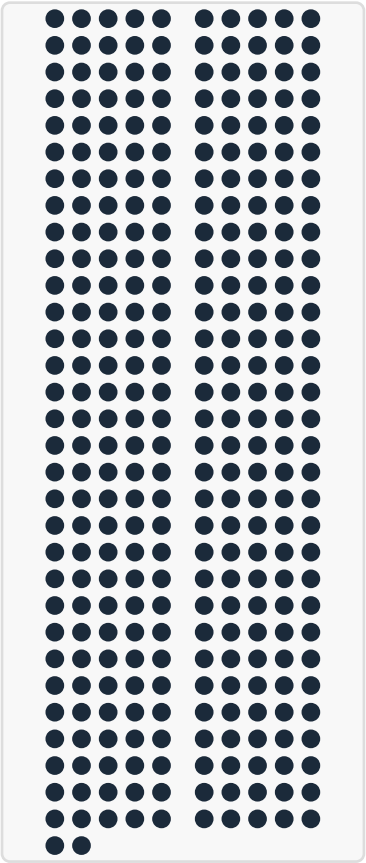

Add 100-200 — No. 7

Name: _____

9 **144 + 195 = ?**

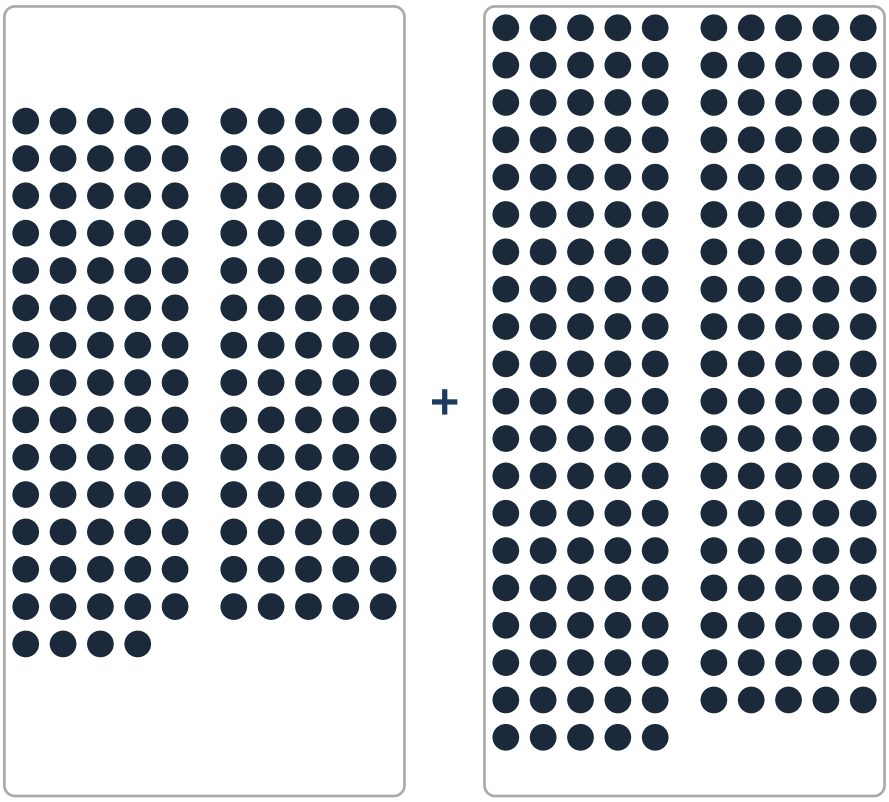

A) 339

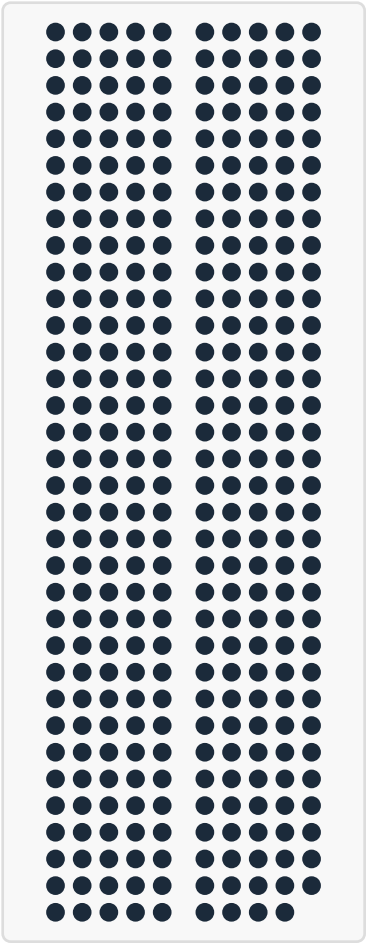

B) 341

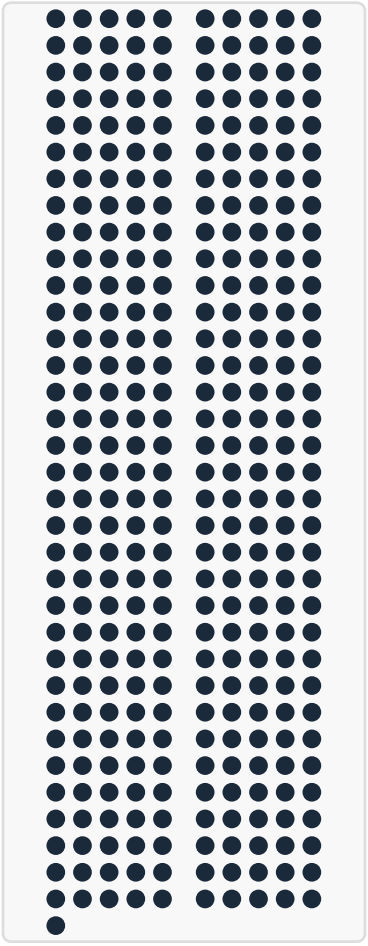

C) 337

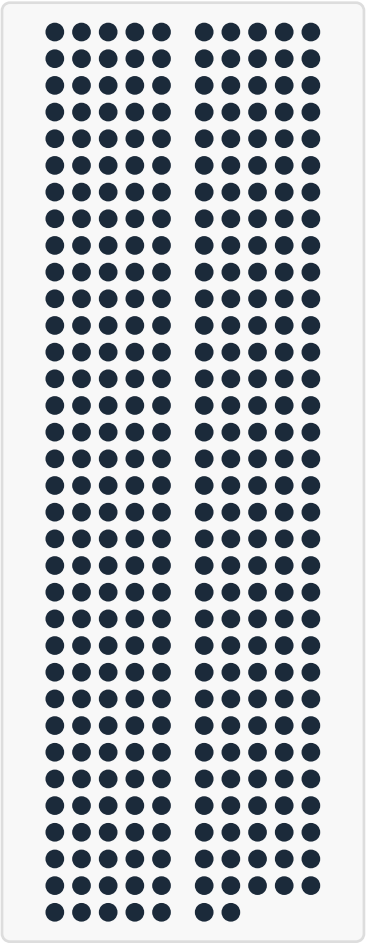

Add 100-200 — No. 7

Name: _____

10 **125 + 194 = ?**

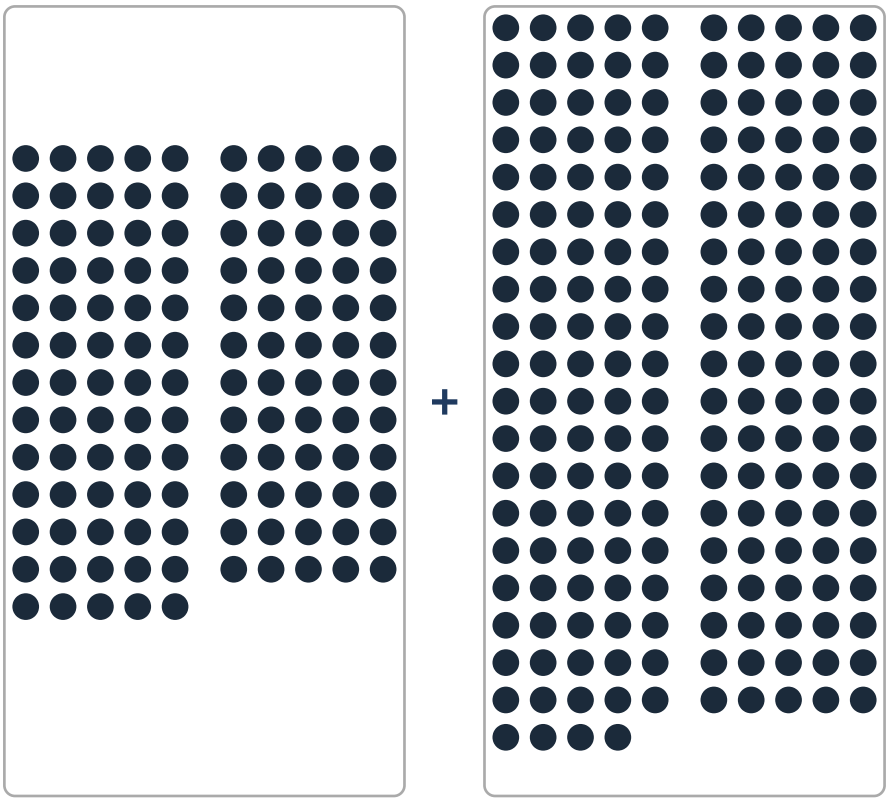

A) 318

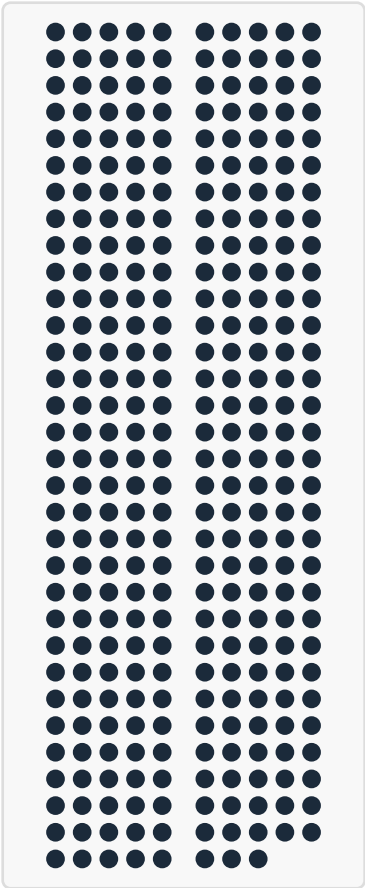

B) 321

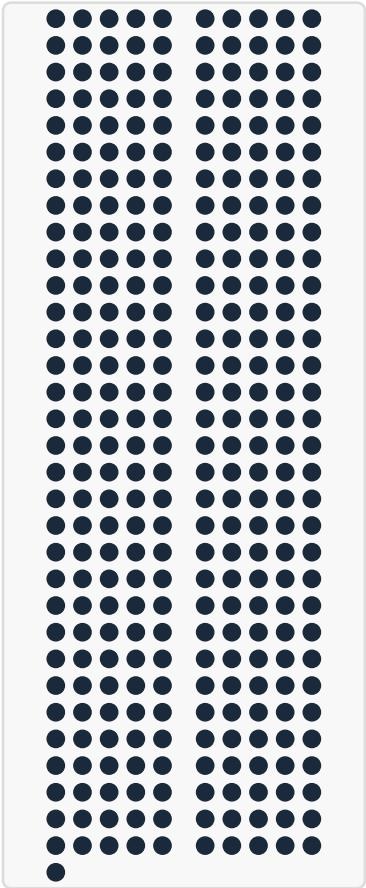

C) 319

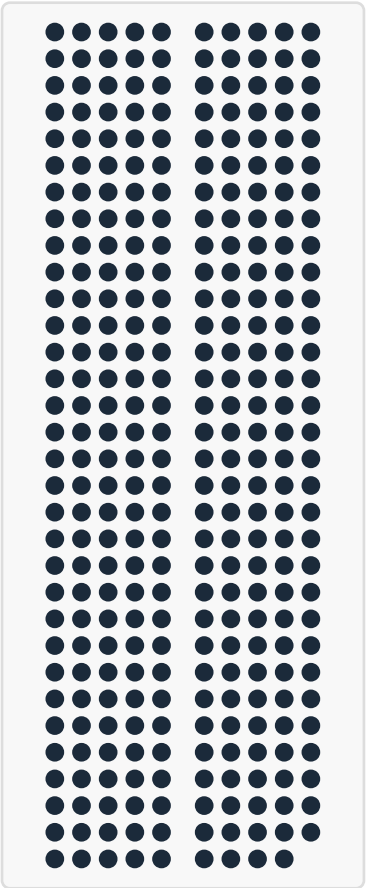

Add 100-200 — No. 7

Name: _____

11 **101 + 193 = ?**

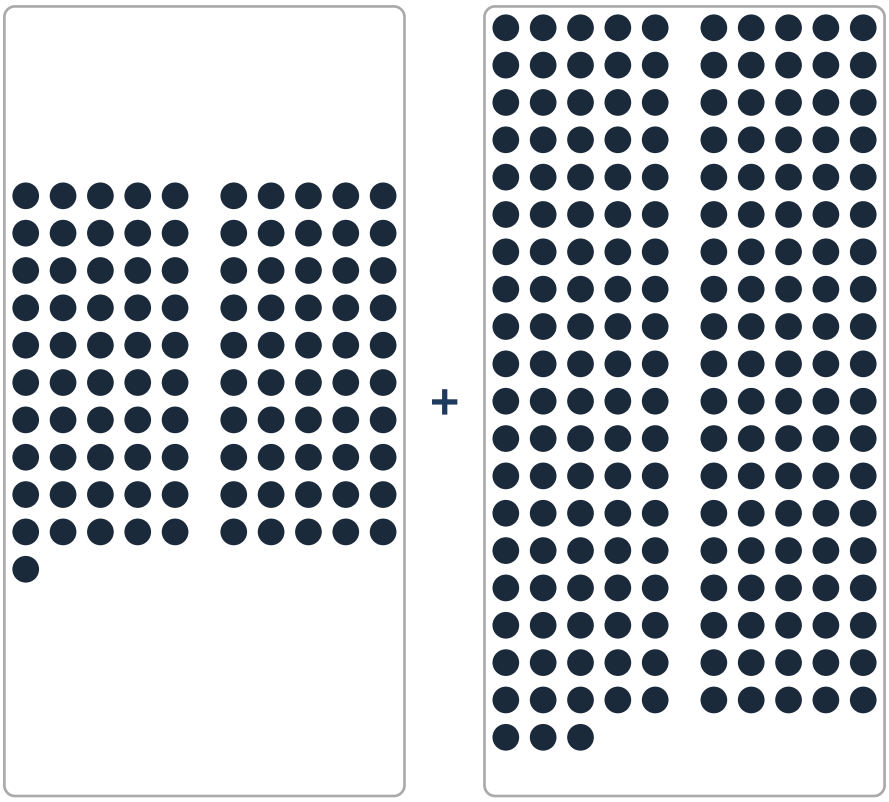

A) 294

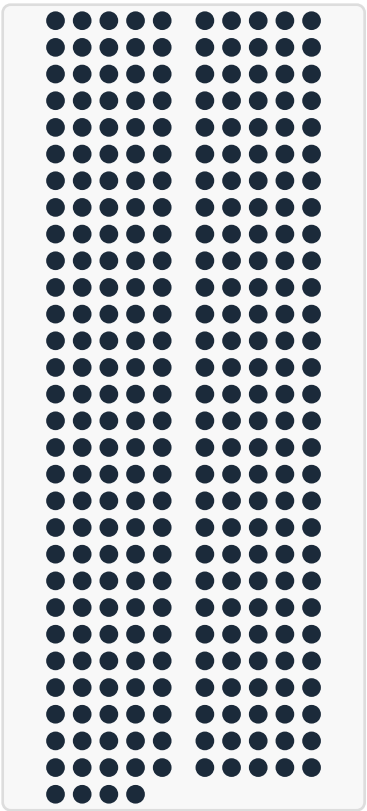

B) 293

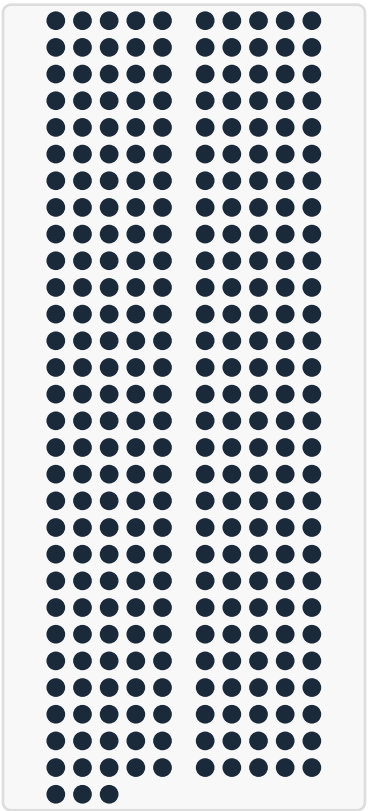

C) 297

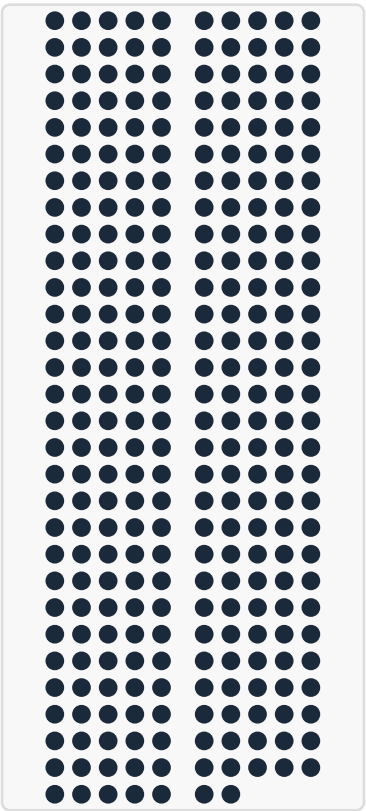

Add 100-200 — No. 7

Name: _____

12 200 + 192 = ?

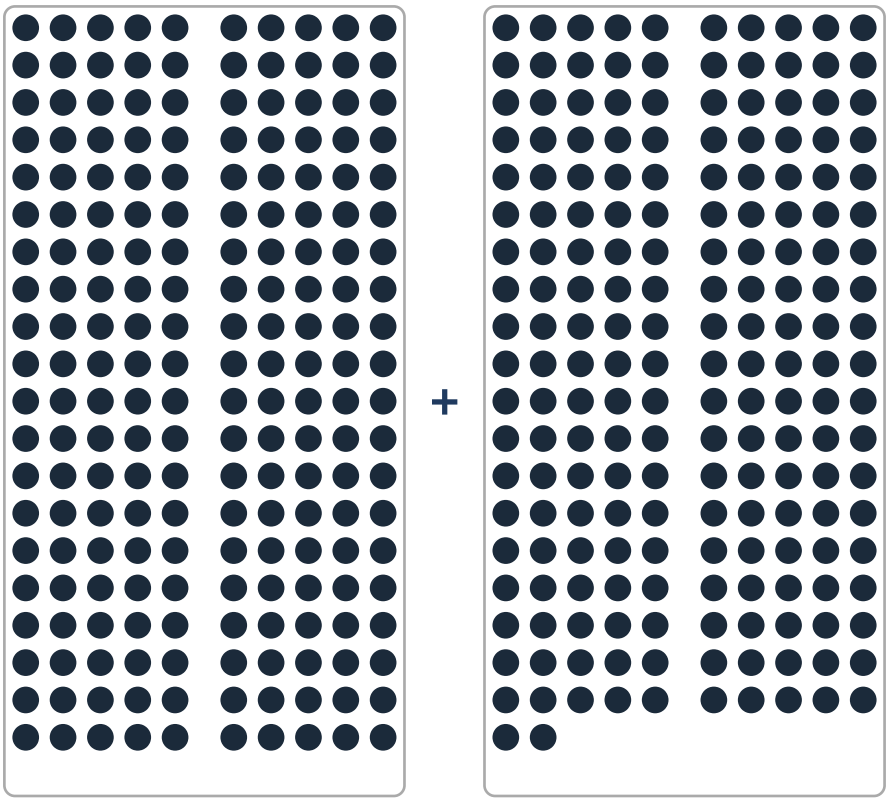

A) 392

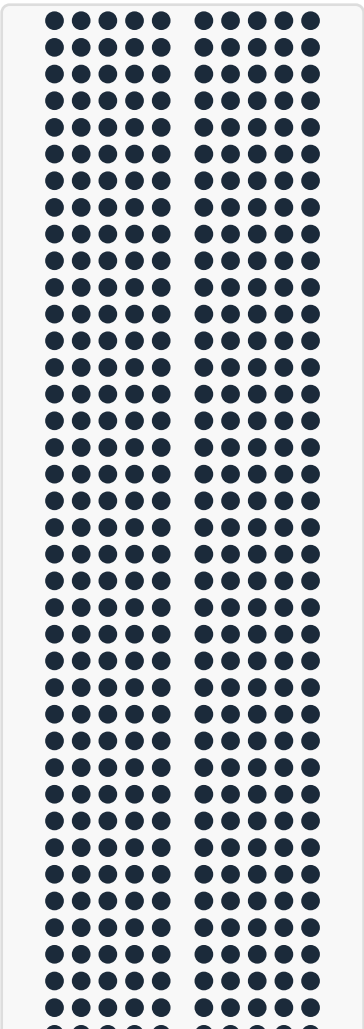

B) 393

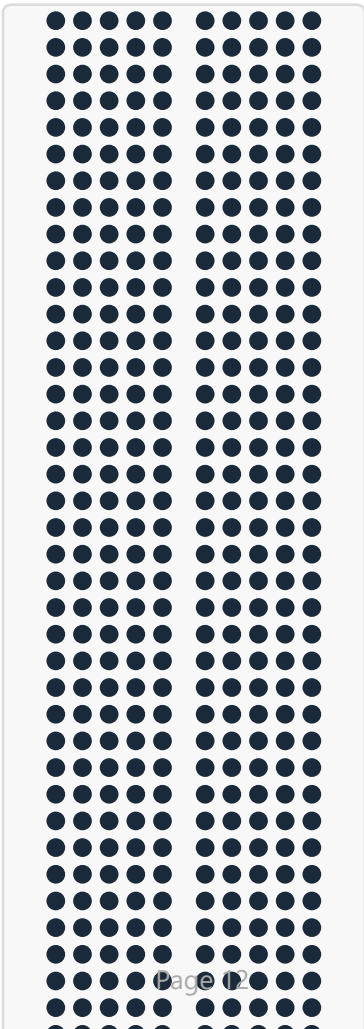

C) 390

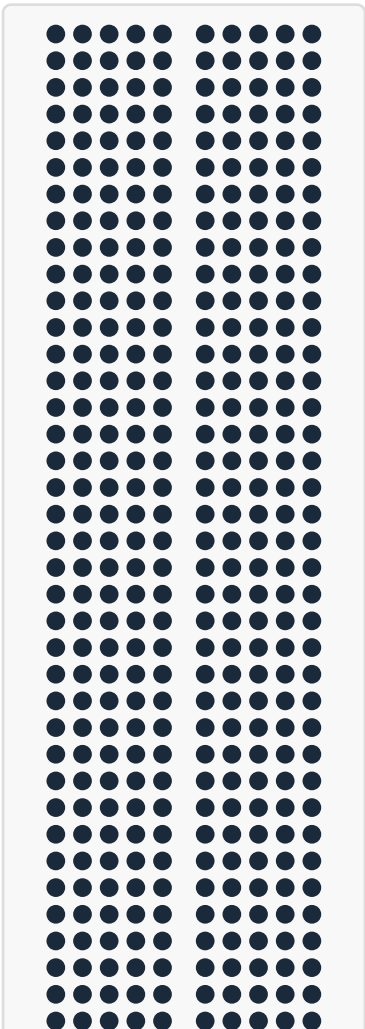

End of Add 100-200 — No. 7

Add 100-200 — No. 7 - Answer Key

1. B) 289	2. A) 385	3. A) 347	4. A) 345
5. B) 296	6. B) 343	7. C) 344	8. A) 313
9. A) 339	10. C) 319	11. A) 294	12. A) 392

Add 100-200

No. 8

12 Questions

Operations: Addition

Range: 100-200

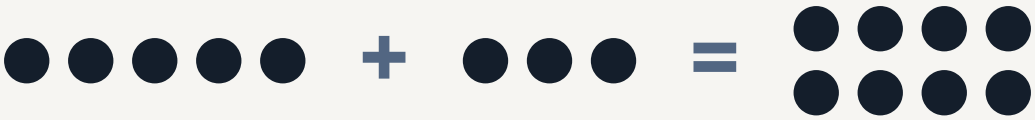

Supporting Differentiated Learning in Numeracy

Structured practice that supports skill development, growth, and confidence.

[1] *Based on research into differentiated instruction and numeracy progression.*

Add 100-200 — No. 8

Name: _____

1 132 + 134 = ?

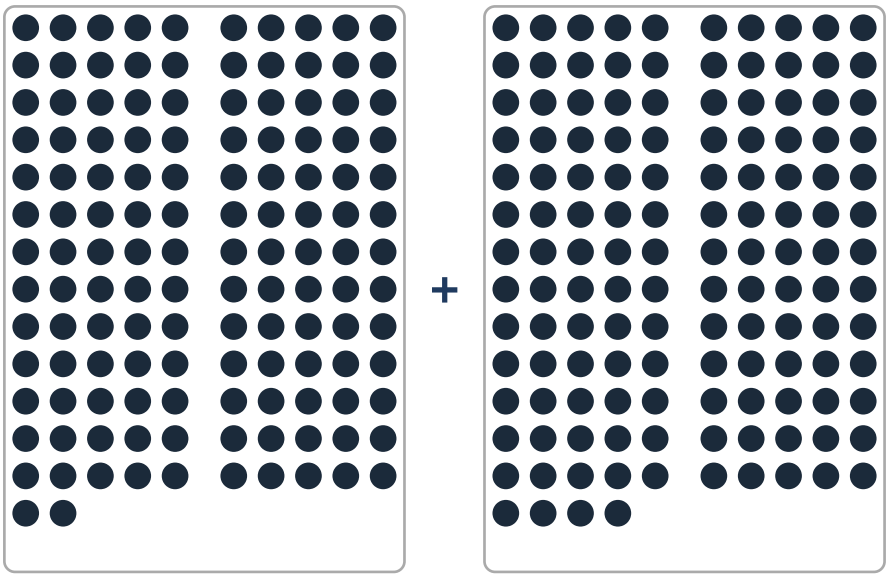

A) 265

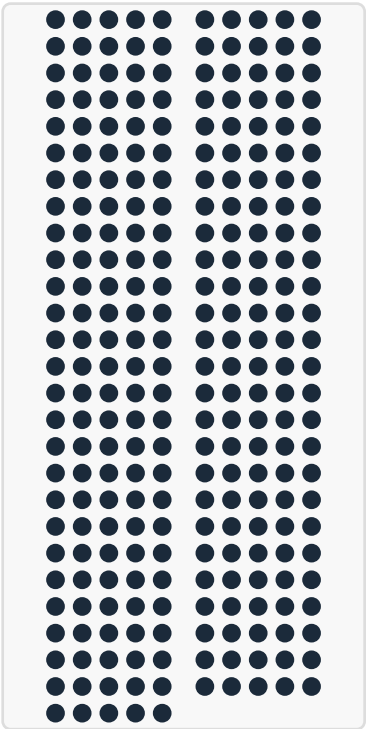

B) 263

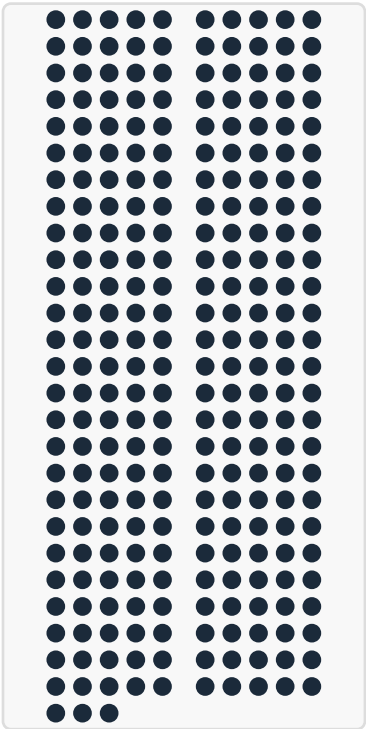

C) 266

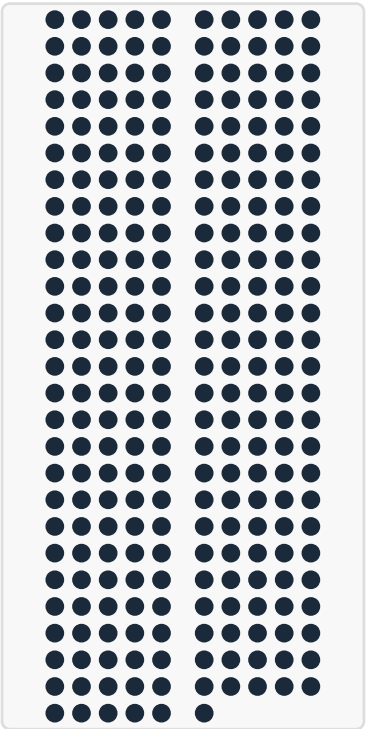

Add 100-200 — No. 8

Name: _____

2 **110 + 183 = ?**

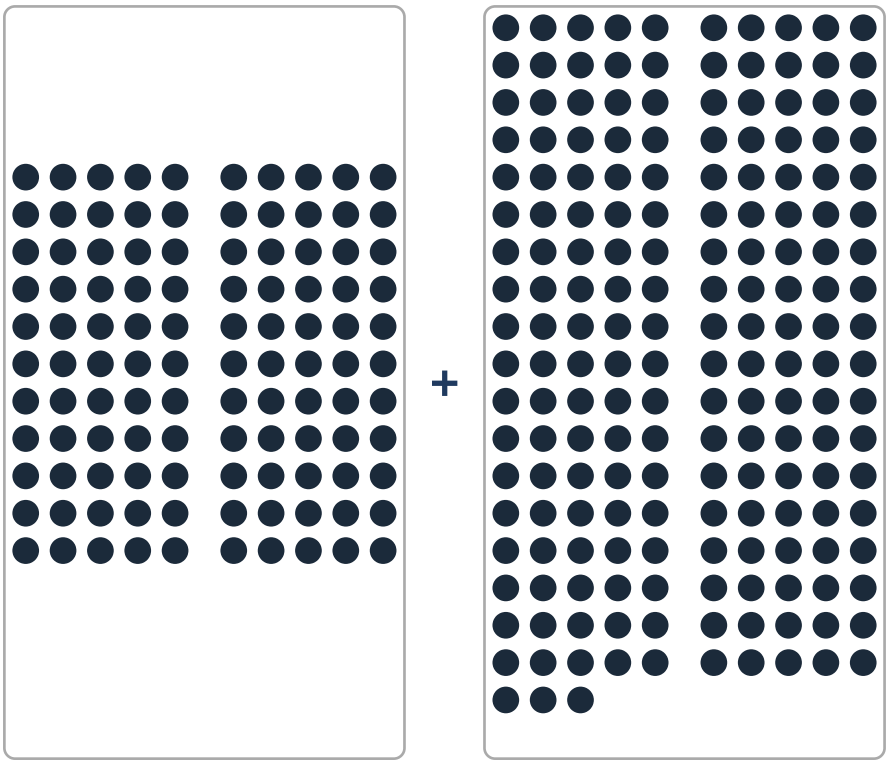

A) 293

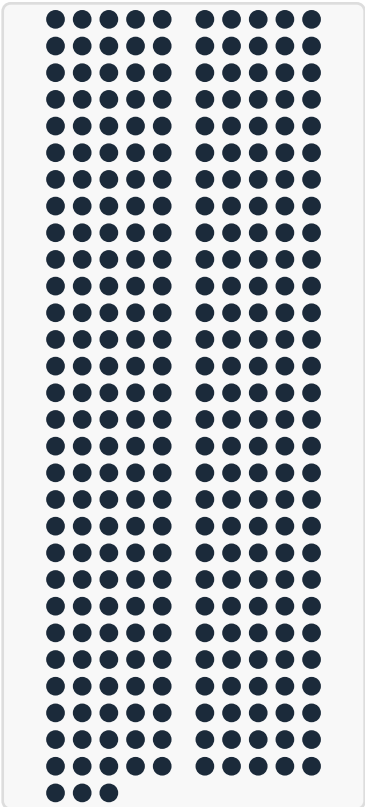

B) 292

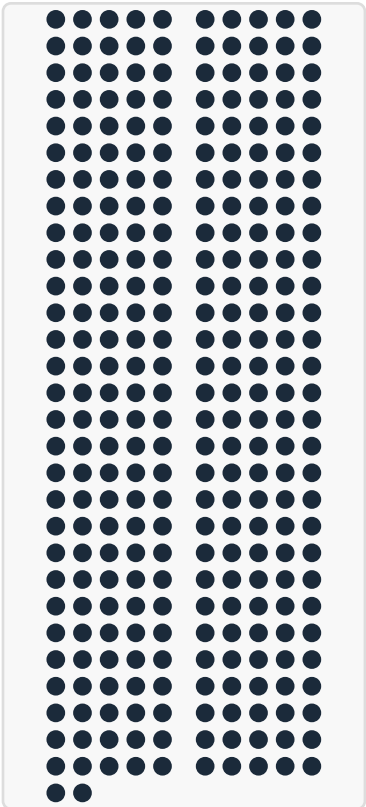

C) 295

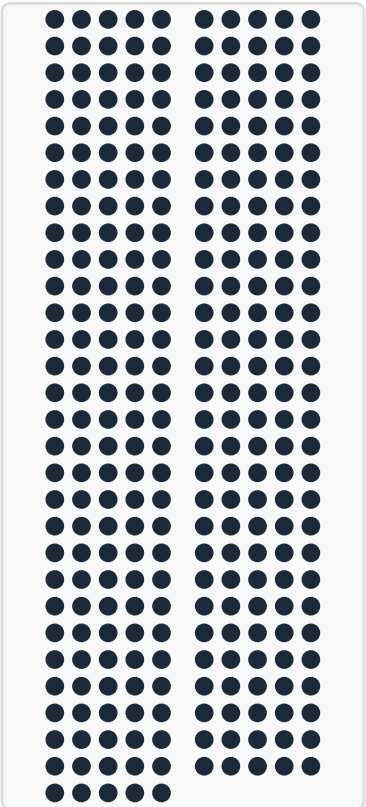

Add 100-200 — No. 8

Name: _____

3 197 + 166 = ?

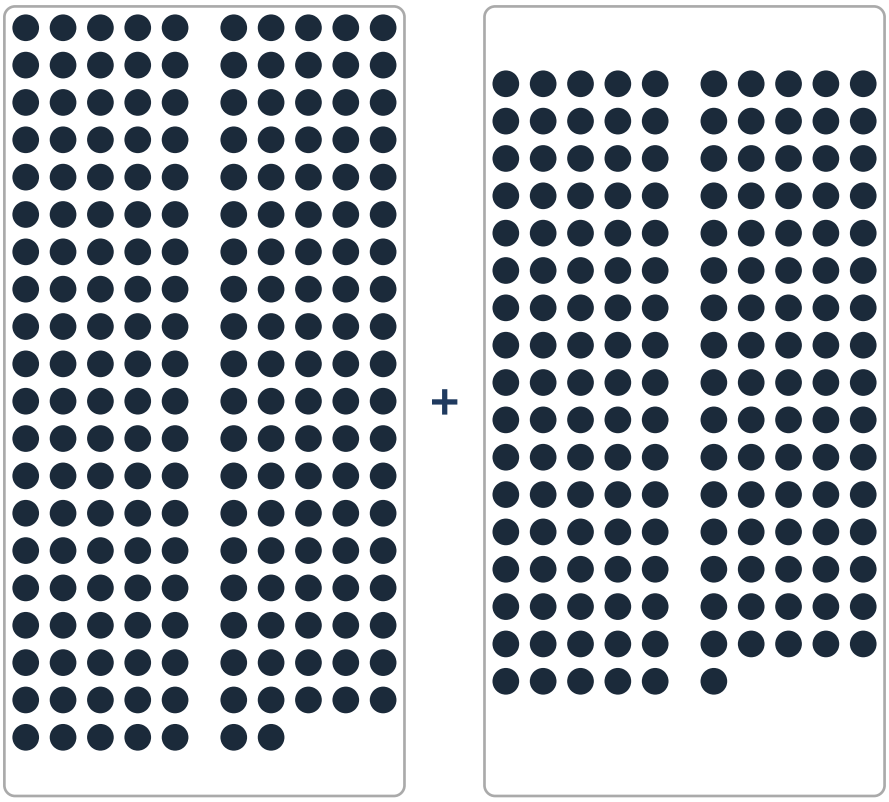

A) 360

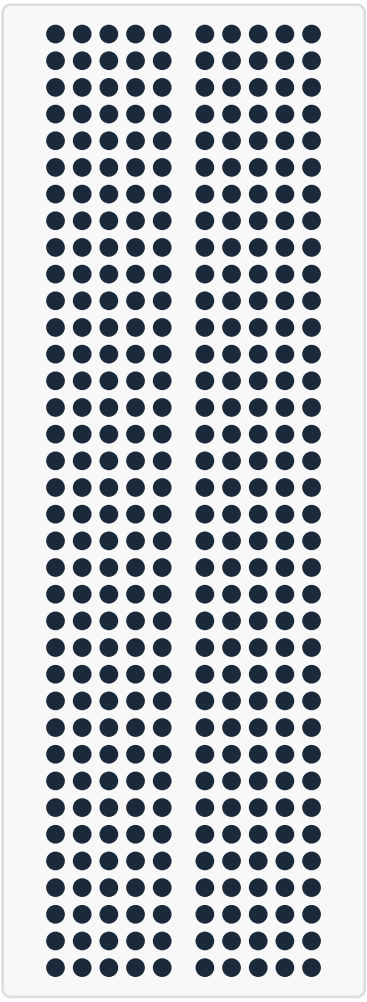

B) 363

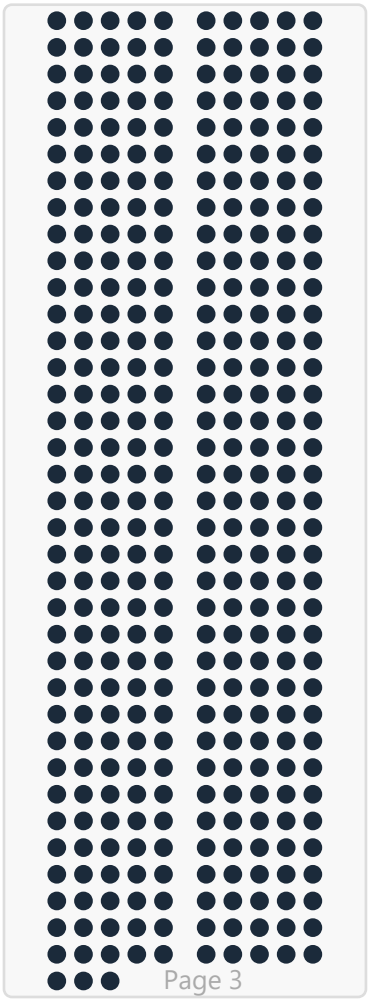

C) 362

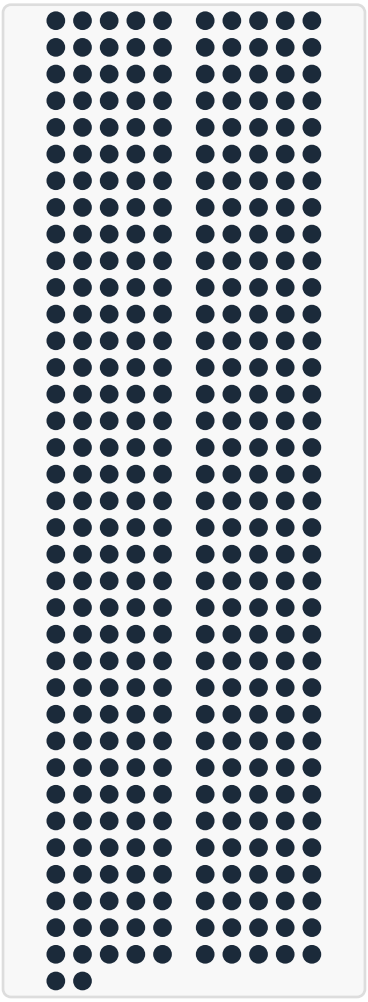

Add 100-200 — No. 8

Name: _____

4 **183 + 188 = ?**

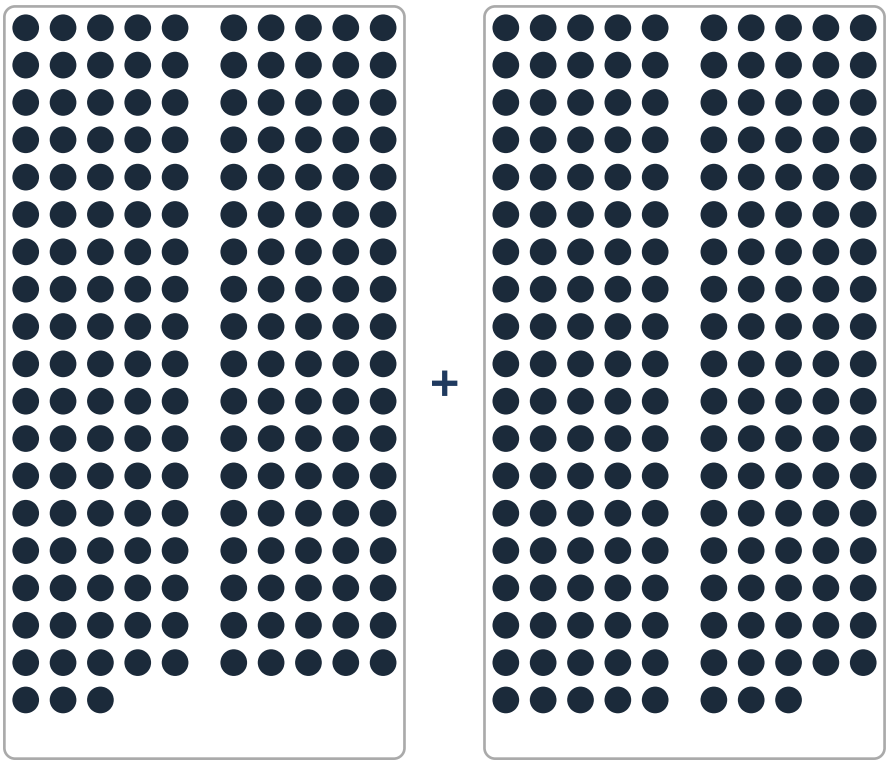

A) 371

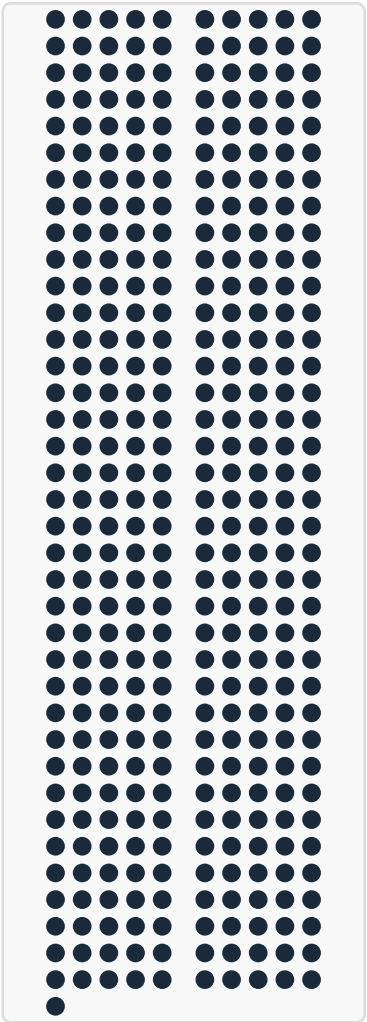

B) 372

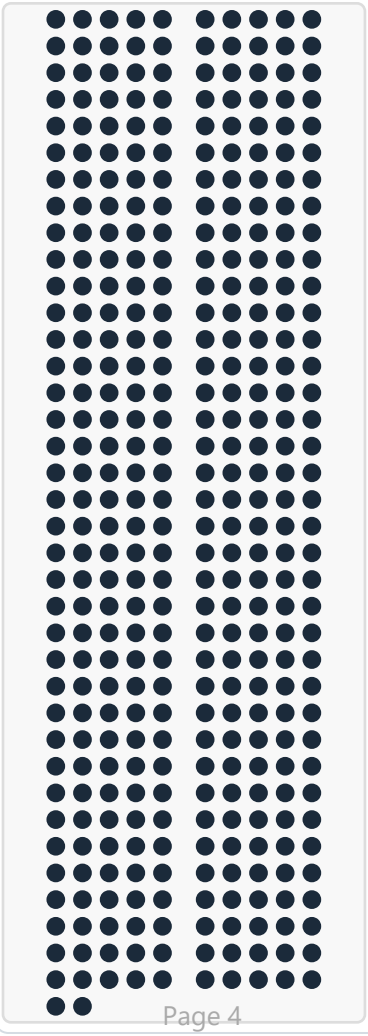

C) 368

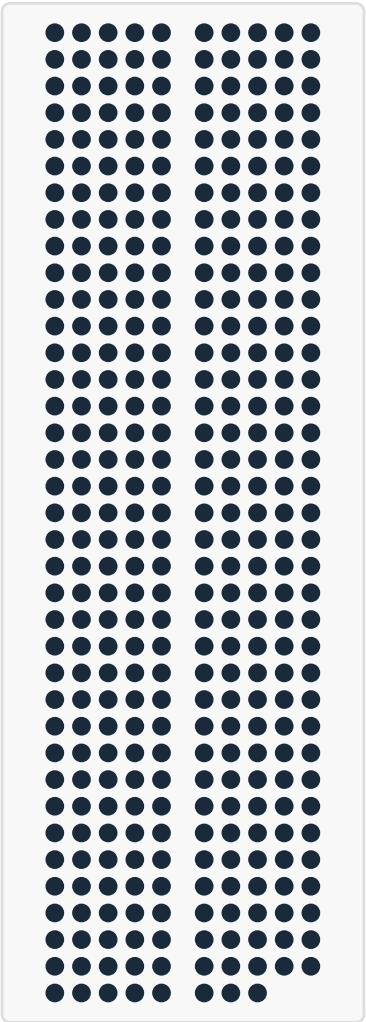

Add 100-200 — No. 8

Name: _____

5 **105 + 113 = ?**

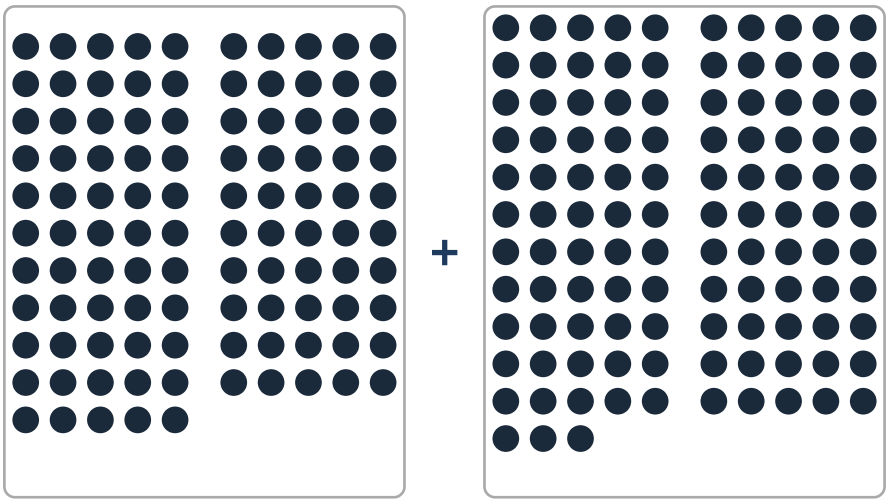

A) 221

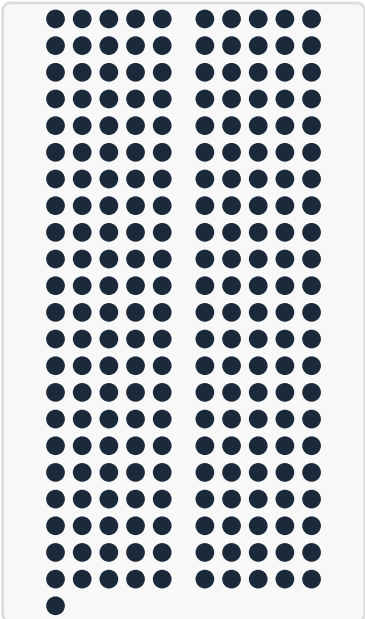

B) 218

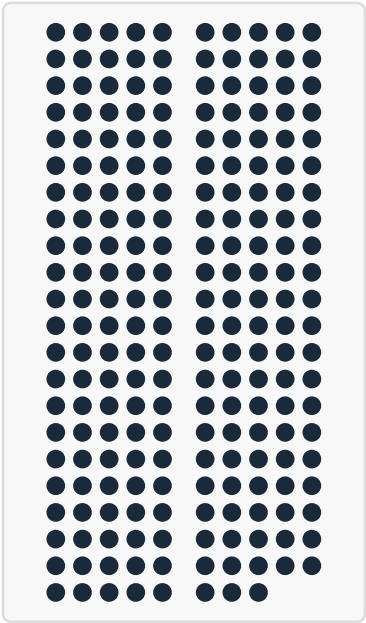

C) 215

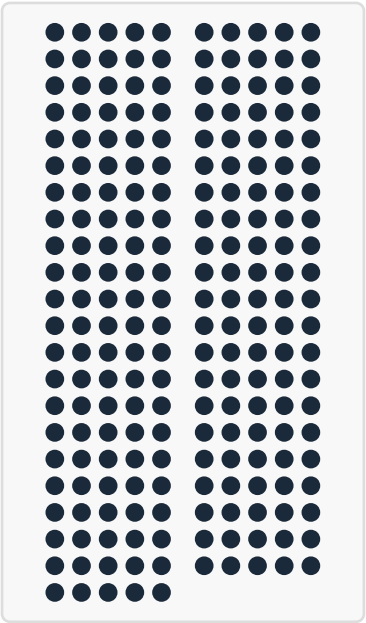

Add 100-200 — No. 8

Name: _____

6 **159 + 143 = ?**

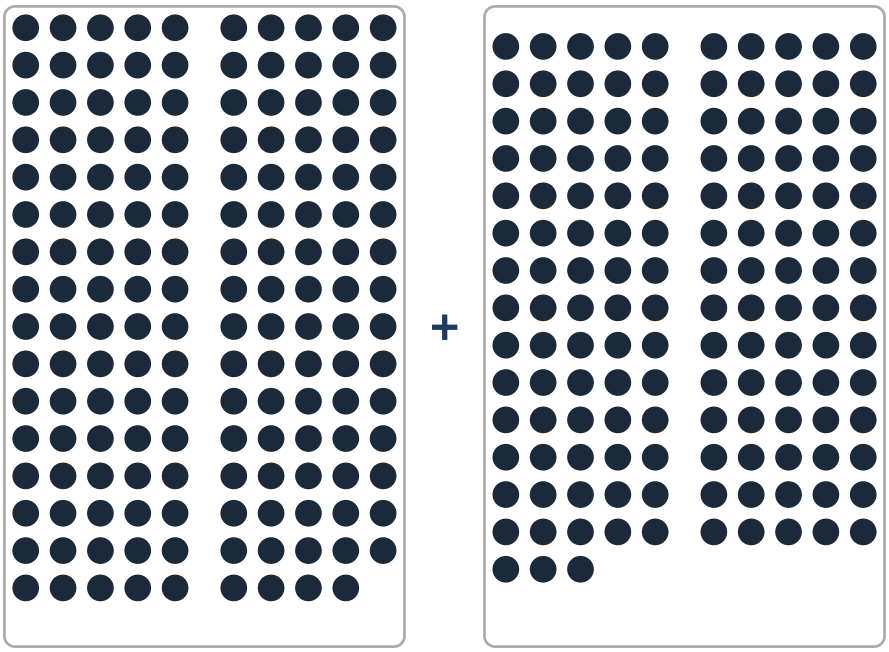

A) 304

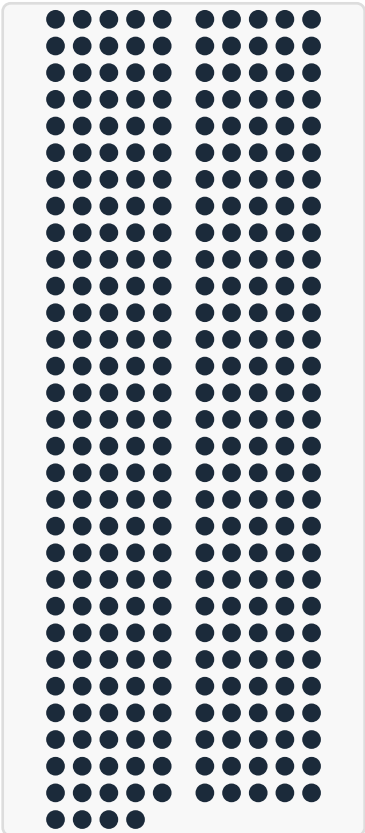

B) 302

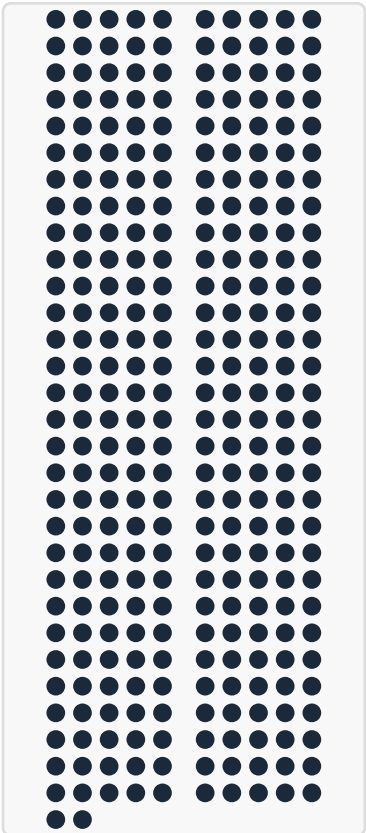

C) 303

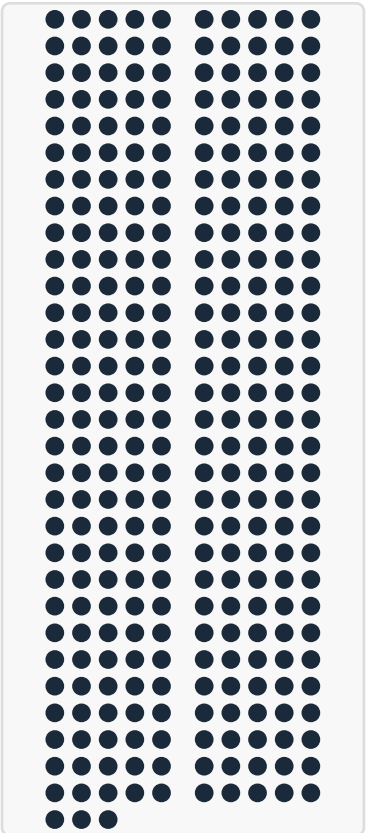

Add 100-200 — No. 8

Name: _____

7 **152 + 171 = ?**

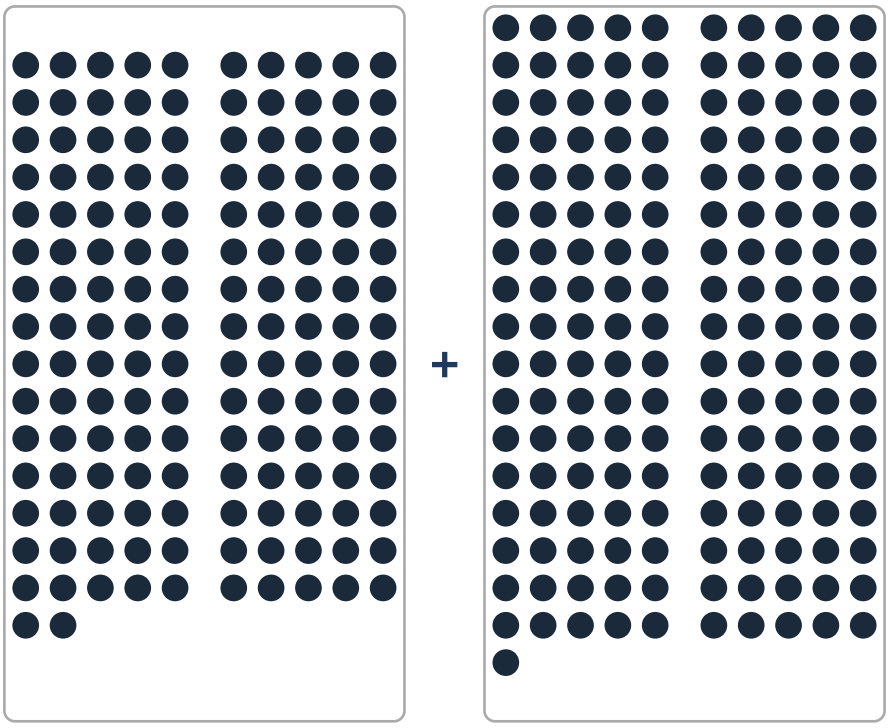

A) 323

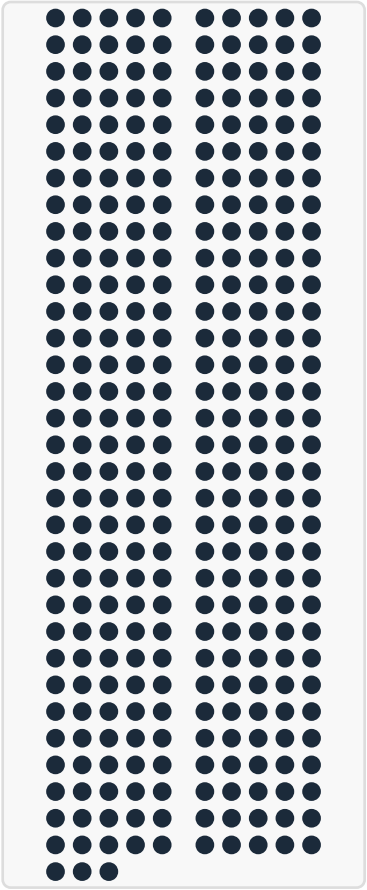

B) 325

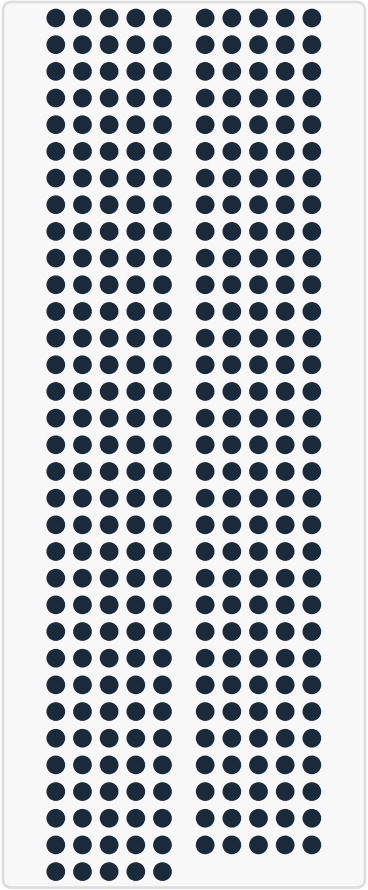

C) 324

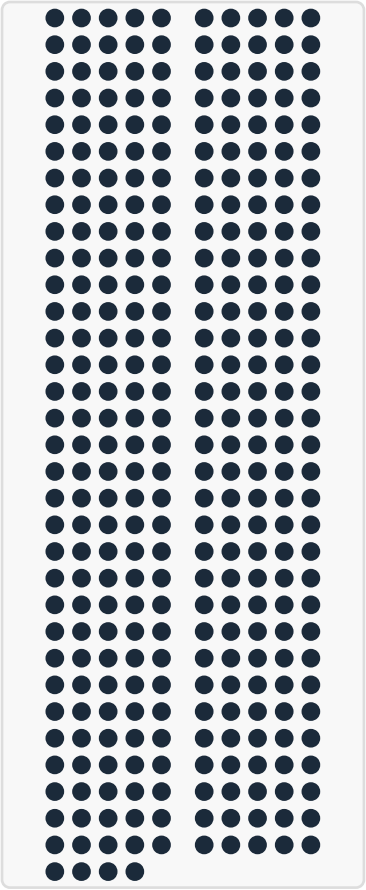

Add 100-200 — No. 8

Name: _____

8 **161 + 151 = ?**

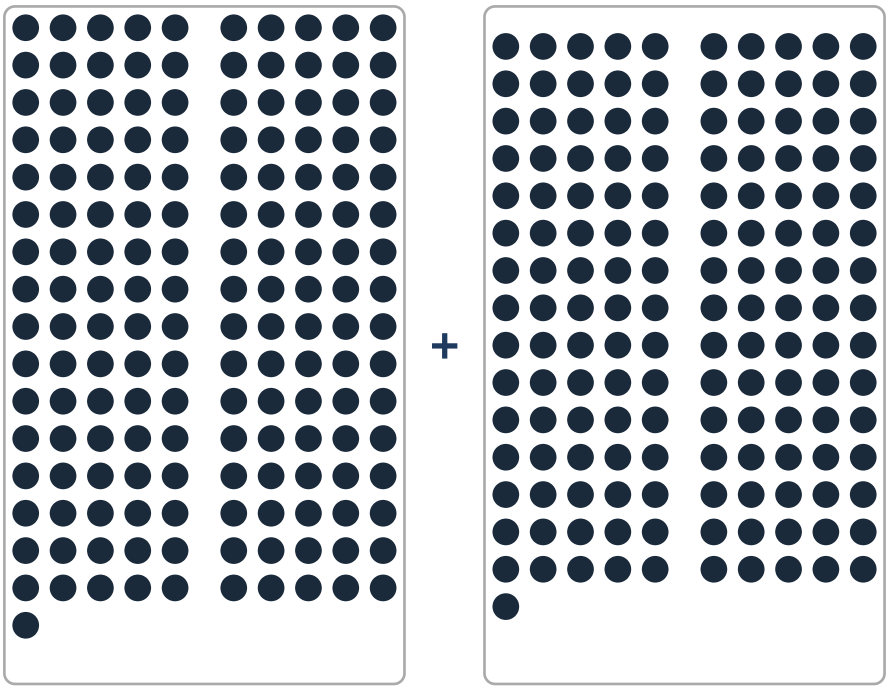

A) 311

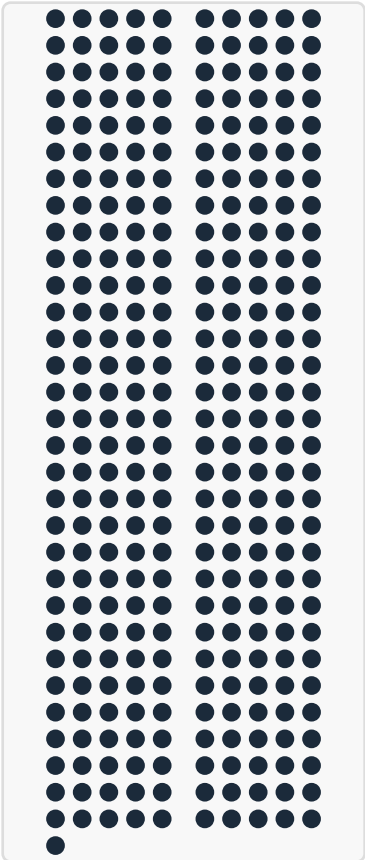

B) 309

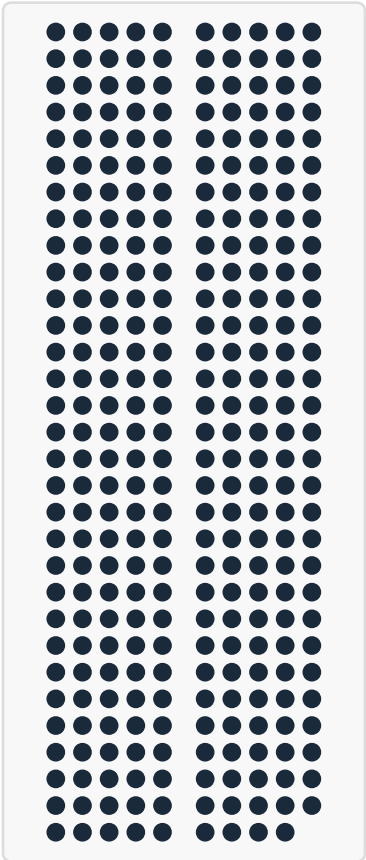

C) 312

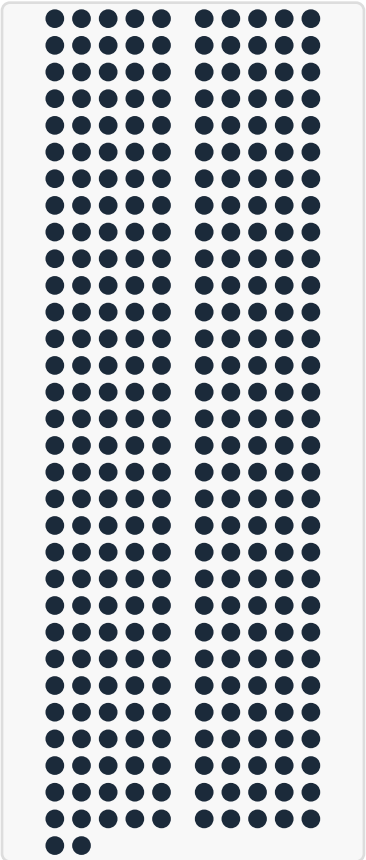

Add 100-200 — No. 8

Name: _____

9 **121 + 140 = ?**

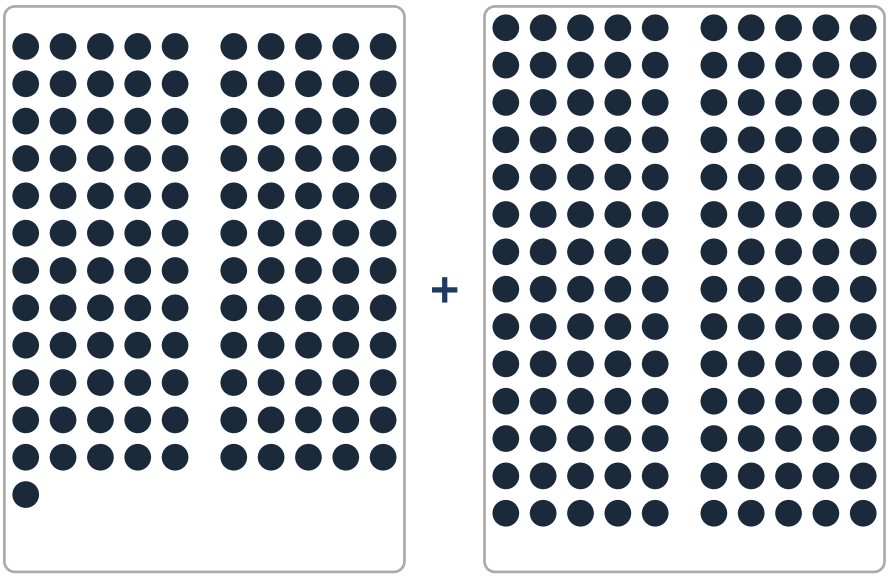

A) 261

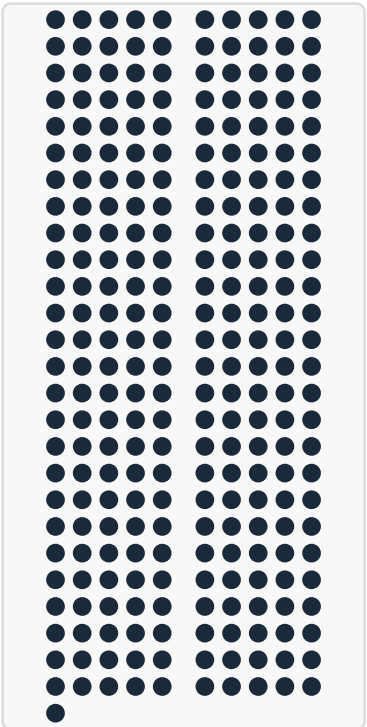

B) 259

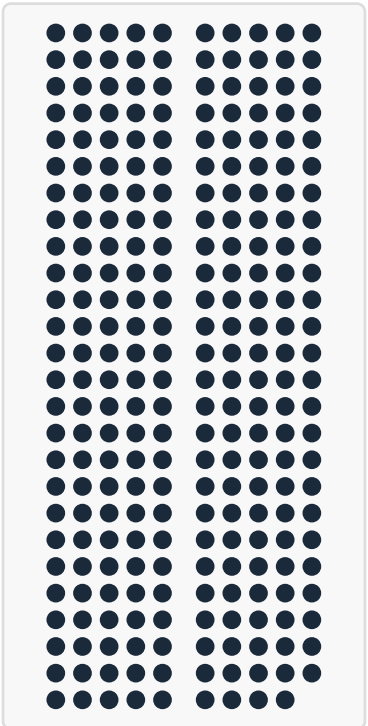

C) 264

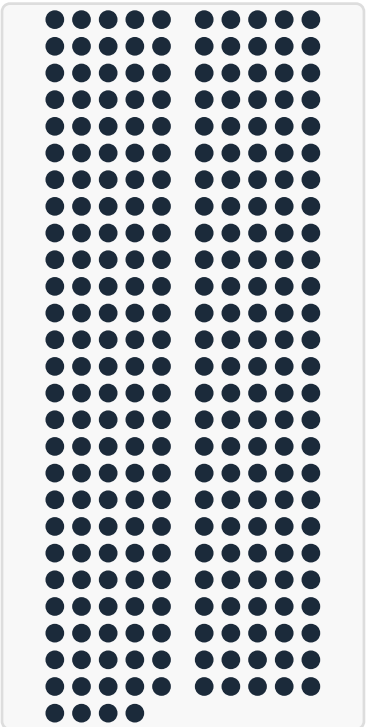

Add 100-200 — No. 8

Name: _____

10 **175 + 148 = ?**

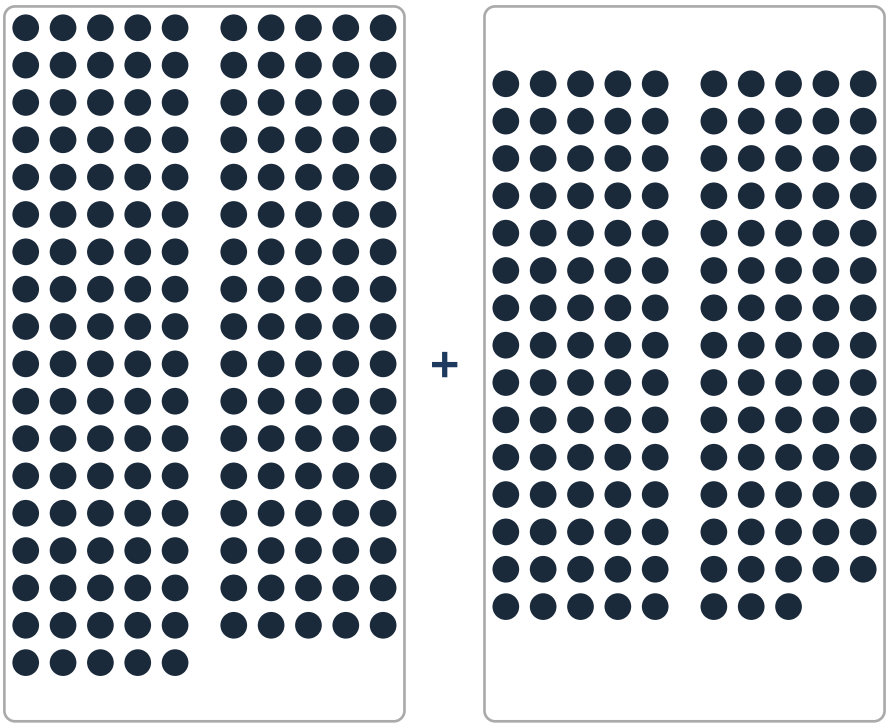

A) 325

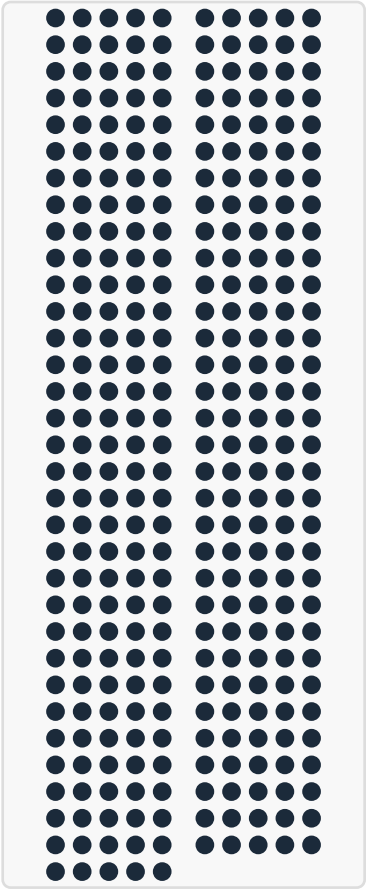

B) 321

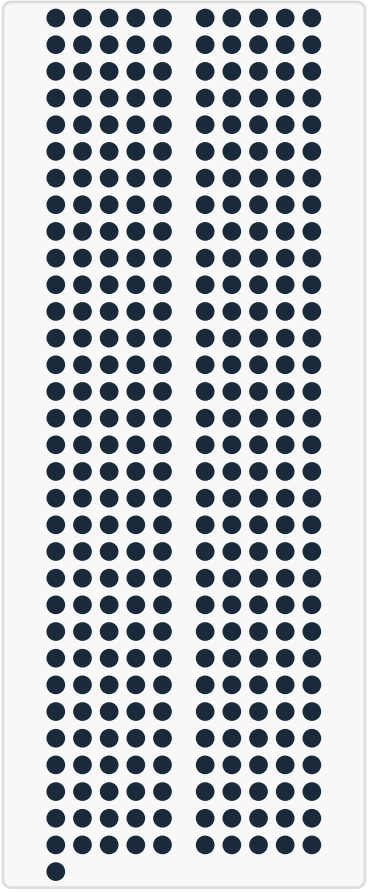

C) 323

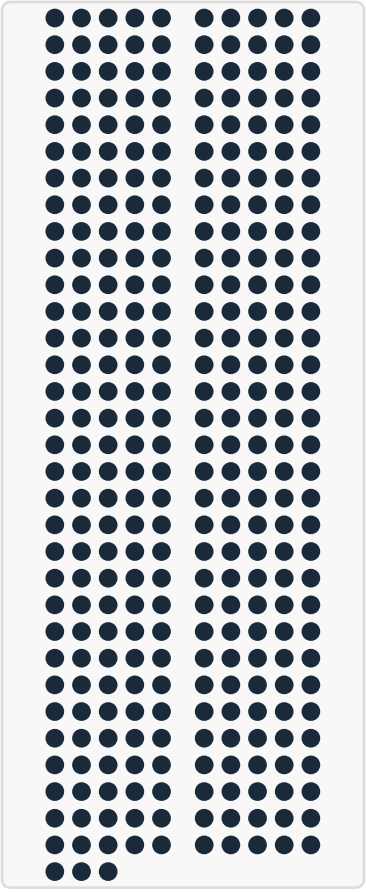

Add 100-200 — No. 8

Name: _____

11 **112 + 105 = ?**

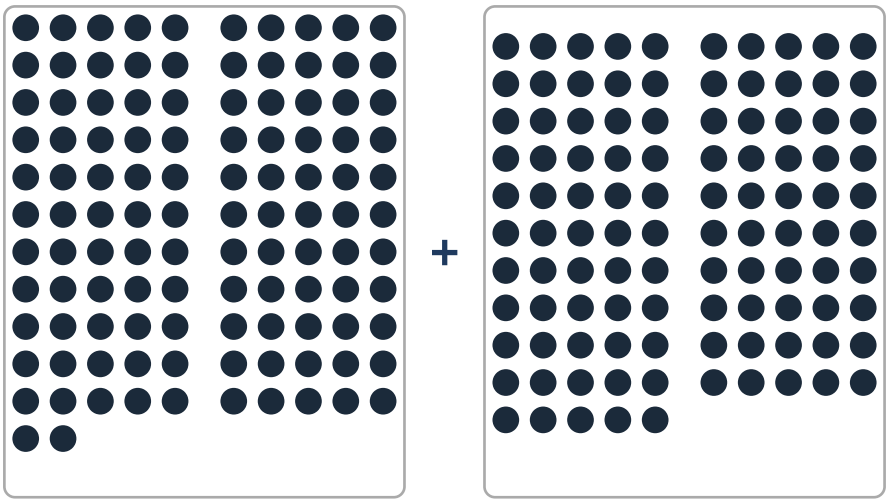

A) 215

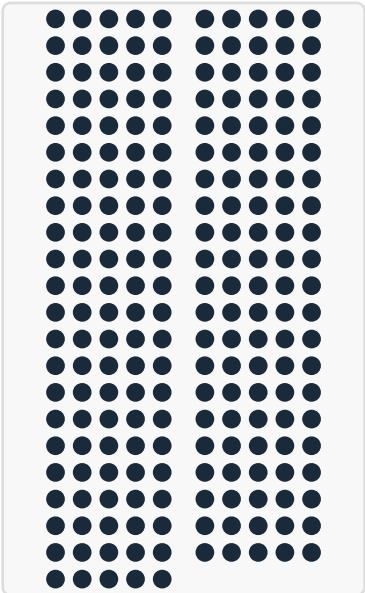

B) 220

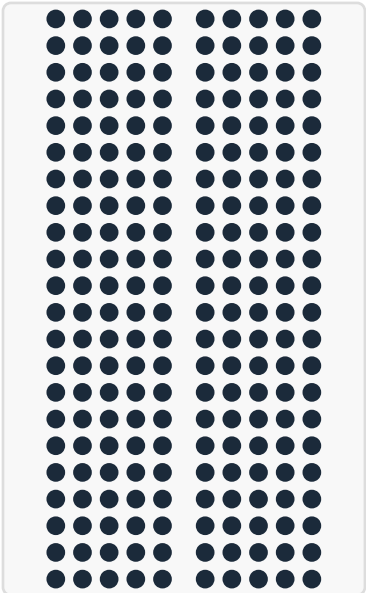

C) 217

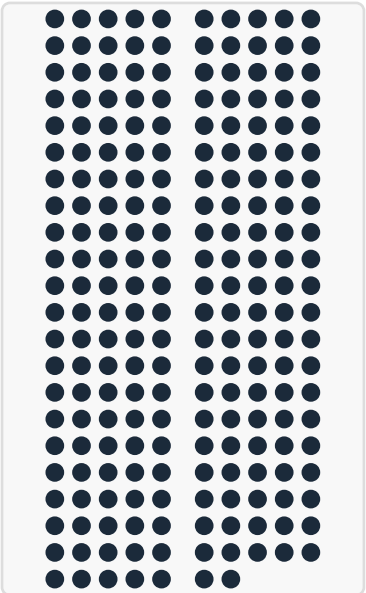

Add 100-200 — No. 8

Name: _____

12 **137 + 167 = ?**

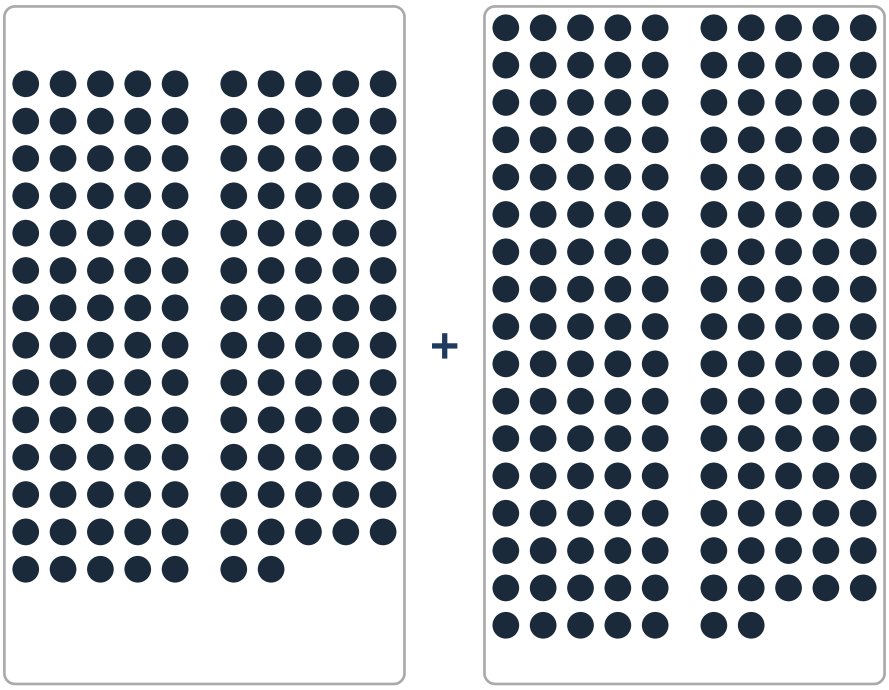

A) 307

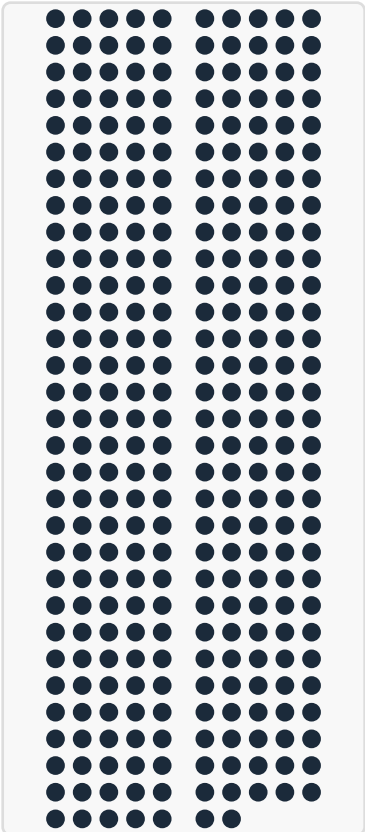

B) 304

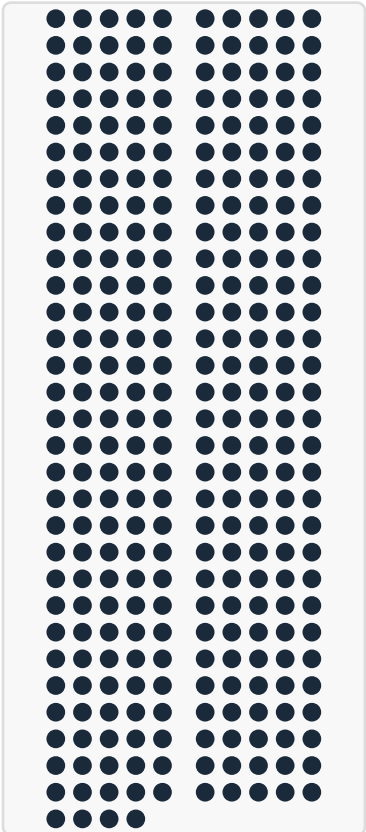

C) 306

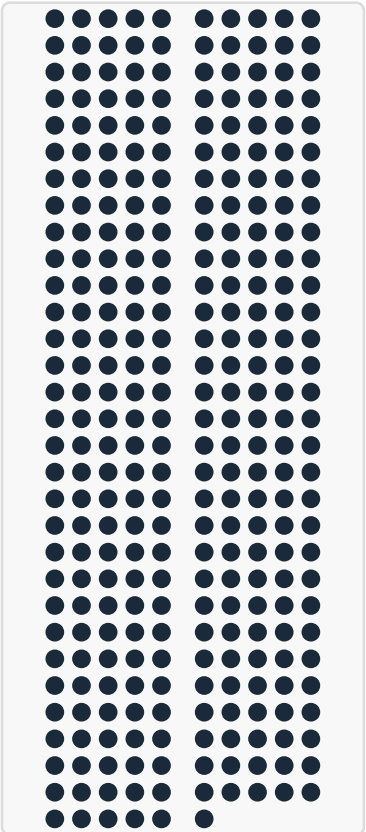

End of Add 100-200 — No. 8

Add 100-200 — No. 8 - Answer Key

1. C) 266	2. A) 293	3. B) 363	4. A) 371
5. B) 218	6. B) 302	7. A) 323	8. C) 312
9. A) 261	10. C) 323	11. C) 217	12. B) 304

Add 100-200

No. 9

12 Questions

Operations: Addition

Range: 100-200

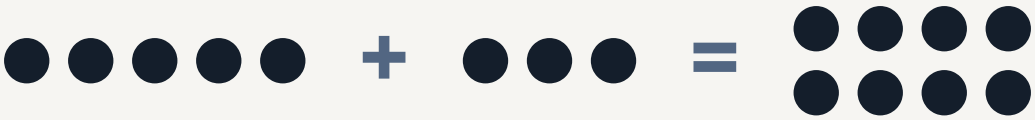

Supporting Differentiated Learning in Numeracy

Structured practice that supports skill development, growth, and confidence.

[1] *Based on research into differentiated instruction and numeracy progression.*

Add 100-200 — No. 9

Name: _____

1 **148 + 125 = ?**

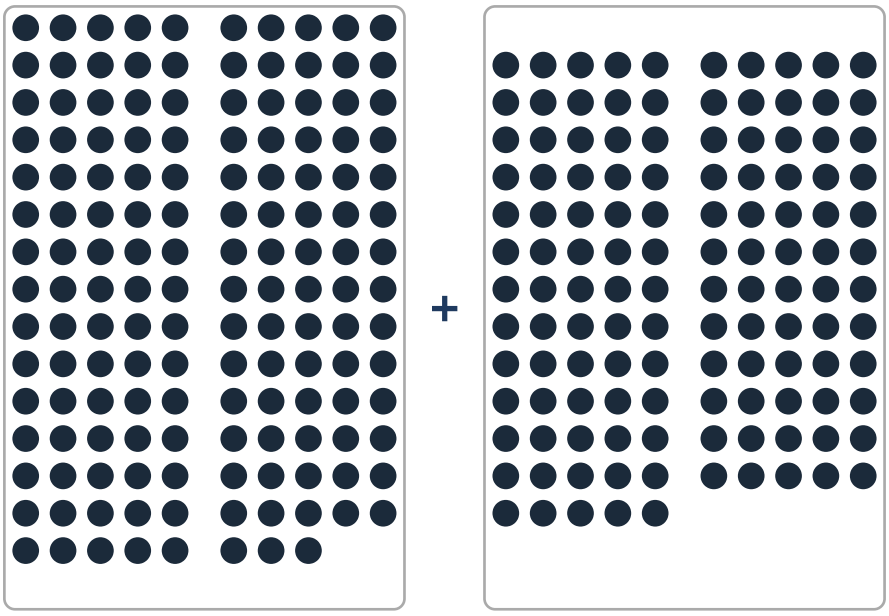

A) 274

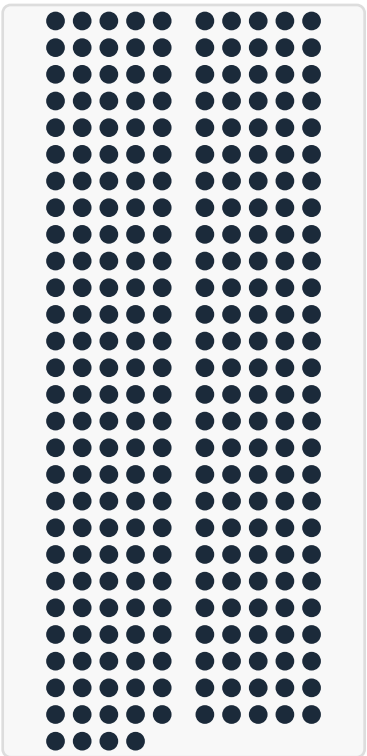

B) 271

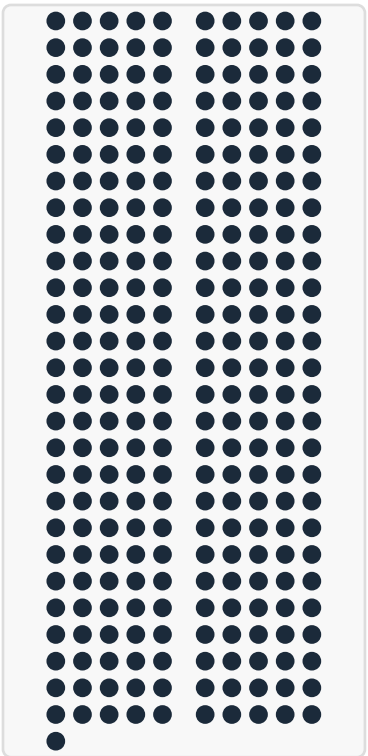

C) 273

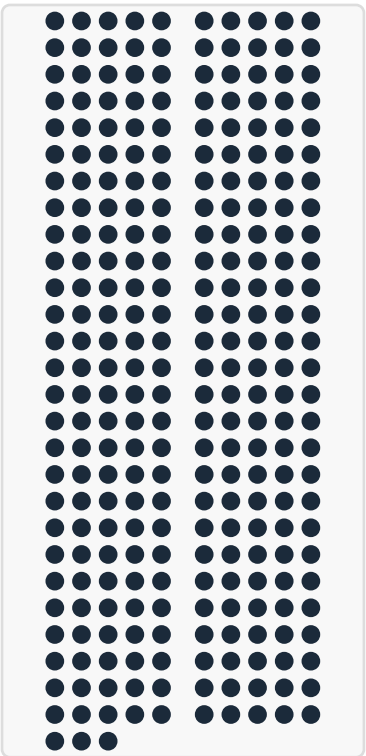

Add 100-200 — No. 9

Name: _____

2 **175 + 116 = ?**

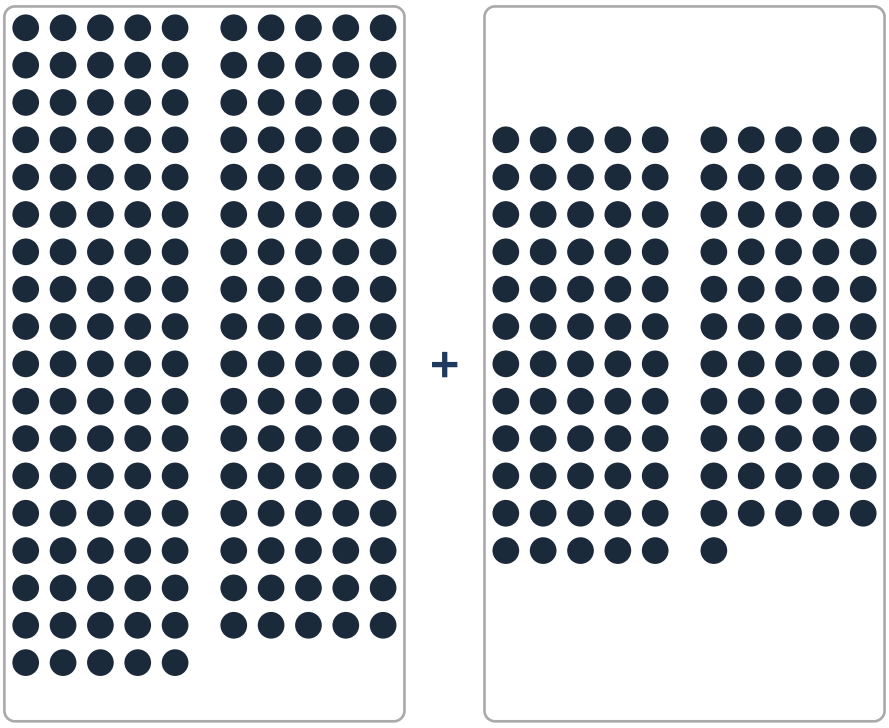

A) 292

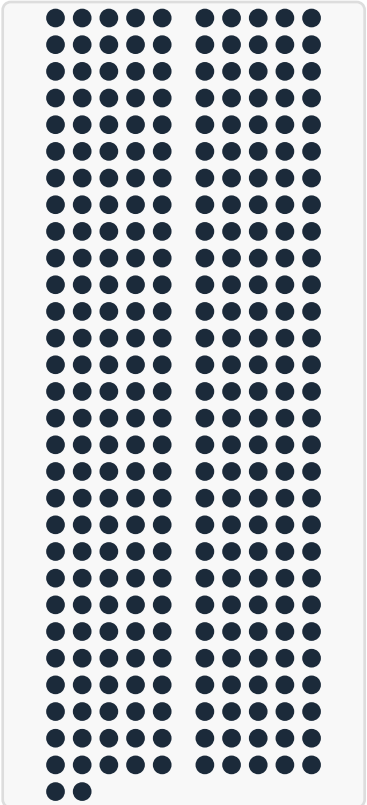

B) 288

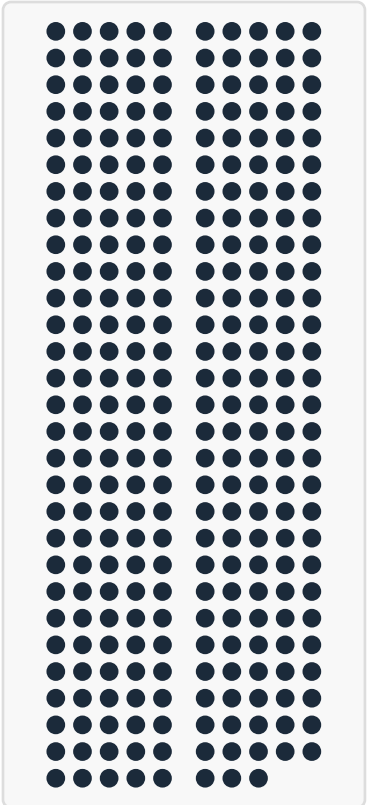

C) 291

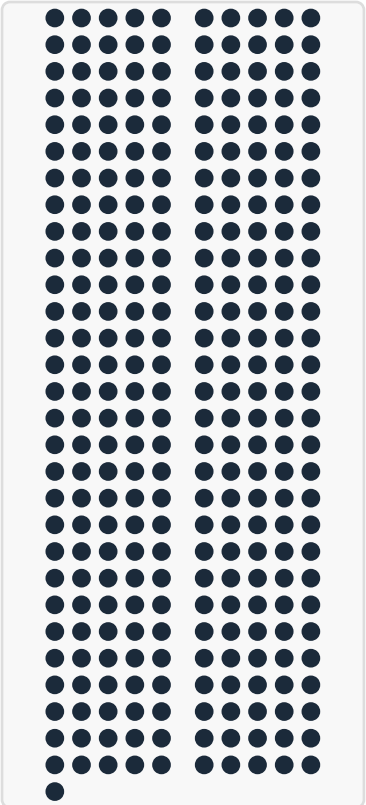

Add 100-200 — No. 9

Name: _____

3 **170 + 200 = ?**

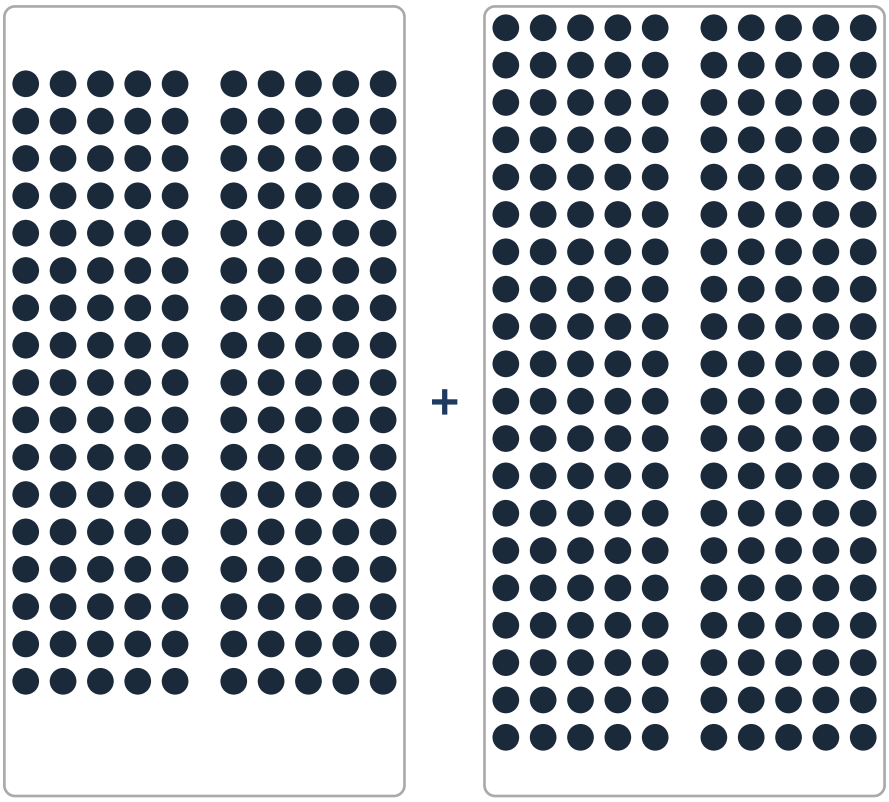

A) 370

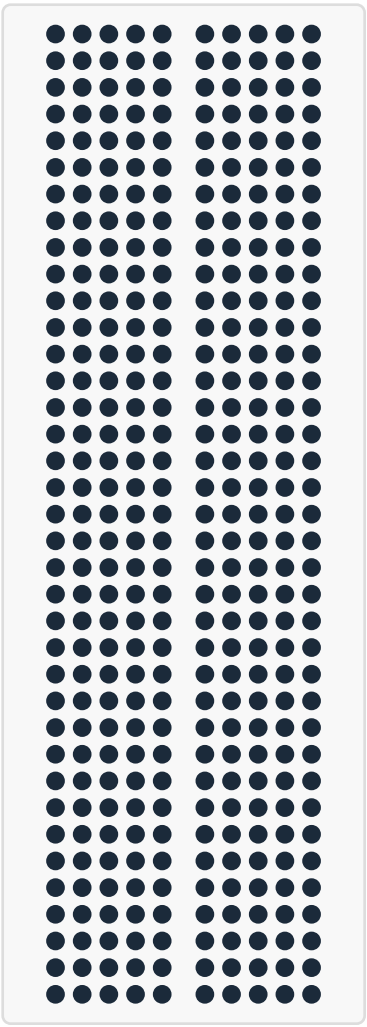

B) 372

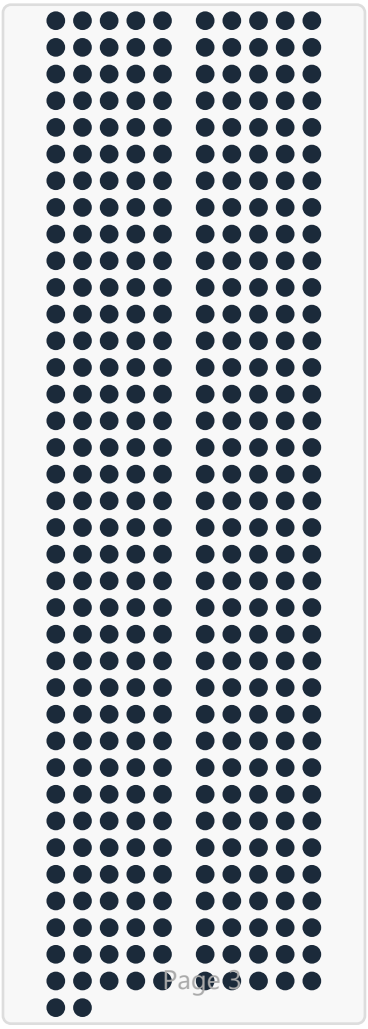

C) 371

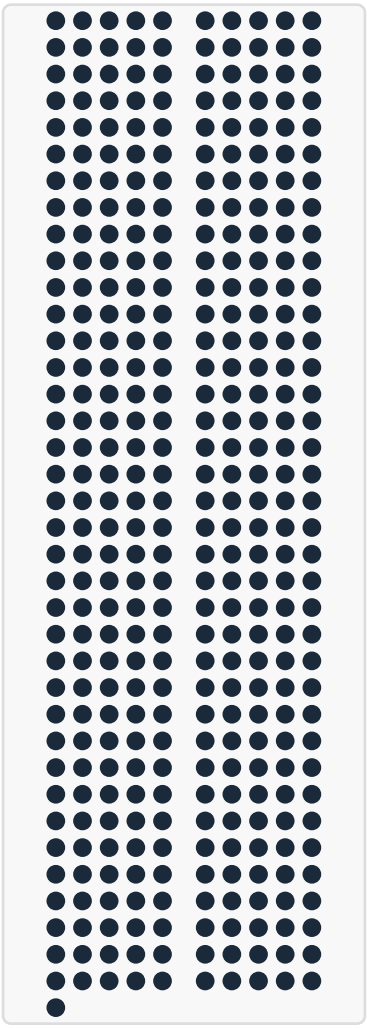

Add 100-200 — No. 9

Name: _____

4 199 + 199 = ?

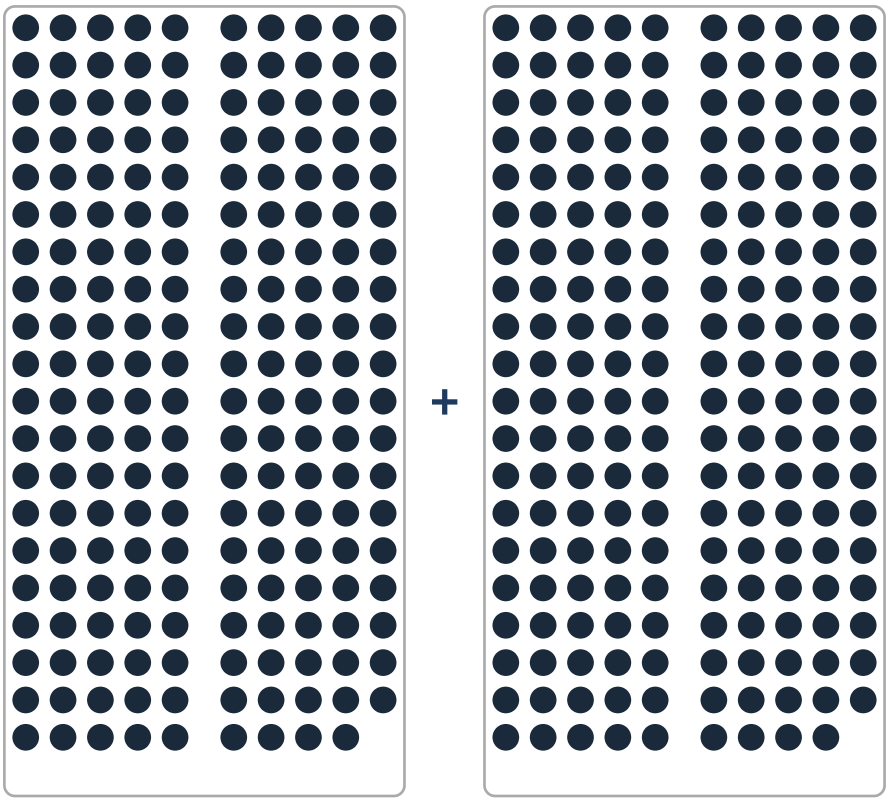

A) 398

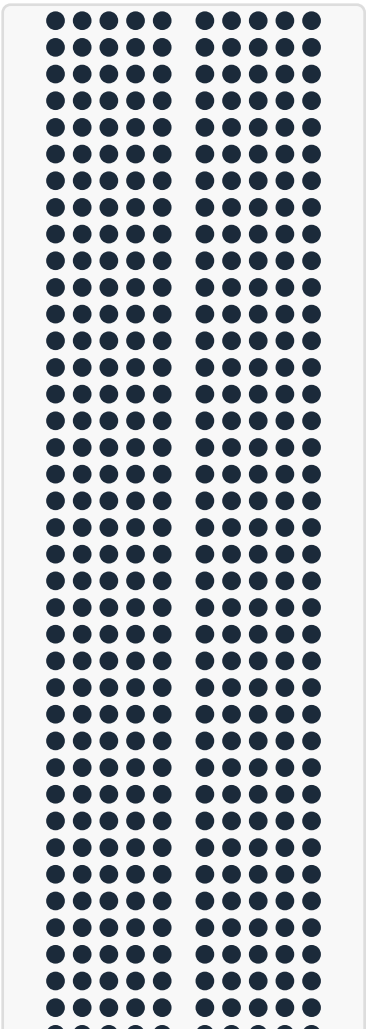

B) 399

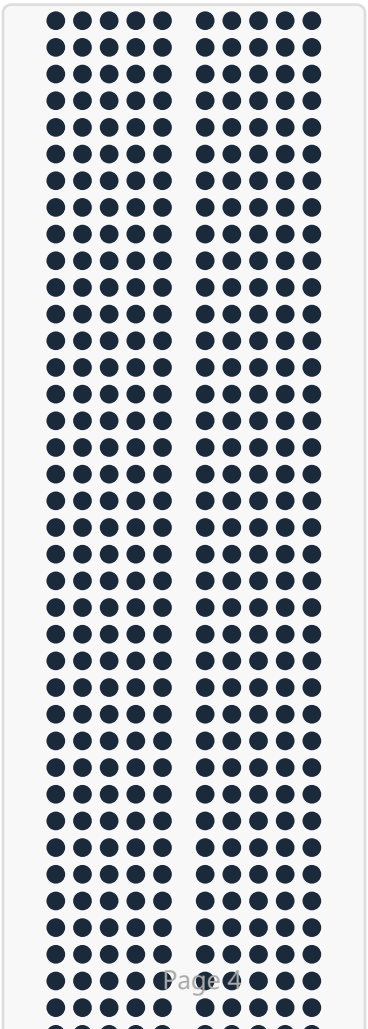

C) 396

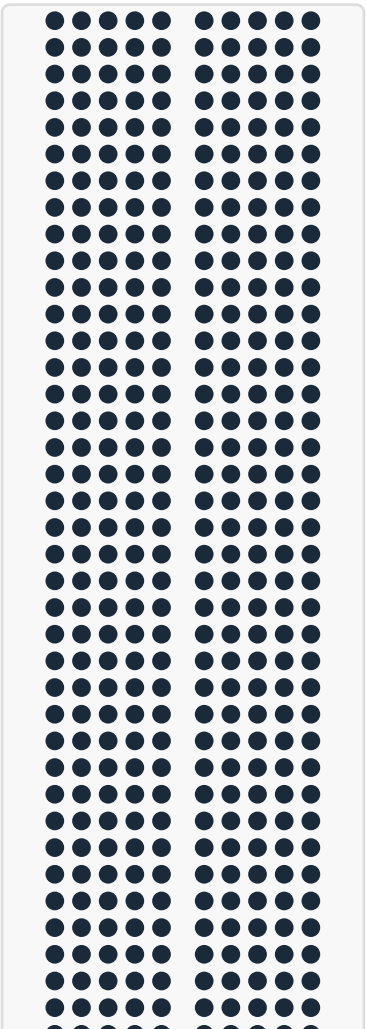

Add 100-200 — No. 9

Name: _____

5 193 + 191 = ?

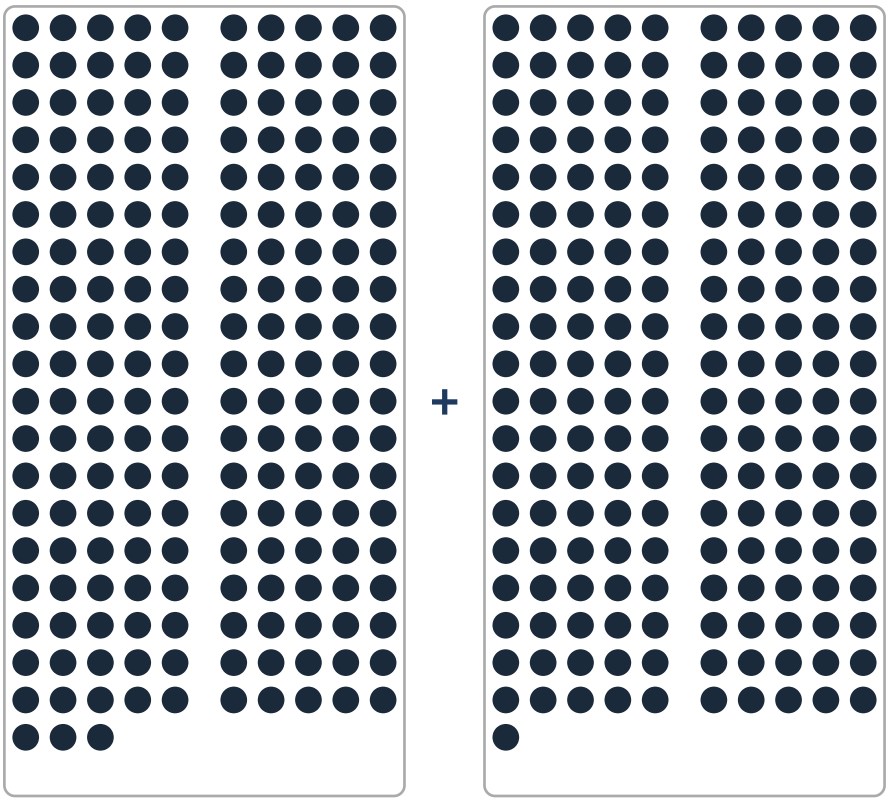

A) 383

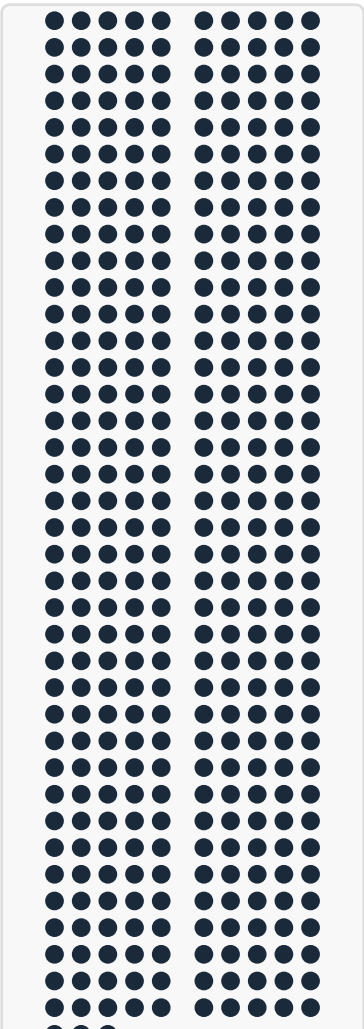

B) 384

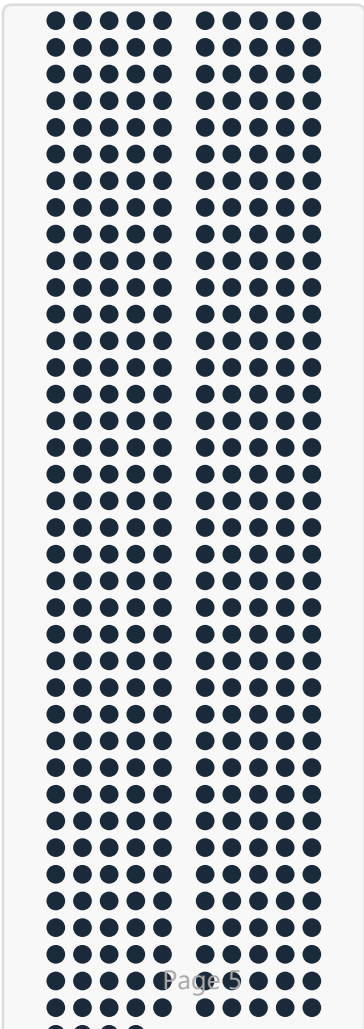

C) 382

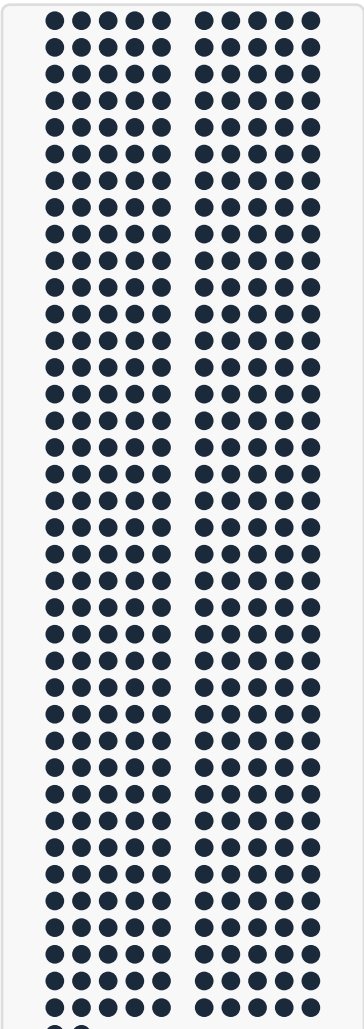

Add 100-200 — No. 9

Name: _____

6 **172 + 147 = ?**

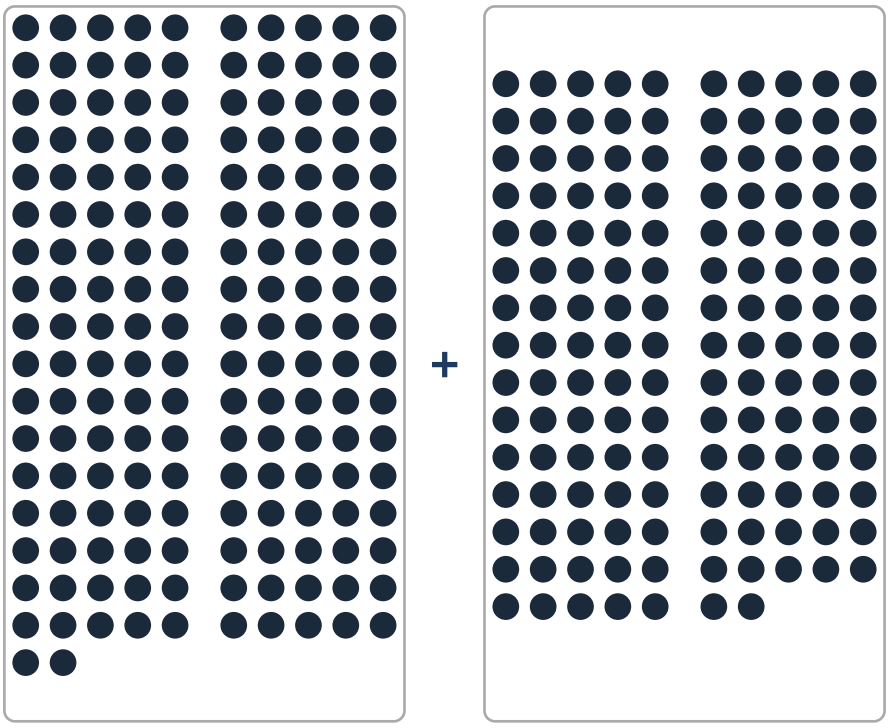

A) 316

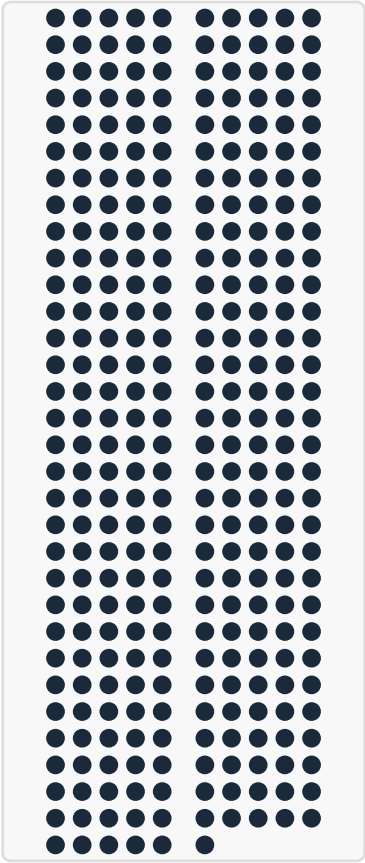

B) 317

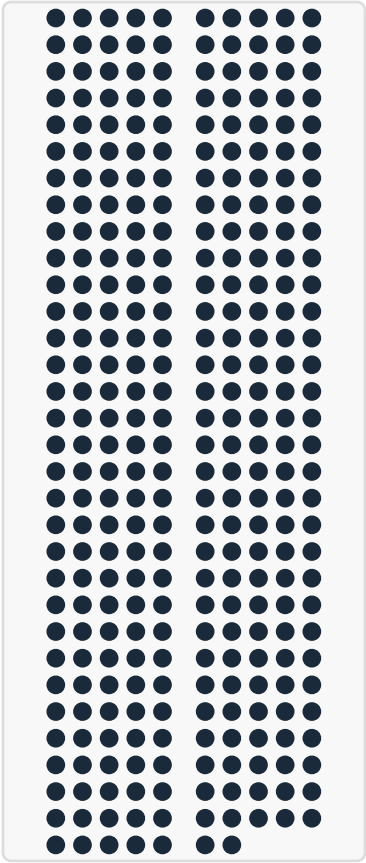

C) 319

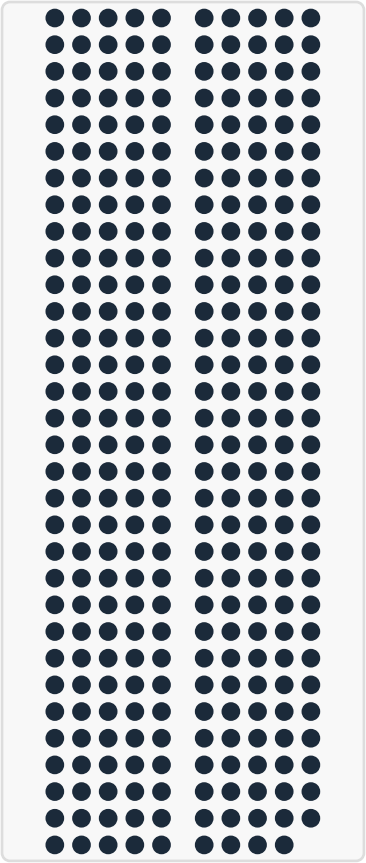

Add 100-200 — No. 9

Name: _____

7 **138 + 104 = ?**

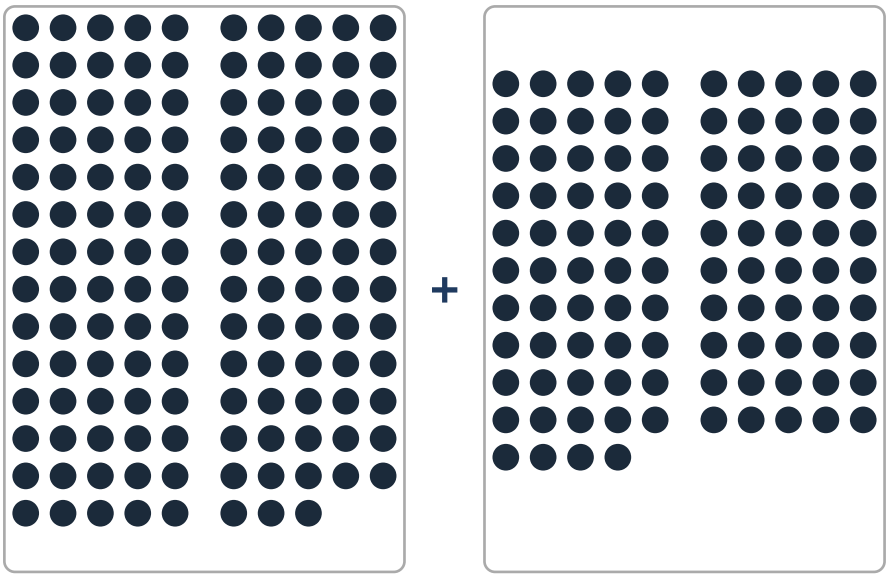

A) 242

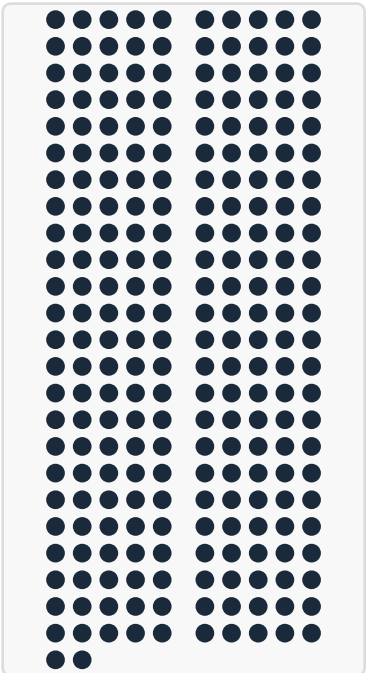

B) 239

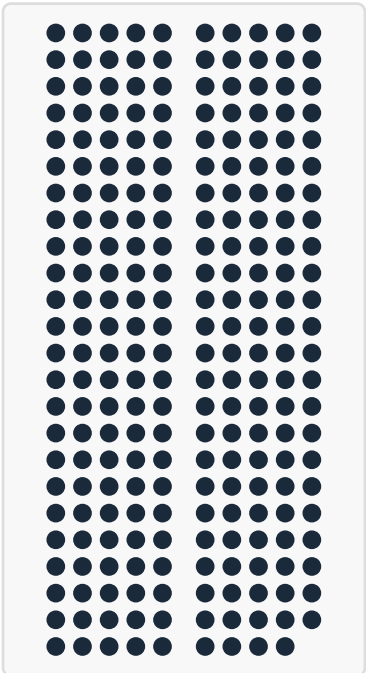

C) 244

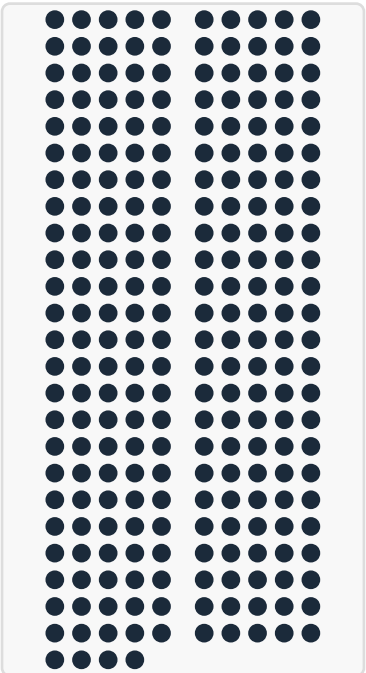

Add 100-200 — No. 9

Name: _____

8 **186 + 101 = ?**

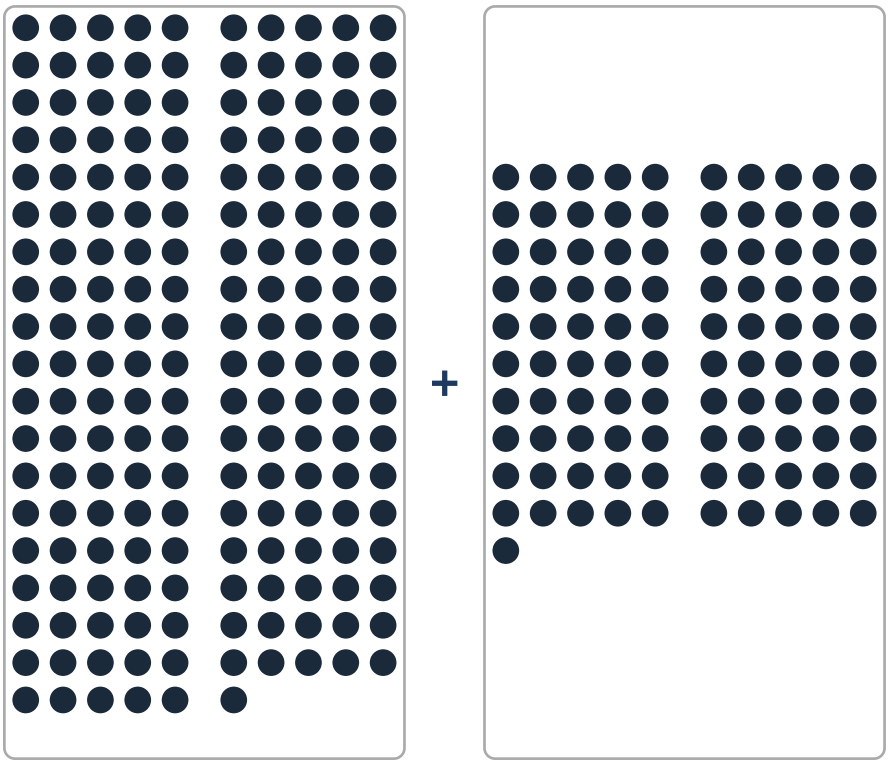

A) 287

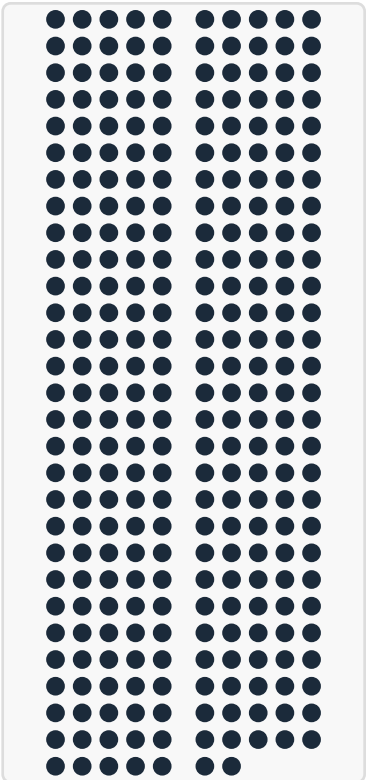

B) 289

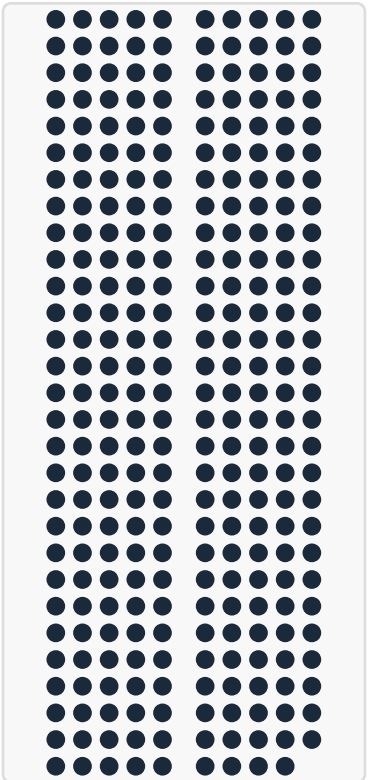

C) 286

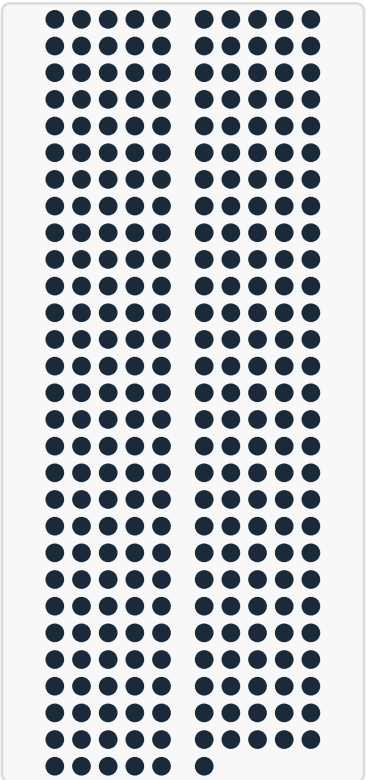

Add 100-200 — No. 9

Name: _____

9 **118 + 135 = ?**

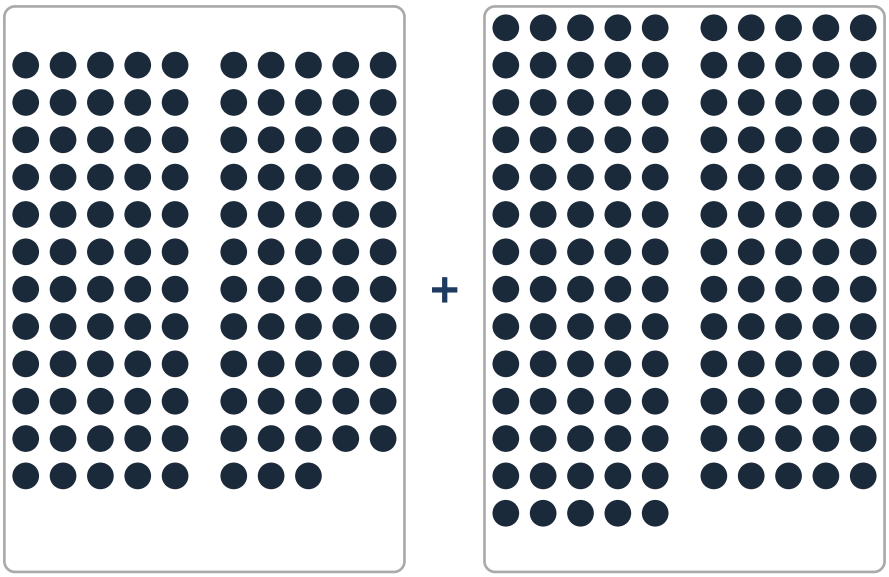

A) 255

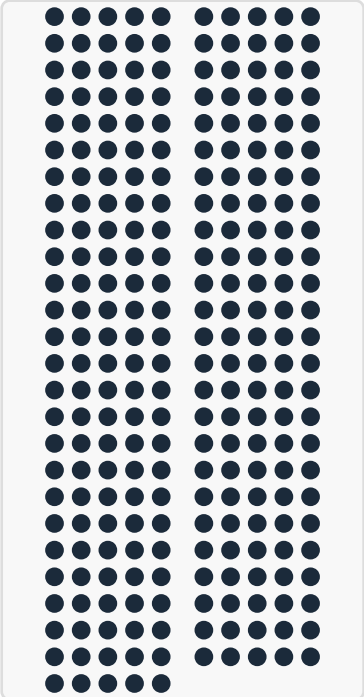

B) 253

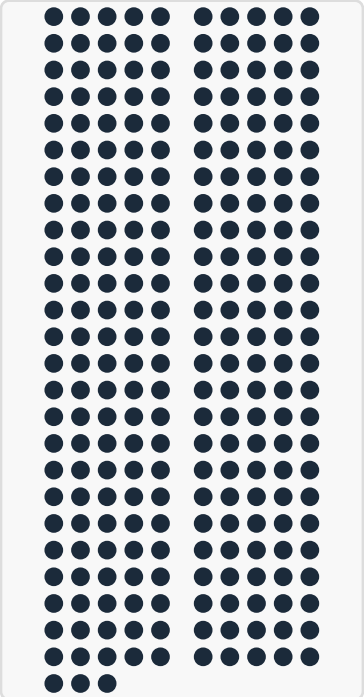

C) 250

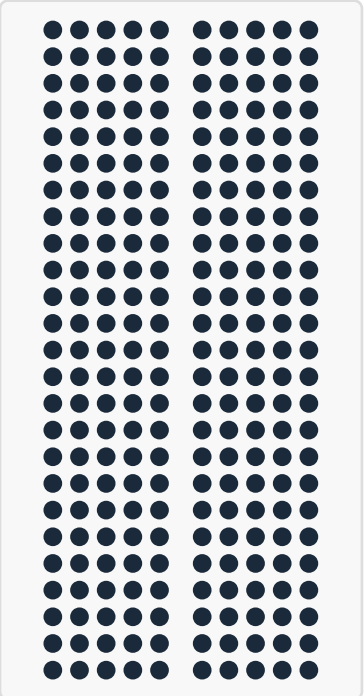

Add 100-200 — No. 9

Name: _____

10 **131 + 120 = ?**

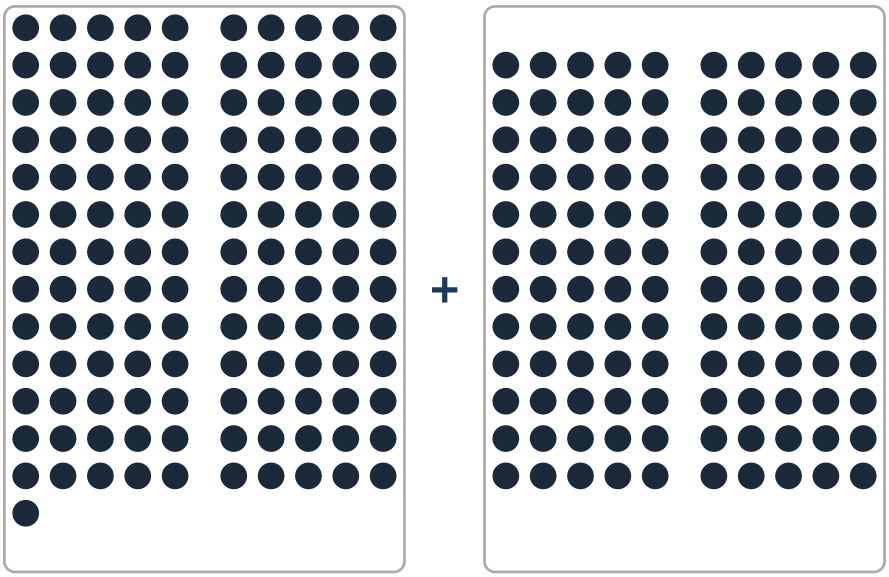

A) 251

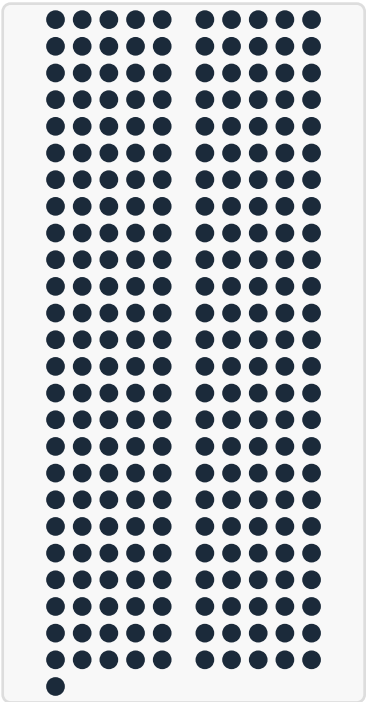

B) 250

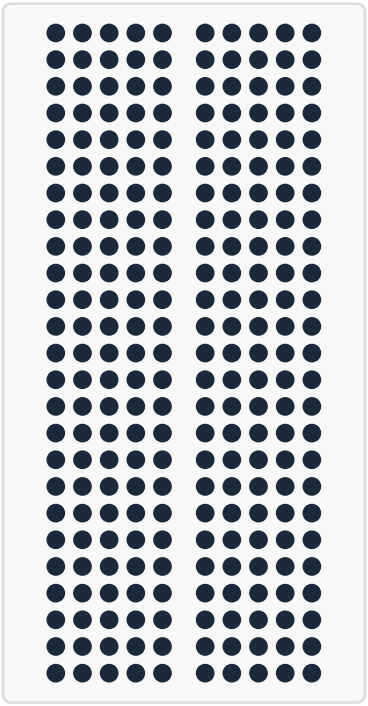

C) 253

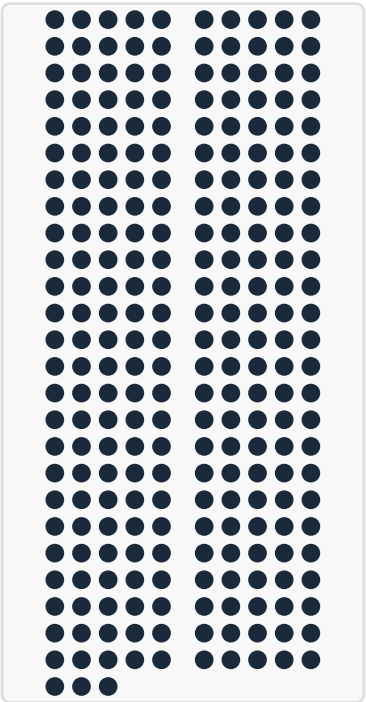

Add 100-200 — No. 9

Name: _____

11 **147 + 200 = ?**

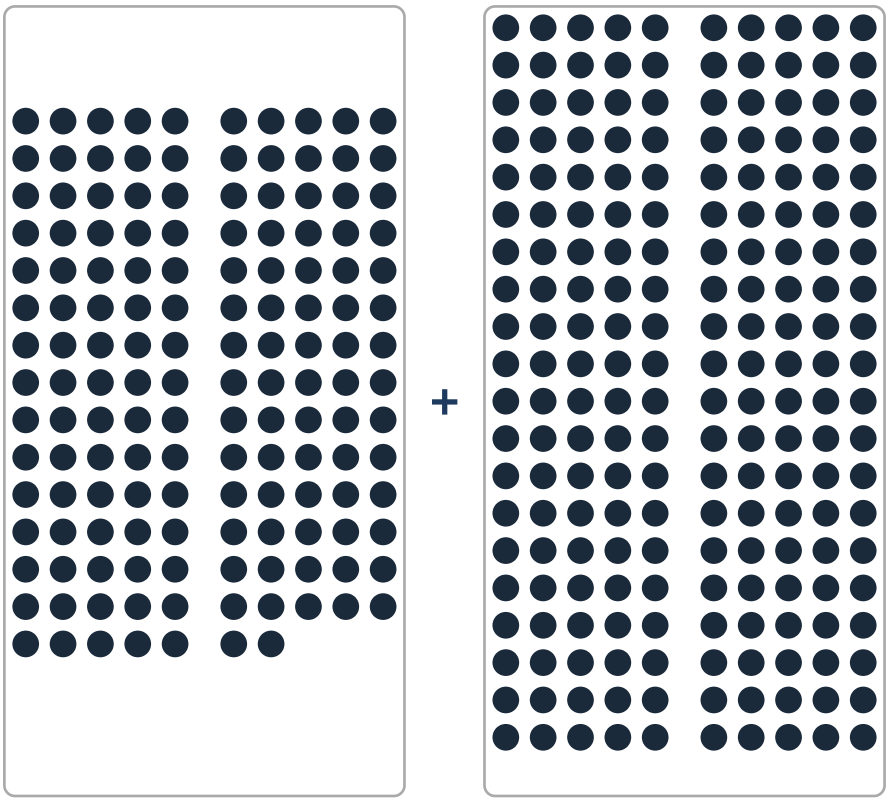

A) 350

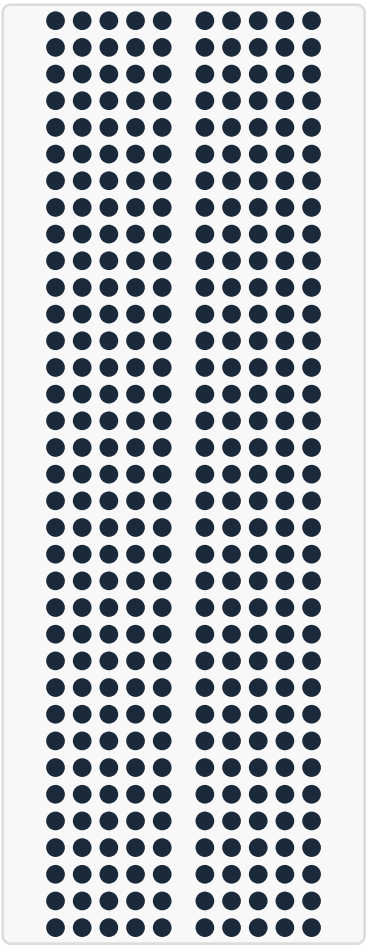

B) 345

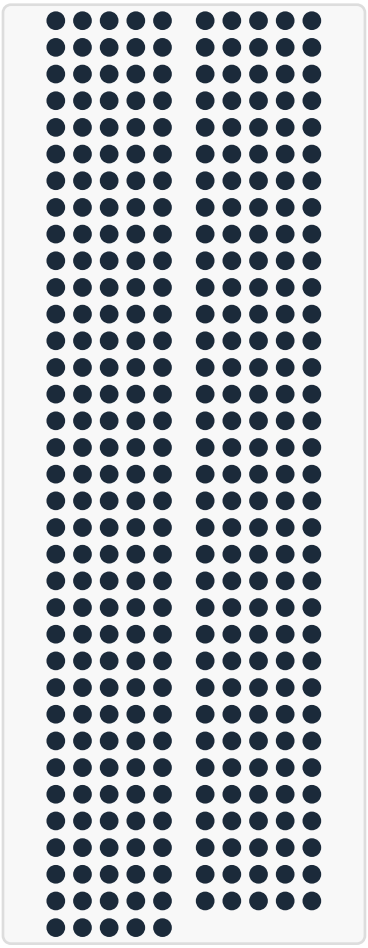

C) 347

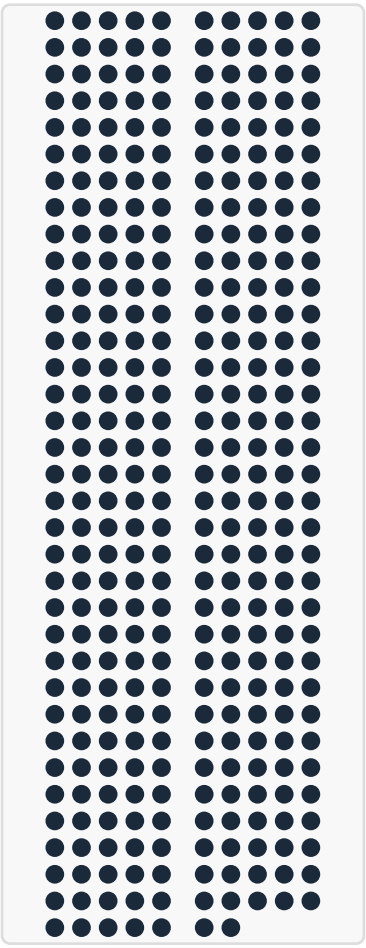

Add 100-200 — No. 9

Name: _____

12 **135 + 120 = ?**

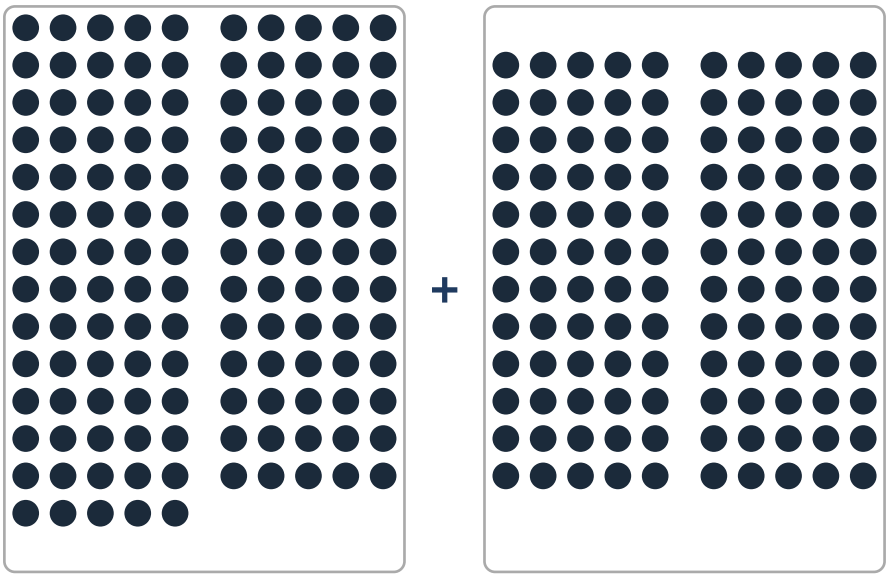

A) 255

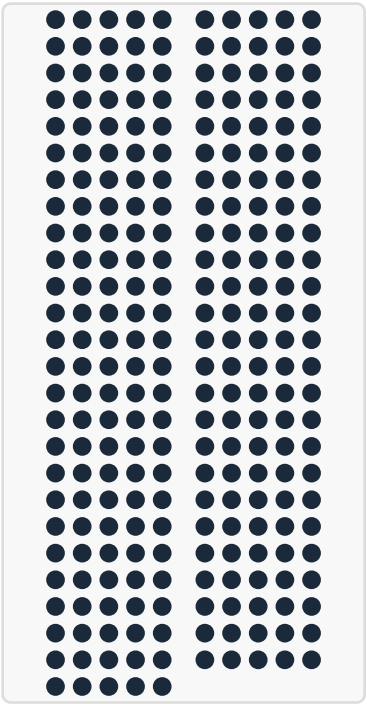

B) 254

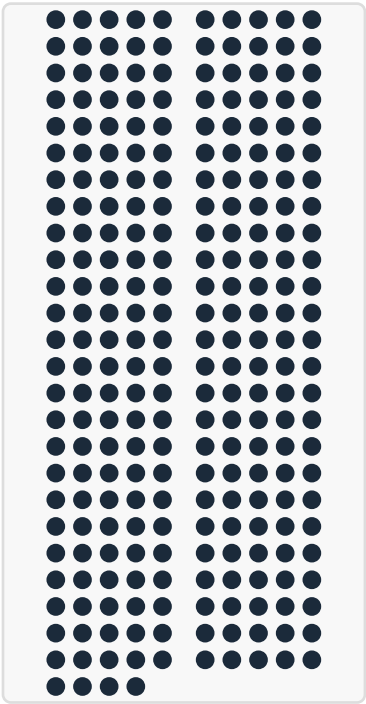

C) 252

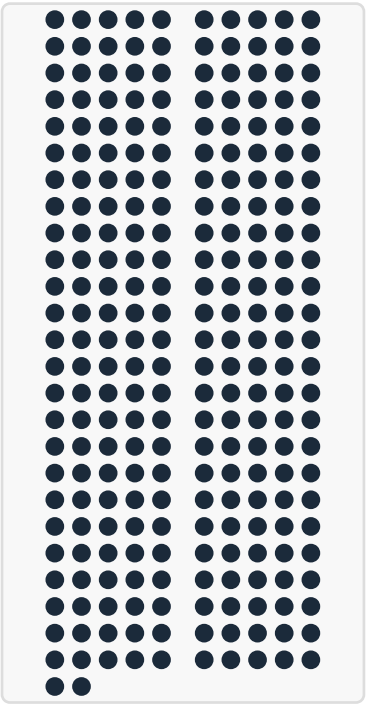

End of Add 100-200 — No. 9

Add 100-200 — No. 9 - Answer Key

1. C) 273	2. C) 291	3. A) 370	4. A) 398
5. B) 384	6. C) 319	7. A) 242	8. A) 287
9. B) 253	10. A) 251	11. C) 347	12. A) 255

Add 100-200

No. 10

12 Questions

Operations: Addition

Range: 100-200

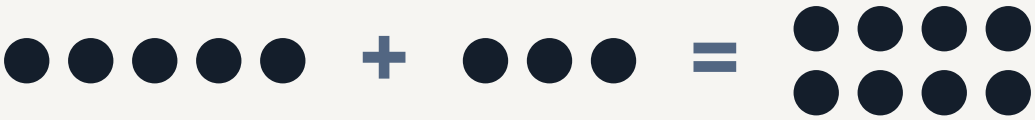

Supporting Differentiated Learning in Numeracy

Structured practice that supports skill development, growth, and confidence.

[1] *Based on research into differentiated instruction and numeracy progression.*

Add 100-200 — No. 10

Name: _____

1 194 + 121 = ?

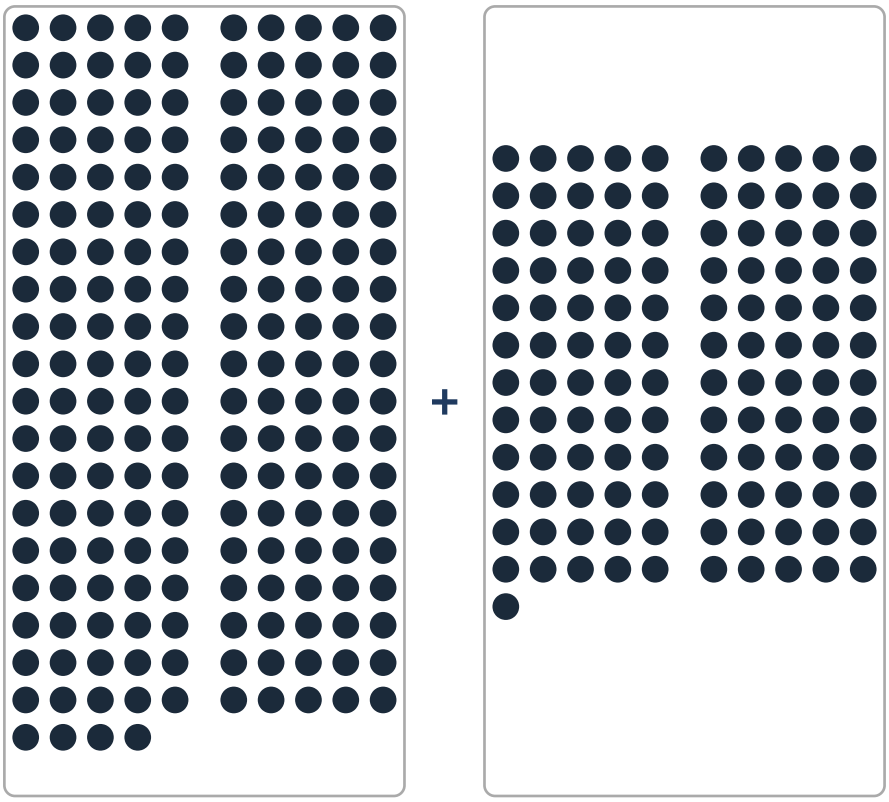

A) 312

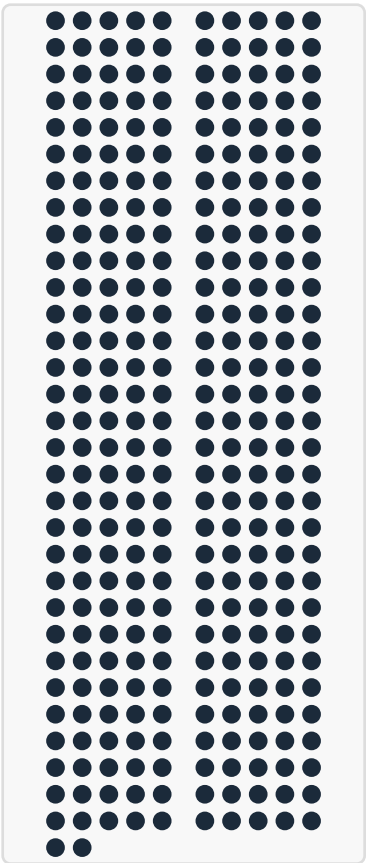

B) 313

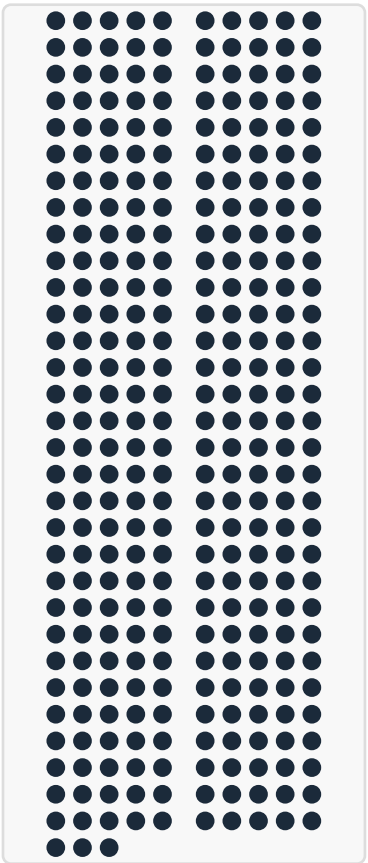

C) 315

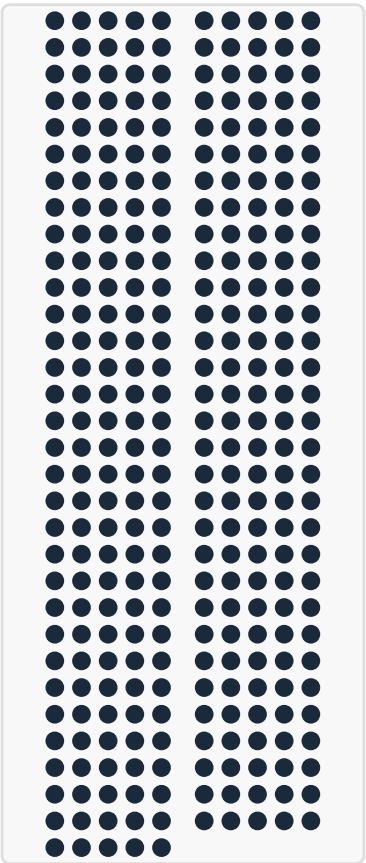

Add 100-200 — No. 10

Name: _____

2 **145 + 138 = ?**

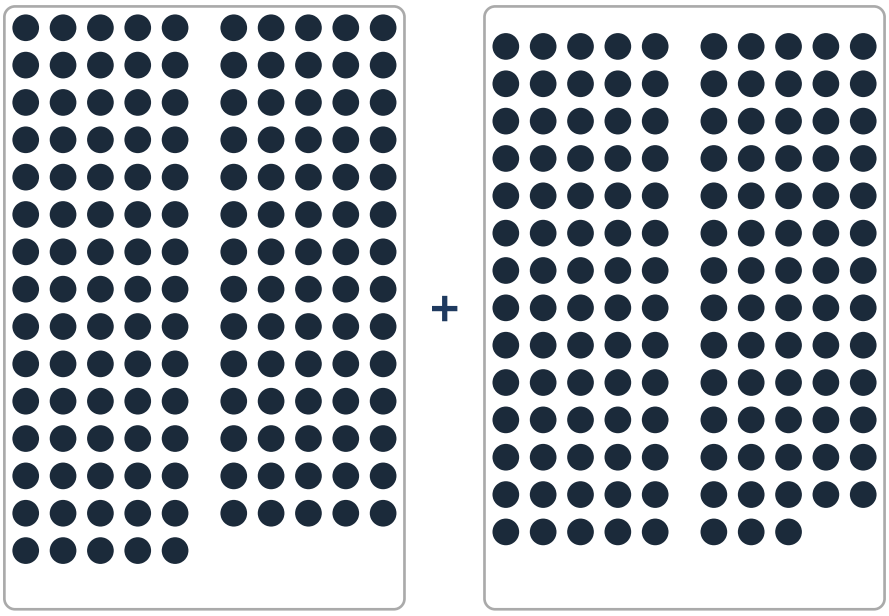

A) 280

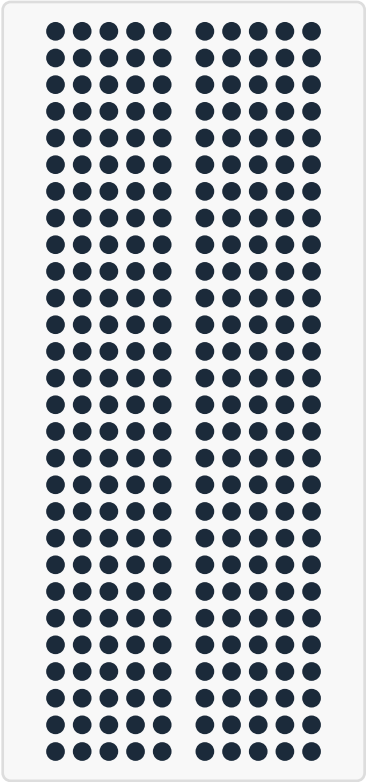

B) 283

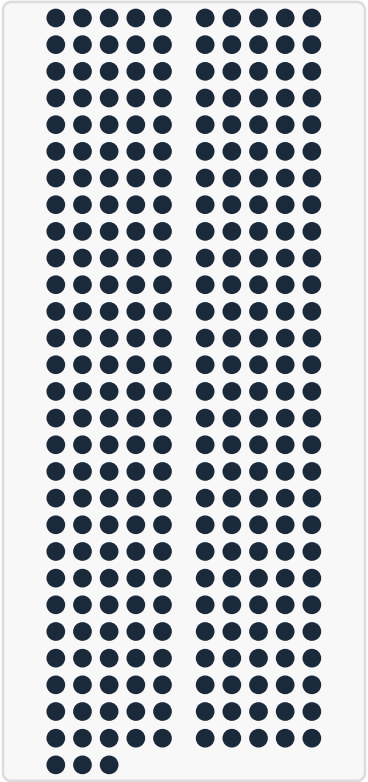

C) 286

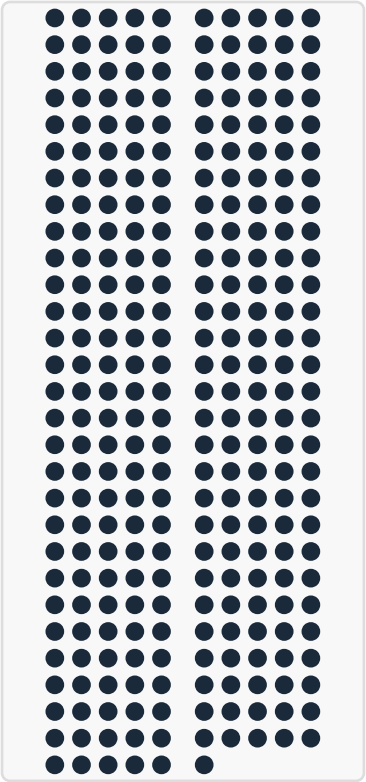

Add 100-200 — No. 10

Name: _____

3 **115 + 127 = ?**

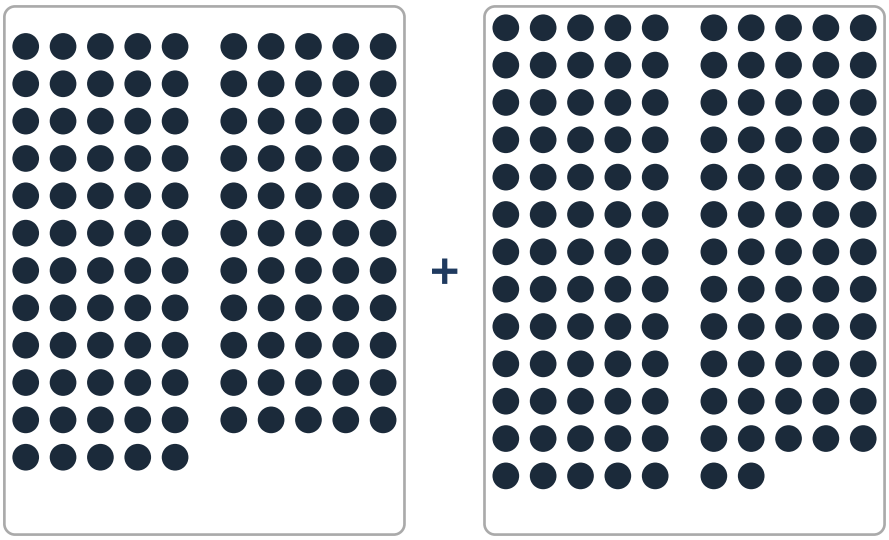

A) 242

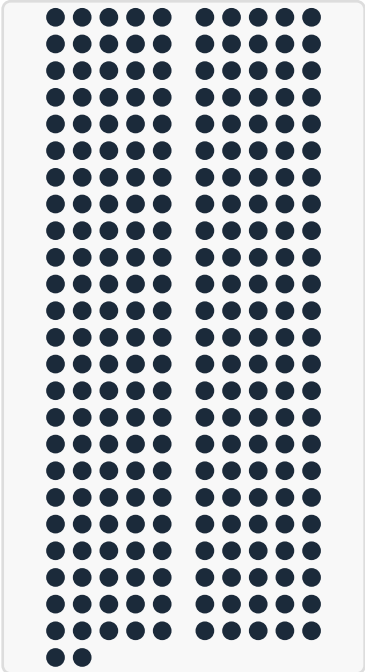

B) 241

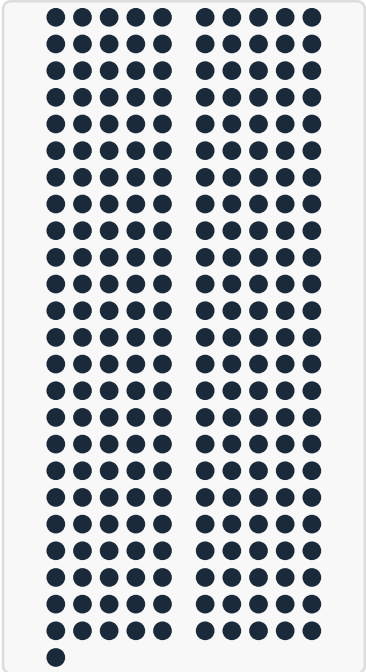

C) 243

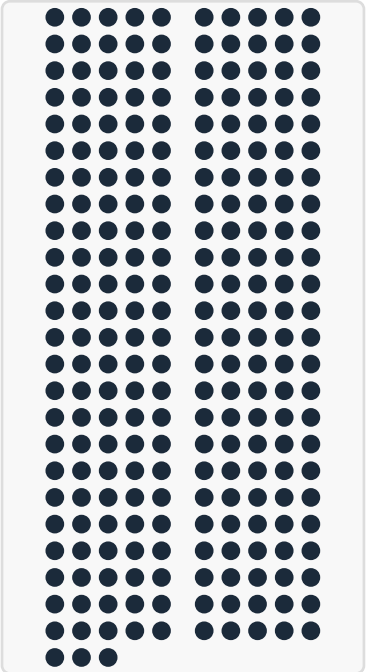

Add 100-200 — No. 10

Name: _____

4 **179 + 100 = ?**

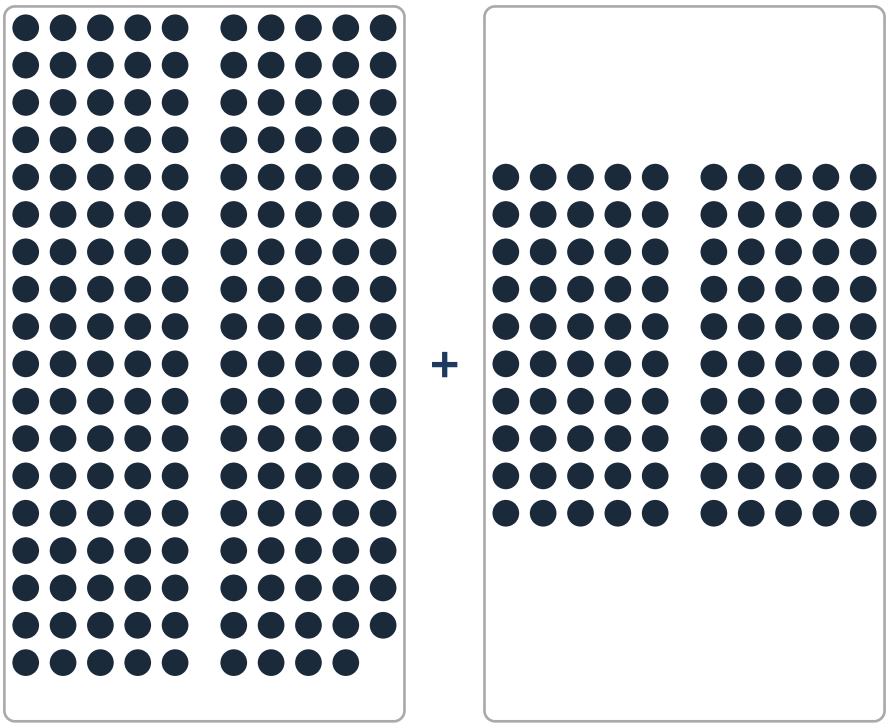

A) 279

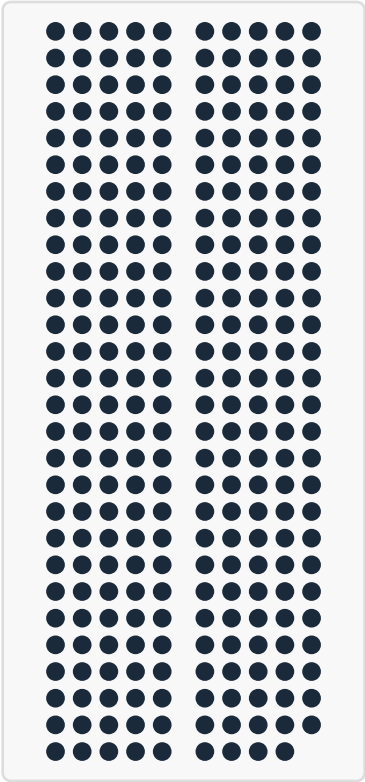

B) 282

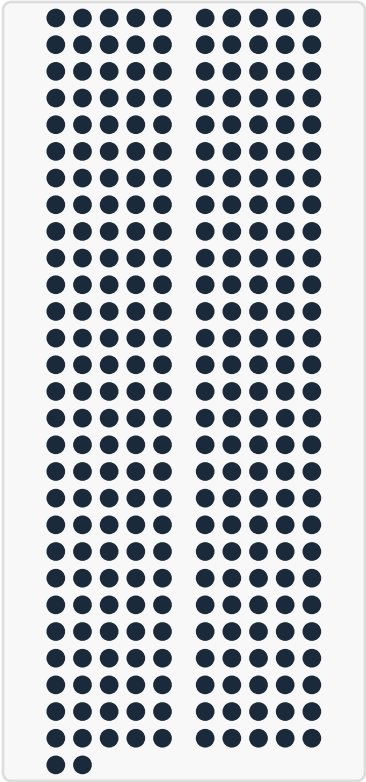

C) 280

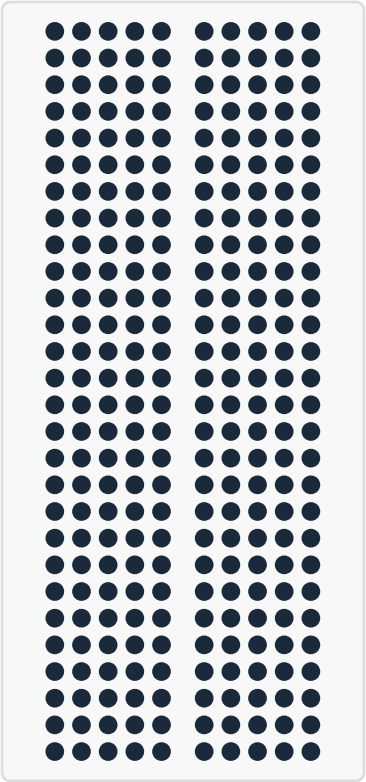

Add 100-200 — No. 10

Name: _____

5 195 + 191 = ?

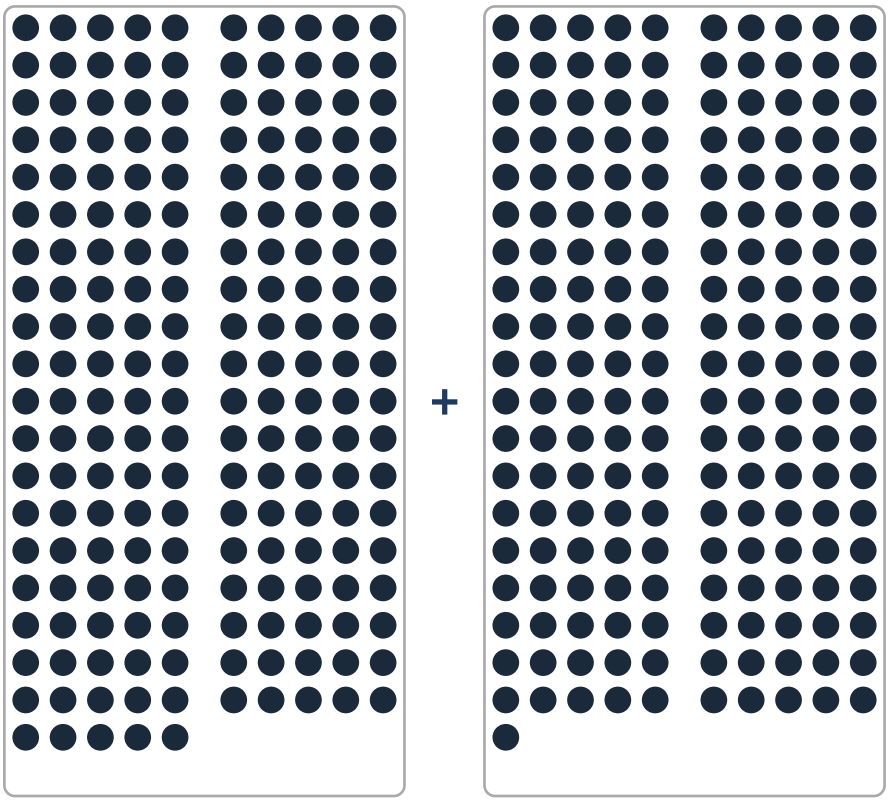

A) 389

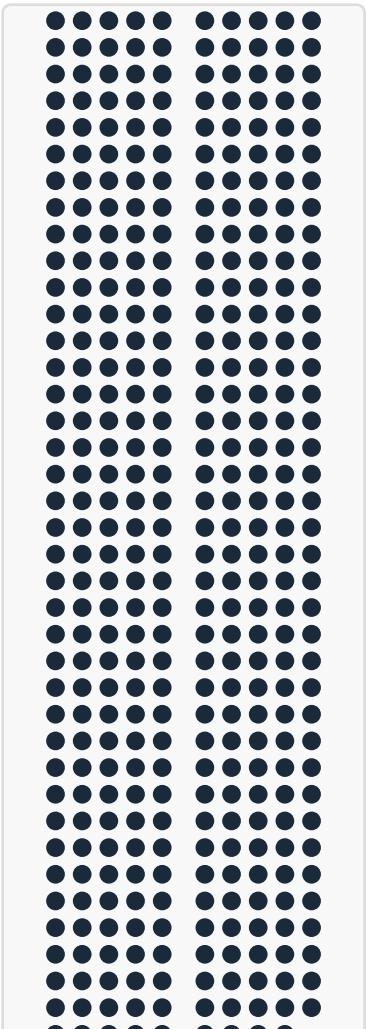

B) 386

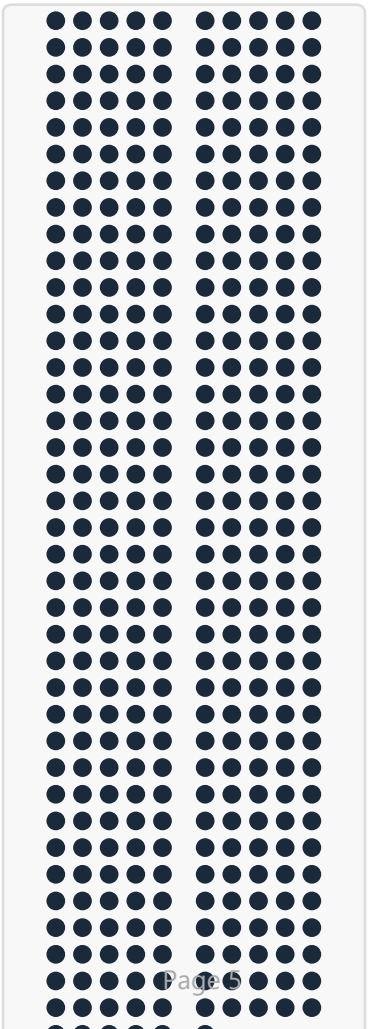

C) 383

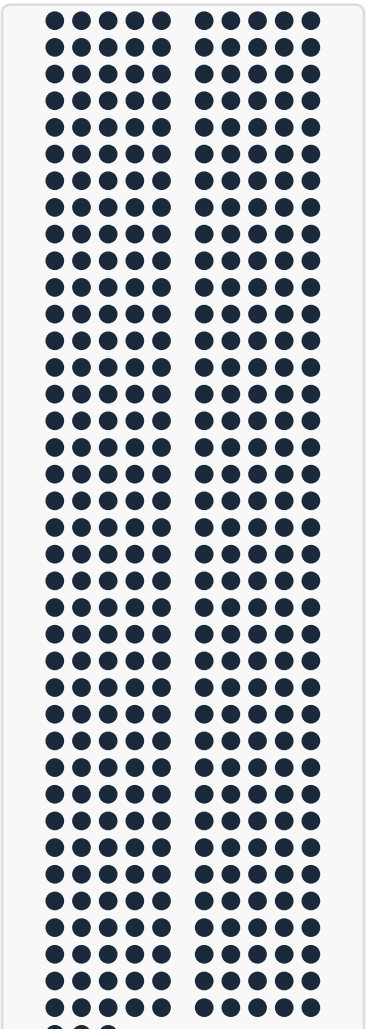

Add 100-200 — No. 10

Name: _____

6 **116 + 191 = ?**

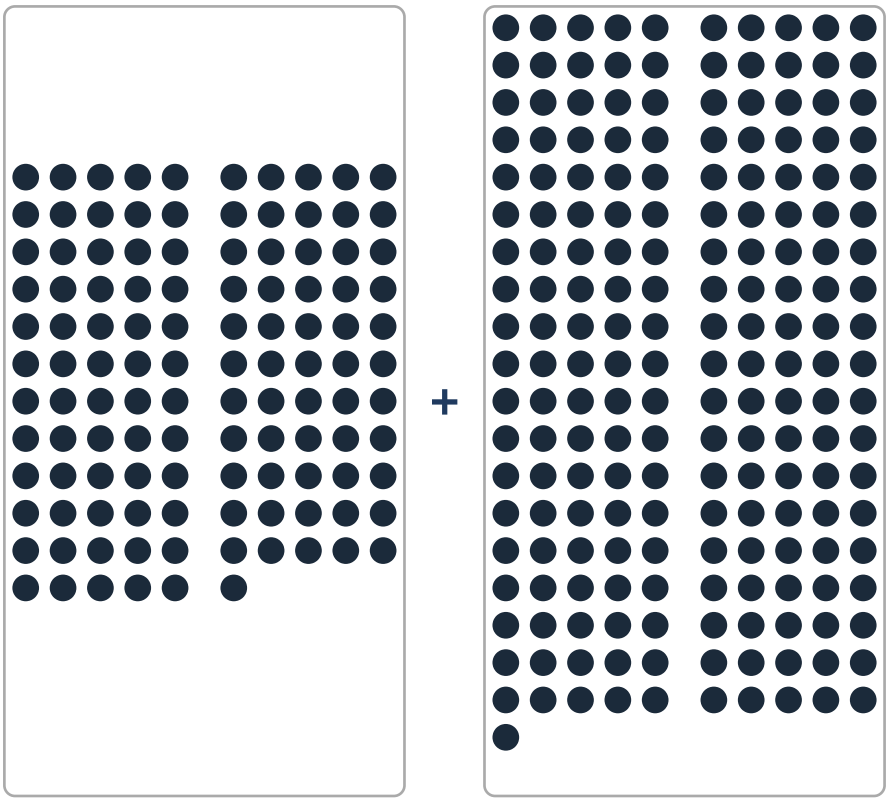

A) 307

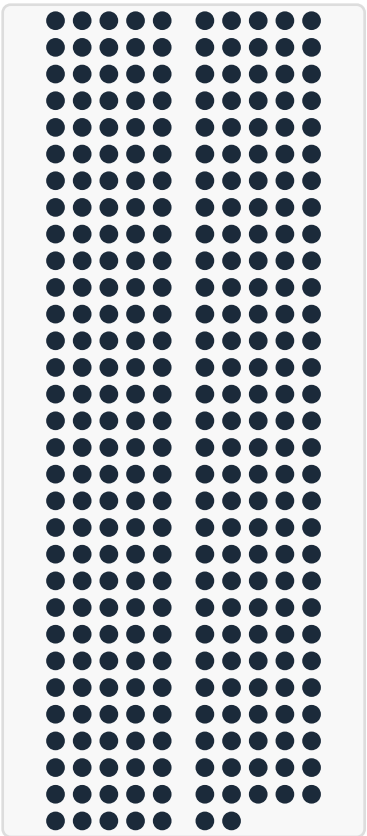

B) 310

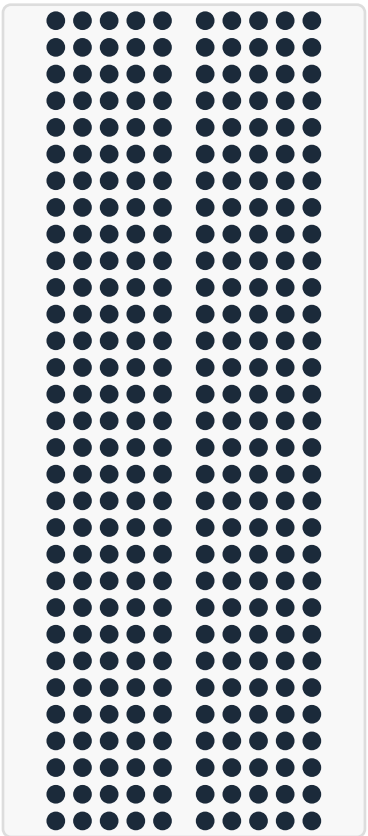

C) 304

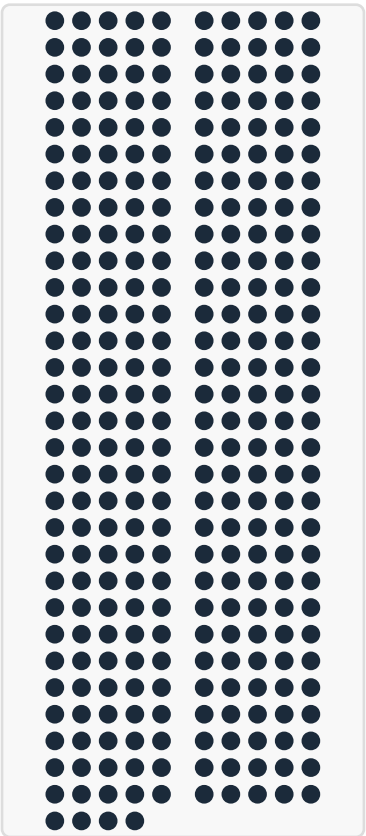

Add 100-200 — No. 10

Name: _____

7 **111 + 167 = ?**

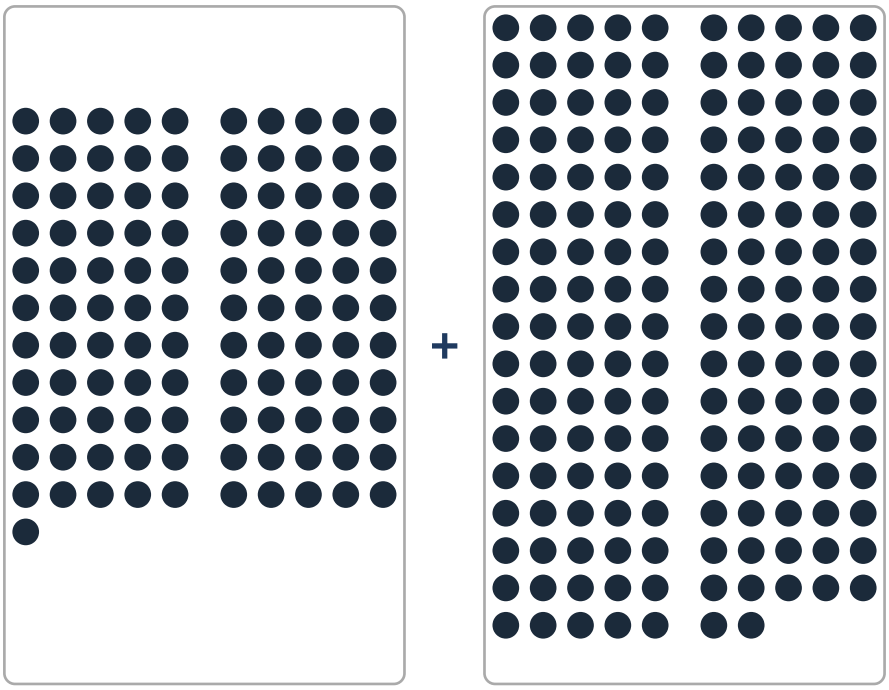

A) 278

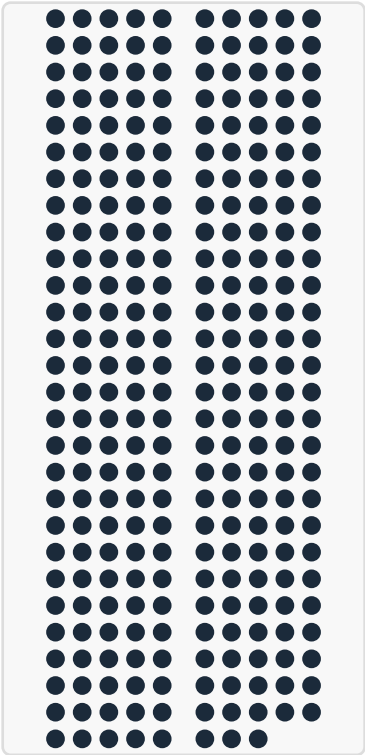

B) 280

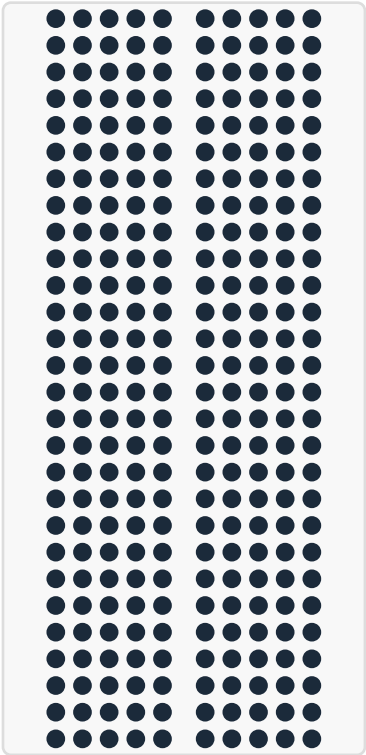

C) 275

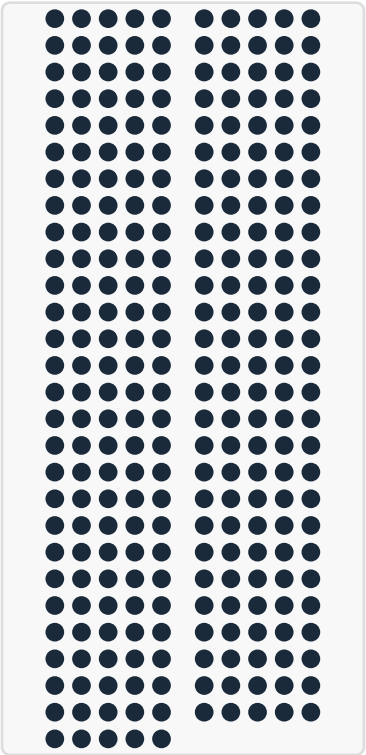

Add 100-200 — No. 10

Name: _____

8 **100 + 193 = ?**

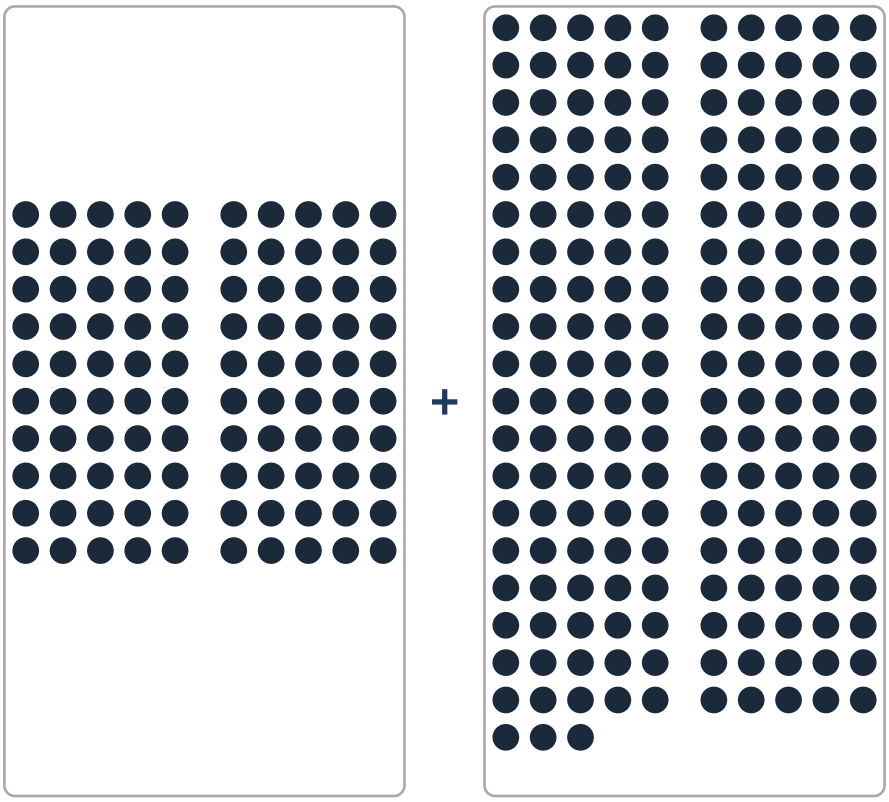

A) 292

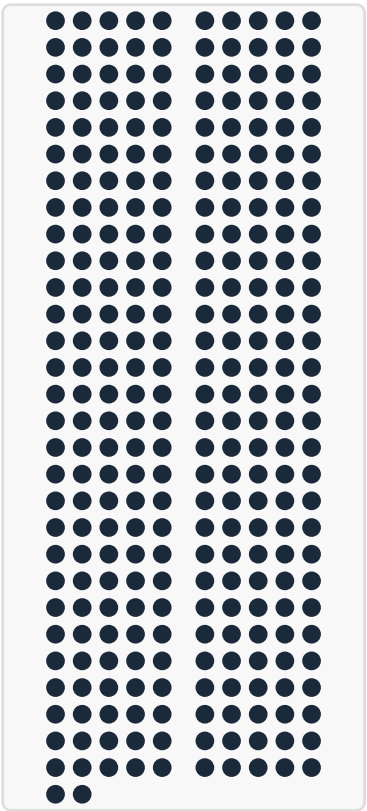

B) 293

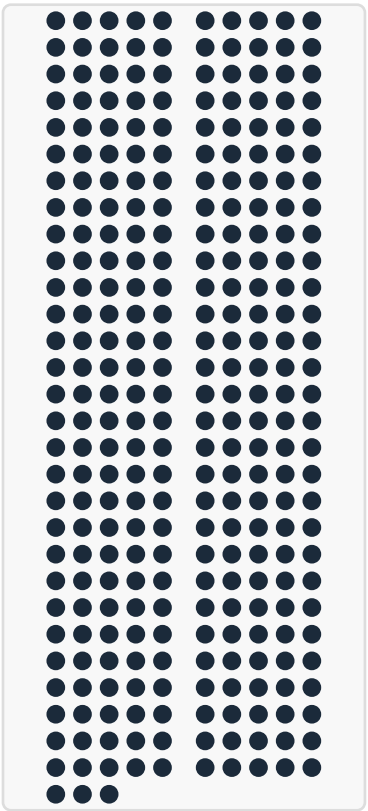

C) 295

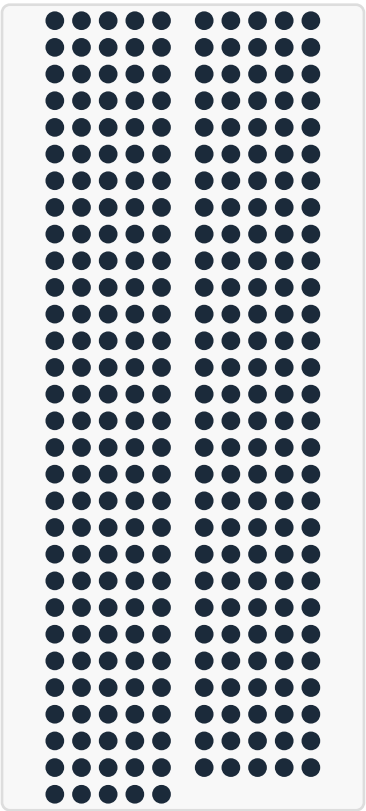

Add 100-200 — No. 10

Name: _____

9 **161 + 187 = ?**

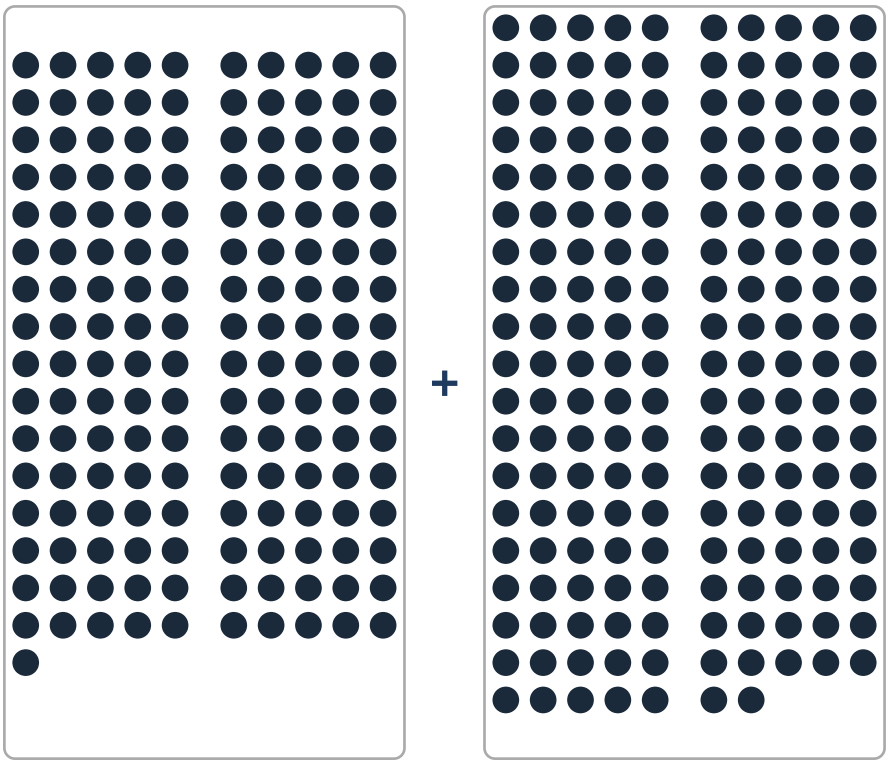

A) 347

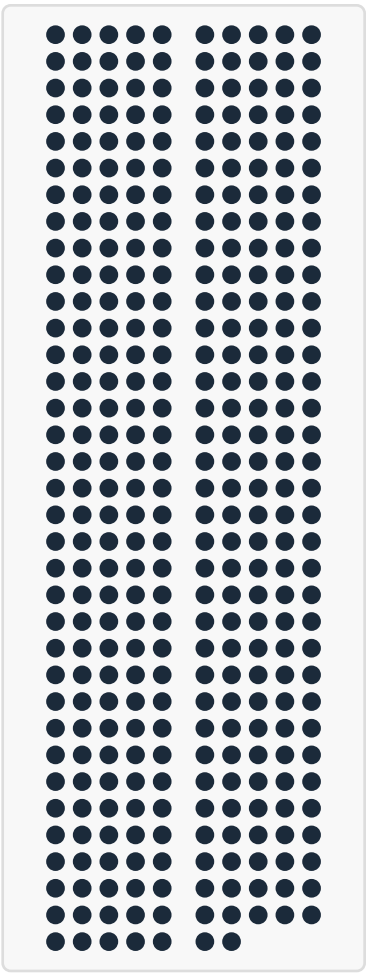

B) 351

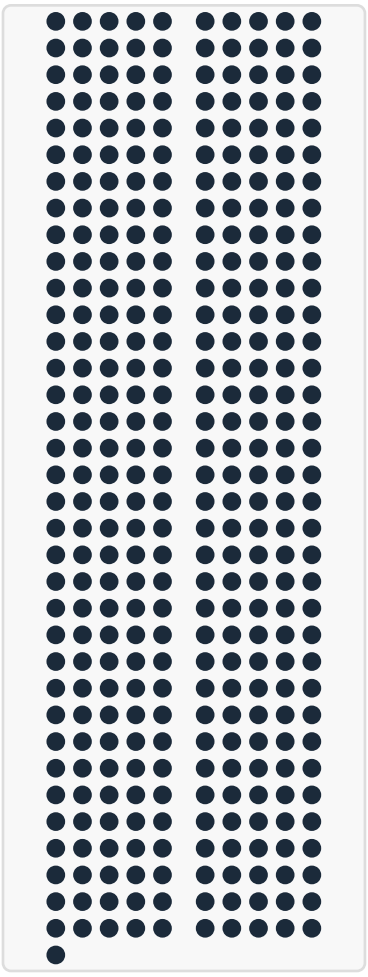

C) 348

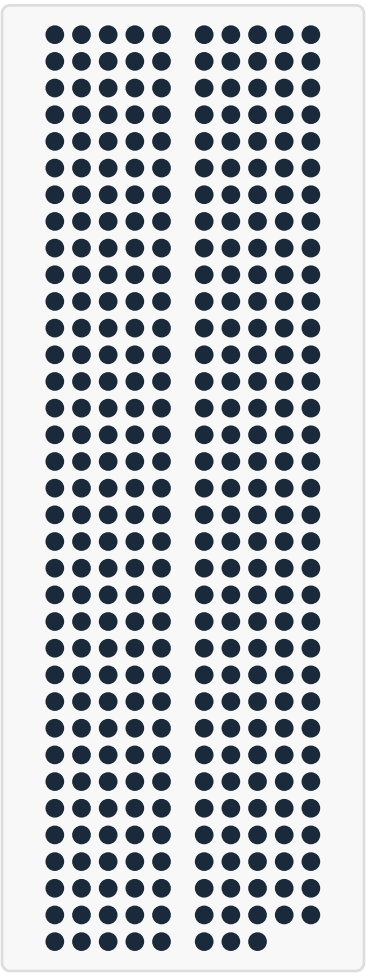

Add 100-200 — No. 10

Name: _____

10 **172 + 195 = ?**

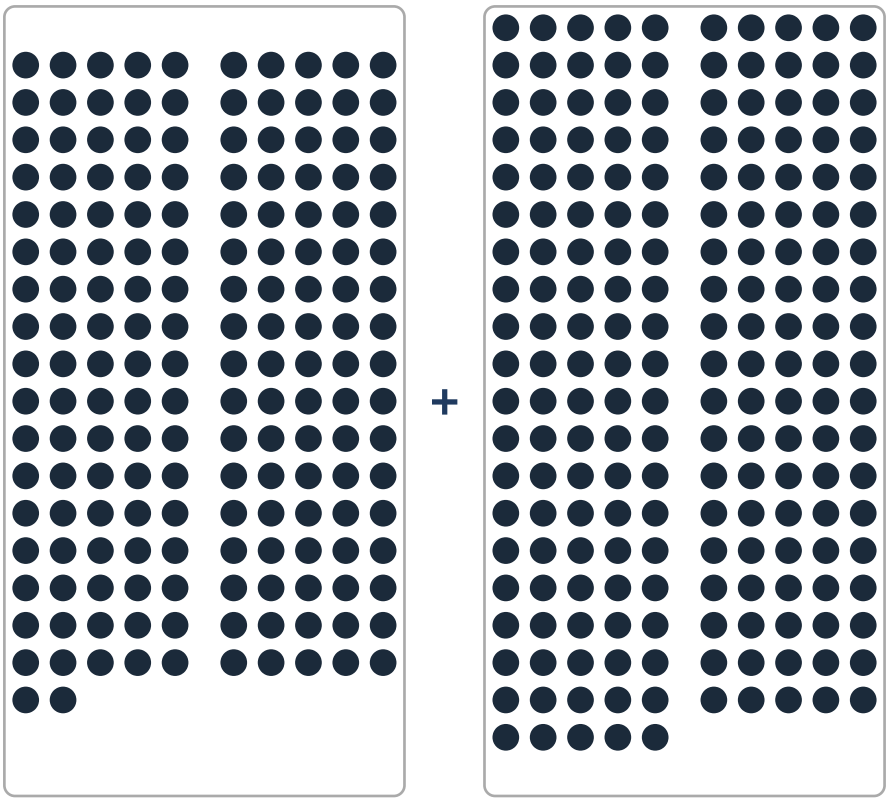

A) 367

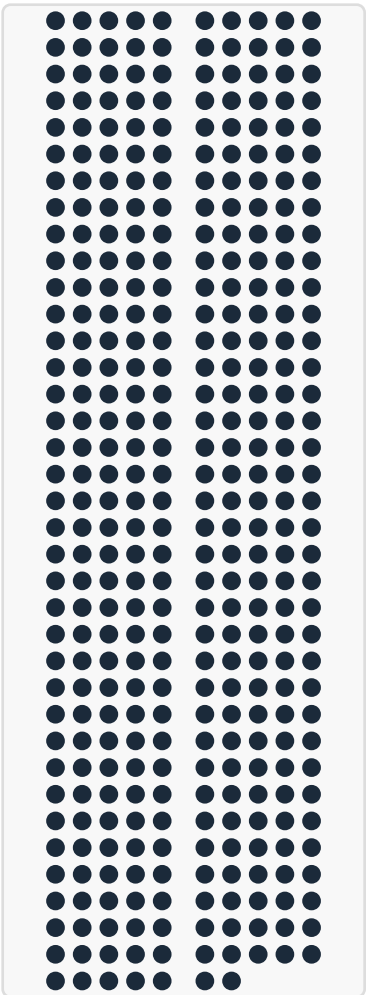

B) 365

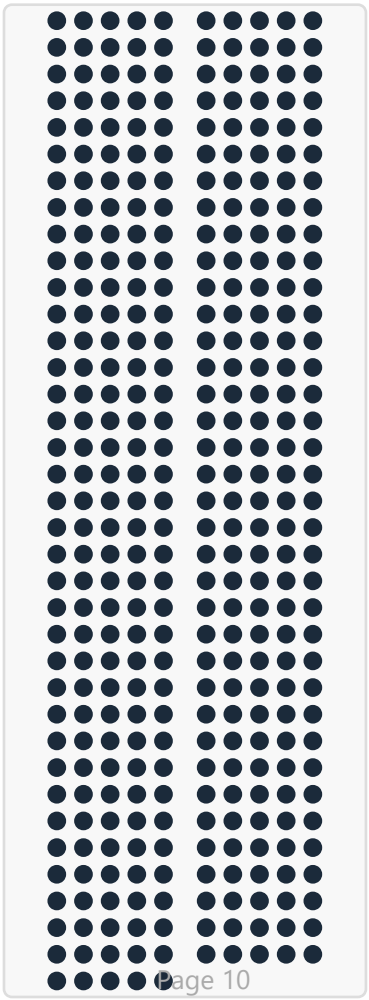

C) 370

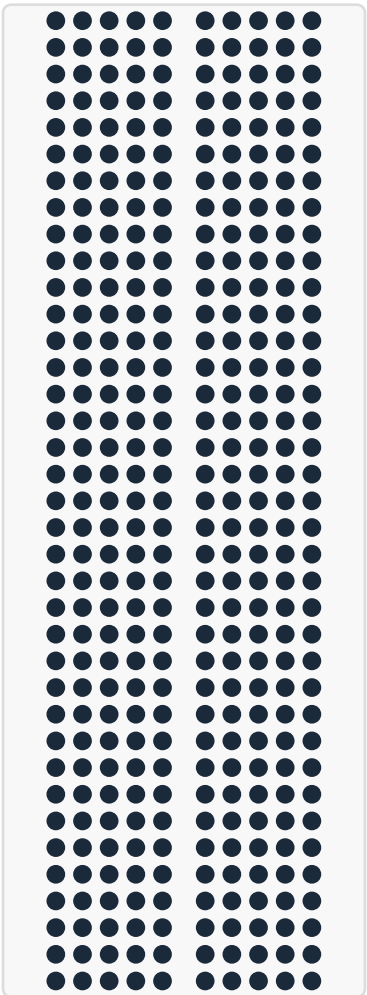

Add 100-200 — No. 10

Name: _____

11 **110 + 167 = ?**

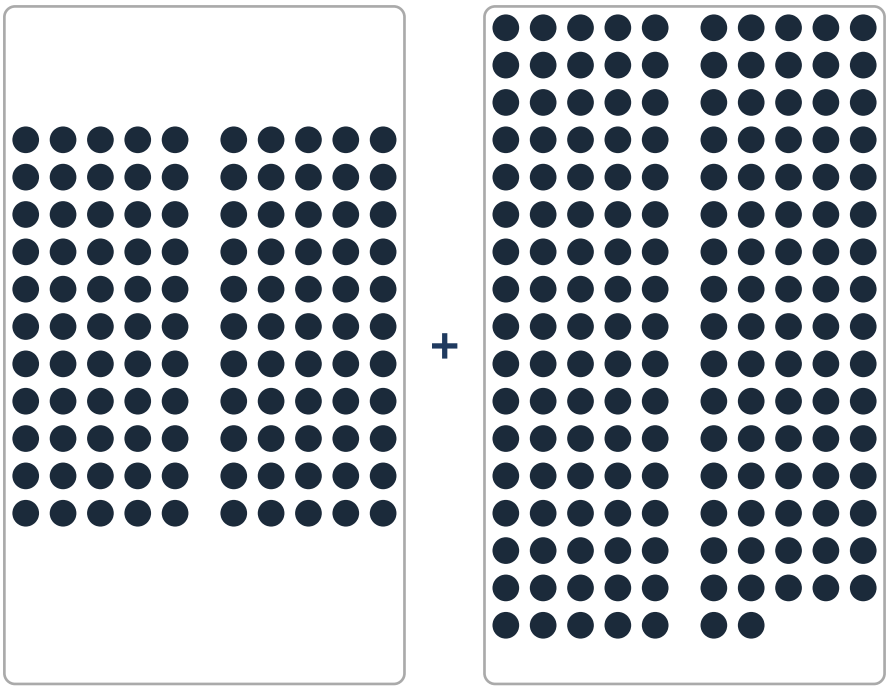

A) 277

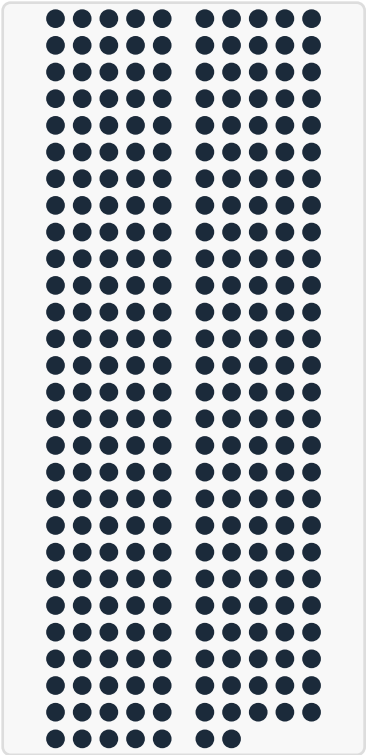

B) 279

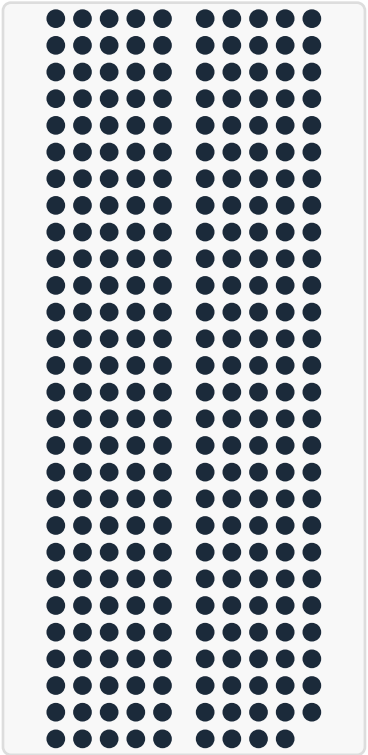

C) 278

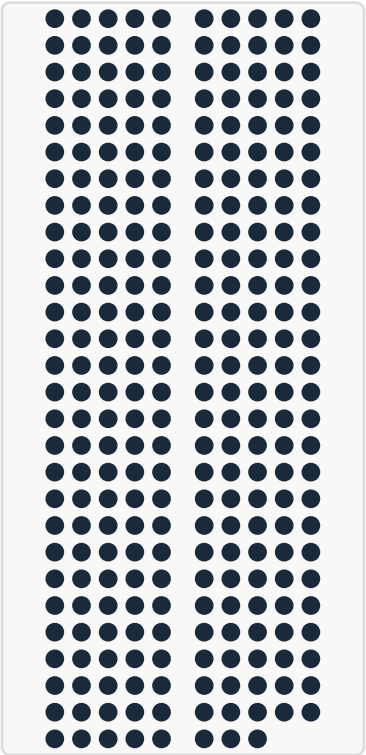

Add 100-200 — No. 10

Name: _____

12 **144 + 101 = ?**

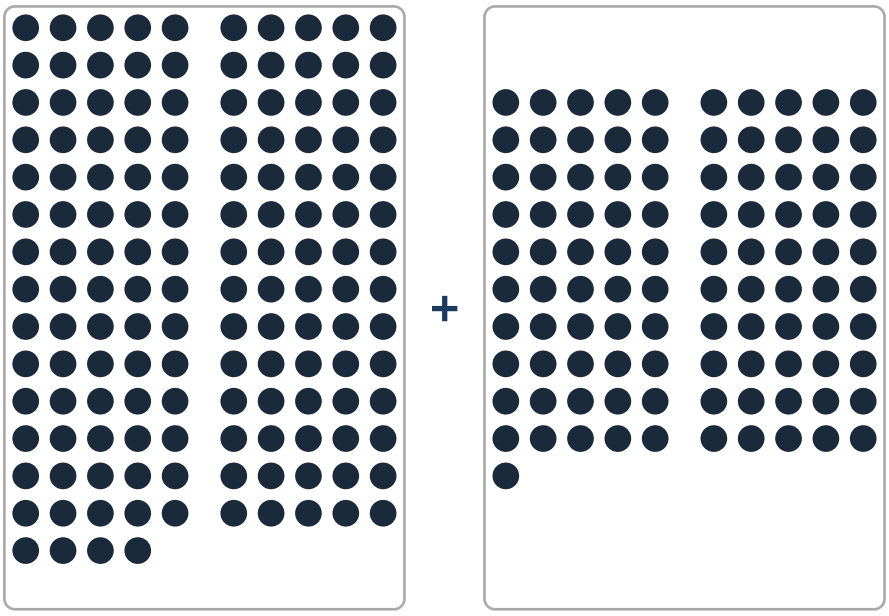

A) 243

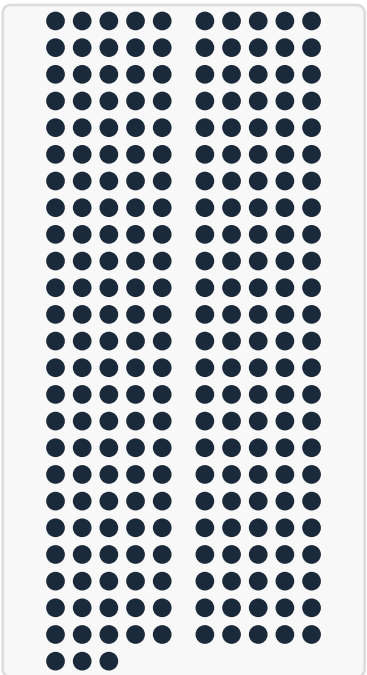

B) 242

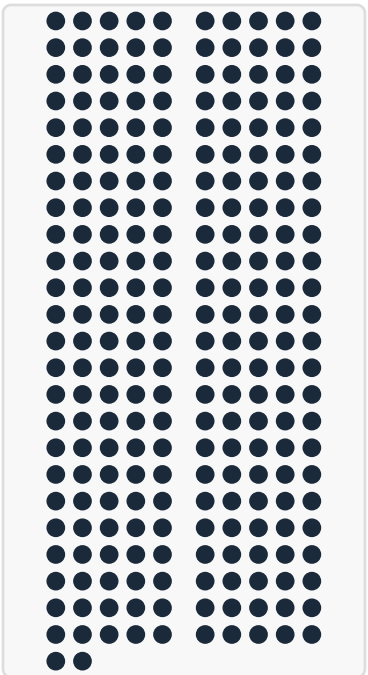

C) 245

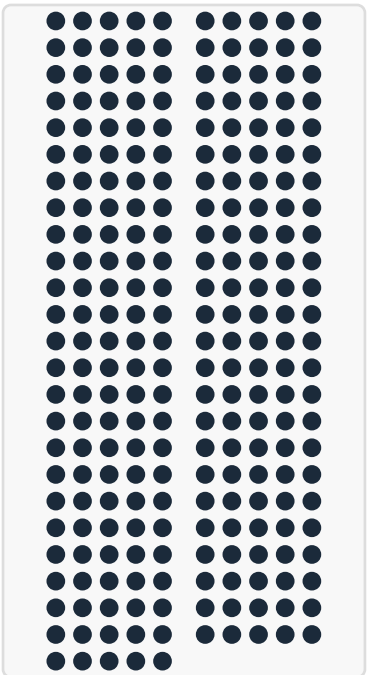

End of Add 100-200 — No. 10

Add 100-200 — No. 10 - Answer Key

1. C) 315	2. B) 283	3. A) 242	4. A) 279
5. B) 386	6. A) 307	7. A) 278	8. B) 293
9. C) 348	10. A) 367	11. A) 277	12. C) 245